What's the time?

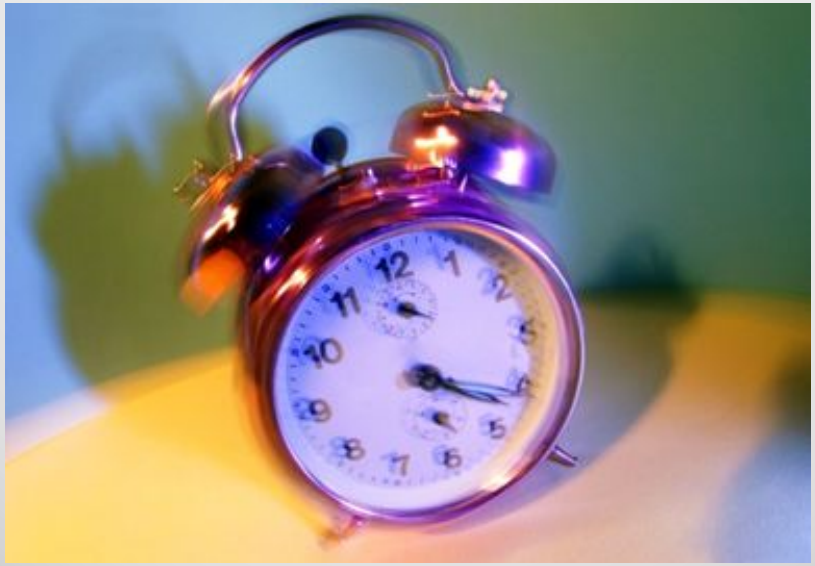

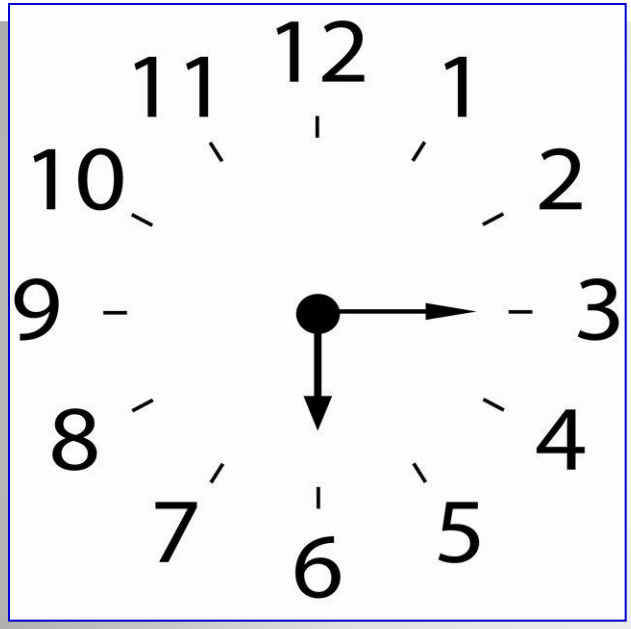

1

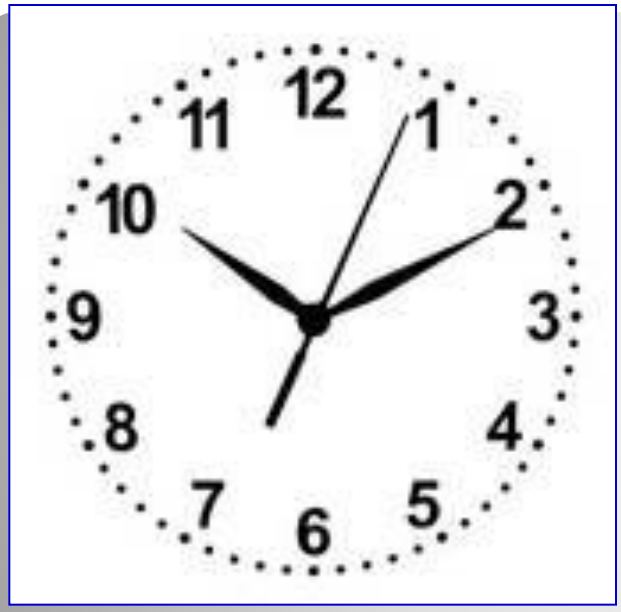

a) It’s quarter past six.

b) It’s three o'clock.

2

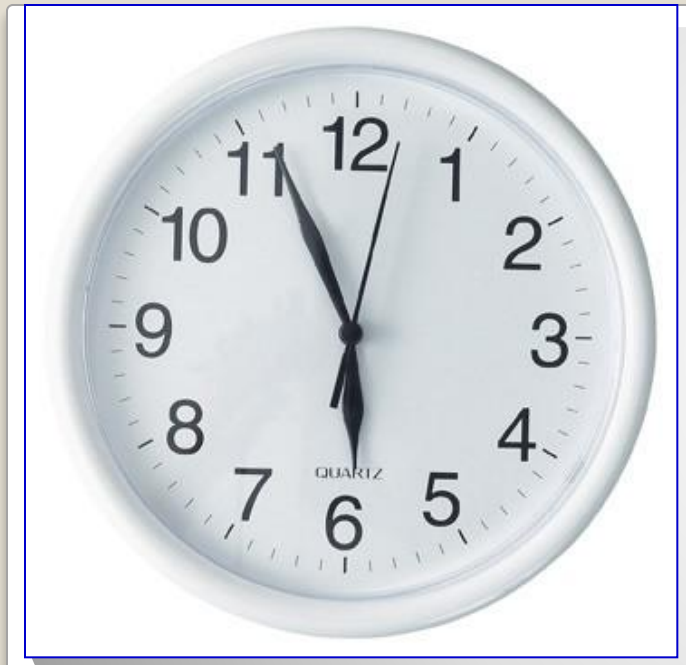

a) It’s ten past ten.
b) It’s ten to ten.

3

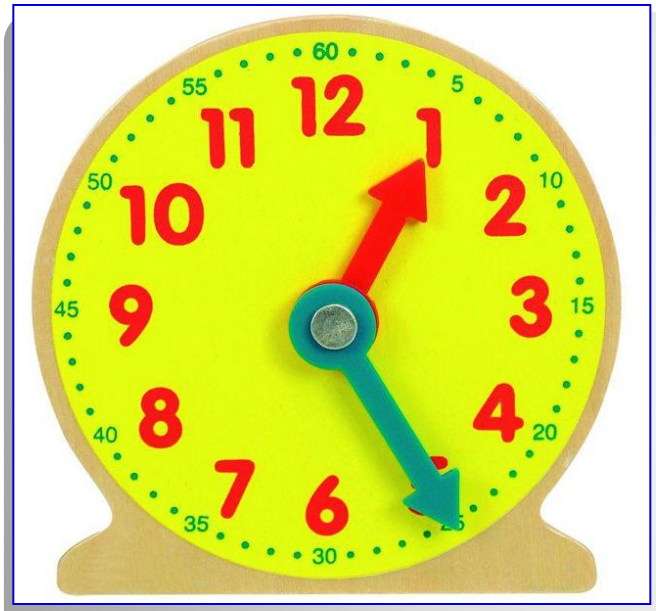

a) It’s five past six.
b) It’s five to six.

4

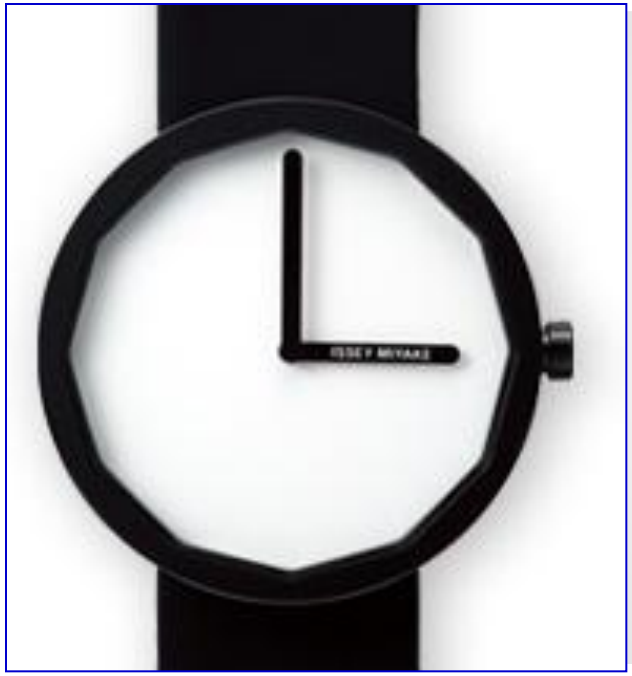

a) It’s twenty-five past twelve.
b) It’s twenty-five to one.

5

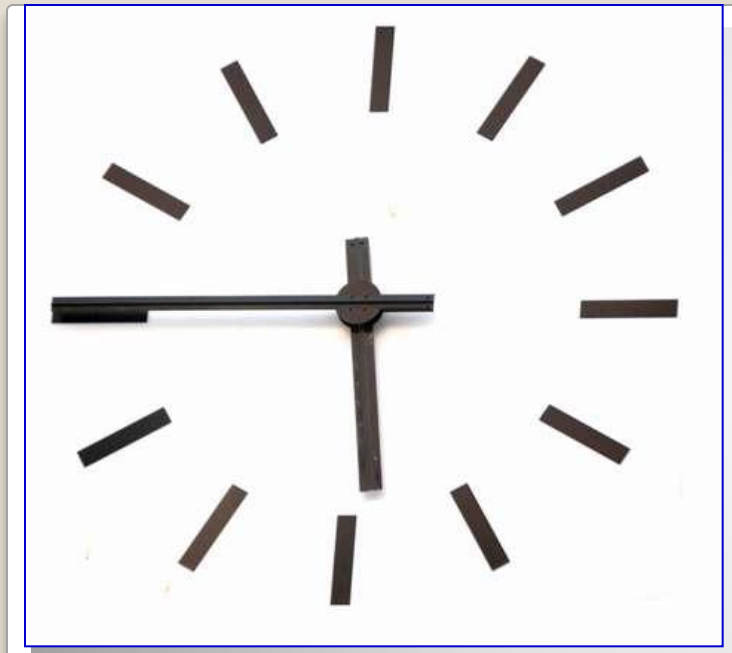

a) It’s three o’clock.
b) It’s fifteen o’clock.

6

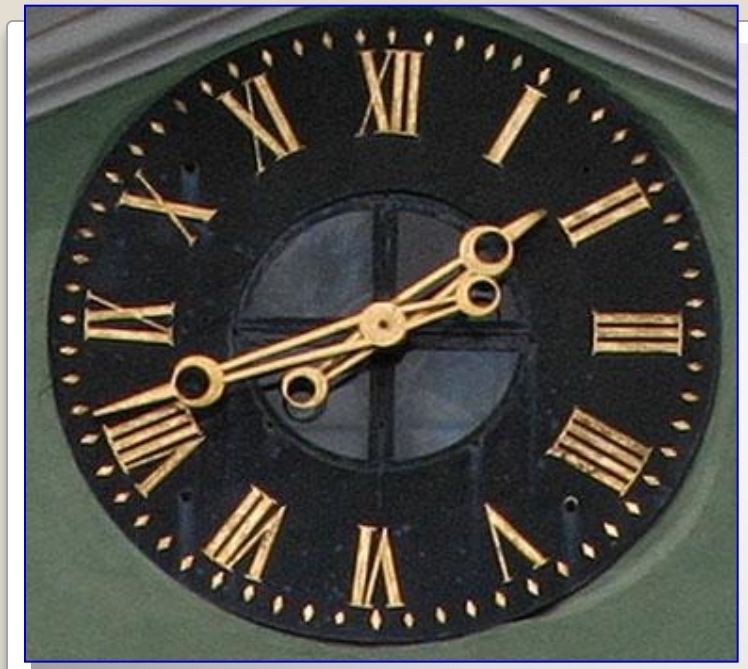

a) It’s fifteen past five.
b) It’s fifteen to six.

7

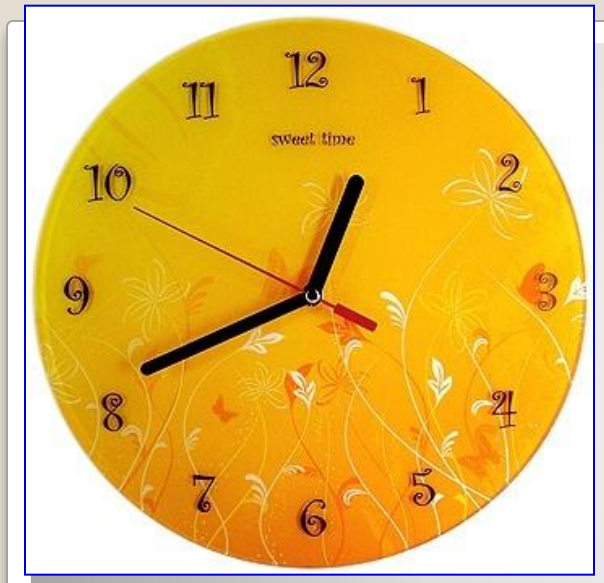

a) It’s twenty past two.
b) It’s twenty to two.

8

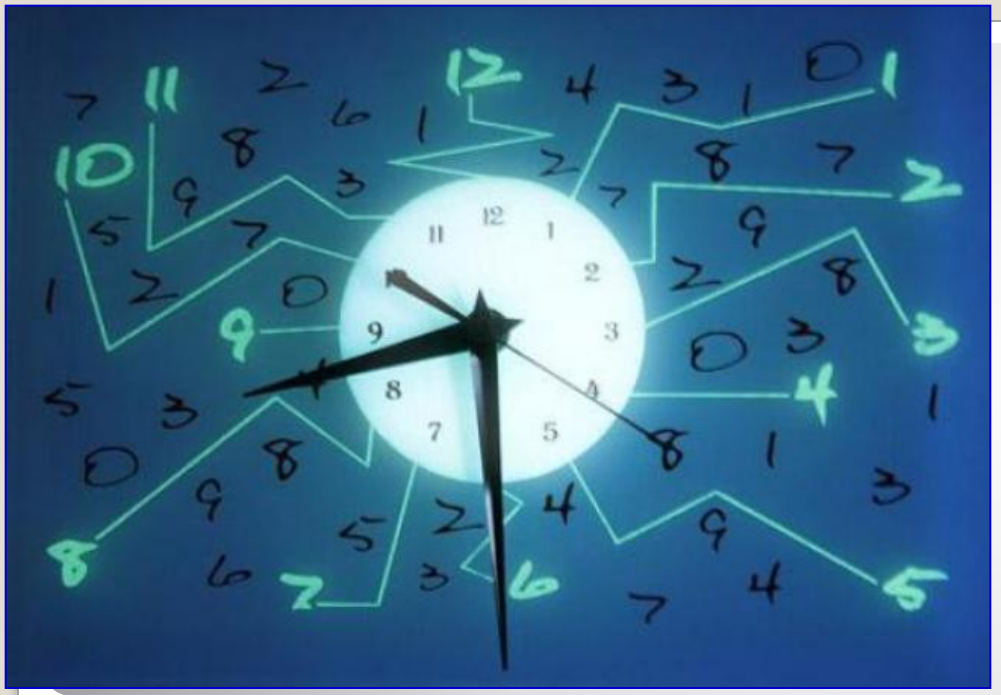

a) It’s twenty past twelve.

b) It’s twenty to one.

9

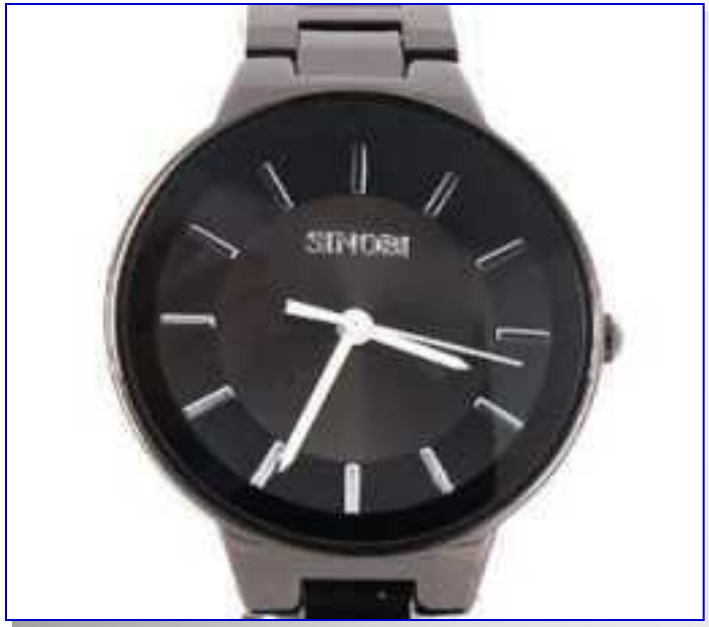

a) It’s half past eight.
b) It’s half to eight.

10

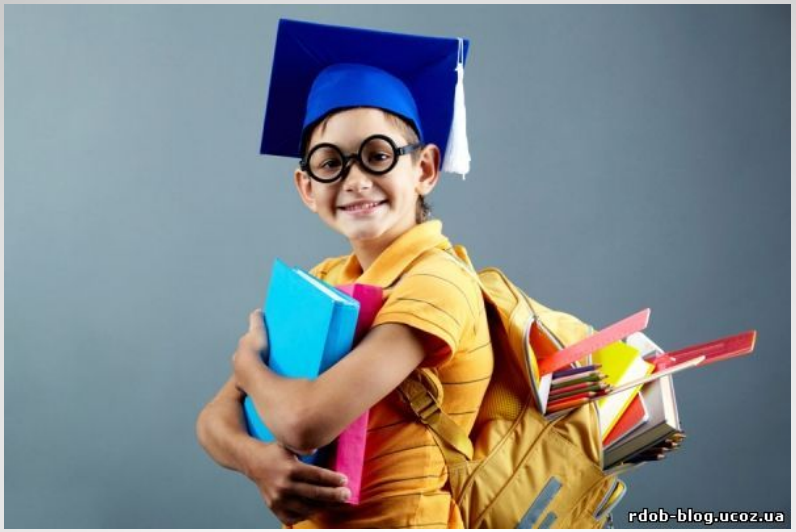

a) It’s twenty-five past three.
b) It’s twenty-five to four.

Thank you !