My Landforms Book

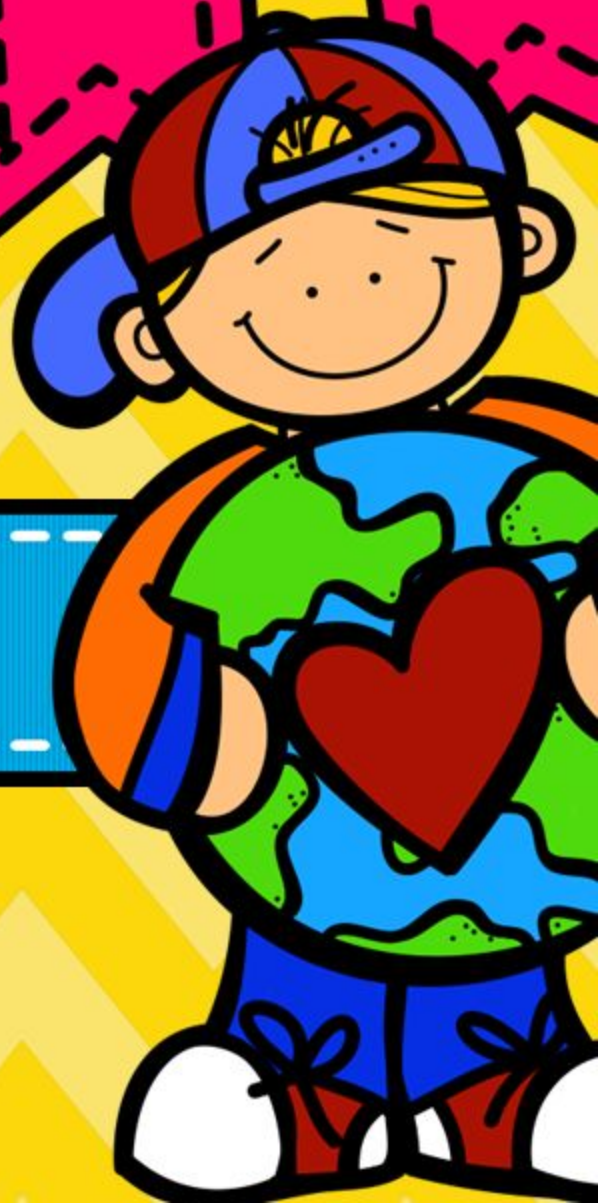

By Brittany Drake

Thank you to these clipart and font artists for making this product so cute.

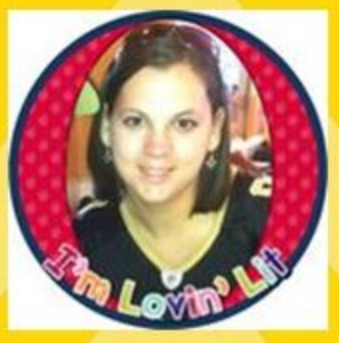

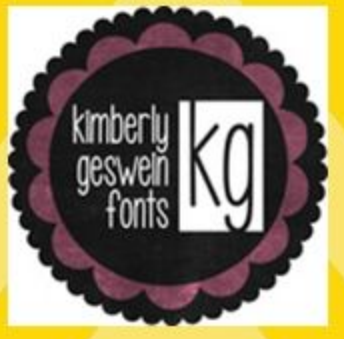

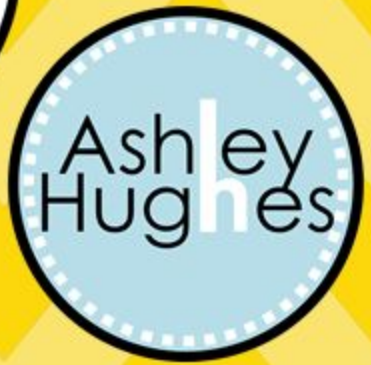

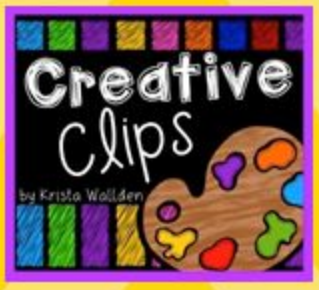

With TEKS

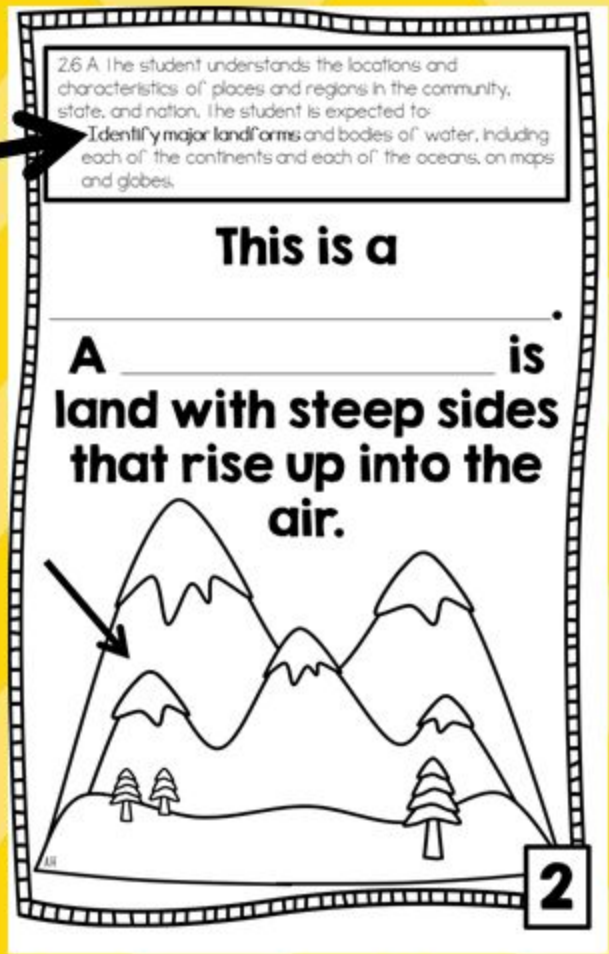

2.6 A The student understands the locations and characteristics of places and regions in the community, state, and nation. The student is expected to:

Identify major landforms and bodies of water, including each of the continents and each of the oceans, on maps and globes.

This is a

_____.

A _____ is land with steep sides that rise up into the air.

2

My Landforms Book

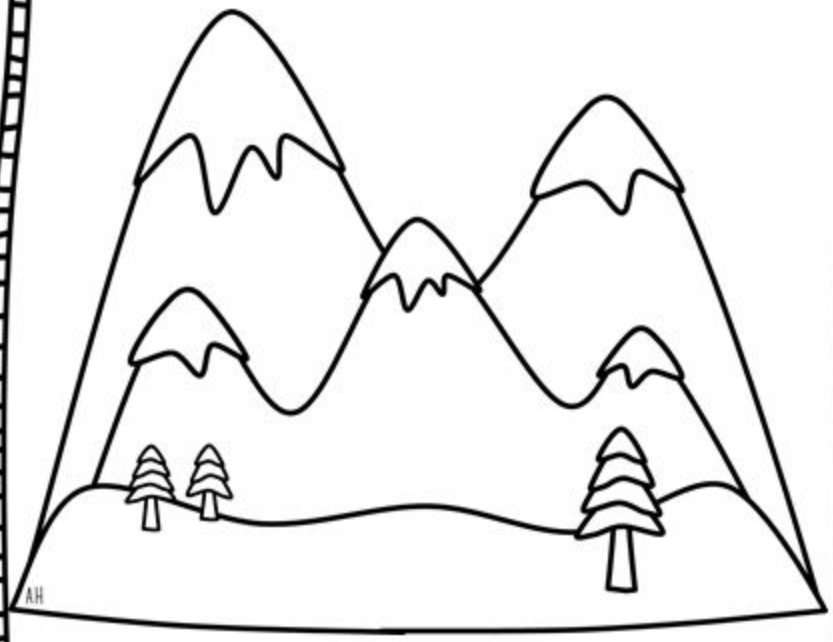

By: _____

1

My Landforms Book

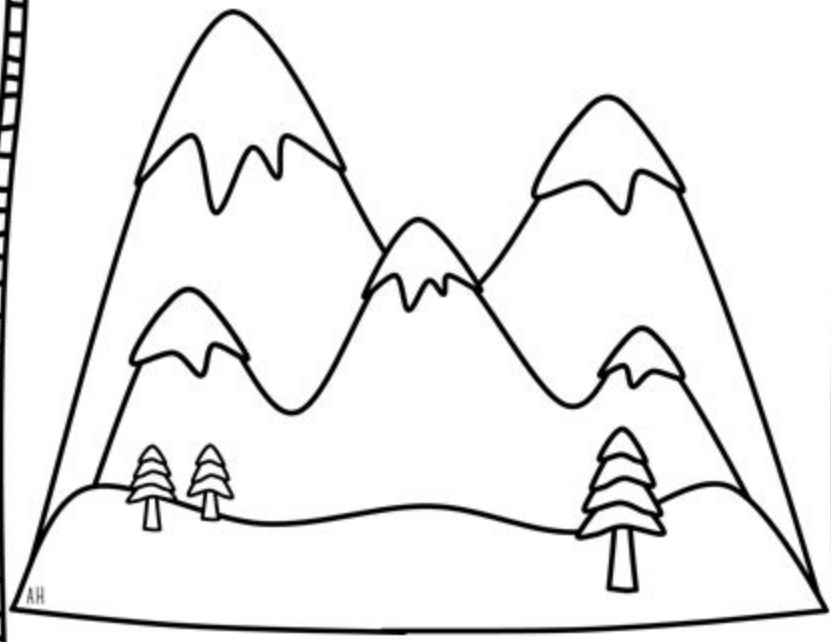

By: _____

1

2.

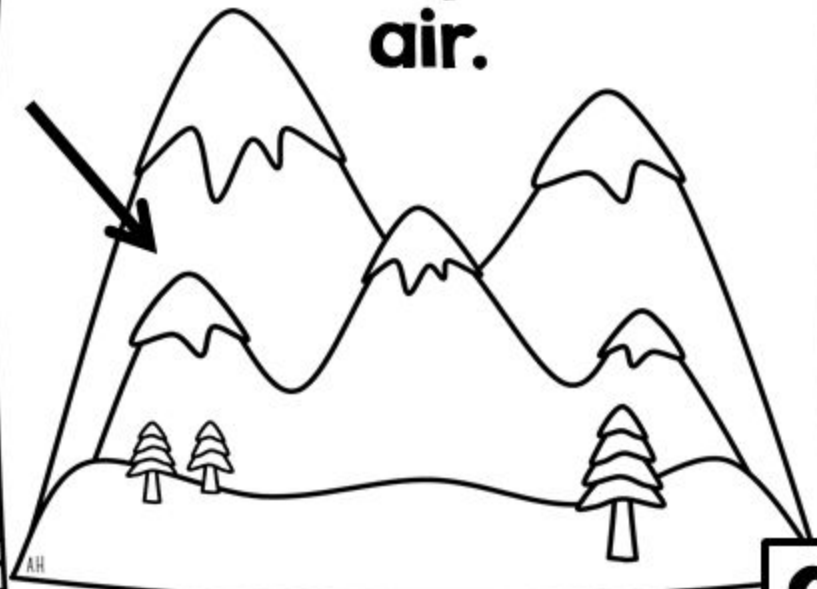

6 A The student understands the locations and characteristics of places and regions in the community, state, and nation. The student is expected to:

- **Identify major landforms** and bodies of water, including each of the continents and each of the oceans, on maps and globes.

This is a

_____.

A _____ is land with steep sides that rise up into the air.

2

2.

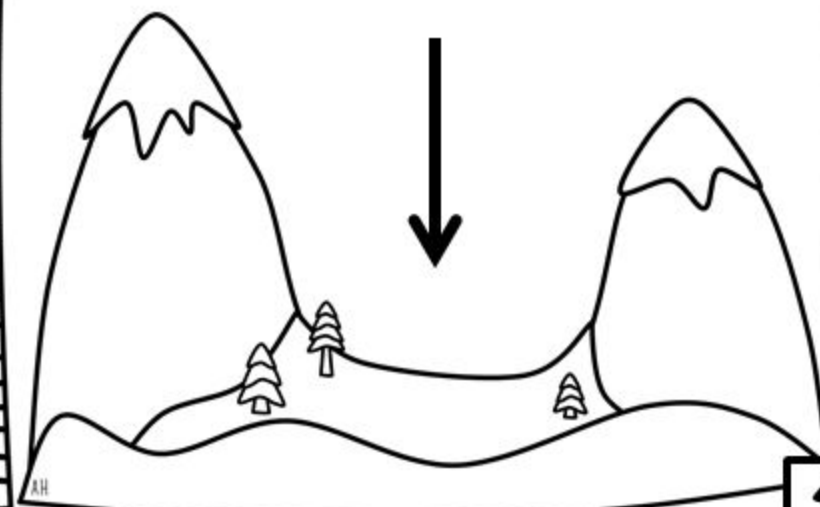

6 A The student understands the locations and characteristics of places and regions in the community, state, and nation. The student is expected to:

- **Identify major landforms** and bodies of water, including each of the continents and each of the oceans, on maps and globes.

This is a

_____.

A _____ is low land between two mountains or hills.

3

2.

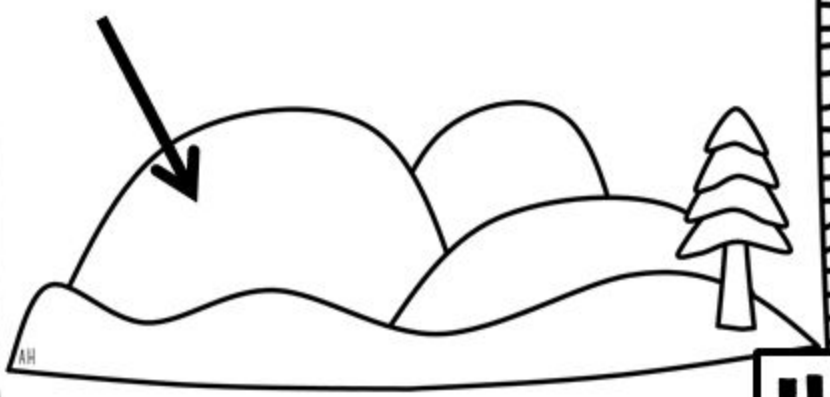

6 A The student understands the locations and characteristics of places and regions in the community, state, and nation. The student is expected to:

- **Identify major landforms** and bodies of water, including each of the continents and each of the oceans, on maps and globes.

This is a

_____.

A _____ is a small area of land that is higher than the land around it.

2.

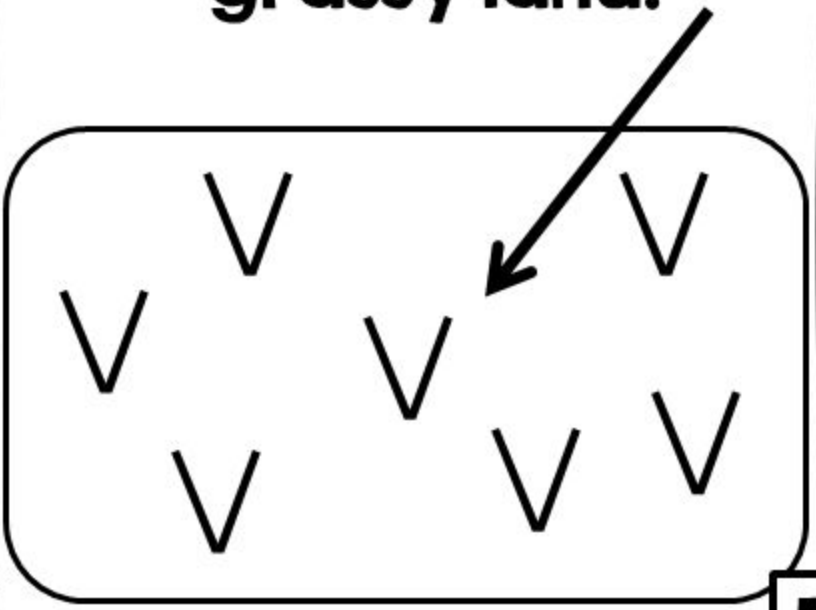

6 A The student understands the locations and characteristics of places and regions in the community, state, and nation. The student is expected to:

- **Identify major landforms** and bodies of water, including each of the continents and each of the oceans, on maps and globes.

This is a

_____.

A _____ is a large area of flat, grassy land.

2.6 A The student understands the locations and characteristics of places and regions in the community, state, and nation. The student is expected to:

- **Identify major landforms** and bodies of water, including each of the continents and each of the oceans, on maps and globes.

This is an

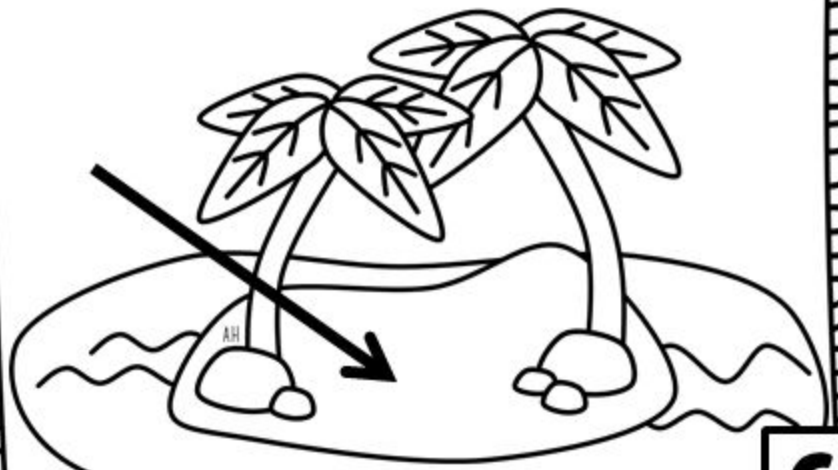

_____.

An _____ is an area of land that is completely surrounded by water.

2.6 A The student understands the locations and characteristics of places and regions in the community, state, and nation. The student is expected to:

- **Identify major landforms** and bodies of water, including each of the continents and each of the oceans, on maps and globes.

This is a

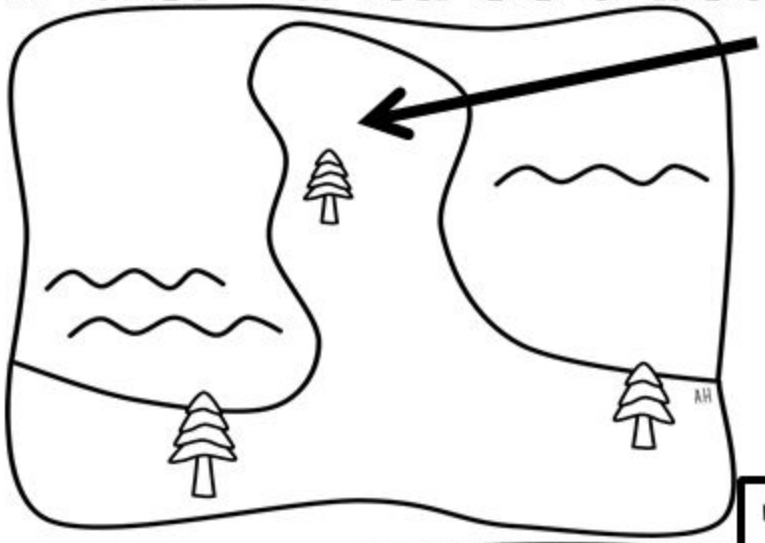

_____.

A _____ is an area of land that is surrounded by water on three sides.

2.6 A The student understands the locations and characteristics of places and regions in the community, state, and nation. The student is expected to:

- **Identify major landforms** and bodies of water, including each of the continents and each of the oceans, on maps and globes.

This is an

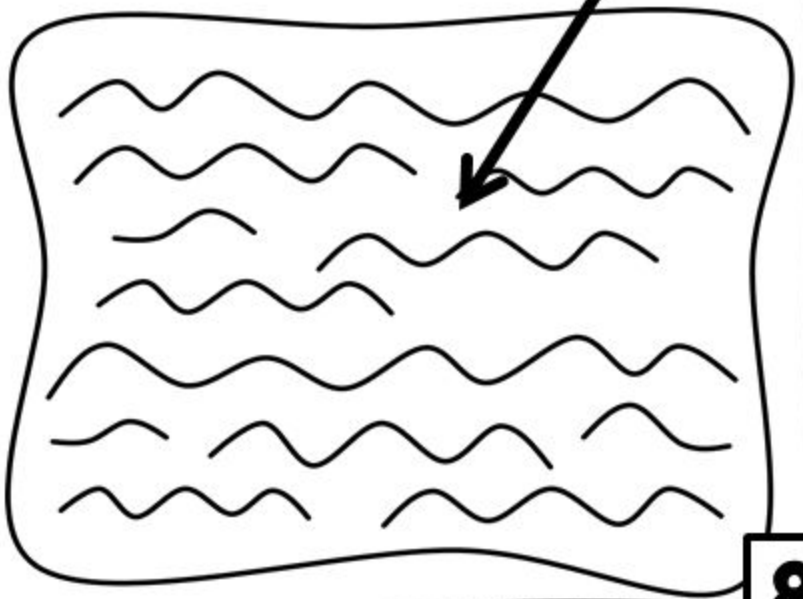

_____.

An _____ is a large body of salt water.

2.6 A The student understands the locations and characteristics of places and regions in the community, state, and nation. The student is expected to:

- **Identify major landforms** and bodies of water, including each of the continents and each of the oceans, on maps and globes.

This is a

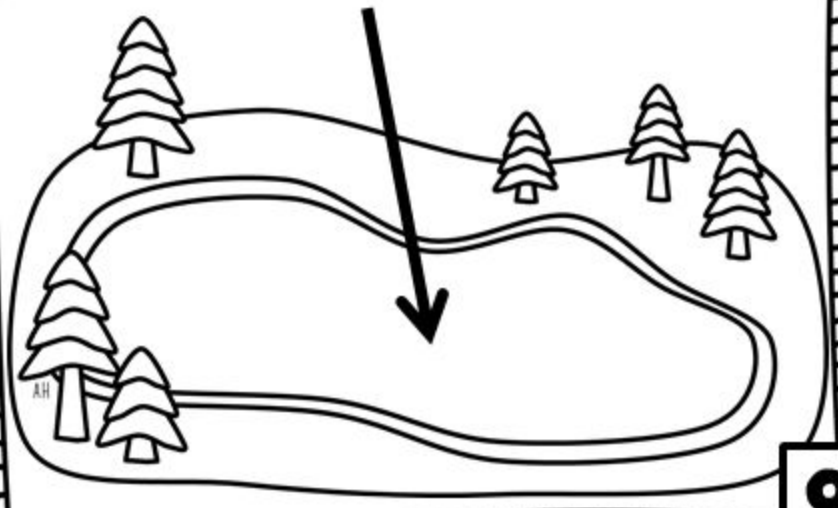

_____.

A _____ is large body of freshwater that is surrounded by land.

2.6 A The student understands the locations and characteristics of places and regions in the community, state, and nation. The student is expected to:

- **Identify major landforms** and bodies of water, including each of the continents and each of the oceans, on maps and globes.

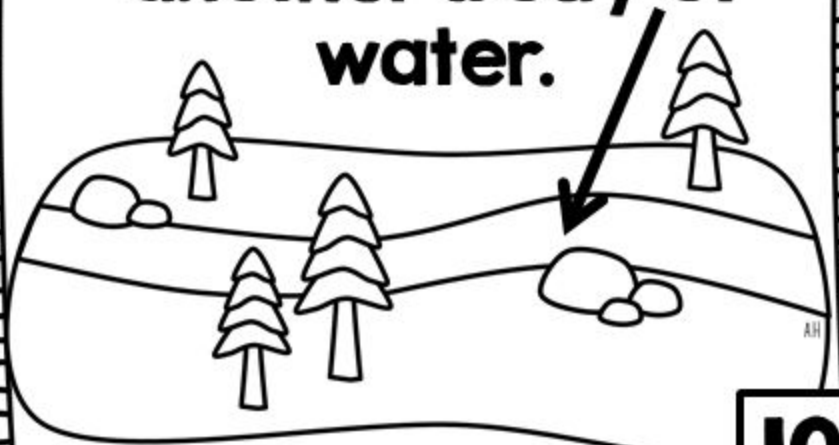

This is a

_____.

A _____ is a large stream of freshwater that runs through land to another body of water.

2.6 A The student understands the locations and characteristics of places and regions in the community, state, and nation. The student is expected to:

- **Identify major landforms** and bodies of water, including each of the continents and each of the oceans, on maps and globes.

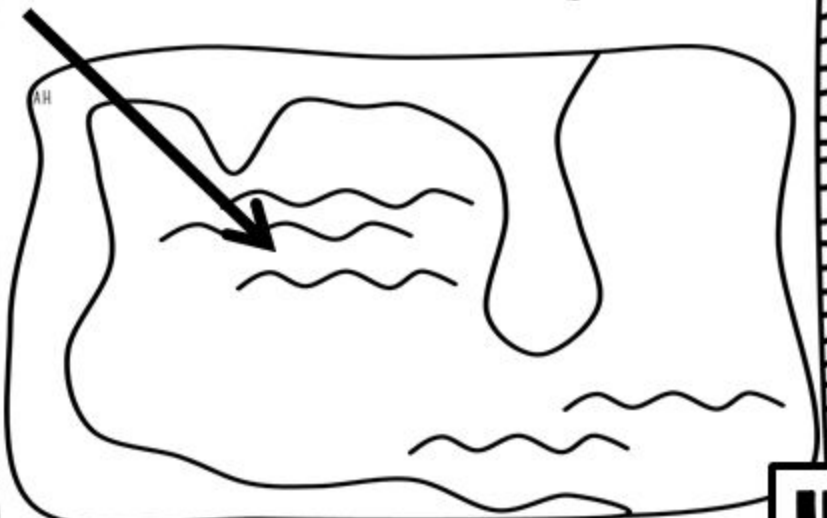

This is a

_____.

A _____ is part of the ocean that is almost surrounded by land.

Insert your own TEKS/Objectives

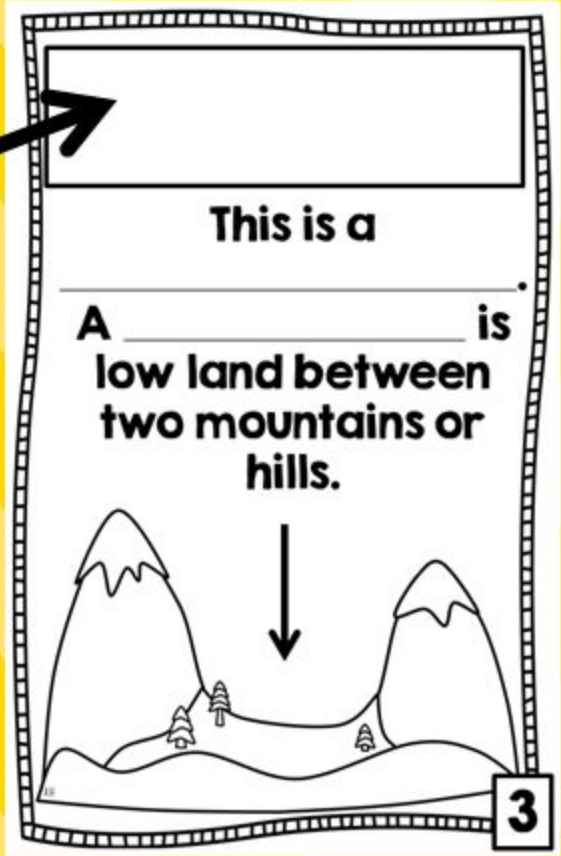

My Landforms Book

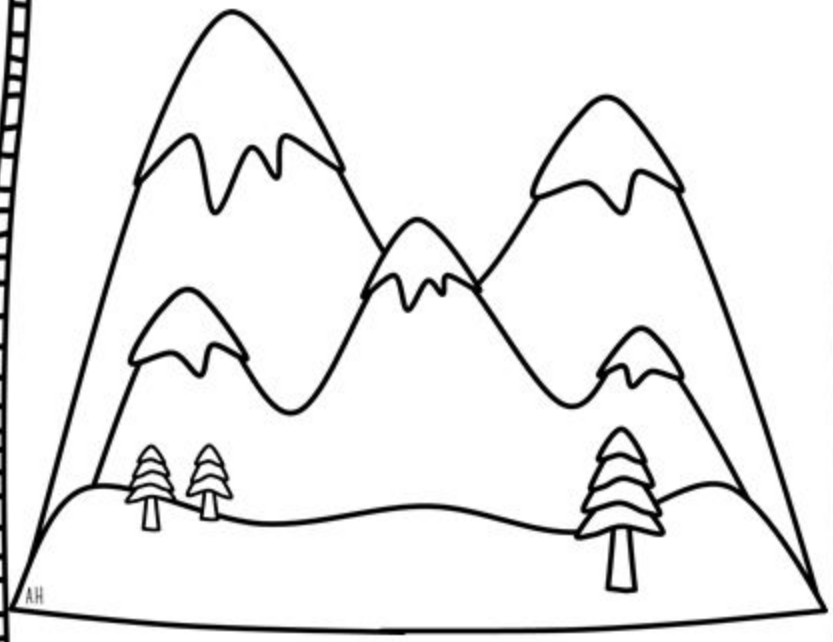

By: _____

1

My Landforms Book

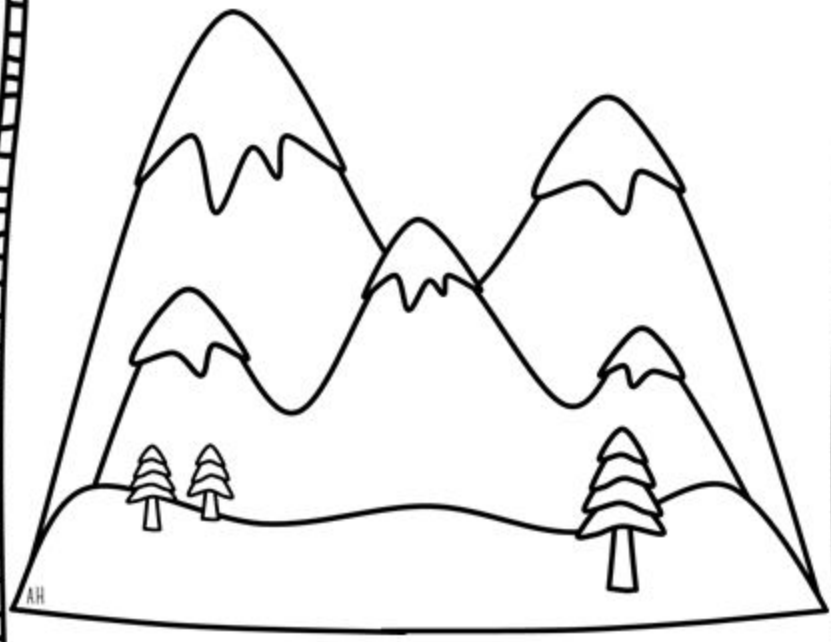

By: _____

1

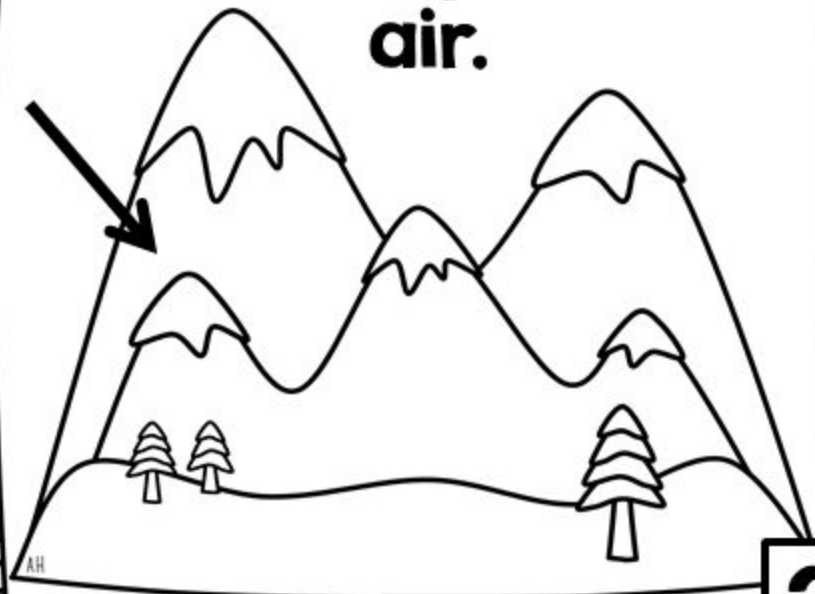

This is a

_____.

A _____ is land with steep sides that rise up into the air.

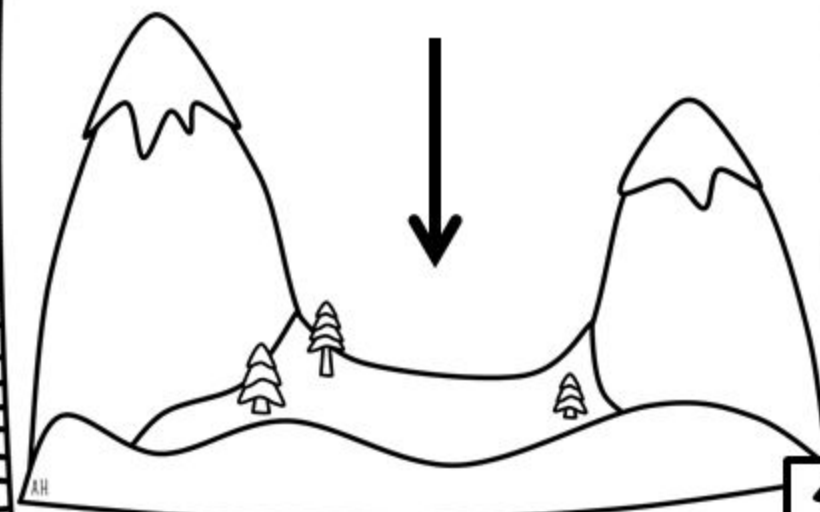

This is a

_____.

A _____ is low land between two mountains or hills.

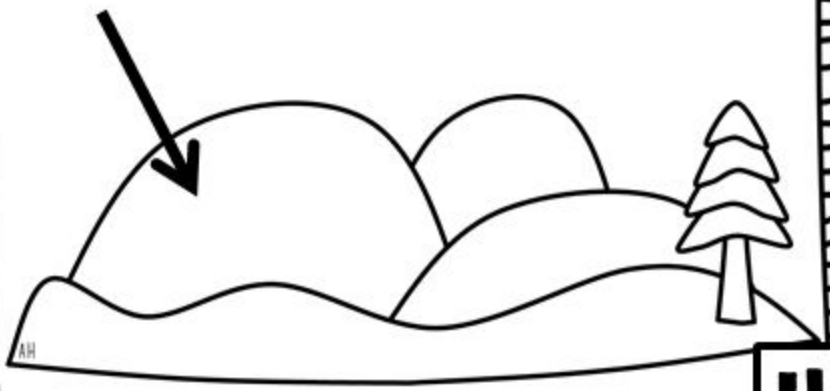

This is a

_____.

A _____ is a small area of land that is higher than the land around it.

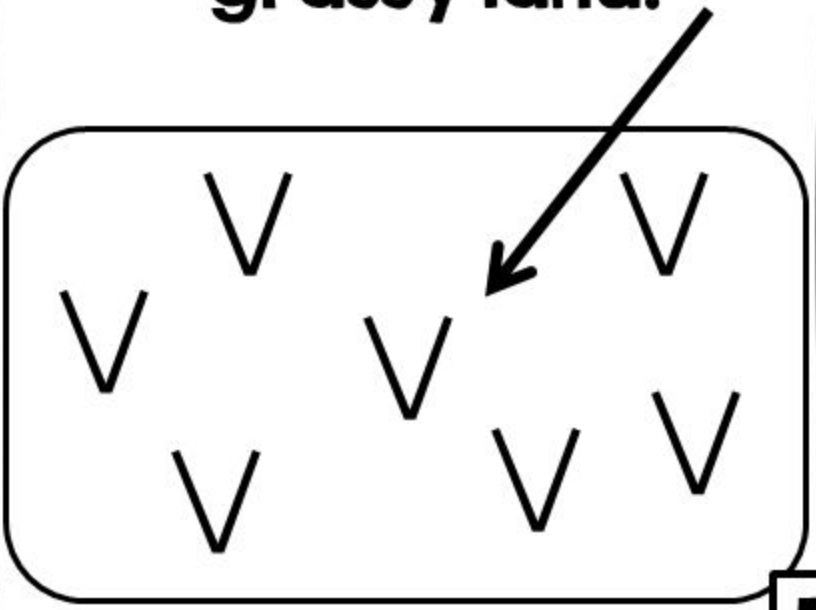

This is a

_____.

A _____ is a large area of flat, grassy land.

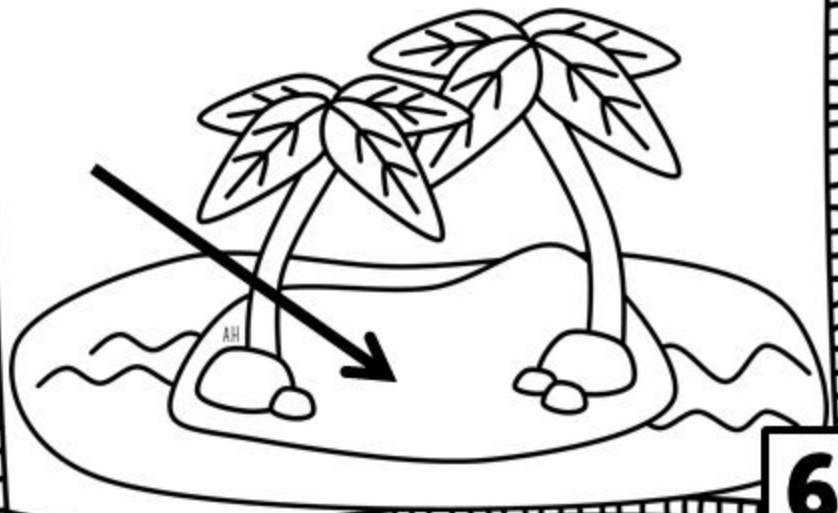

This is an

_____.

An _____ is an area of land that is completely surrounded by water.

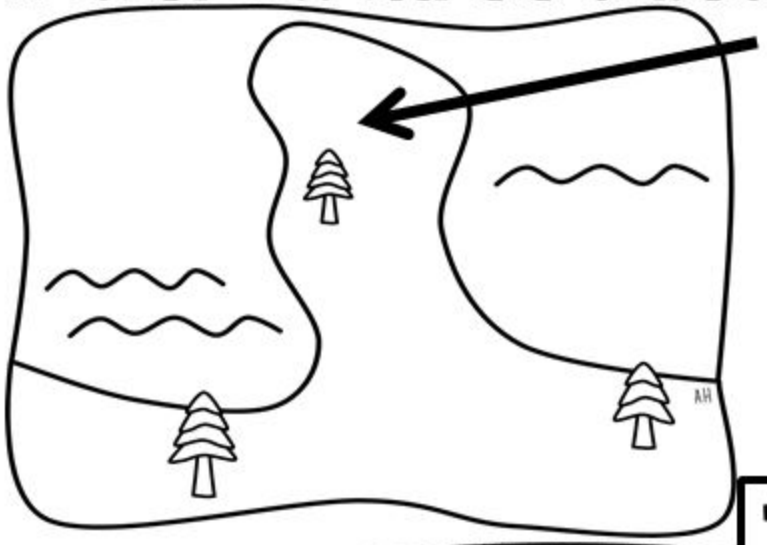

This is a

_____.

A _____ is an area of land that is surrounded by water on three sides.

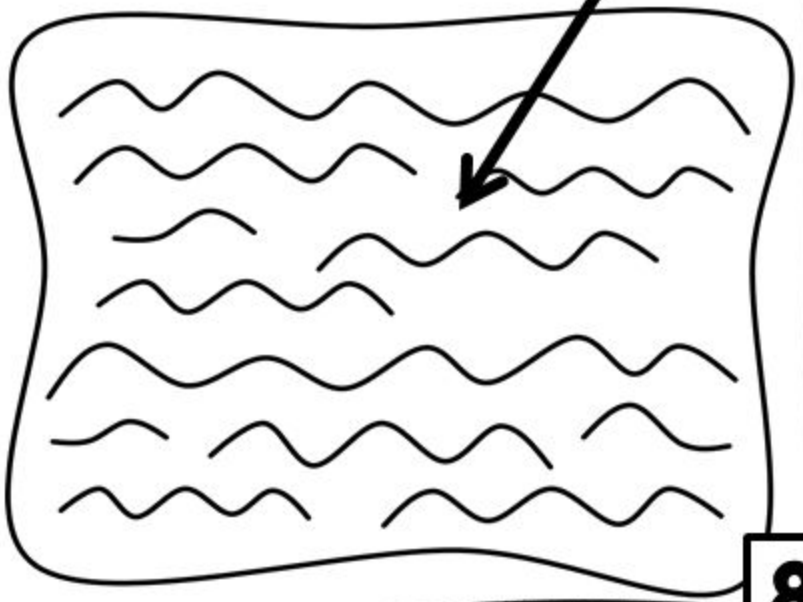

This is an

_____.

An _____ is a large body of salt water.

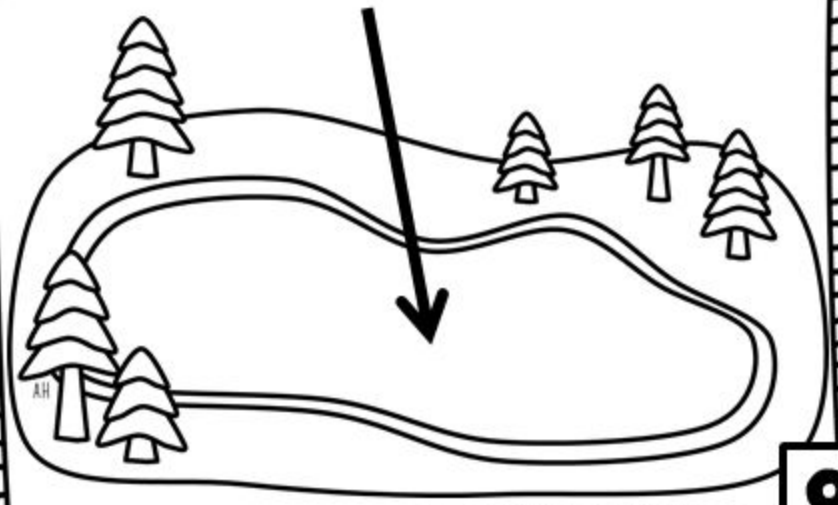

This is a

_____.

A _____ is large body of freshwater that is surrounded by land.

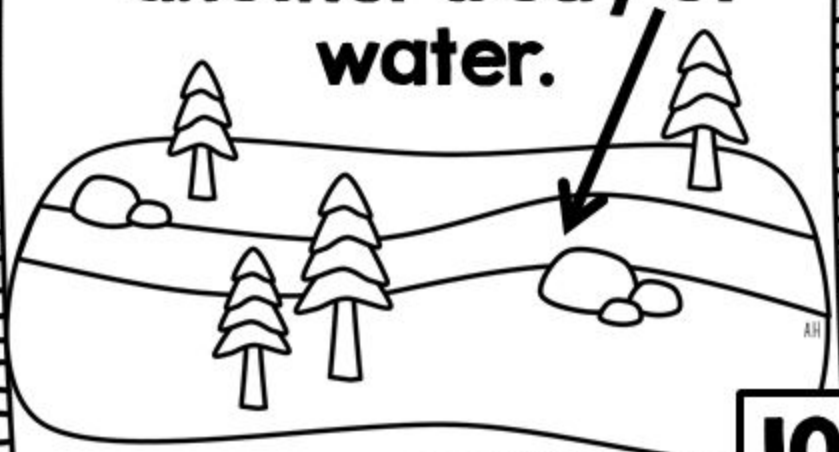

This is a

_____.

A _____ is a large stream of freshwater that runs through land to another body of water.

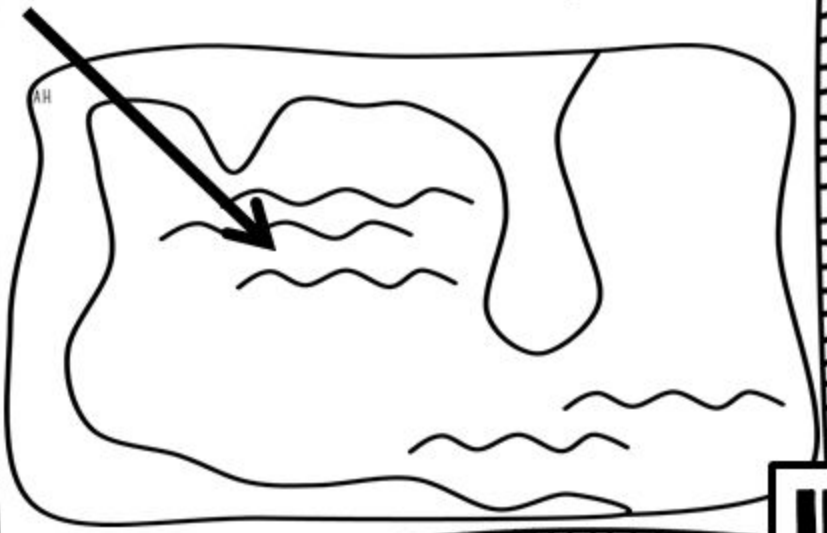

This is a

_____.

A _____ is part of the ocean that is almost surrounded by land.

Without TEKS

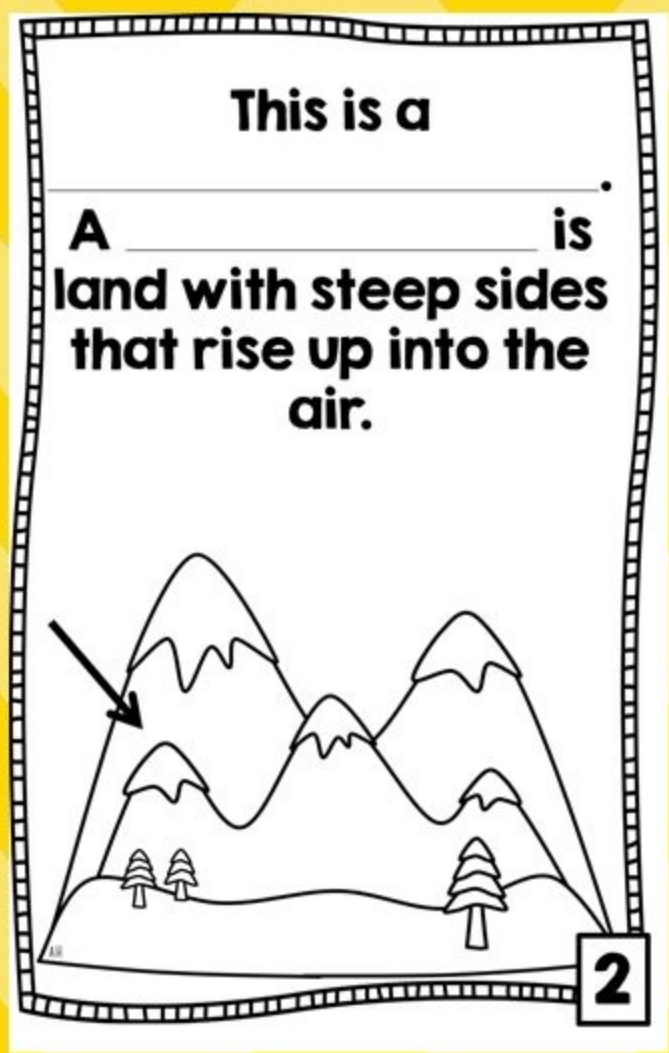

My Landforms Book

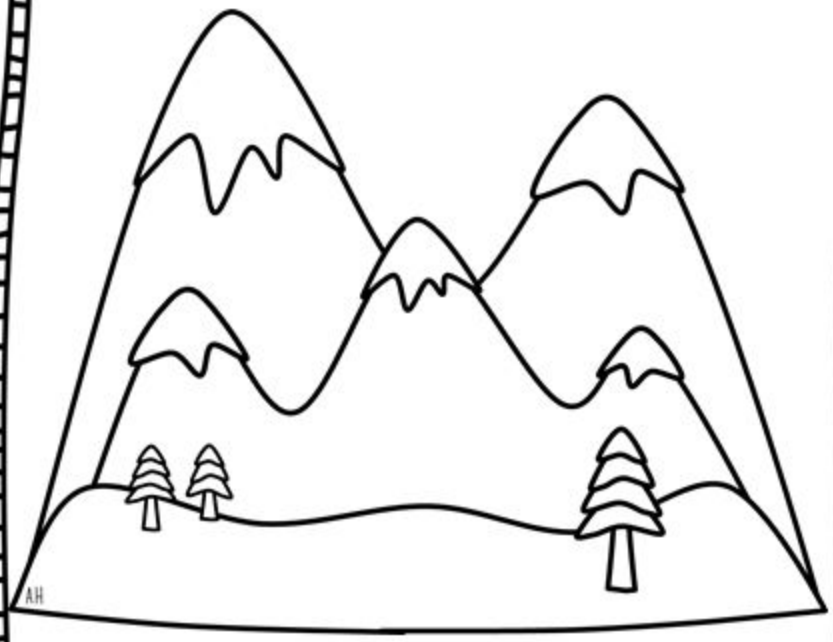

By: _____

1

My Landforms Book

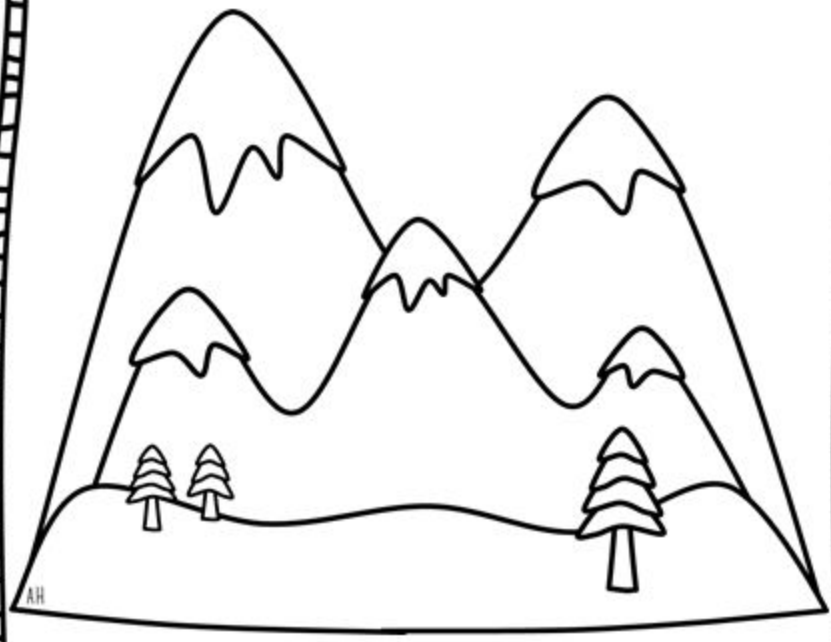

By: _____

1

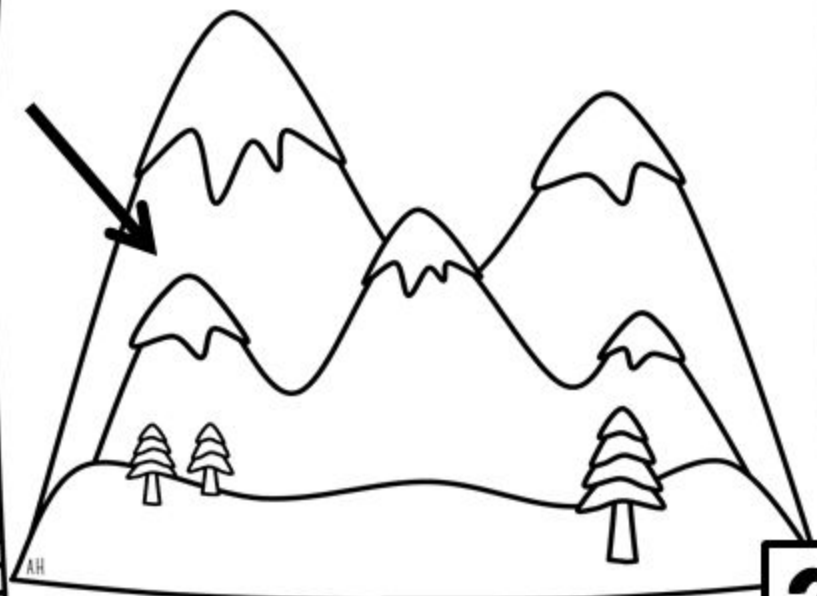

This is a

_____.

A _____ is land with steep sides that rise up into the air.

2

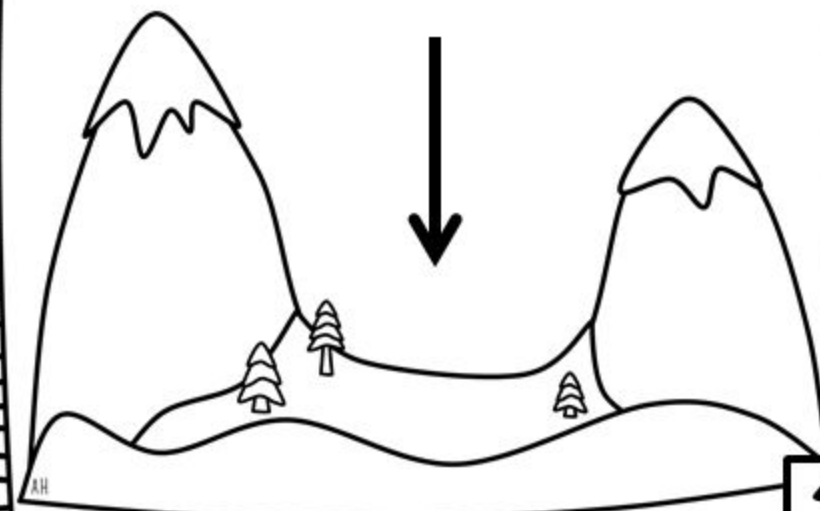

This is a

_____.

A _____ is low land between two mountains or hills.

3

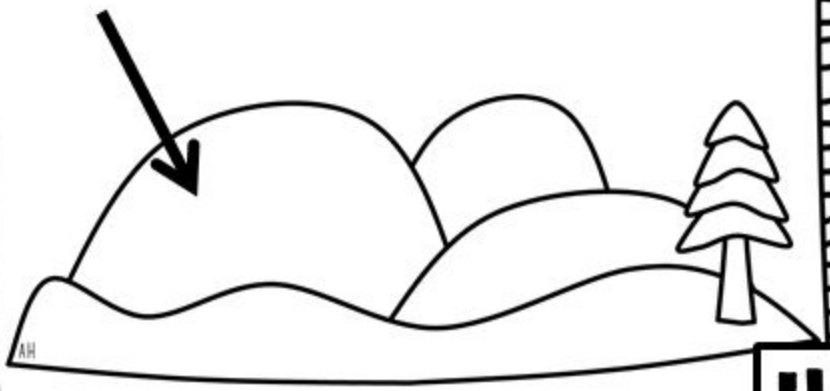

This is a

_____.

A _____ is a small area of land that is higher than the land around it.

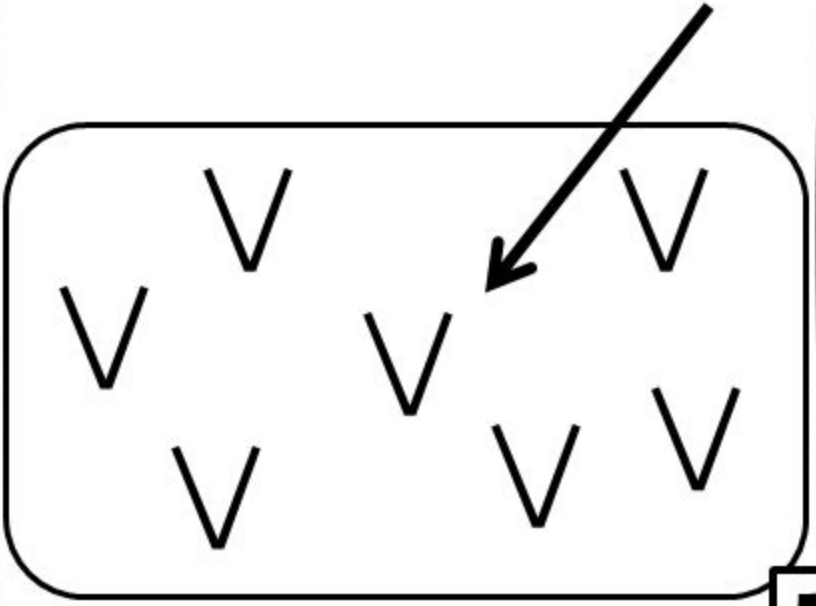

This is a

_____.

A _____ is a large area of flat, grassy land.

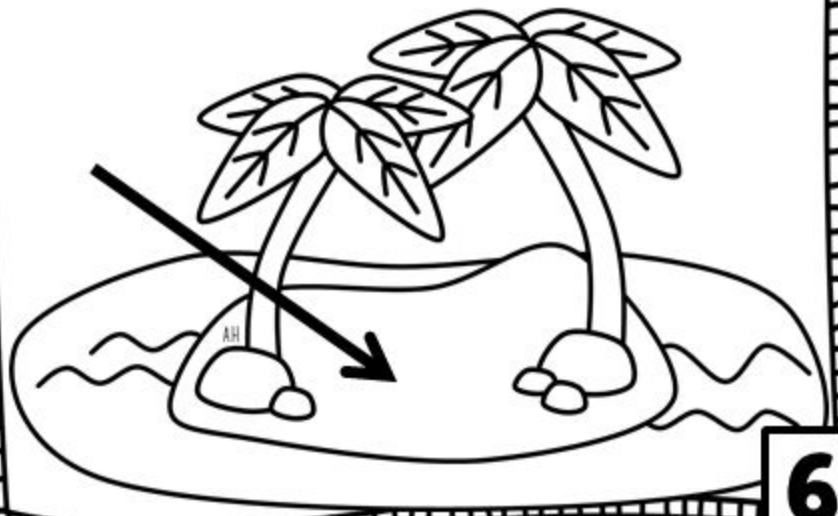

This is an

_____.

An _____ is an area of land that is completely surrounded by water.

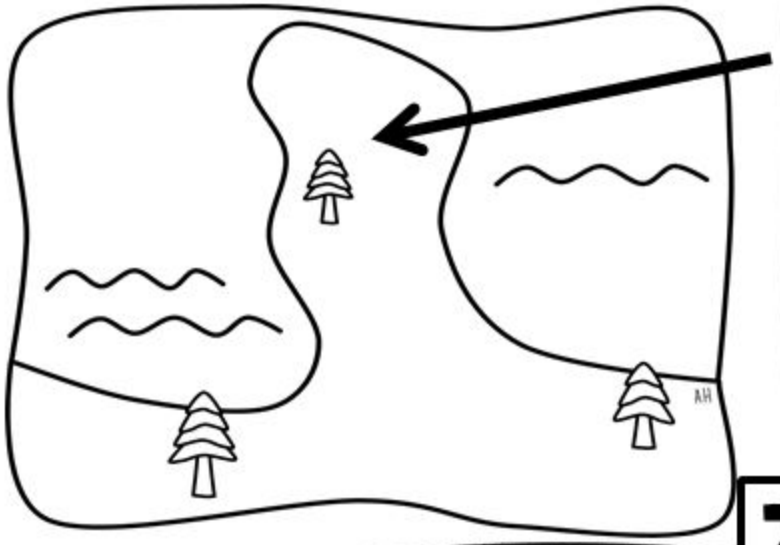

This is a

_____.

A _____ is an area of land that is surrounded by water on three sides.

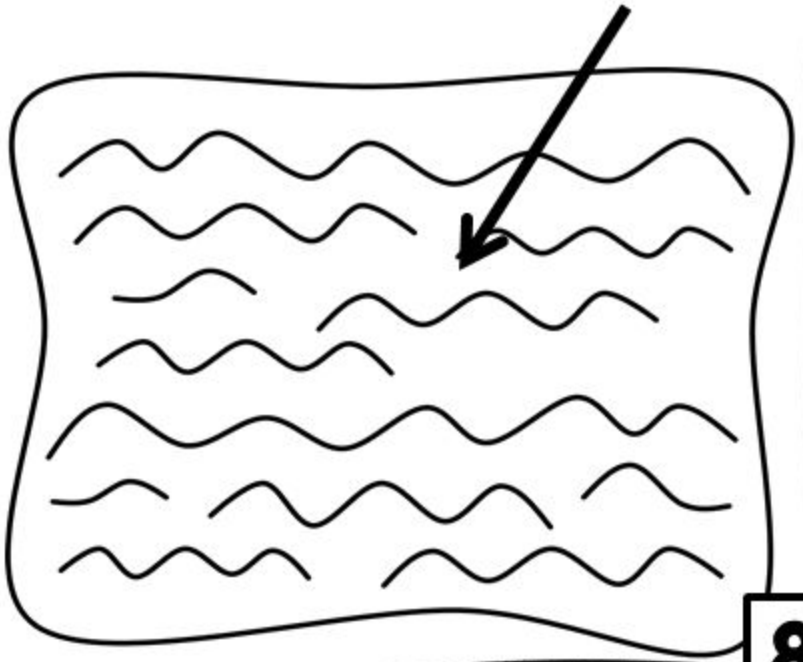

This is an

_____.

An _____ is a large body of salt water.

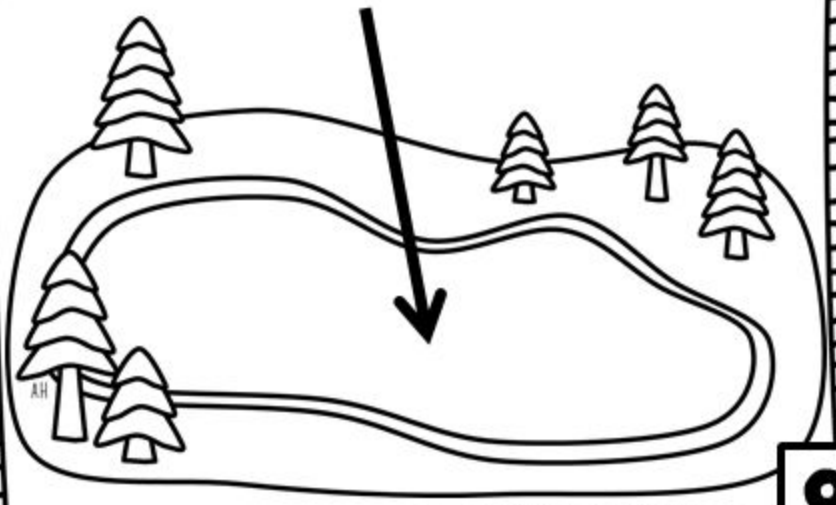

This is a

_____.

A _____ is large body of freshwater that is surrounded by land.

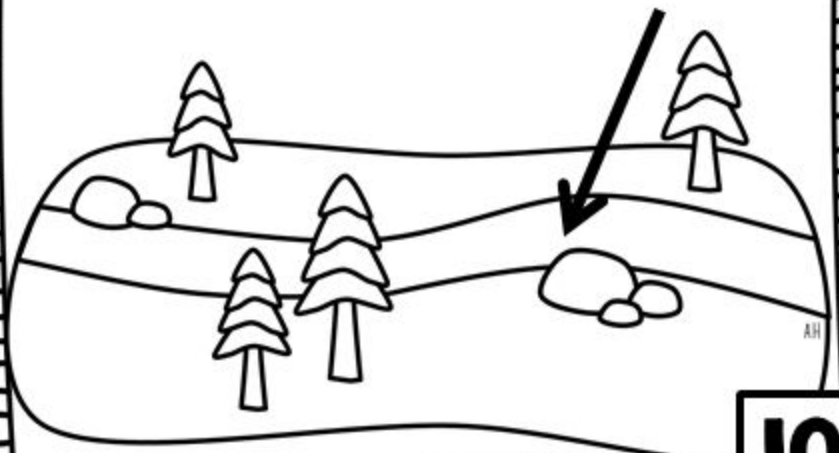

This is a

_____.

A _____ is a large stream of freshwater that runs through land to another body of water.

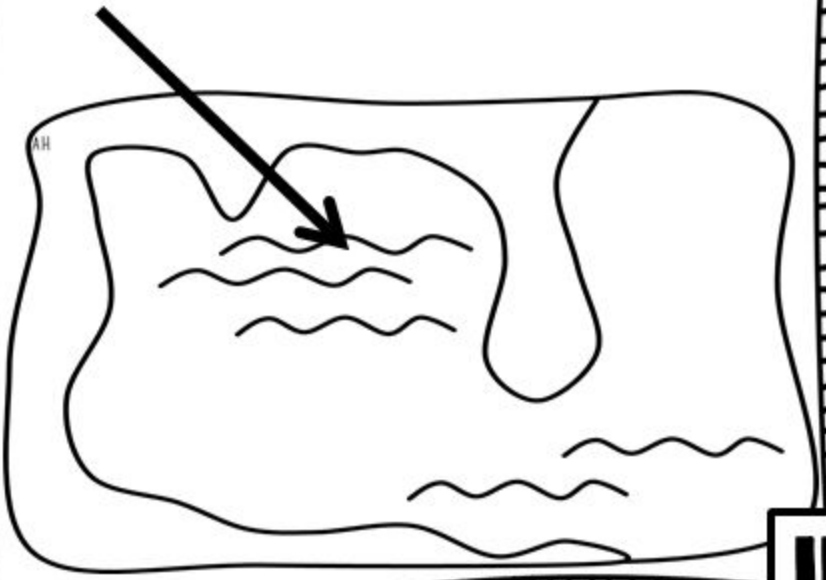

This is a

_____.

A _____ is part of the ocean that is almost surrounded by land.