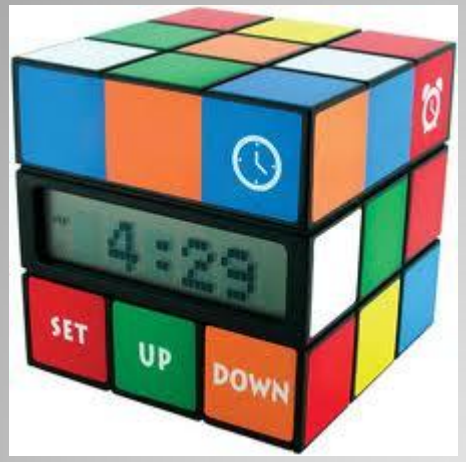

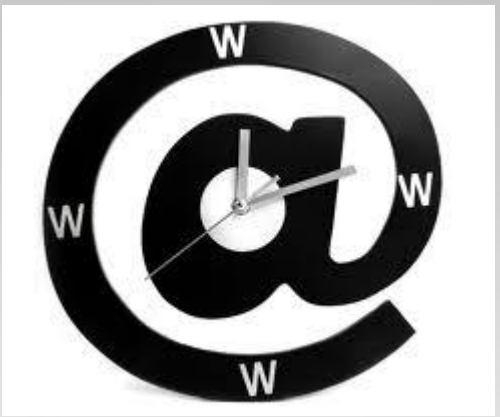

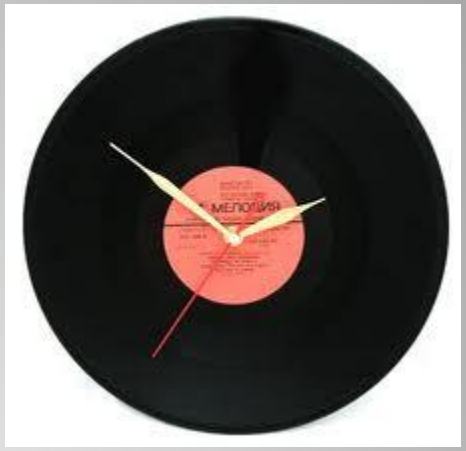

T I M E

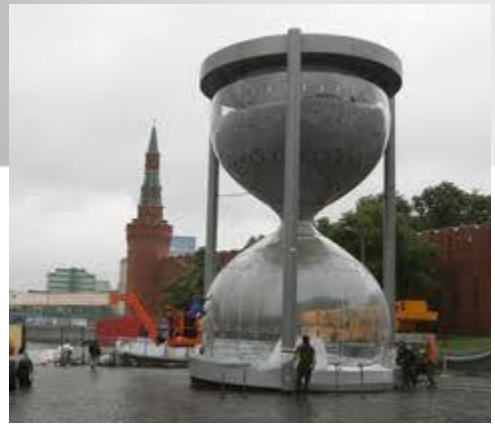

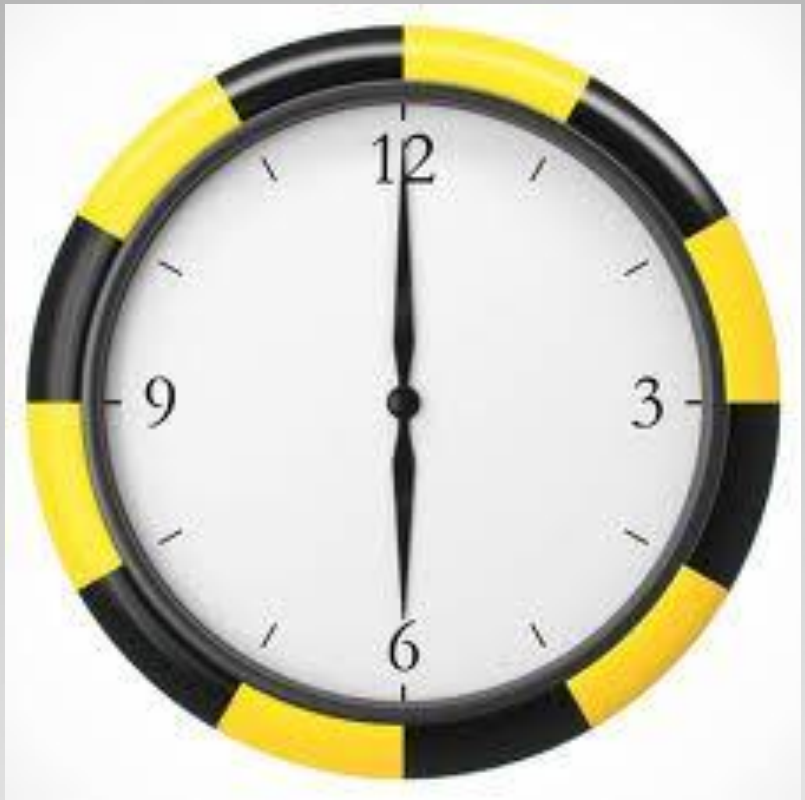

What time is it now?

It’s 6 o’clock

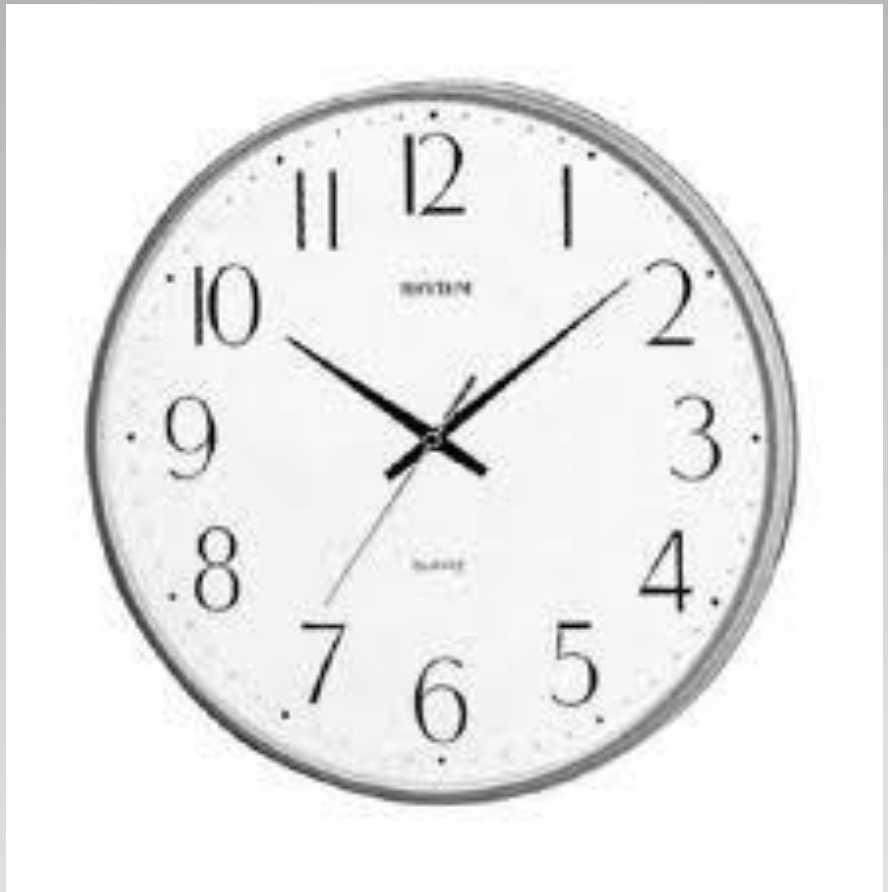

What time is it now?

It’s 9 (minutes) past 10

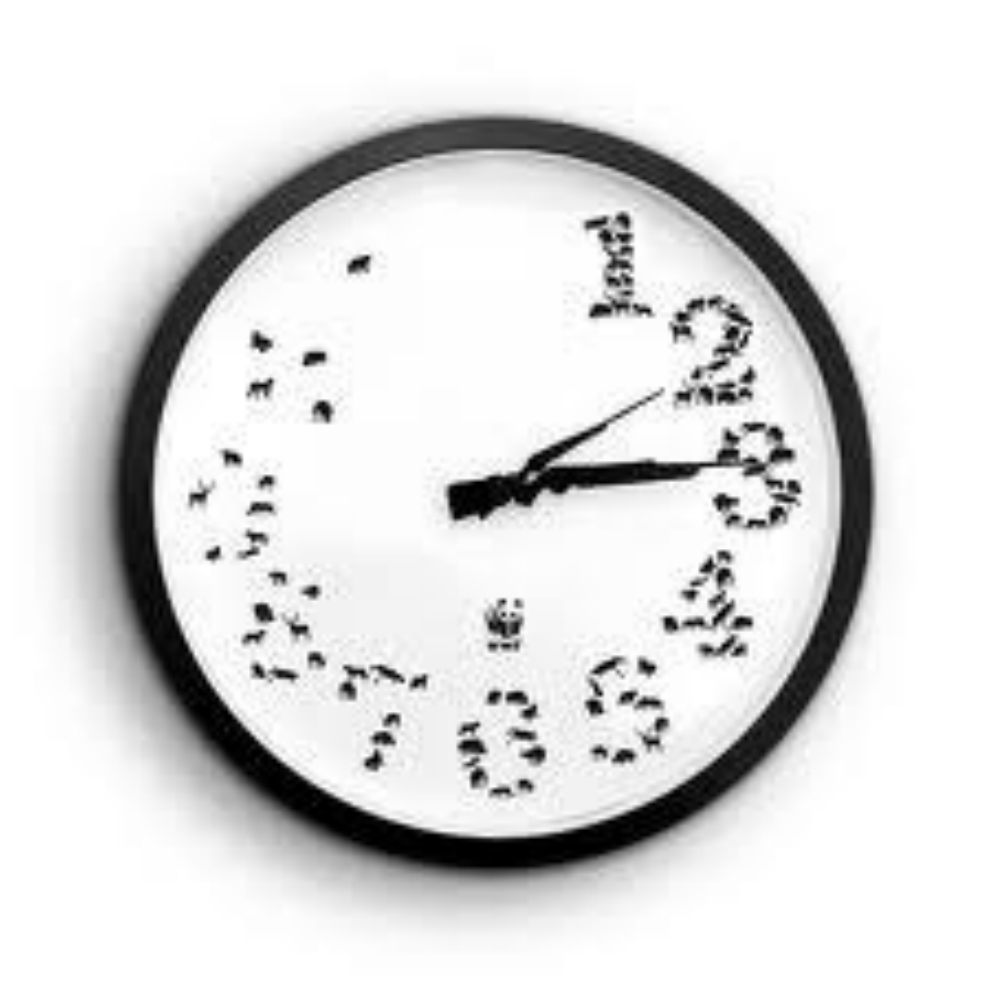

What time is it now? It’s…

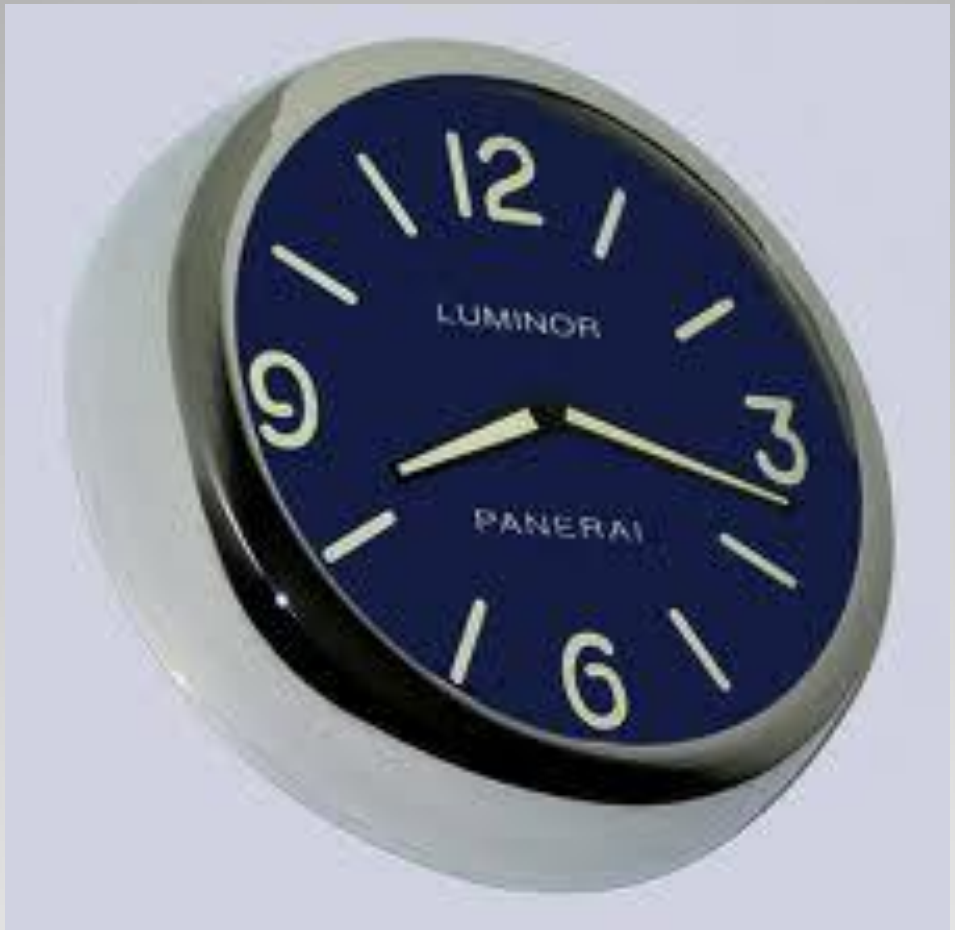

What time is it now? It’s…

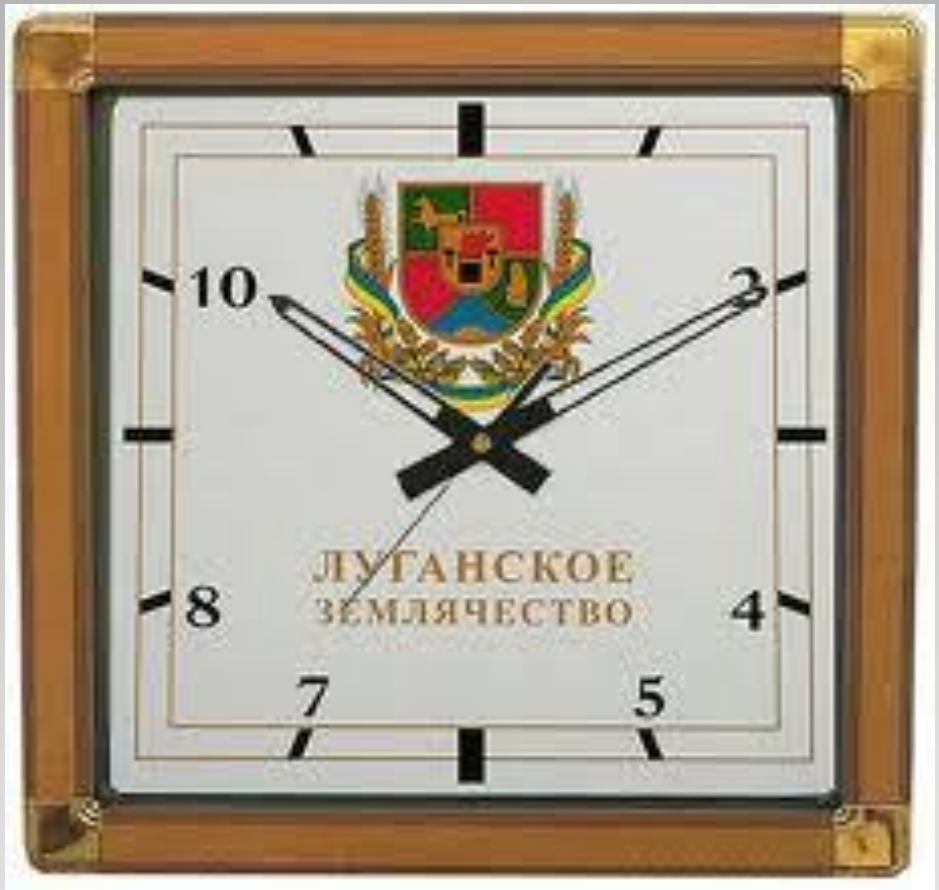

What time is it now? It’s …

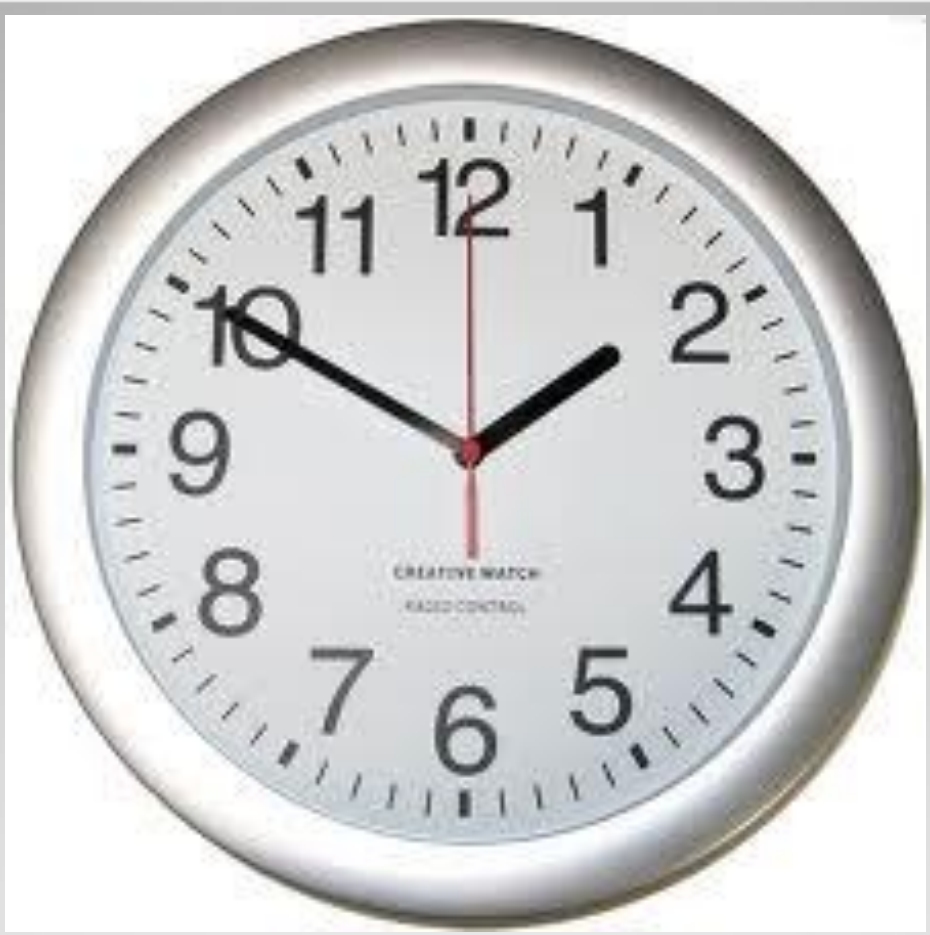

What time is it now?

It’s 10 (minutes) to 2

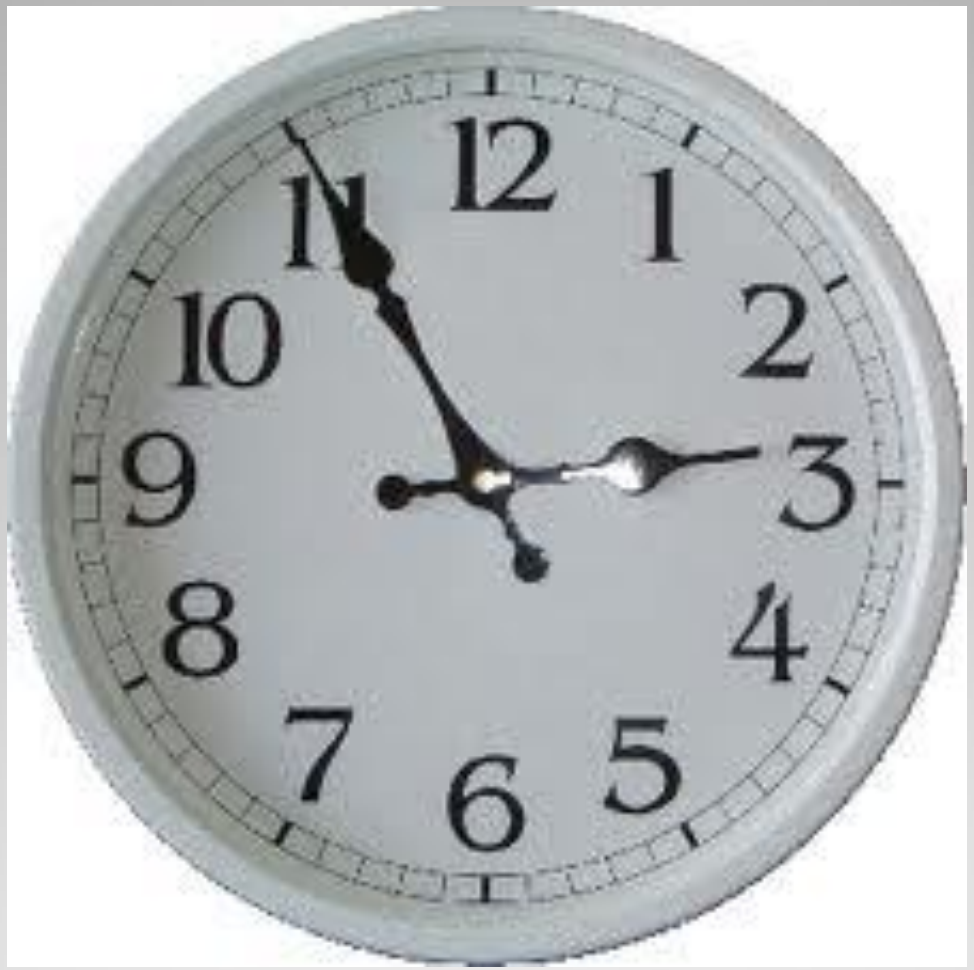

What time is it now? It's…

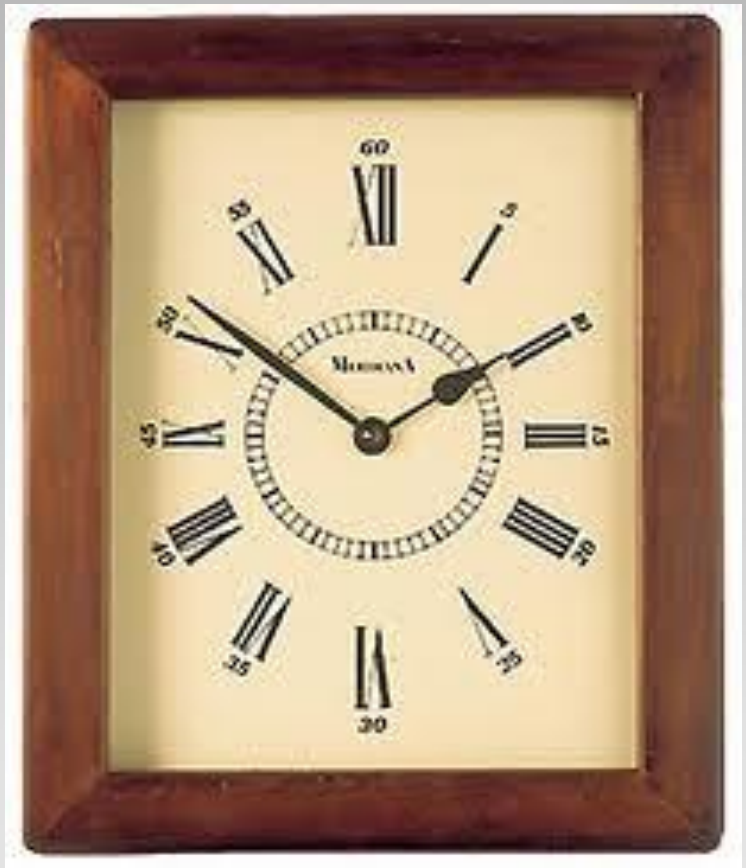

What time is it now? It’s…

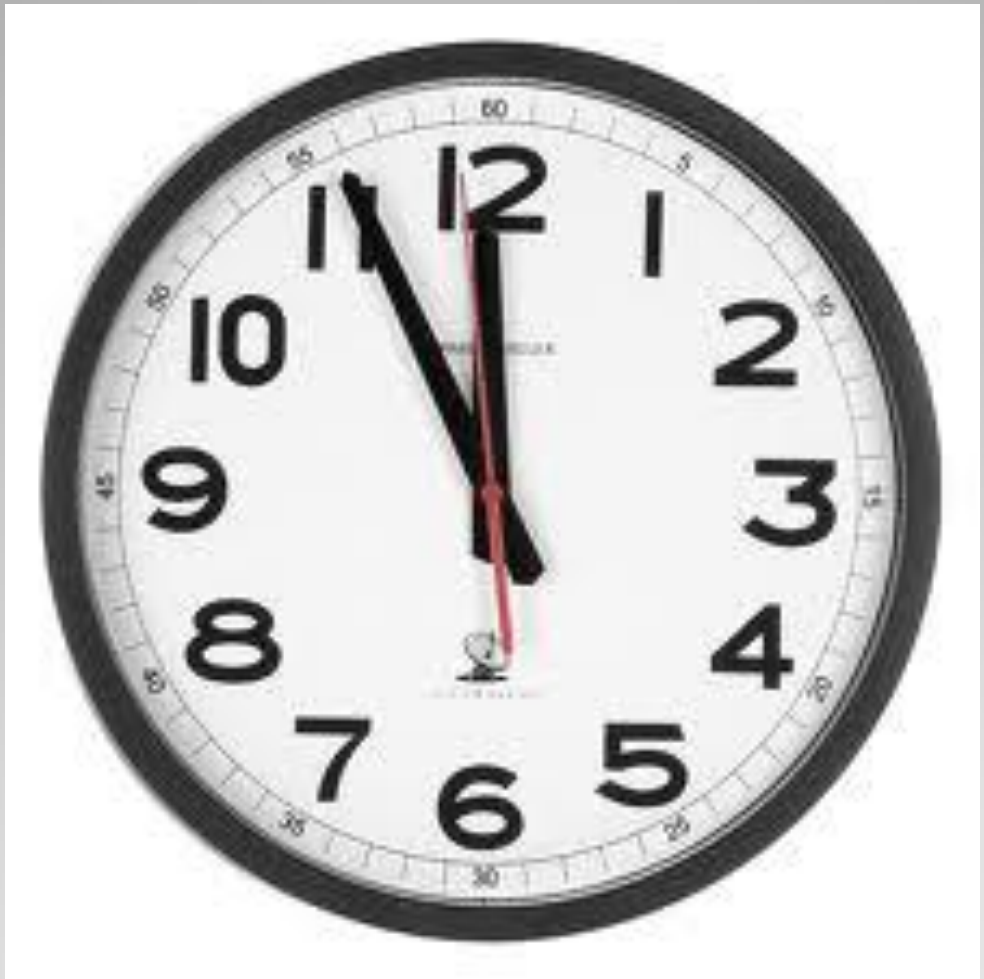

What time is it now? It’s…

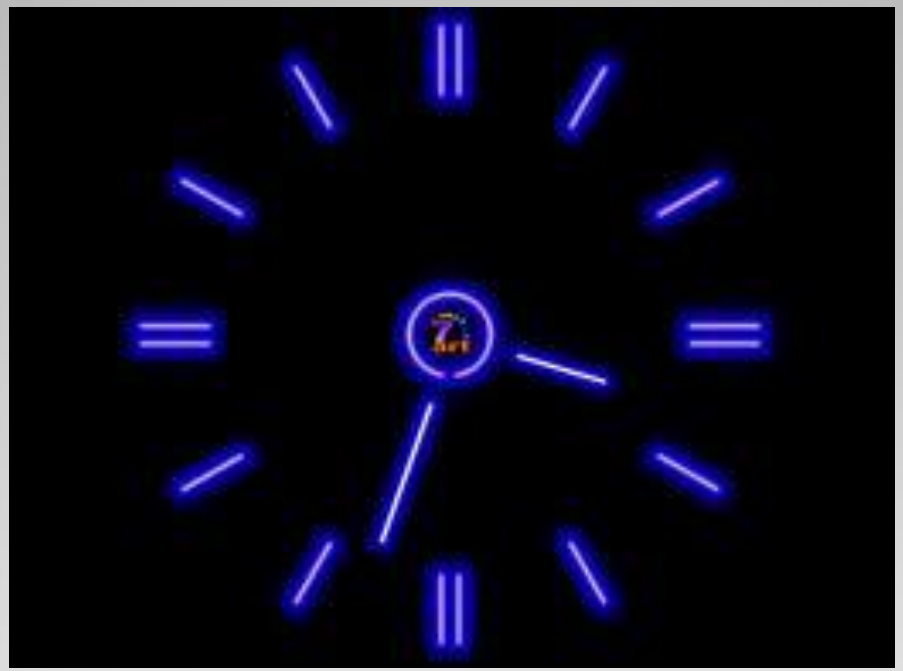

What time is it now? It’s…

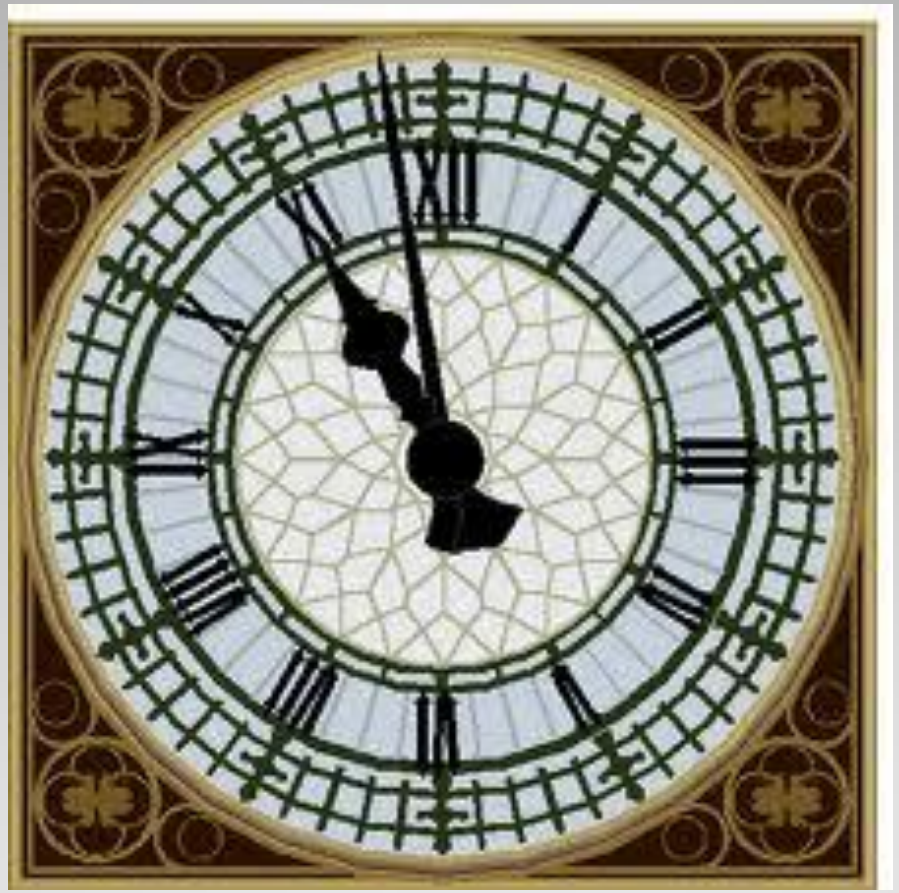

What time is it now? It’s…

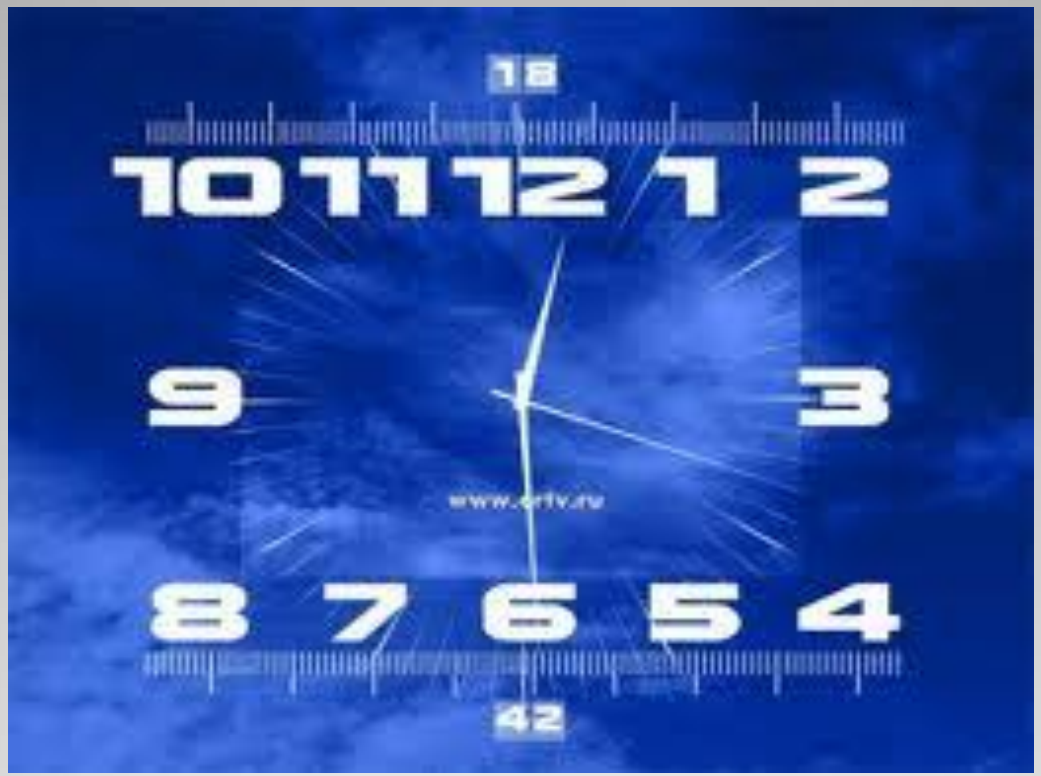

What time is it now?

It’s half past 12