Числа 1, 2, 3

Автор: Чевычалова Наталия Юрьевна
учитель начальных классов
МБОУ СОШ №83 г. Воронежа

«Нам не страшен серый волк,
Серый волк — зубами щелк»
Эту песню пели звонко
Три веселых …

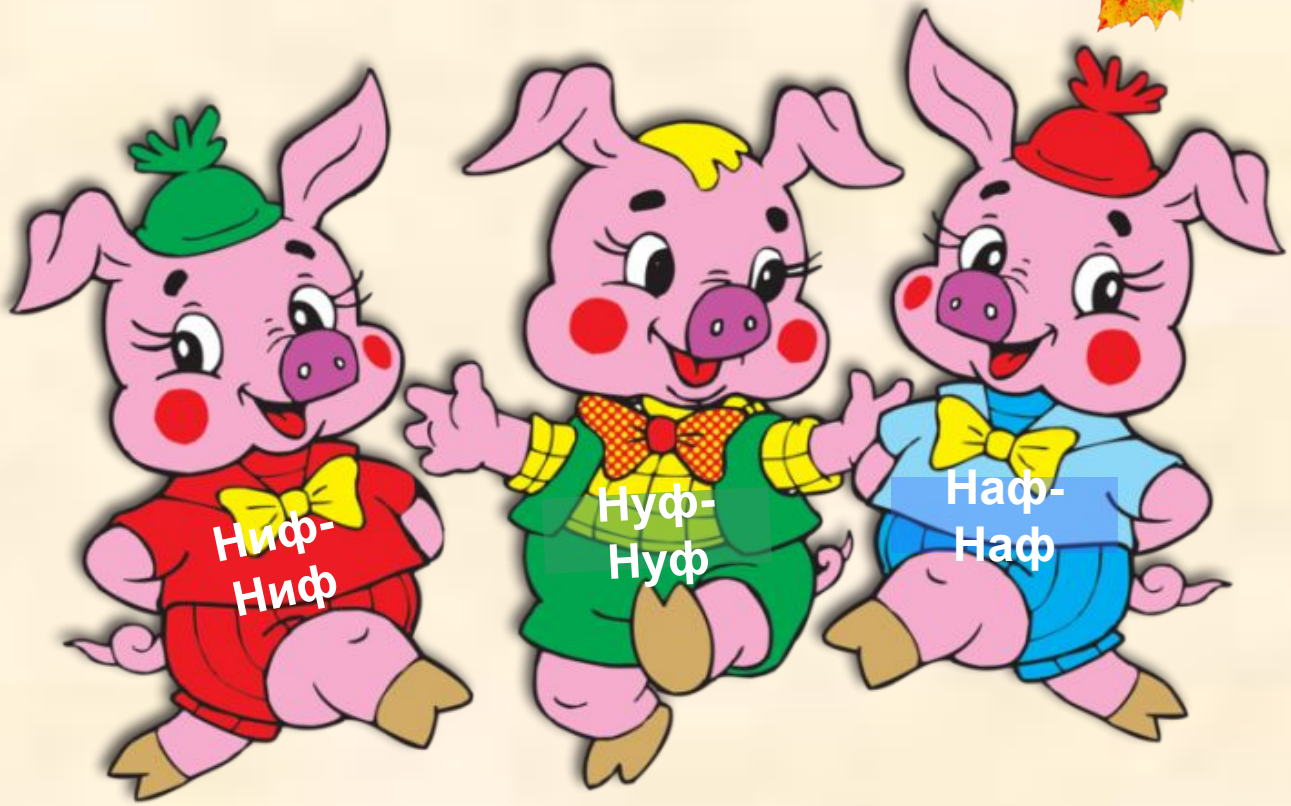

Сколько фигур на каждой «полке» на рисунках поросят?

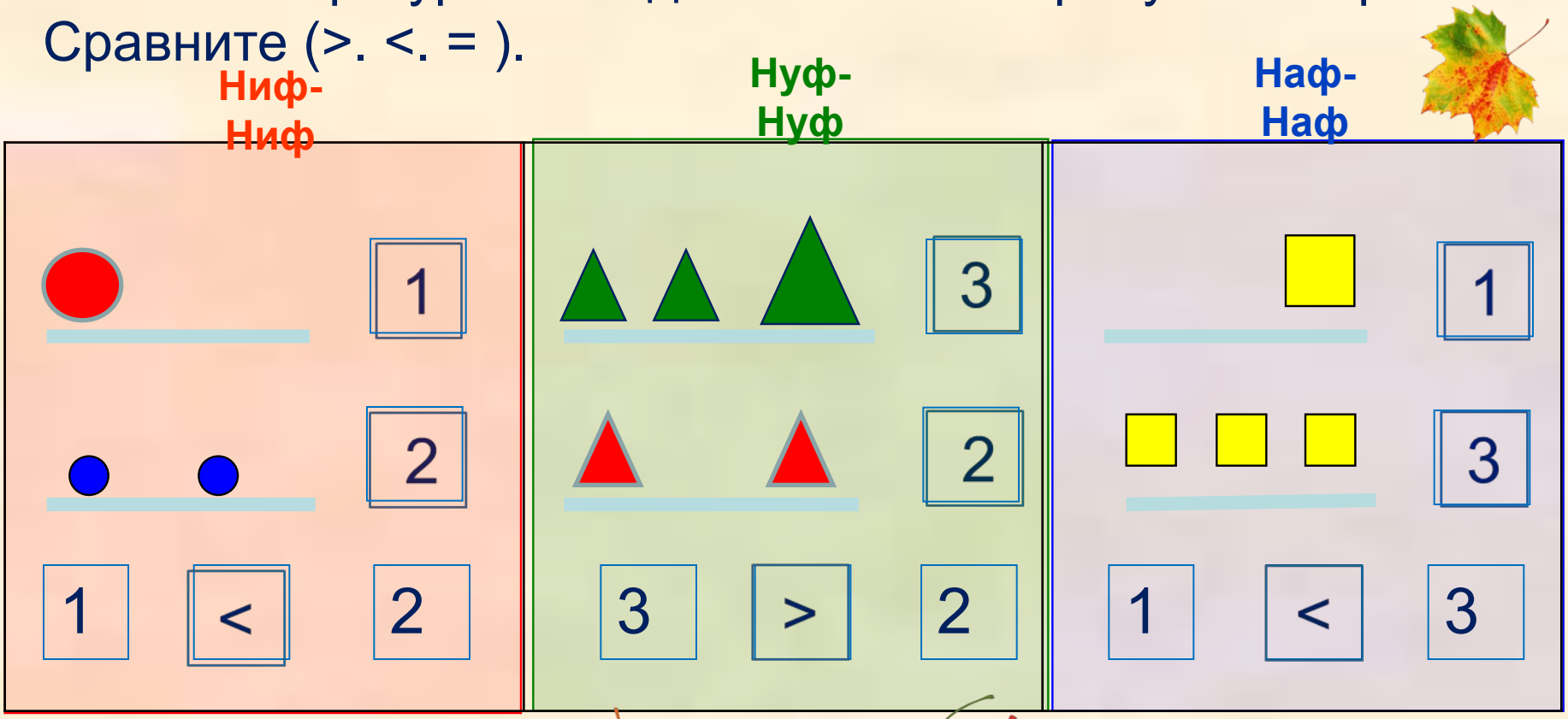

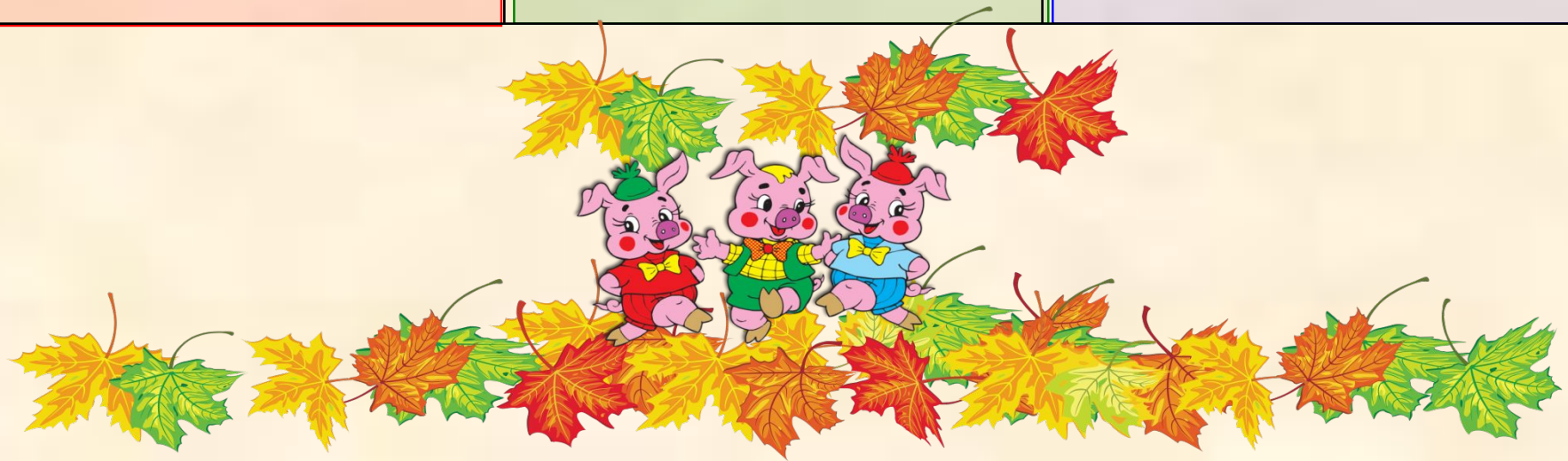

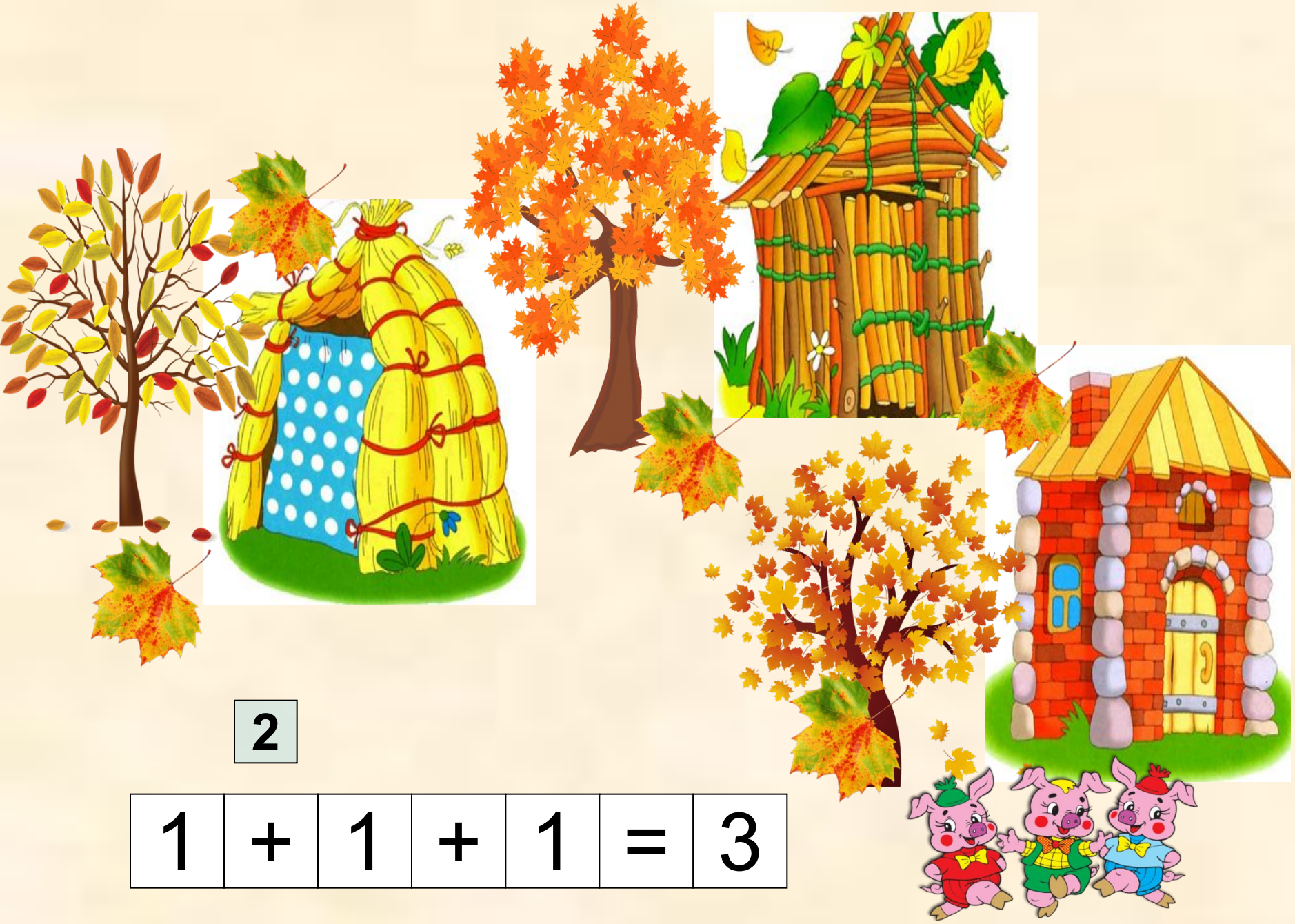

Сравните (>. <. =).

2

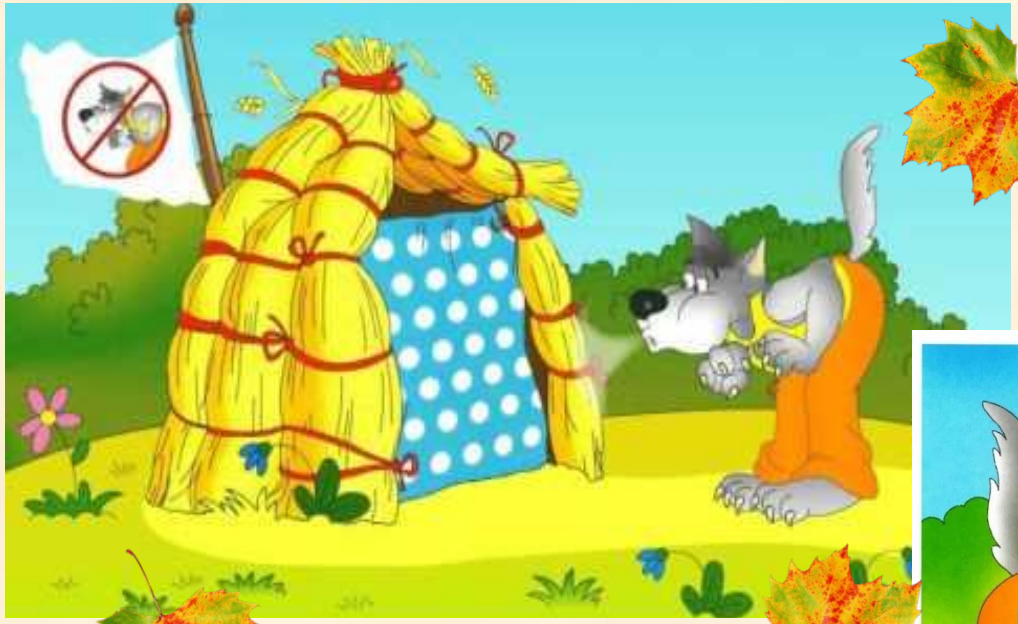

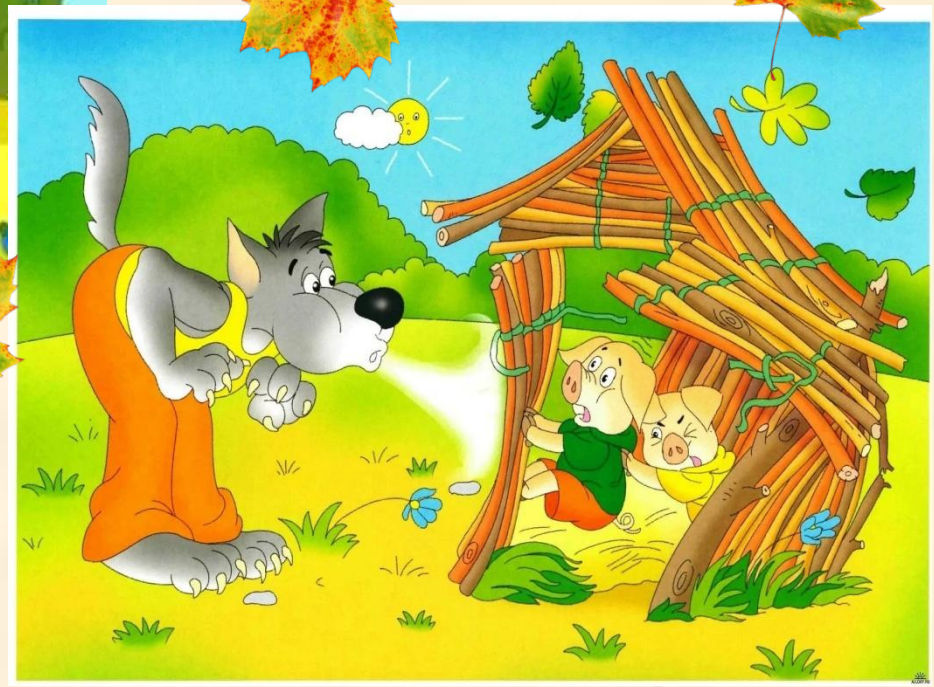

1	+	1	+	1	=	3

2

3	–	1	–	1	=	1

3	-	2	=	1

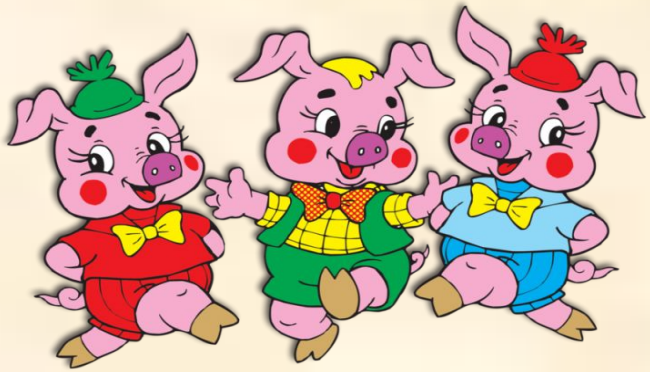

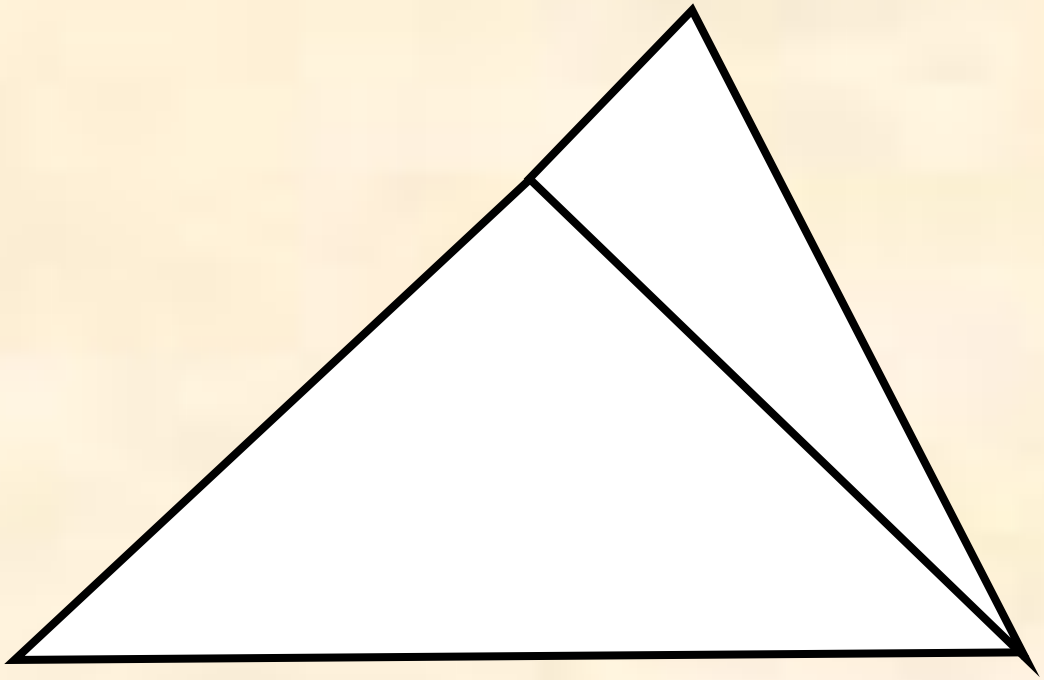

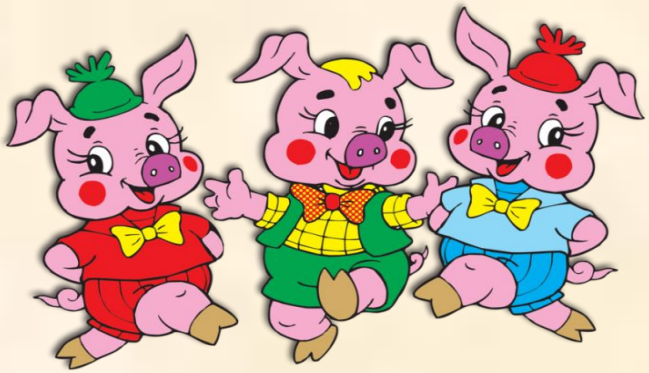

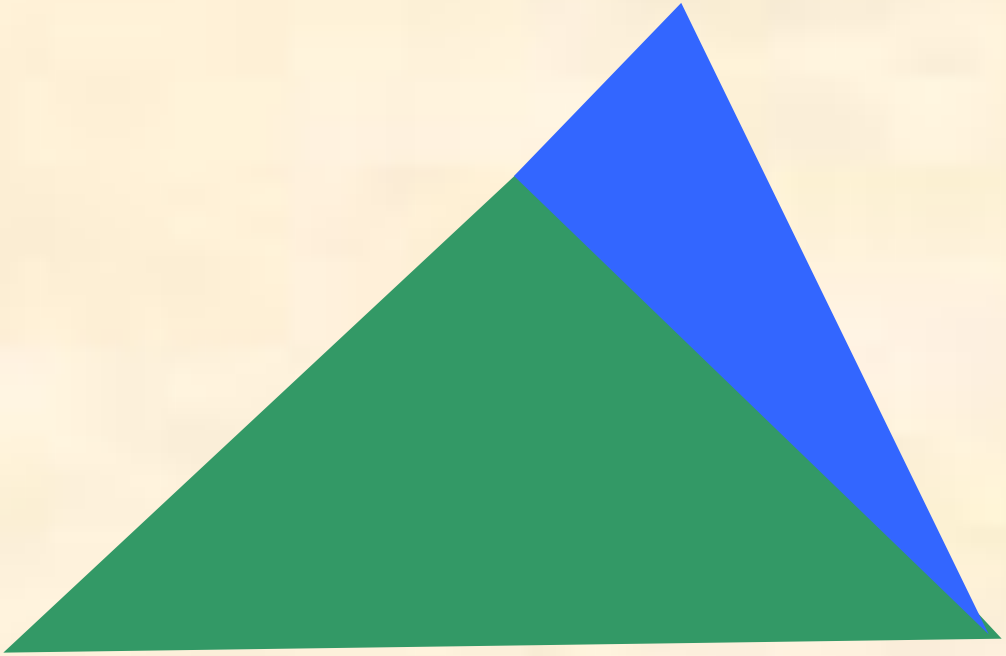

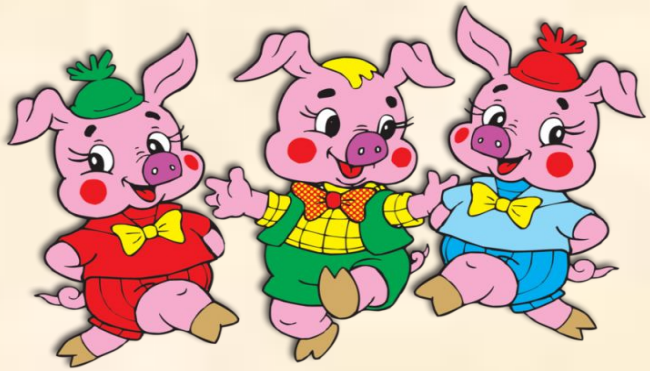

1 2 3 4 5 6 7 8 9 10

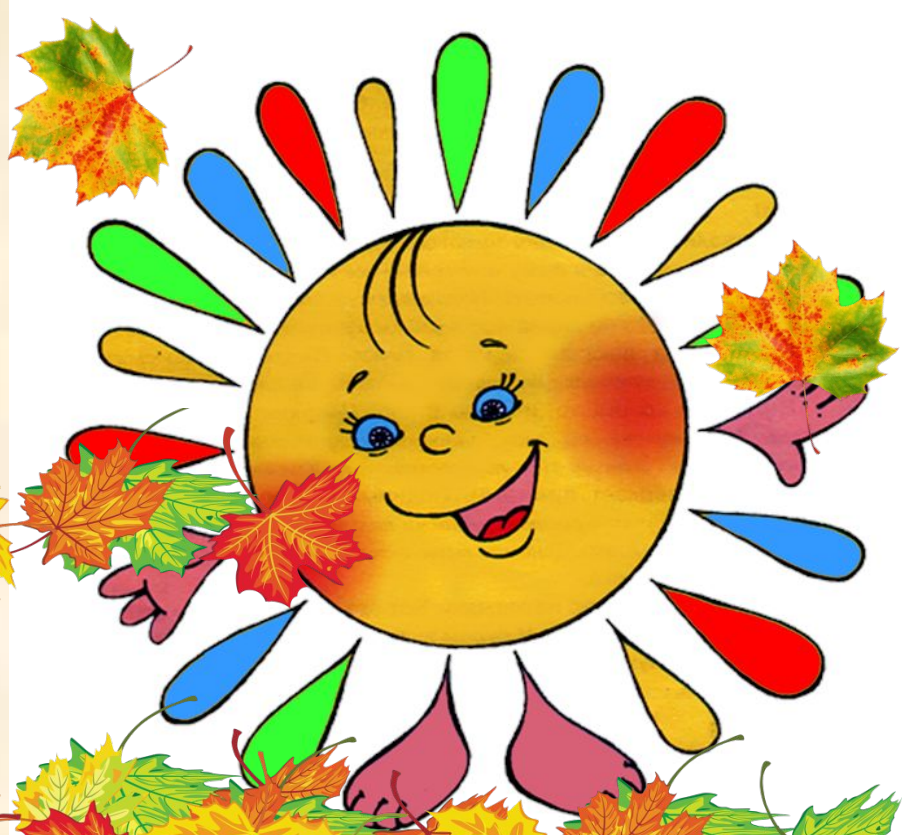

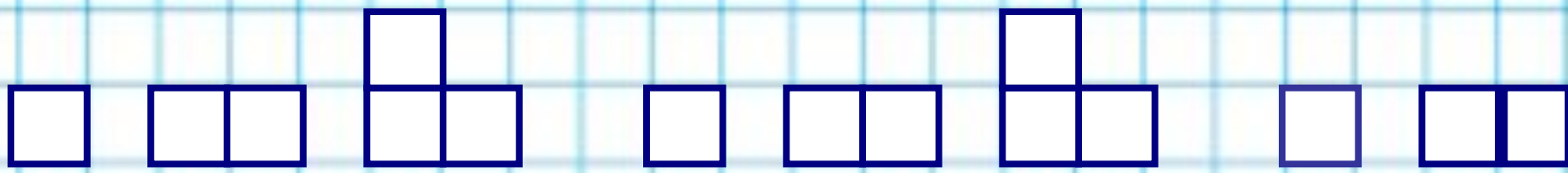

1 2 3 1 2 3 1 2

1 2 2 3 3 3 1 2 2 3 3 3 1 2 2 3 3 3 1 2 2

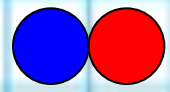

1 + 1 = 2

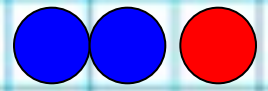

2 + $\boxed{1}$ = 3

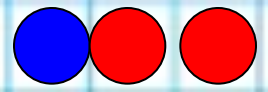

1 + $\boxed{2}$ = 3

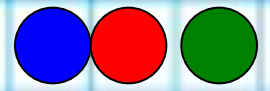

1 + $\boxed{1}$ + $\boxed{1}$ = 3

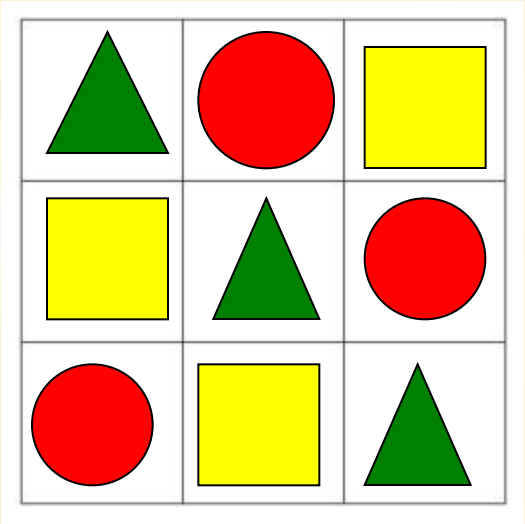

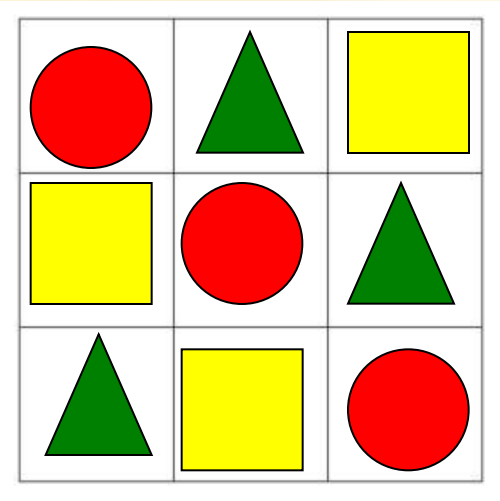

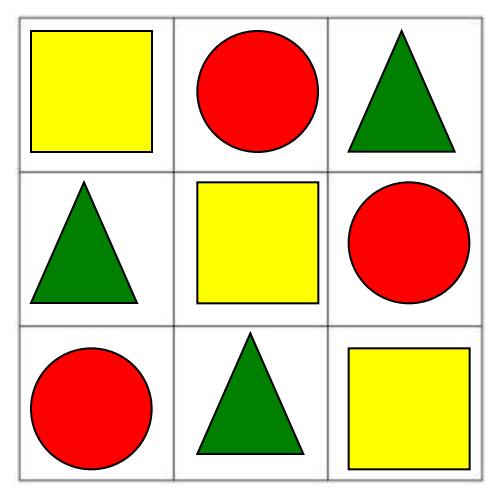

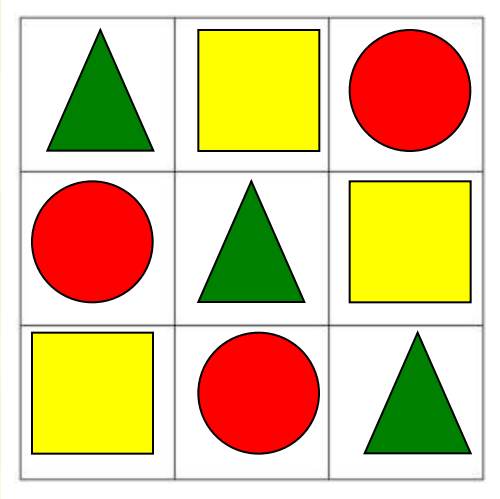

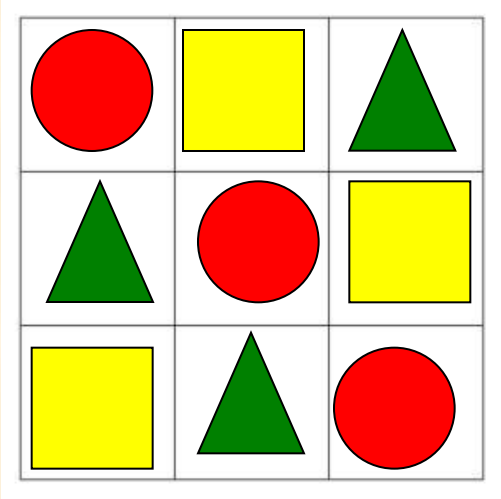

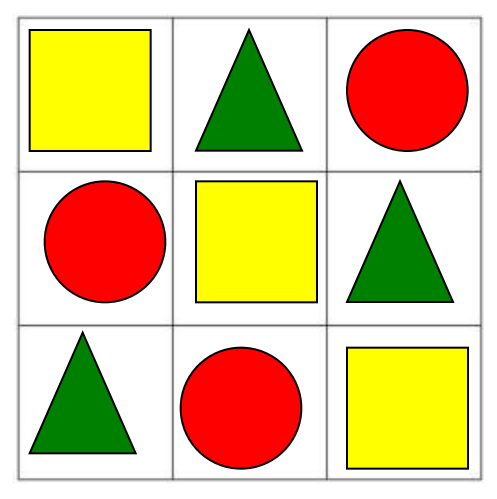

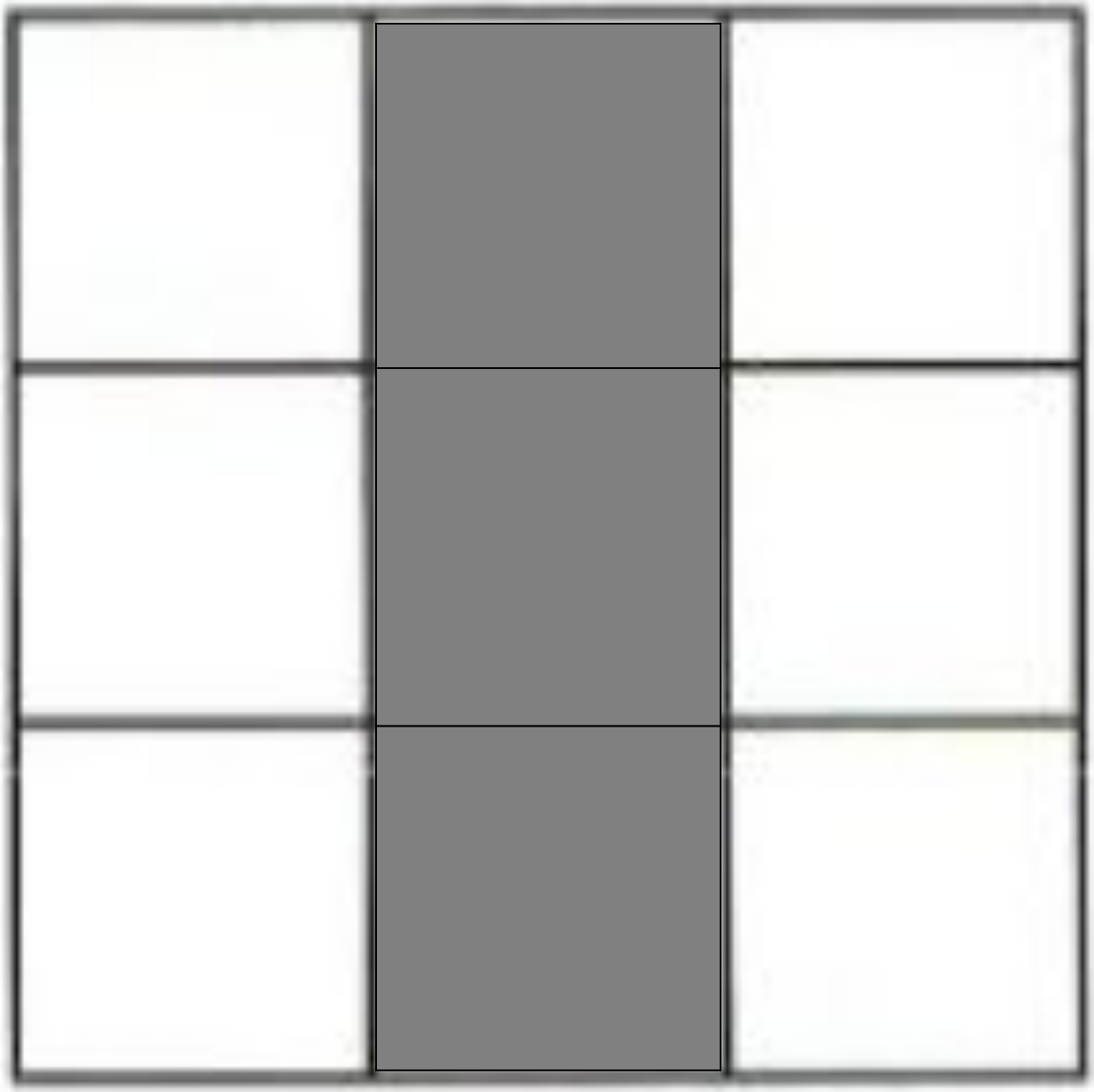

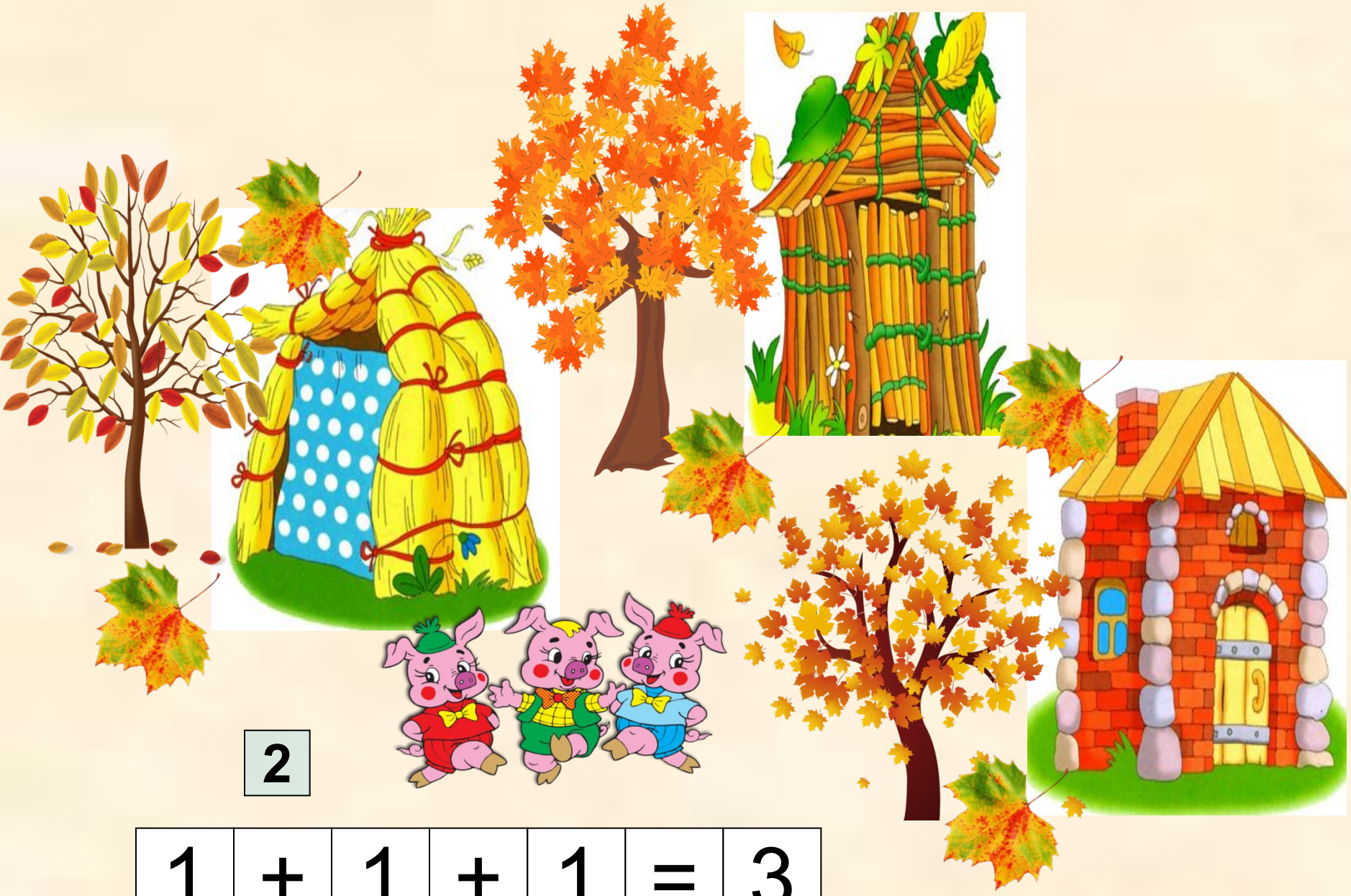

2

1	+	1	+	1	=	3

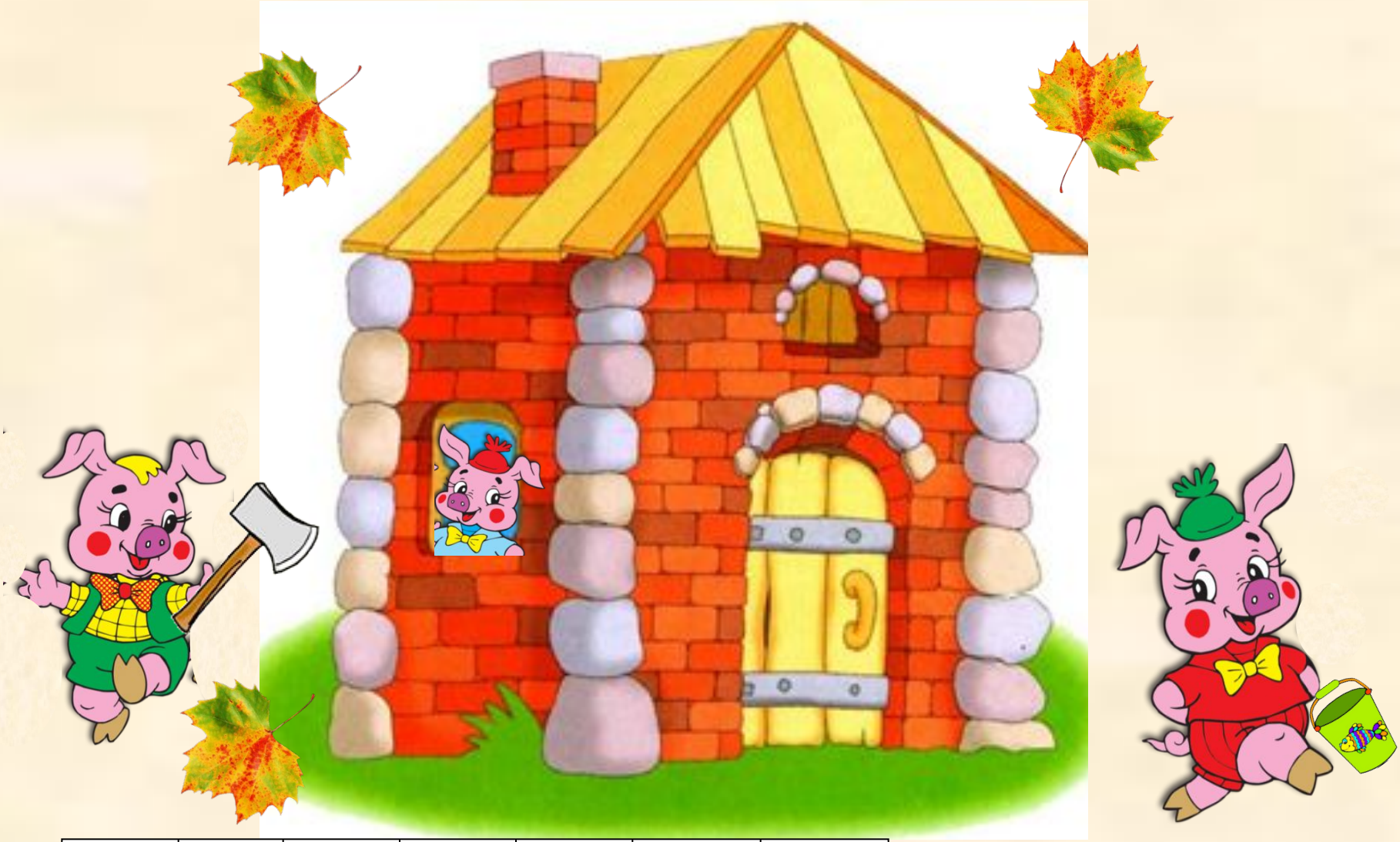

3	–	1	–	1	=	1

3	-	2	=	1

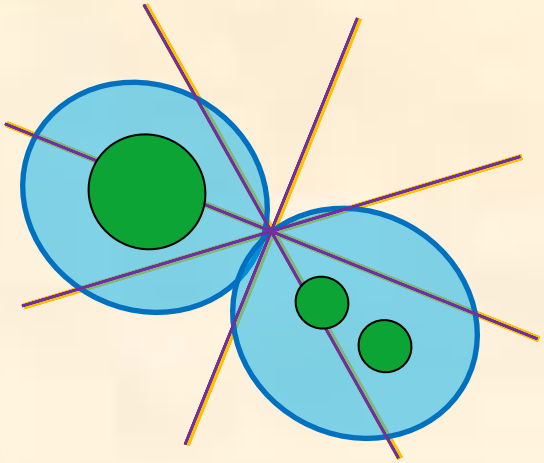

Сколько фигур на рисунке Ниф-Нифа?

На рисунке Наф-Нафа?

На какие фигуры их можно разбить?

3

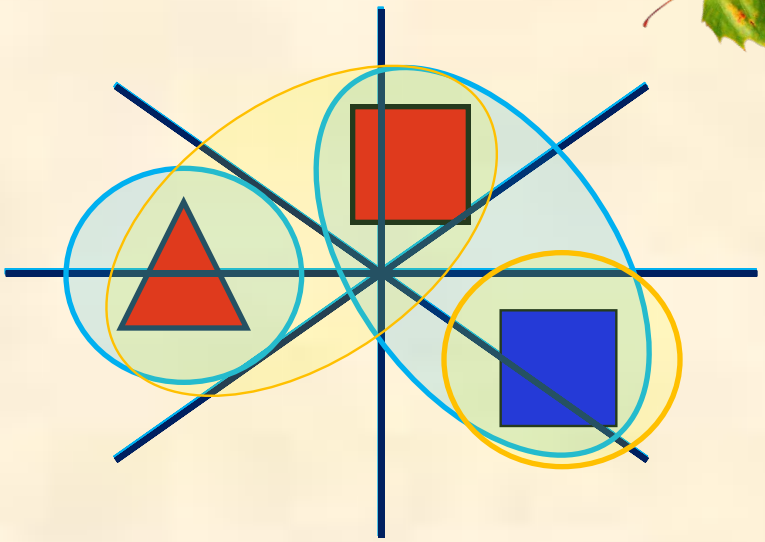

ПО РАЗМЕРУ

1 2

ПО ФОРМЕ

3

ПО ЦВЕТУ

1 2

2 1

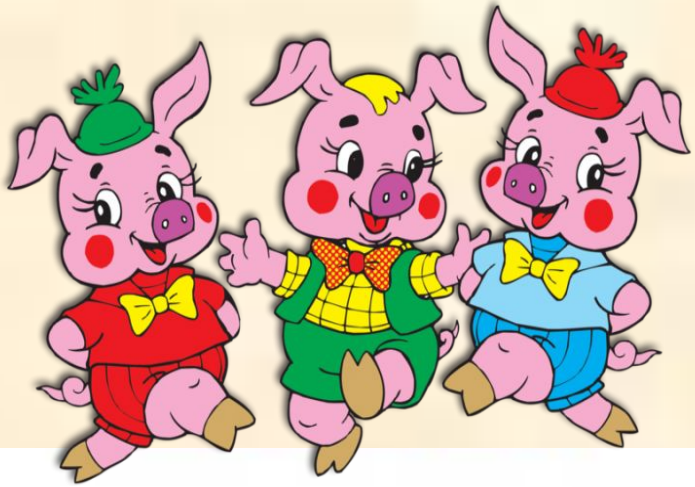

Нарисуй квадратов меньше, чем треугольников, а кругов больше, чем треугольников.

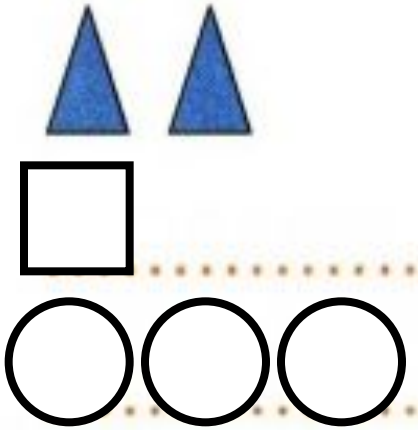

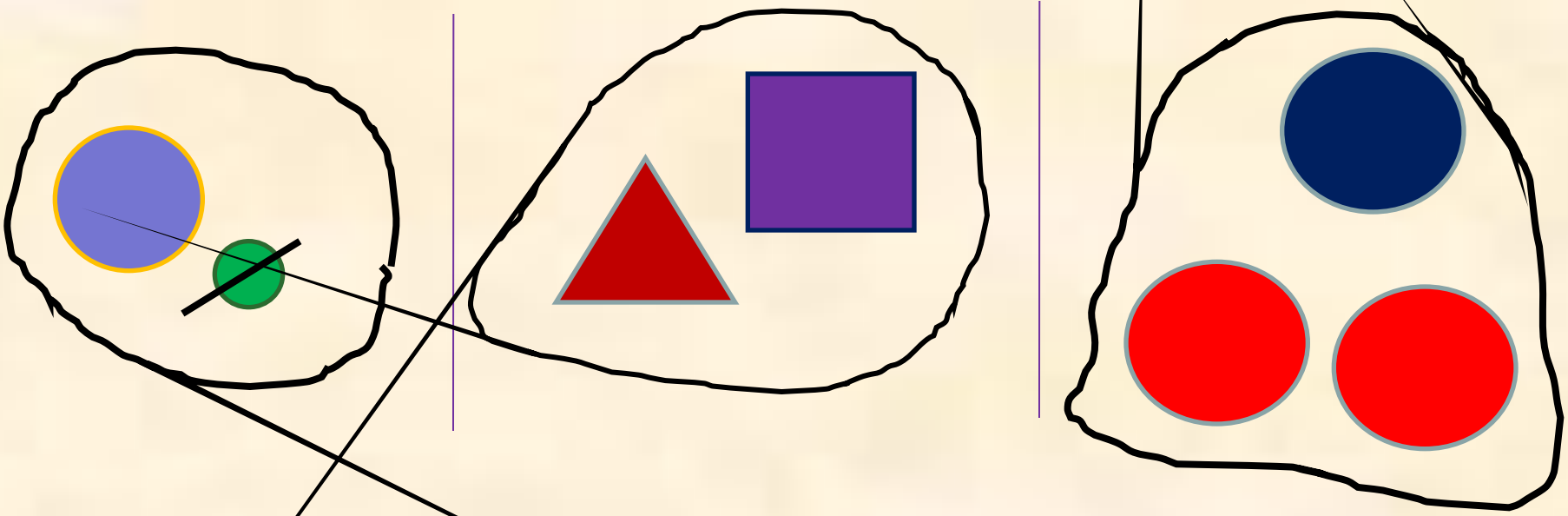

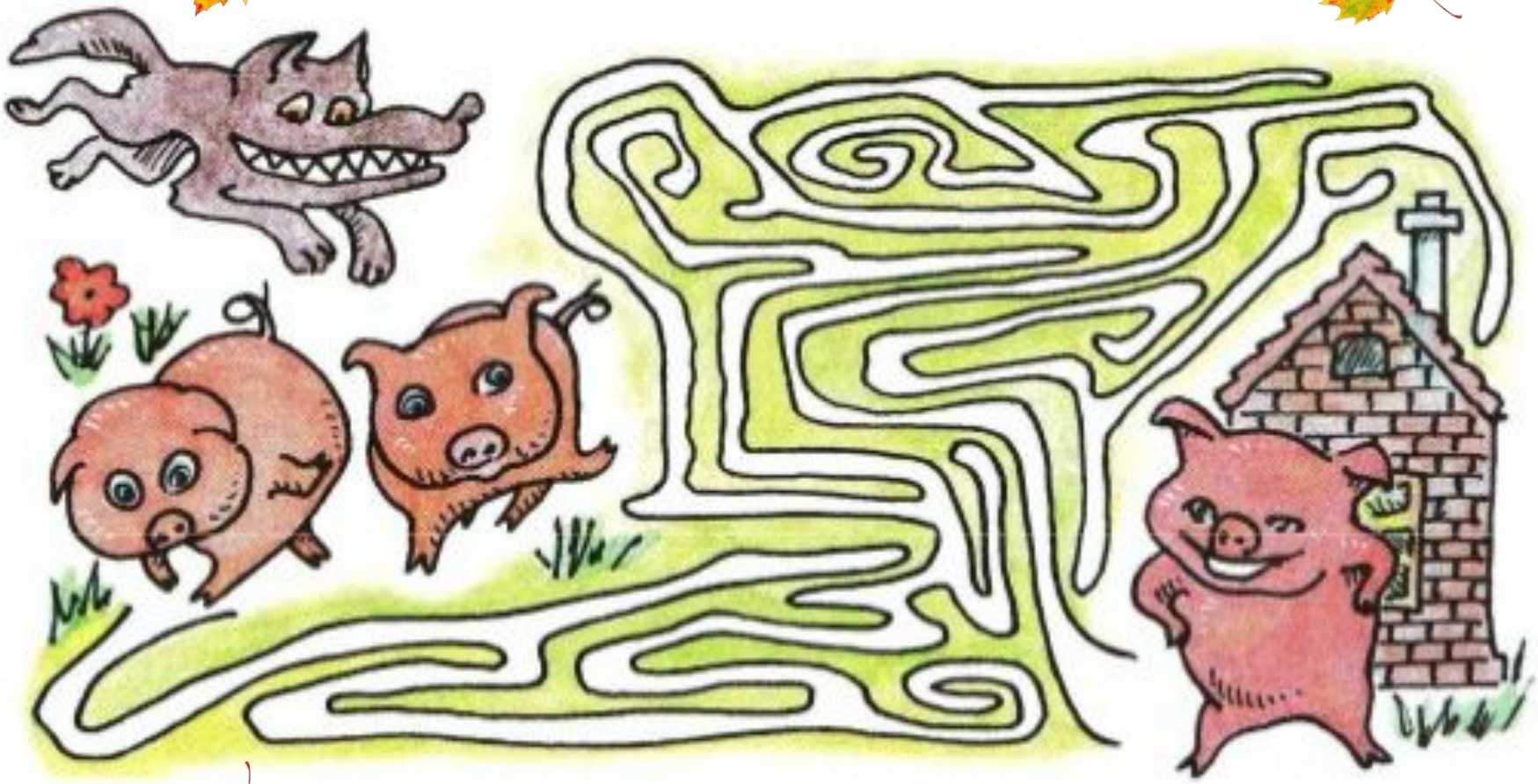

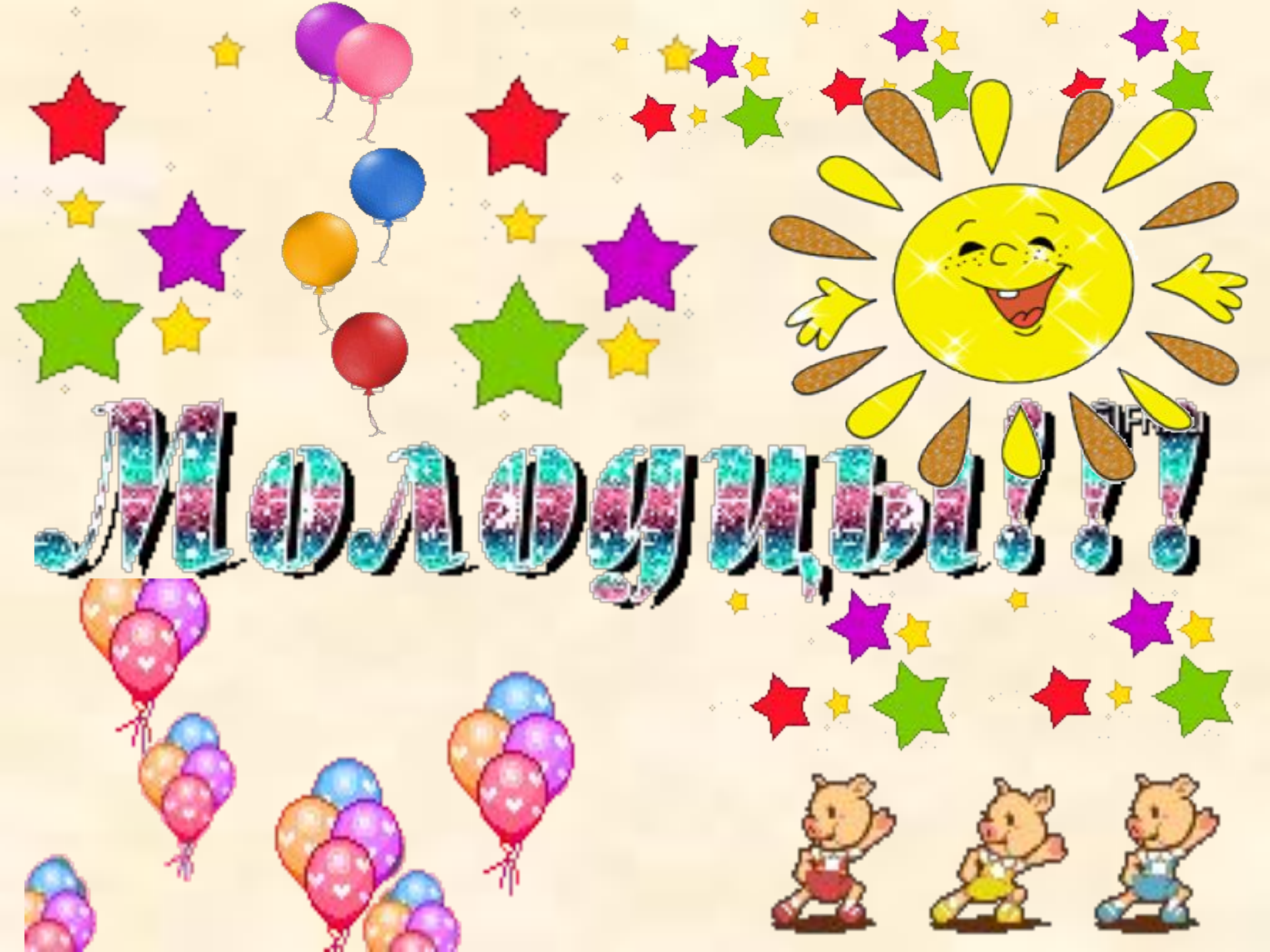

Поросята перепутали свои рисунки и записи. Подбери к каждому рисунку нужное выражение и его значение.

Ниф-Ниф

Нуф-Нуф

Наф-Наф

1 + 2	1 + 1	2 + 1	2 - 1

2	1	3

Молодцы!!!

Источники:

- **Математика**, **1 класс**,
- **Учебник**-тетрадь ,
- **Первое полугодие**, **Гейдман** Б.П., Ивакина Т.В., Мишарина И.Э.,