УМЕНЬШЕНИЕ ЧИСЛА НА НЕСКОЛЬКО ЕДИНИЦ

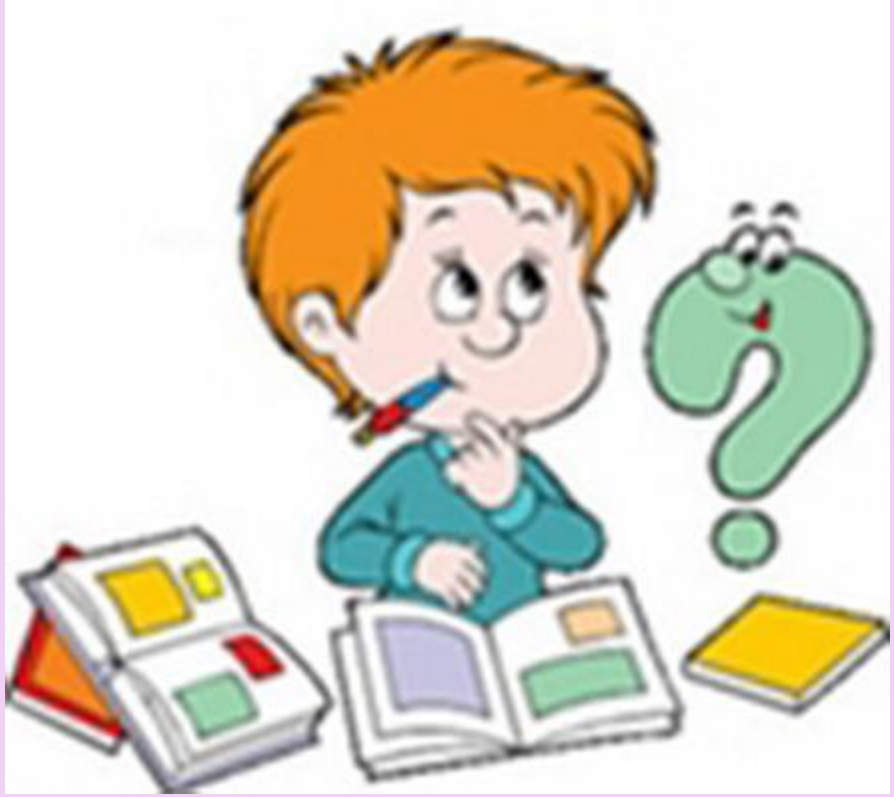

Корабль наш по морю плыл,
К чудо - острову спешил.
Ждали там давно гостей,
Сообразительных детей.

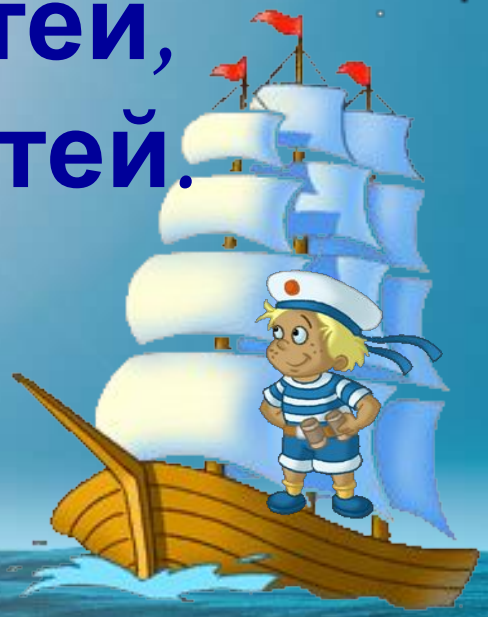

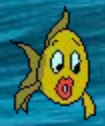

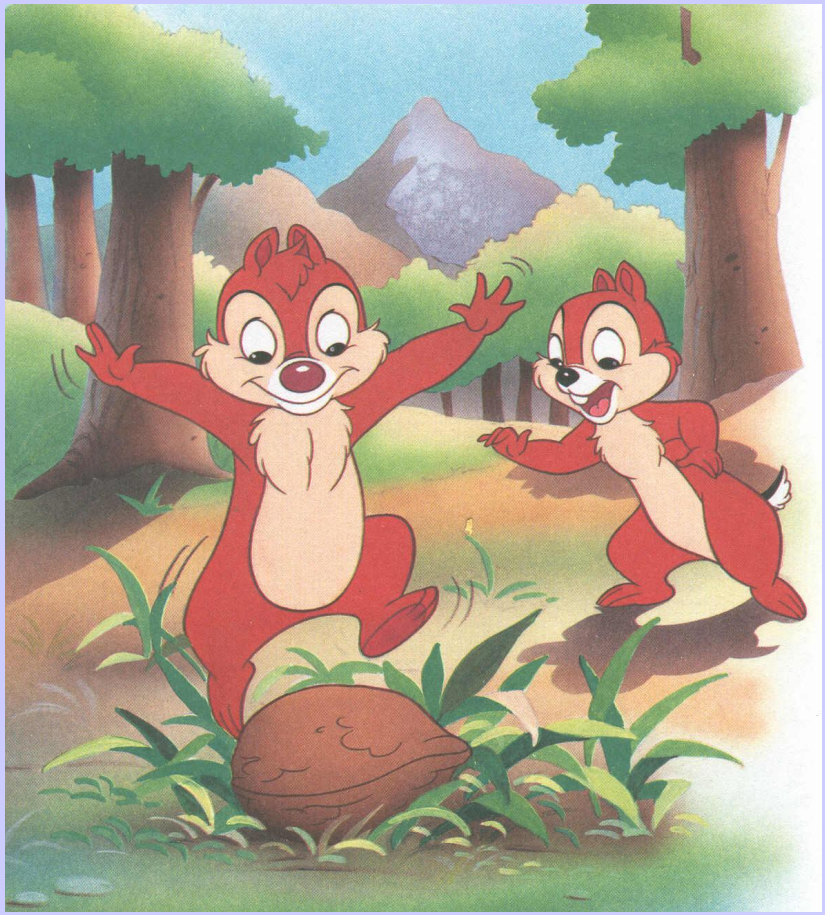

Назовите числа:

от 5 до 10,

от 3 до 7,

от 9 до 2,

от 6 до 1.

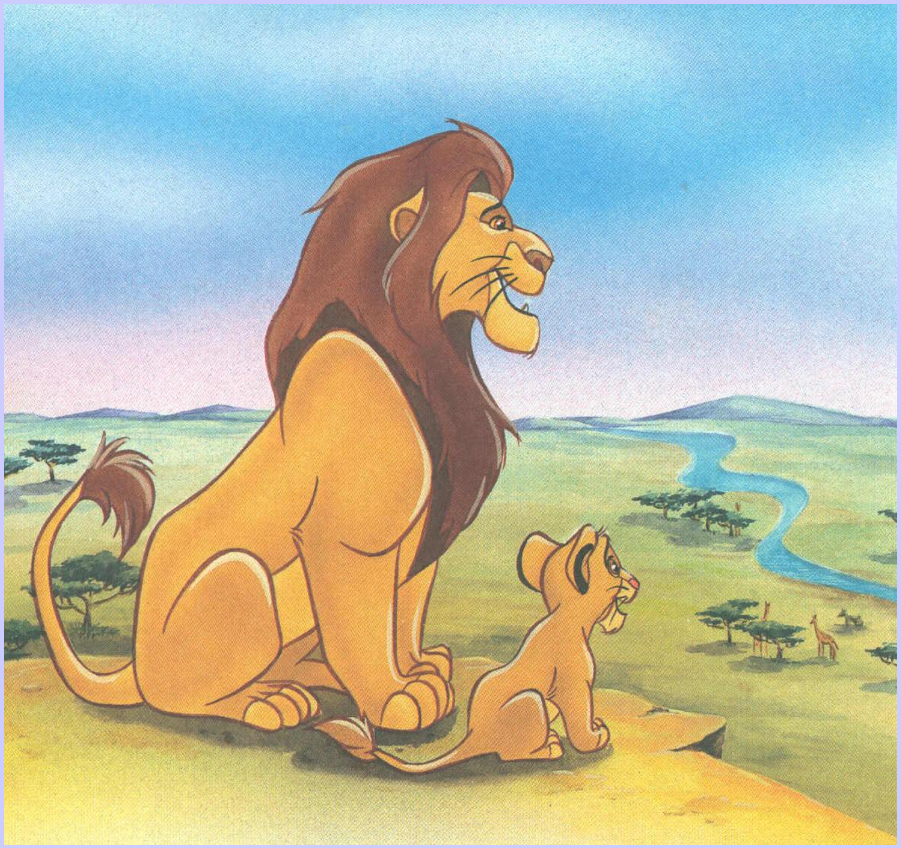

Какое число идет за числом:

3,

7,

9.

Какое число идет перед числом

2,

4,

6,

8.

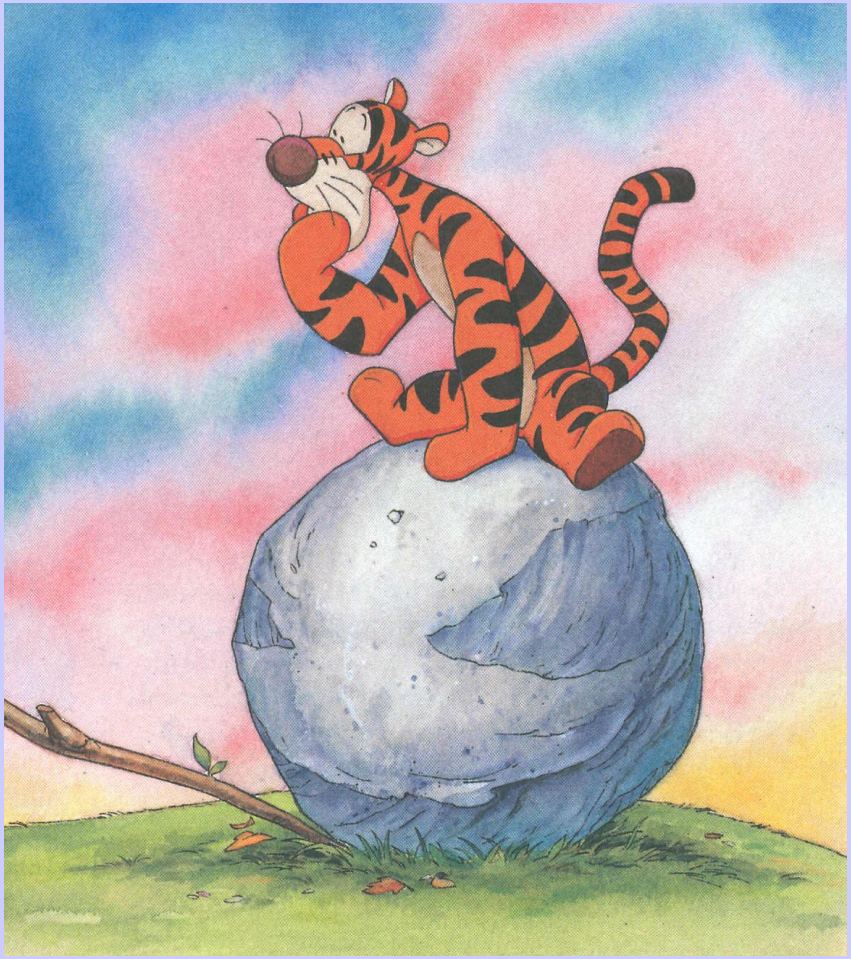

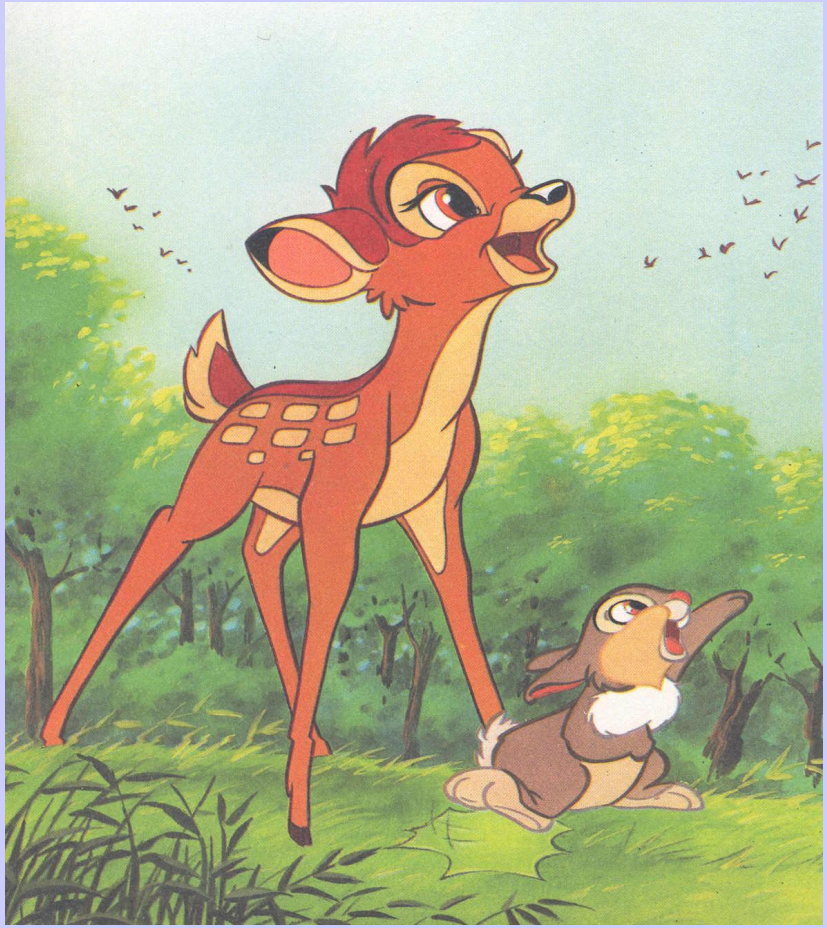

Назовите соседей чисел:

5,

8,

4.

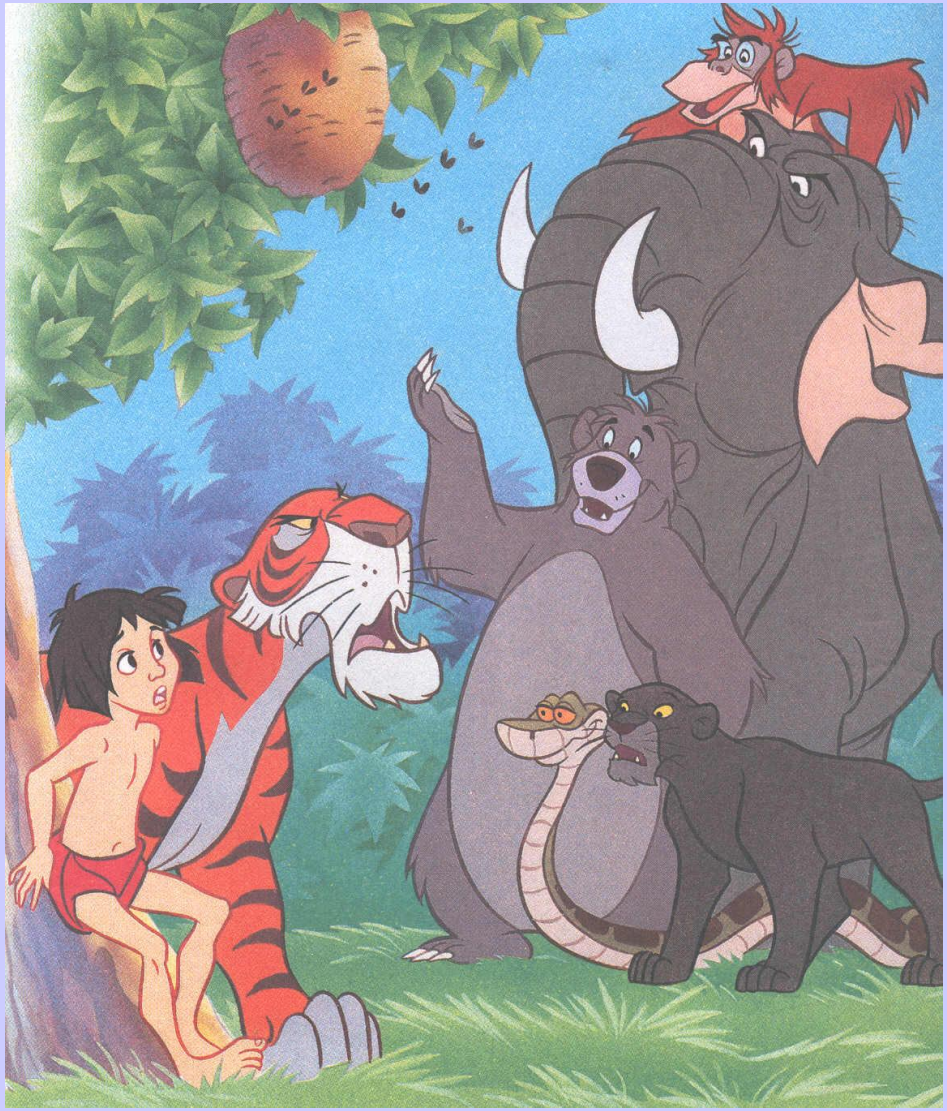

Назовите числа
через одно:
от 0 до 10;
от 1 до 7;
от 9 до 1.

5	
3	…
…	4

6	
3	…
…	4

8	
6	…
…	5

10	
7	…
…	6

9	
5	…
…	1

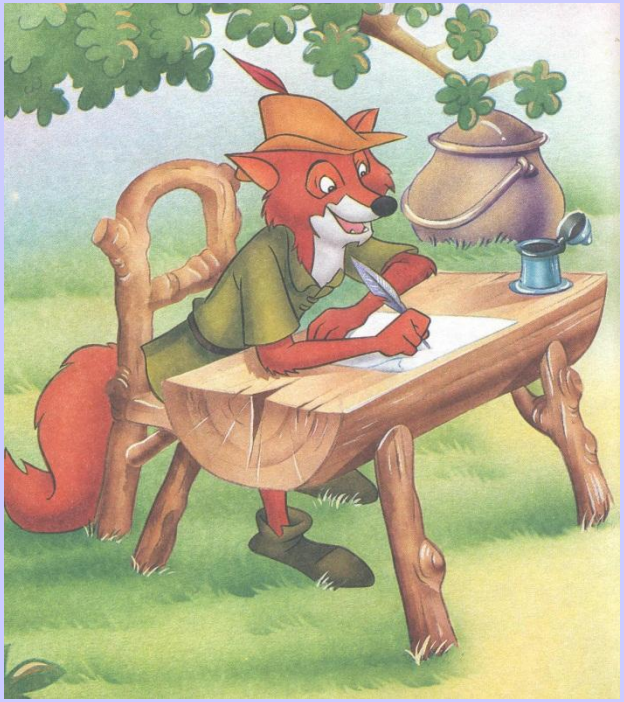

5	
3	2
…	4

6	
3	…
…	4

8	
6	…
…	5

10	
7	…
…	6

9	
5	…
…	1

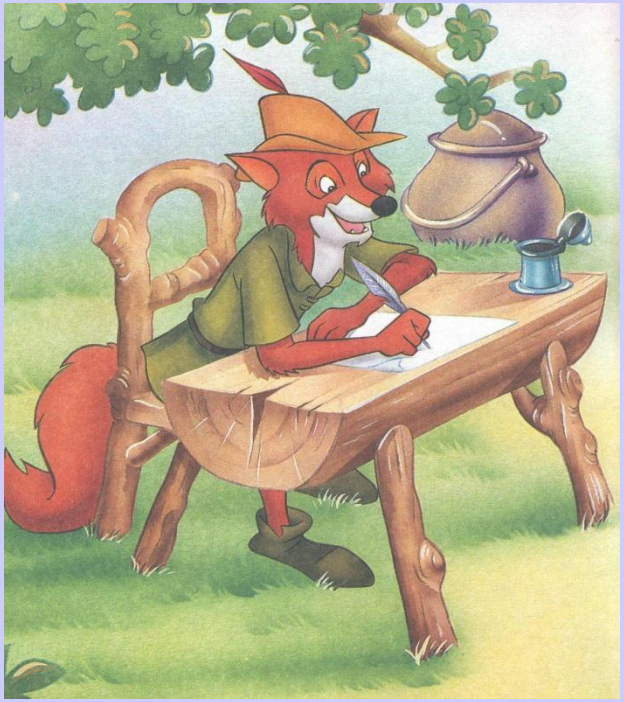

5	
3	2
1	4

6	
3	…
…	4

8	
6	…
…	5

10	
7	…
…	6

9	
5	…
…	1

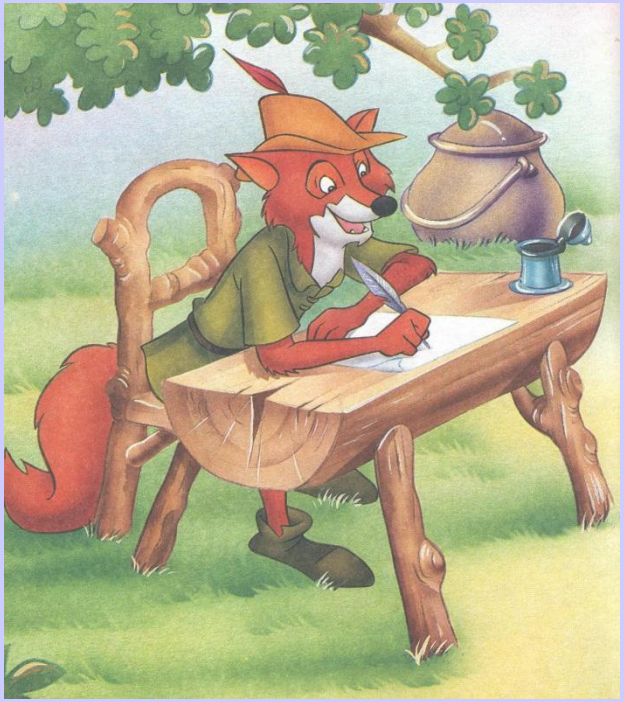

5	
3	2
1	4

6	
3	3
…	4

8	
6	…
…	5

10	
7	…
…	6

9	
5	…
…	1

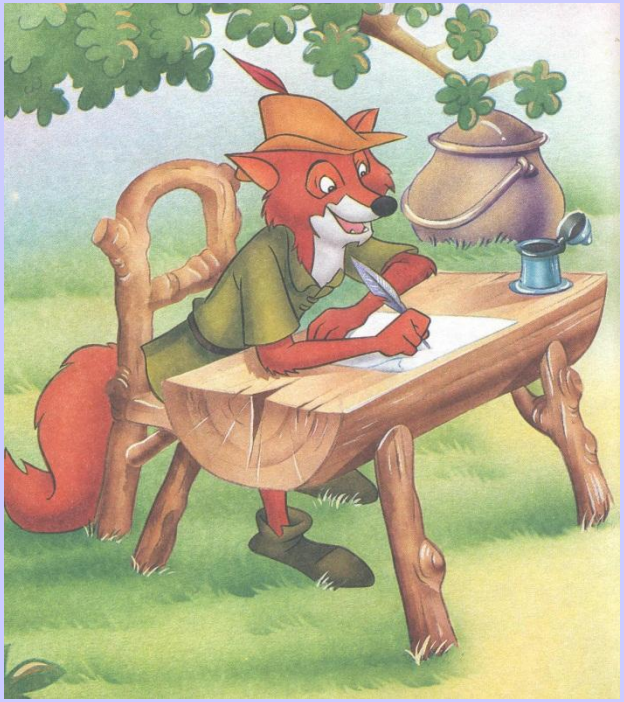

5	
3	2
1	4

6	
3	3
2	4

8	
6	…
…	5

10	
7	…
…	6

9	
5	…
…	1

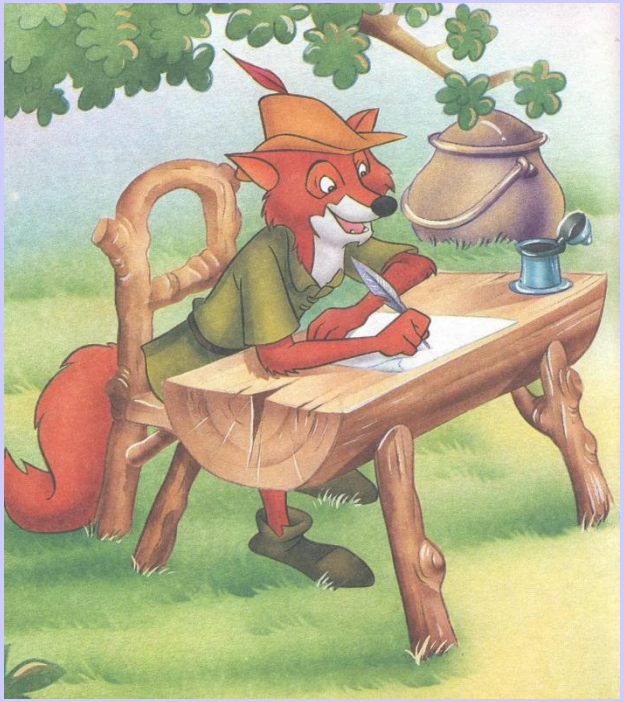

5	
3	2
1	4

6	
3	3
2	4

8	
6	2
…	5

10	
7	…
…	6

9	
5	…
…	1

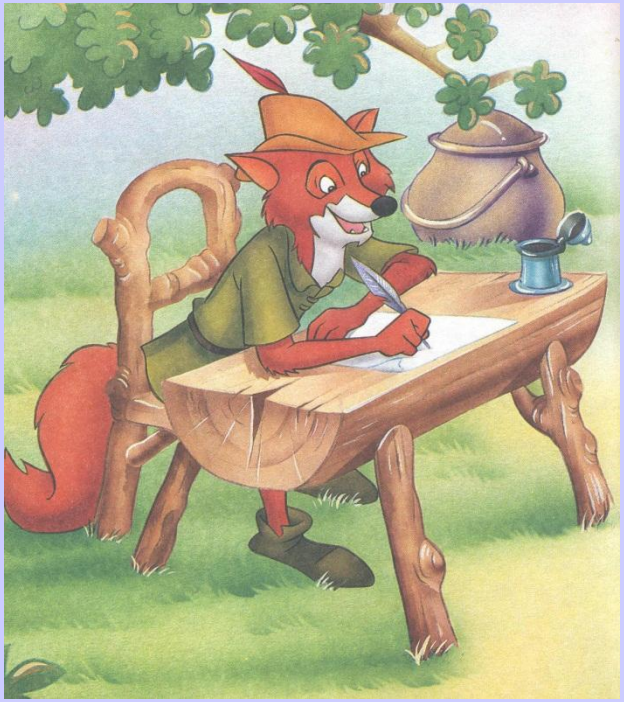

5	
3	2
1	4

6	
3	3
2	4

8	
6	2
3	5

10	
7	…
…	6

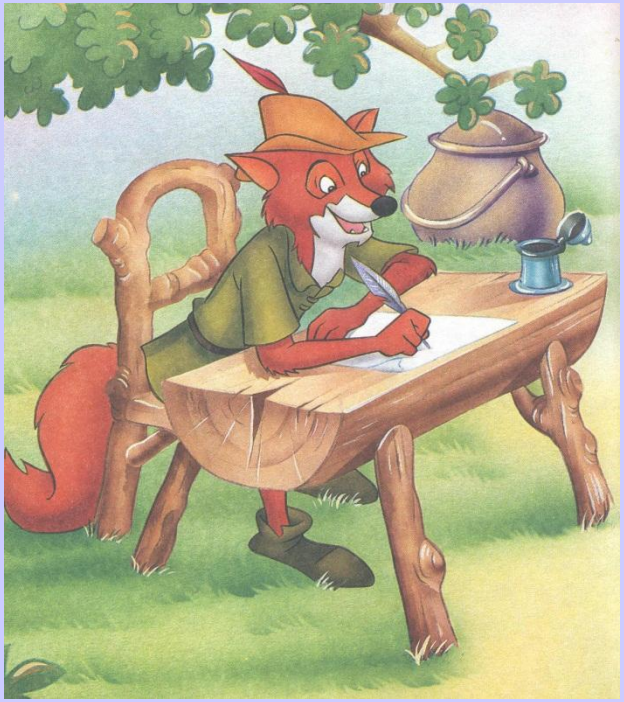

9	
5	…
…	1

5	
3	2
1	4

6	
3	3
2	4

8	
6	2
3	5

10	
7	3
…	6

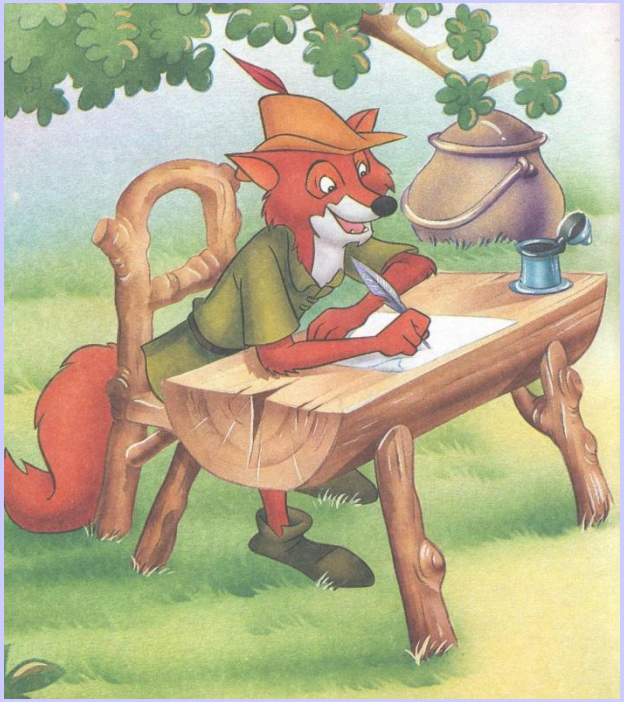

9	
5	…
…	1

5	
3	2
1	4

6	
3	3
2	4

8	
6	2
3	5

10	
7	3
4	6

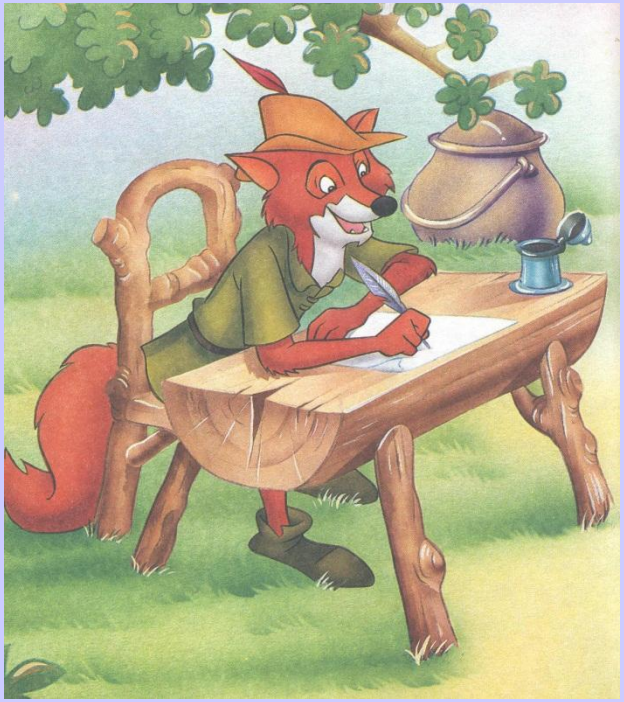

9	
5	…
…	1

5	
3	2
1	4

6	
3	3
2	4

8	
6	2
1	5

10	
7	3
4	6

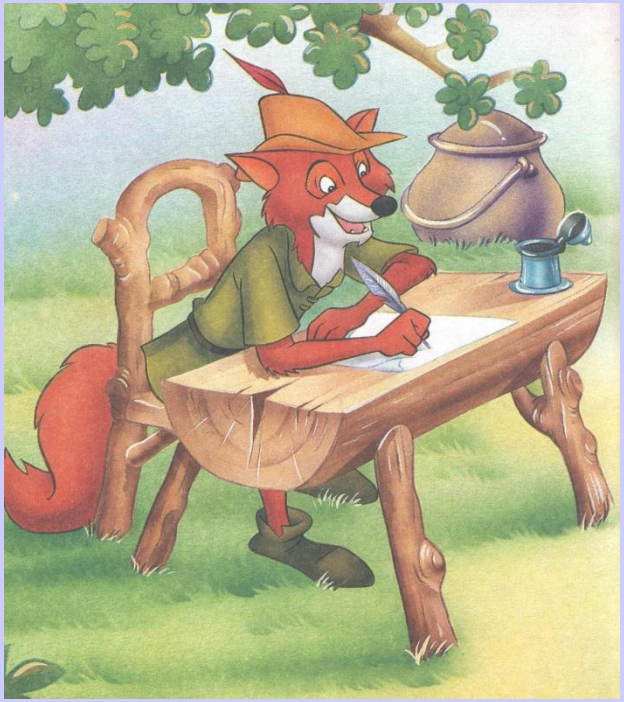

9	
5	4
…	1

5	
3	2
1	4

6	
3	3
2	4

8	
6	2
3	5

10	
7	3
4	6

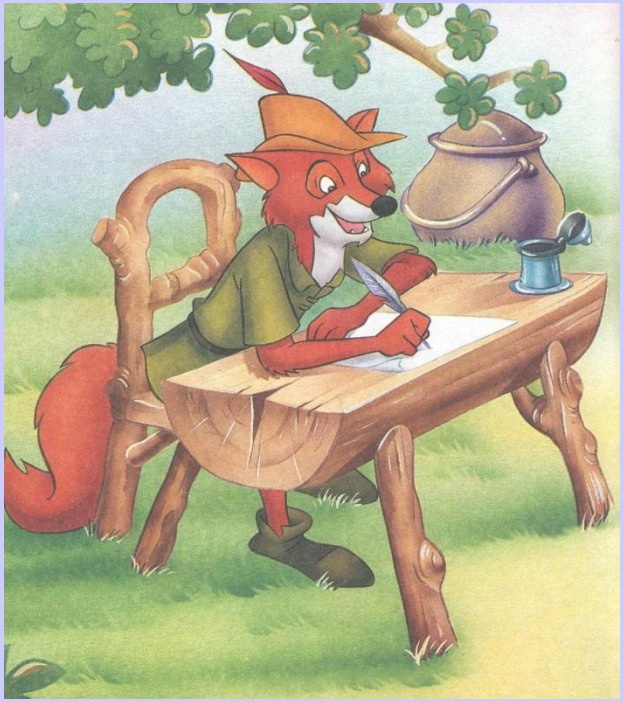

9	
5	4
8	1

>, < или =

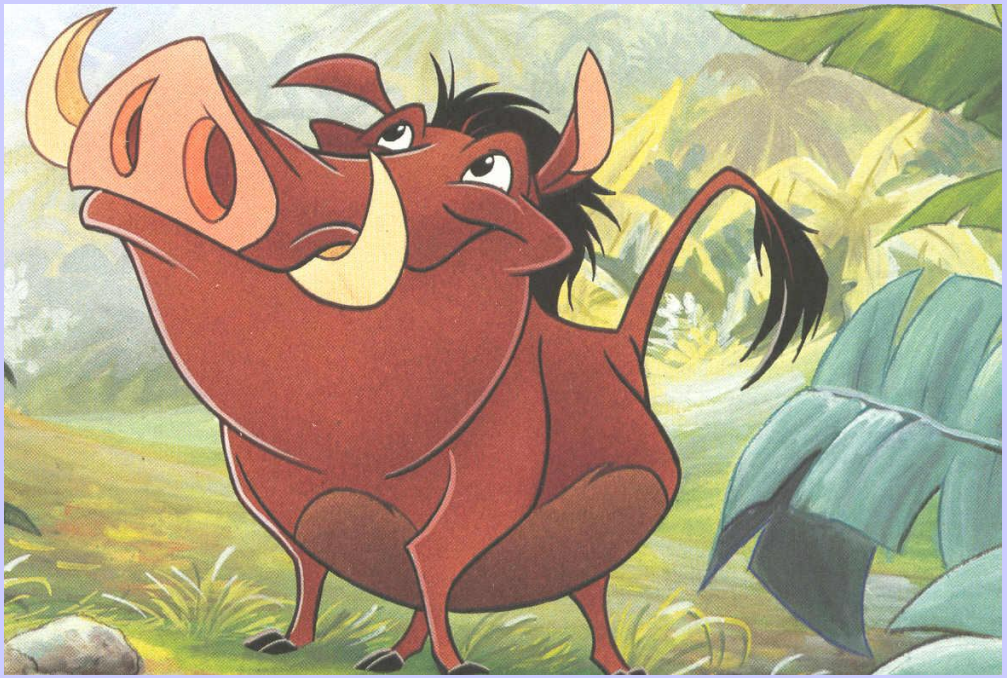

0 … 1	2 … 4
4 … 5	10 … 7
8 … 7	8 … 10

>, < или =

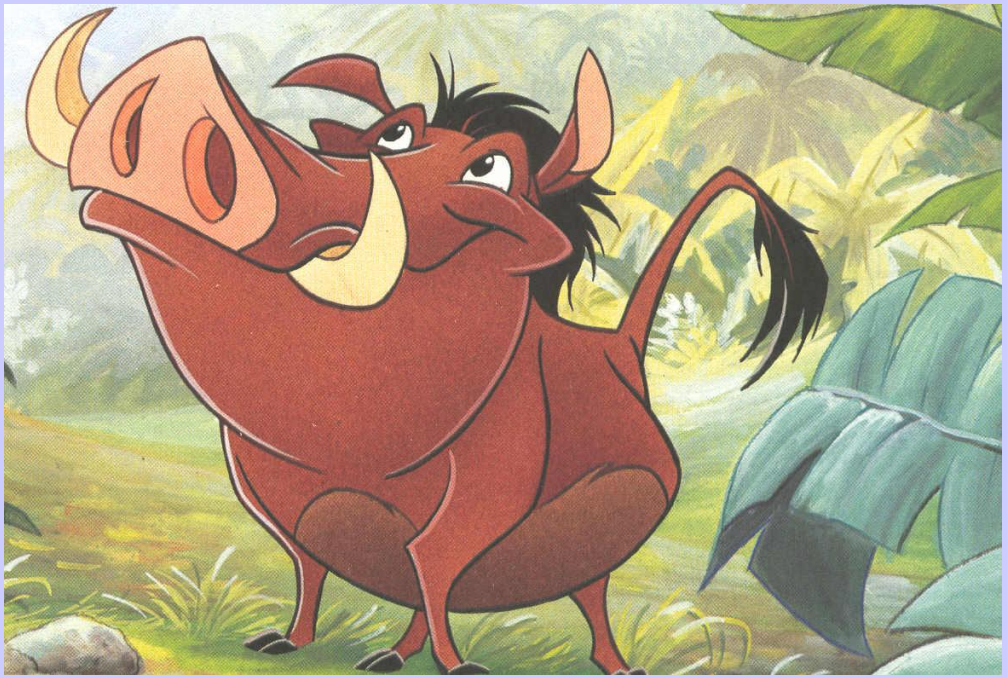

0 < 1	2 … 4
4 … 5	10 … 7
8 … 7	8 … 10

>, < или =

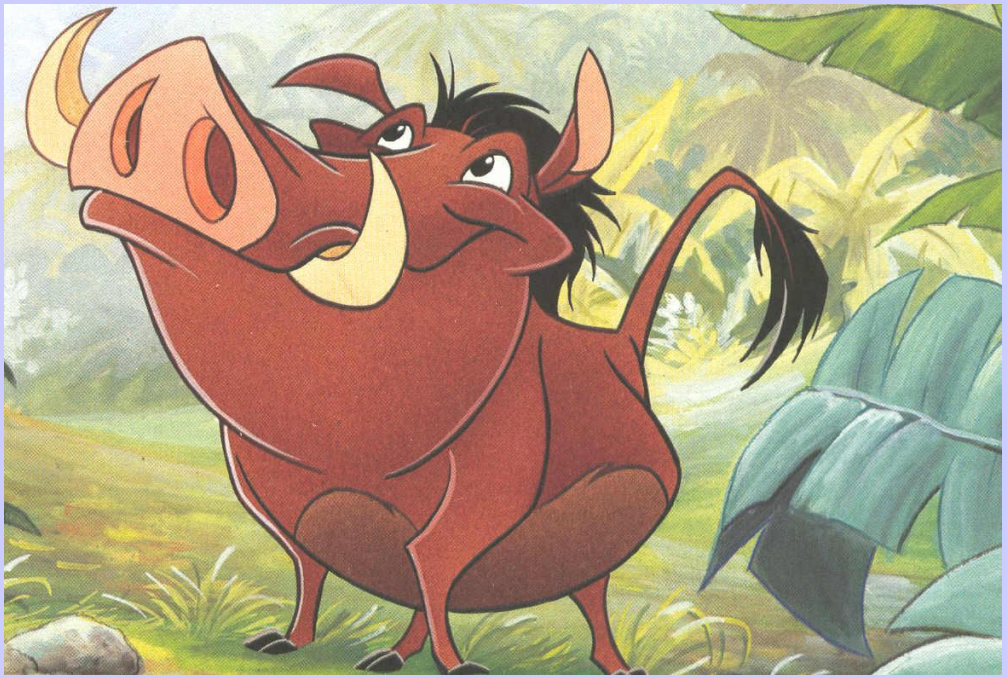

0 < 1	2 … 4
4 < 5	10 … 7
8 … 7	8 … 10

>, < или =

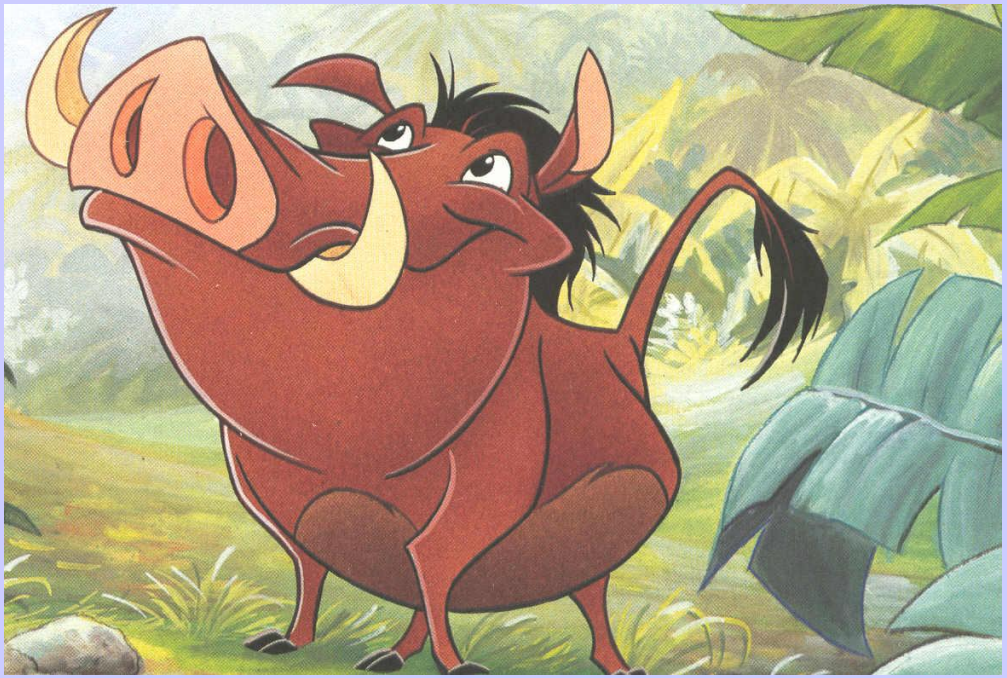

0 < 1	2 … 4
4 < 5	10 … 7
8 > 7	8 … 10

>, < или =

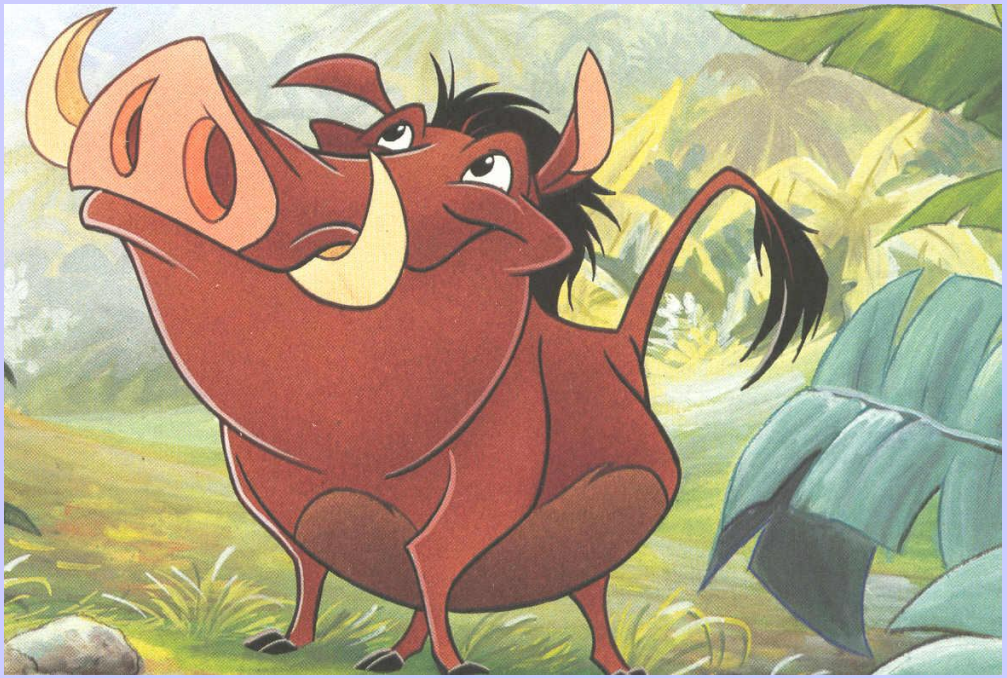

0 < 1	2 < 4
4 < 5	10 … 7
8 > 7	8 … 10

>, < или =

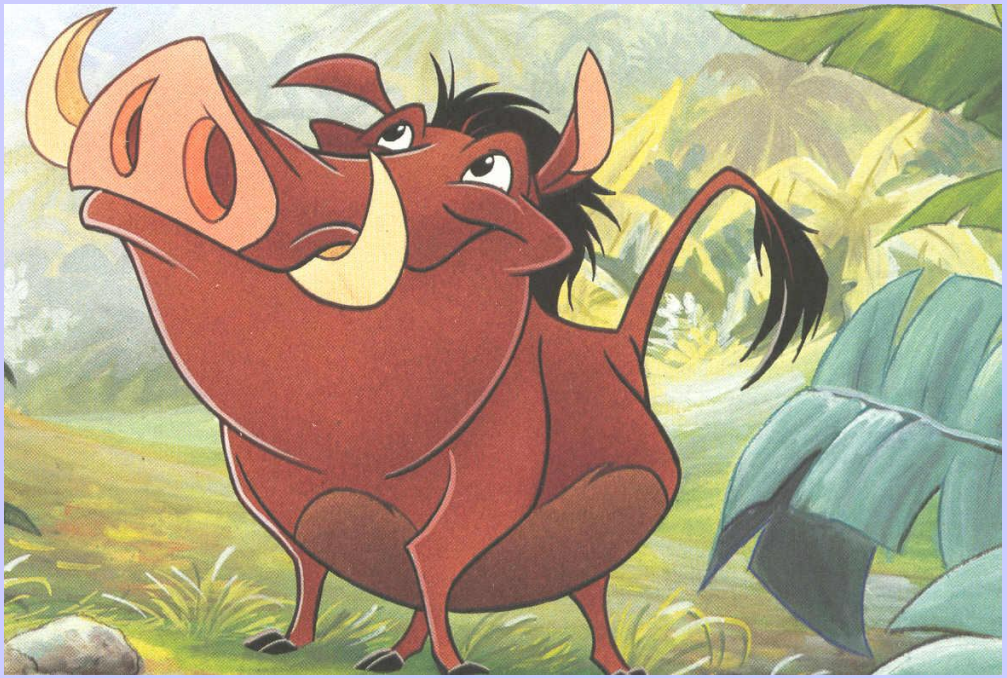

0 < 1	2 < 4
4 < 5	10 > 7
8 > 7	8 … 10

>, < или =

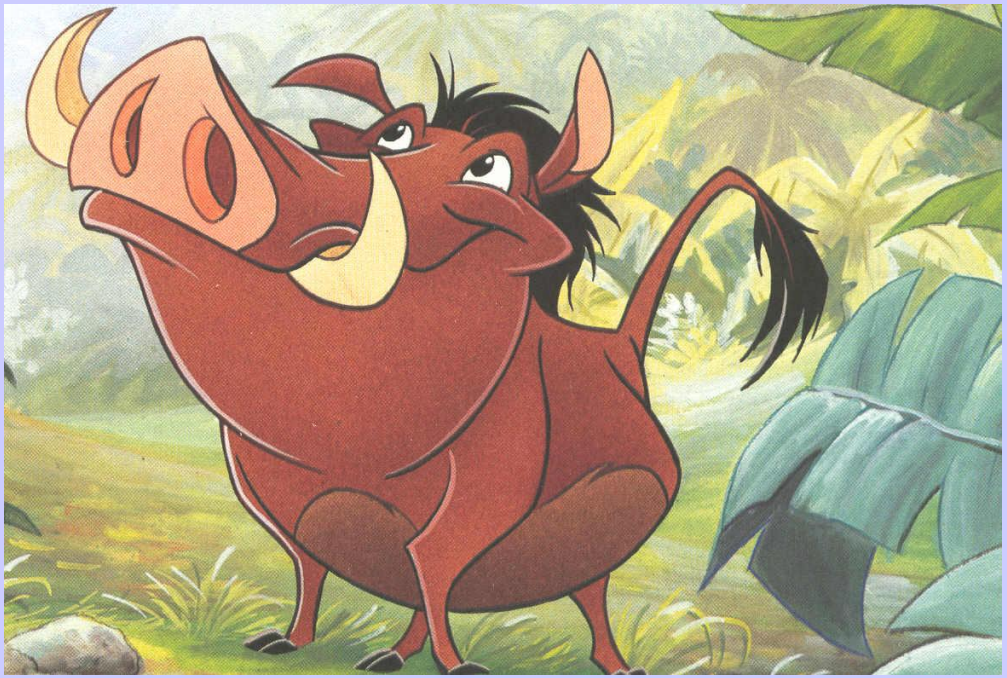

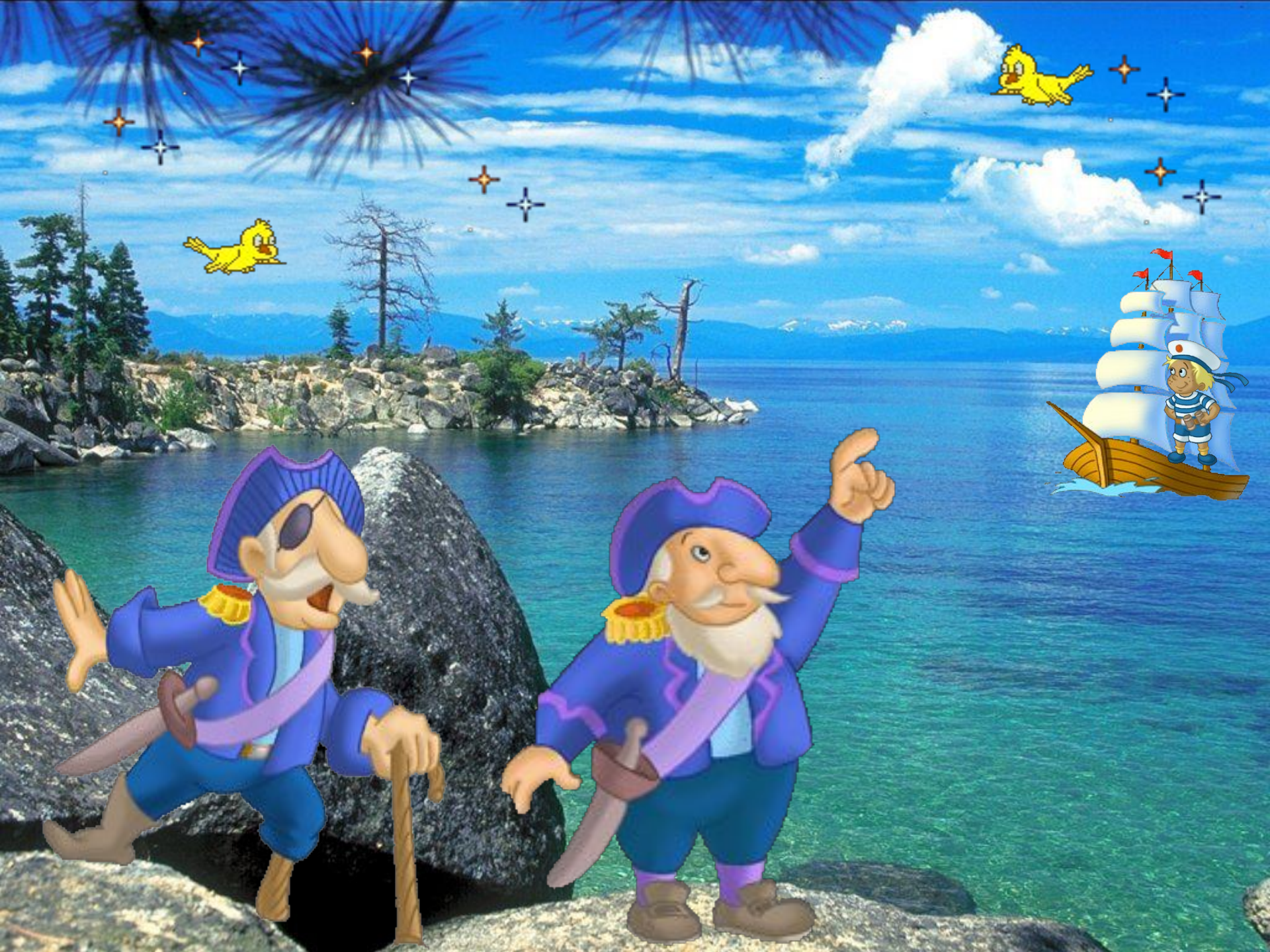

0 < 1	2 < 4
4 < 5	10 > 7
8 > 7	8 < 10

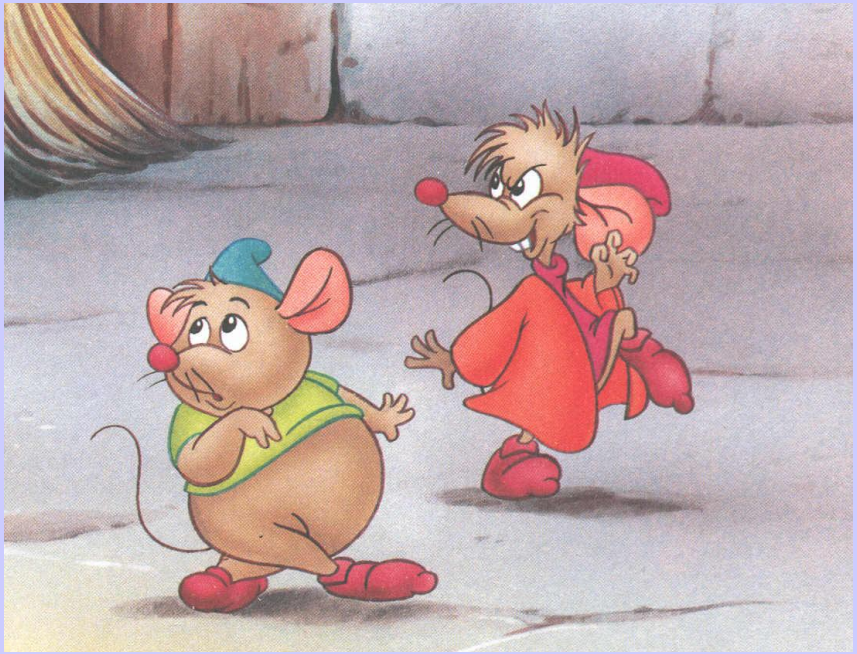

6 + 2 = ...	10 – 2 = …
8 + 2 = …	5 + 3 = …
7 – 2 = …	3 + 2 = …

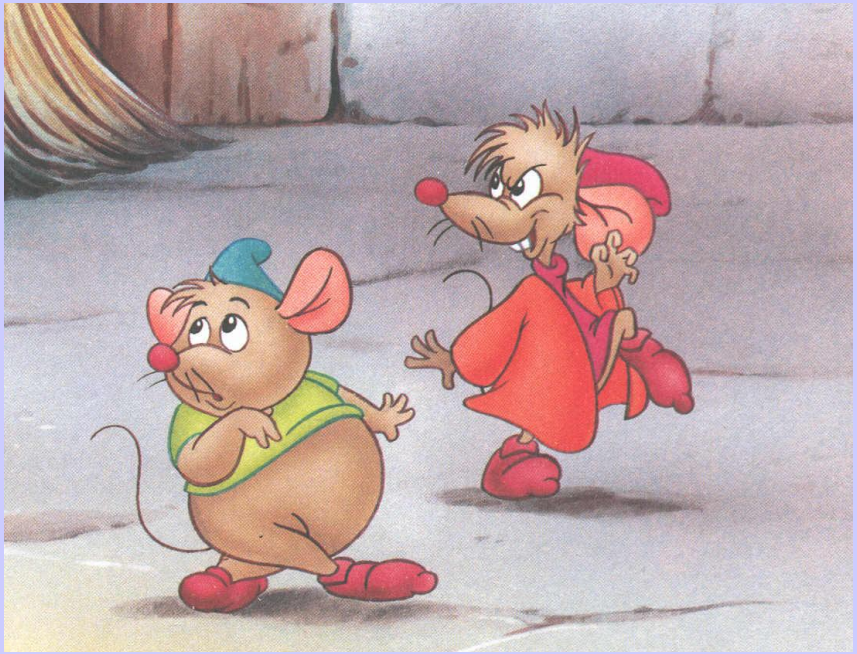

6 + 2 = 8	10 – 2 = …
8 + 2 = …	5 + 3 = …
7 – 2 = …	3 + 2 = …

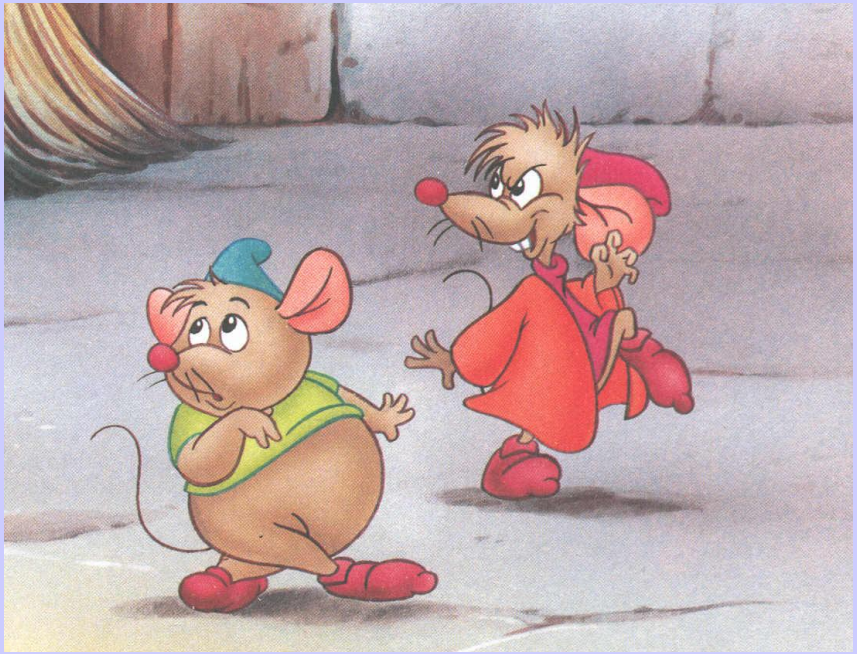

6 + 2 = 8	10 – 2 = …
8 + 2 = 10	5 + 3 = …
7 – 2 = …	3 + 2 = …

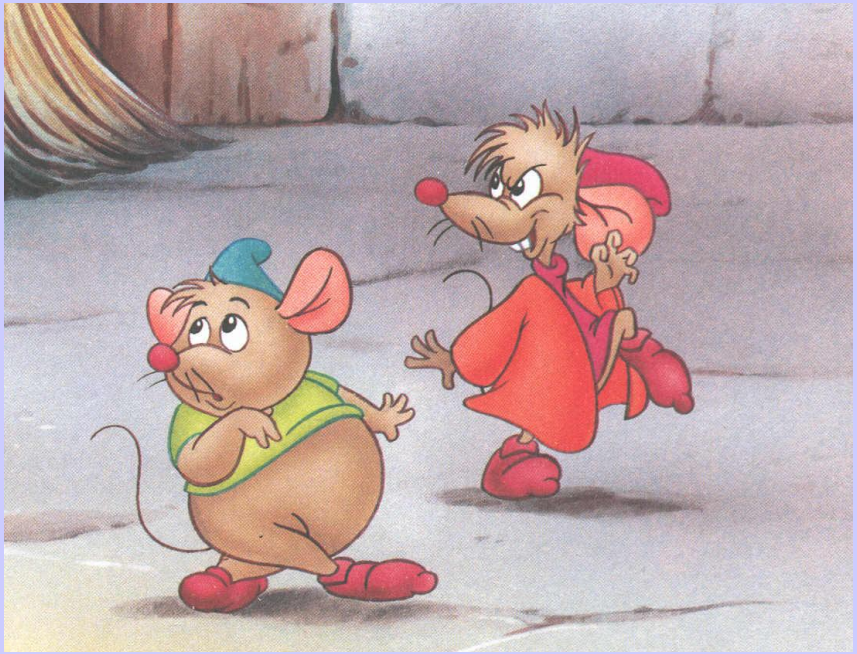

6 + 2 = 8	10 – 2 = …
8 + 2 = 10	5 + 3 = …
7 – 2 = 5	3 + 2 = …

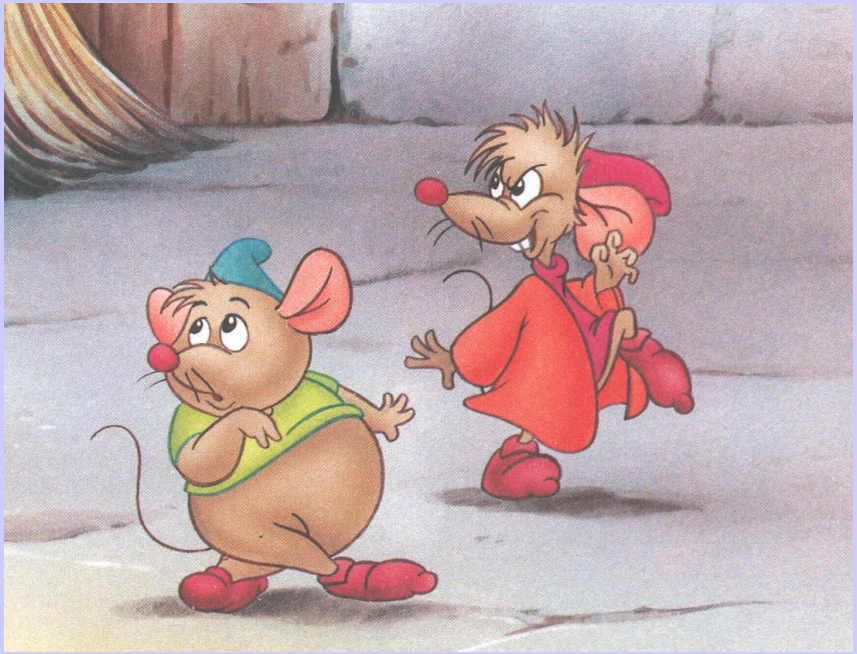

$6 + 2 = 8$	$10 - 2 = 8$
$8 + 2 = 10$	$5 + 3 = \ldots$
$7 - 2 = 5$	$3 + 2 = \ldots$

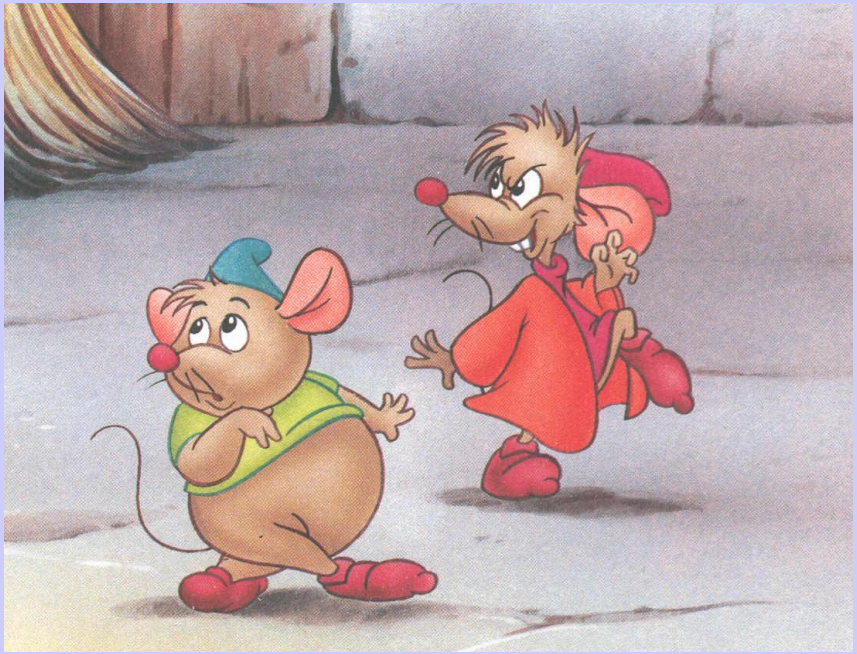

$6 + 2 = 8$	$10 - 2 = 8$
$8 + 2 = 10$	$5 + 3 = 8$
$7 - 2 = 5$	$3 + 2 = \ldots$

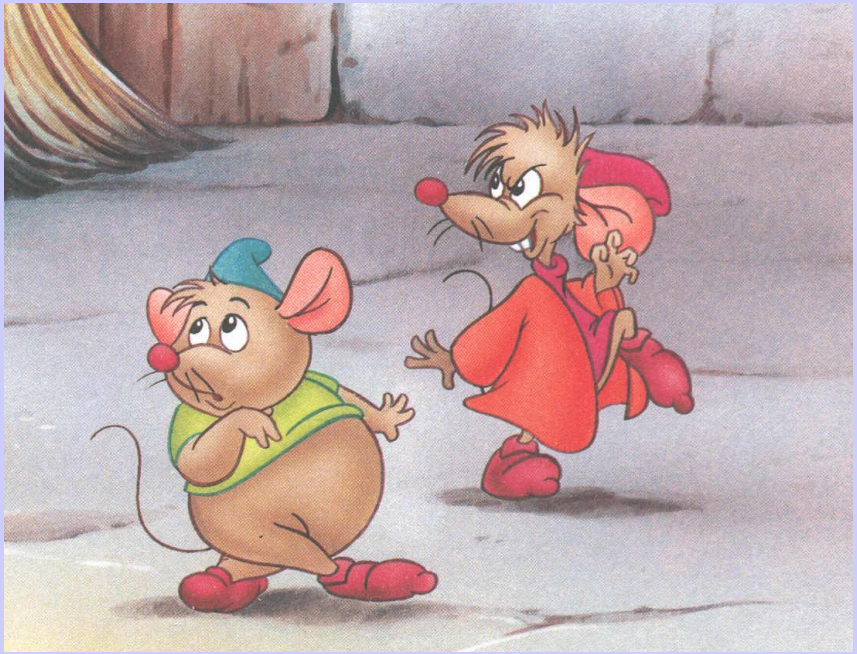

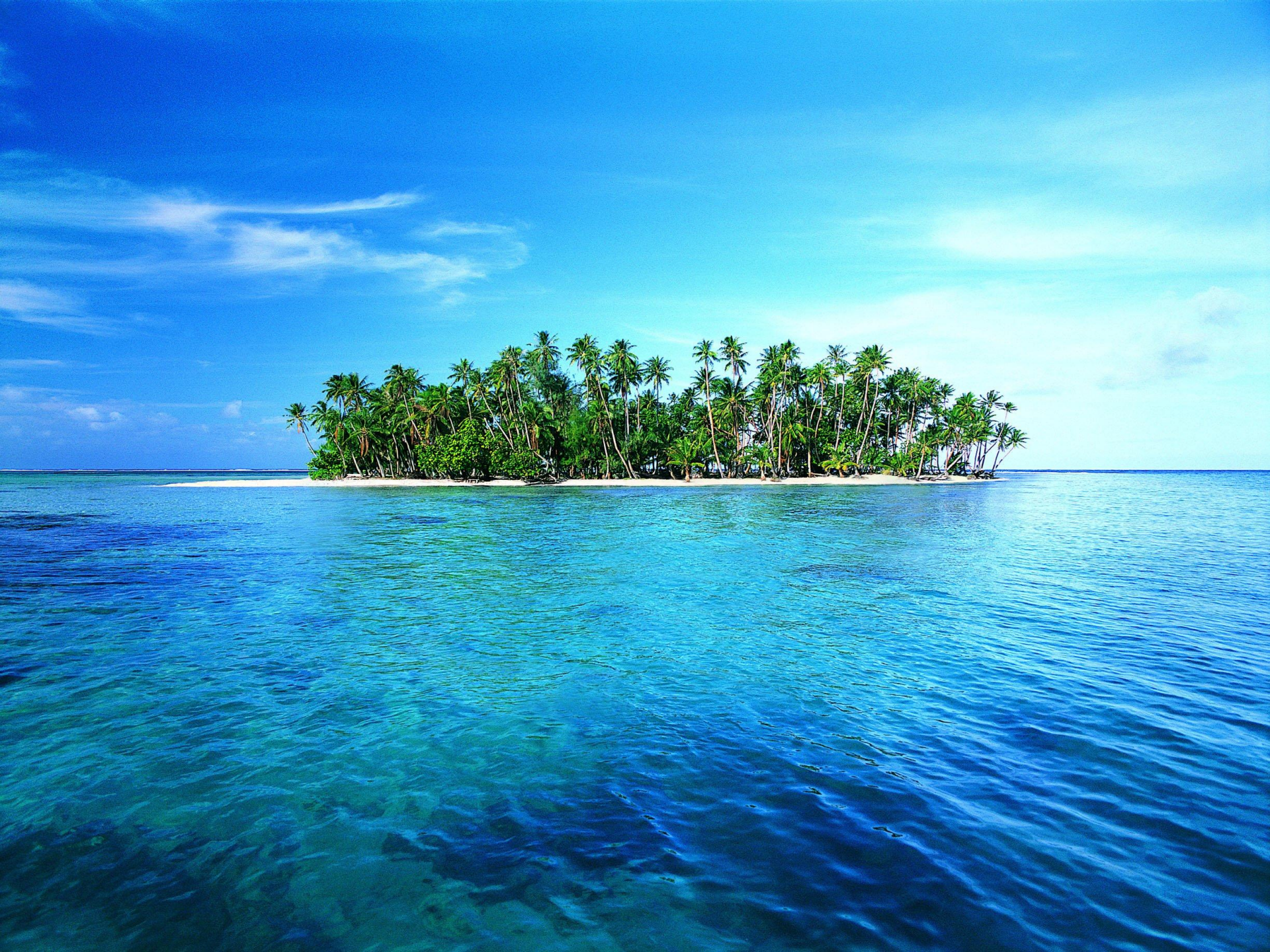

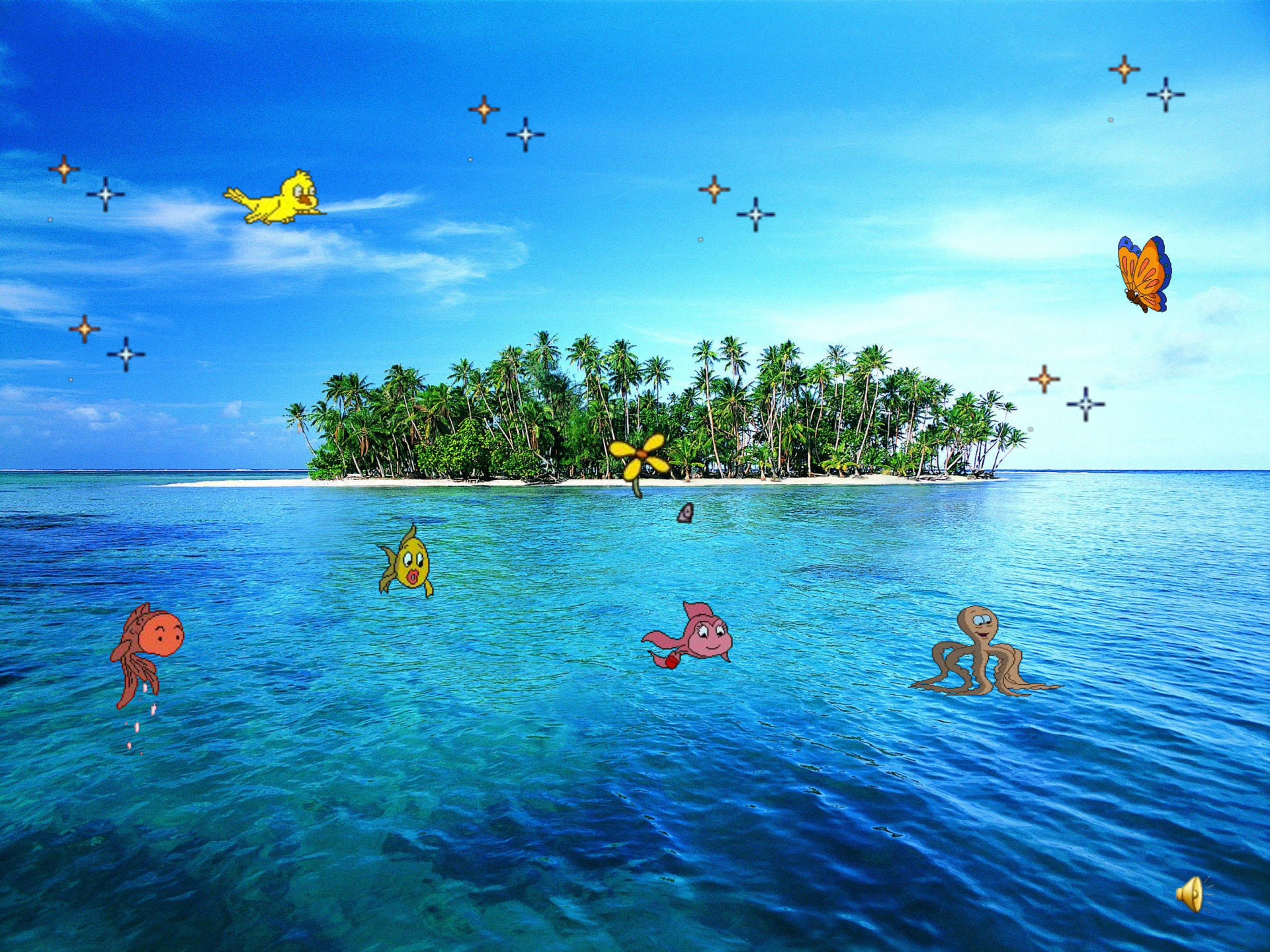

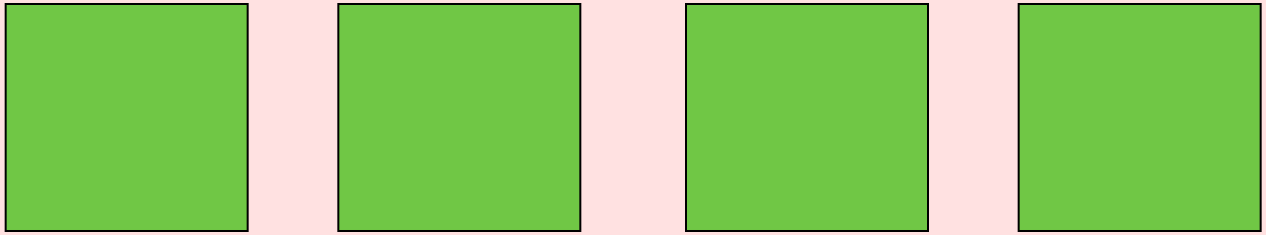

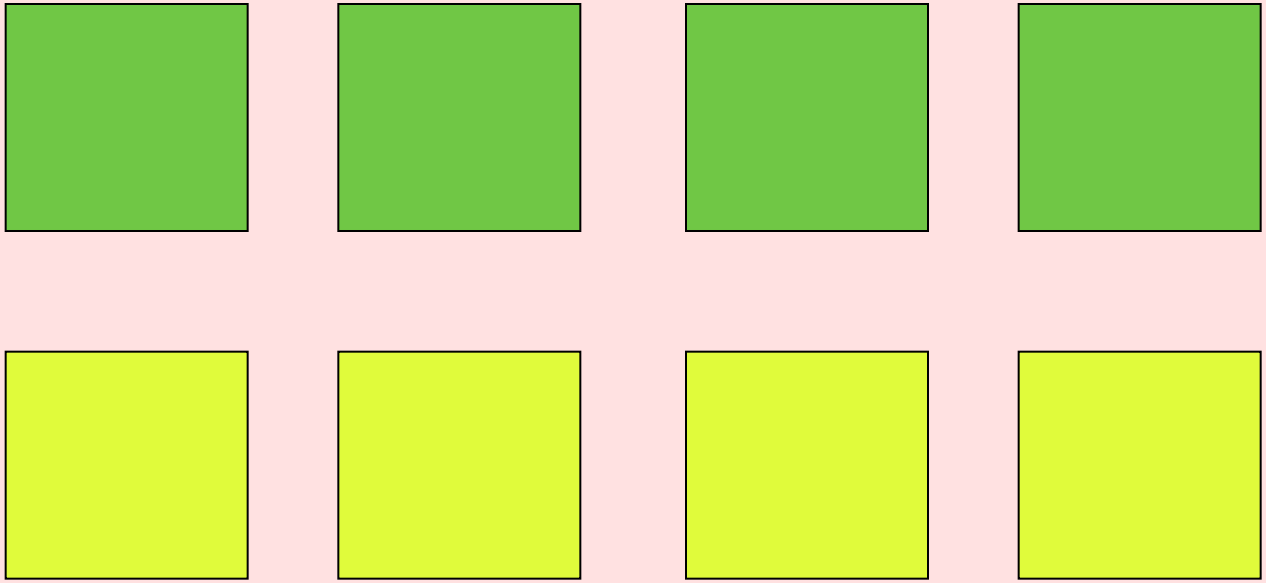

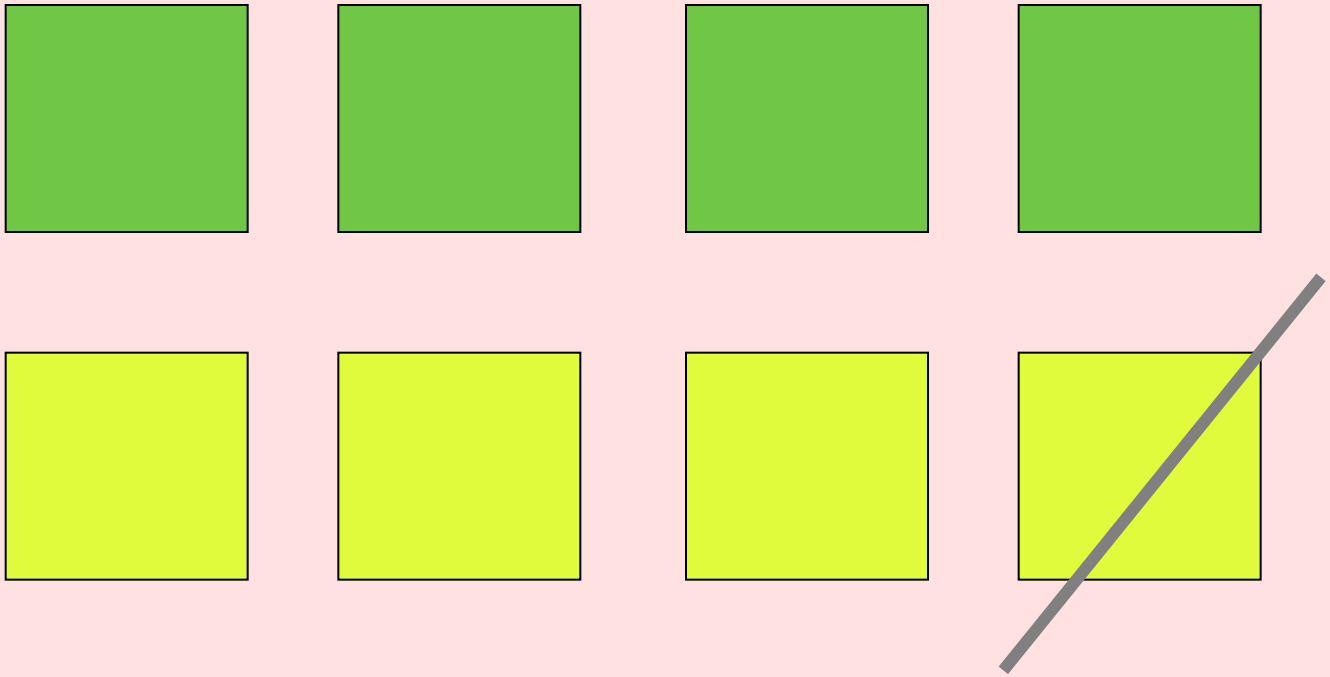

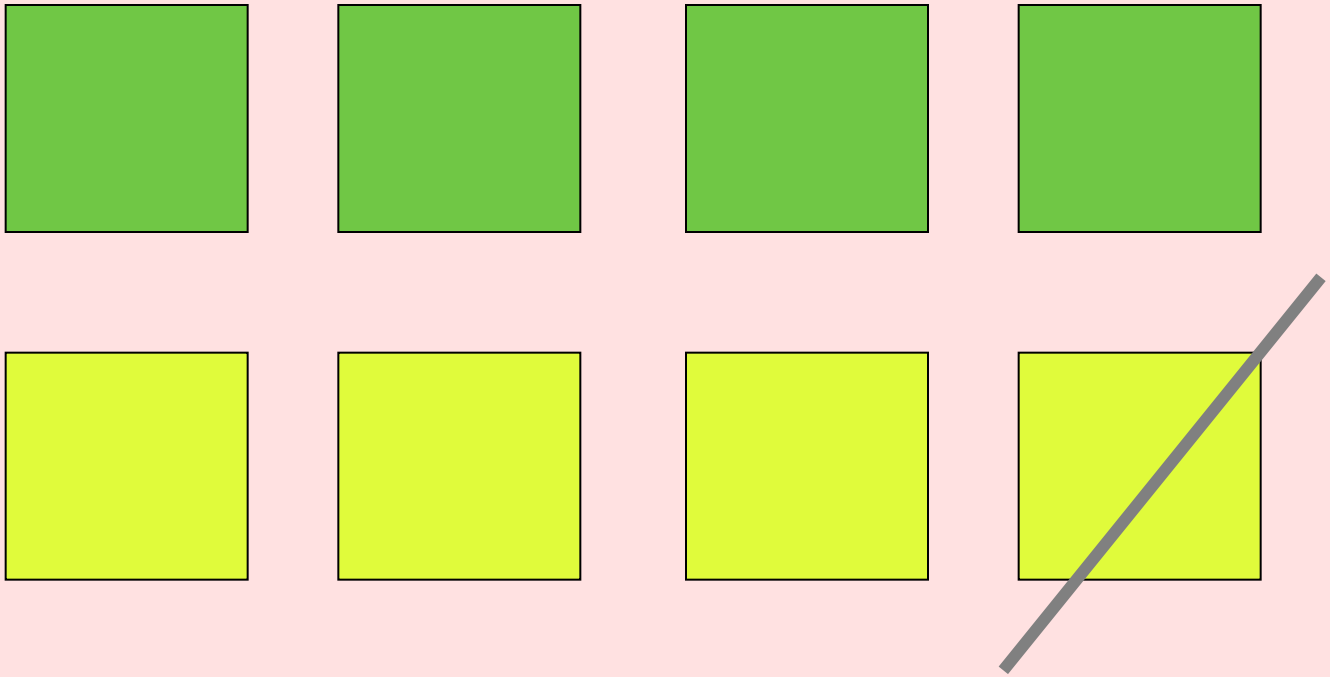

6 + 2 = 8	10 – 2 = 8
8 + 2 = 10	5 + 3 = 8
7 – 2 = 5	3 + 2 = 5

$$4 - 1 = 3$$

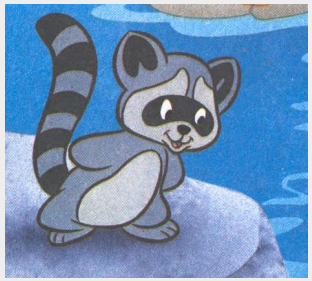

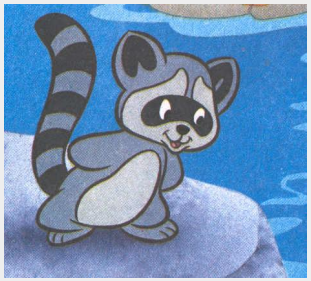

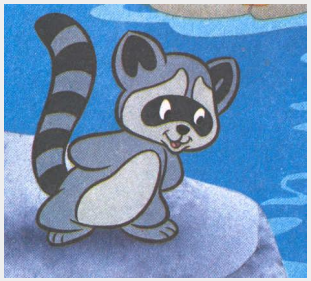

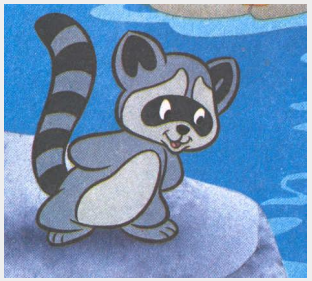

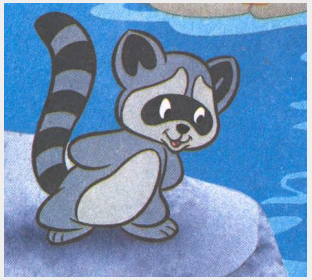

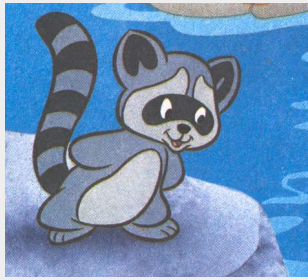

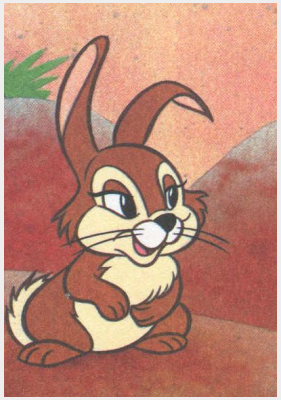

На поляне сидело 6 енотов, а зайцев – на 2 меньше. Сколько зайцев сидело на поляне?

- ?

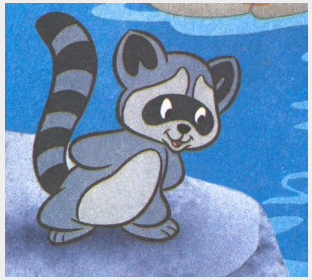
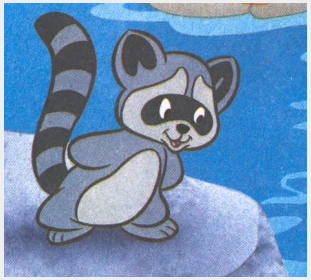
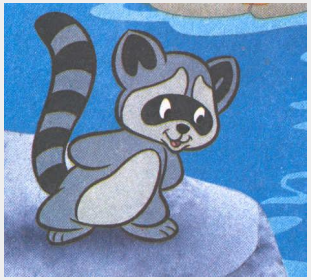
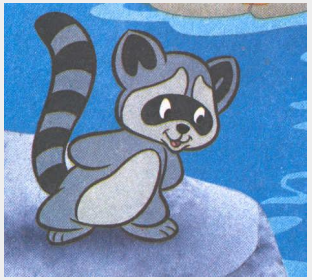
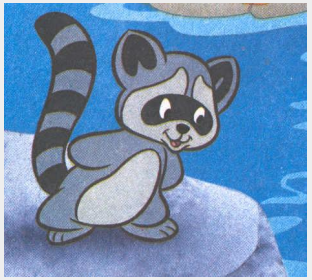
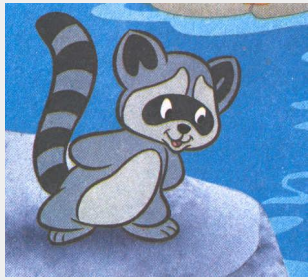

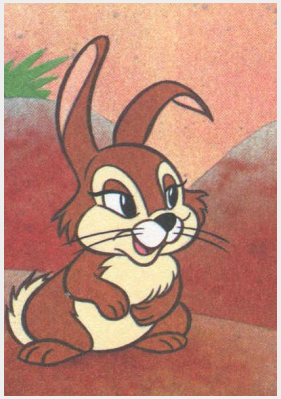
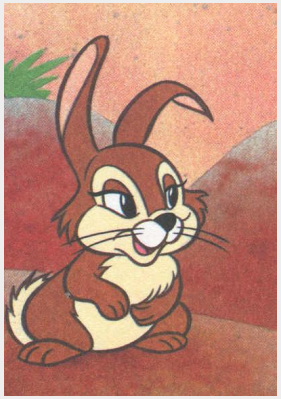
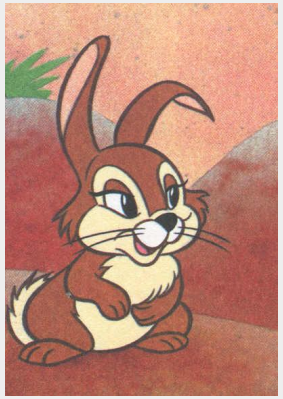
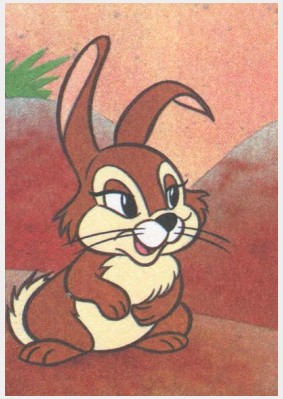

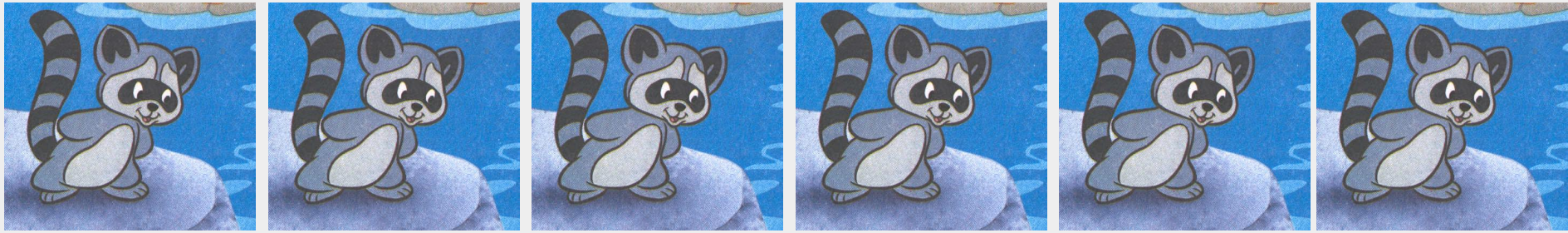

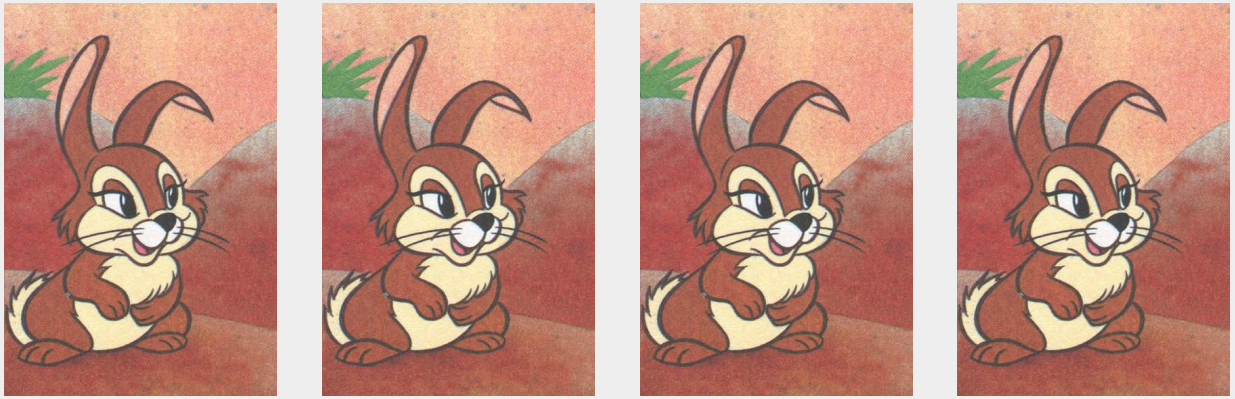

$6 - 2 = 4$ (з.)

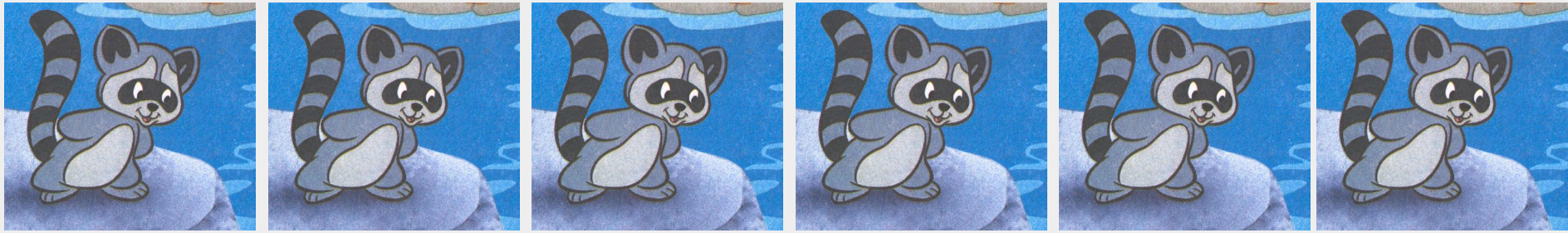

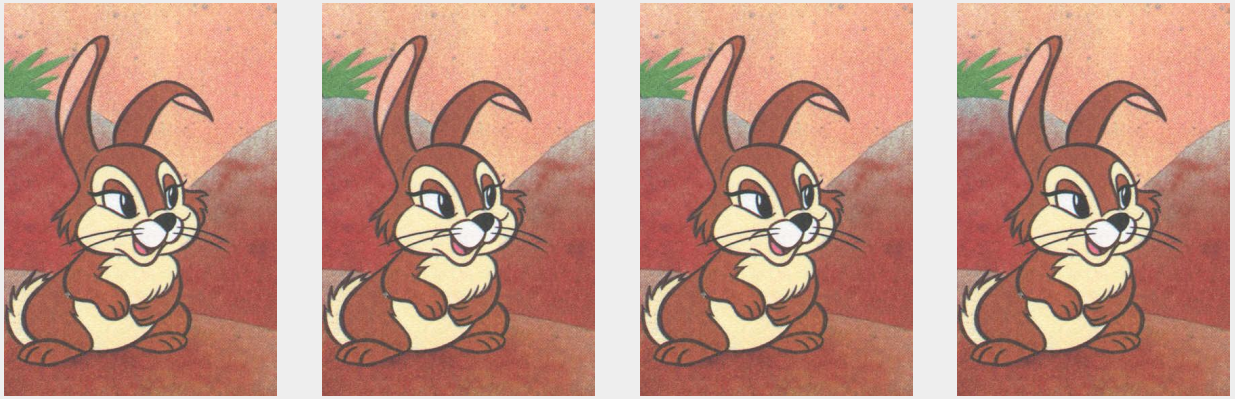

6 – 2 = 4 (з.)

Ответ: 4 зайца.

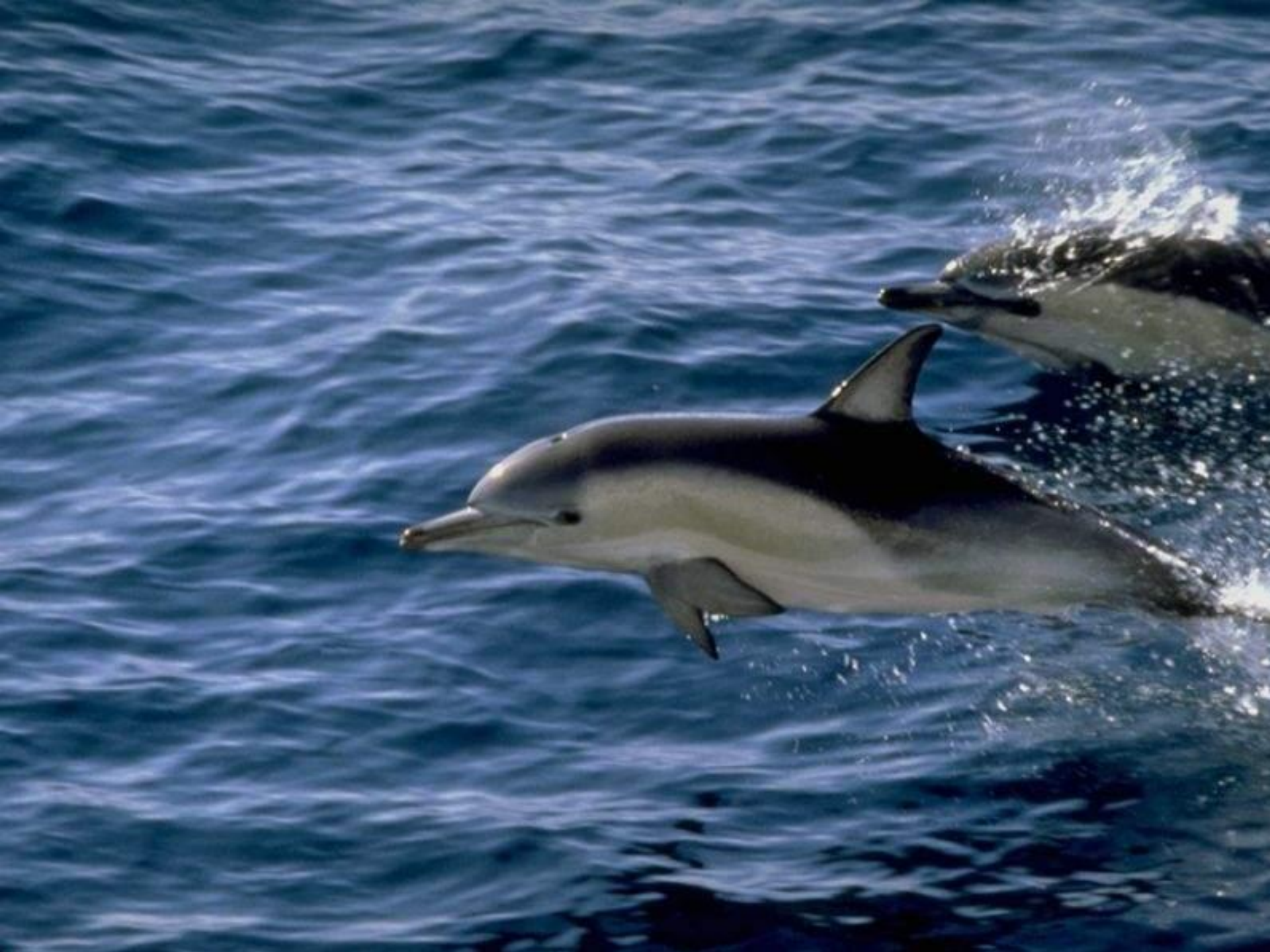

Ваше состояние во время работы на уроке?

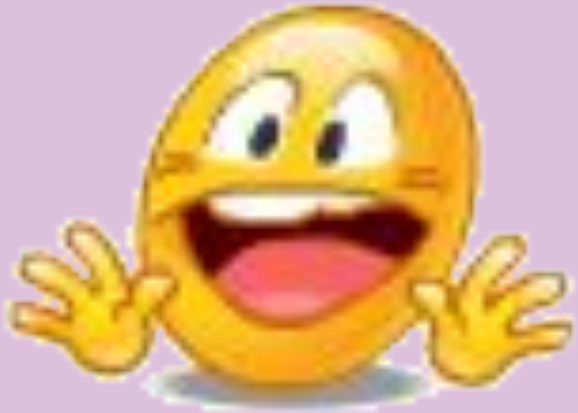

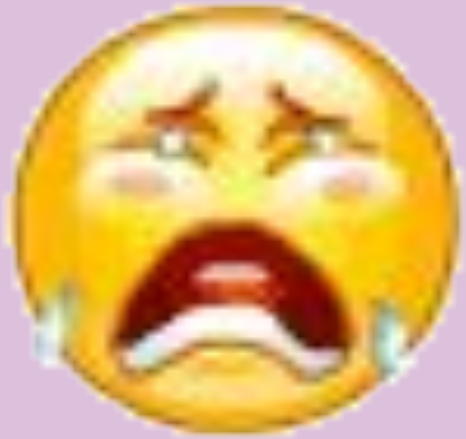

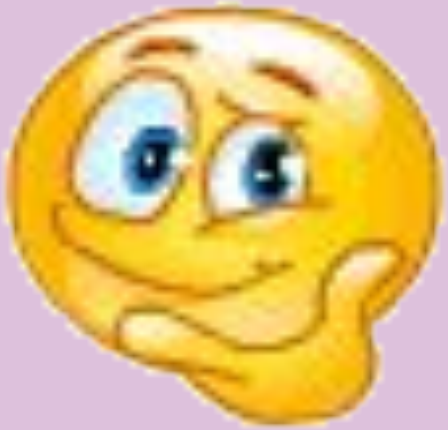