10 саны

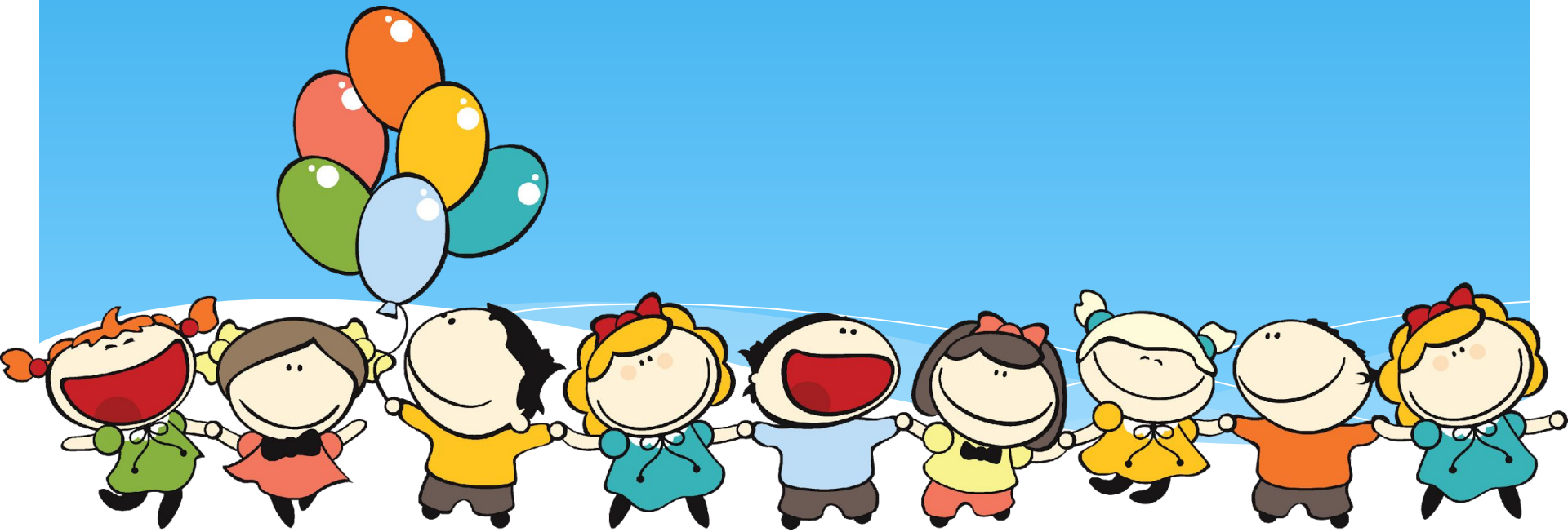

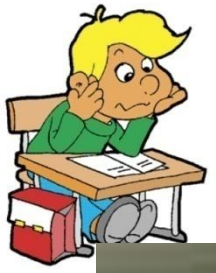

Көршілерін ата

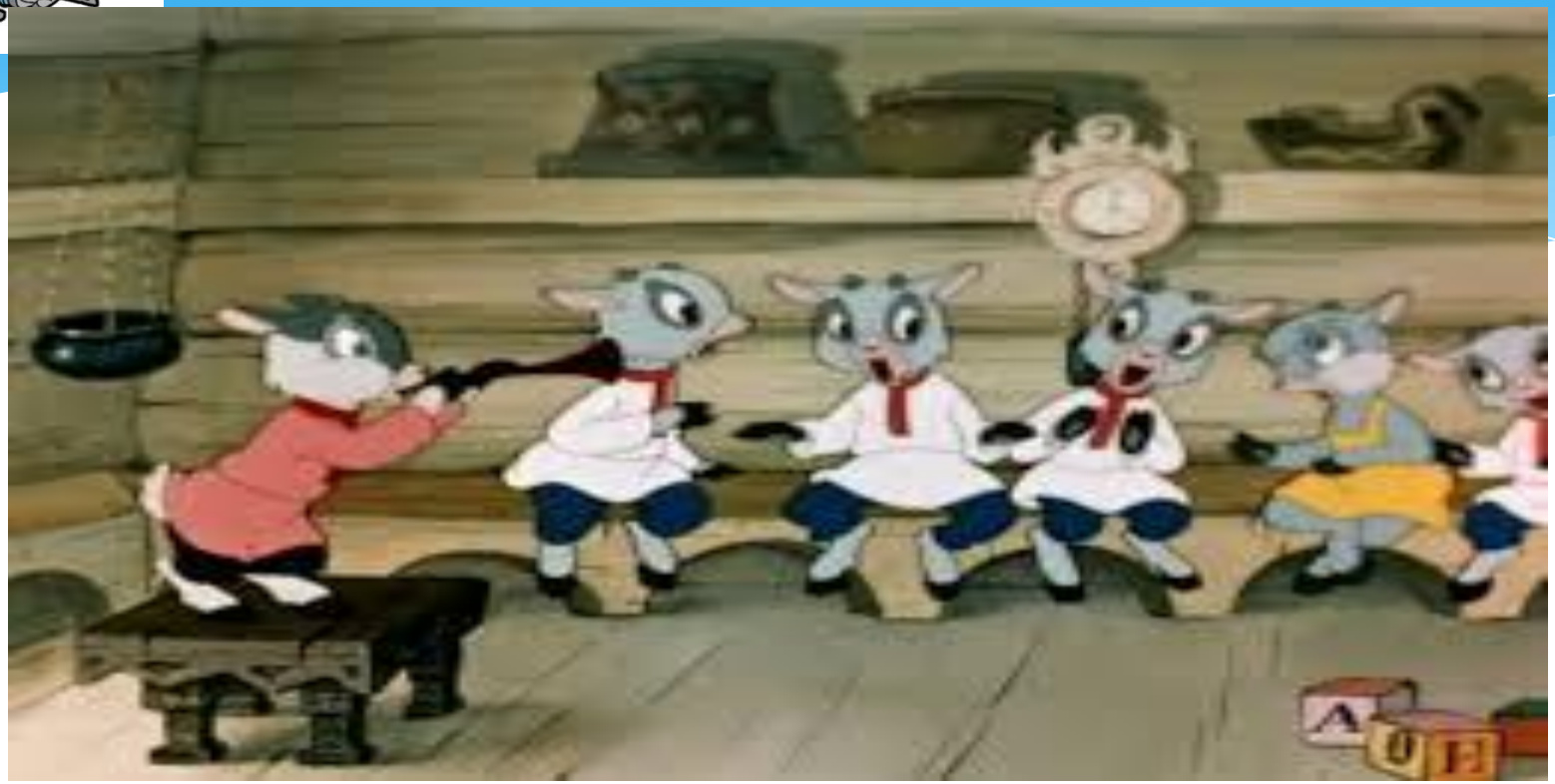

1 3 5

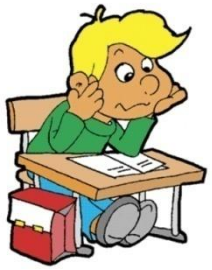

Көршілерін ата

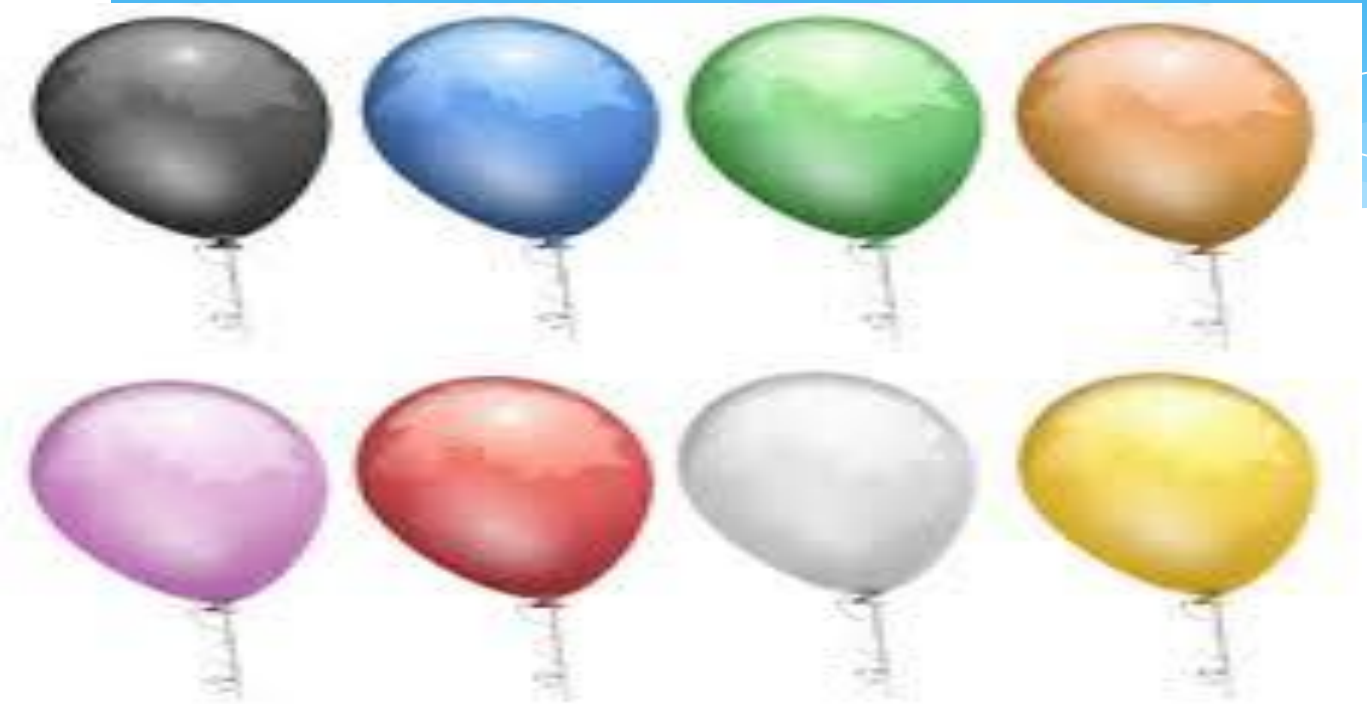

13 7 8

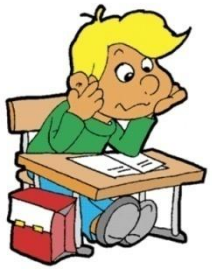

Бір таңбалы сандар нешеу?

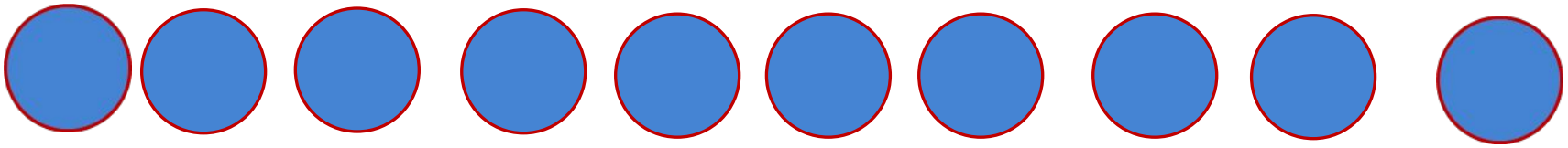

Екі таңбалы сандар нешеу?

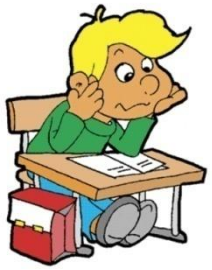

7 5 10 8 1

6 9 3 4 2

Үйшік ойыны

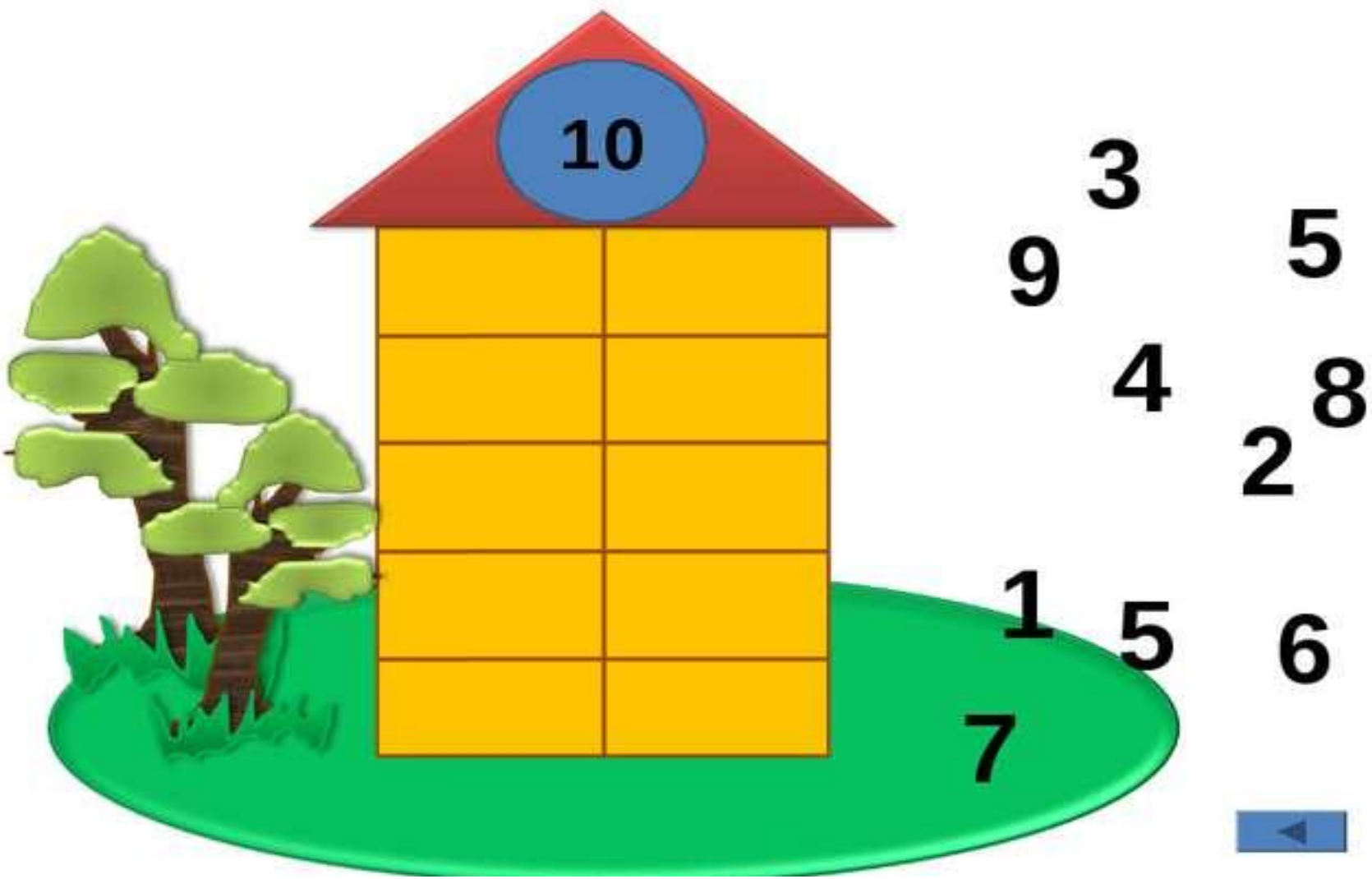

●●●●●●●●●○	9 + 1 = 10
○○○○○○○○○○	8 + 2 = 10
○○○○○○○○○○	7 + 3 = 10
○○○○○○○○○○	6 + 4 = 10
○○○○○○○○○○	5 + 5 = 10
○○○○○○○○○○	4 + 6 = 10
○○○○○○○○○○	3 + 7 = 10
○○○○○○○○○○	2 + 8 = 10
○○○○○○○○○○	1 + 9 = 10

Он санын жаз

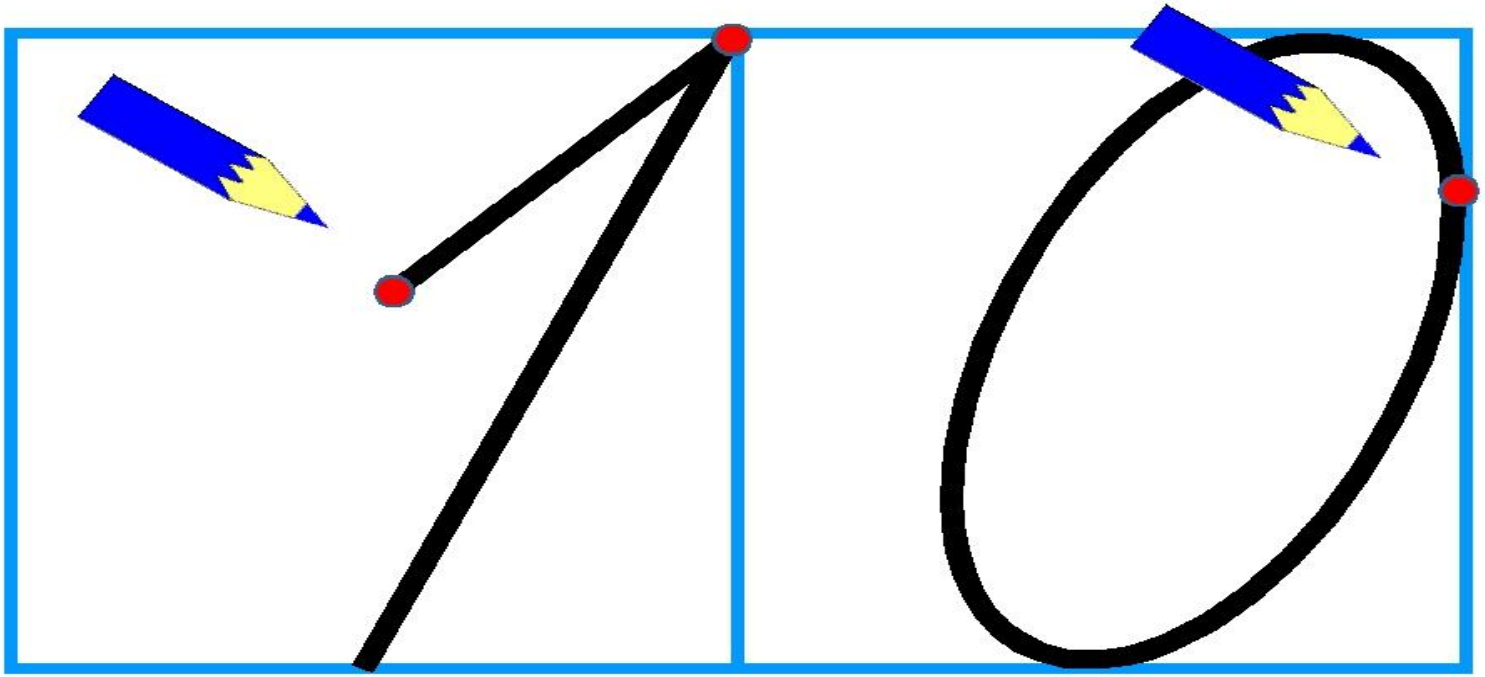