9 санының құрамы

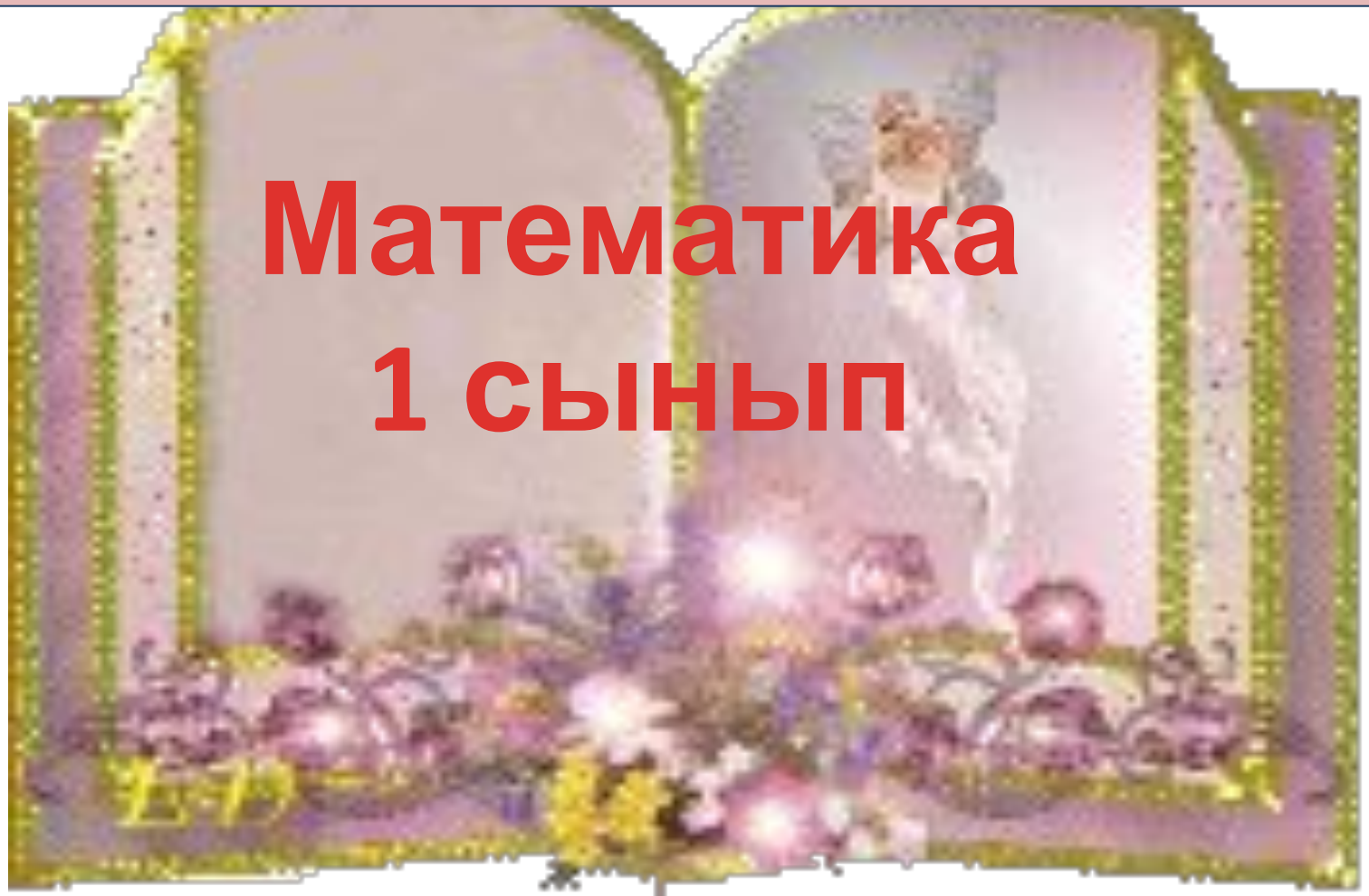

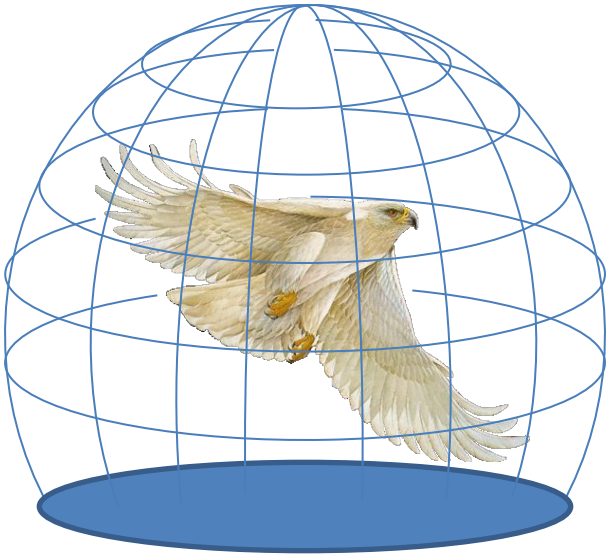

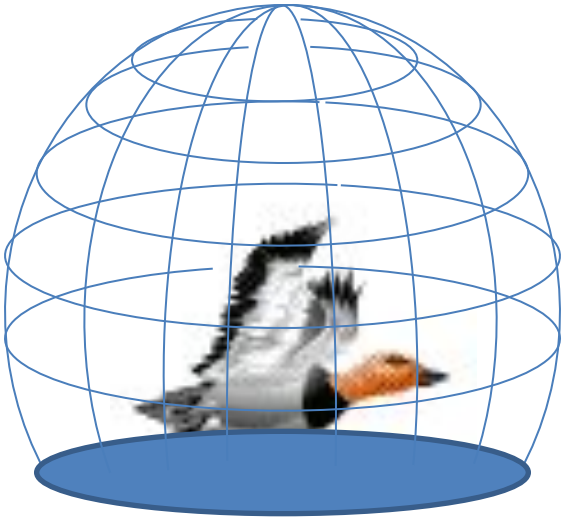

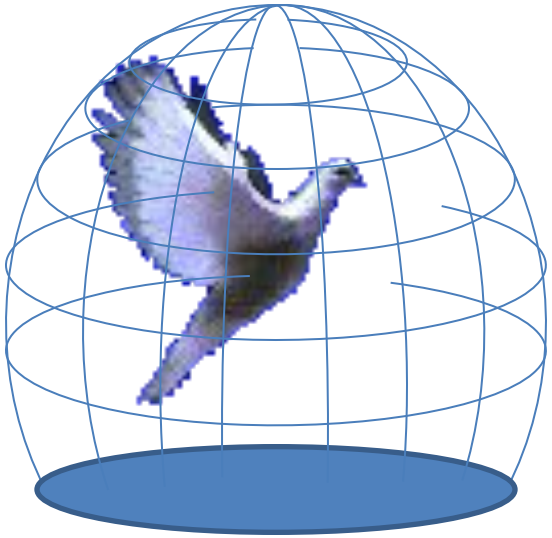

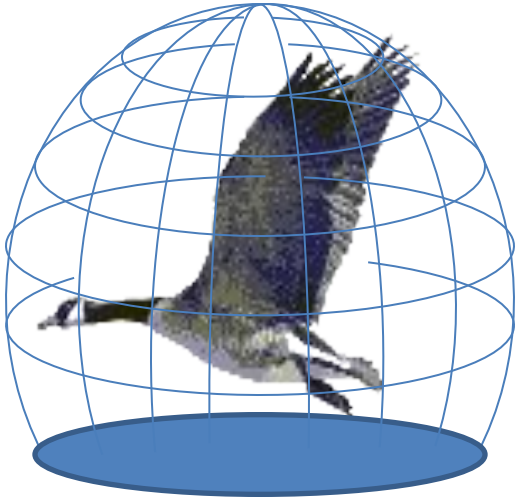

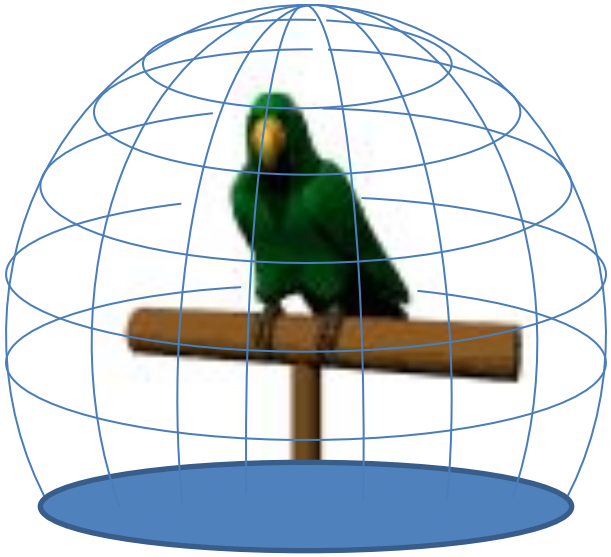

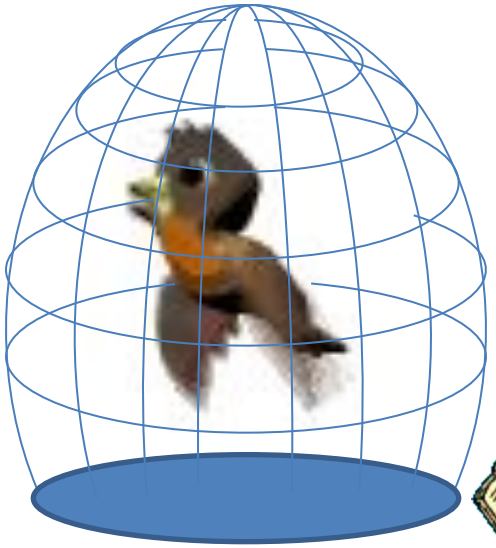

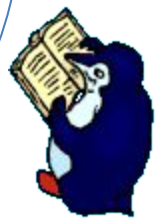

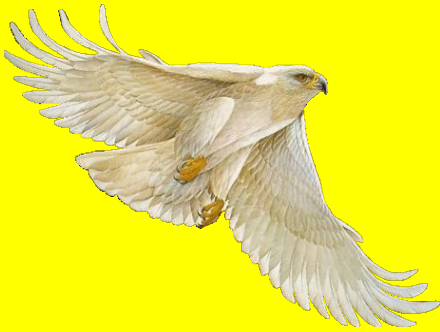

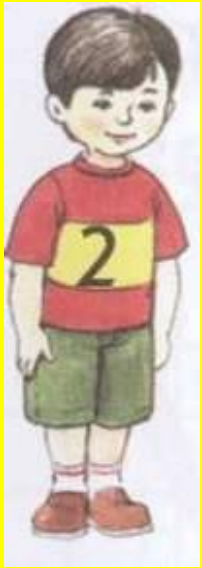
2

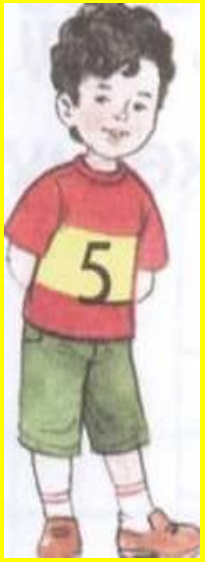
5

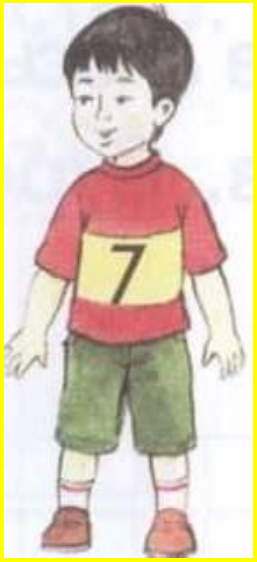
7

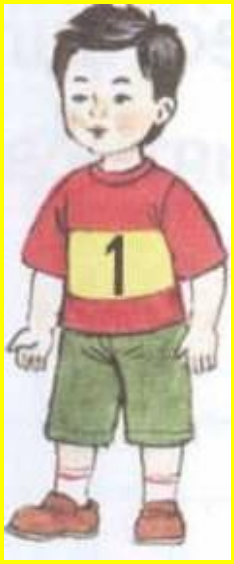
1

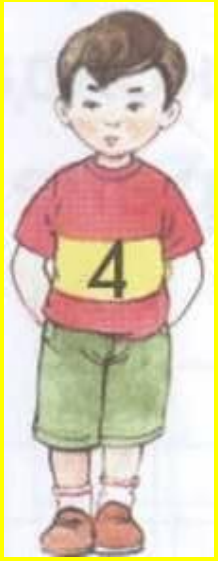
4

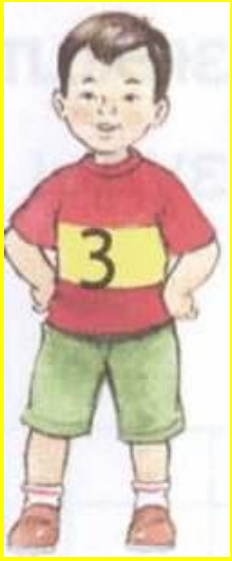
3

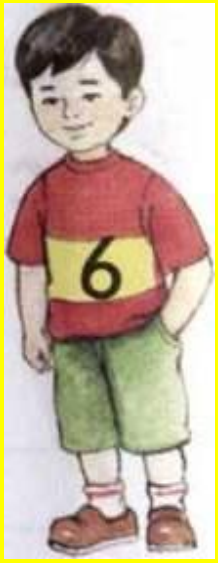
6

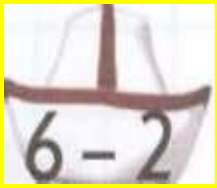
6 – 2

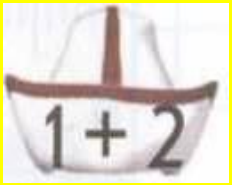
1 + 2

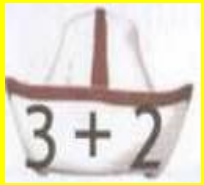
3 + 2

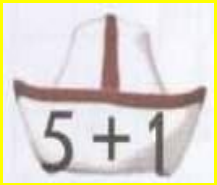
5 + 1

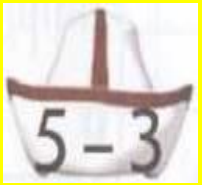
5 – 3

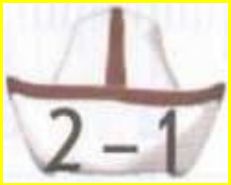
2 – 1

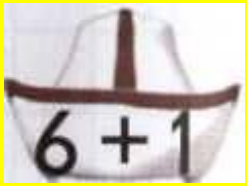
6 + 1

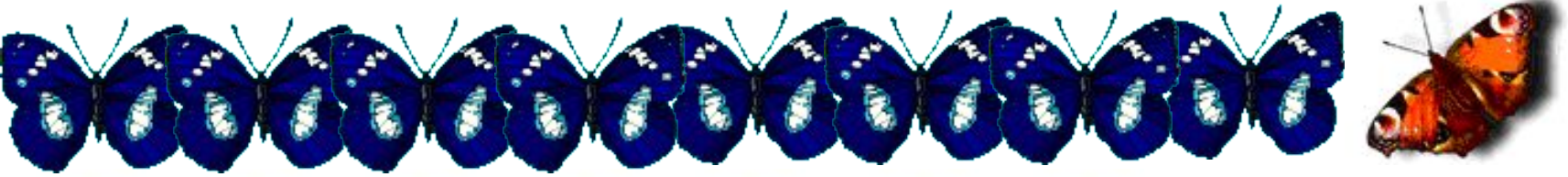

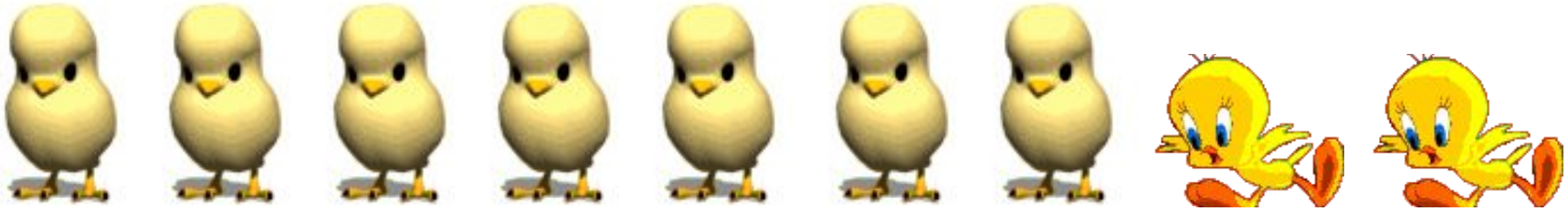

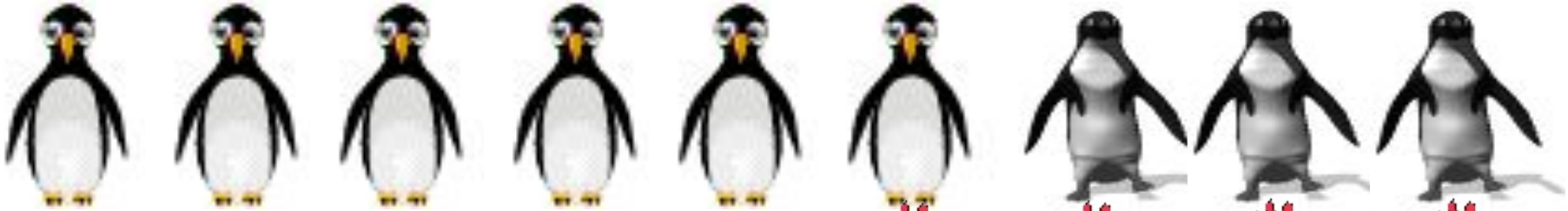

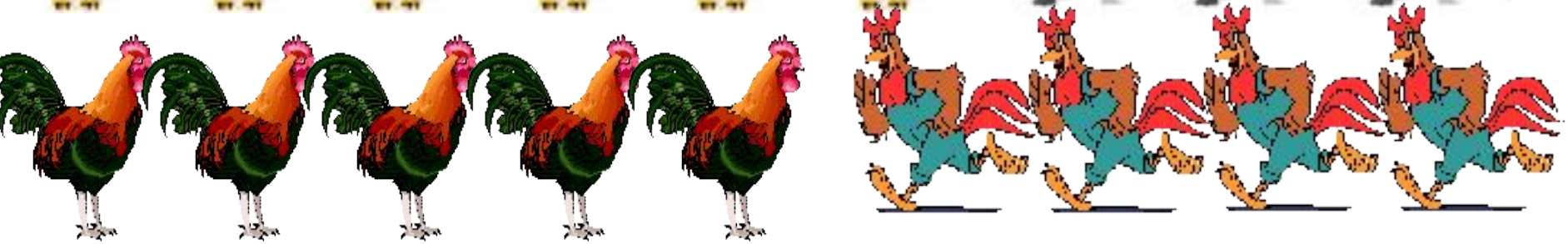

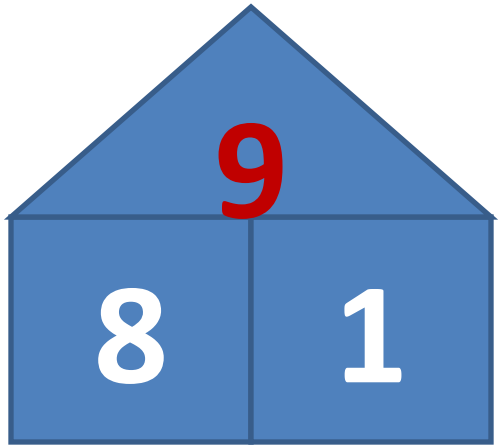
9
8
1

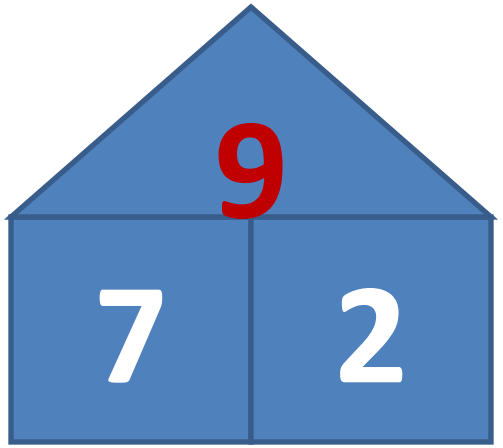
9
7
2

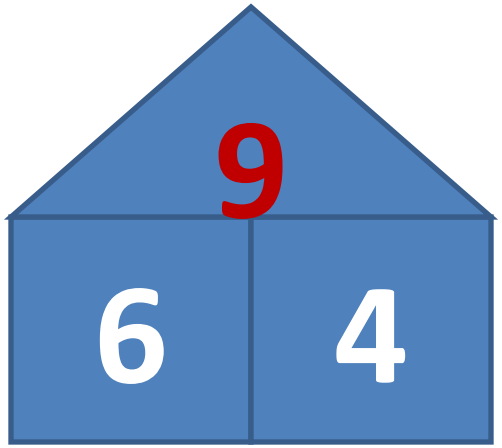
9
6
4

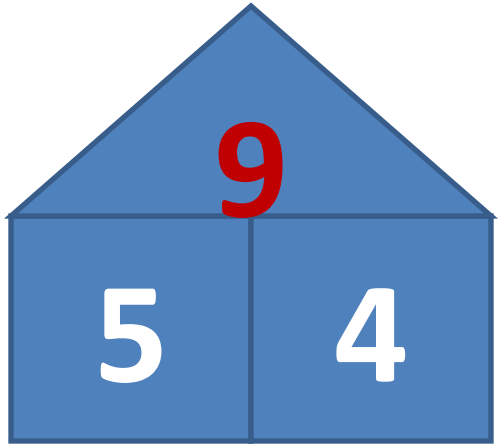
9
5
4

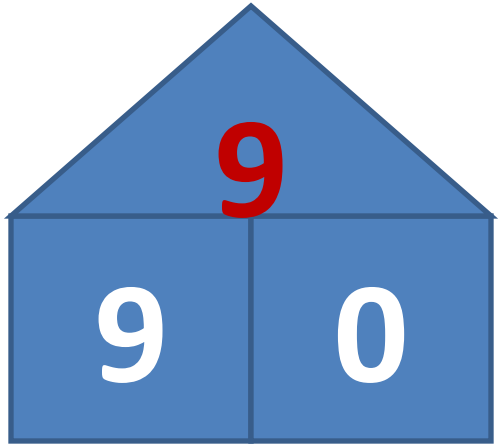
9
9
0

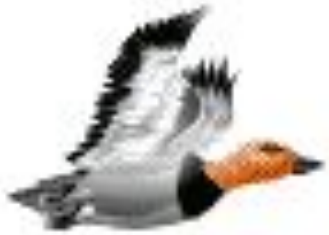

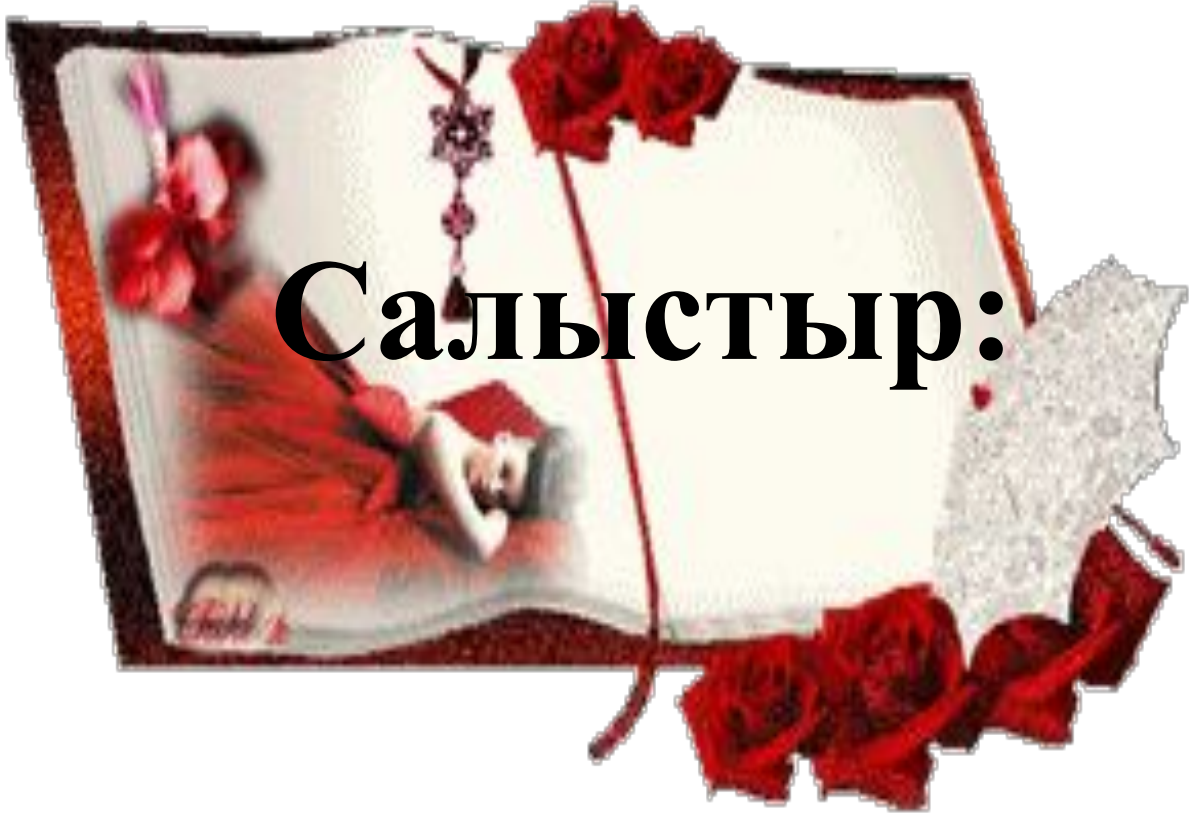

Салыстыр:

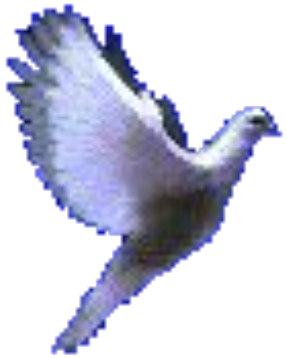

9 3+5 9 8-3 9-3

7

8 9 4+2 9 7-1 8-1

Өрнектер құрастыр:

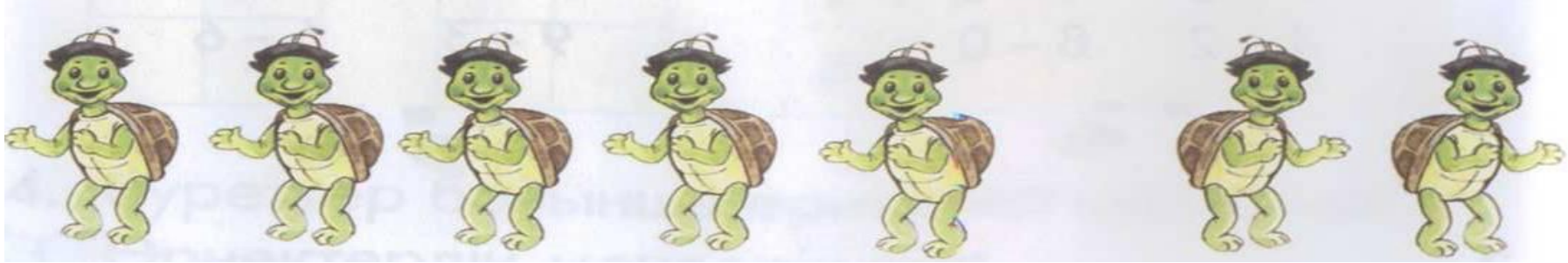

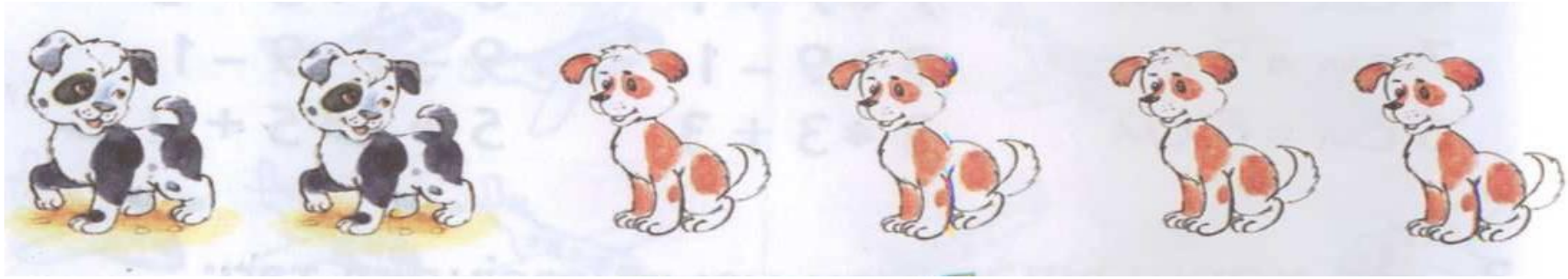

□ − □ = □

□ + □ = □

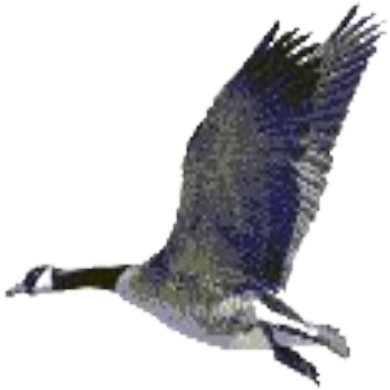

Теңсіздіктер құрастыр:

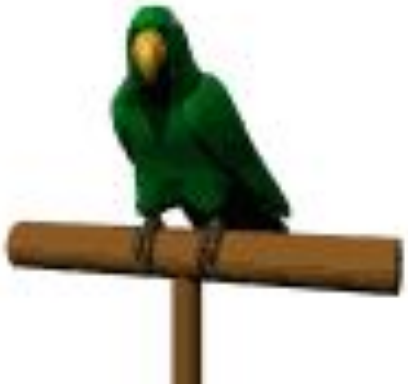

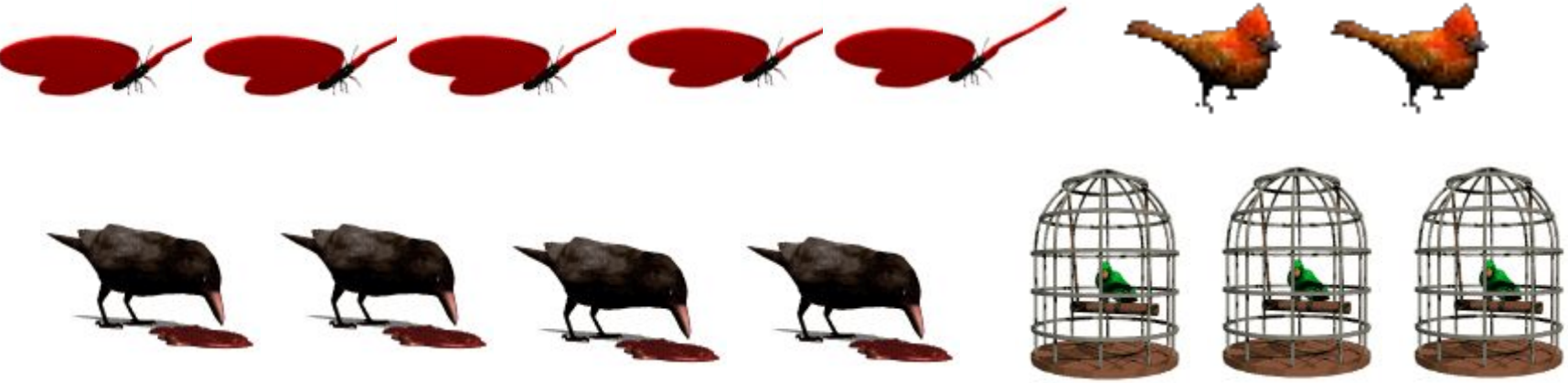

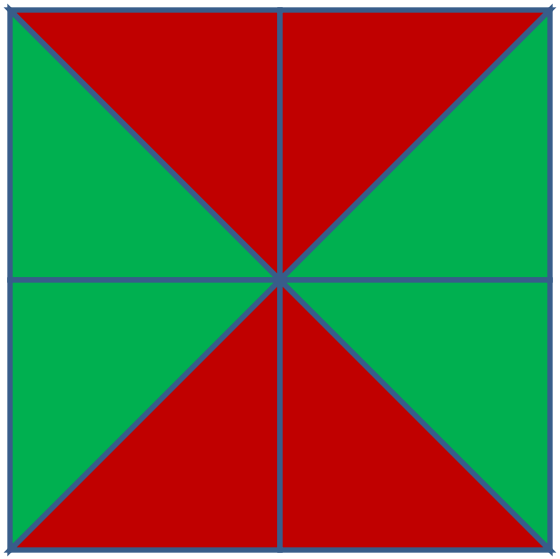

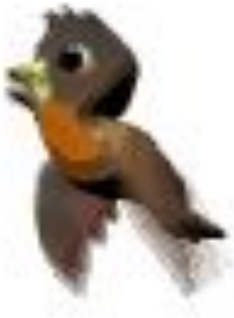

Шаршының бөліктерін тауып құра:

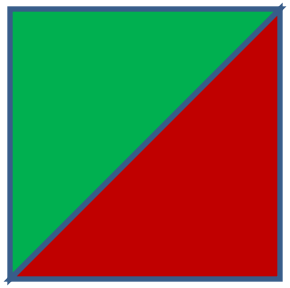

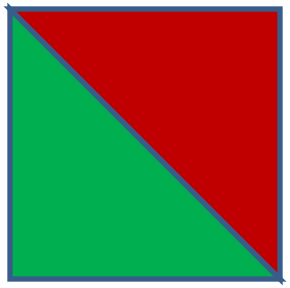

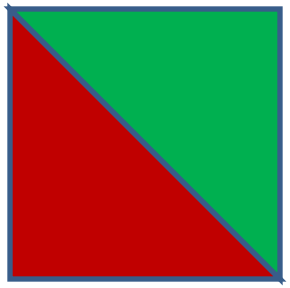

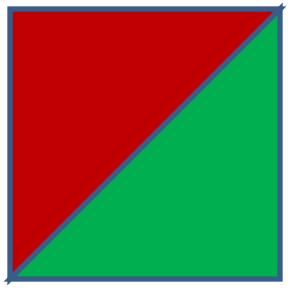

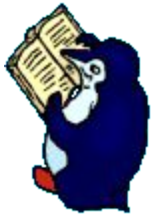

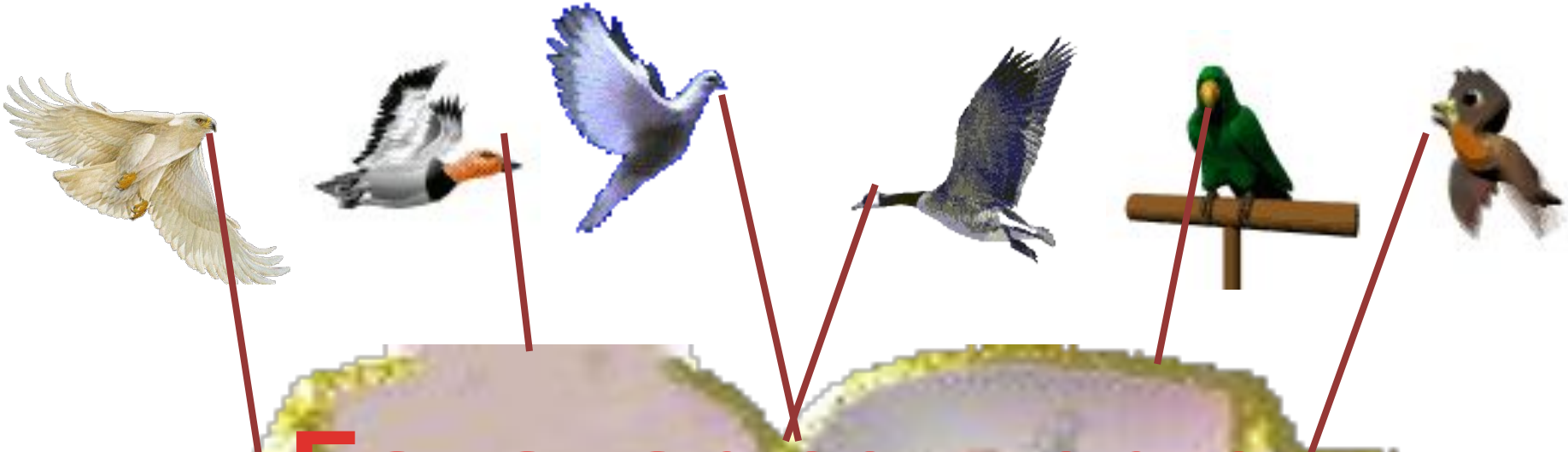

Балалар сендерге рахмет!
Қоршаған ортаны қорғай білейік!

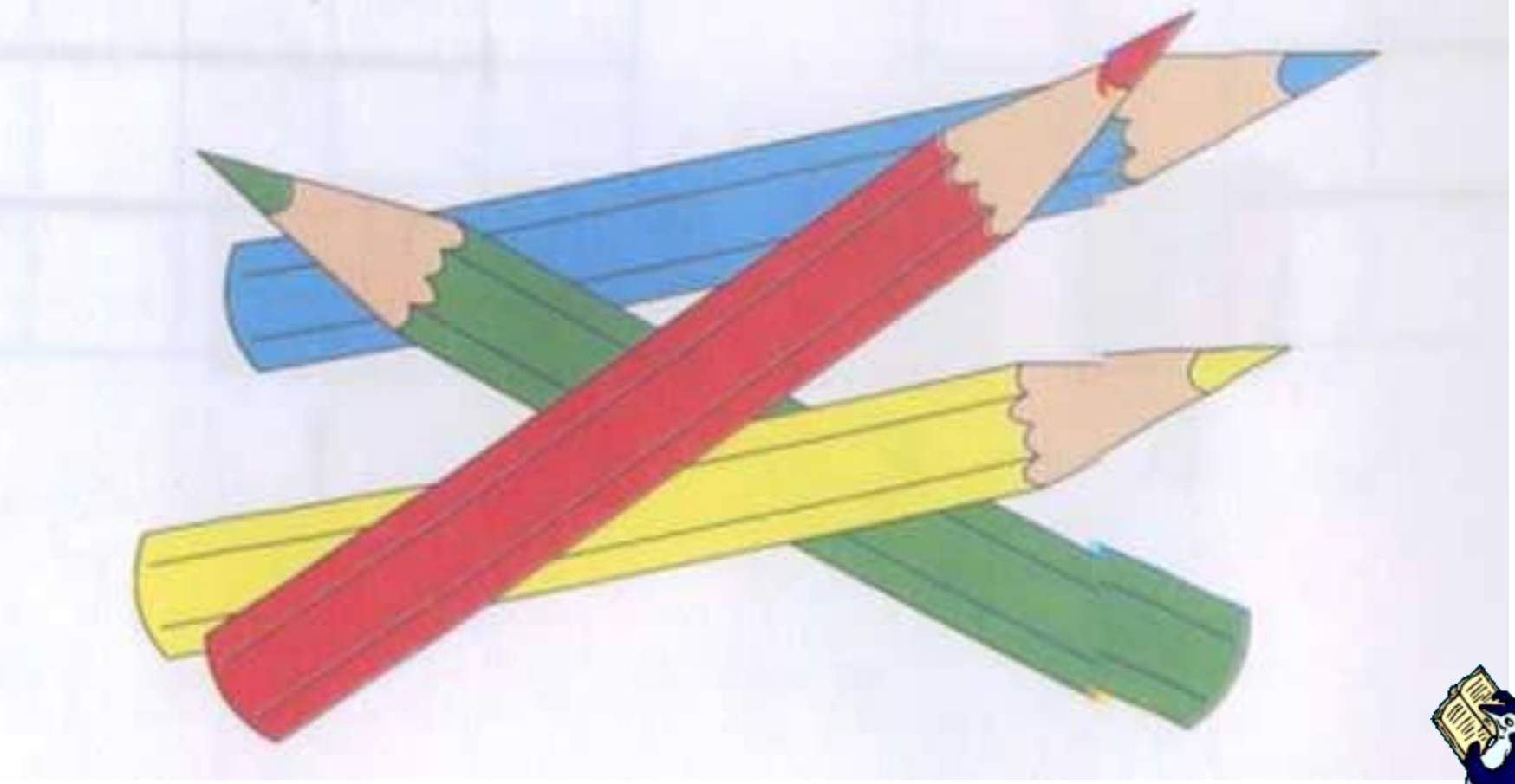

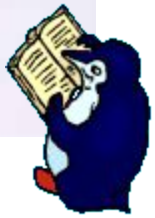

ҮСТЕЛДІҢ ҮСТІНЕ ЕҢ БІРІНШІ ҚАНДАЙ ҚАРЫНДАШ ҚОЙЫЛДЫ? ЕКІНШІ ШЕ? ҮШІНШІ ШЕ? ЕҢ СОҢЫНАН ҚАЙСЫСЫ ҚОЙЫЛДЫ?