ГЕОМЕТРИЧЕСКИЕ ФИГУРЫ

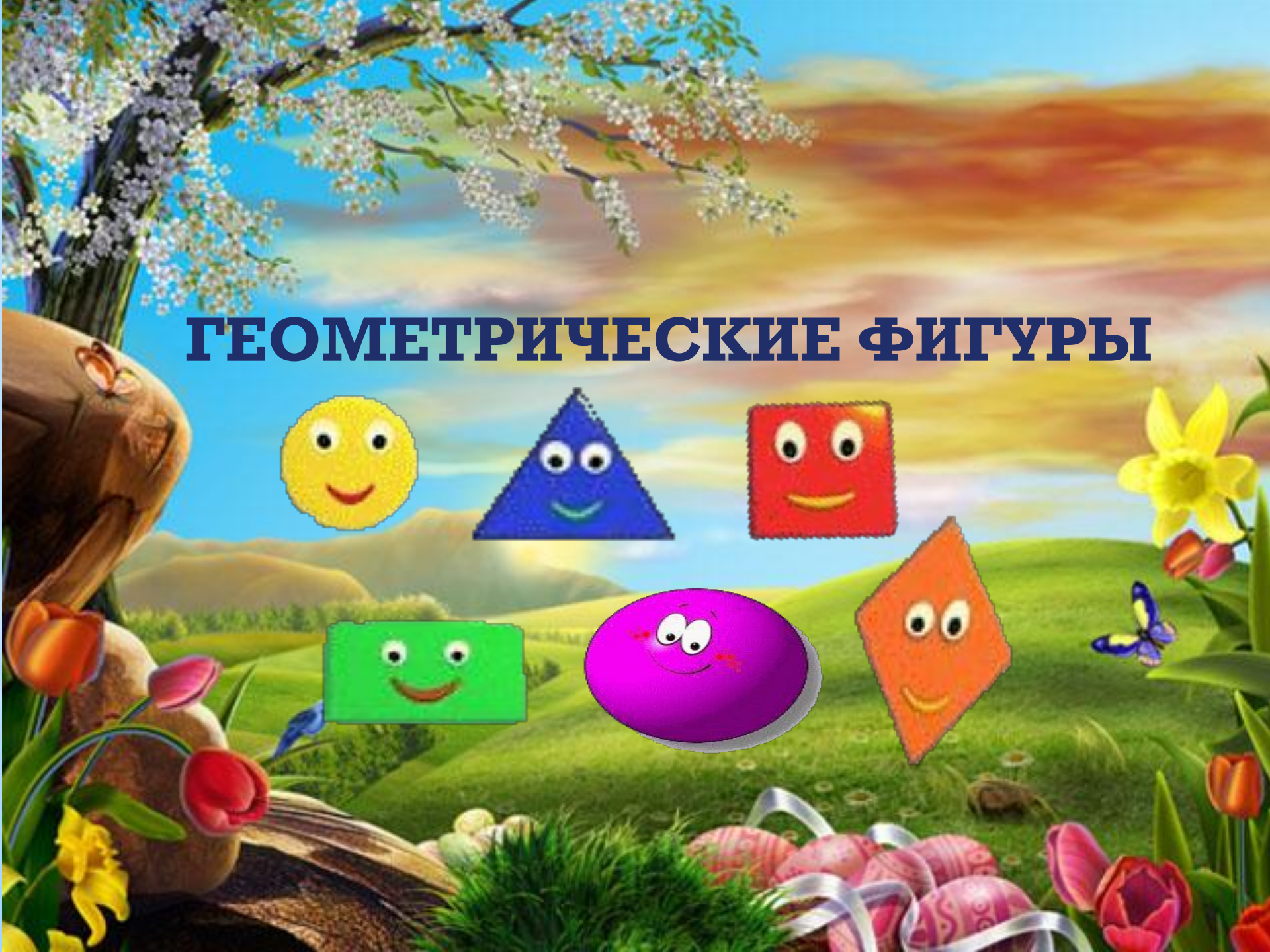

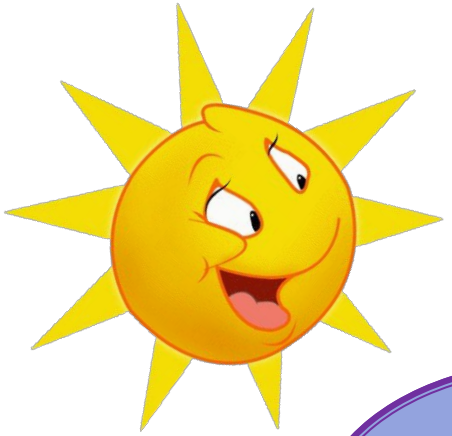

Сколько углов?

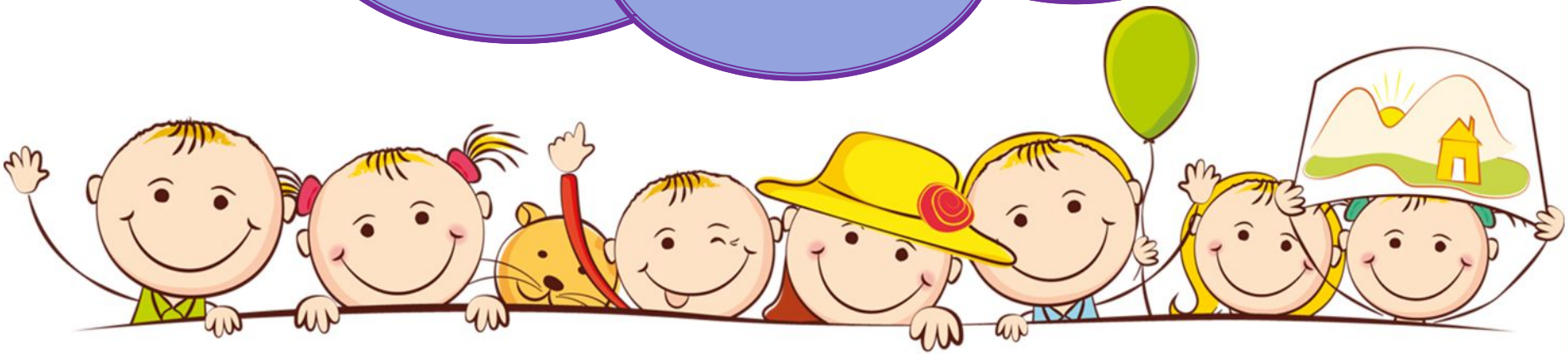

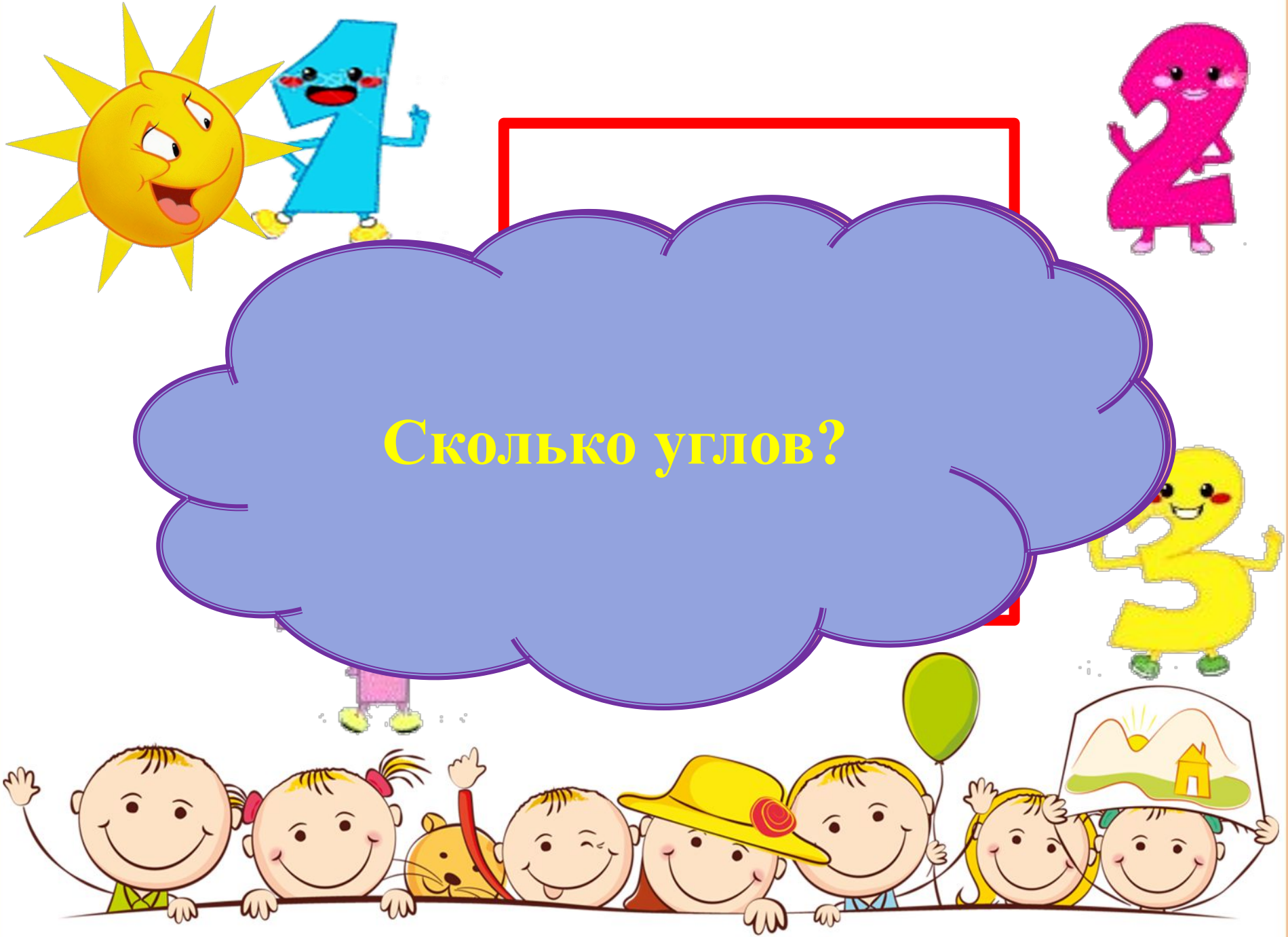
Сколько углов?

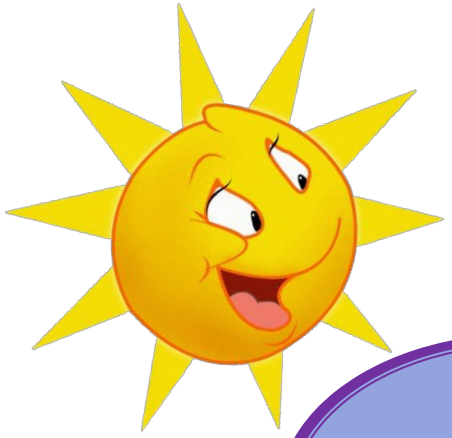

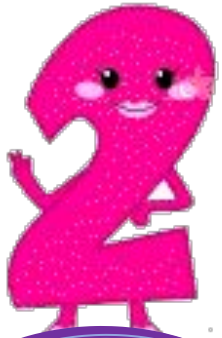

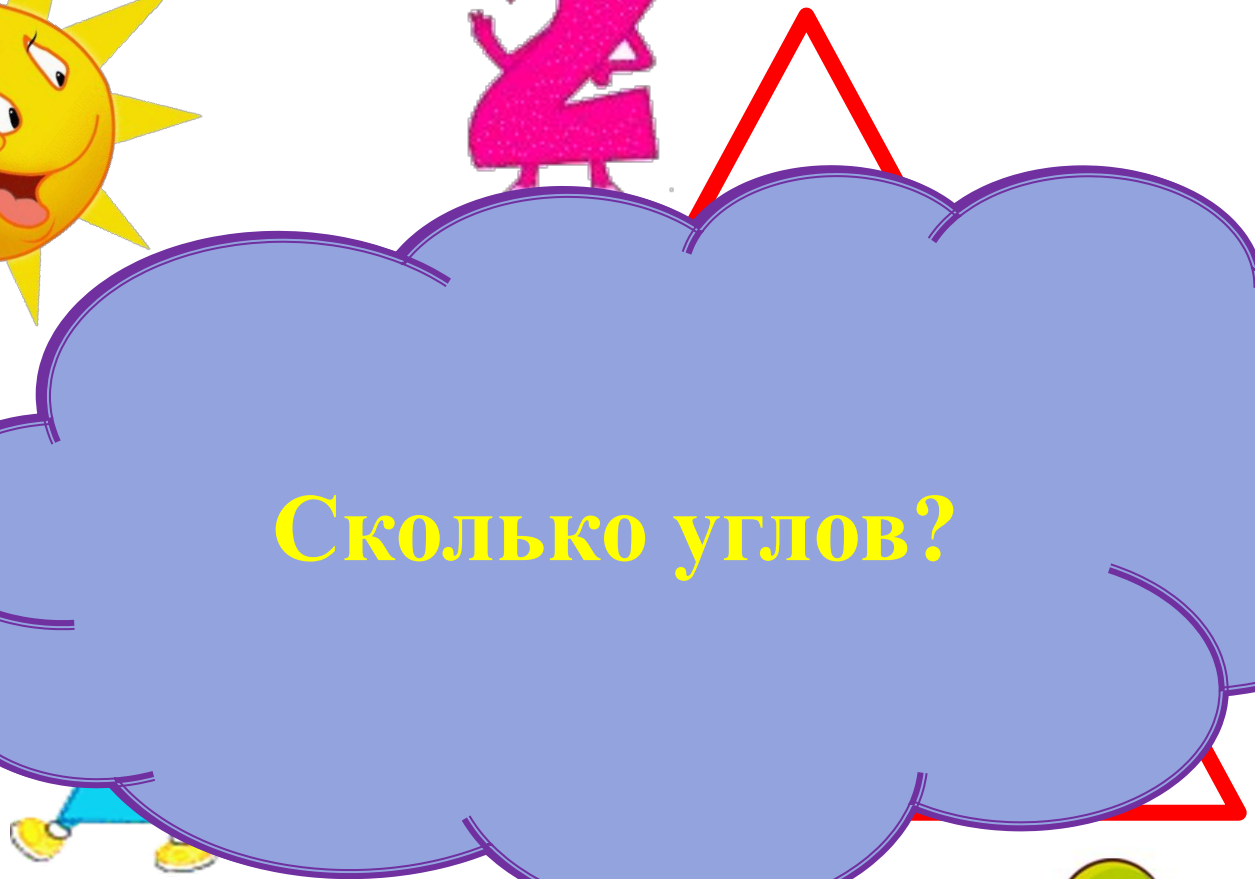

Сколько углов?

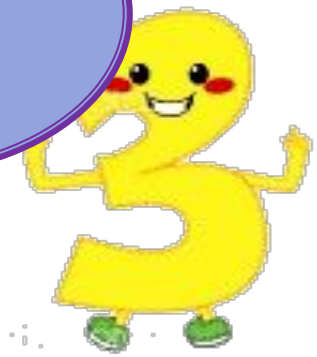

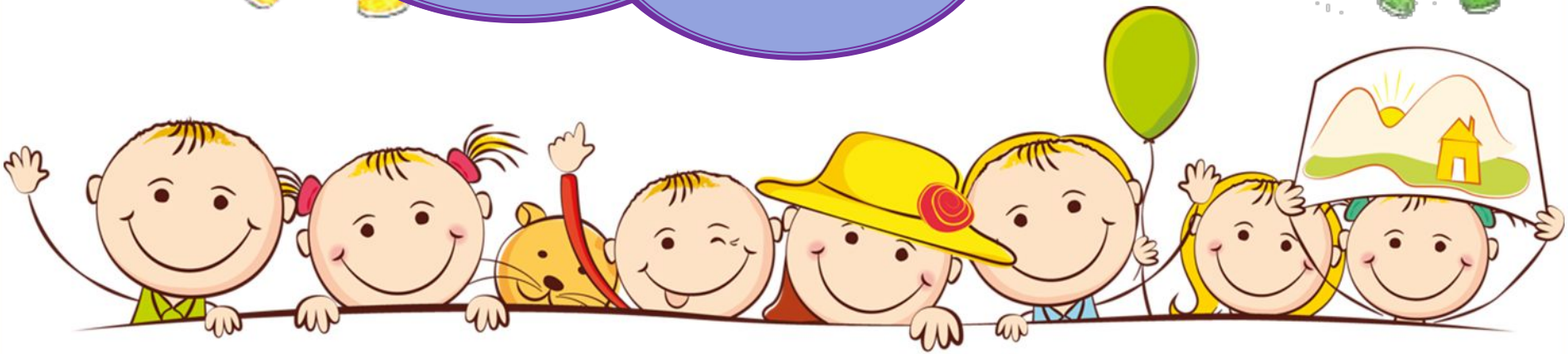

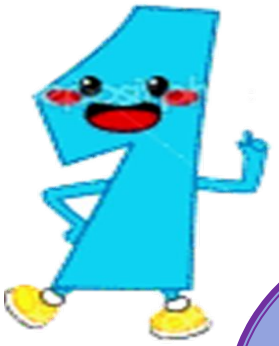

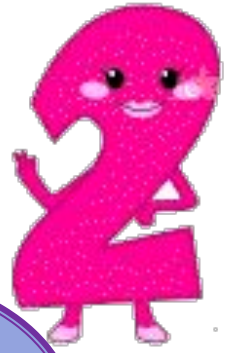

Чем отличается от квадрата?

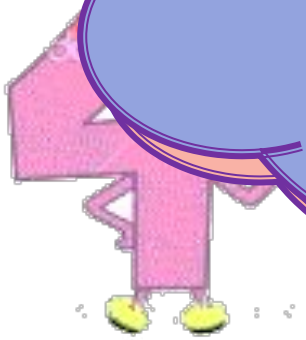

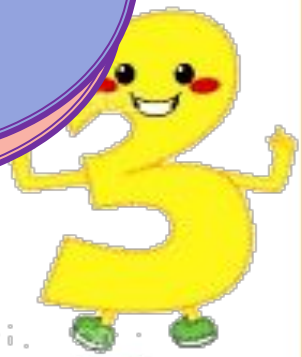

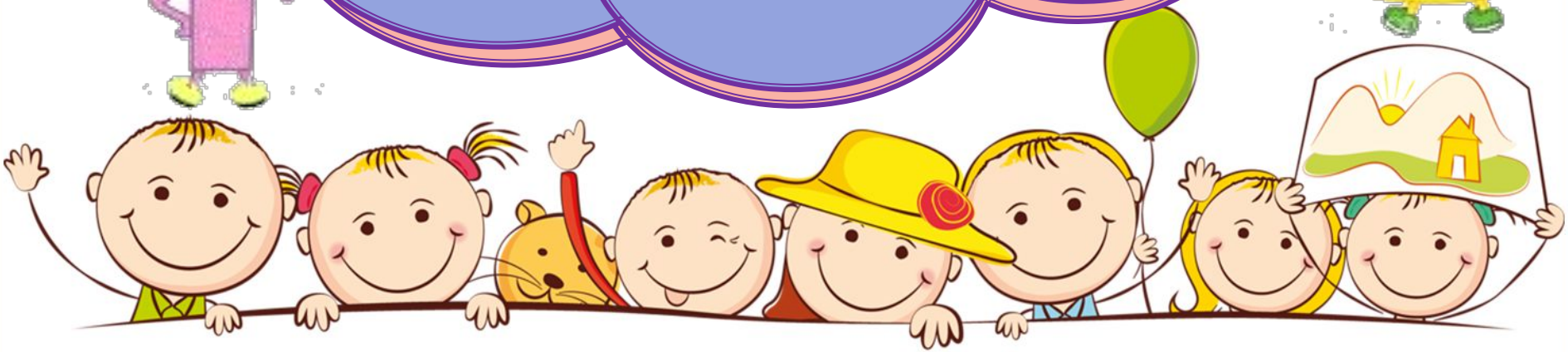

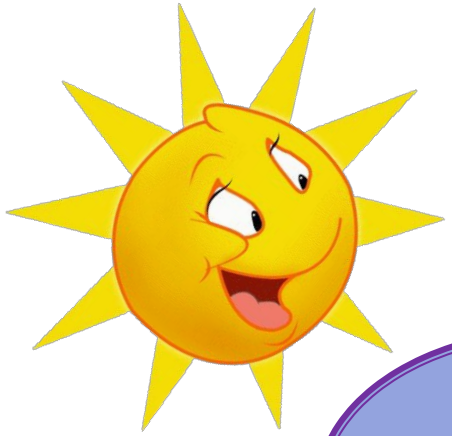

Чем отличается от круга?

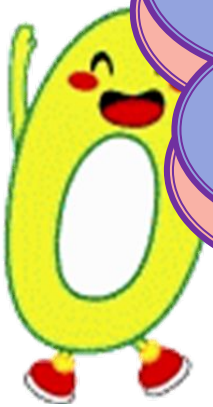

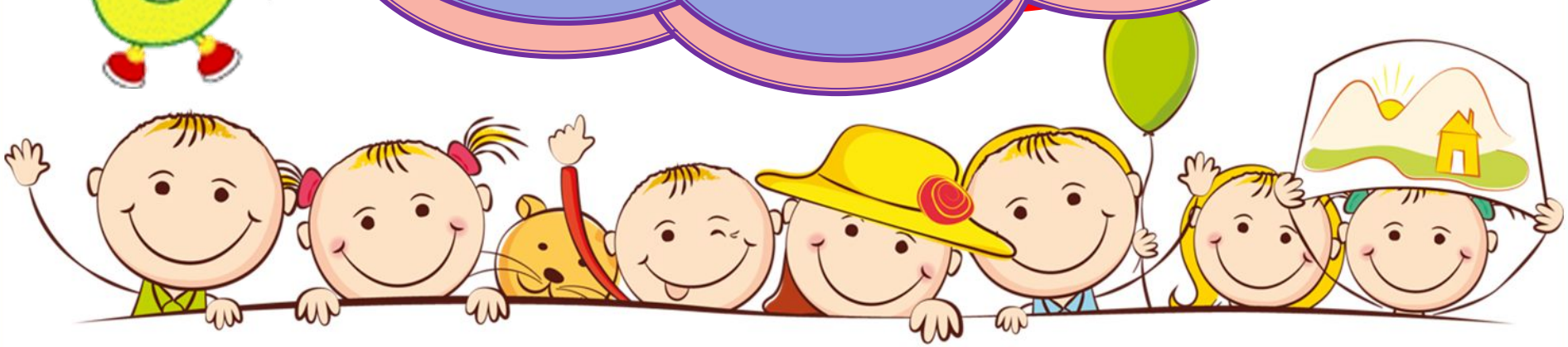

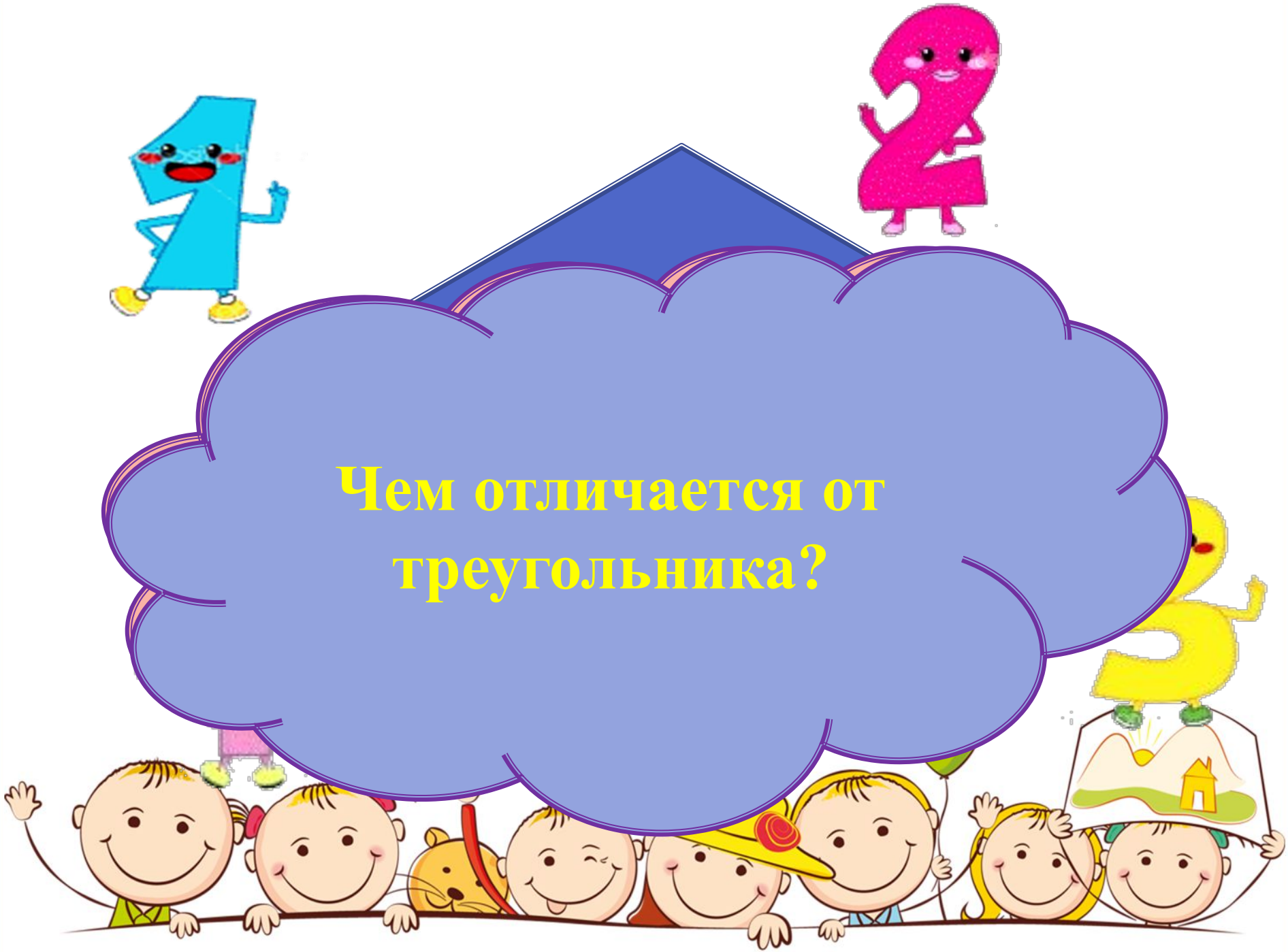

Чем отличается от треугольника?

ИГРА НА НАХОЖДЕНИЕ ПРЕДМЕТОВ ПОХОЖИХ НА ОПРЕДЕЛЕННУЮ ФИГУРУ

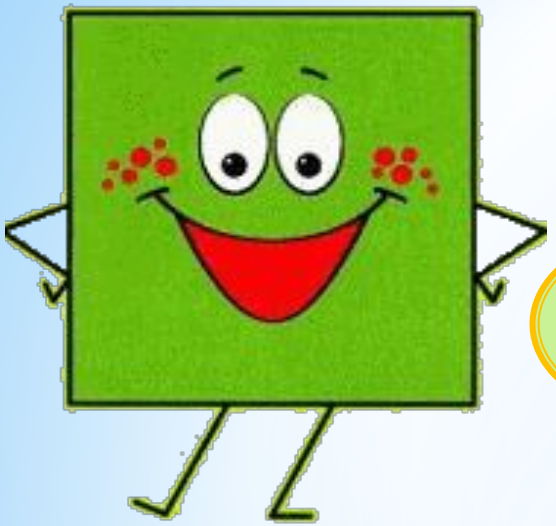

Что похоже на квадрат ?

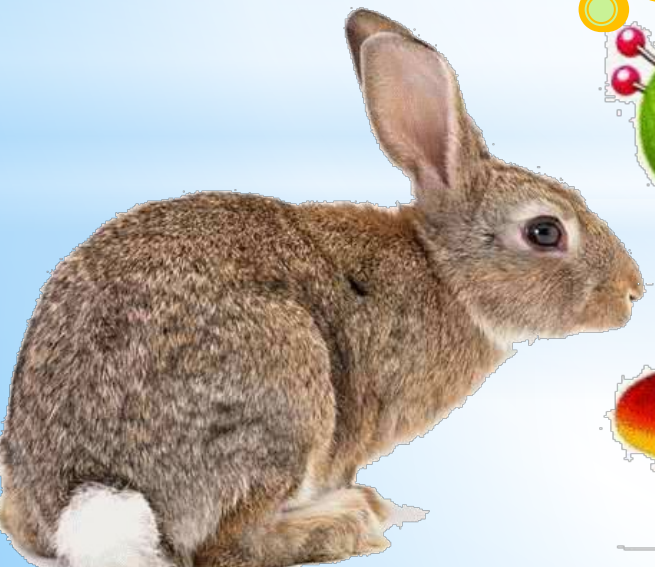

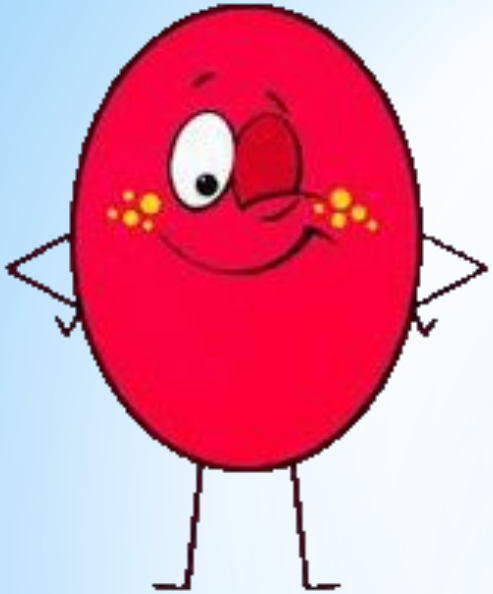

Что похоже на овал ?

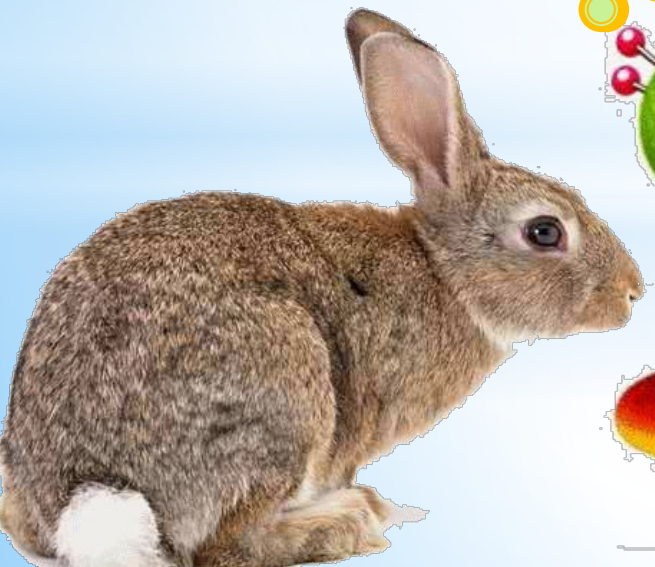

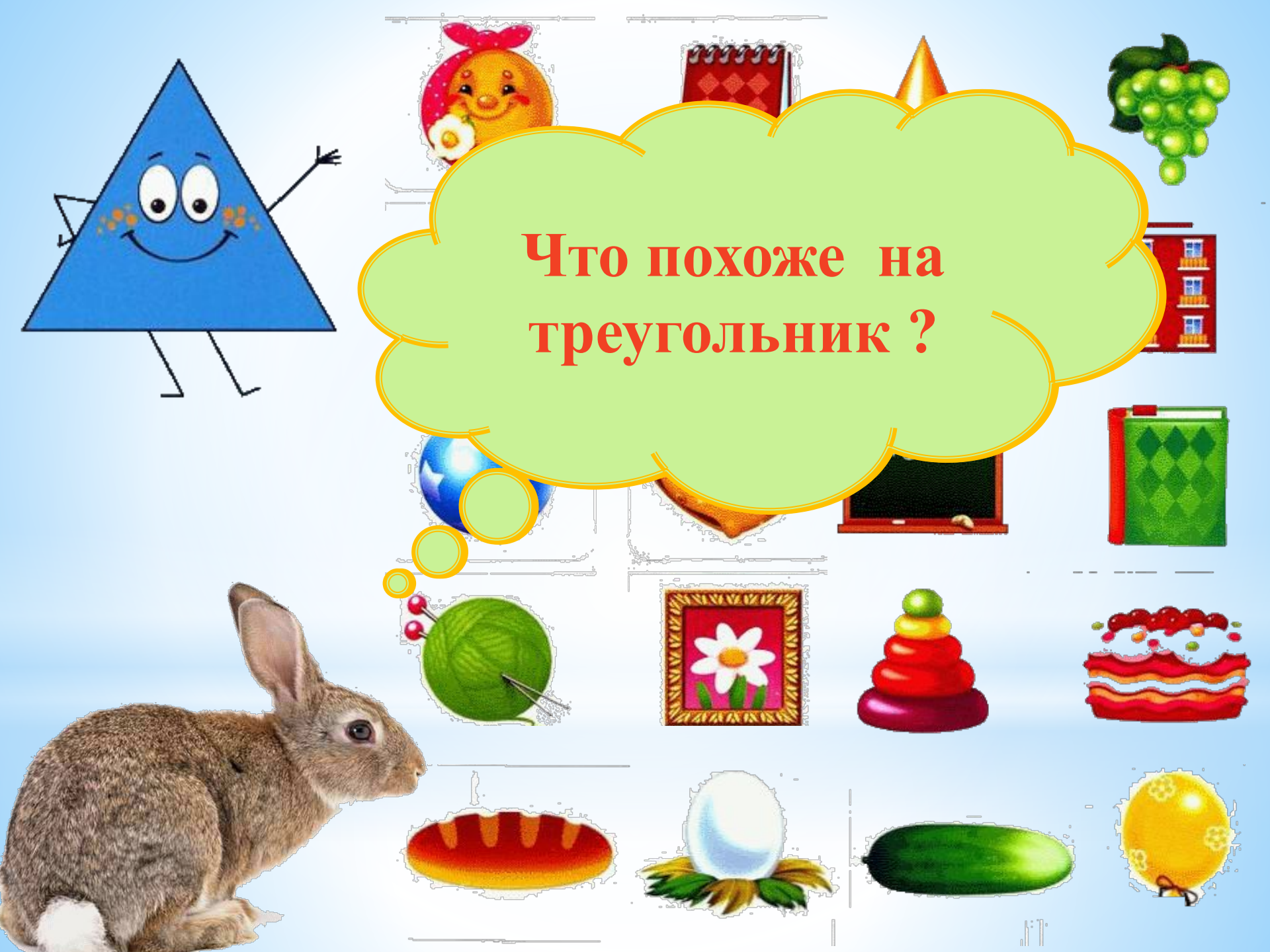

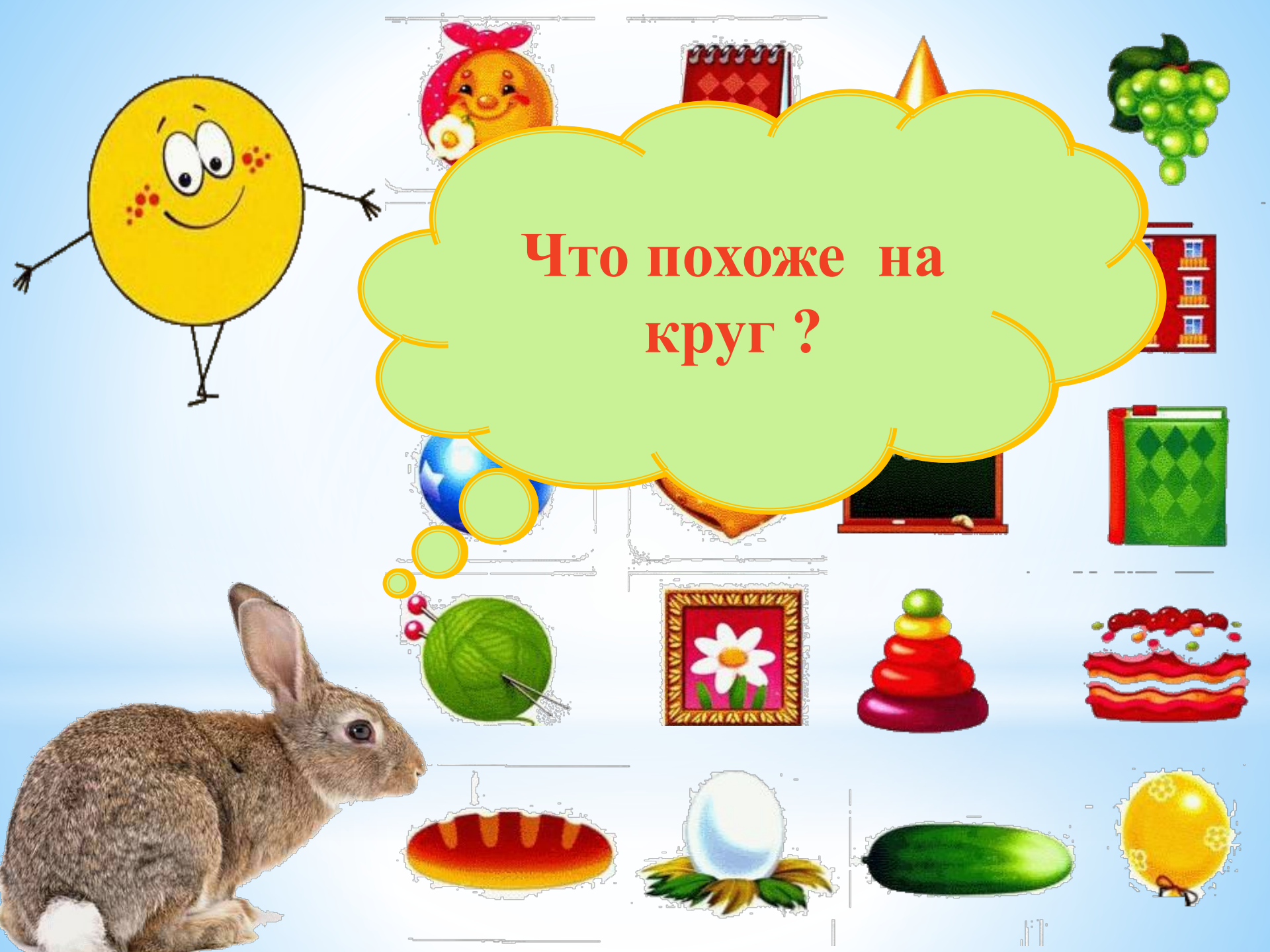

Что похоже на треугольник ?

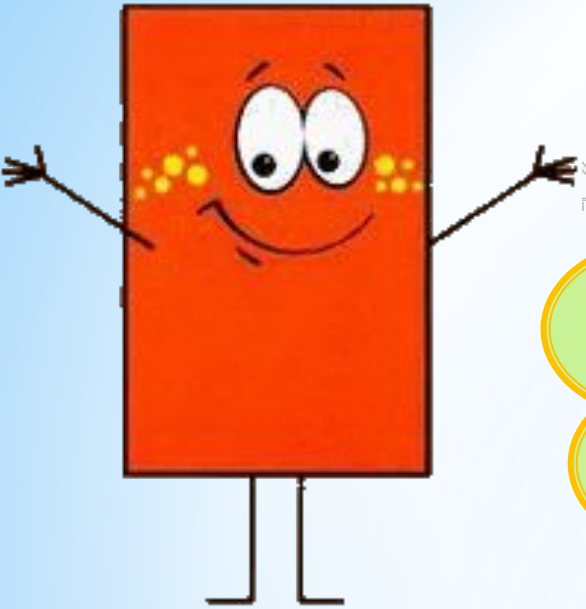

Что похоже на
круг ?

Что похоже на прямоугольник?

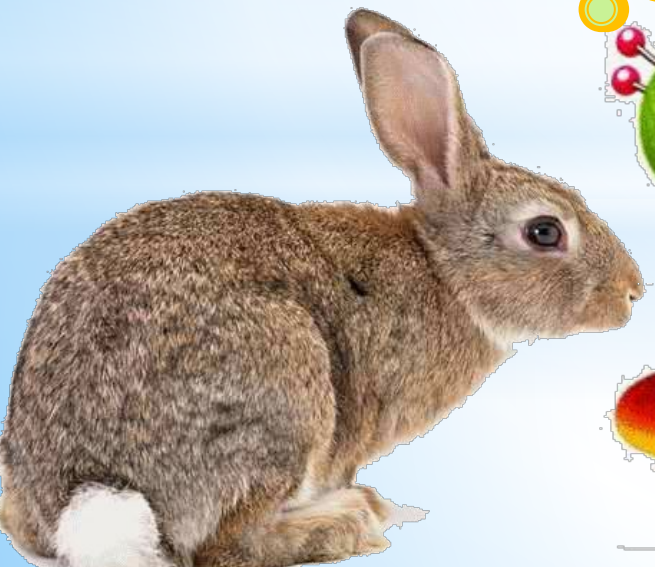

Нахождение объёмных фигур

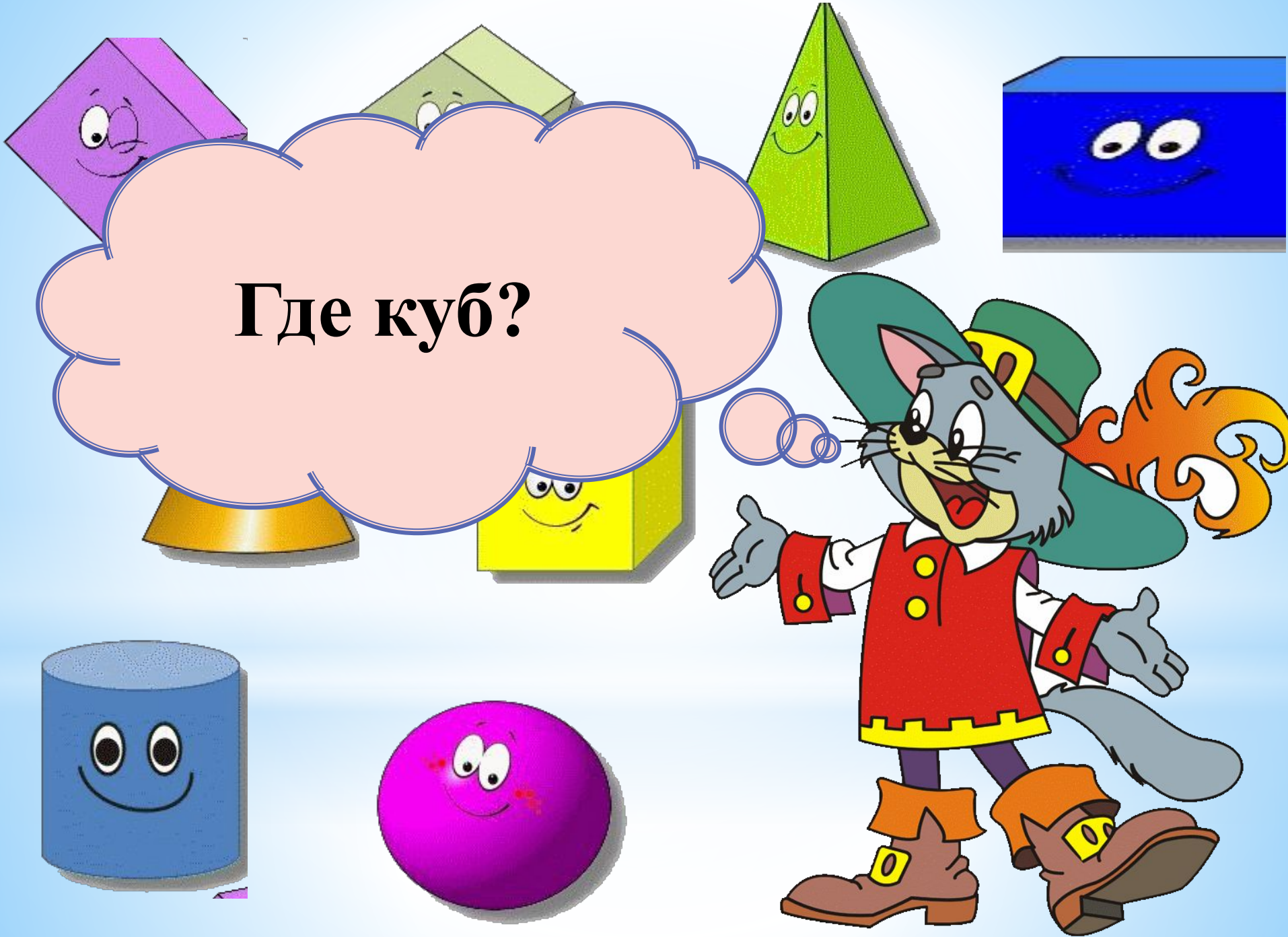

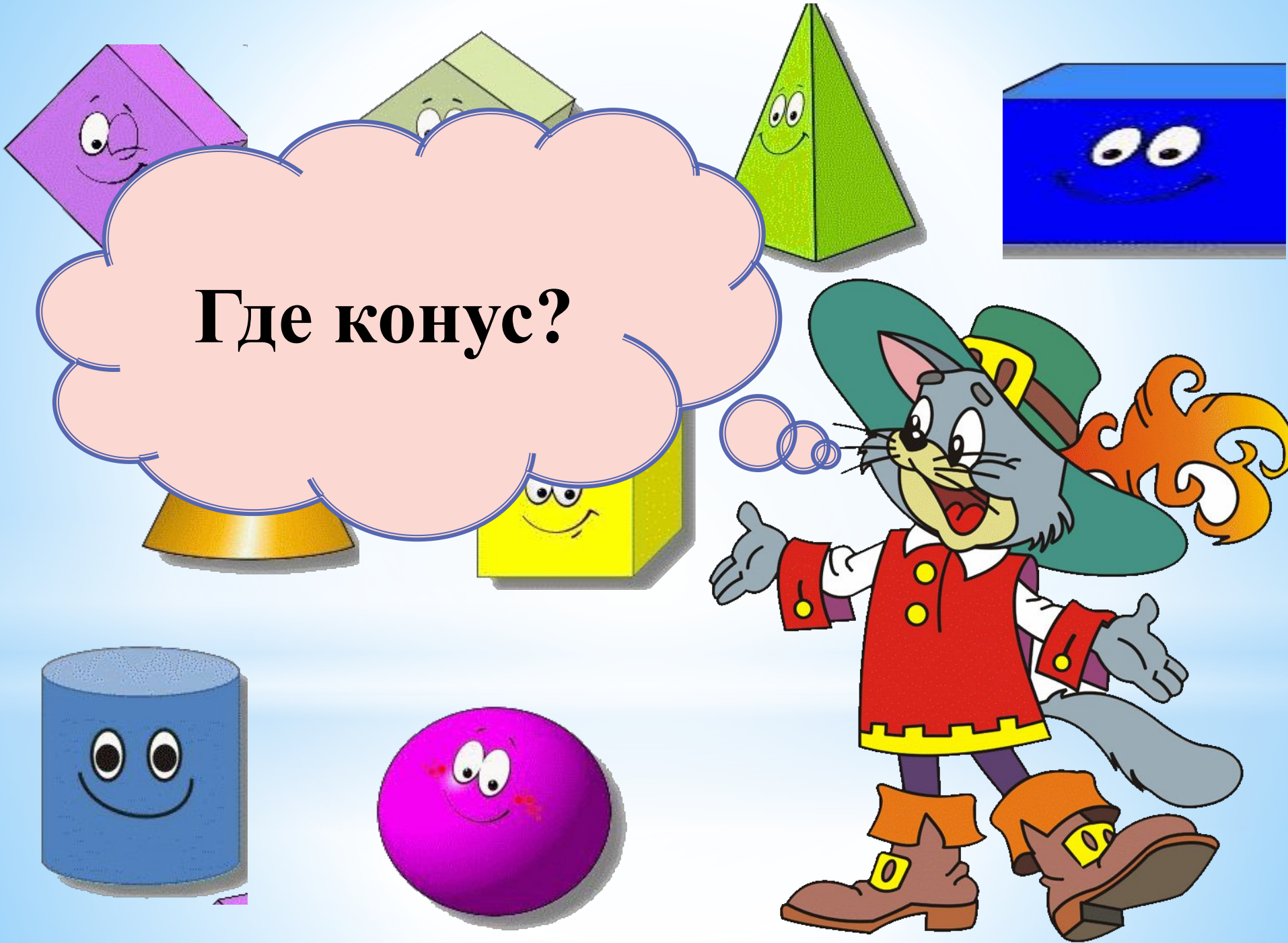

Где куб?

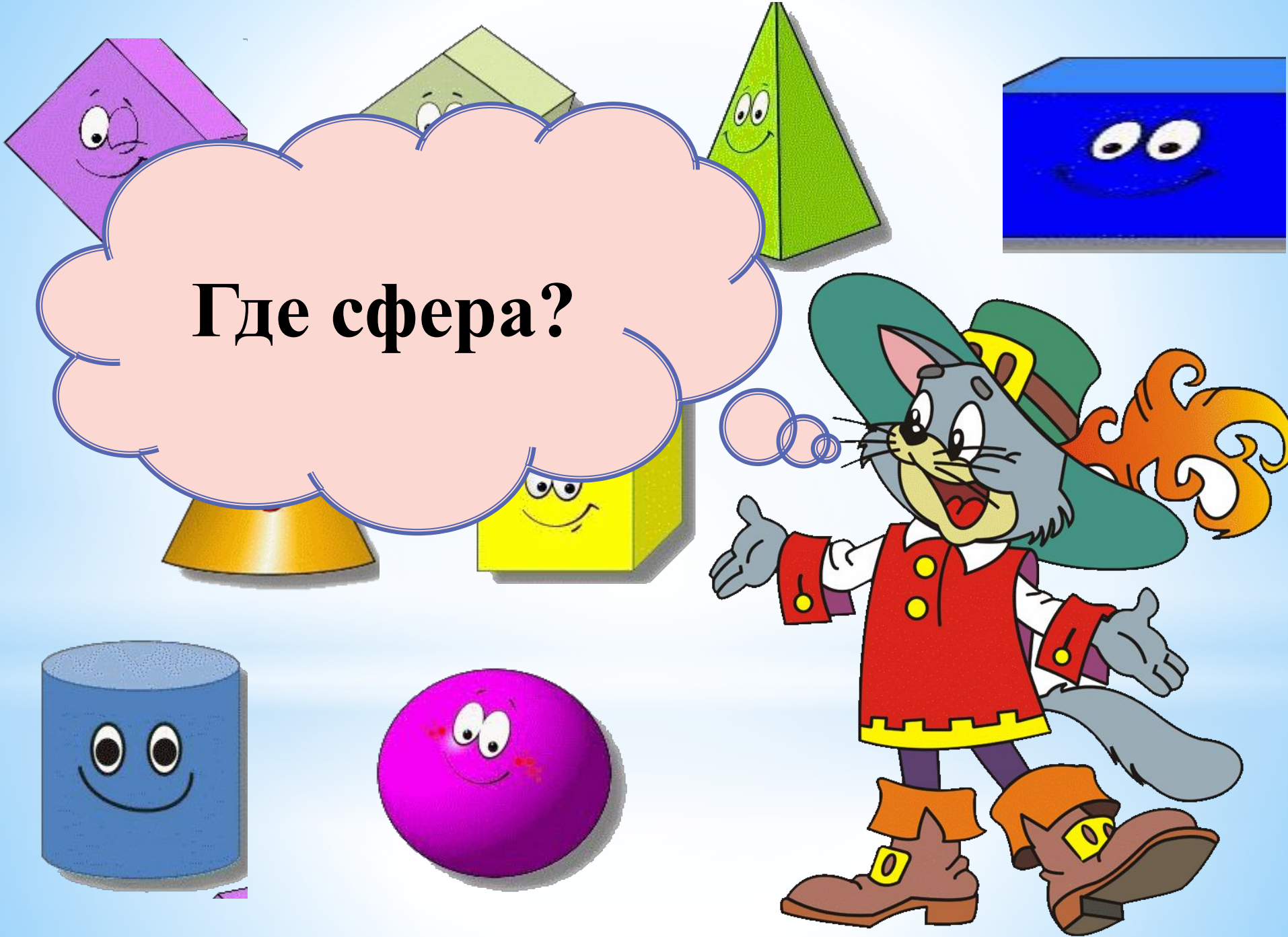

Где конус?

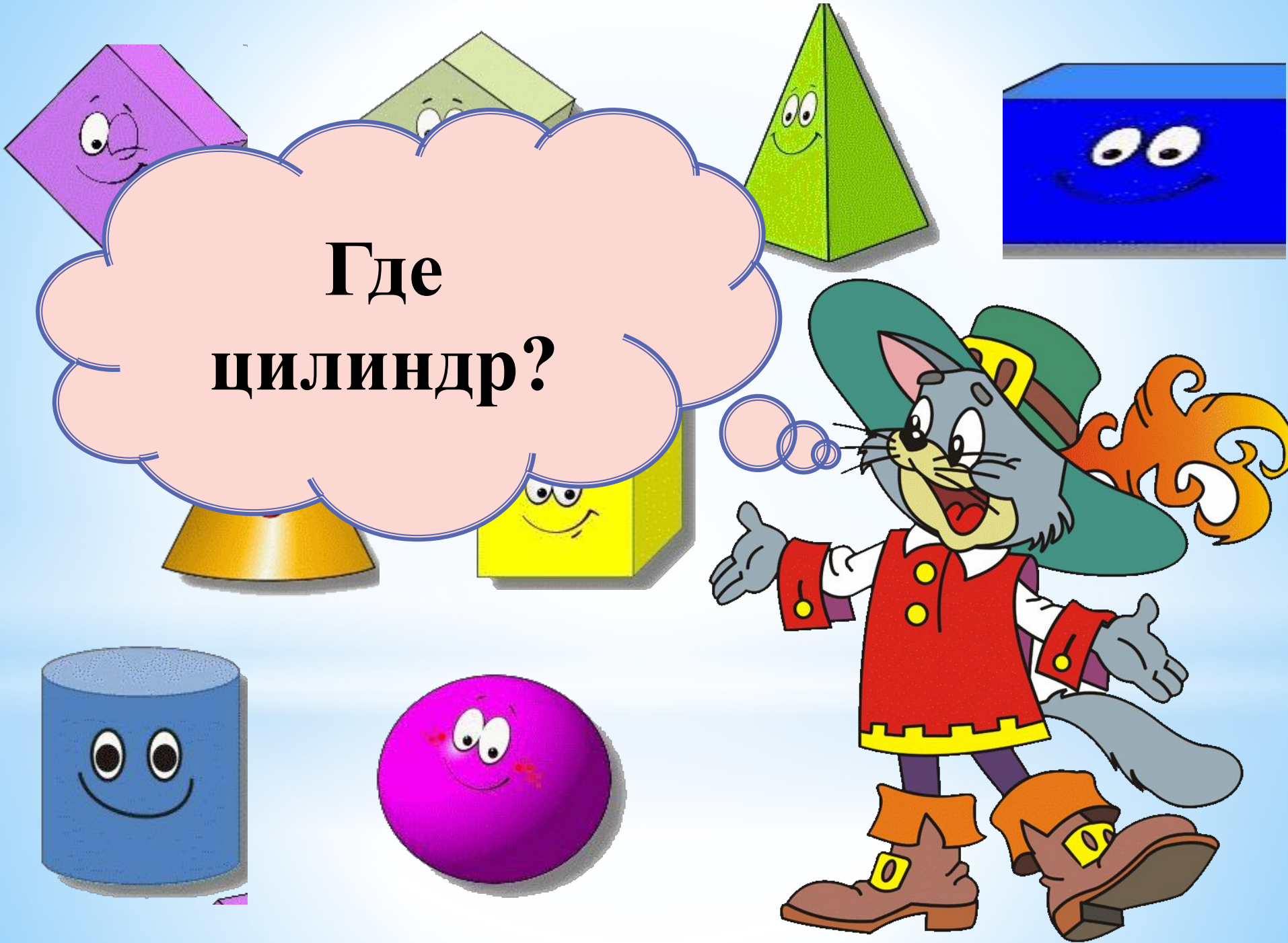

Где сфера?

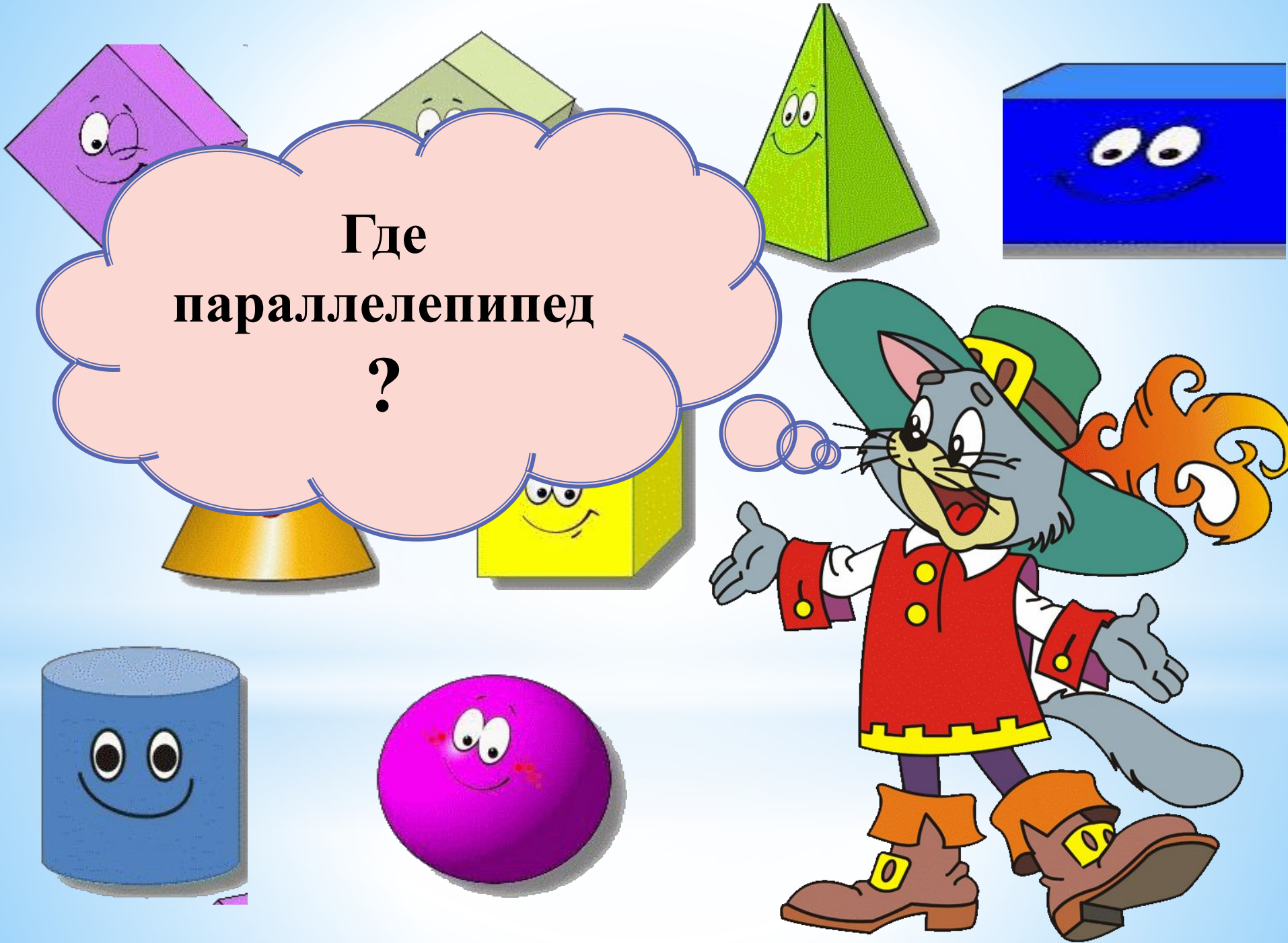

Где
цилиндр?

Где параллелепипед ?

СООТНЕСЕНИЕ ЦИФР И ФИГУР

У каких фигур нет углов ?

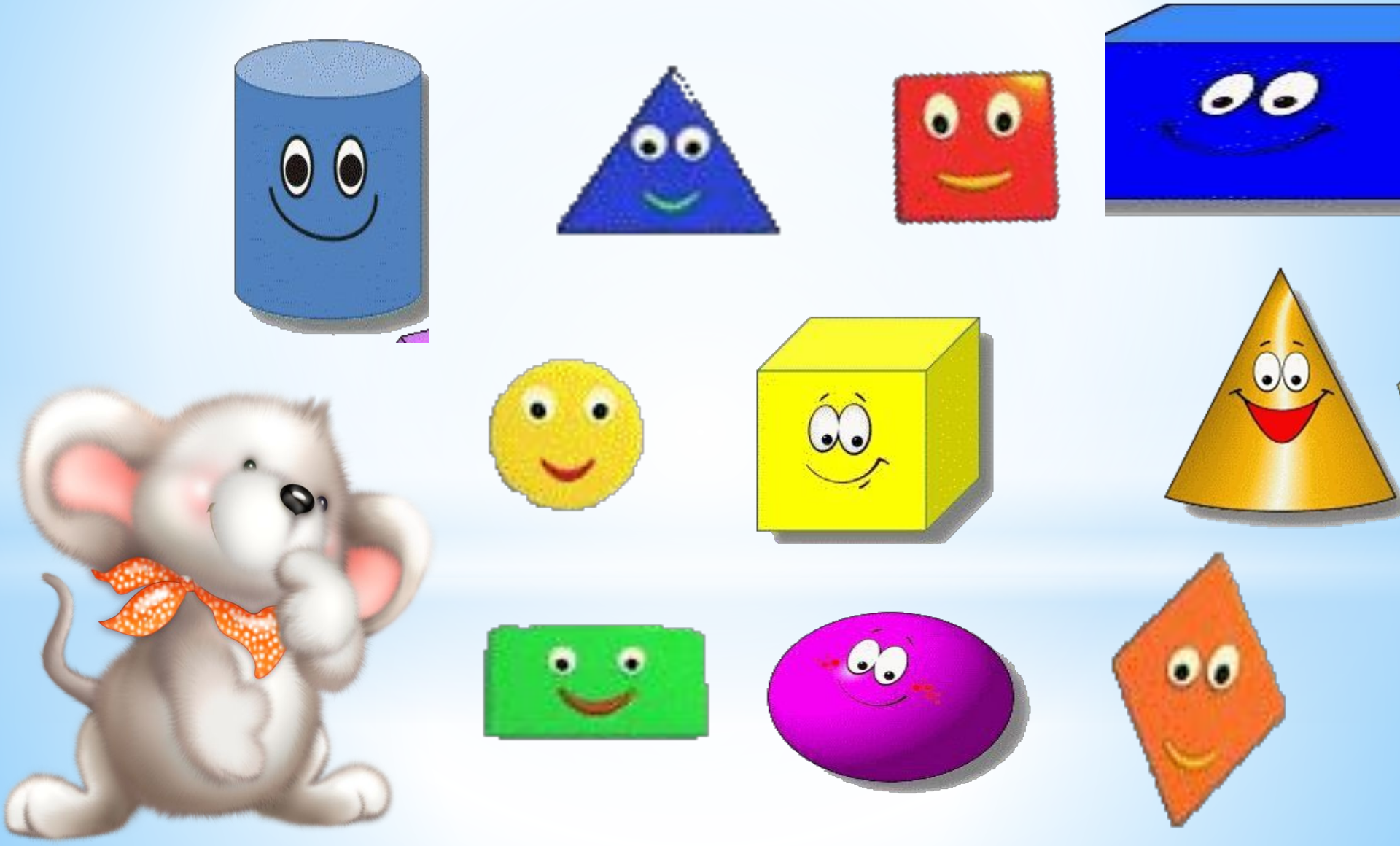

У каких фигур угол ?

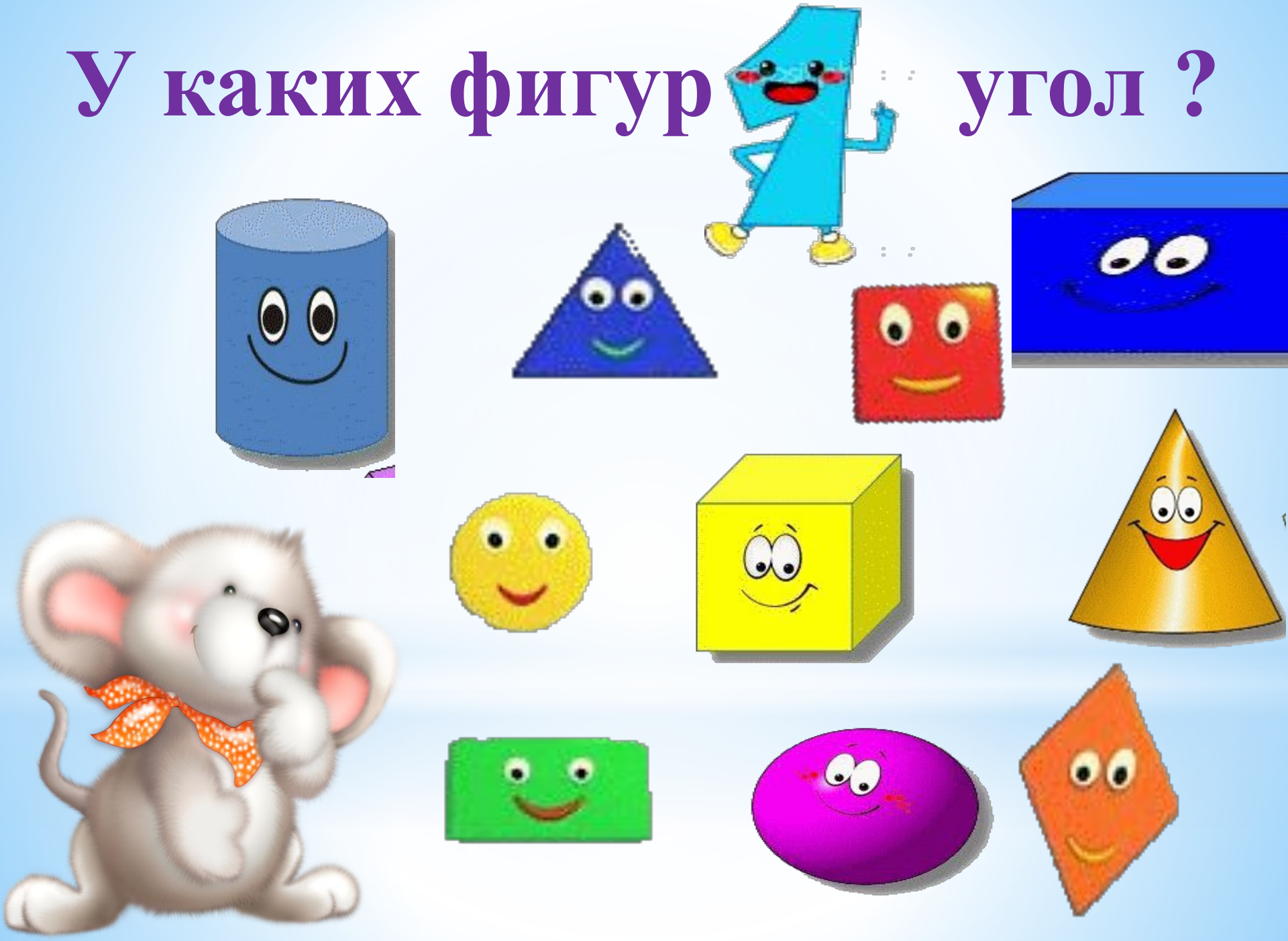

У каких фигур 3 угла ?

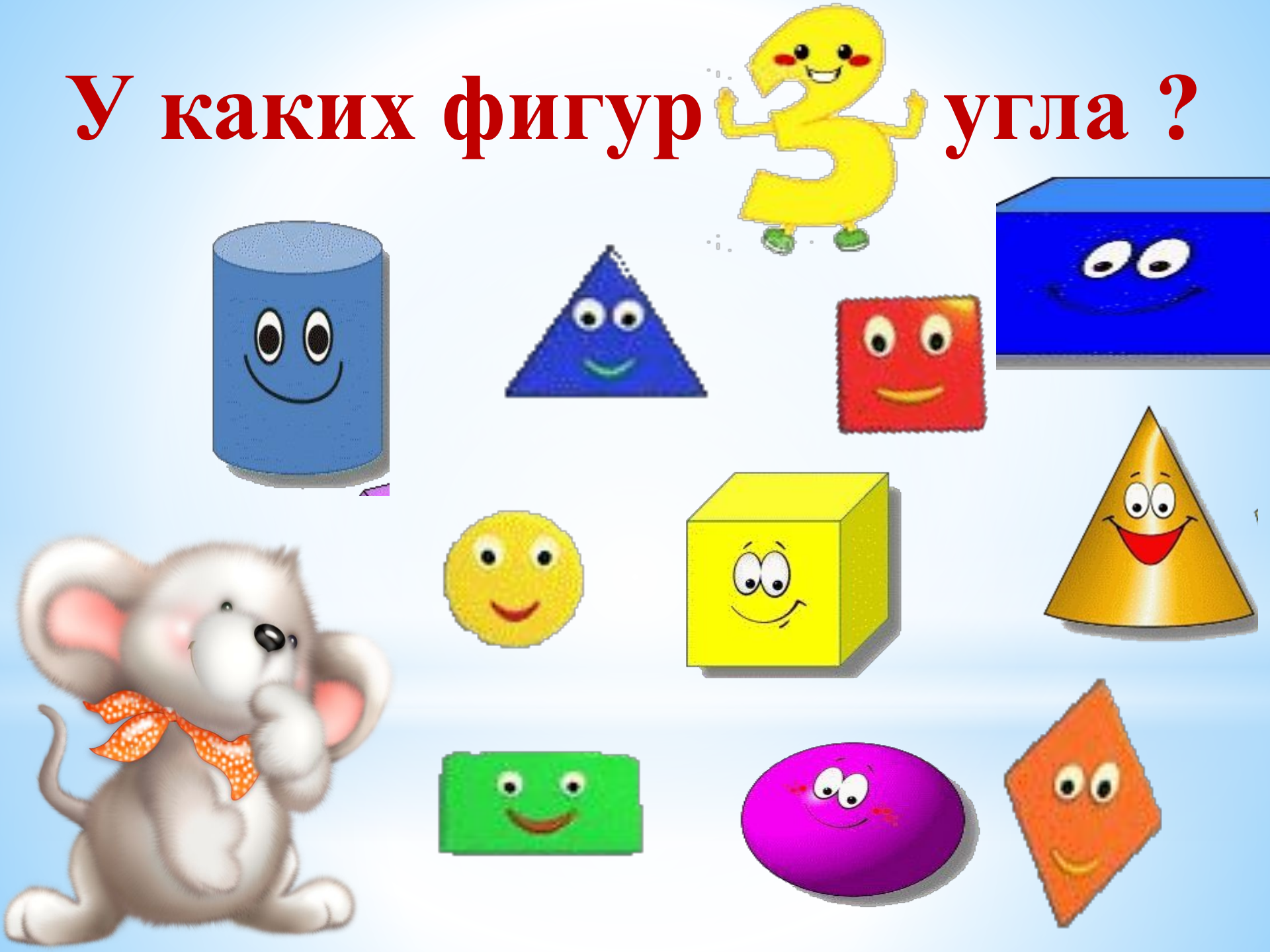

У каких фигур 4 угла ?

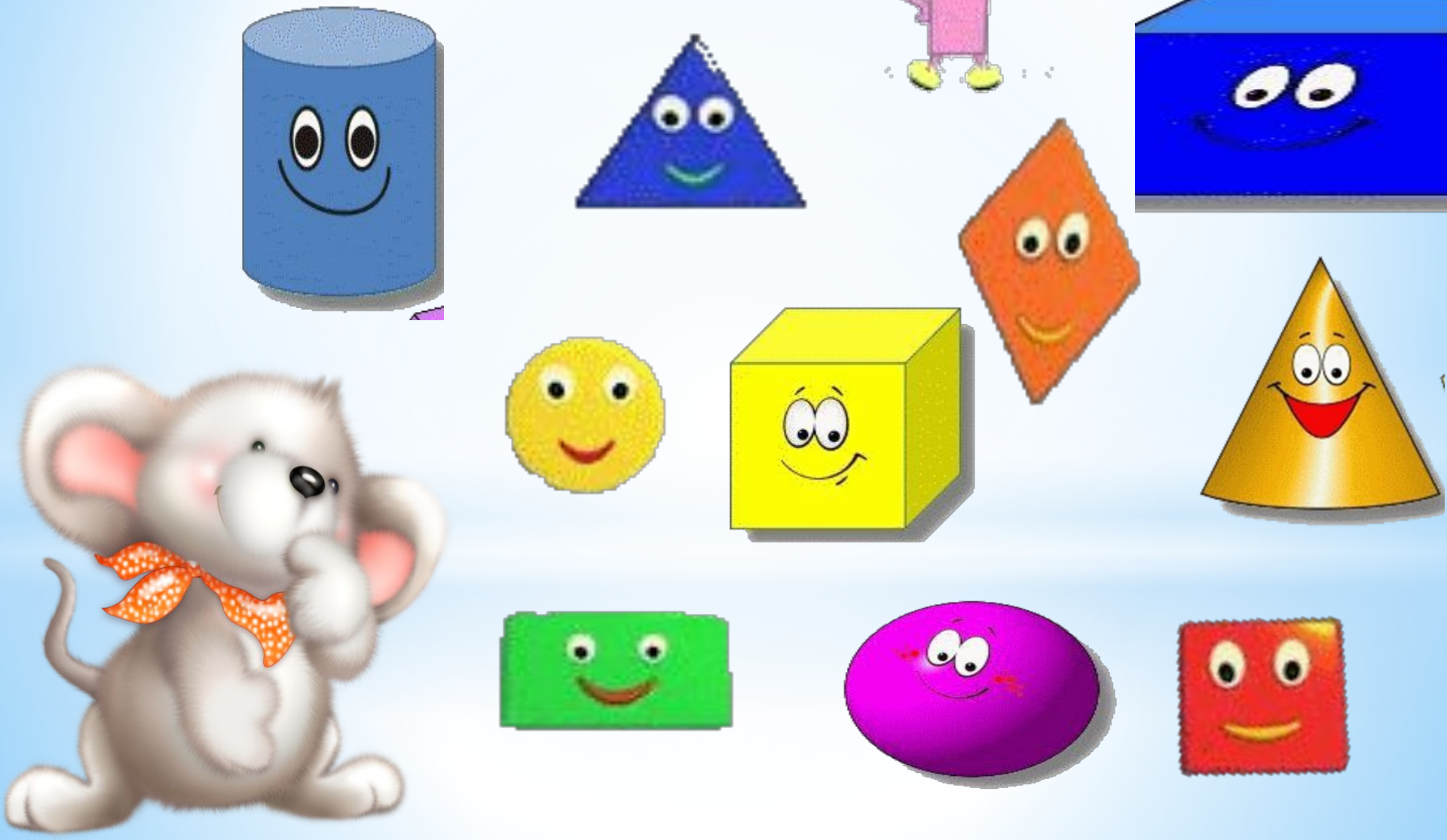

У каких фигур 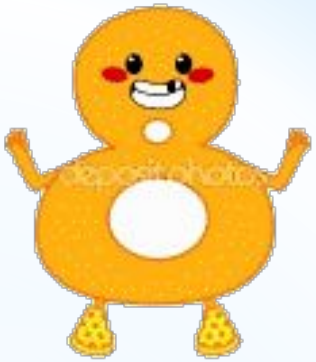 углов ?

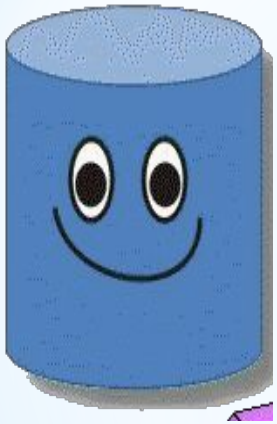

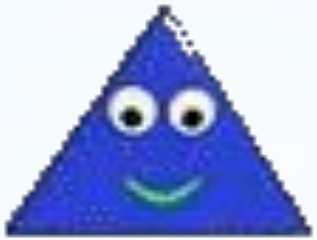

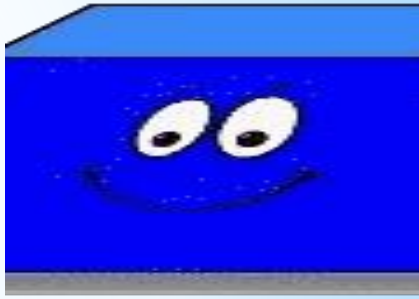

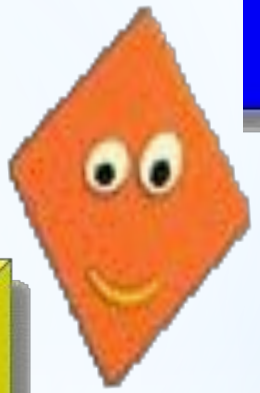

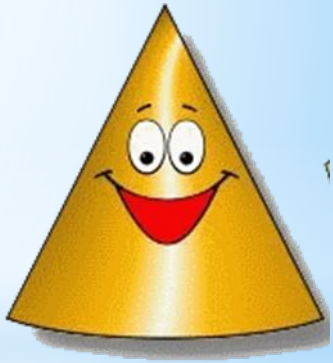

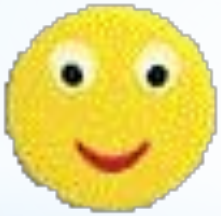

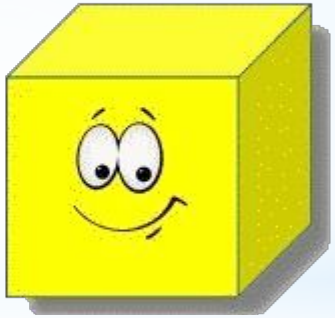

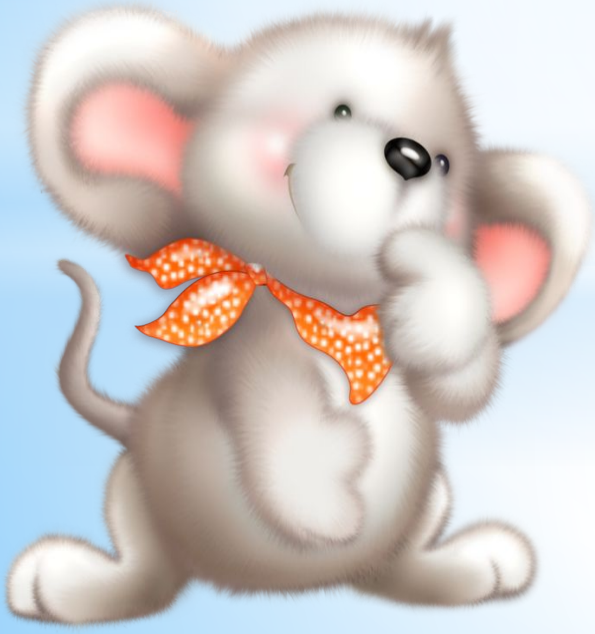

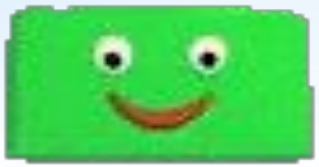

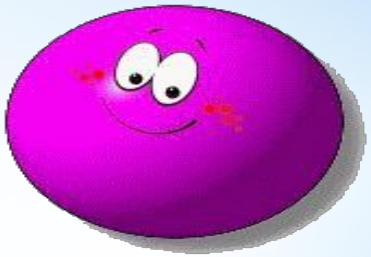

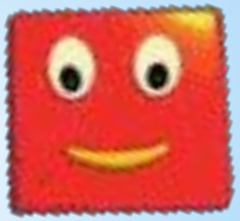

Молодец!

Ты знаешь все геометрические фигуры и сумел сосчитать их углы! :D

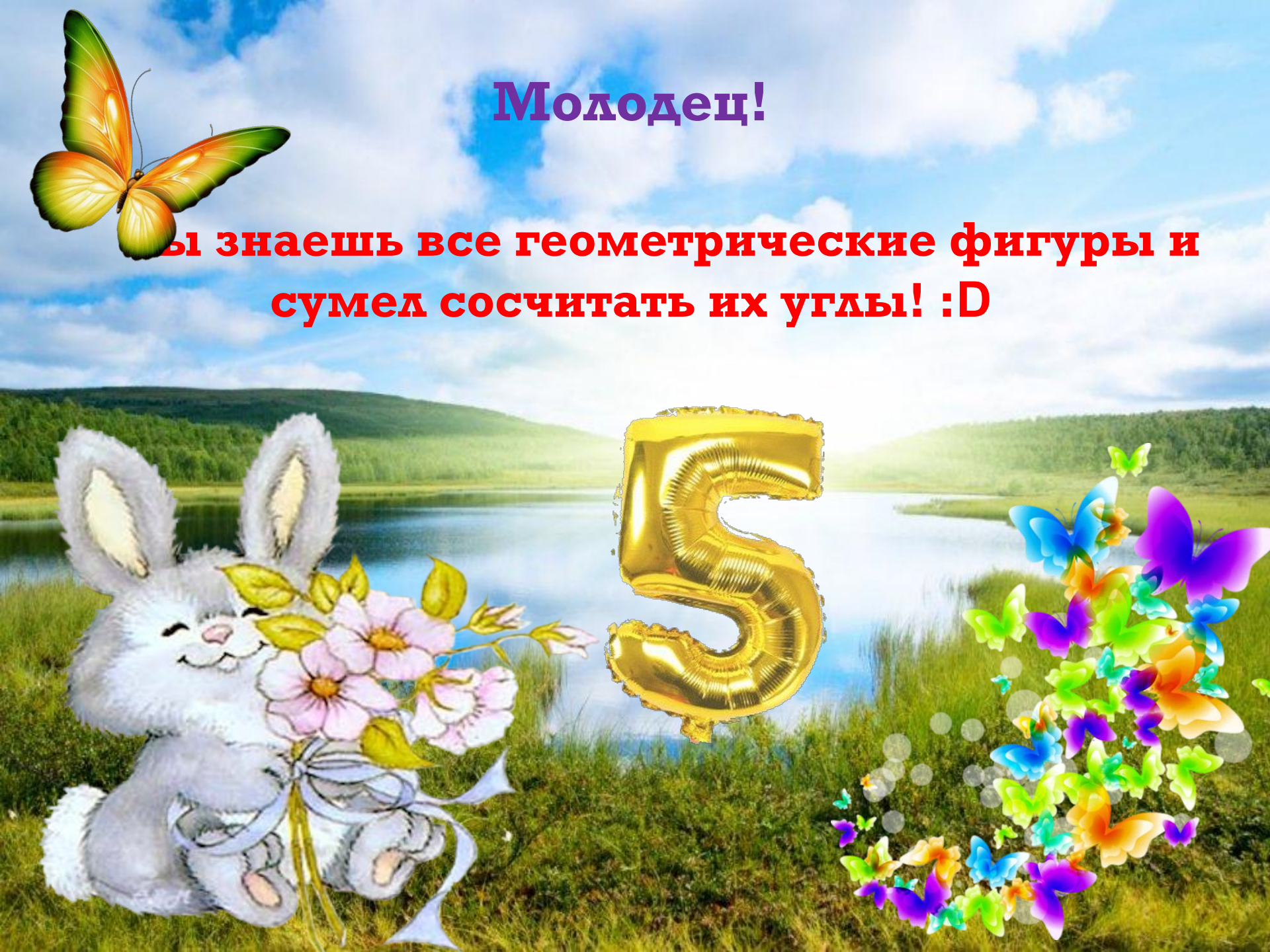