Ауызша есептеуге арналған ойындар жиынтығы

Теміртау қаласы №3 жалпы
білім беретін орта мектебі
Манай Гулим
Бастауыш сынып мұғалімі

Тапсырмалар тақырыбы

- Моншақтар тізбегі
- Сан құрамы
- Қосу және азайту

Жоғалған сандарды тап

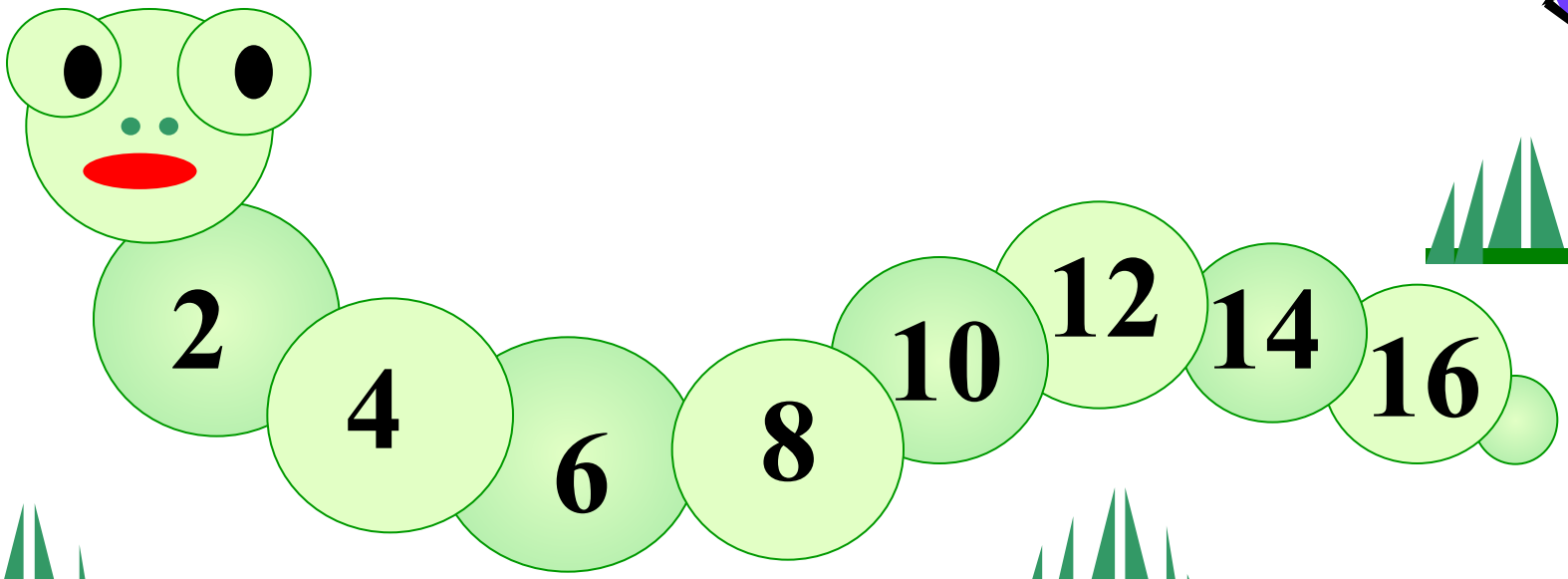

Жолаушыларды орналастыр

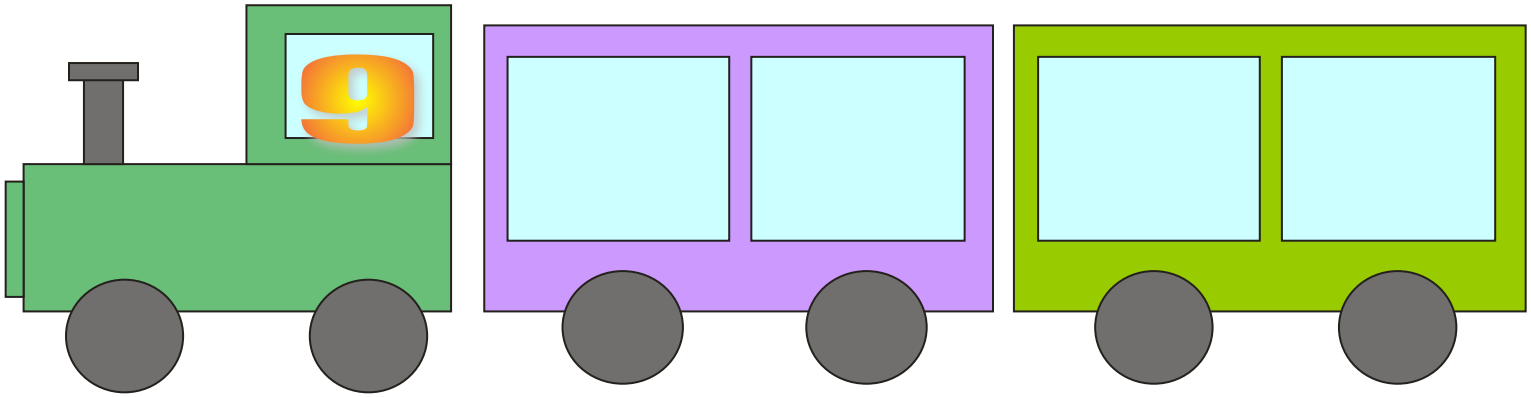

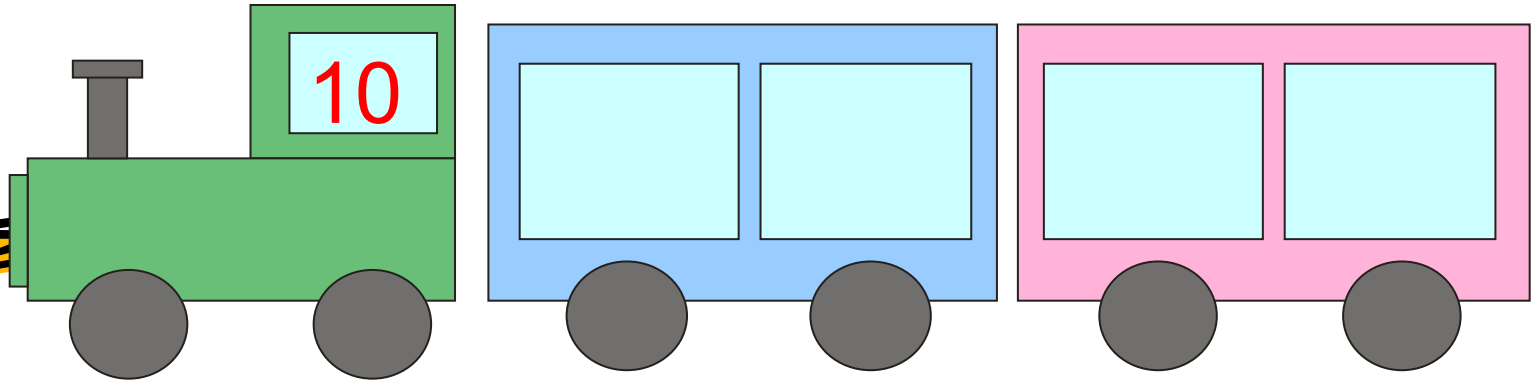

5 6 7 8 9

Үйлерге орналастыру

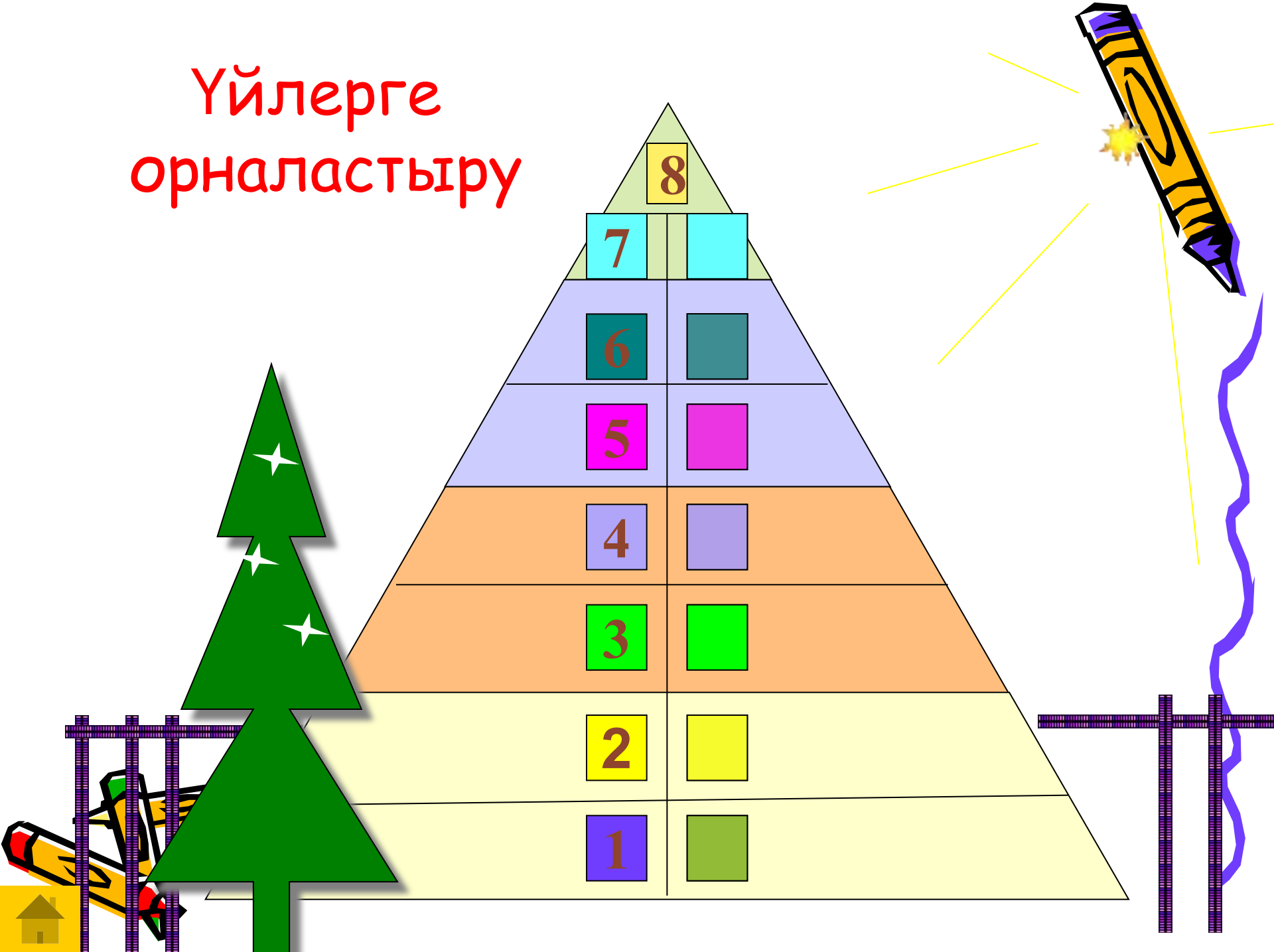

Гараж

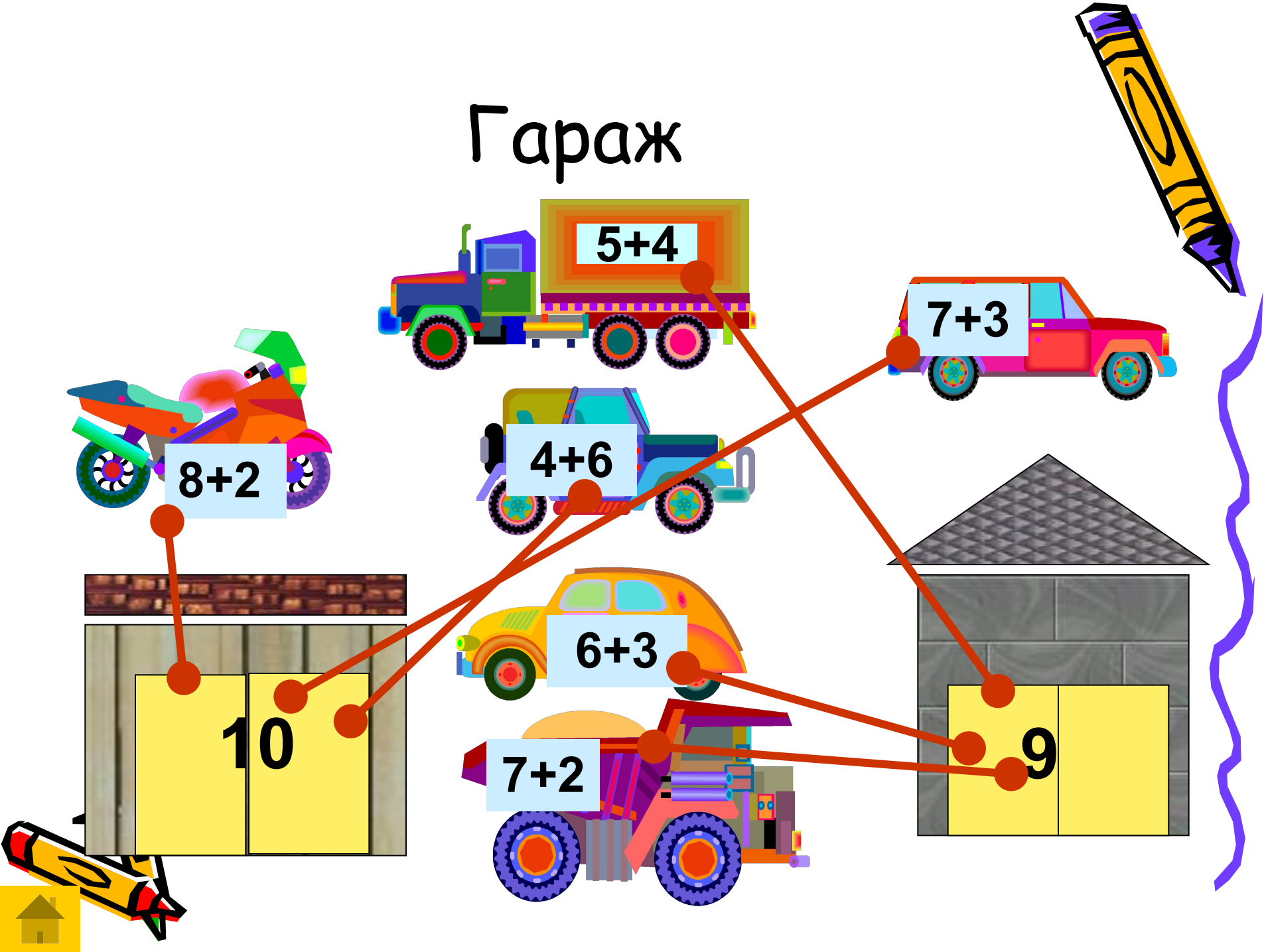

Көбелек аула

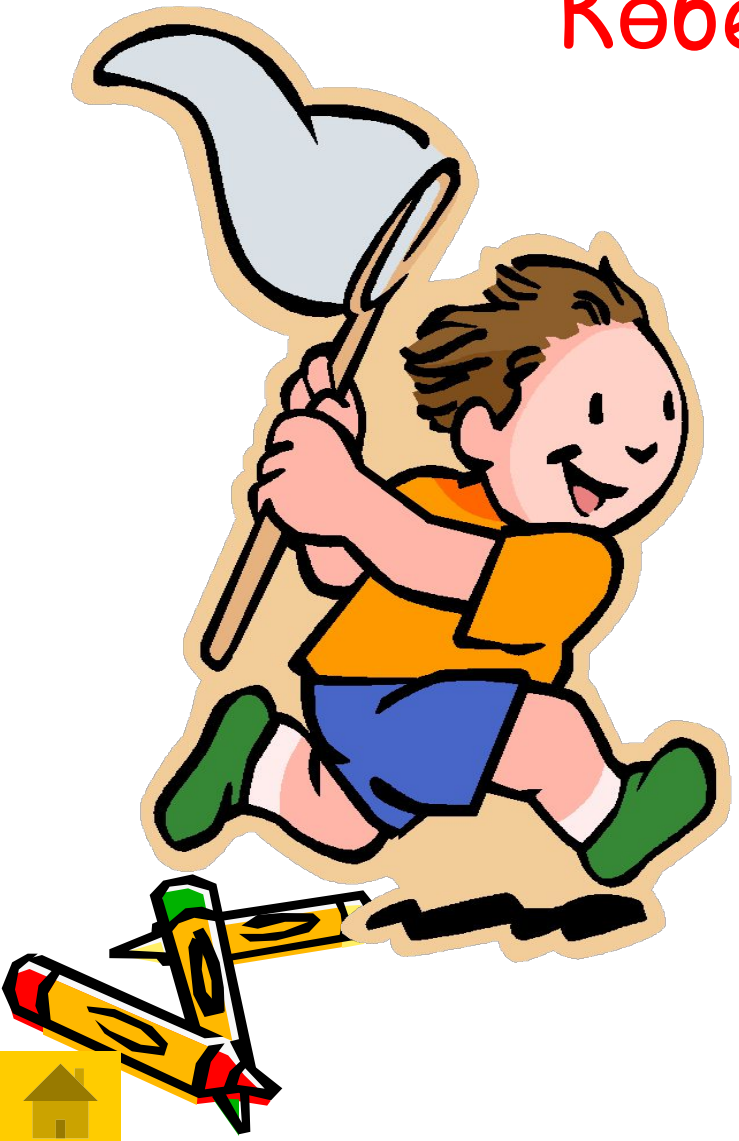

10 - 3	7
10 - 4	6
10 - 5	5
10 - 6	4
10 - 7	3
10- 8	2
10 - 2	8
10- 1	9
9- 9	0
9- 6	3
9 - 5	4
9 - 4	5

Балық аулау

10 -5

1+4

7 балық!

3 + 2

8 - 3

2+ 3

6 - 1

9 -4

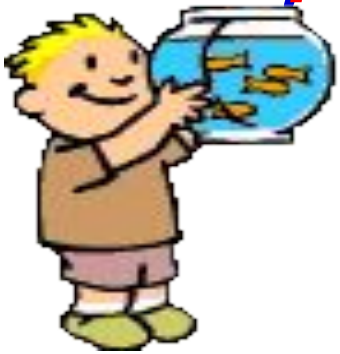

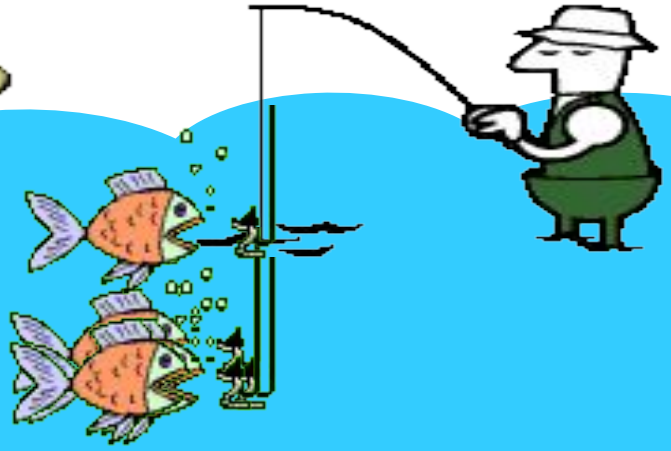

Балықшы қанша балық аулады?

Тир

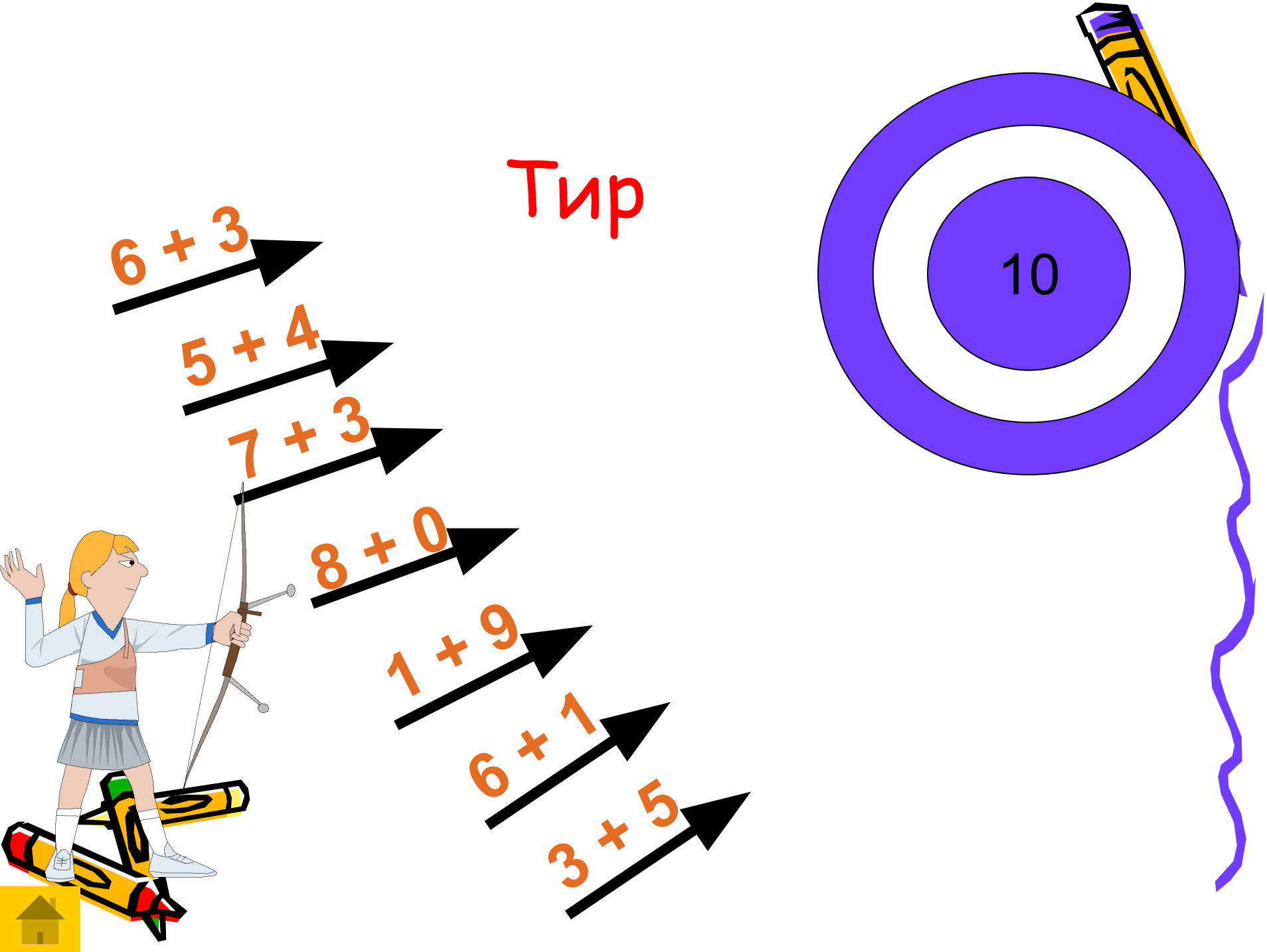

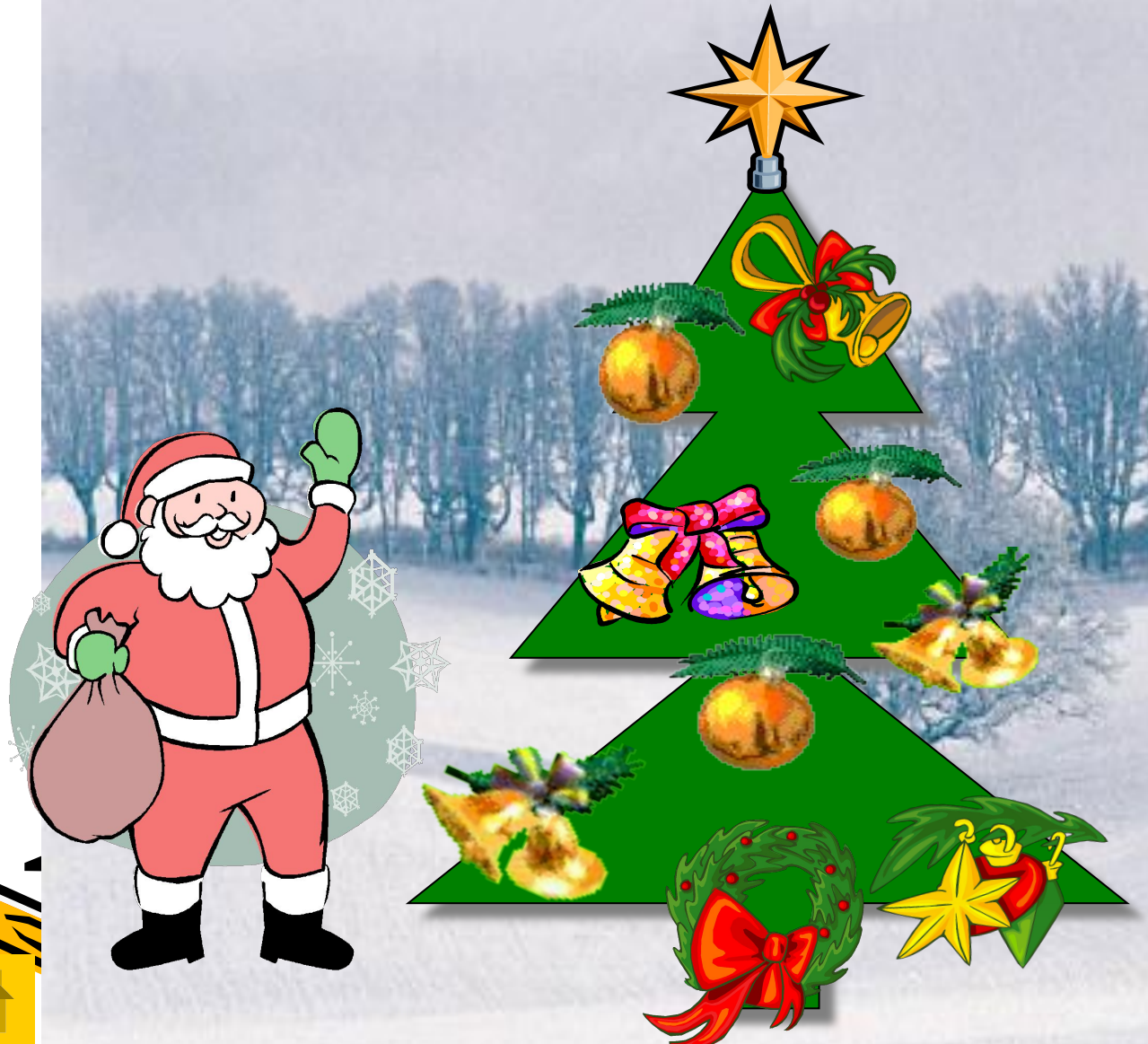

8+1

7+2

6+3

5+4

1+8

2+7

3+6

4+5

Доп ойнаймыз!

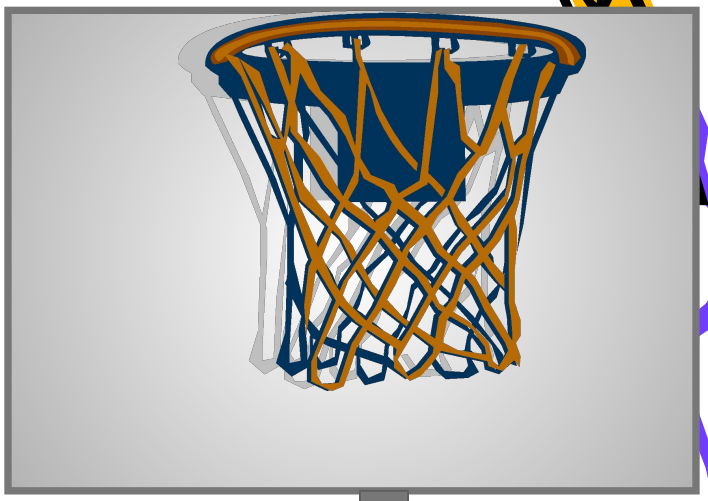

4 + 0

7+2

6+3

5+2

5+5

4-0

7-2

6-3

5-2

5-5

Тиынға жаңғақ жинауға көмектес!

- 10 – 4
- 3+ 7
- 5 – 3
- 4 + 4

9– 3

6 – 5

7 + 1

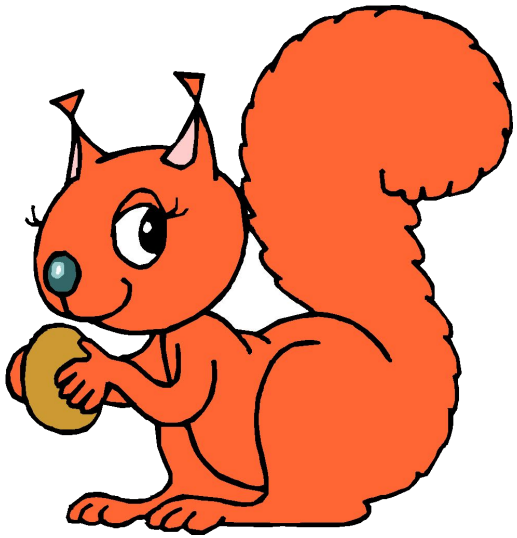

Ауаға шарларды орналастыр

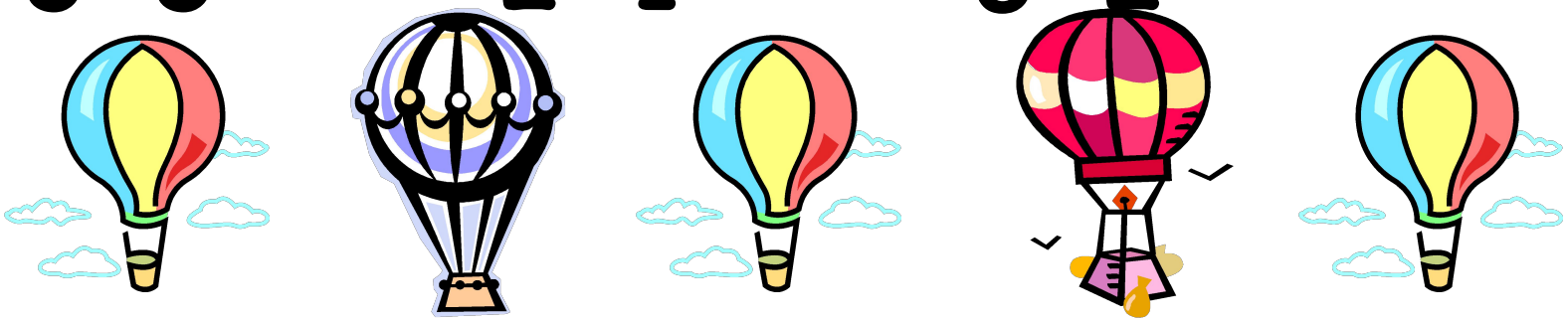

3+3 2-1 6-2

6-1 4-2 6-3

Гүлдерді жина

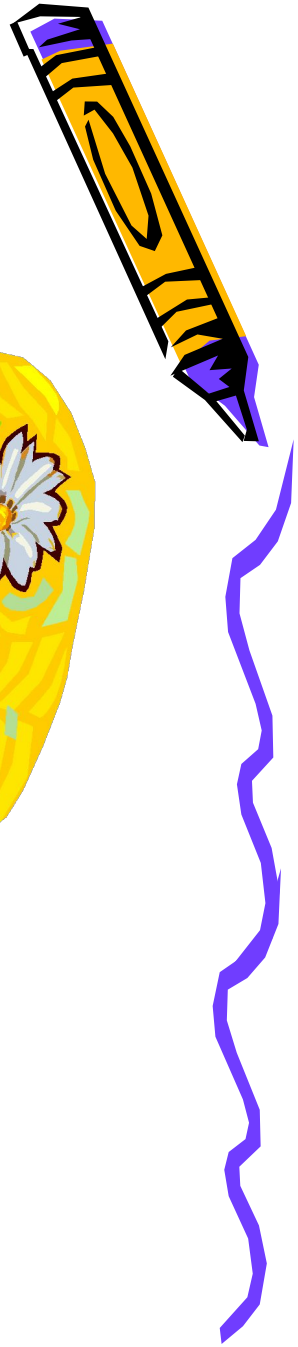

10 – 7 =

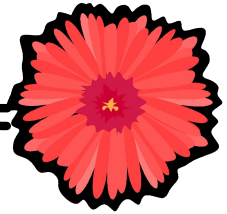

10-4 =

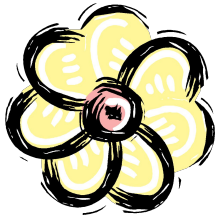

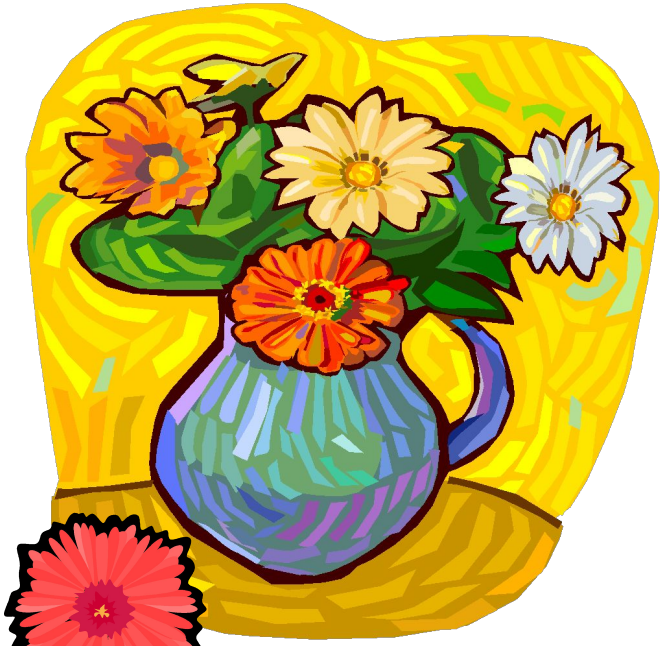

6+4 =

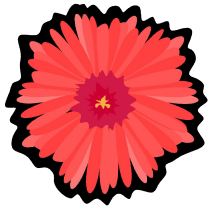

2+8 =10

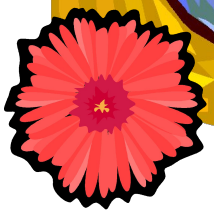

3+7 =

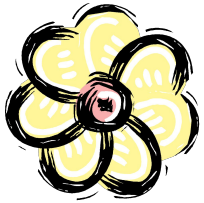

5+ 5 = 10

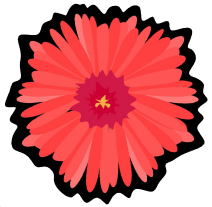

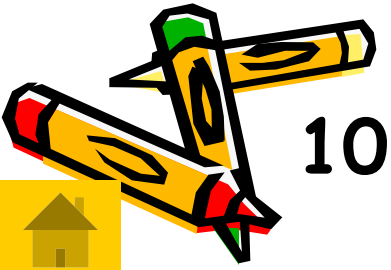

10-5 =

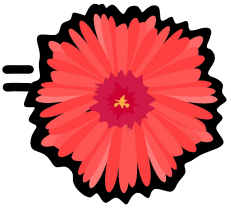

8+2 = 10

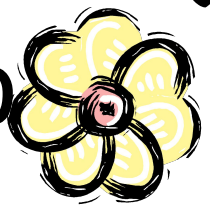

Қоянның серуені

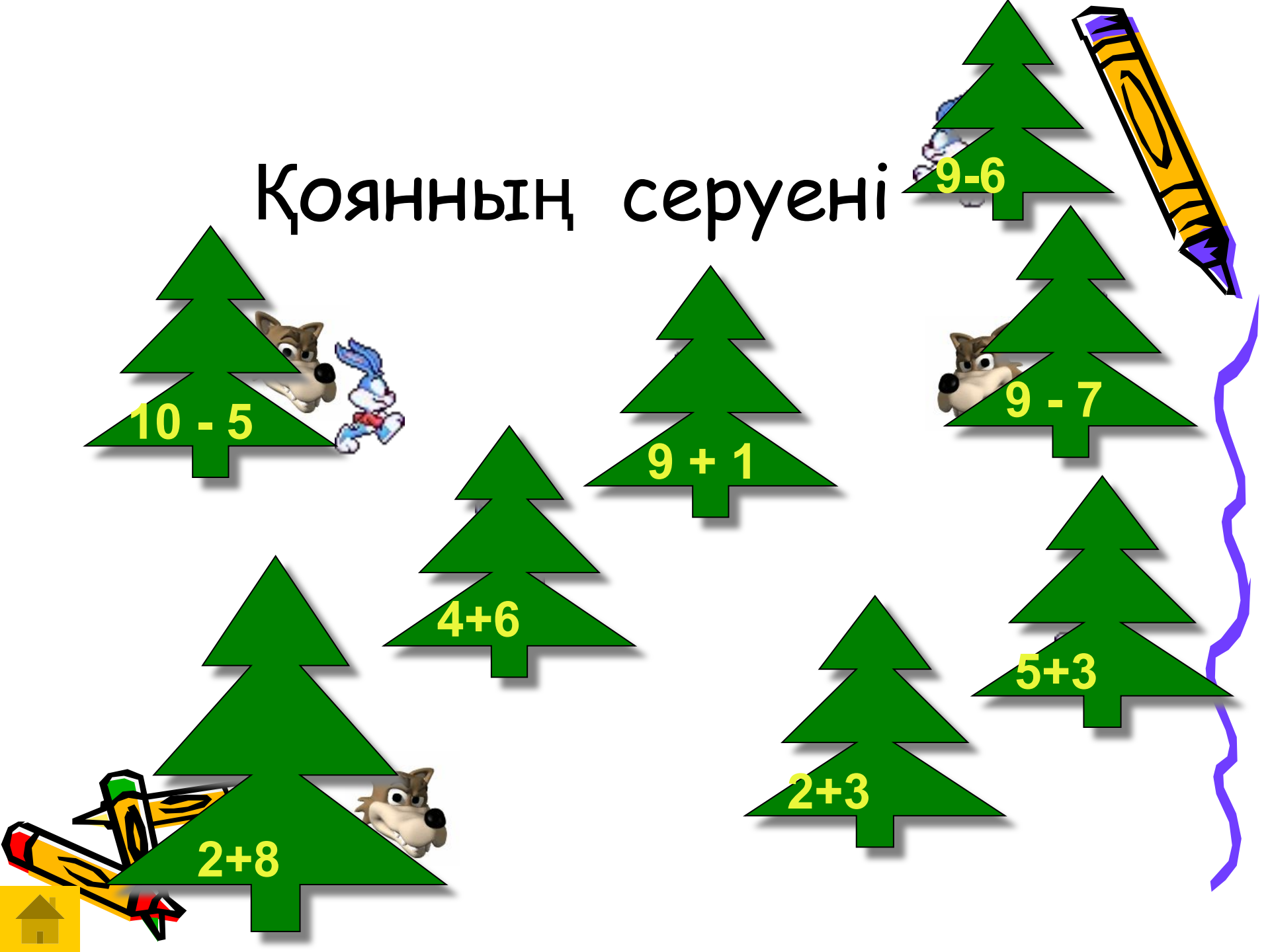

Қайықты орналастыр

10 -8

1+3

5+ 5

4+3

3 +3

5+4

2+3

4

5

9

2

10

6

7

Apa

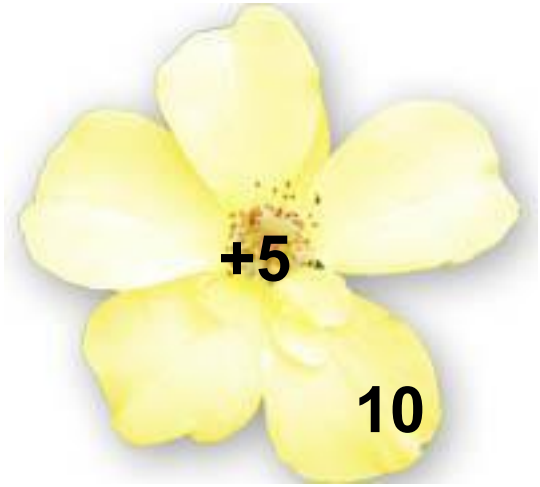

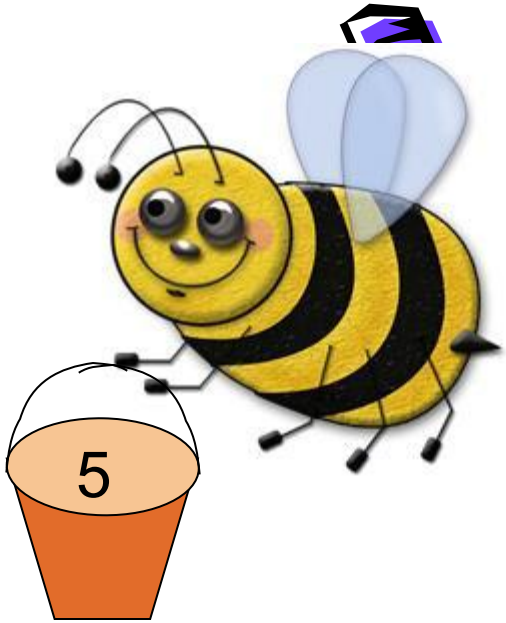

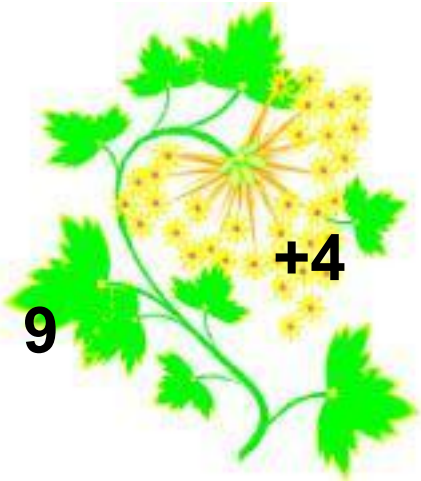

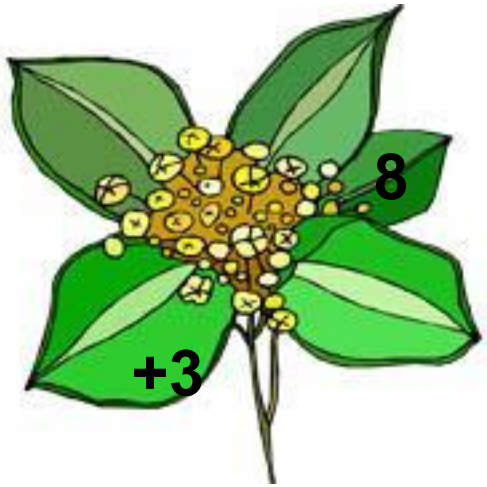

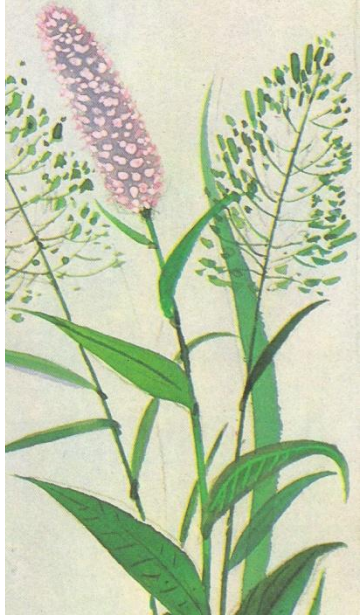

Назарларыңызға рахмет