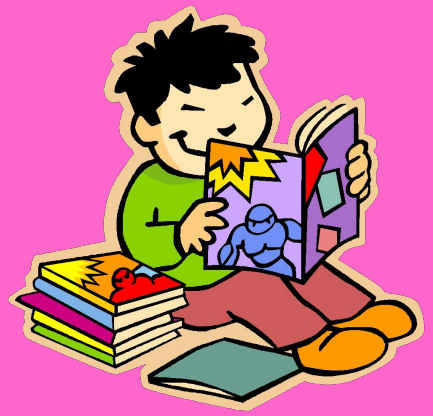

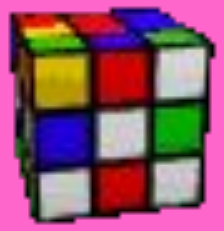

МАТЕМАТИКА

“Әженің ауылына саяхат”

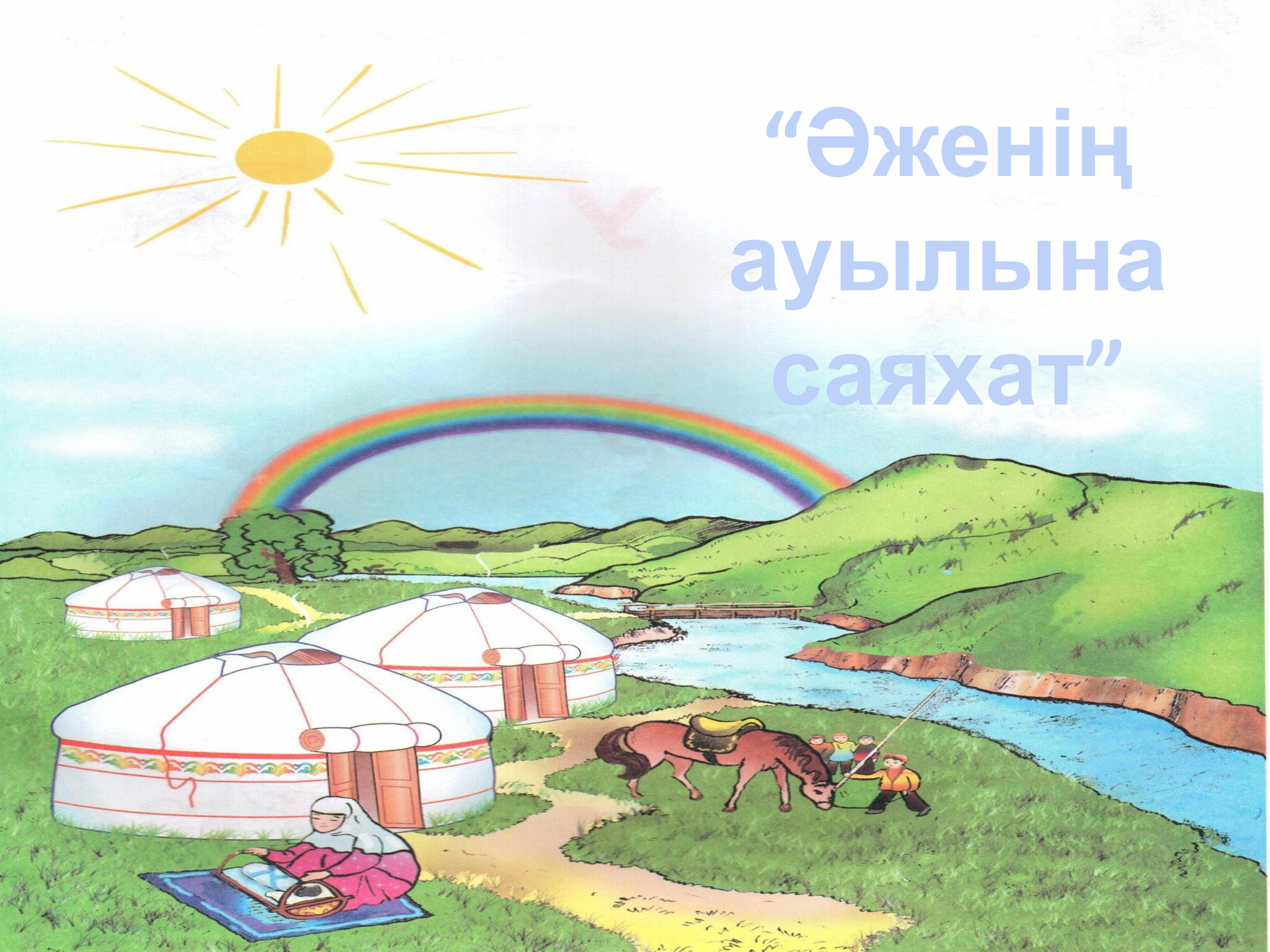

Пішіндерді ата

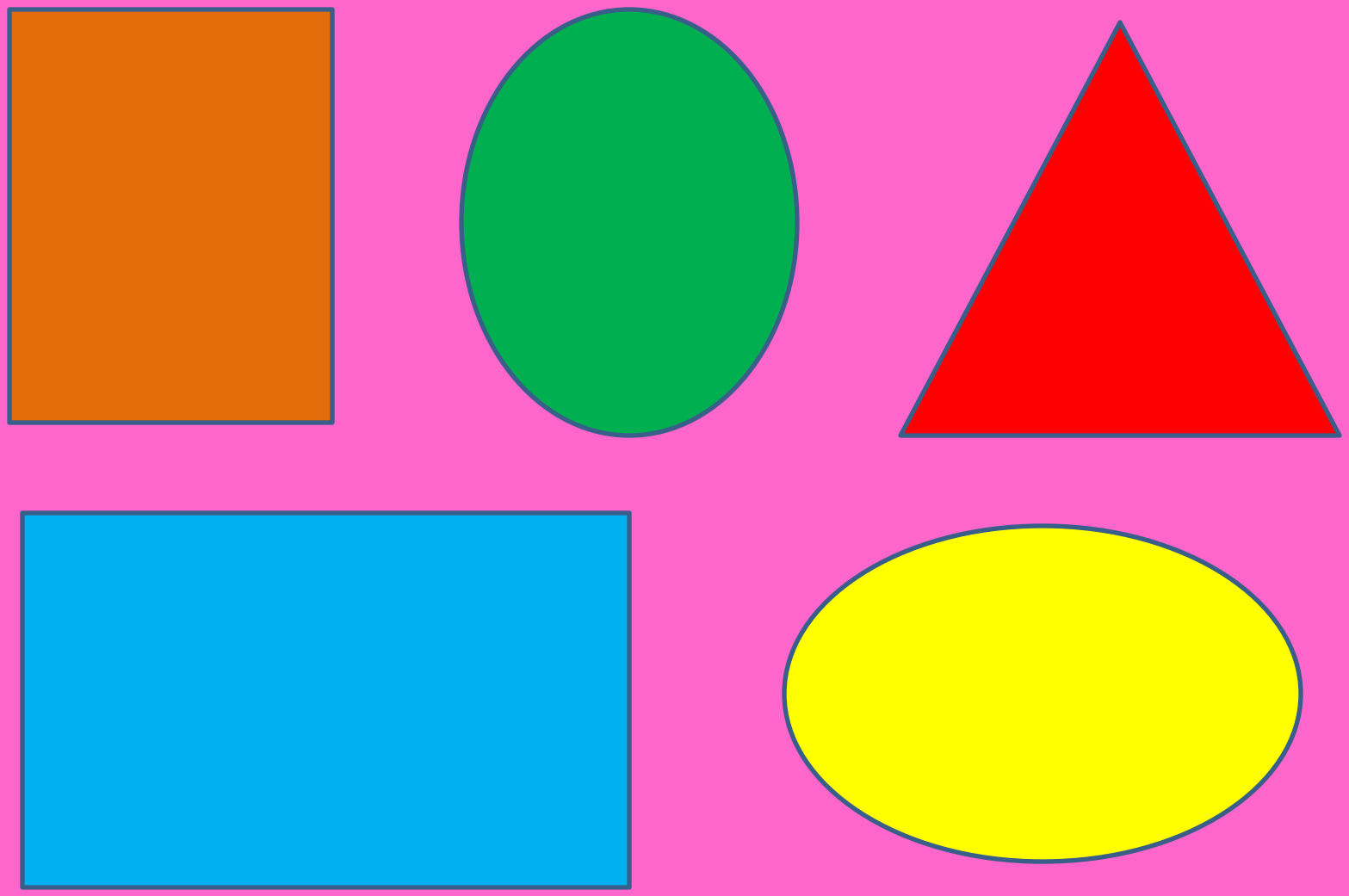

Автобуспен саяхат

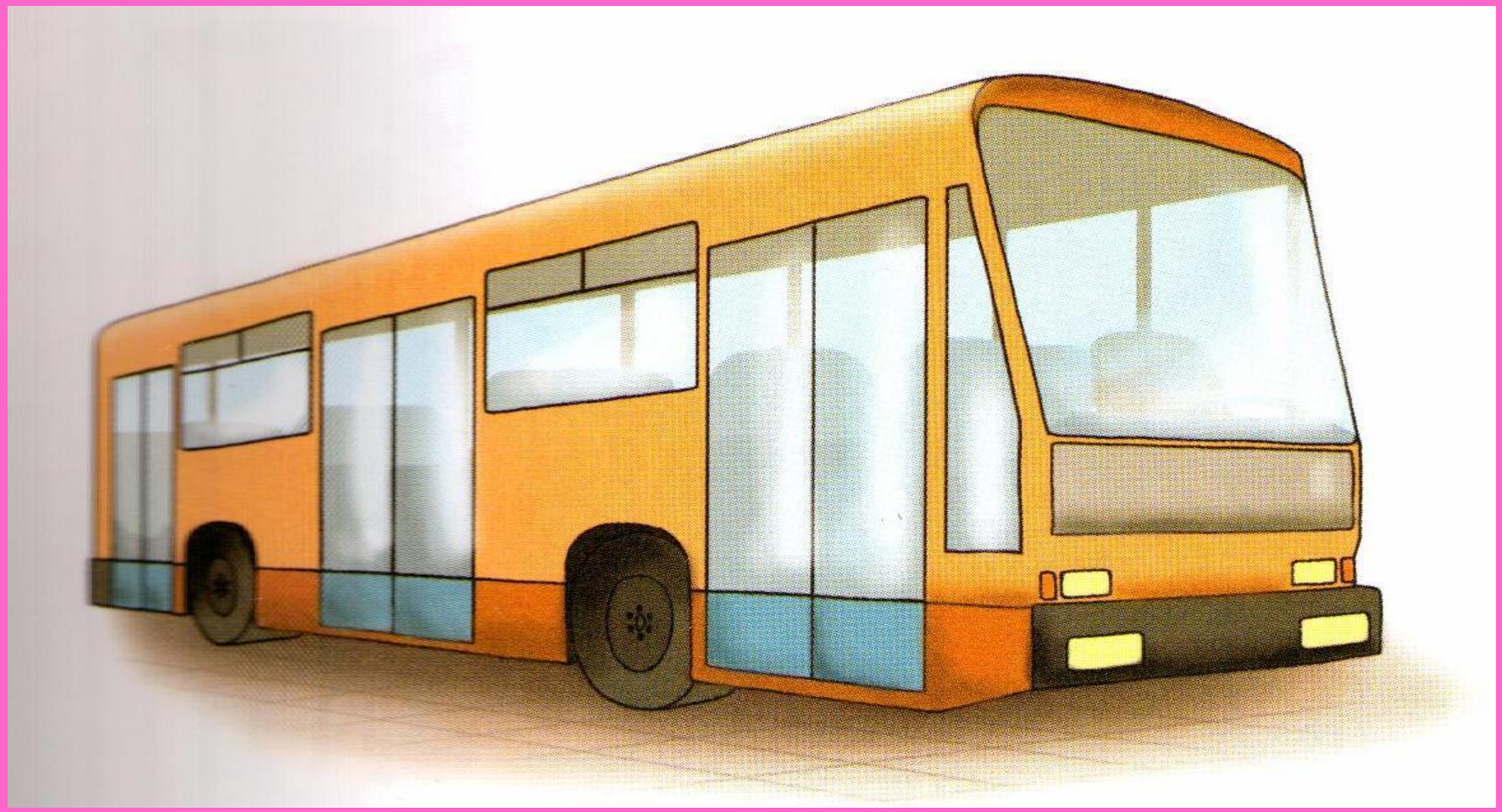

Қаладан ауылға дейін қанша шақырым?

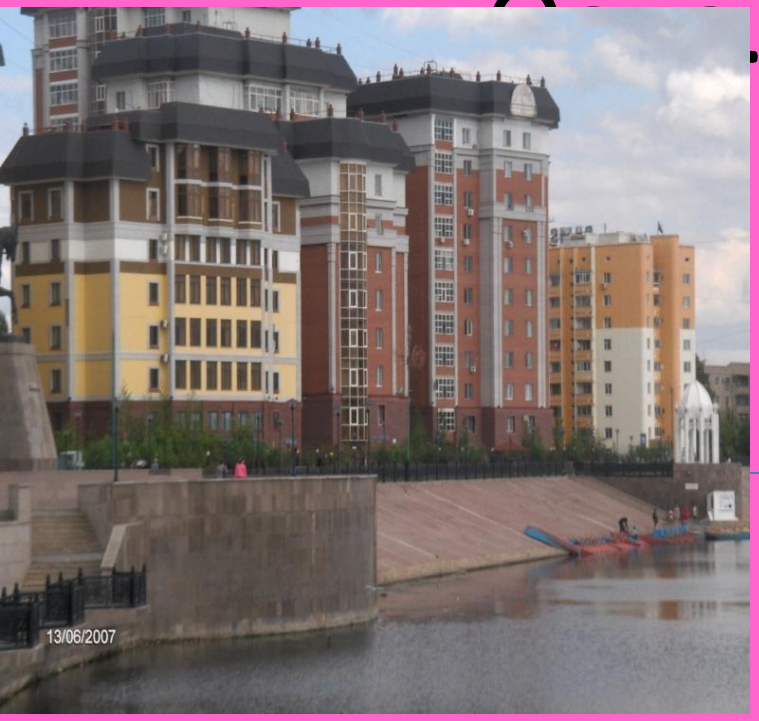

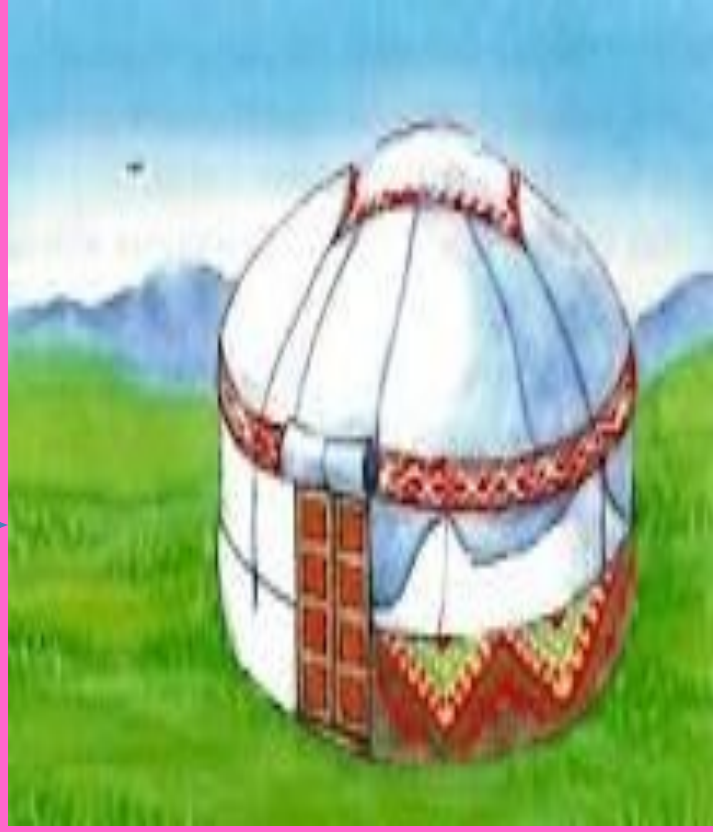

0 1 2 3 4 5 6 7 8 9 10

Көршісін

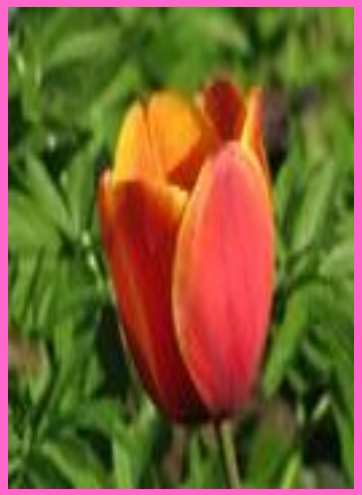

2	3	4

5	6	7

6	7	8

8	9	10

Есеп шығар

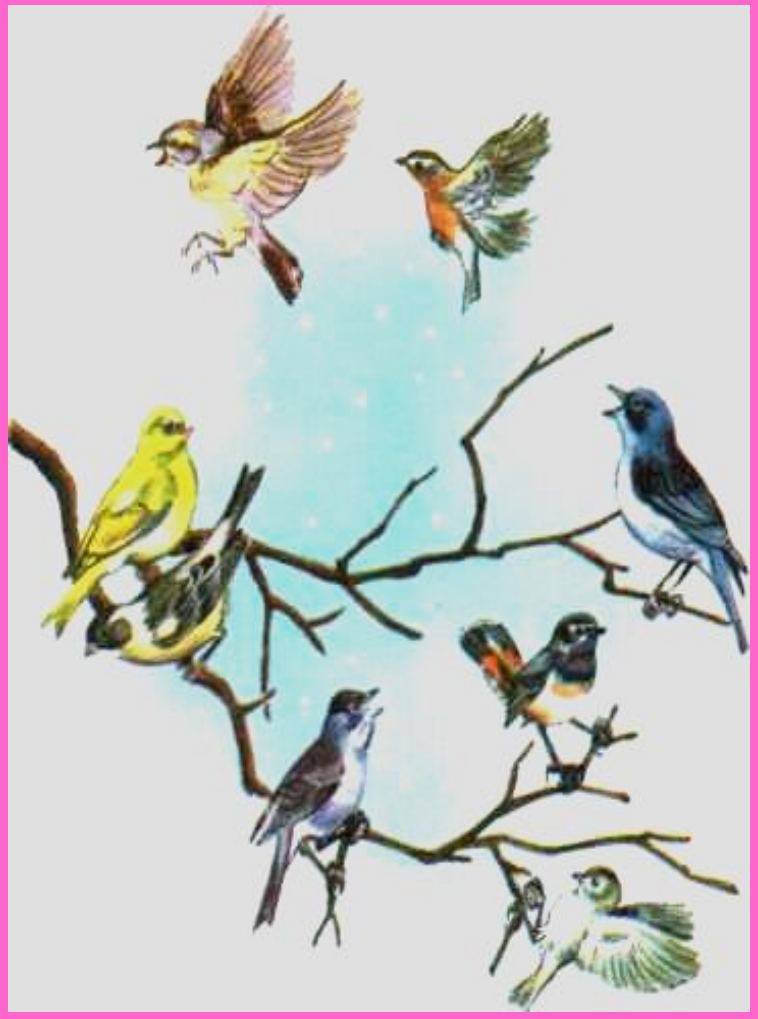

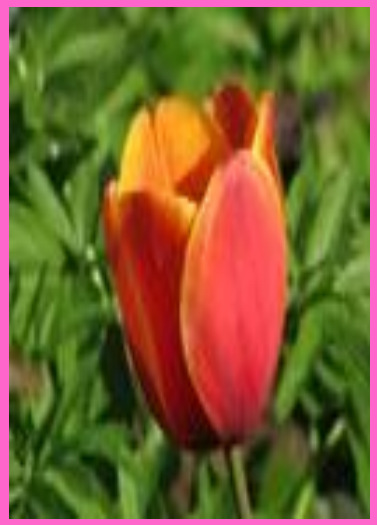

6	+	2	=	8

СЕРГІТУ СӘТІ

“Сонша” ұғымы, сандарды салыстыру

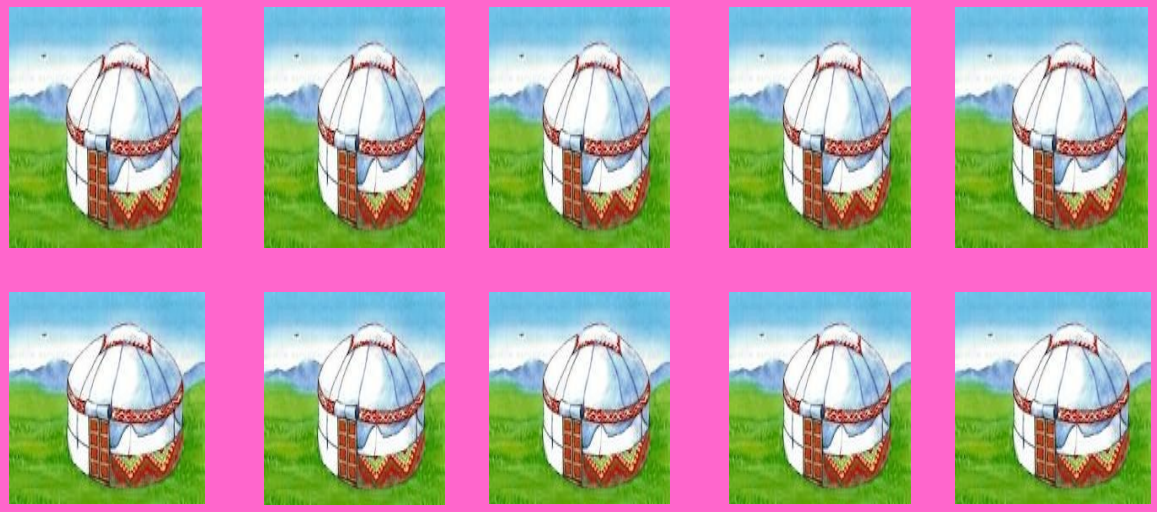

5

5

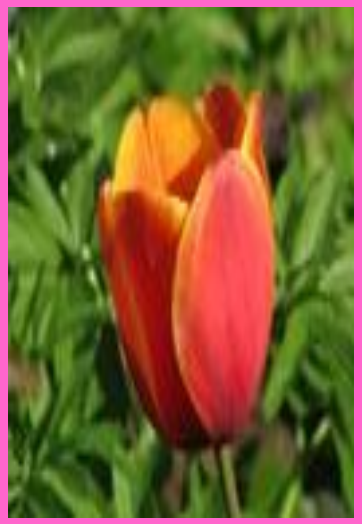

5 = 5

Өрнектерді шығар

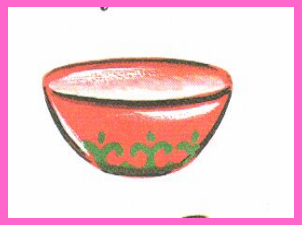
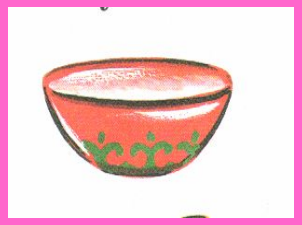
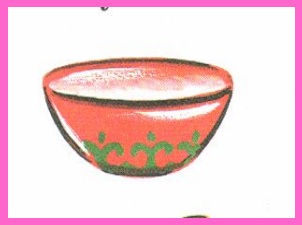
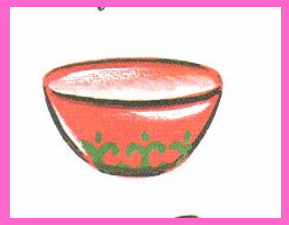

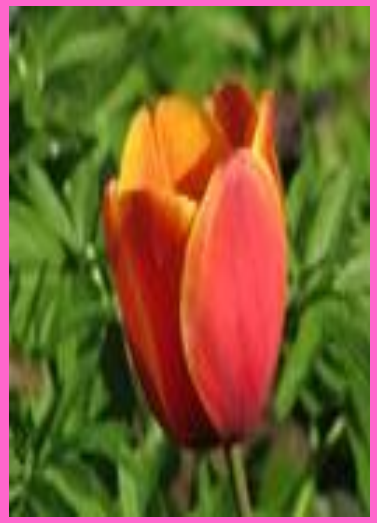

4+2 6-1 3-3 8+1

5 6 9 0

Әжемізге сыйлық!

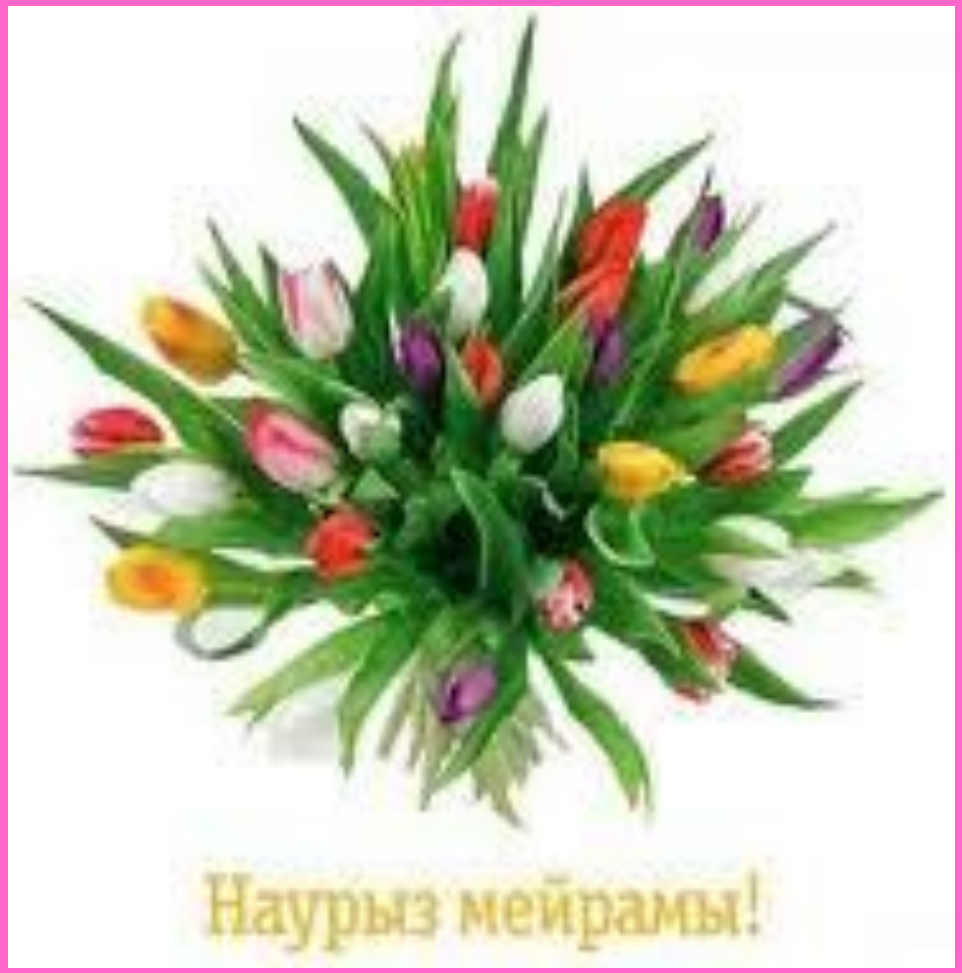

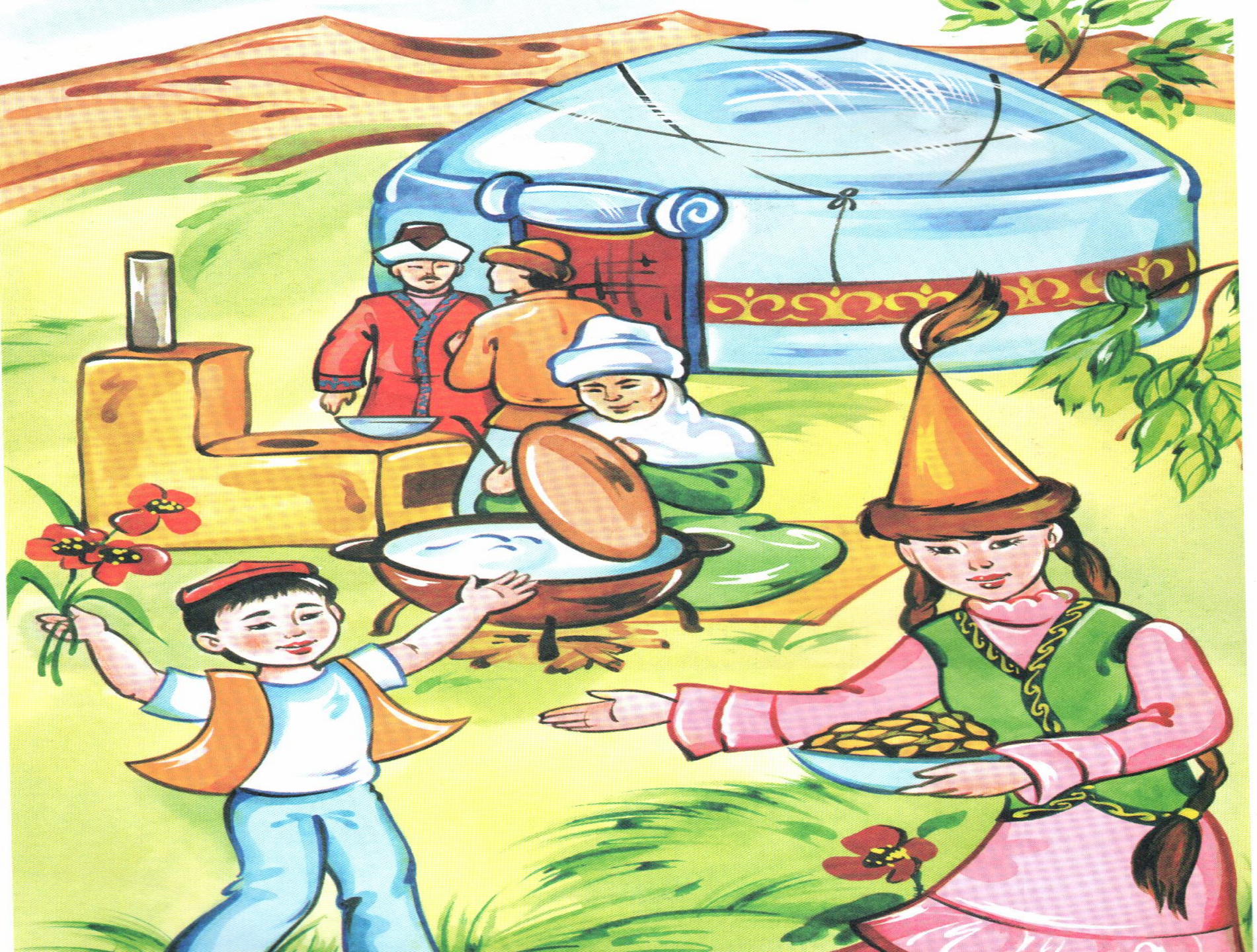