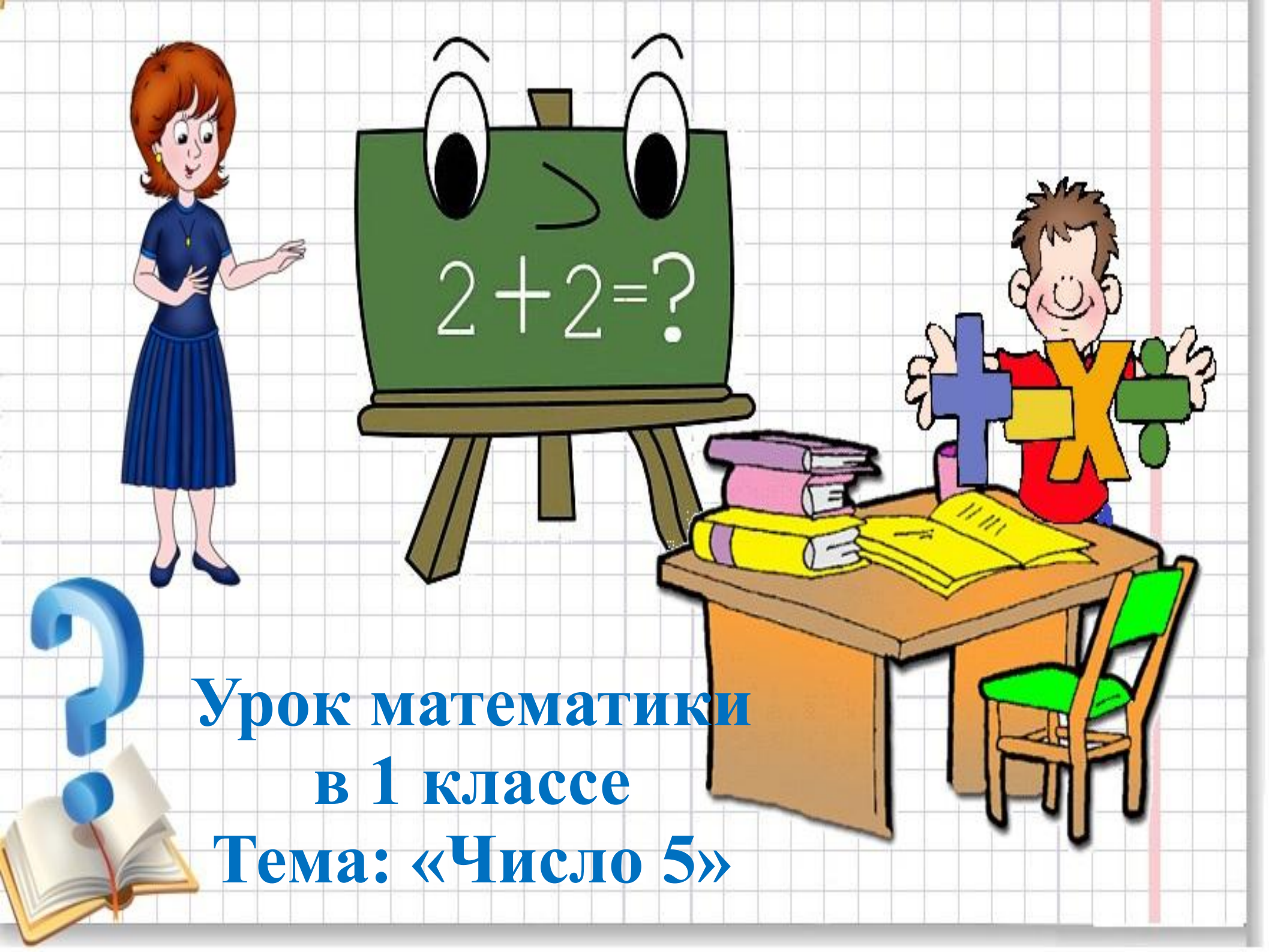

Урок математики в 1 классе

Тема: «Число 5»

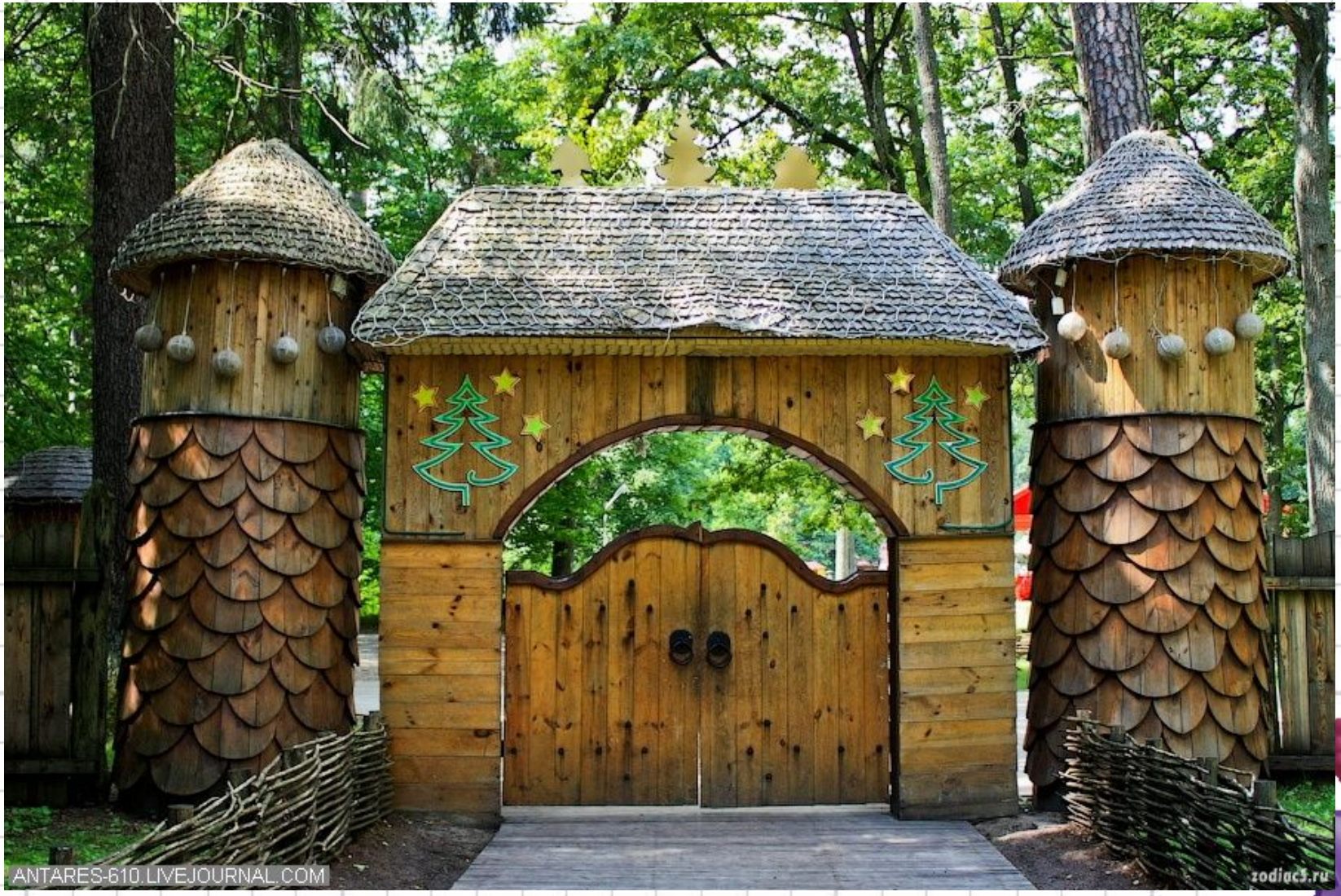
ANTARES-610.LIVEJOURNAL.COM
zodiac3.ru

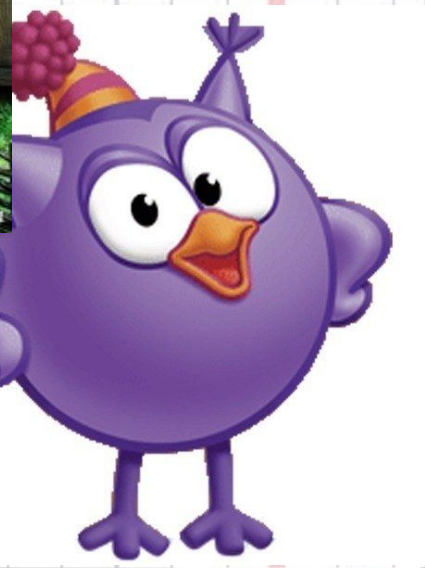

2 3 1 5 4

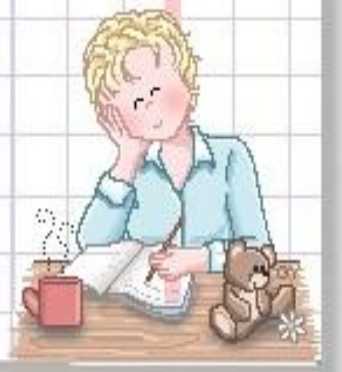

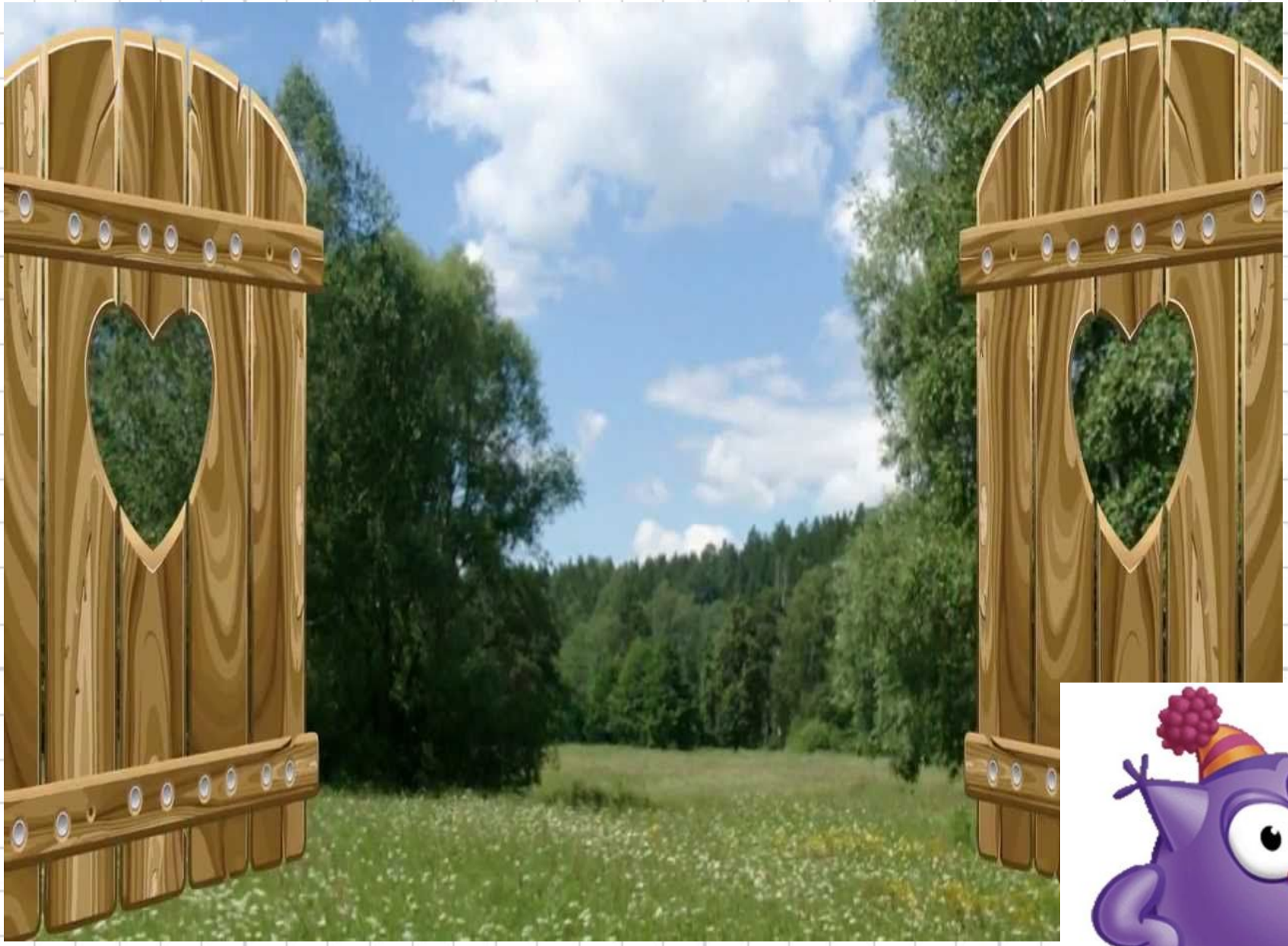

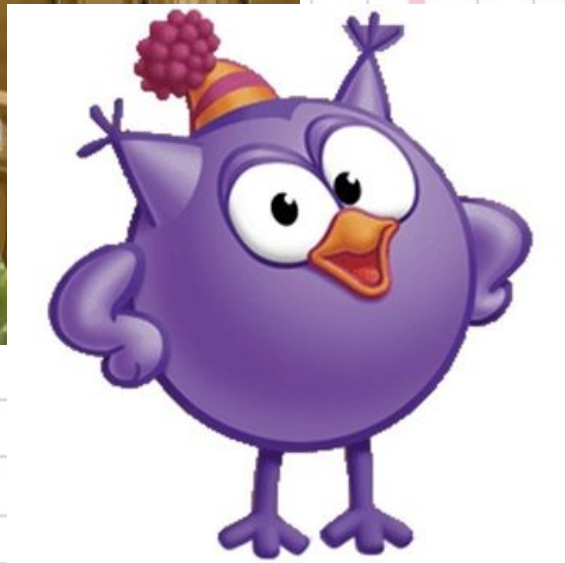

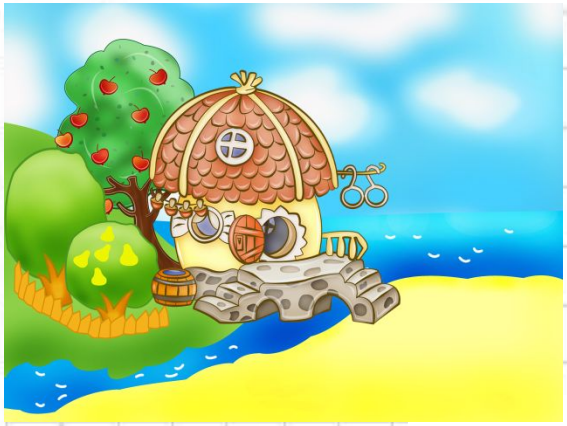

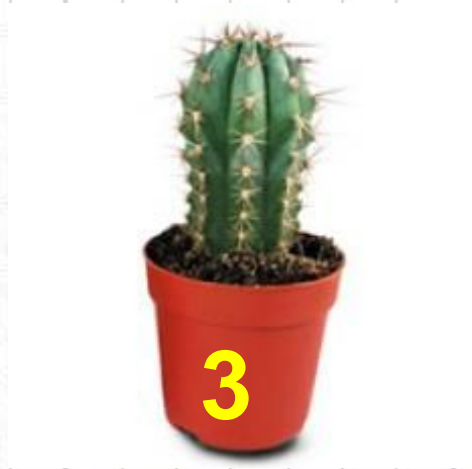
3

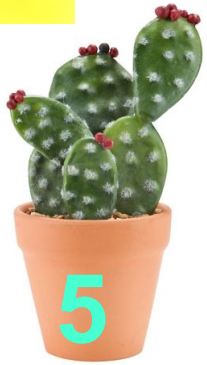
5

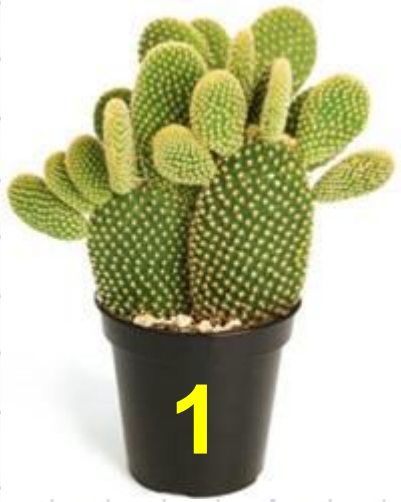
1

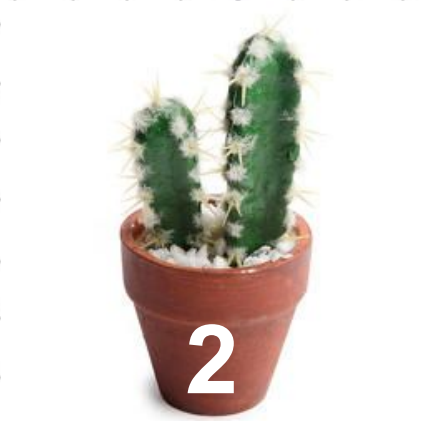
2

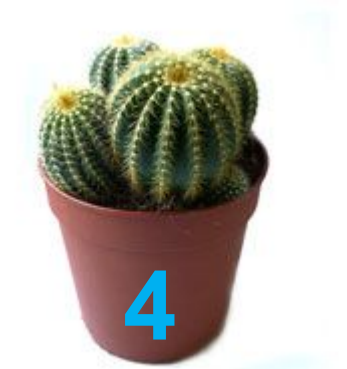
4

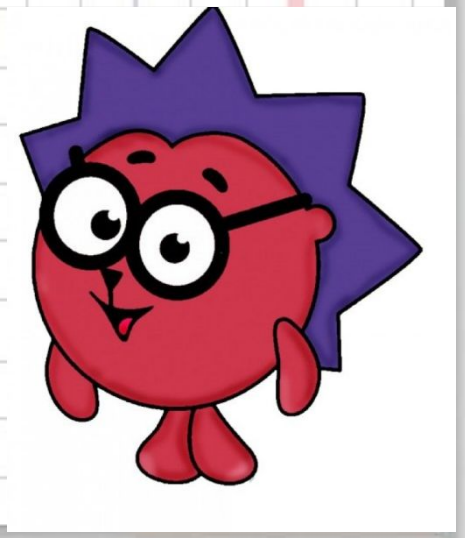

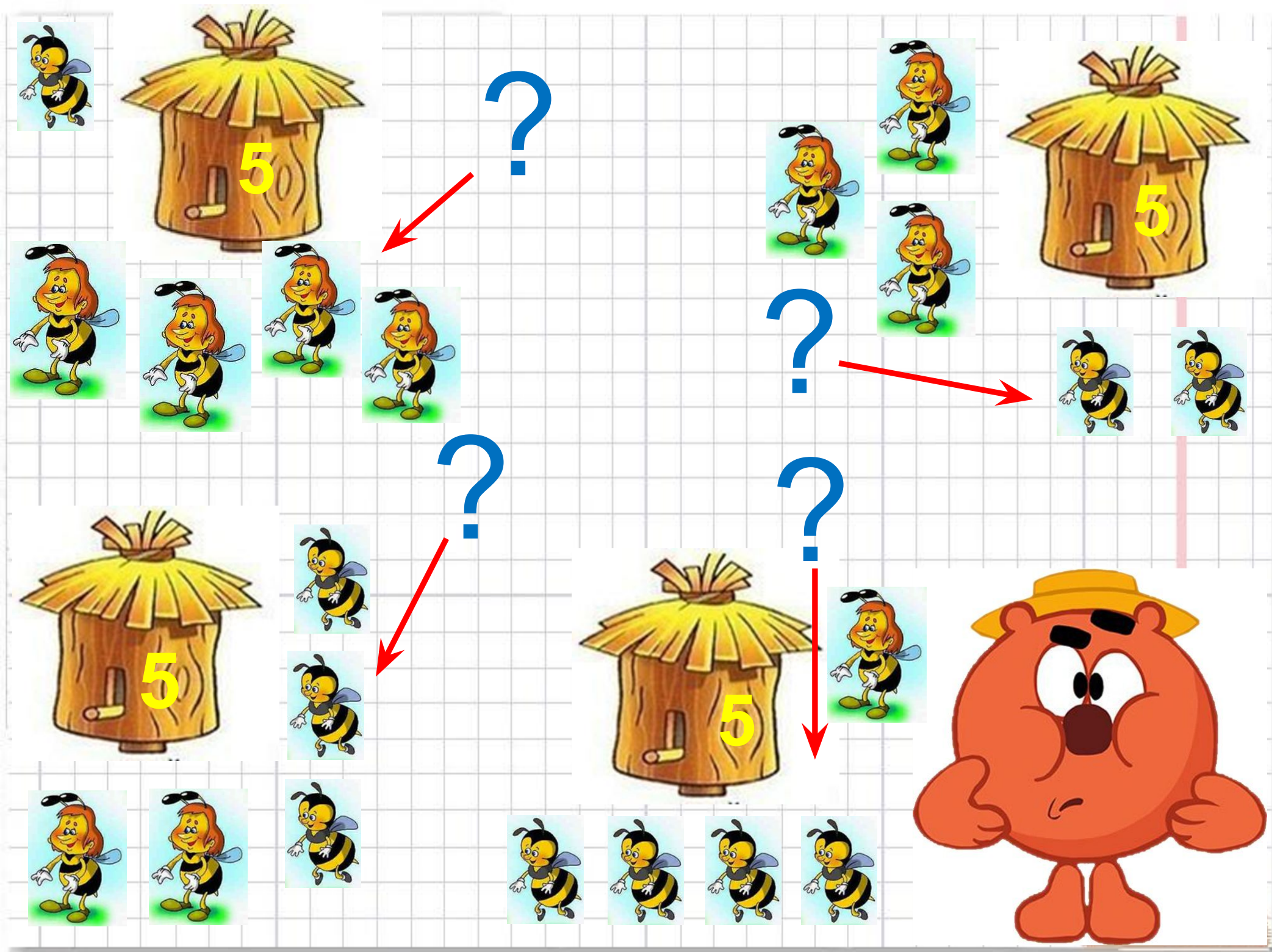
5
?
5
?
5
?
5
?

3

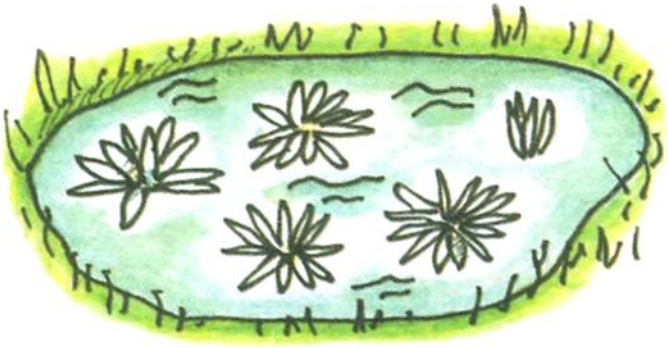

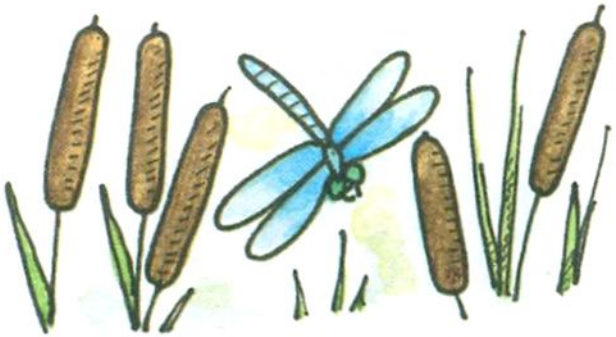

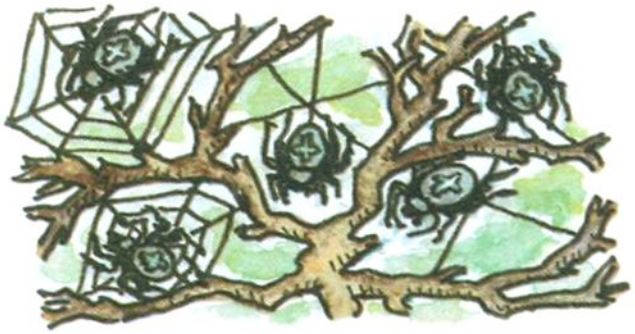

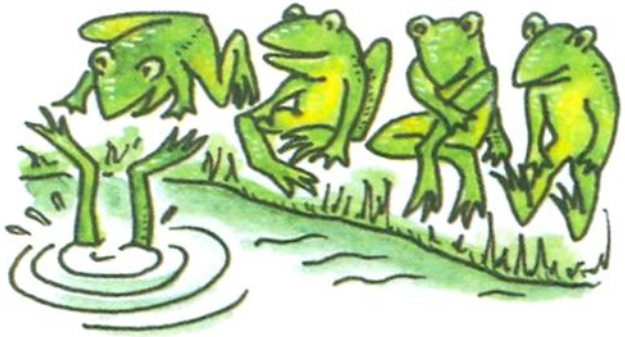

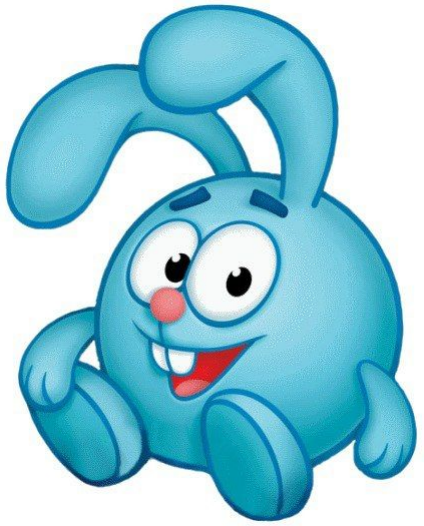

К каждой картинке составь пример и реши его.

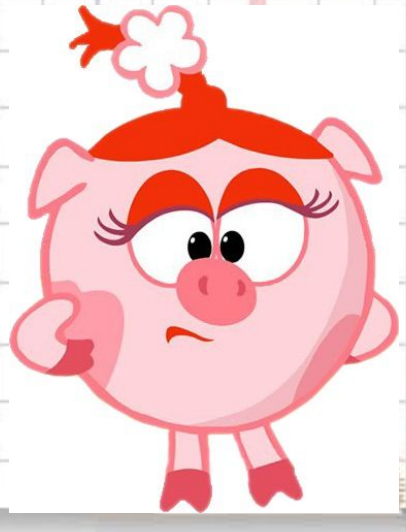

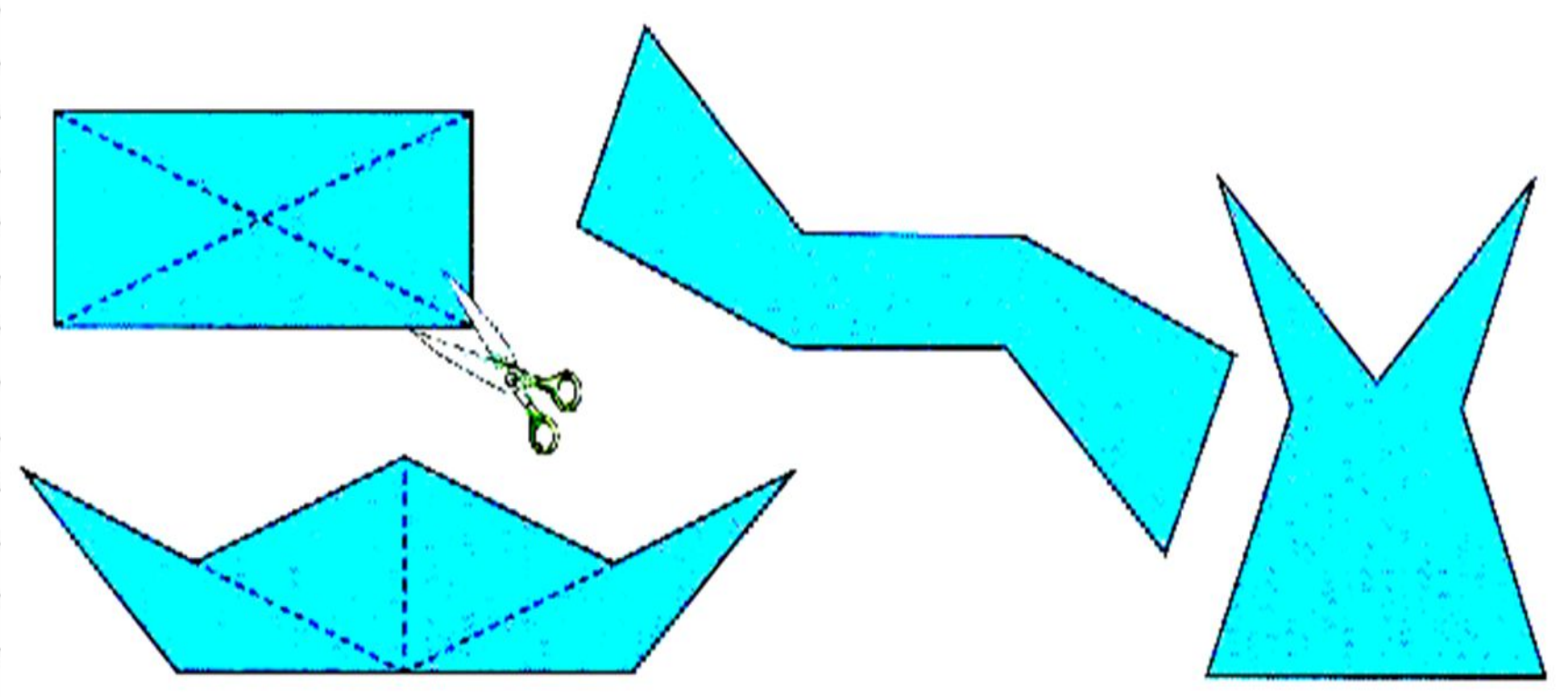

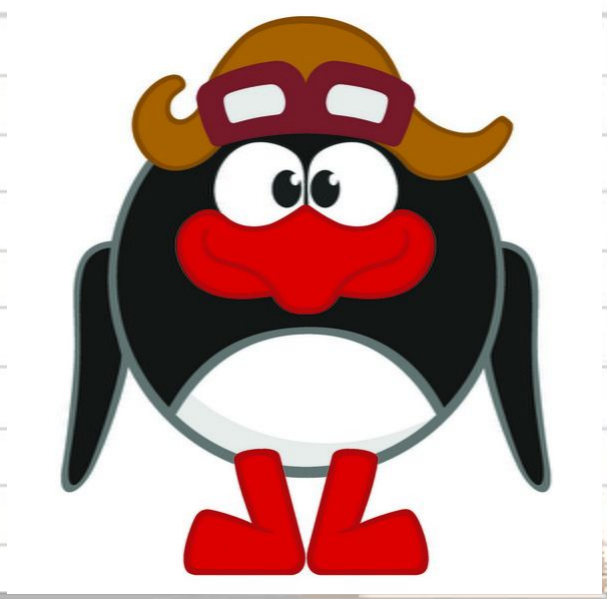

$5 \overset{-}{\frown} 1 - 1 = \square$

$4 \overset{-}{\frown} 1 + 2 = \square$

$2 \overset{+}{\frown} 2 + 1 = \square$

$3 \overset{+}{\frown} 1 + 1 = \square$

Спасибо за работу!

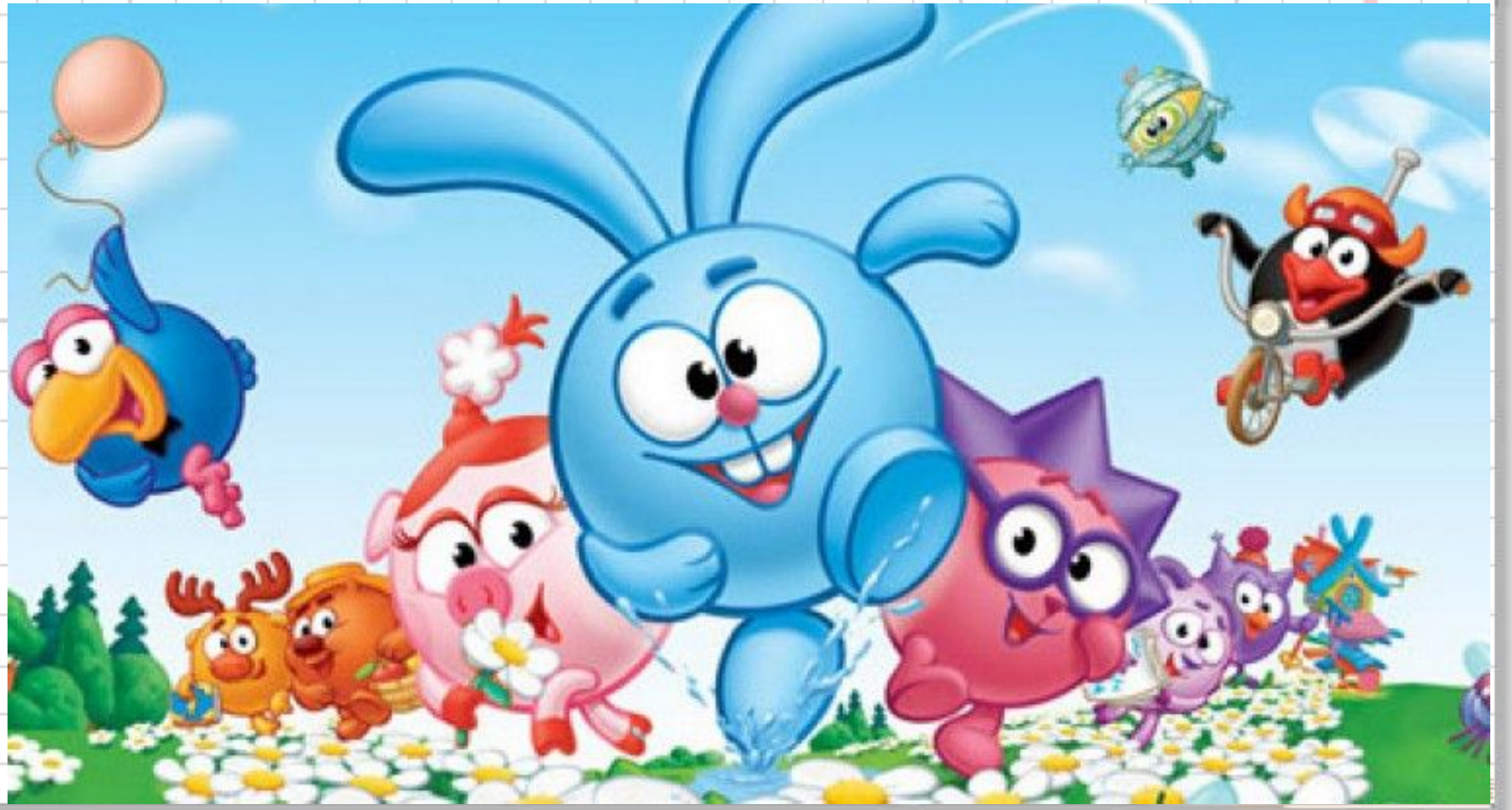