Бетті тең екі бөлікке бөлу.

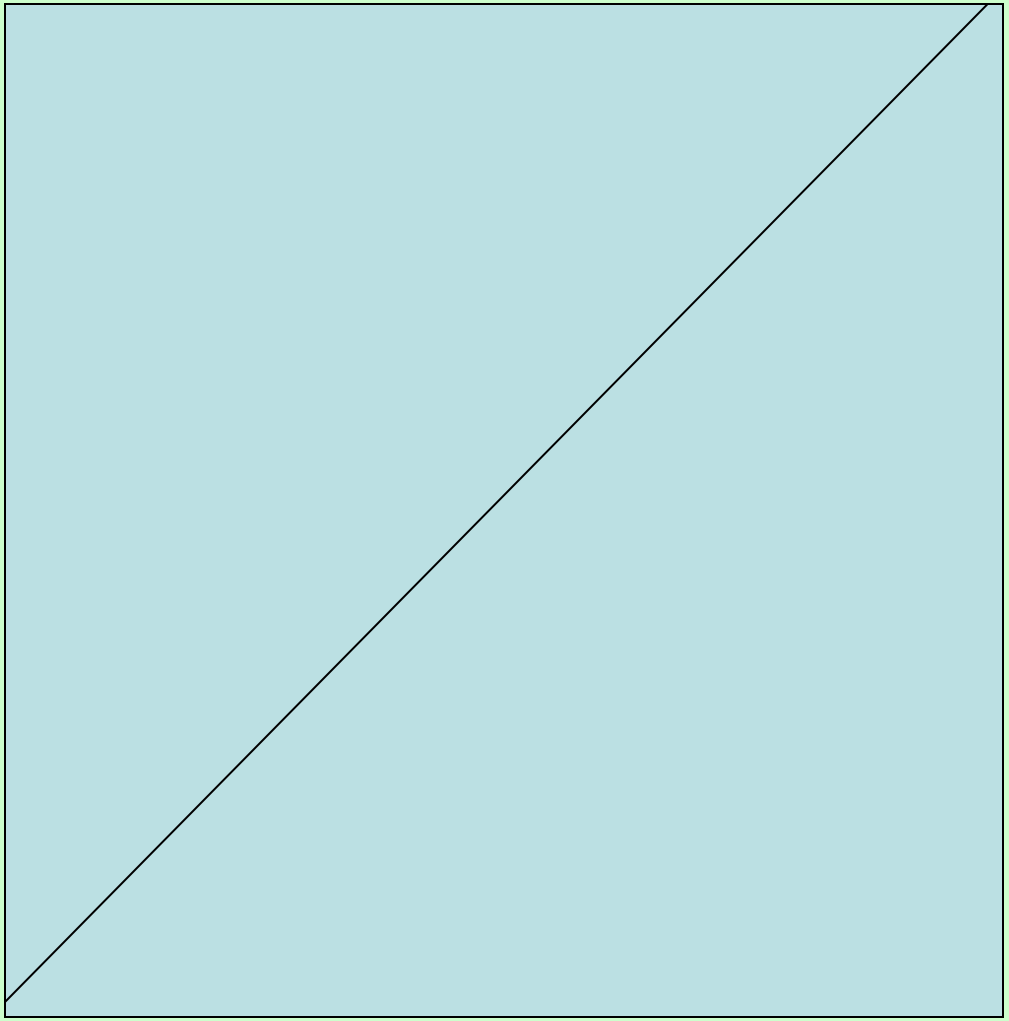

Сурет салу.

Дәптер бетін тең екі бөлікке бөл.

Қалай бөлуге болады?

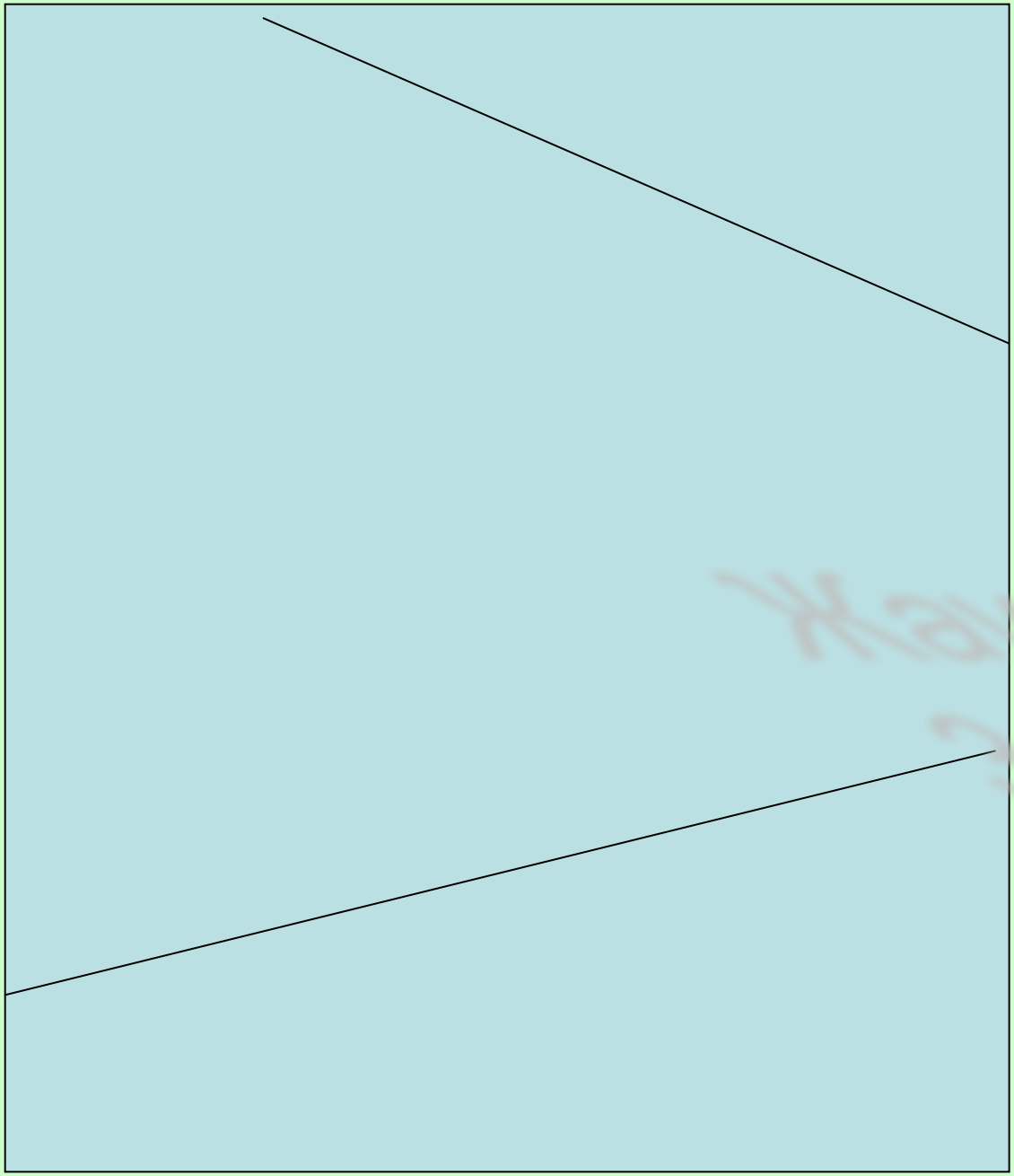

Дәптер бетін 2 түзу арқылы неше рет бөлуге болады?

Жауабы:

3 рет

Екі дөңгелекті көк және қызыл түспен боя. Неше тәсілі бар?

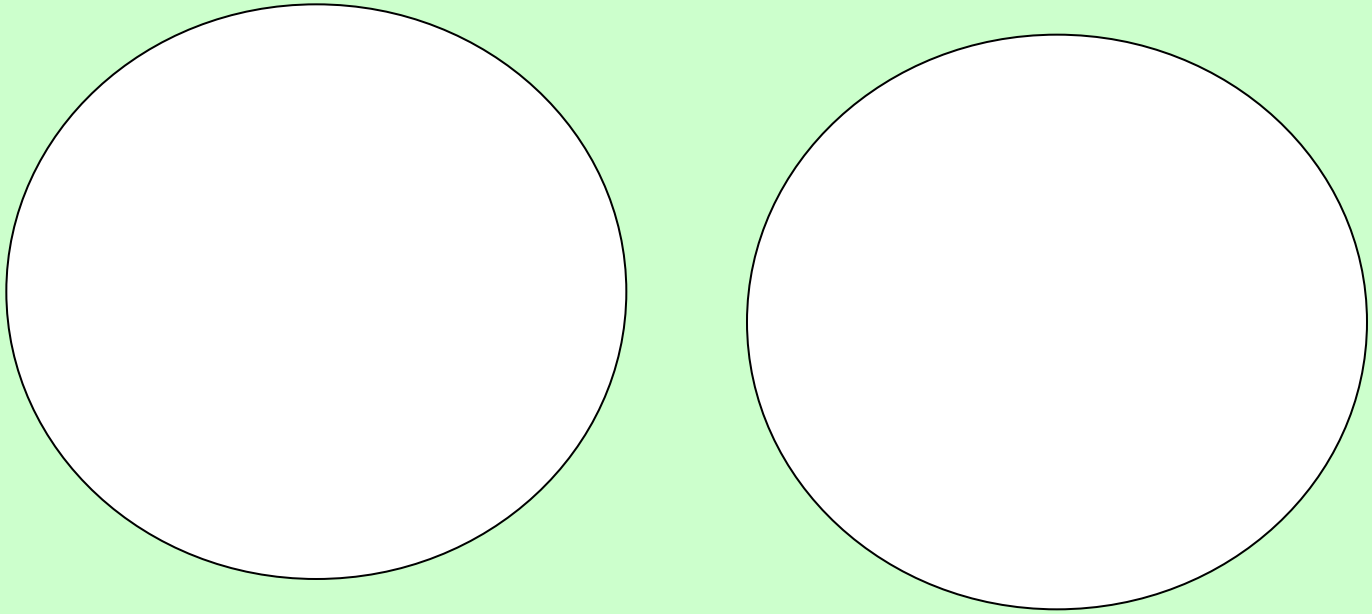

1

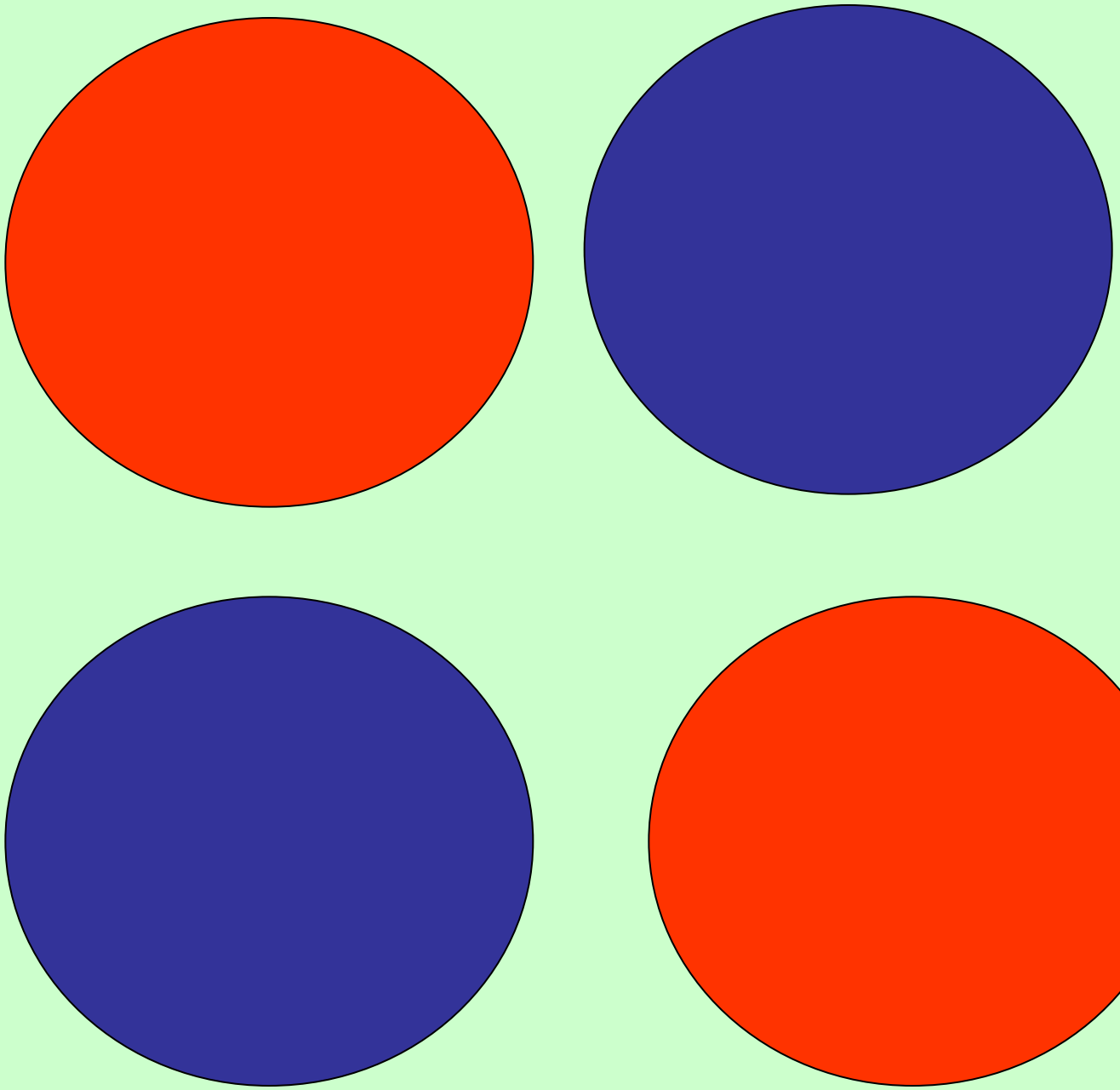

2

1 - ден 10 - ға дейінгі сандардың қосындысы нешеге тең?

Жауабы: 55