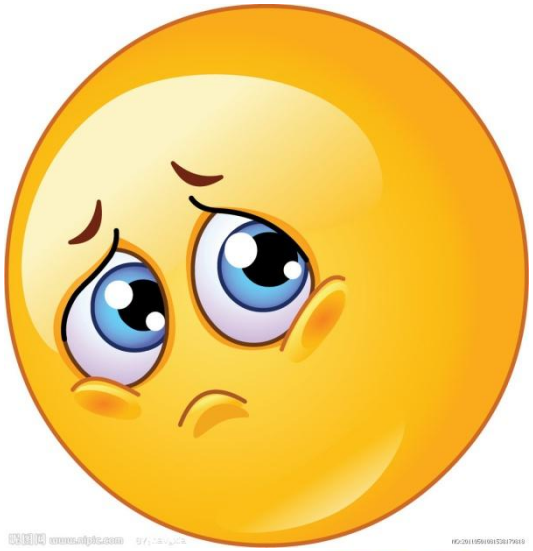

3

2

1

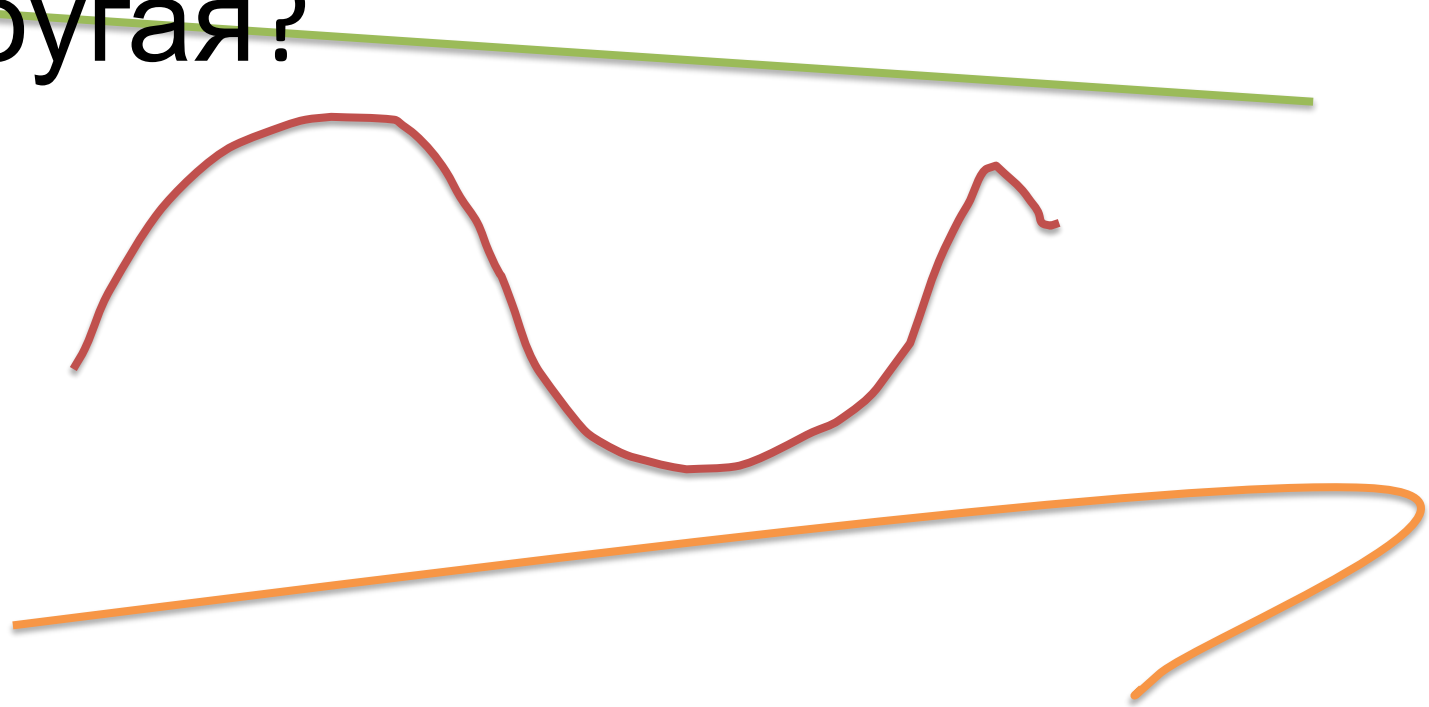

Якая са стужак самая доўгая?

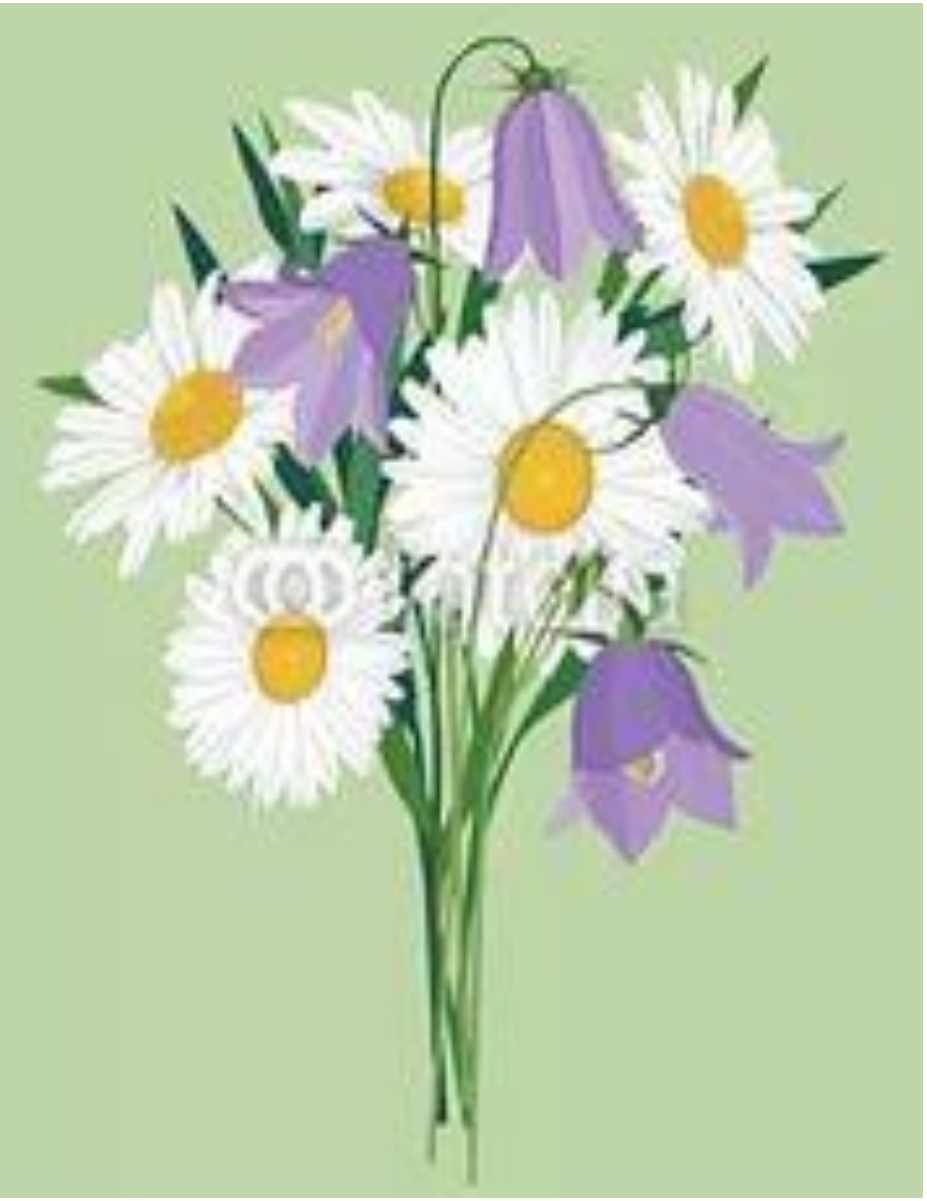

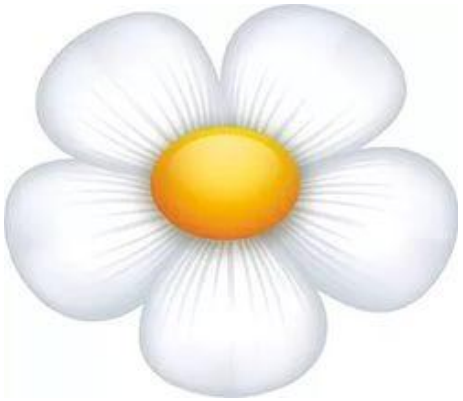

Якая стужка самая кароткая?

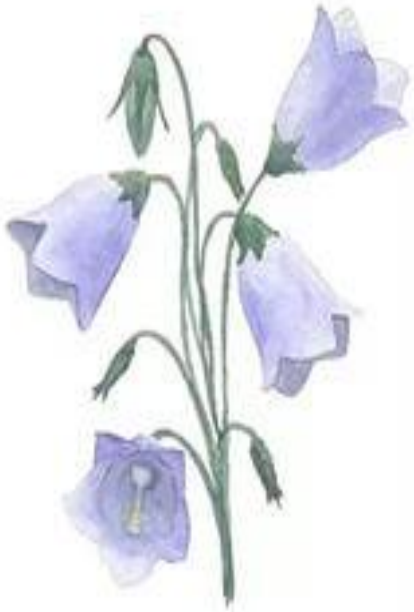

- ?

- 8

$20 - 5 =$

$16 - 8 =$

$13 + 7 =$

$7 + 7 =$

$15 + 4 =$

$12 - 5 =$

ДЗЯКУЮ!!!

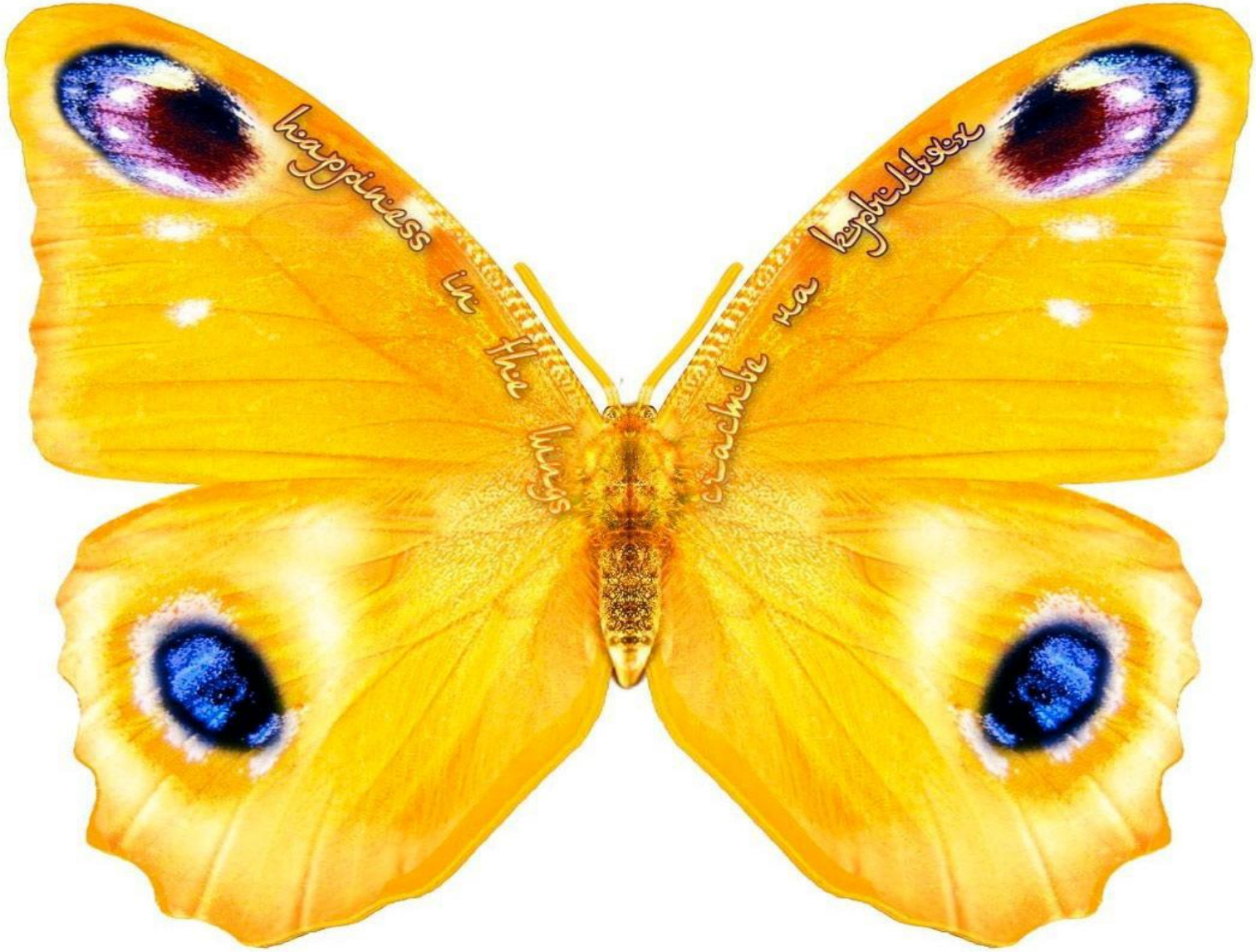