Путешествие в страну МАТЕМАТИКА

У меня сегодня всё получится!

СТРАНА ГЕОМЕТРИЯ

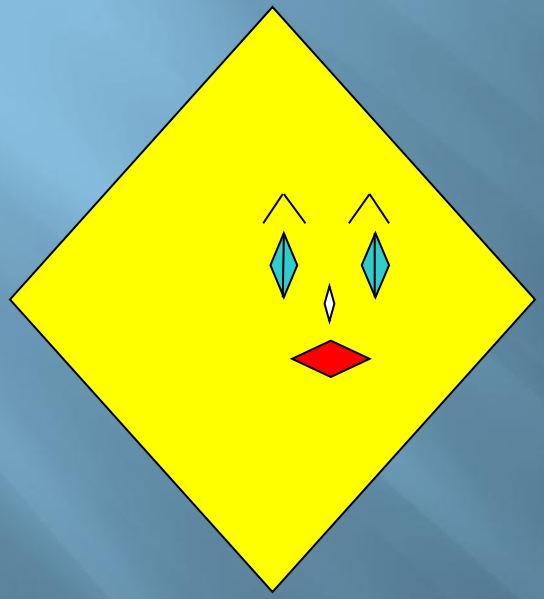

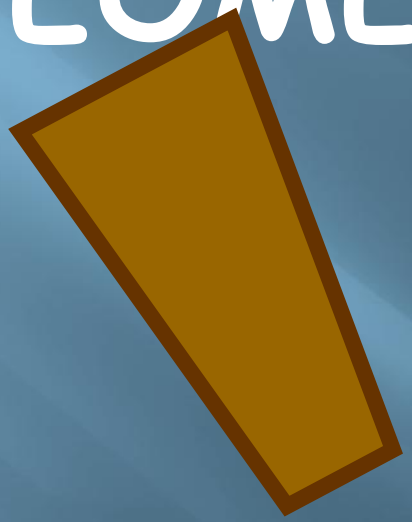

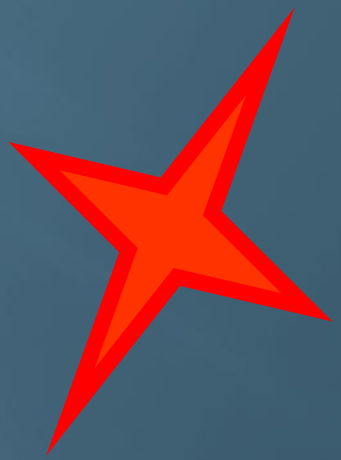

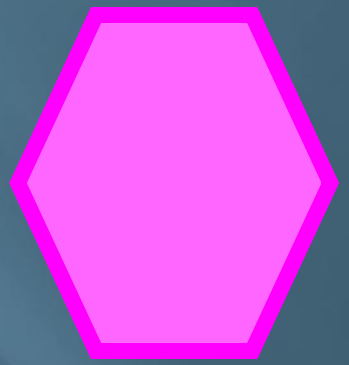

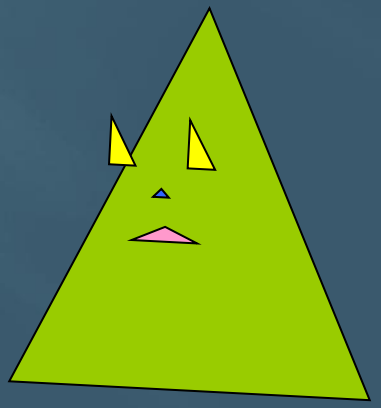

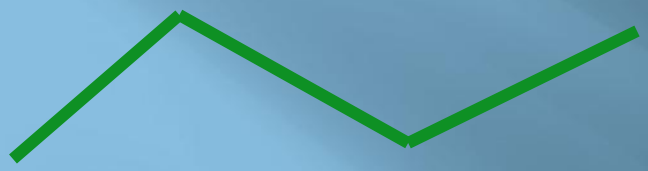

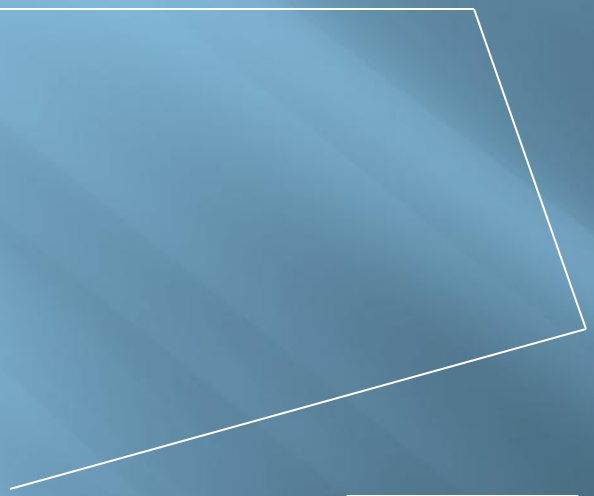

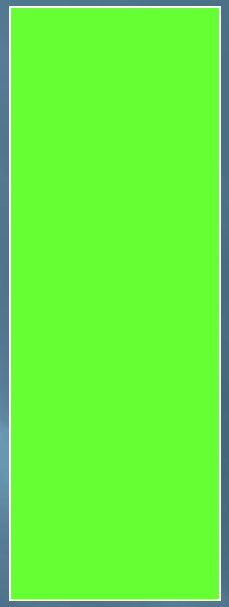

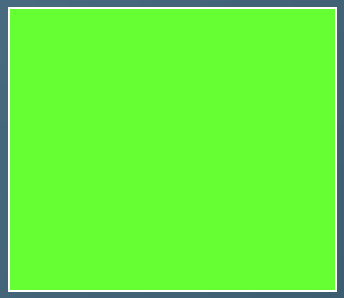

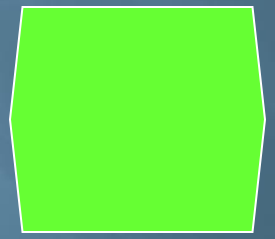

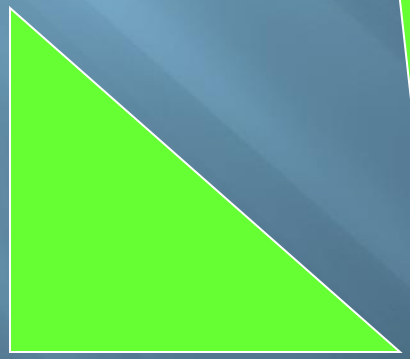

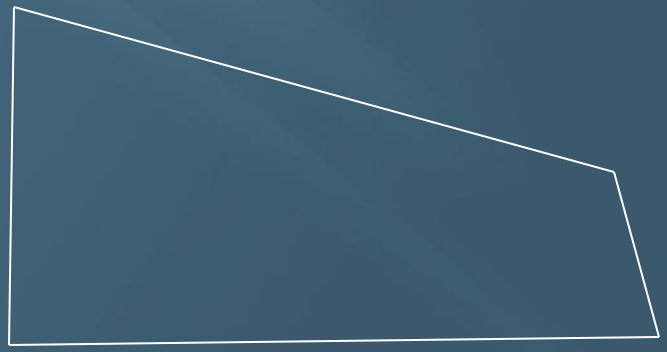

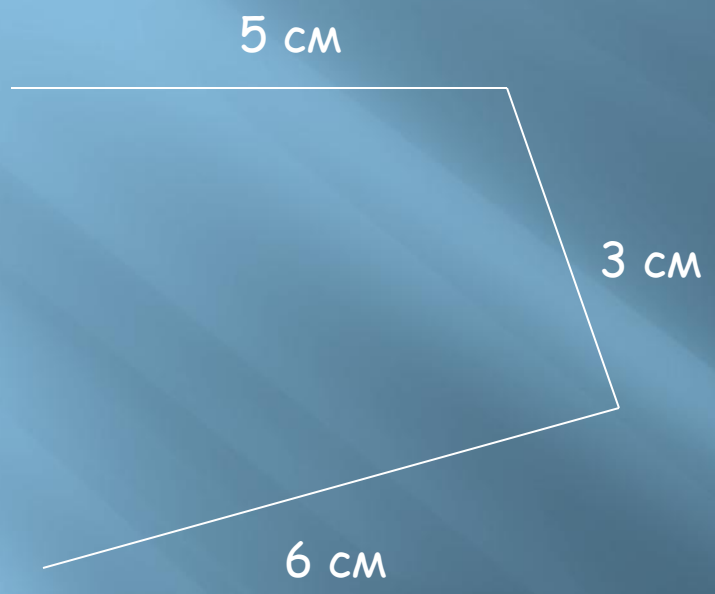

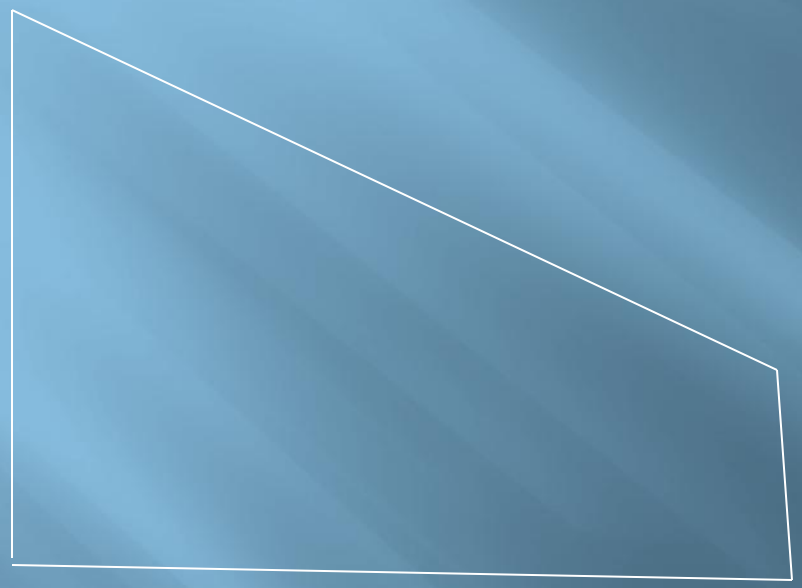

5+3+6=14 см

5см+3см+6см=14см

3+5+2+5=15см

3см+5см+2см+5см=15 см

ПЕРИМЕТР МНОГОУГОЛЬНИКА

Р - периметр

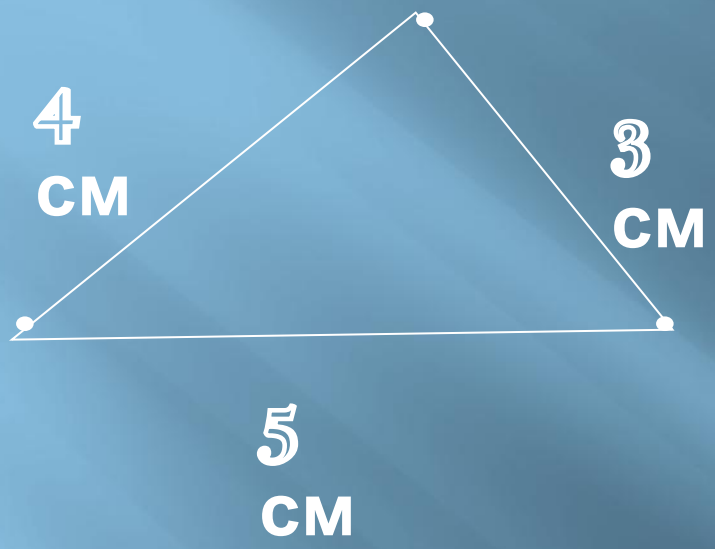

4 см + 5 см + 3 см = 12 см

Вычислите периметр многоугольников

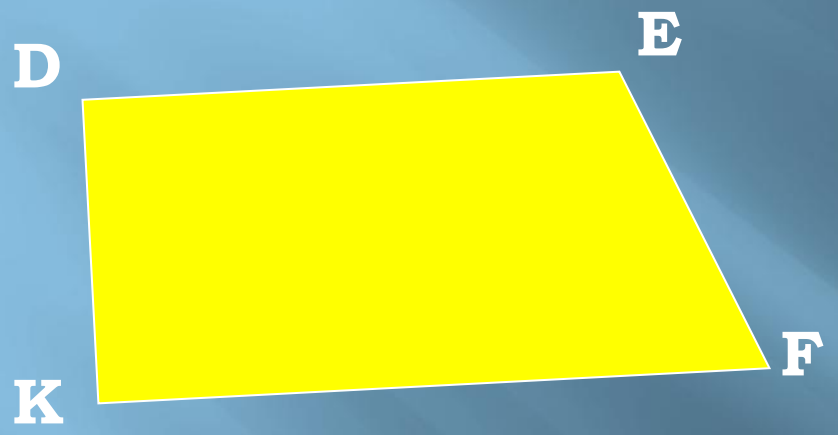

Результаты измерений:

KD = 2 см

DE = 3 см

EF = 2 см

FK = 4 см

Решение:

2+4+2+3=11 см

Ответ: Р - 11 см

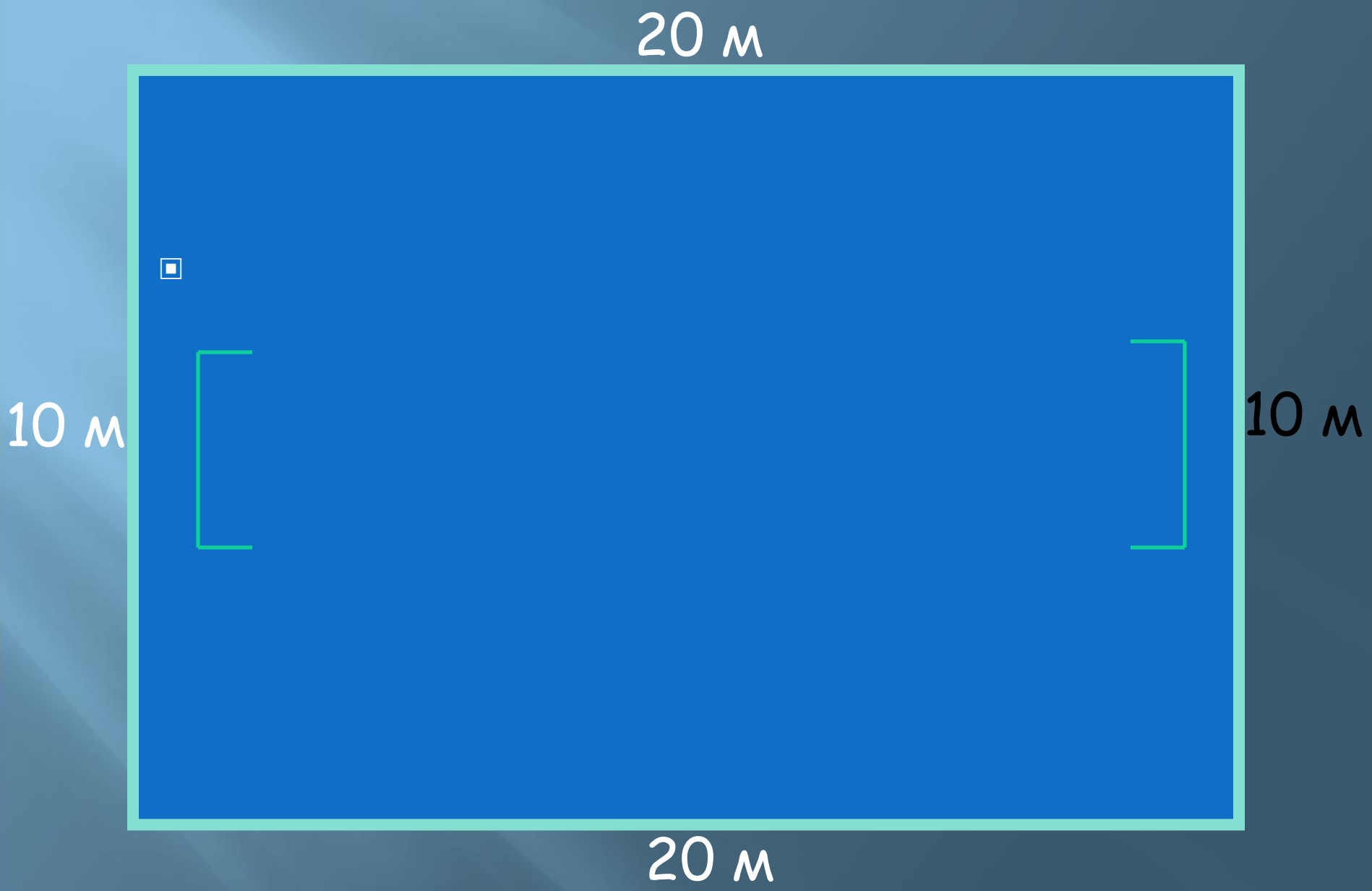
20 м
10 м
10 м
20 м

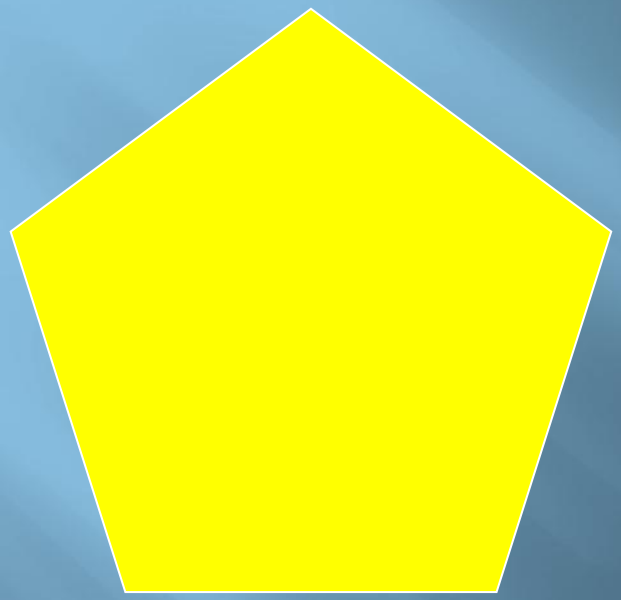

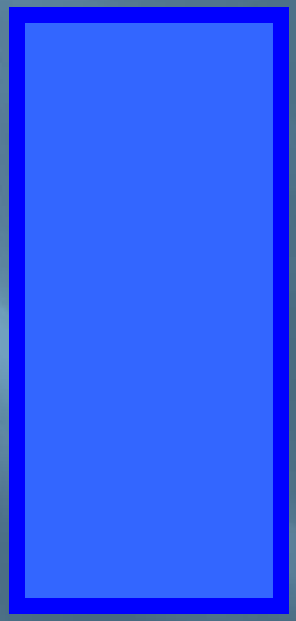

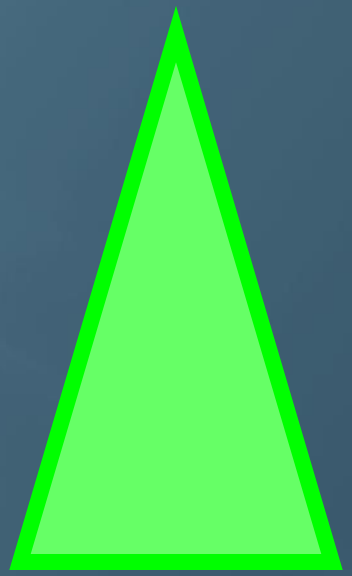

!

! ?

...

СПАСИБО ЗА РАБОТУ !

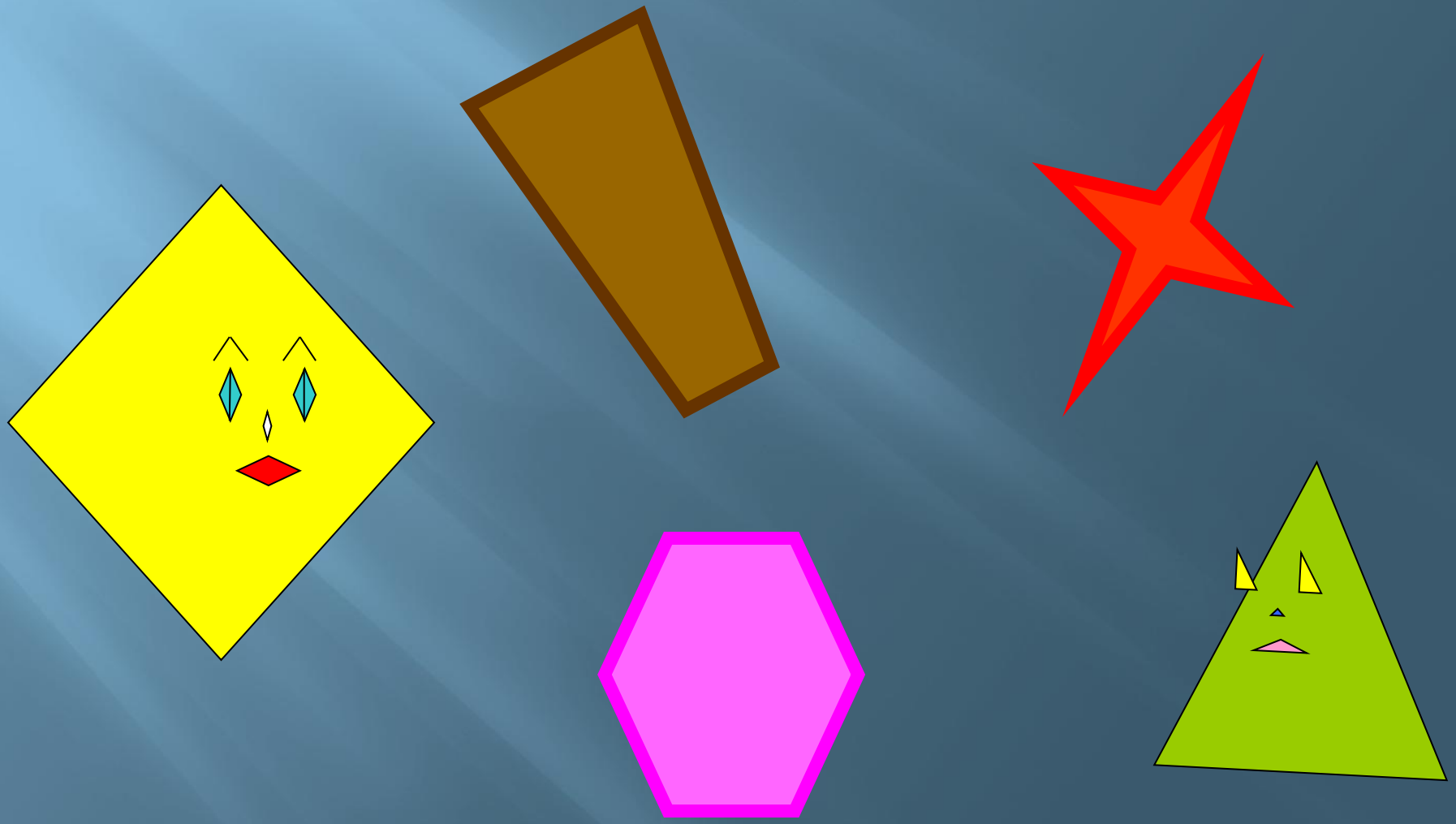