23 fevral 2011-ci il

riyaziyyat
1D

Müəllim: Tağıyeva Güləbətin.

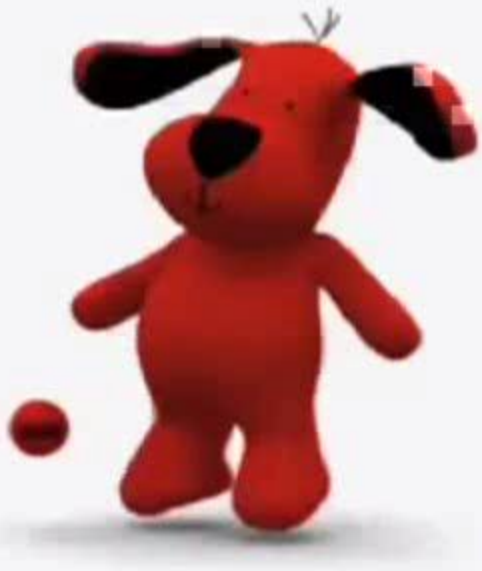

23 fevral 2011-ci il

Həndəsi fiqurların qruplaşdırılması

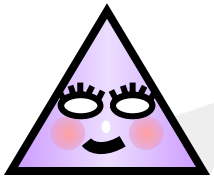

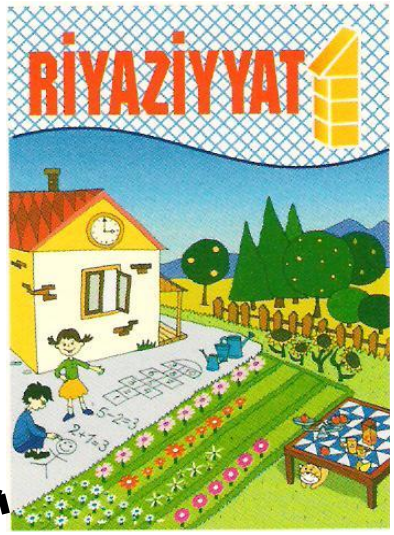

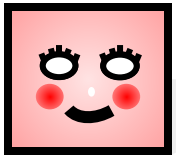

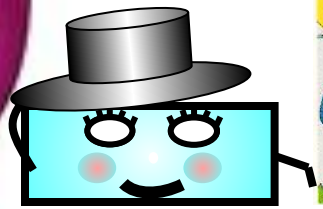

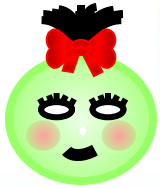

TƏDQIQAT SUALI

BÜTÜN HƏNDƏSI FIQURLAR EYNI OLSA YDI NƏ OLARDI?

23 fevral 2011-ci il

Həndəsi fiqurların qruplaşdırılması

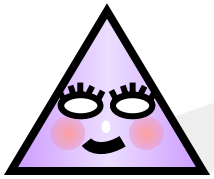

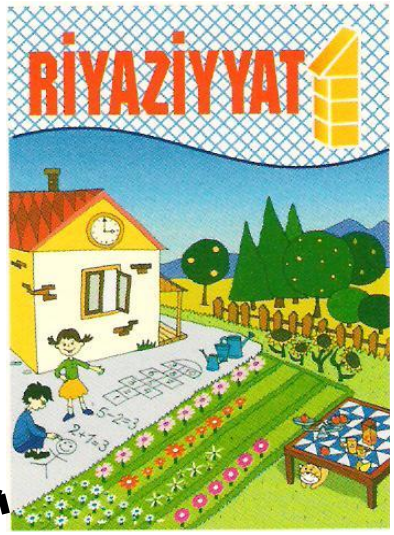

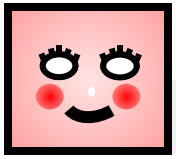

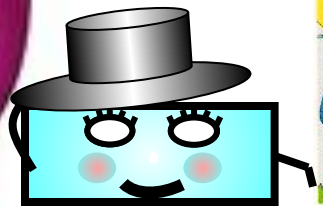

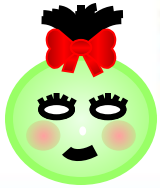

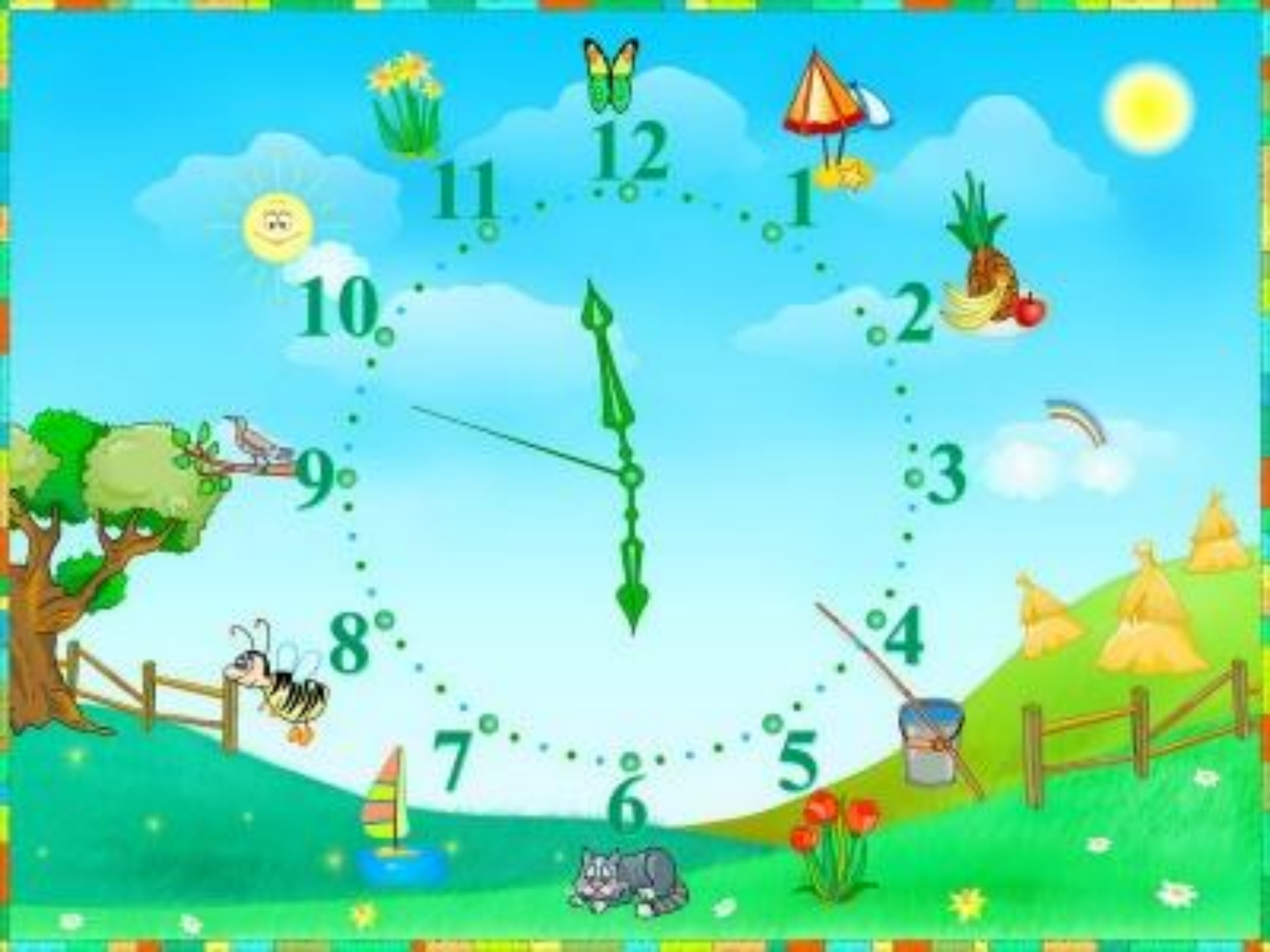
12
1
2
3
4
5
6
7
8
9
10
11

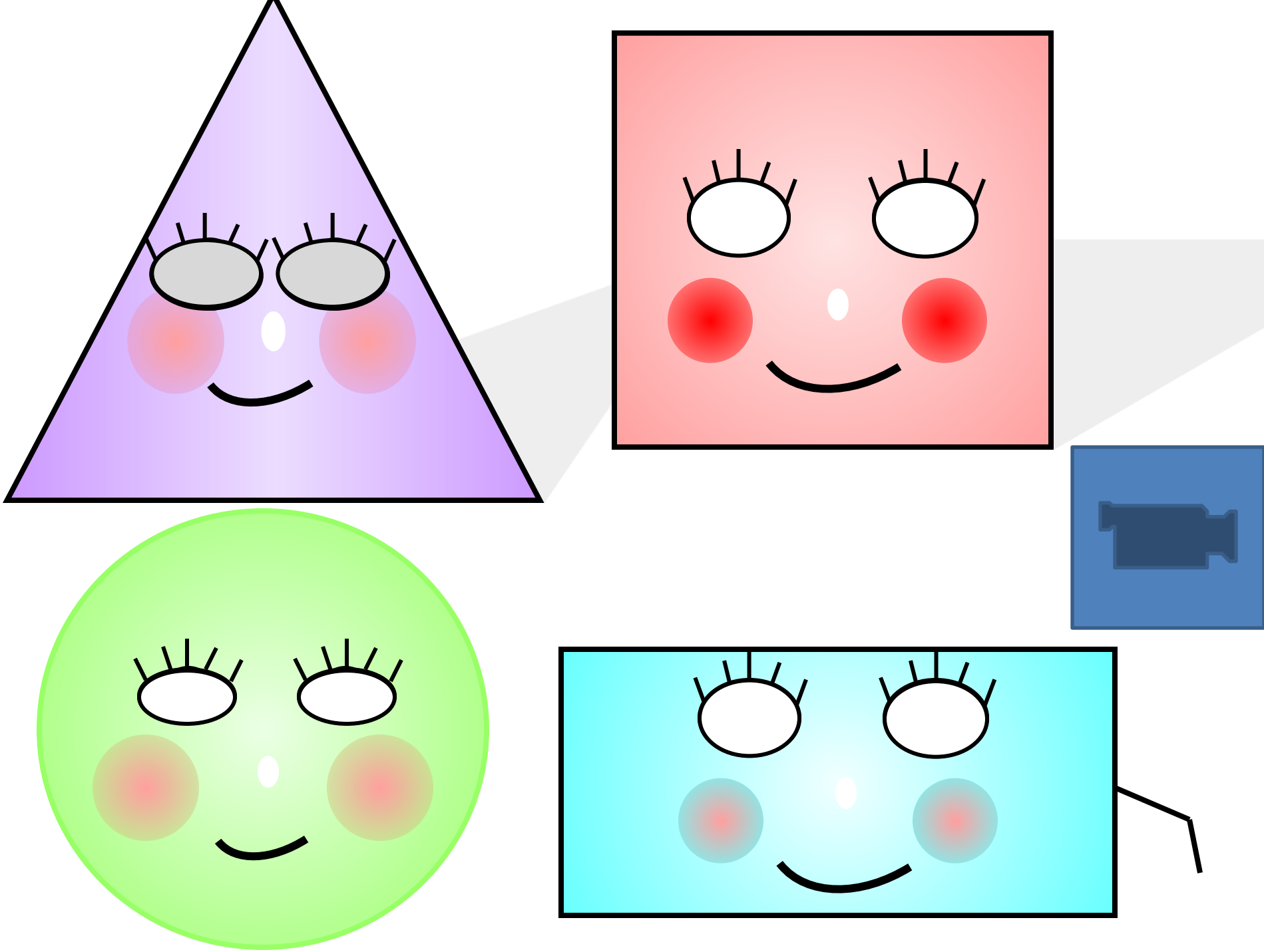

1.

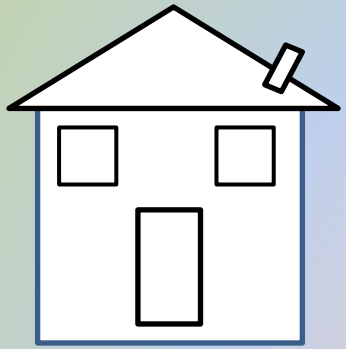

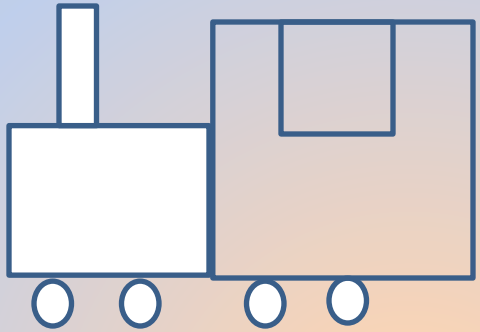

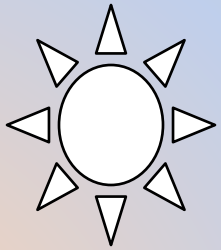

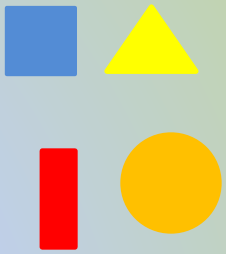

Şəklə bax! Kvadratları göy, üçbucağı sarı, düzbucaqlıları qırmızı, dairəni narıncı rəngdə rənglə.

2.

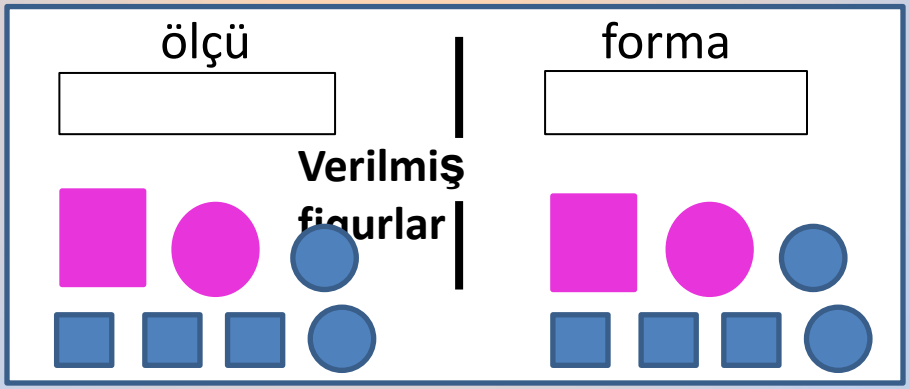

Fiqurları verilmiş əlamətə görə qruplaşdırın və riyazi ifadəsini yazın.

3. konstruktor

1.

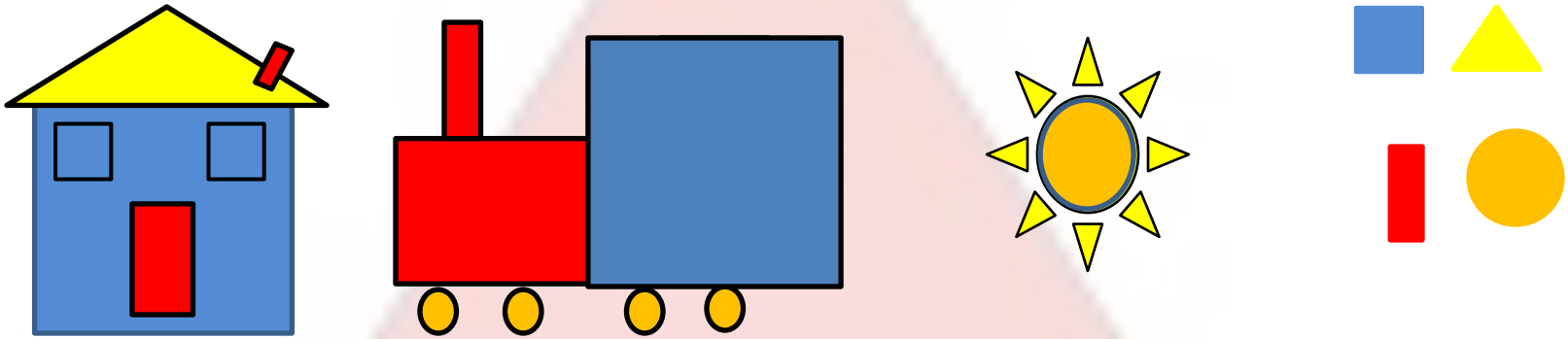

Şəklə bax! Kvadratları göy, üçbucağı sarı, düzbucaqlıları qırmızı, dairəni narıncı rəngdə rənglə.

2.

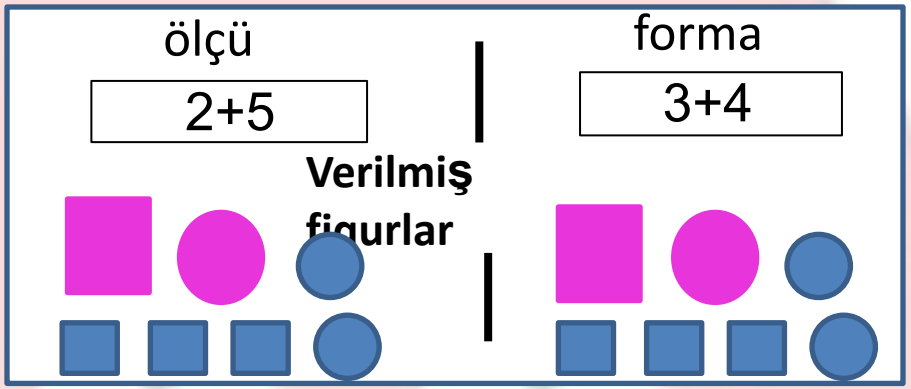

Fiqurları verilmiş əlamətə görə qruplaşdırın və riyazi ifadəsini yazın.

3.

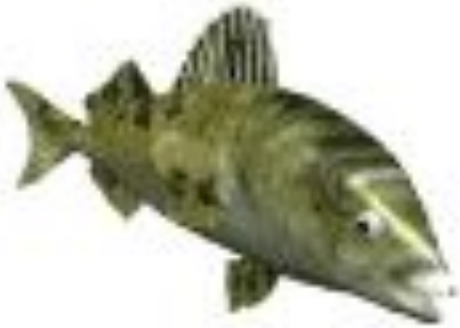

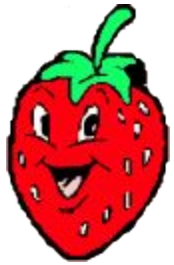

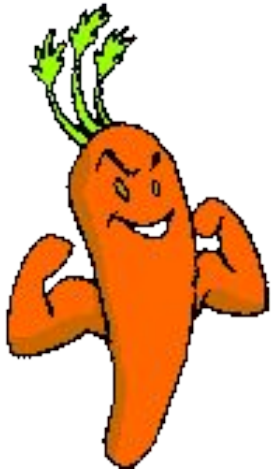

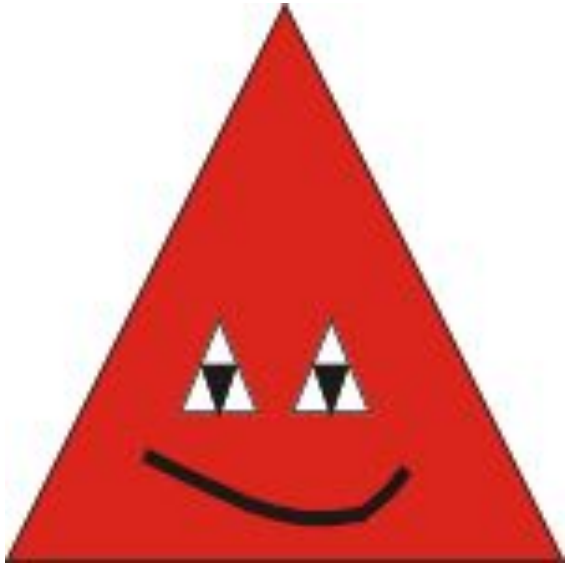

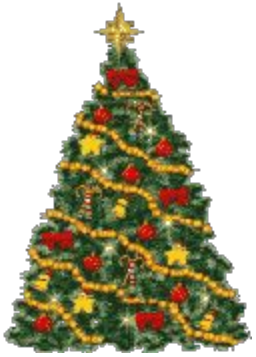

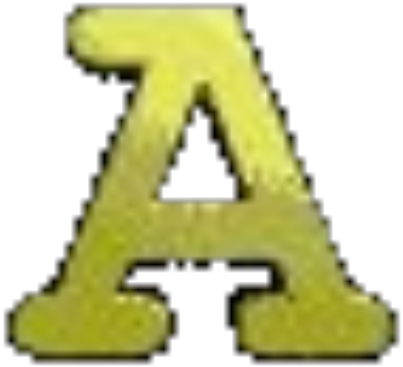

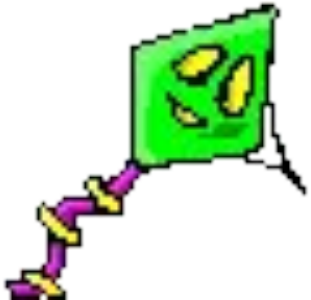

konstruktor

1.

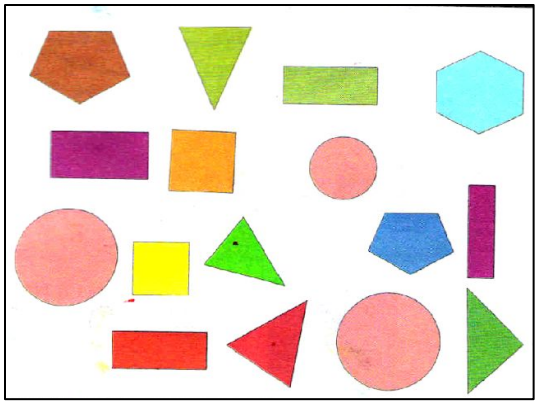

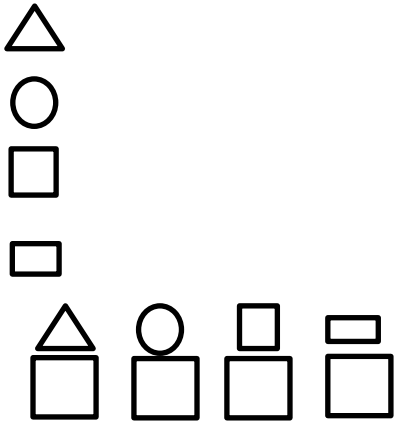

Sxemdə verilmiş fiqurların sayı qədər xana rəngləyin və sayını yazın.

2.

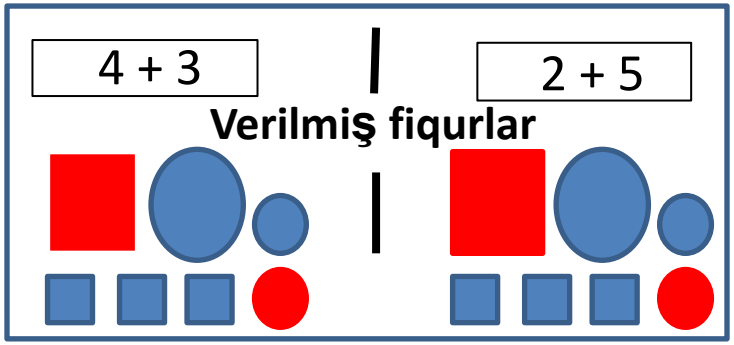

Verilmiş riyazı ifadələrdə hansı əlamətlər nəzərə alınmışdı?

3.

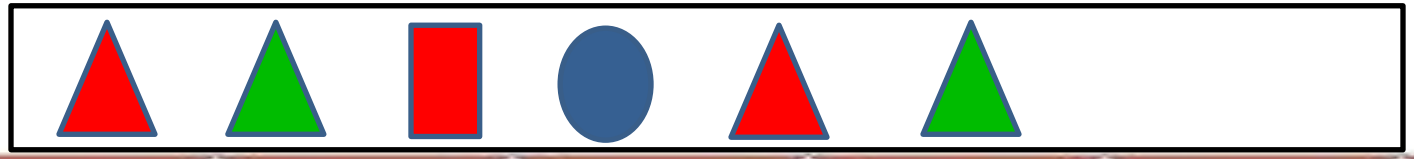

Ardıcıllığı tamamlayın.

1.

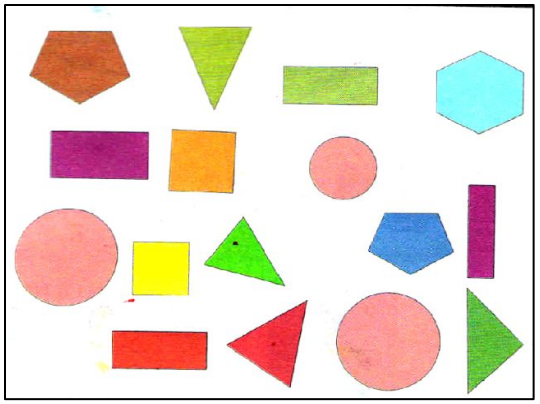

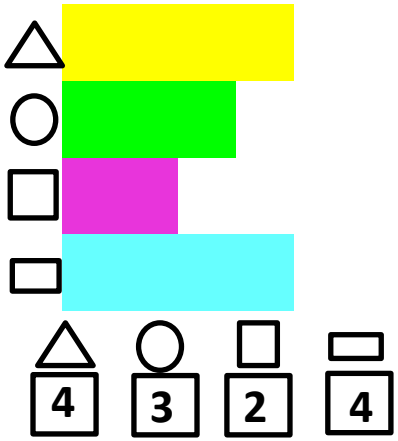

Sxemdə verilmiş fiqurların sayı qədər xana rəngləyin və sayını yazın.

2.

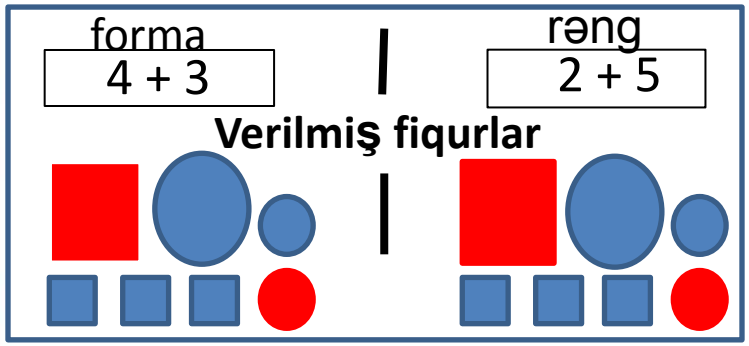

Verilmiş riyazı ifadələrdə hansı əlamətlər nəzərə alınmışdı?

3.

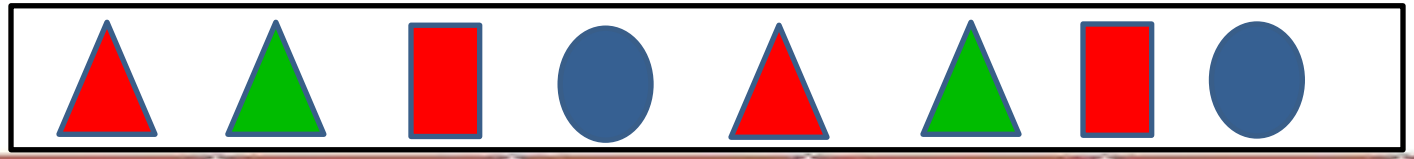

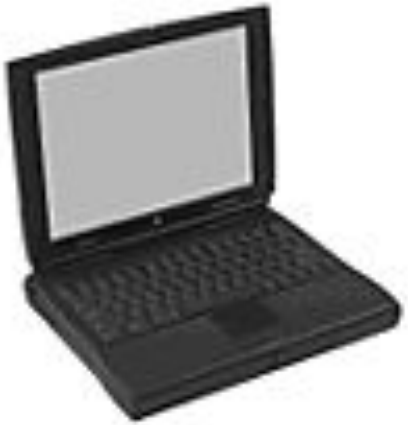

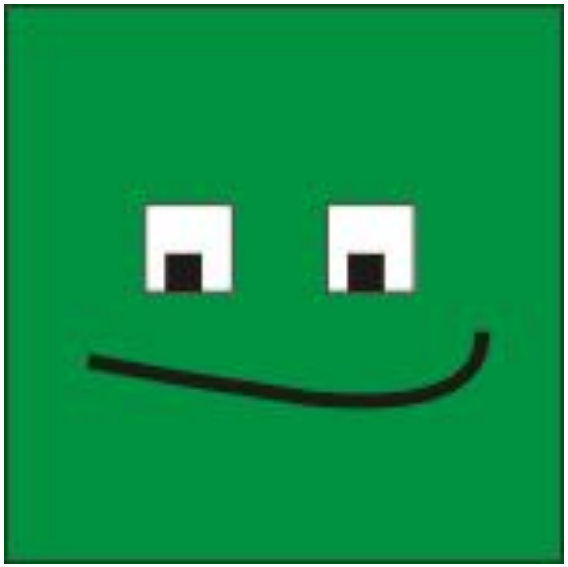

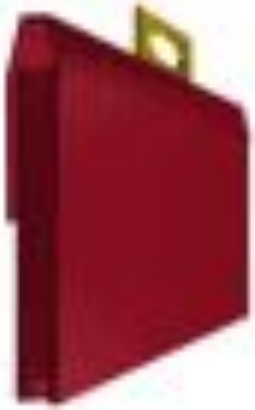

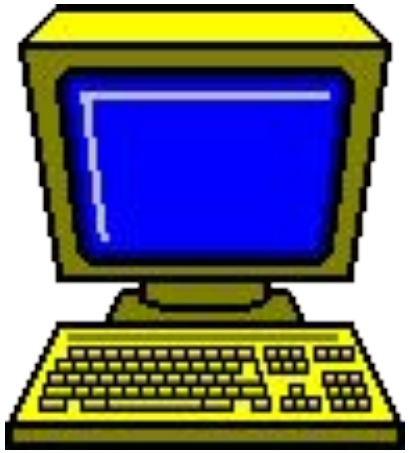

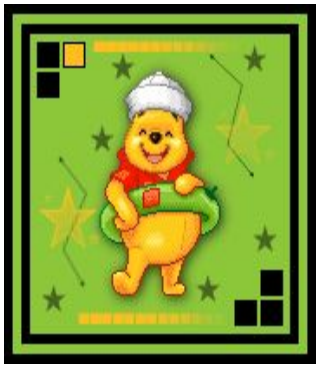

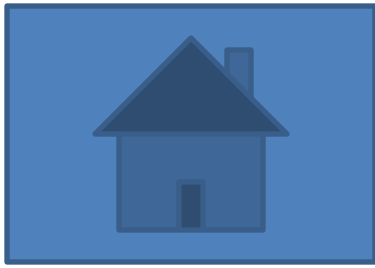

Ardıcıllığı tamamlayın.

1. 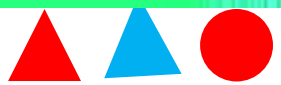 fiqurları aid olduqları hissədə çəkin.

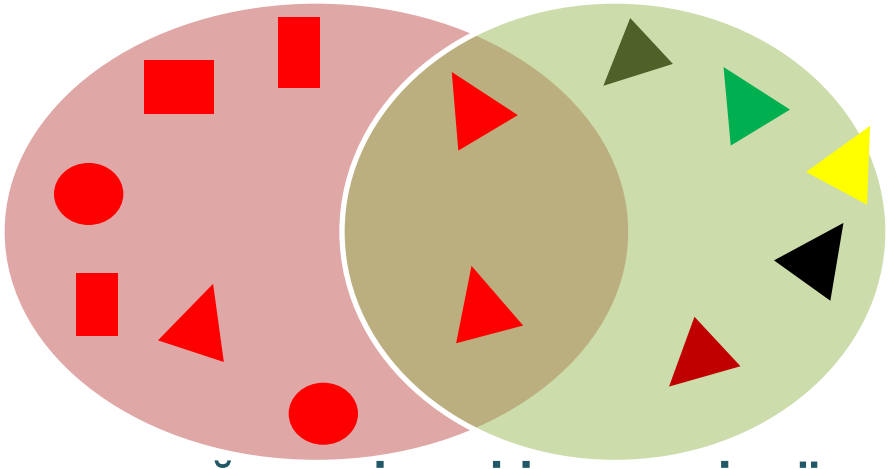

2.

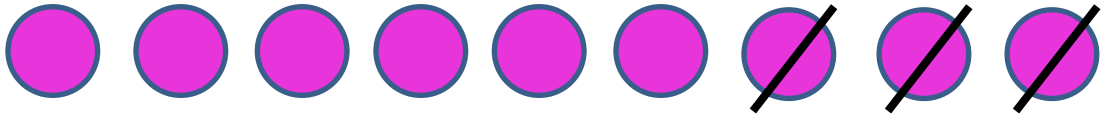

ŞƏKLƏ UYĞUN RİYAZİ İFADƏNİ GÖSTƏR.

3.

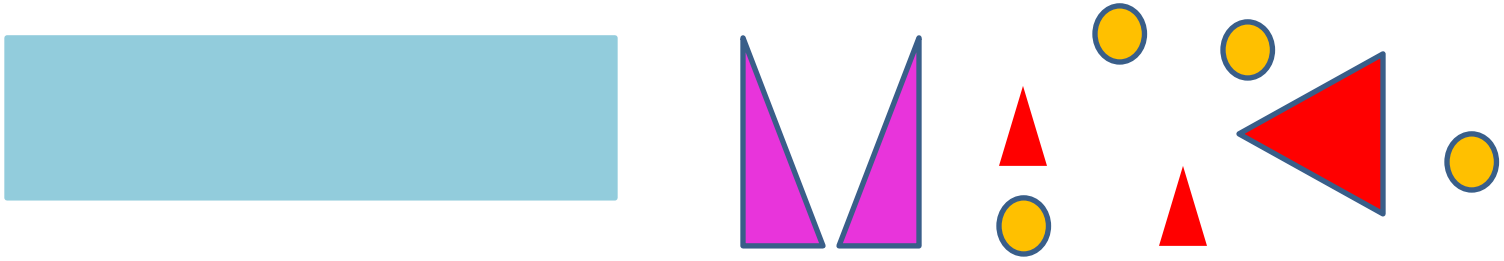

Həndəsi fiqurlardan raket qurun.

1. 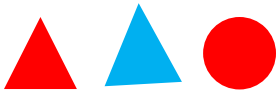 fiqurları aid olduqları hissədə çəkin.

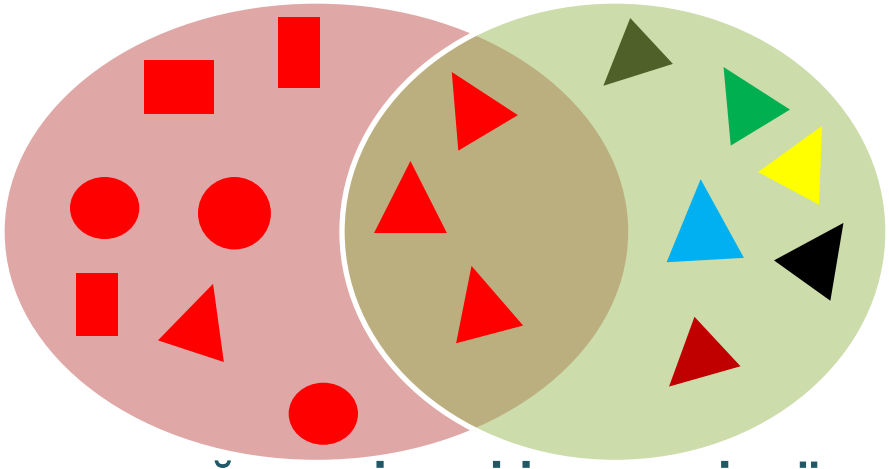

2.

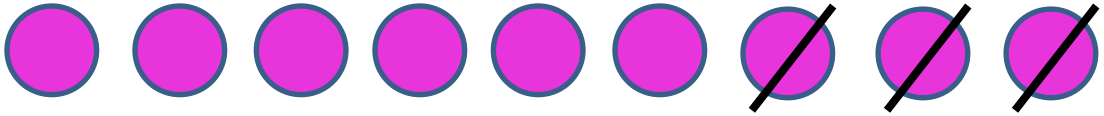

ŞƏKLƏ UYĞUN RİYAZİ İFADƏNİ GÖSTƏR.

9 - 3

3.

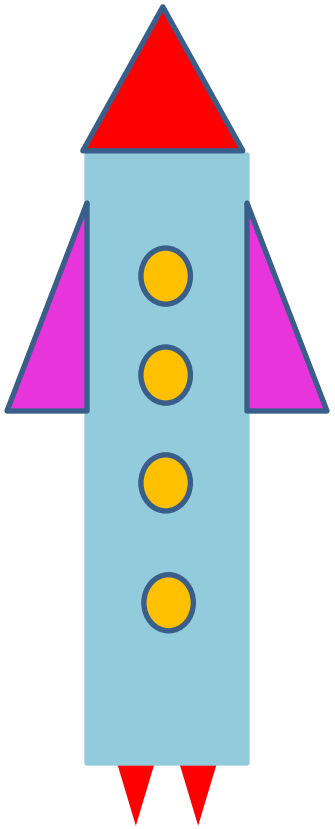

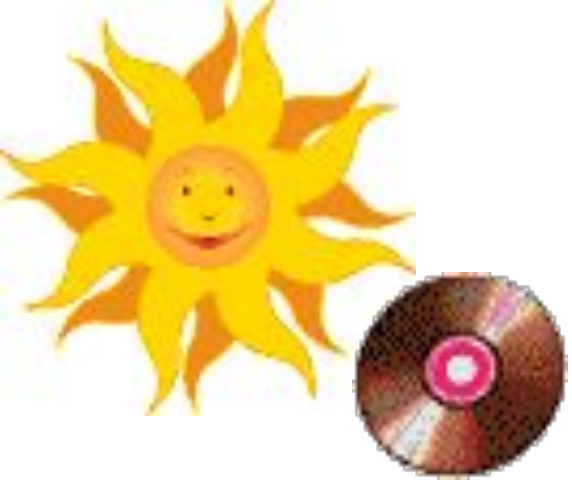

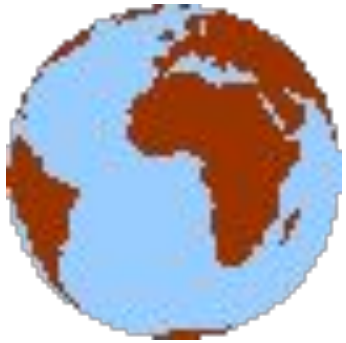

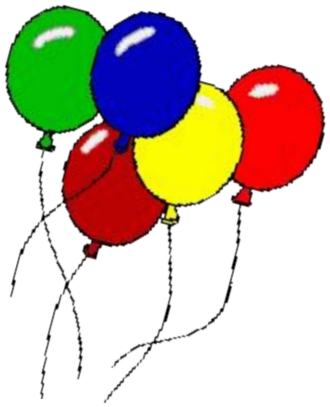

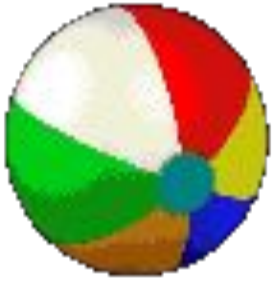

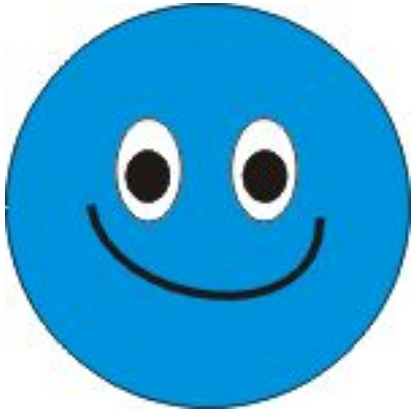

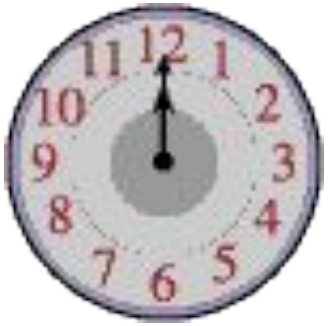

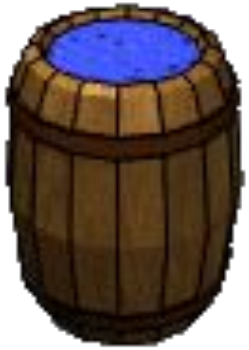

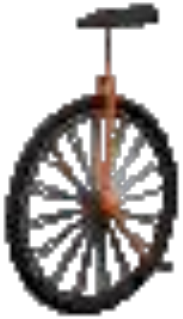

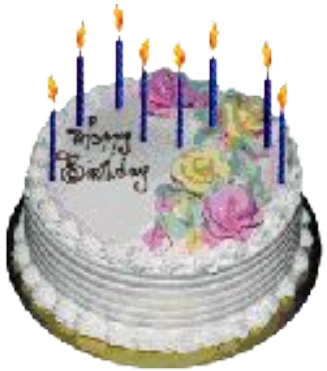

Həndəsi fiqurlardan raket qurun.

1.

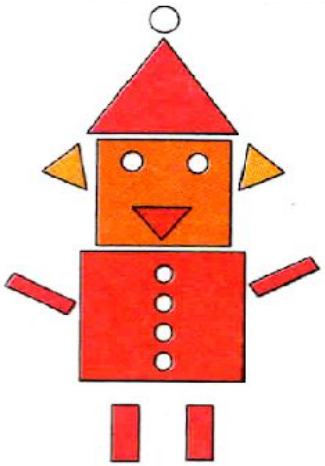

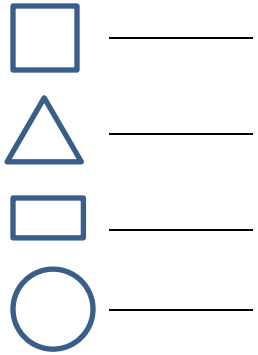

Şəkilə əsasən həndəsi fiqurların sayını müəyyənləşdirin.

2.

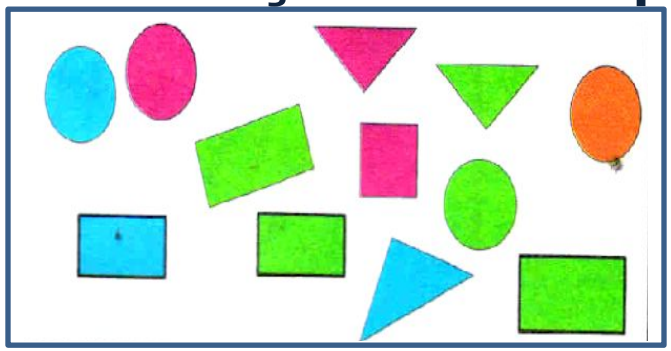

Verilmiş həndəsi fiqurlardan iki qrup seçin.

3.

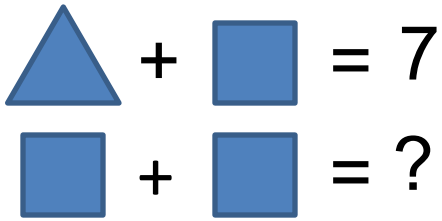

1.

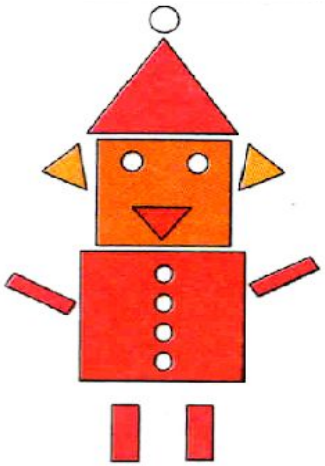

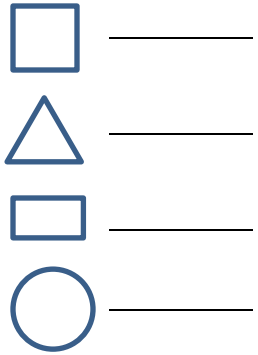

Şəkilə əsasən həndəsi fiqurların sayını müəyyənləşdirin.

2 ——

4 ——

4 ——

7 ——

2.

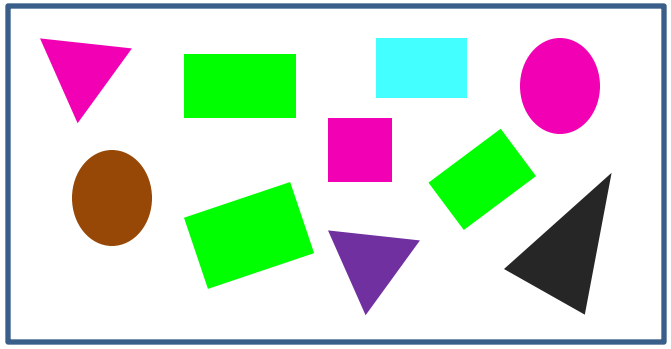

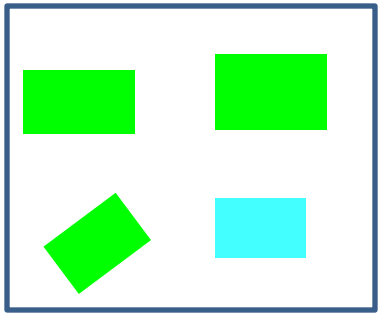

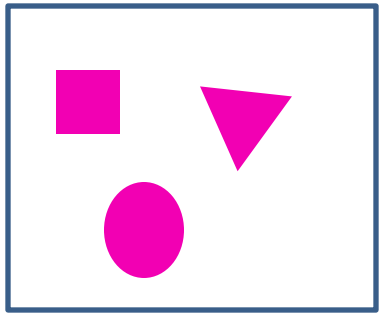

Verilmiş həndəsi fiqurlardan iki qrup seçin.

3.

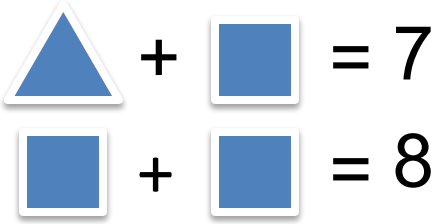

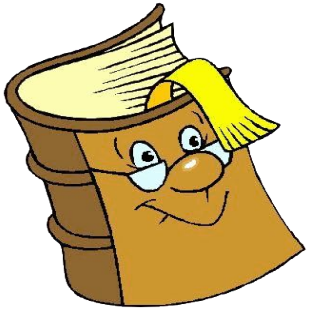

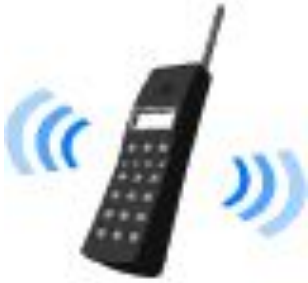

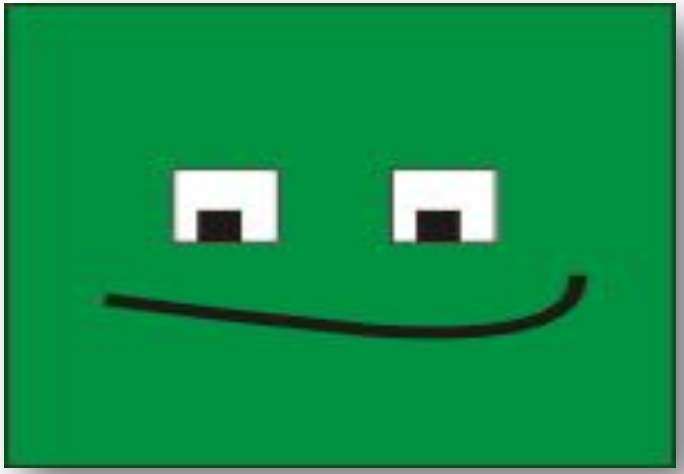

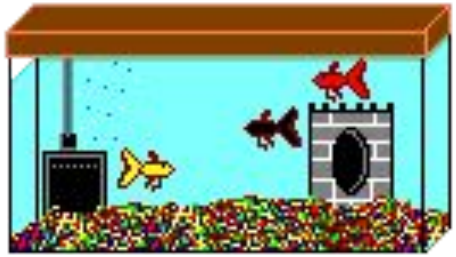

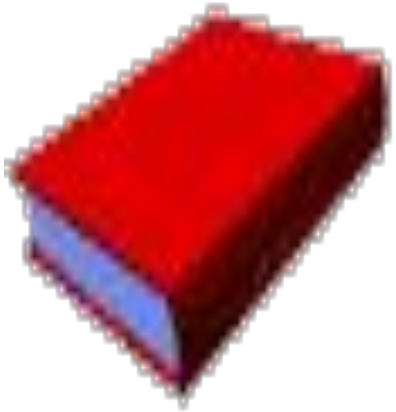

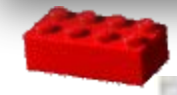

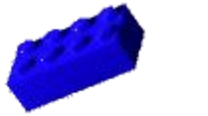

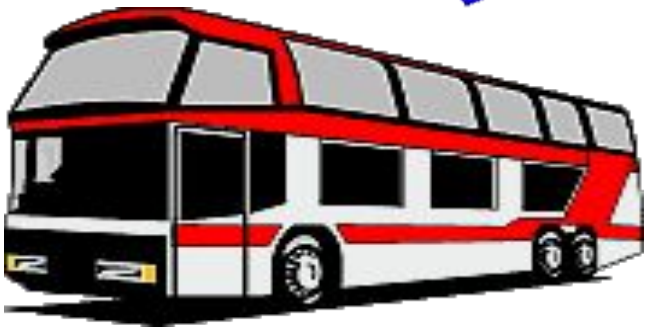

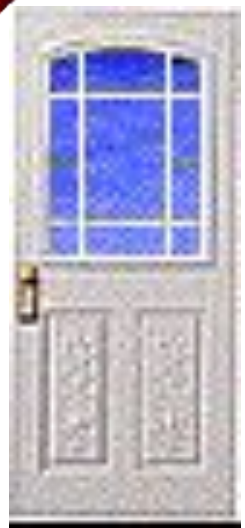

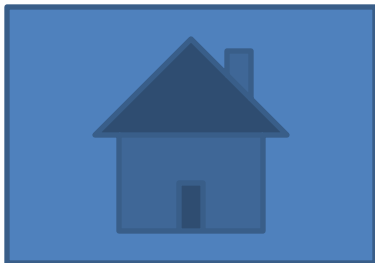

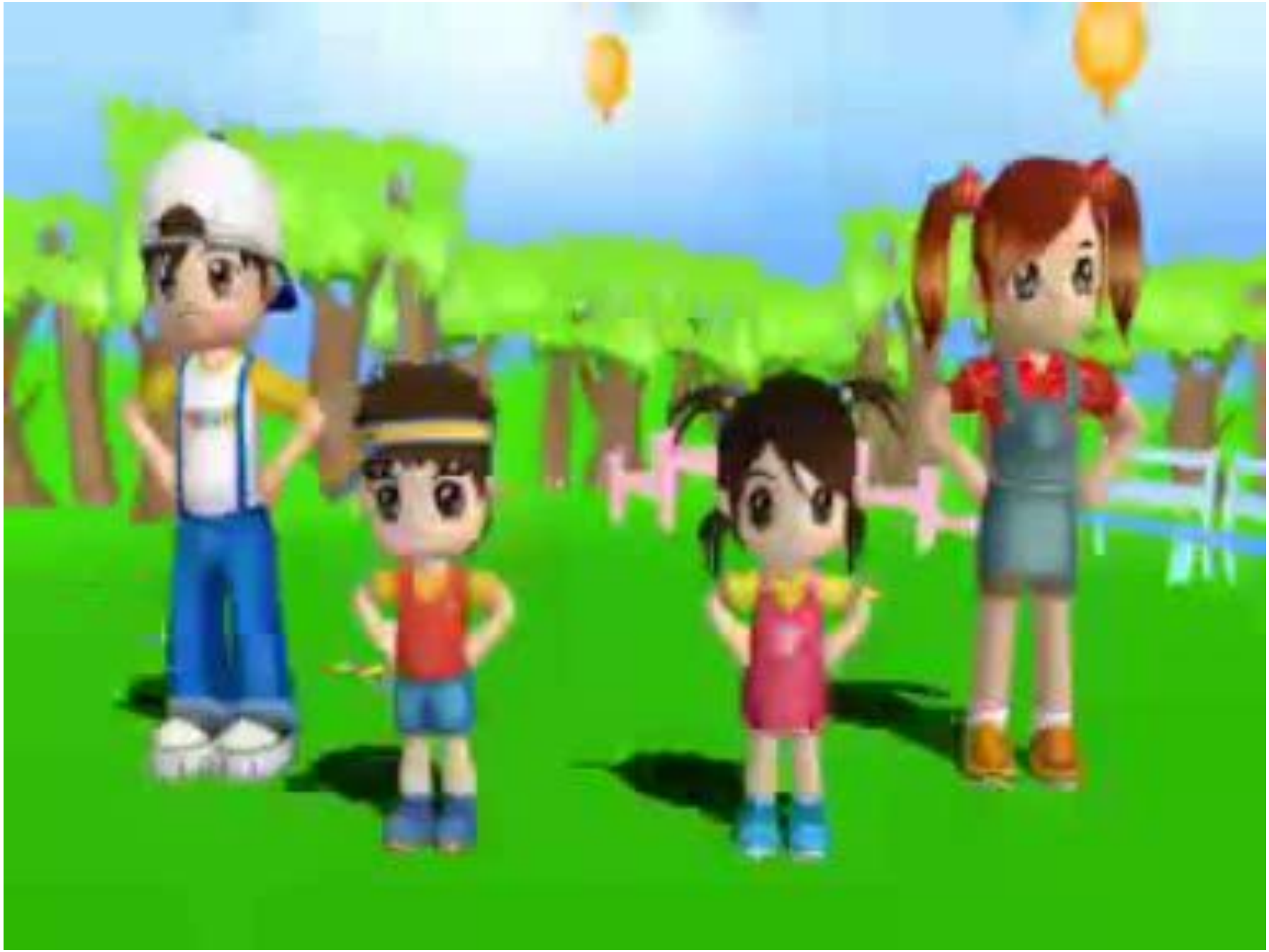

+ = 7

+ = 8

23 fevral 2011-ci il

Həndəsi fiqurların qruplaşdırılması

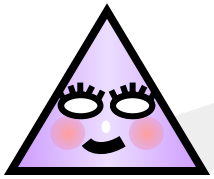

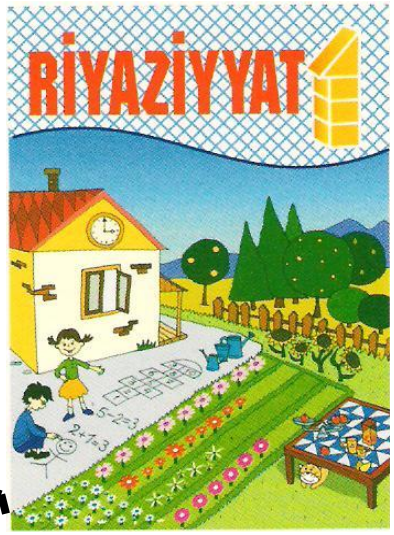

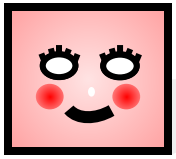

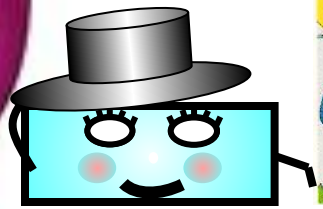

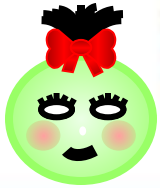

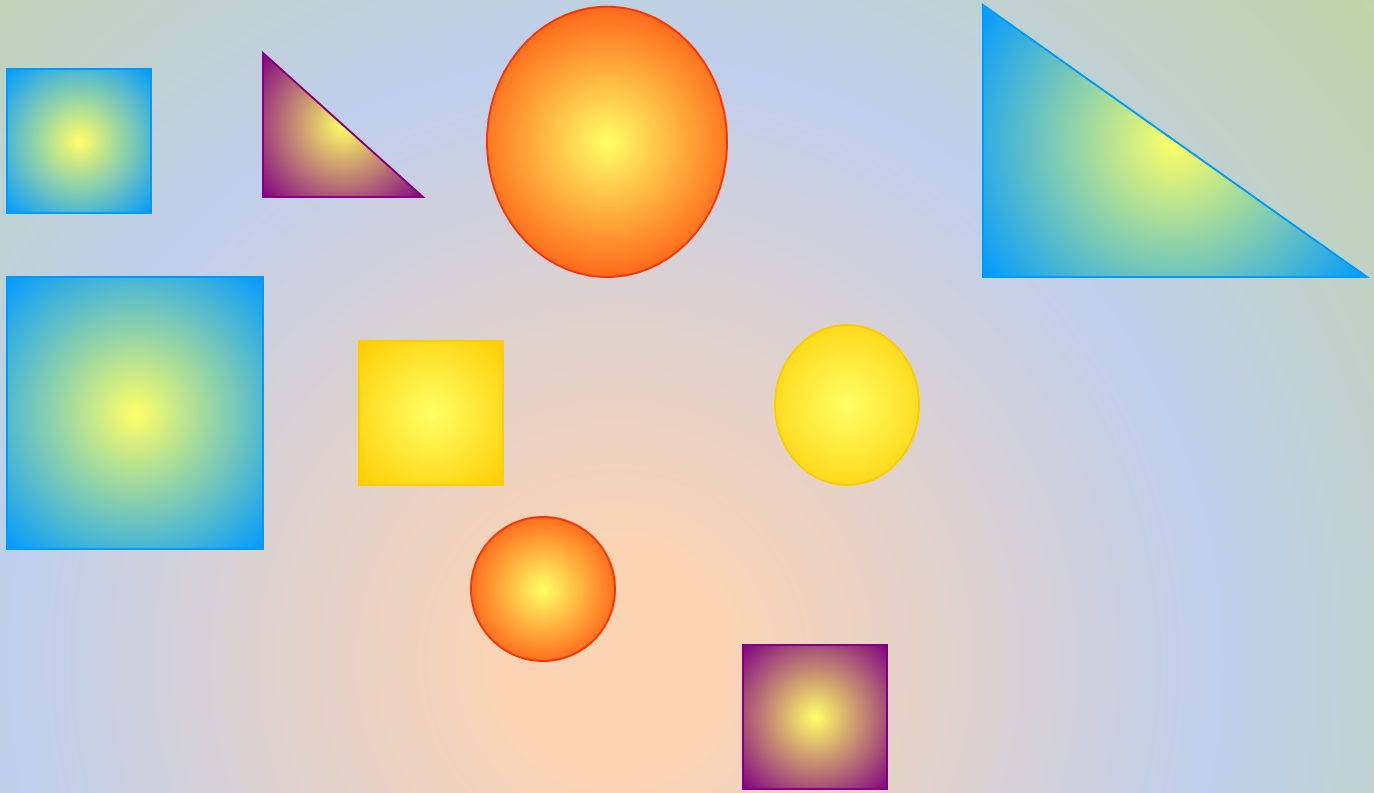

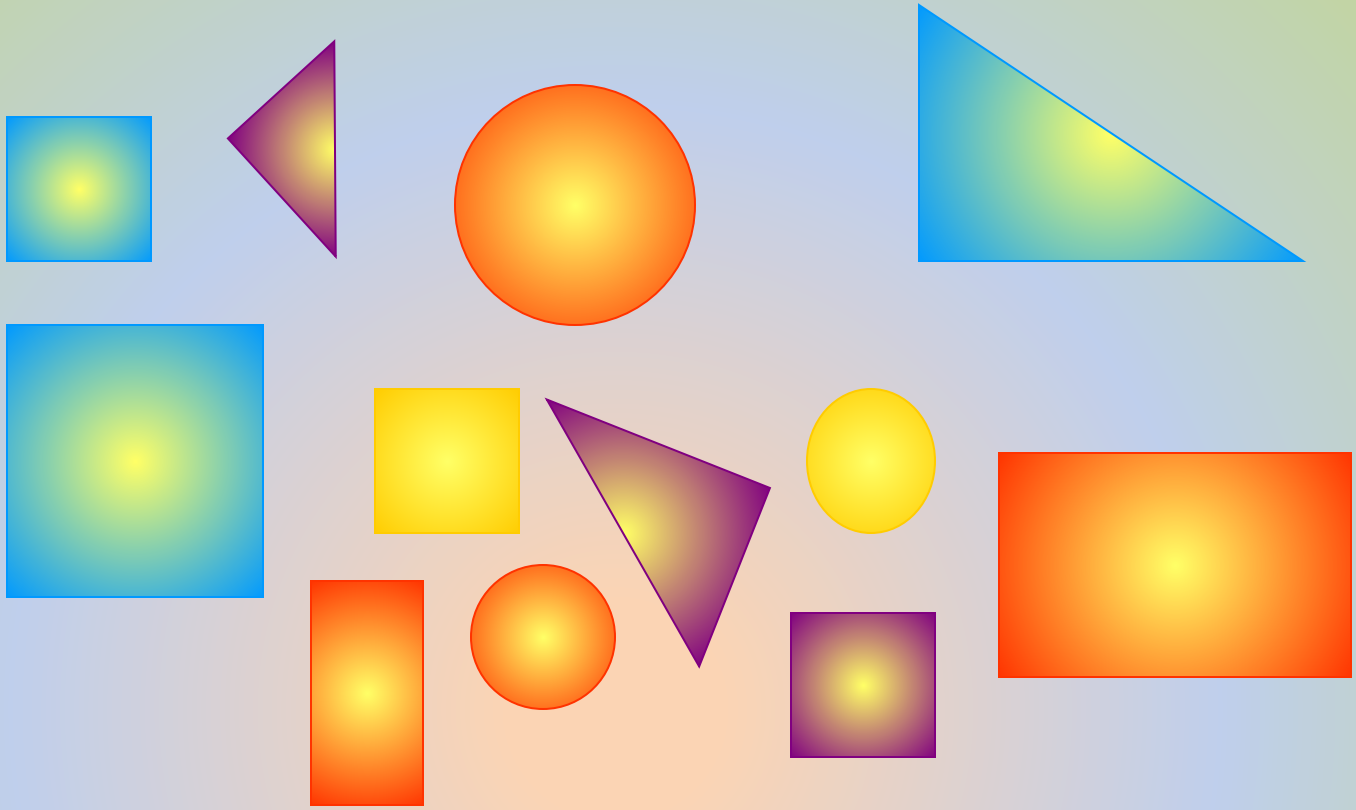

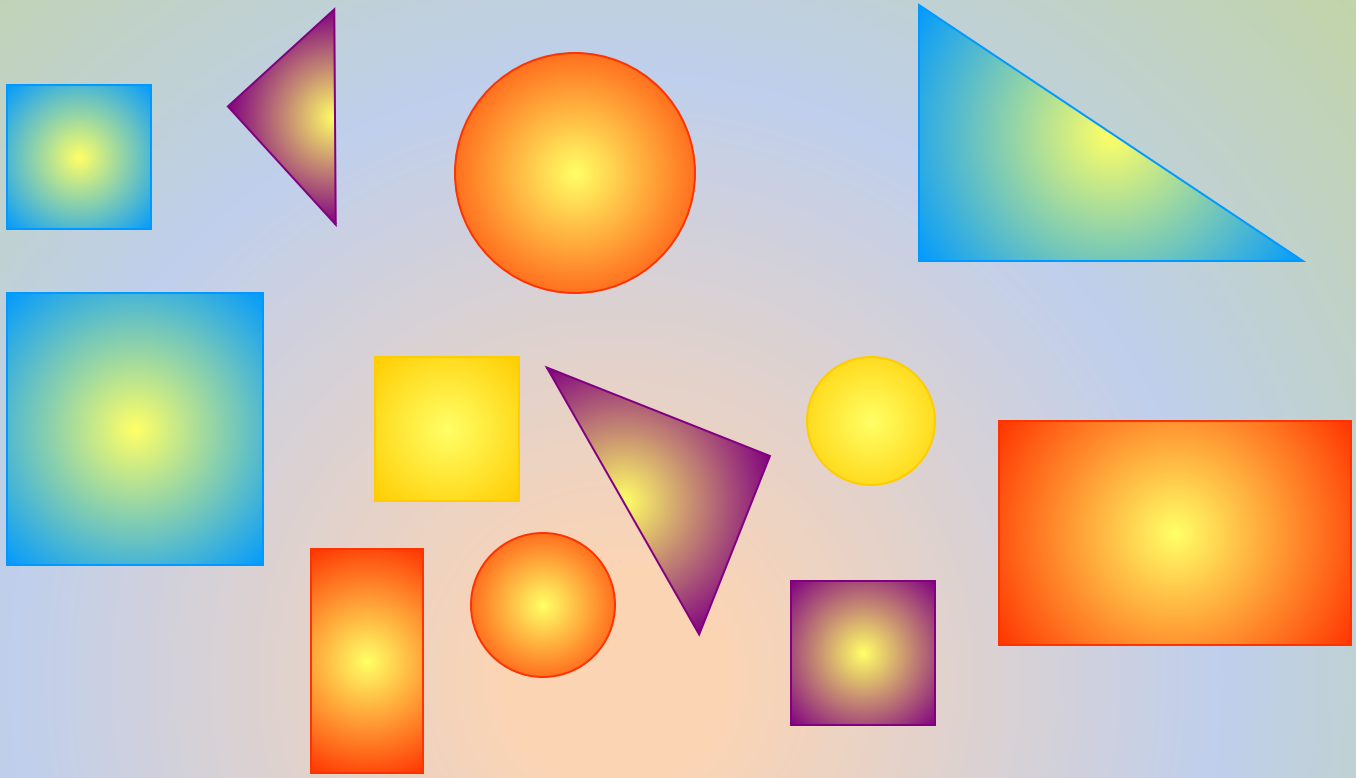

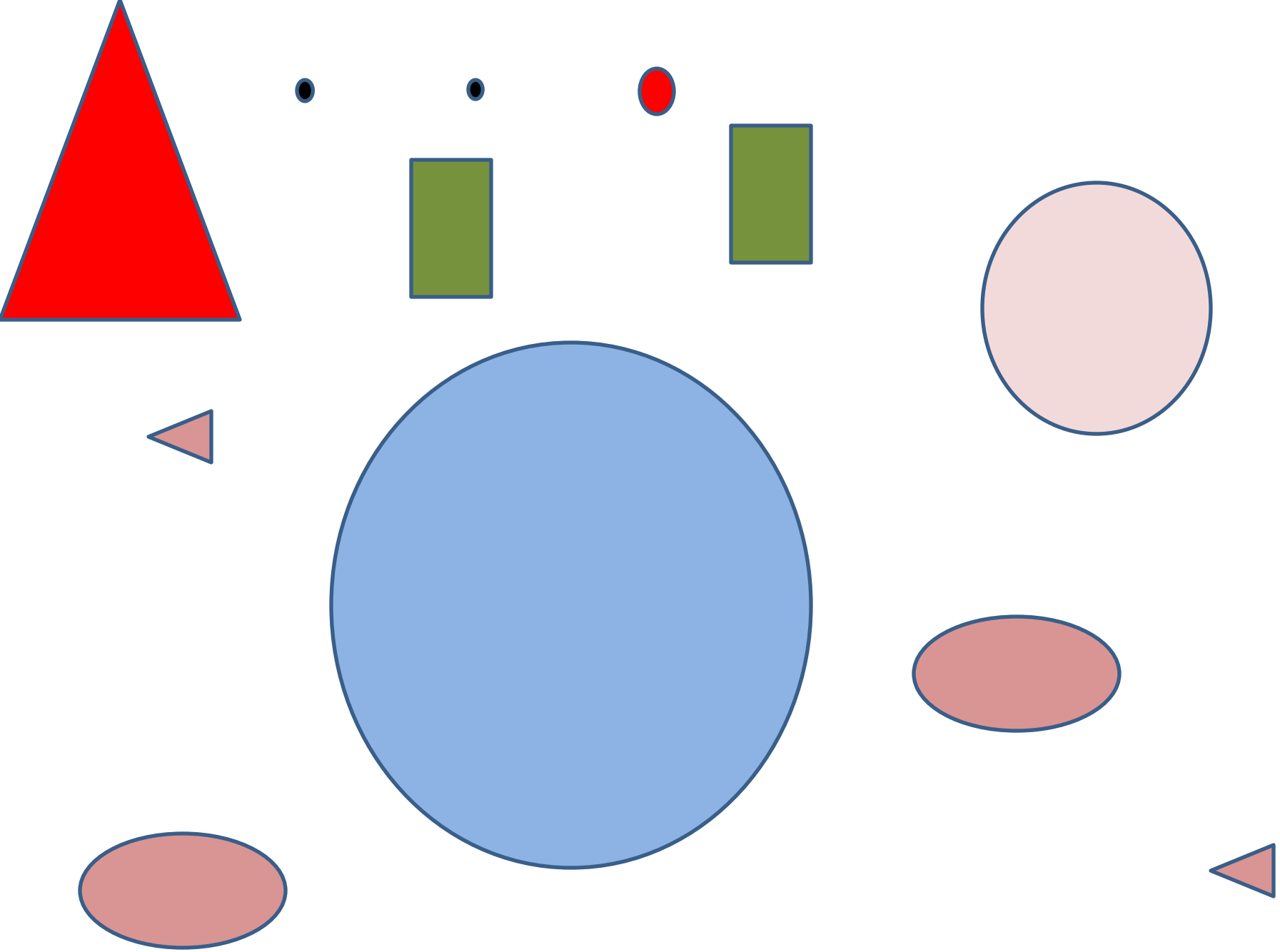

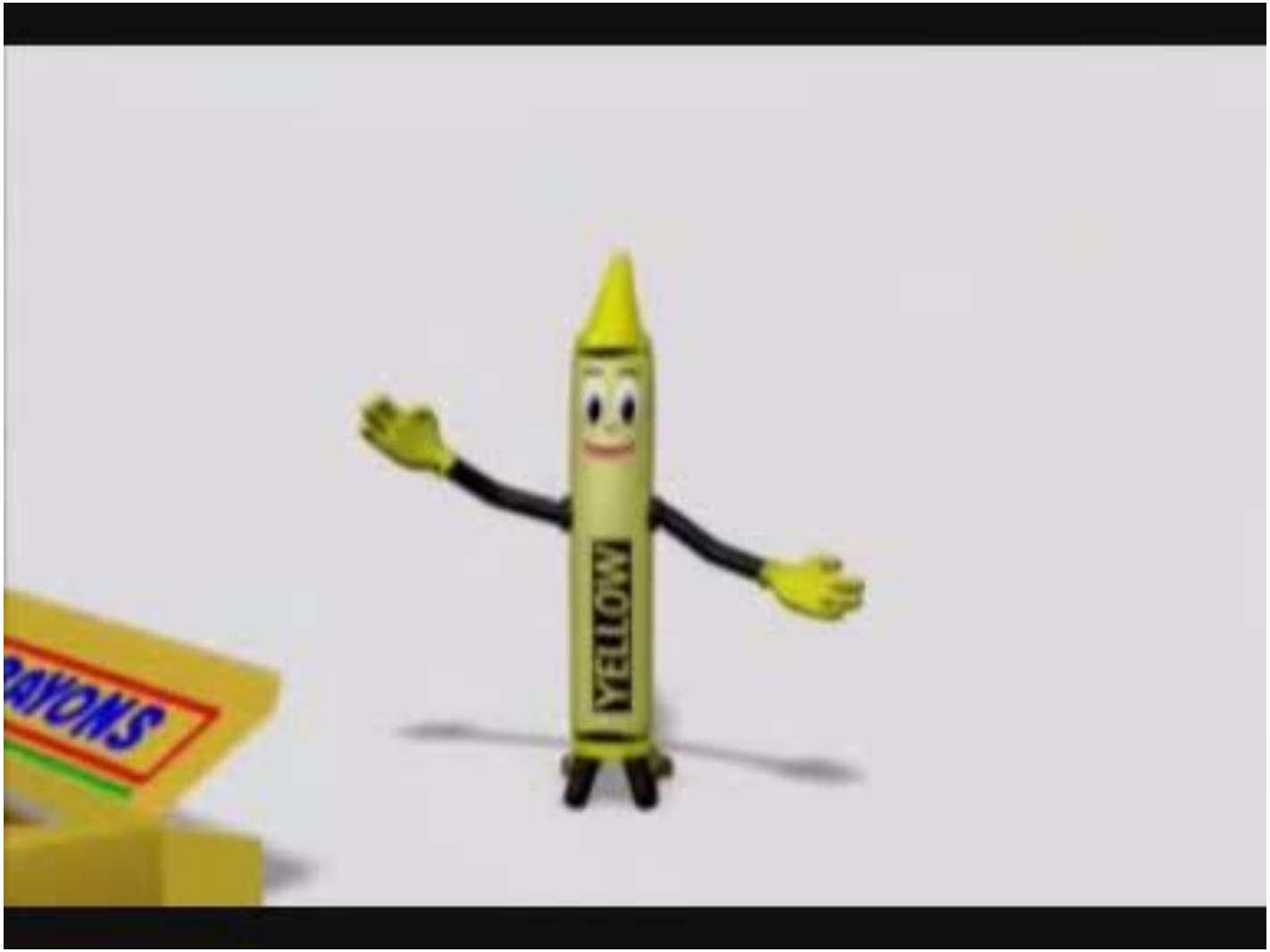
YELLOW

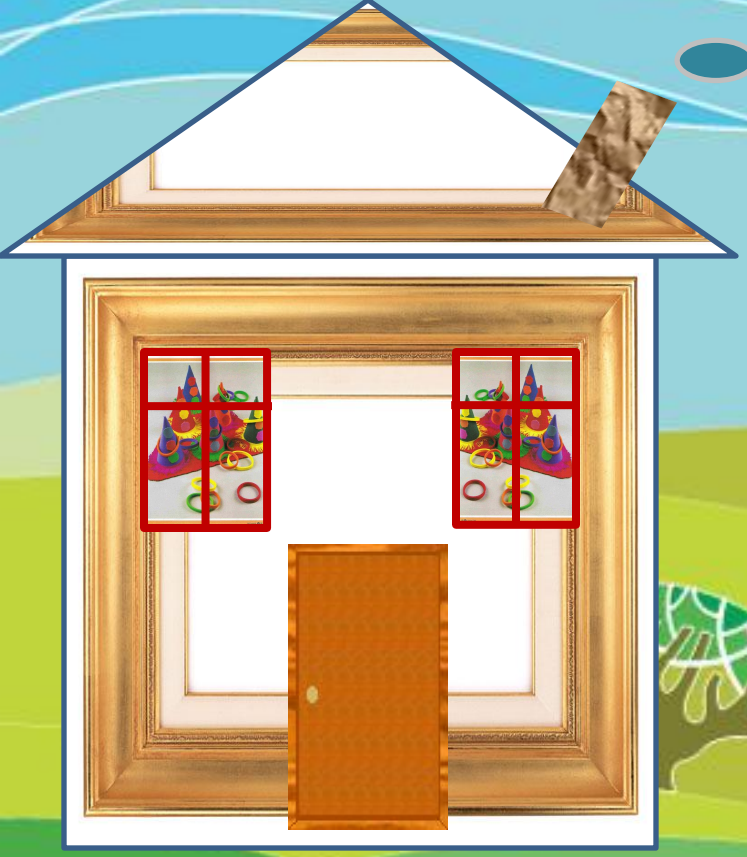

10

8

7

9

3

5

9-3+1= 7

4+3-2= 5

5+1+2= 8

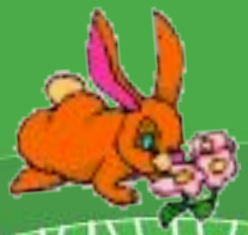

6+3= 9

3+4+3= 10

10-7= 3

TEST 2

MAŞIN MODELİNDƏ HANSI HƏNDƏSİ FİQURDAN İSTİFADƏ OLUNMAYIB?

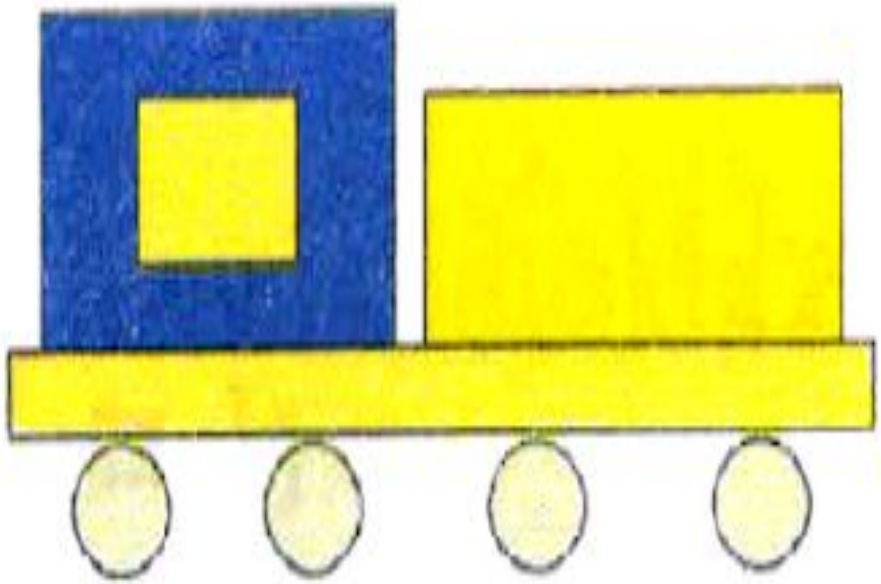

A) dairə

B) düzbucaqlı

C) üçbucaq

TEST

HANSI ŞƏKİLDƏ ÜÇBUCAQ ÇOXDUR?

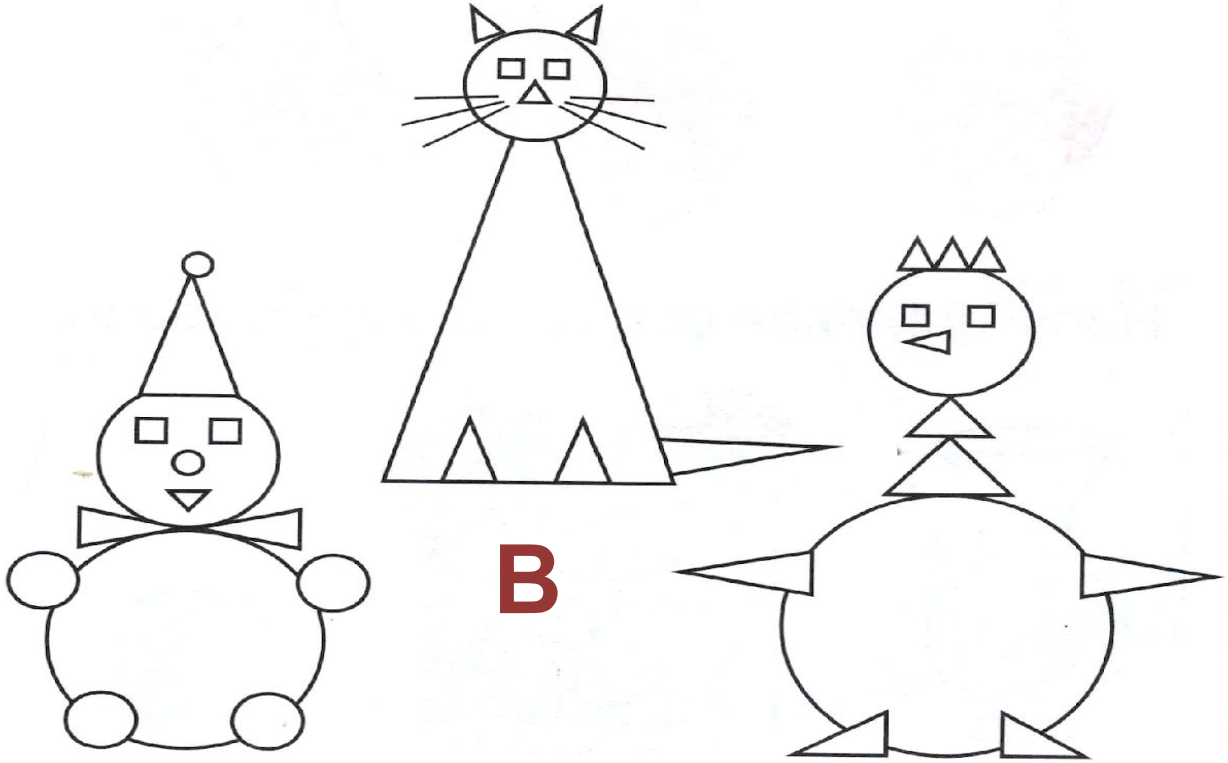

A B C

TEST

4-

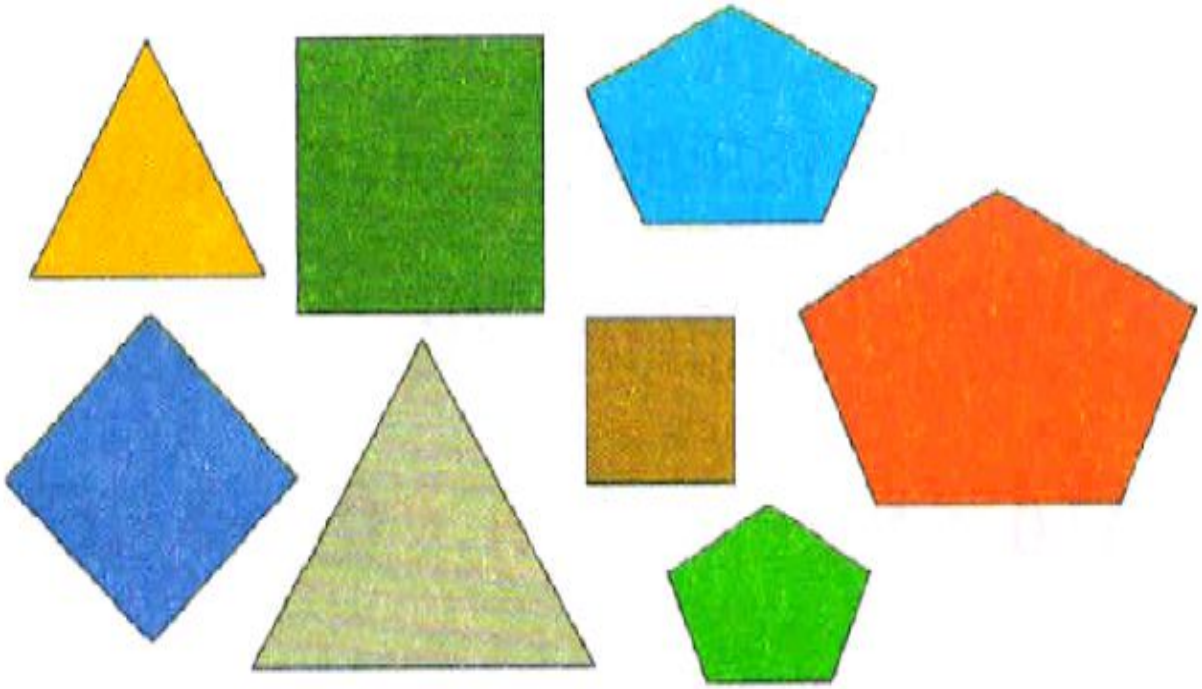

DƏN ÇOX TƏRƏFİ OLAN NEÇƏ FİQUR VAR?

A) 4 B) 2 B) 3

TEST 1

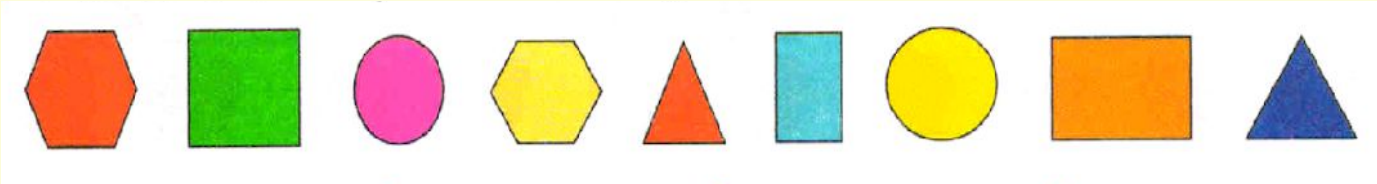

4 tərəfi olan neçə həndəsi fiqur var?

A) 3

B) 5

C) 2

TEST

ŞƏKLƏ UYĞUN RİYAZİ İFADƏNİ GÖSTƏRİN

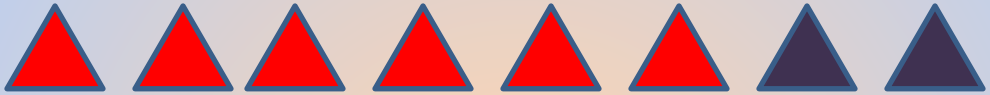

A)

B)

D)

TEST

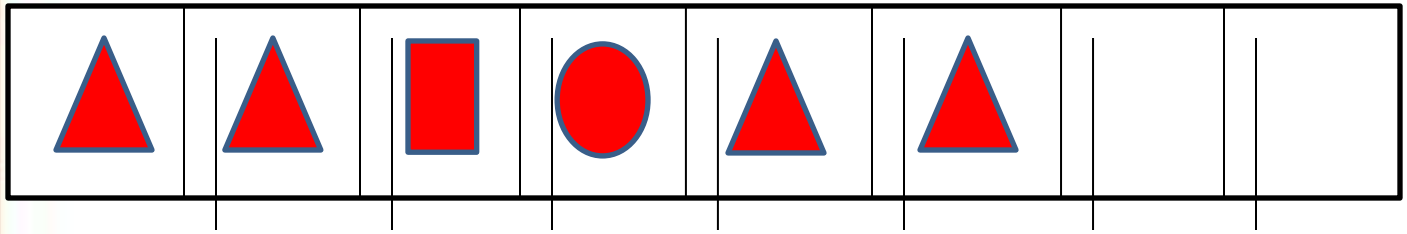

ARDICILLIĞI TAMAMLAMAQ ÜÇÜN ÇATIŞMAYAN FİQURLAR HANSIDIR?

A) 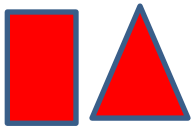

B) 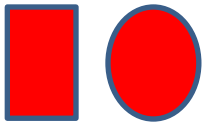

C) 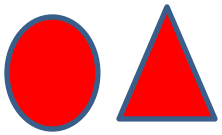

TEST

ŞƏKLƏ UYĞUN RİYAZİ İFADƏNİ GÖSTƏR.

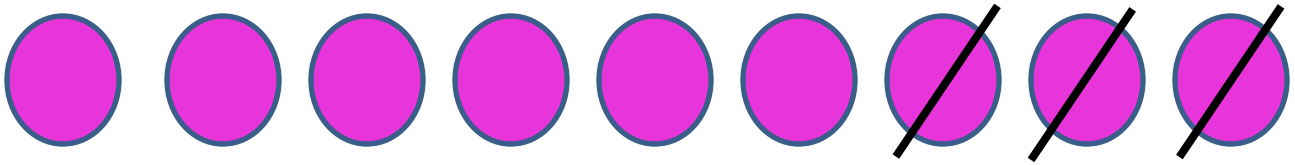

A) 6+3

B) 9-3

C) 5+4

TEST

TƏRƏFİ OLMAYAN FİQUR HANSIDIR?

A) ÜÇBUCAQ

B) DAİRƏ

C) KVADRAT

TEST

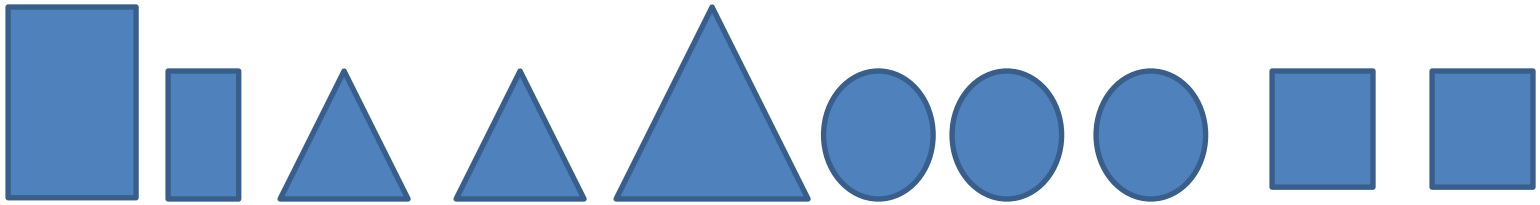

FİQURLAR HANSI ƏLAMƏTİNƏ GÖRƏ QRUPLAŞIB

A) FORMASINA

B) ÖLÇÜSÜNƏ

C) RƏNGİNƏ

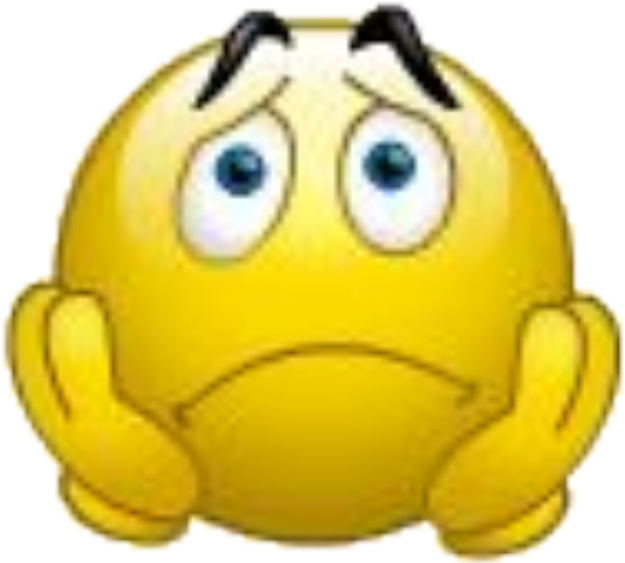

Düz tapmadın

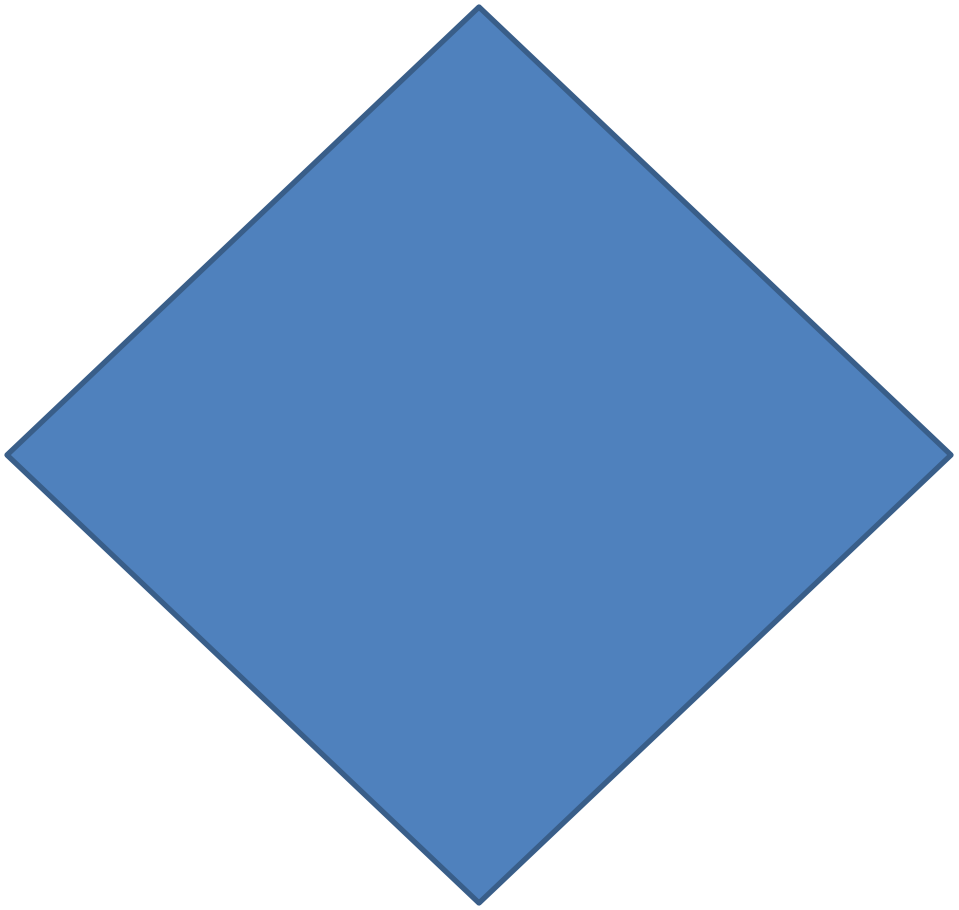

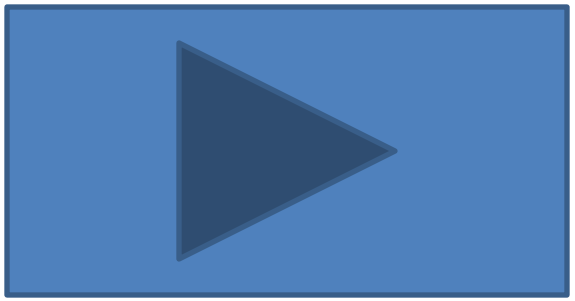

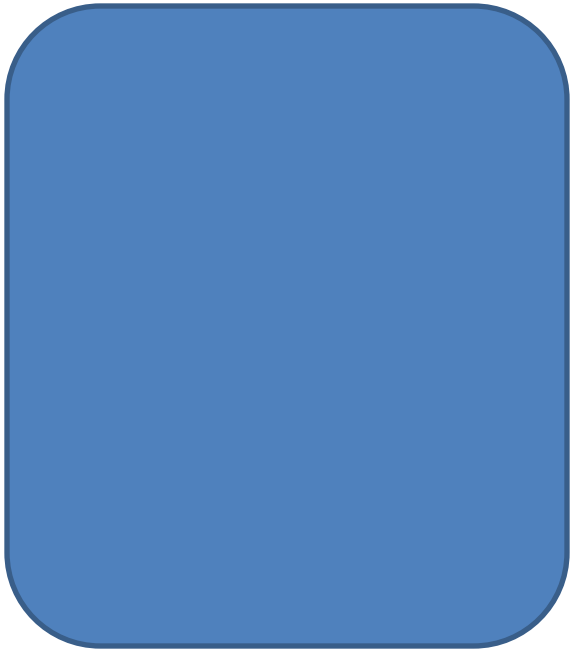

TEST

4 tərəfi olan neçə həndəsi fiqur var?

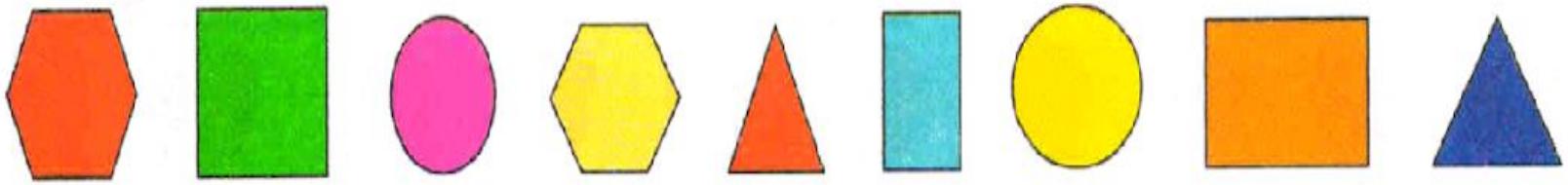

A) 3

B) 5

C) 2

QRUPLAR

MEYARLAR

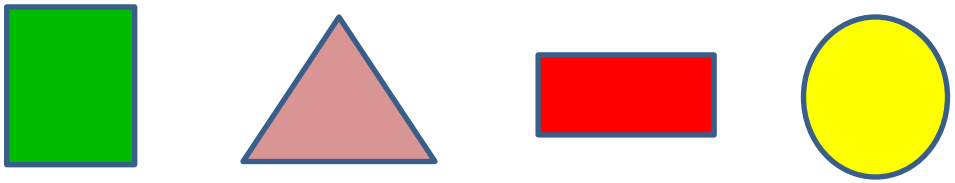

SADƏ HƏNDƏSİ FİQURLAR FORMASINDA OLAN ƏŞYALARI TANIMA

HƏNDƏSİ FİQURLARI ƏLAMƏTLƏRİNƏ GÖRƏ FƏRQLƏNDİRMƏ

HƏNDƏSİ FİQURLARI QRUPLAŞDIRMA

TƏQDİMETMƏ

Əməkdaşlıq

EV TAPŞIRIĞI

MƏNİM FİQURLARIM ADLI ALBOM HAZIRLAMAQ

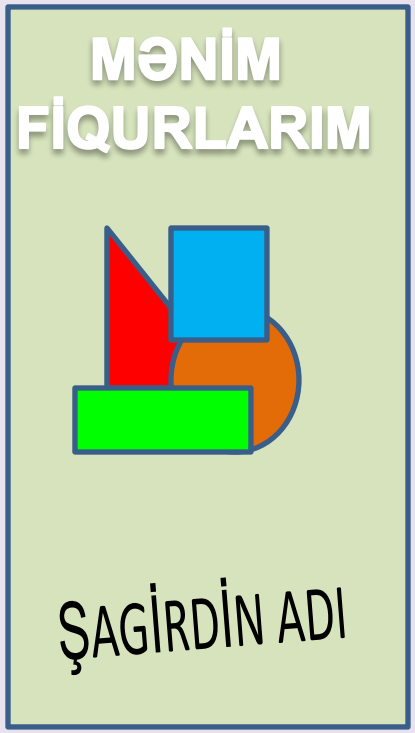

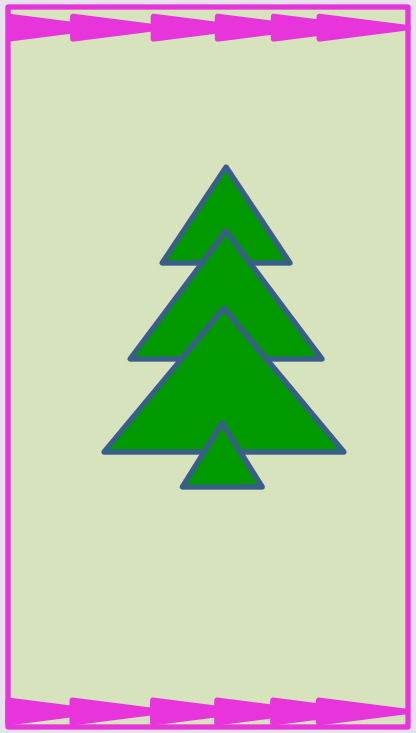

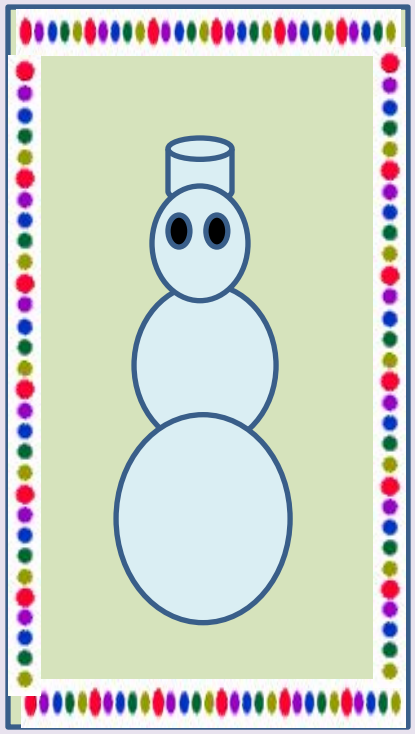