ЗАКОНОМЕРНОСТЬ .

НАЙДИ ЗАКОНОМЕРНОСТЬ И СОЕДИНИ:

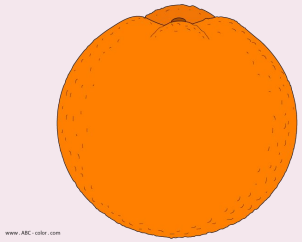

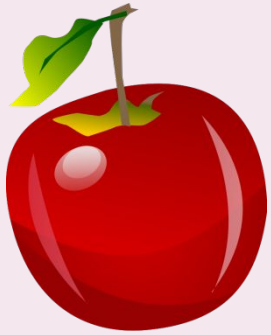

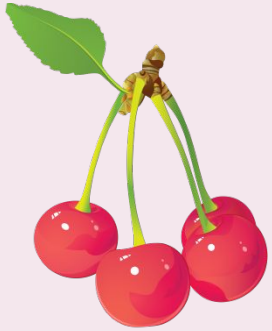

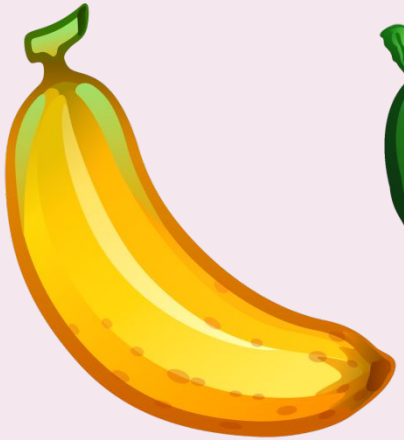

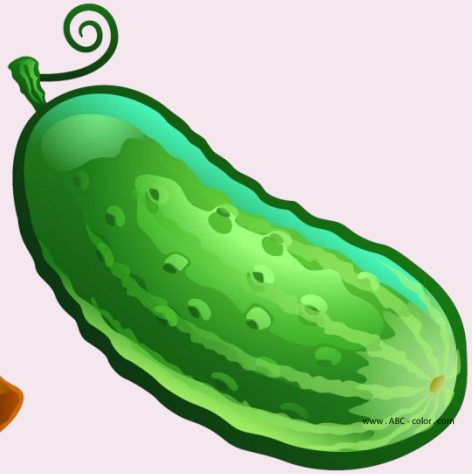

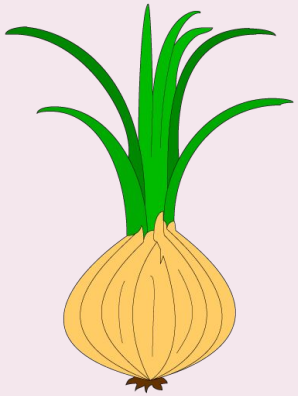

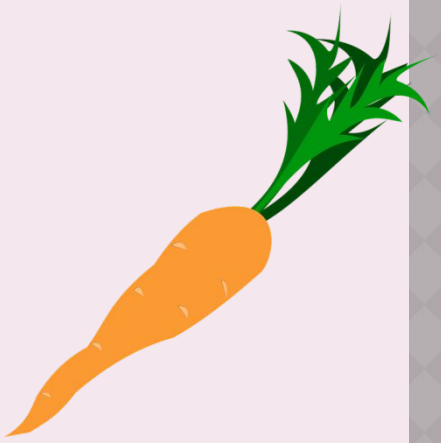

?

ПРОВЕРЬ СЕБЯ:

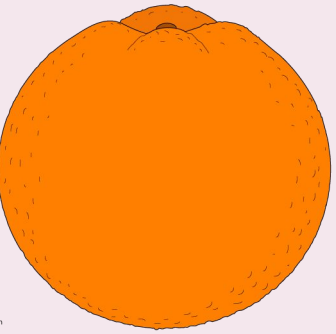

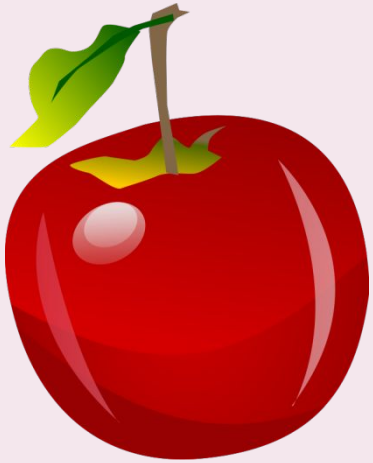

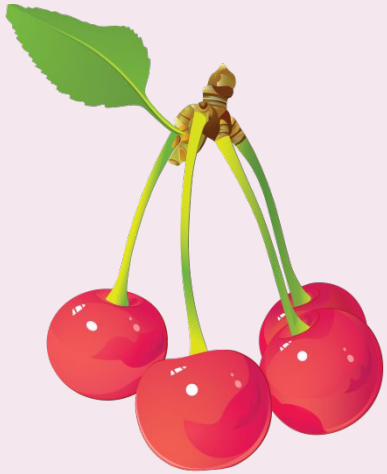

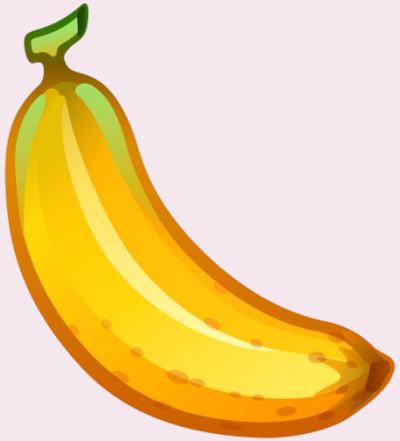

НАЙДИ ЗАКОНОМЕРНОСТЬ И СОЕДИНИ:

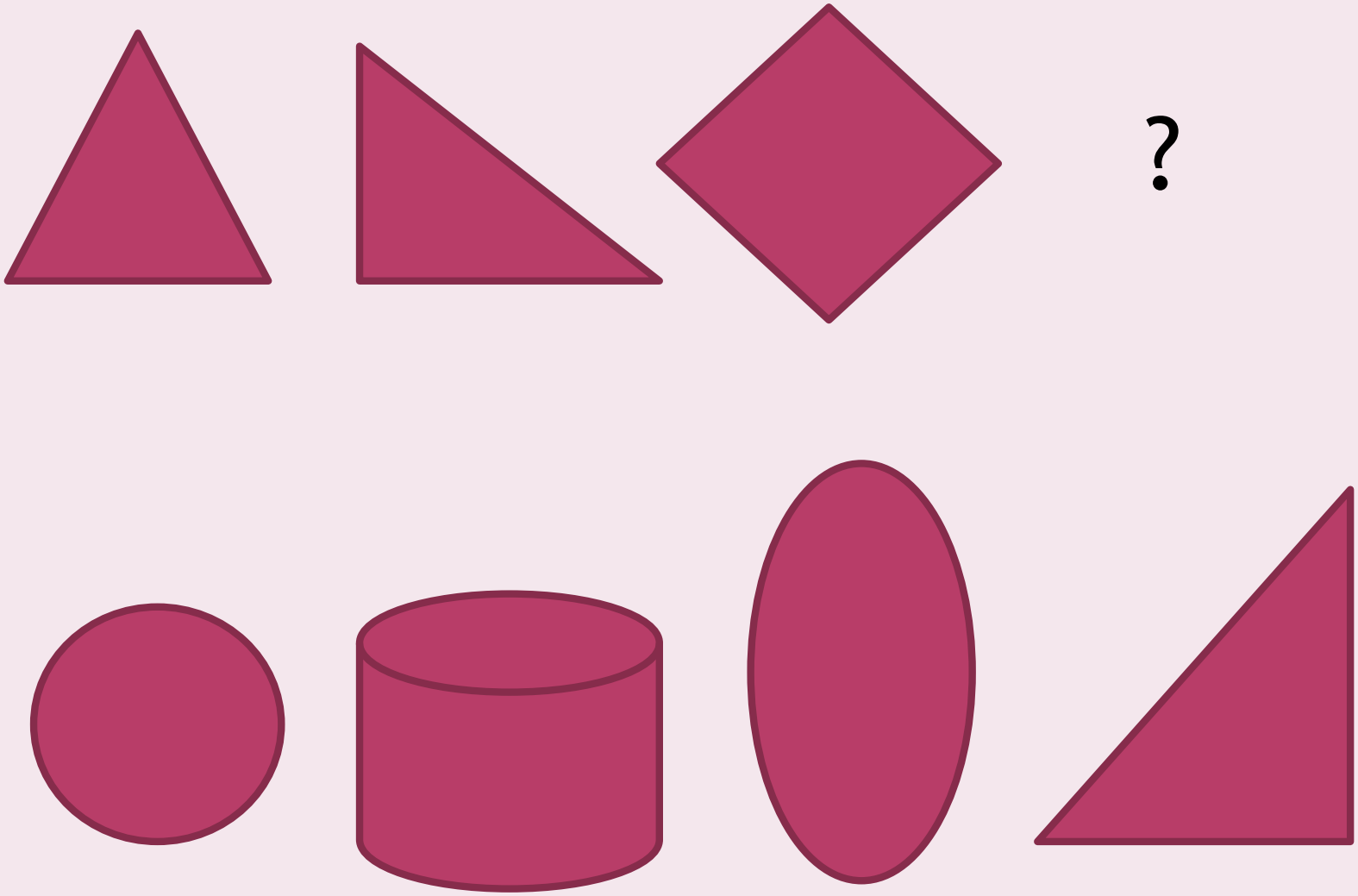

ПРОВЕРЬ СЕБЯ:

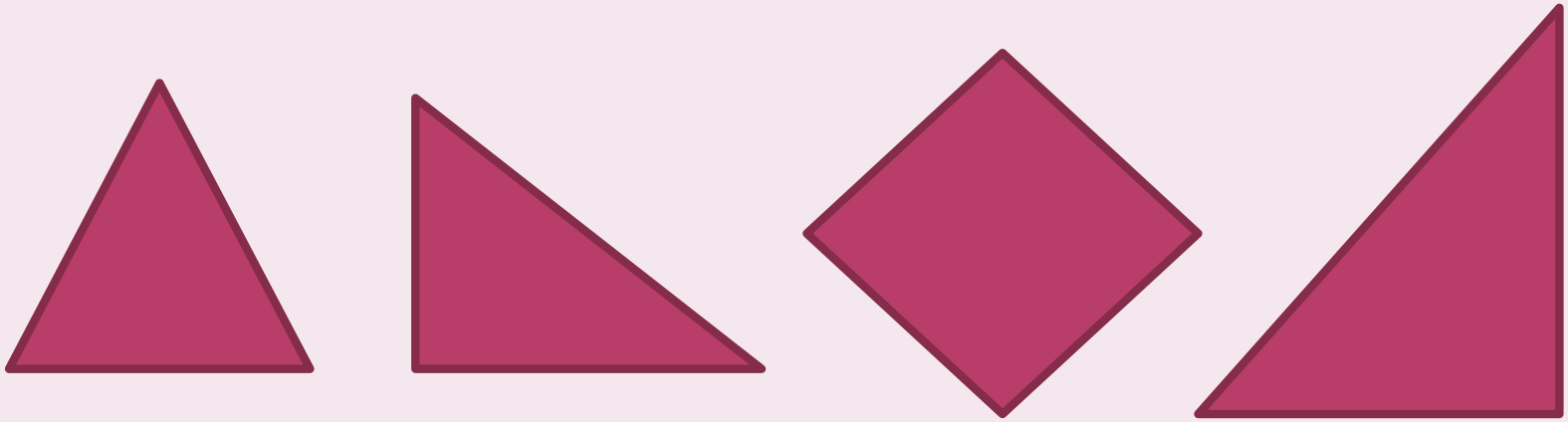