21 сентября.
Классная работа.

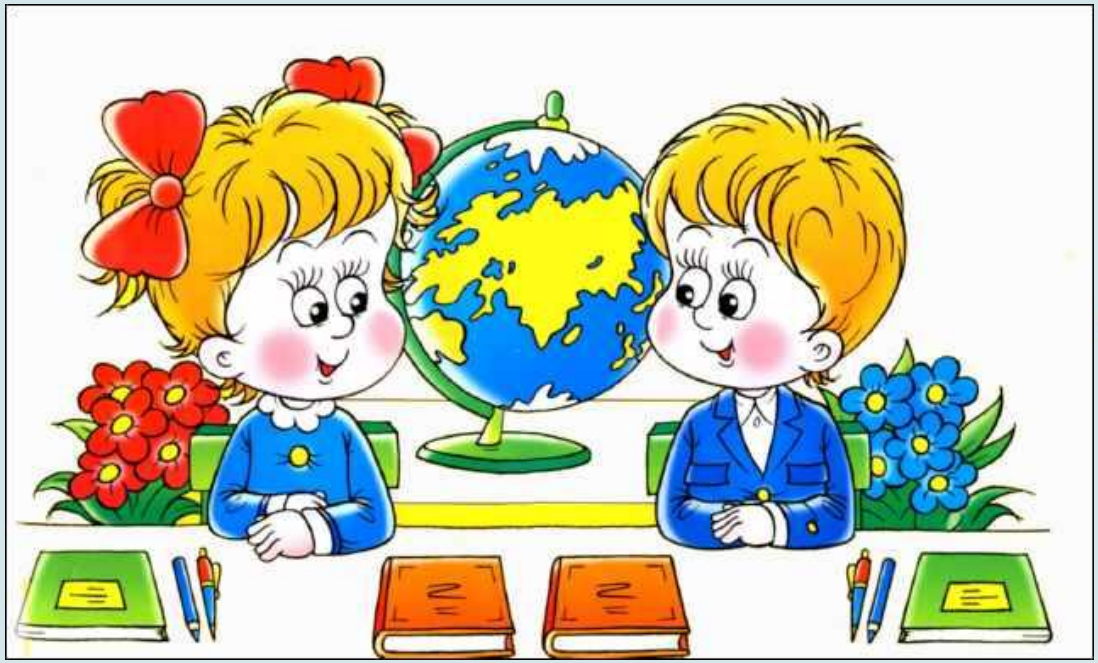

Устный счёт

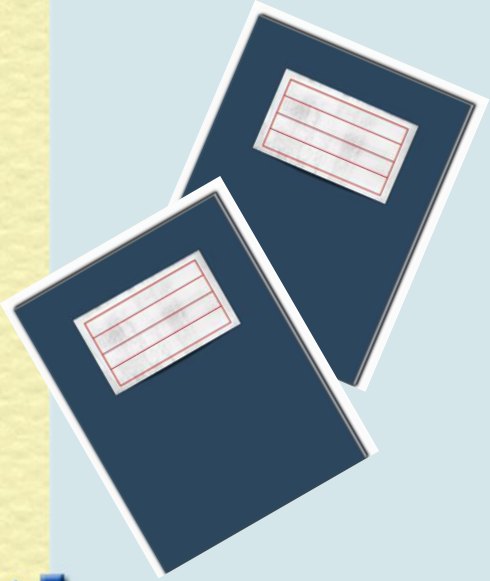

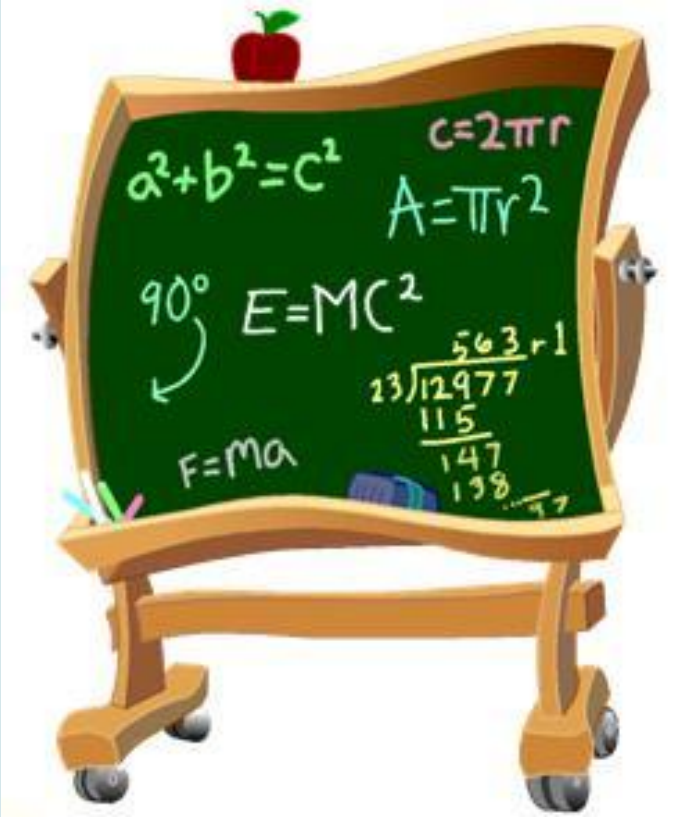

Запишите числа, в которых:

7дес. 5ед.

6дес. 4ед.

6 ед.

3 дес.

6дес. 1 ед.

75 64 6 30 61

Молодцы!

С какими величинами мы знакомы?

масса

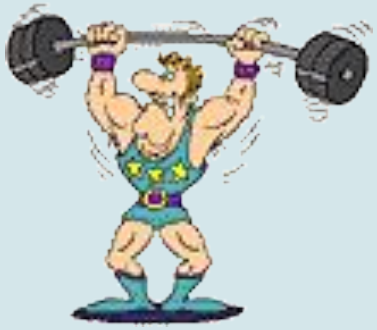

длина

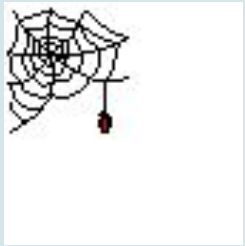

10 см

1 дм

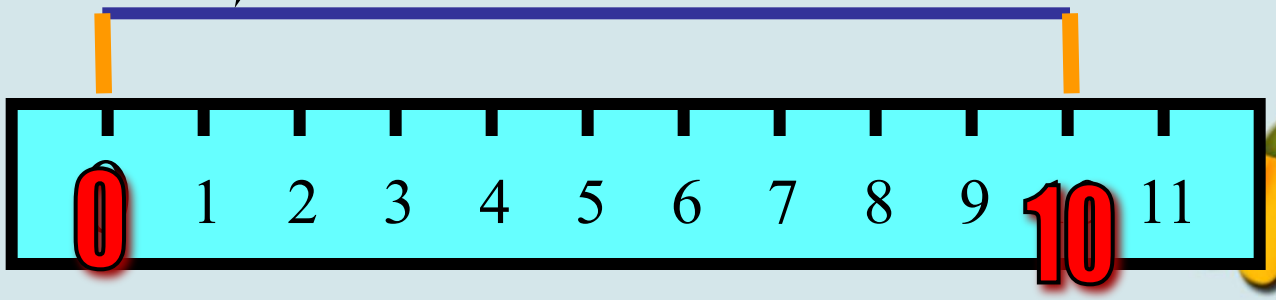

Единица измерения длины – МЕТР

Единицы измерения длины и их соотношения:

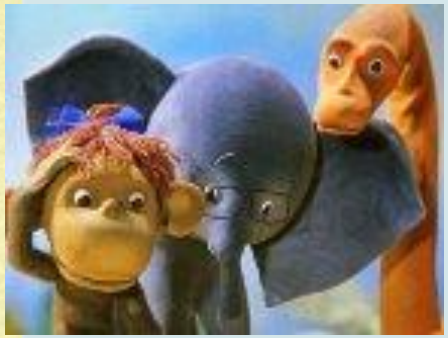

1 дм = 10 см

М Е Т Р

1 м = 10 дм = 100 см

Зарядка для глаз

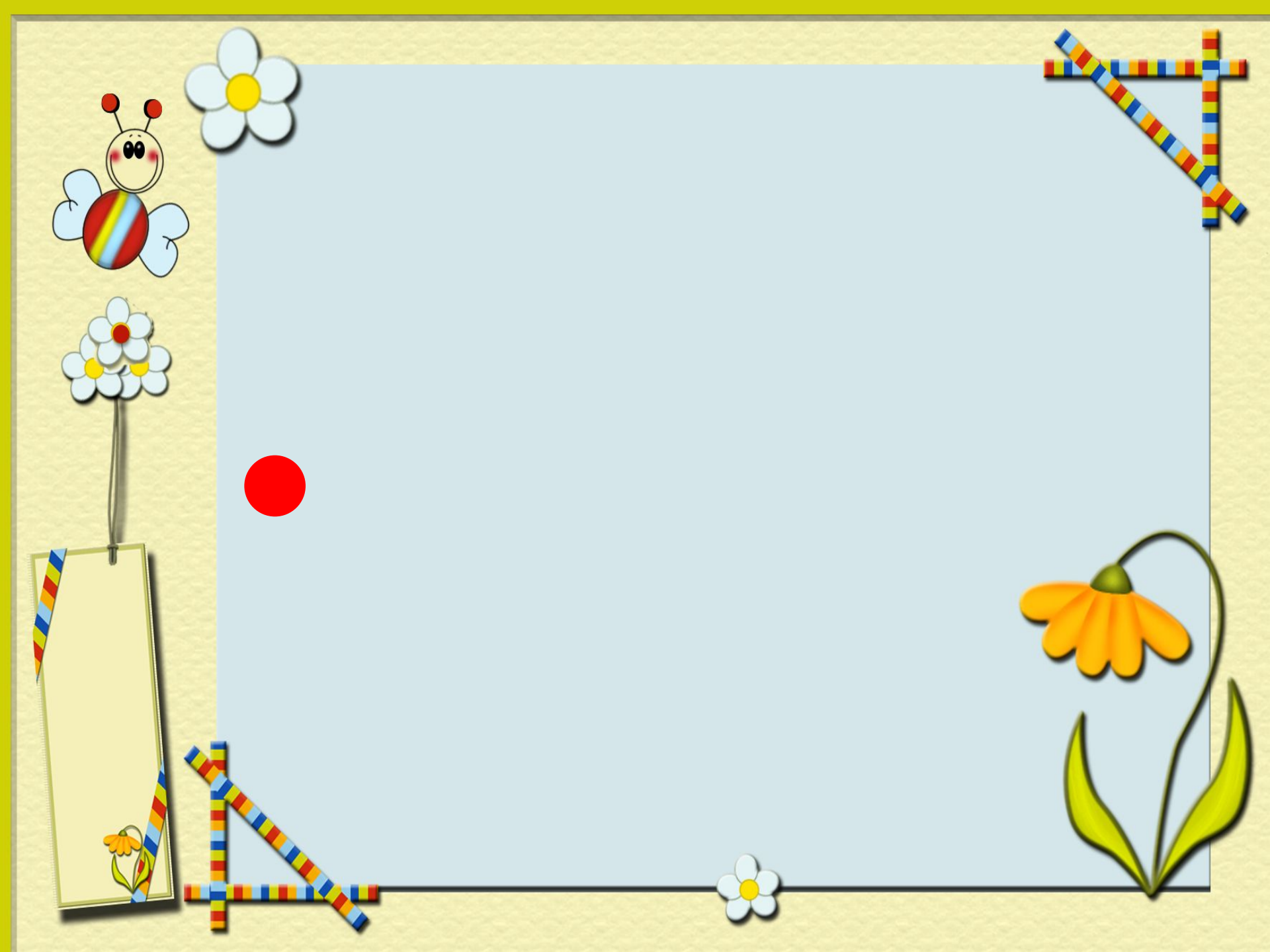

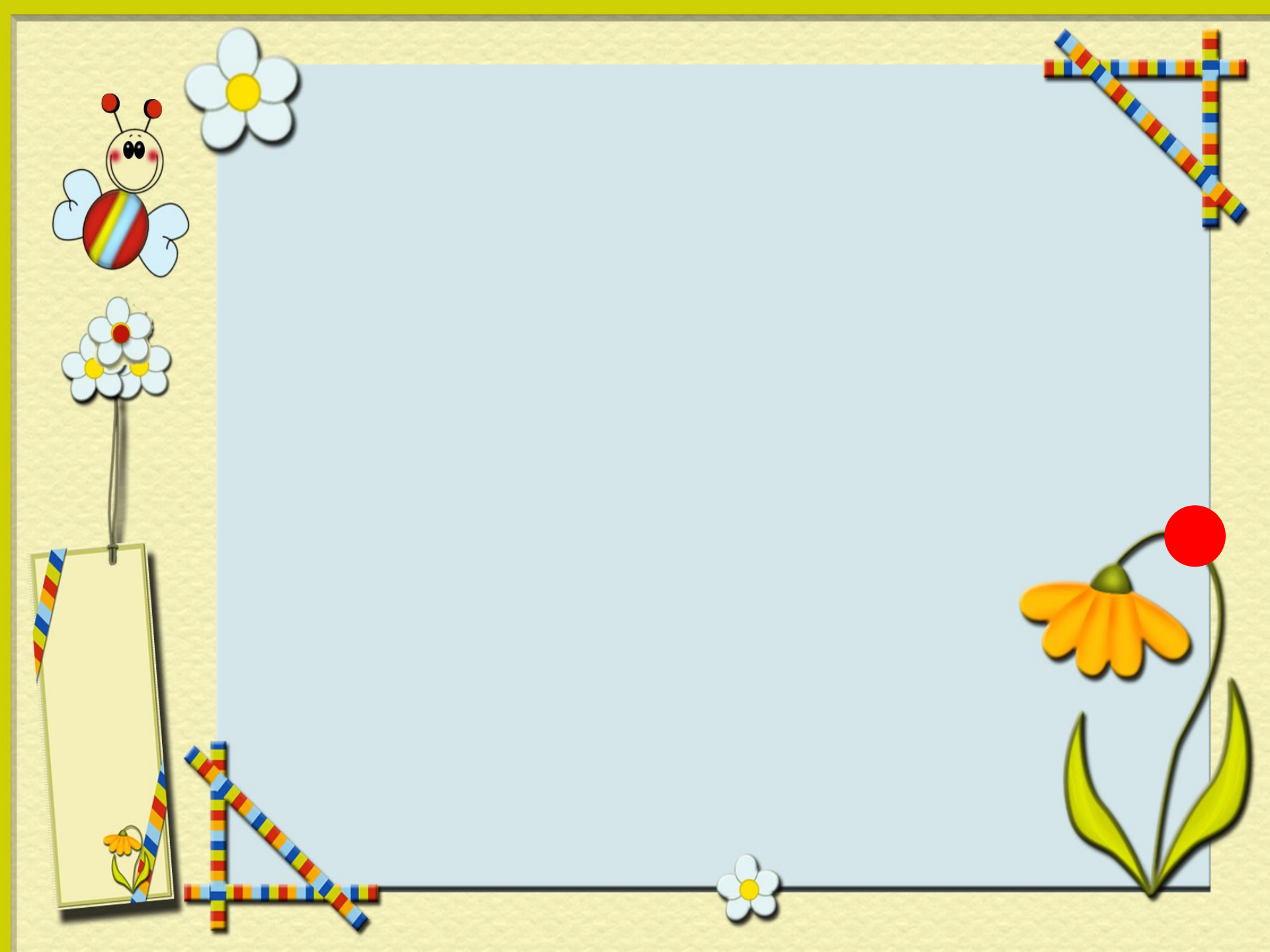

Единицы измерения длины и их соотношения:

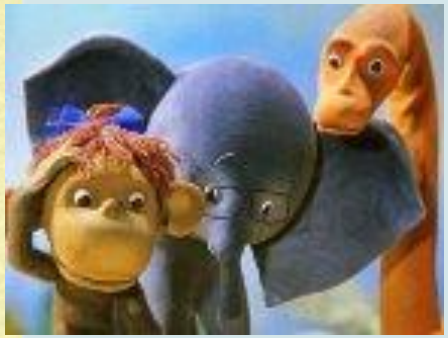

1 дм = 10 см

М Е Т Р

1 м = 10 дм = 100 см

Измерительные инструменты

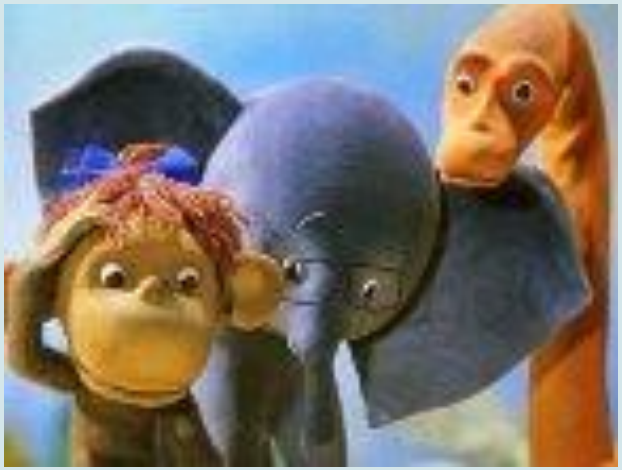

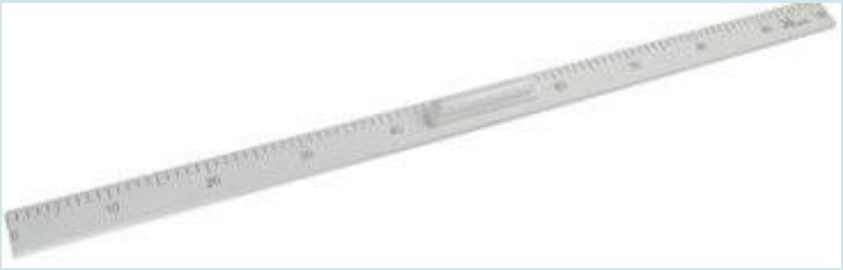

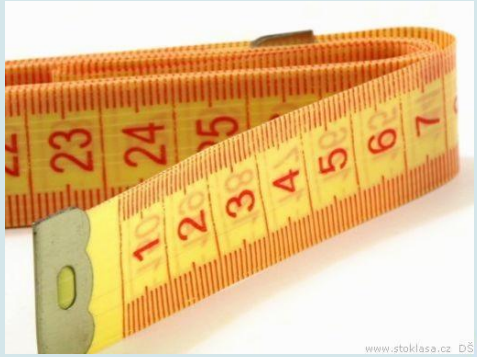

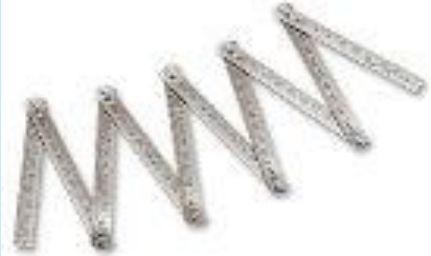

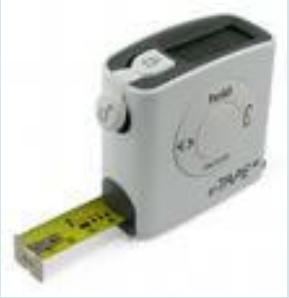

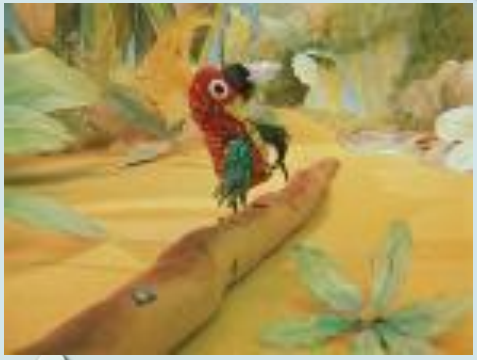

Итог урока

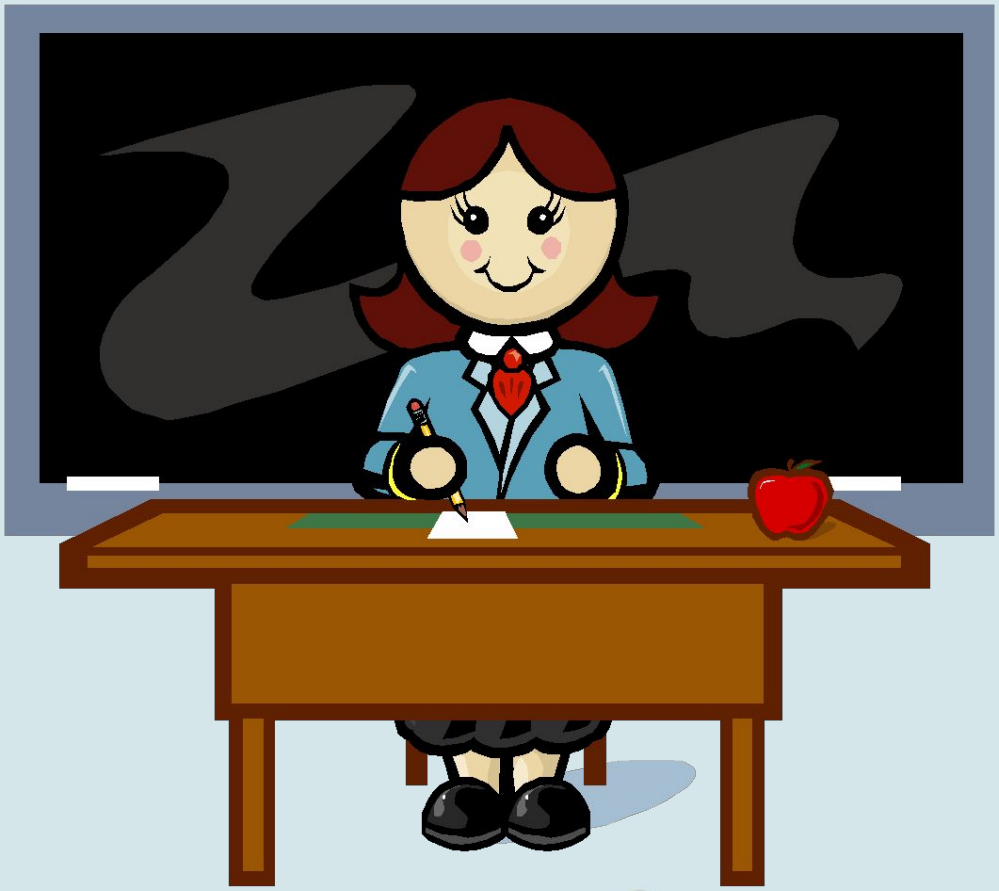

1. С какой величиной работали?

масса длина время

2. Что не является единицей измерения длины?

сантиметр метр диаметр дециметр

3. В какой единице удобнее измерять путь от "маленькой" школы до "большой"?

в дециметрах в сантиметрах в метрах

4. В какой единице удобнее измерить длину крышки стола?

в дециметрах в сантиметрах в метрах

Спасибо за работу!

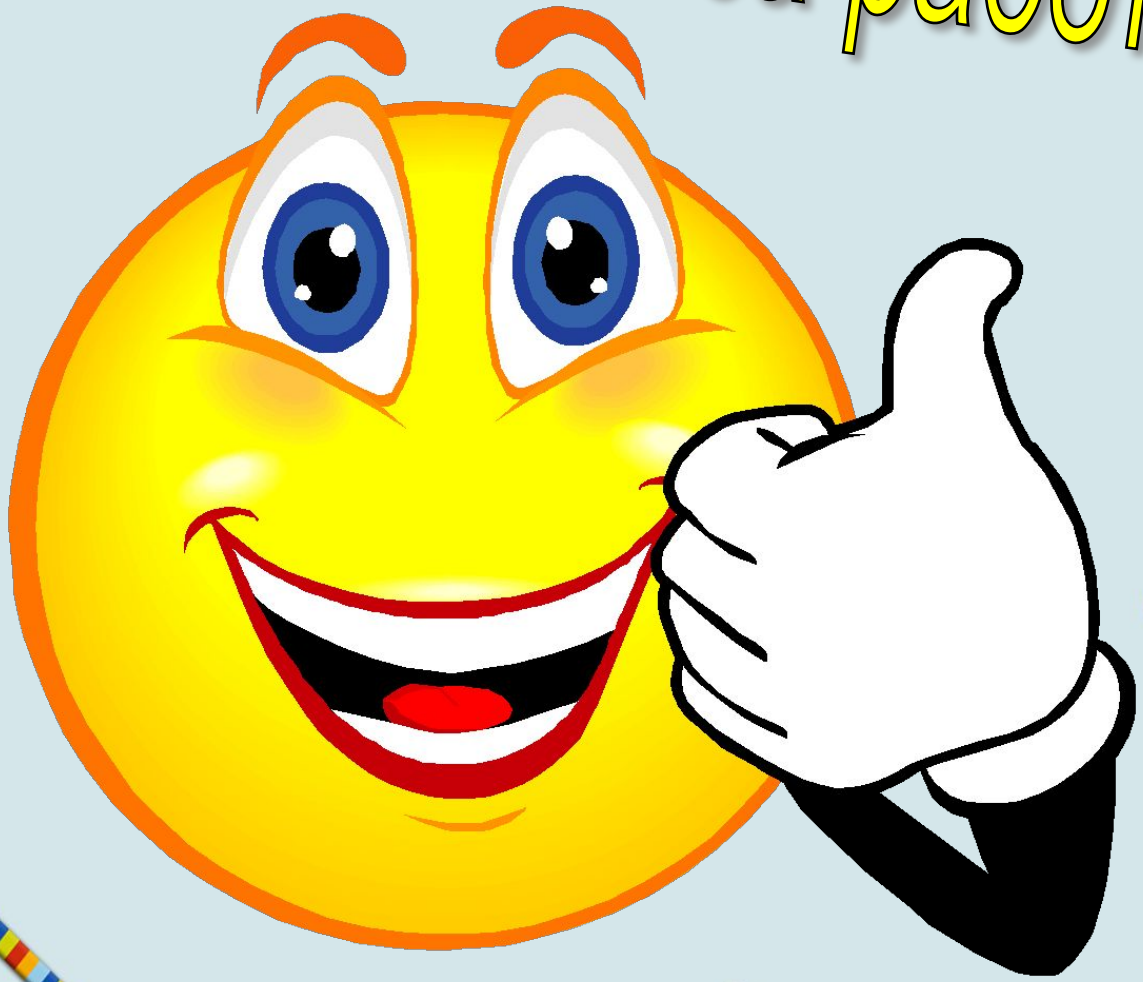