УРОК МАТЕМАТИКИ
3 КЛАСС

Рябова Вероника Игоревна
учитель начальных классов
г. Таганрог
2014 г.

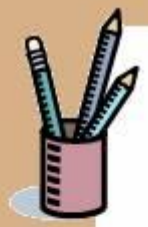

Е	6*4=	П	36+56=
Л	75-24=	И	64:8=
А	3*9=	Ь	1*12=
С	81:9=	Н	0*4=

27	92	24	51	12	9	8	0
А	П	Е	Л	Ь	С	И	Н

Апельсин

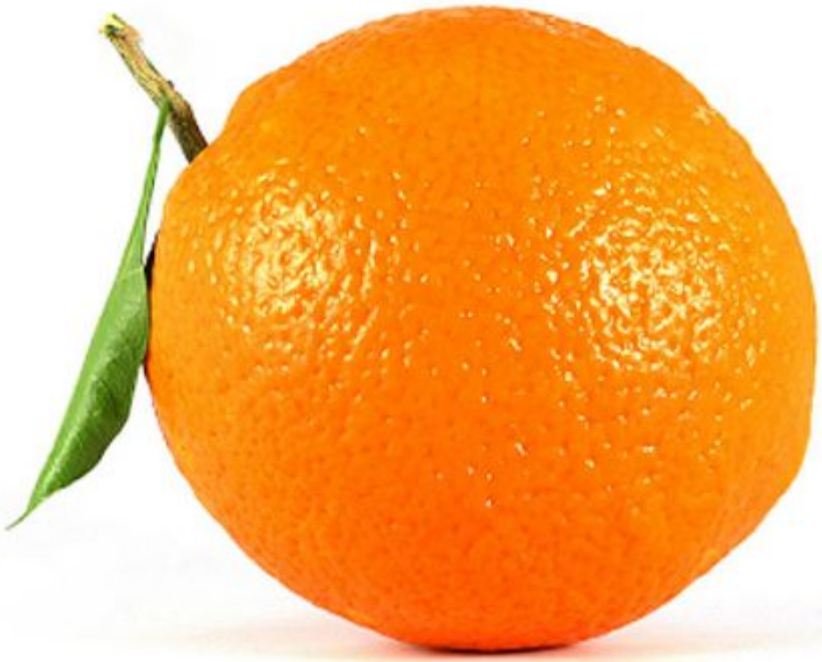

board.com.ua

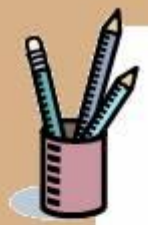

Тема урока:

«Доли»

ЗНАКИ ДЕЛЕНИЯ

$$1:5 \qquad \frac{1}{5}$$

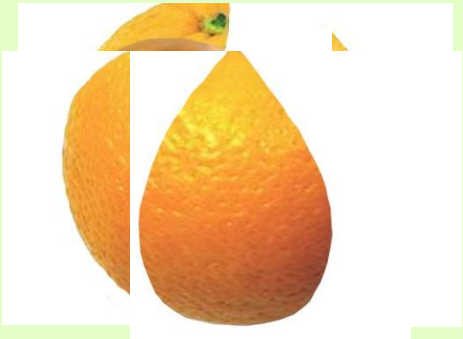

$\frac{1}{5}$

$\frac{1}{5}$

$\frac{1}{5}$

$\frac{1}{5}$

$\frac{1}{5}$

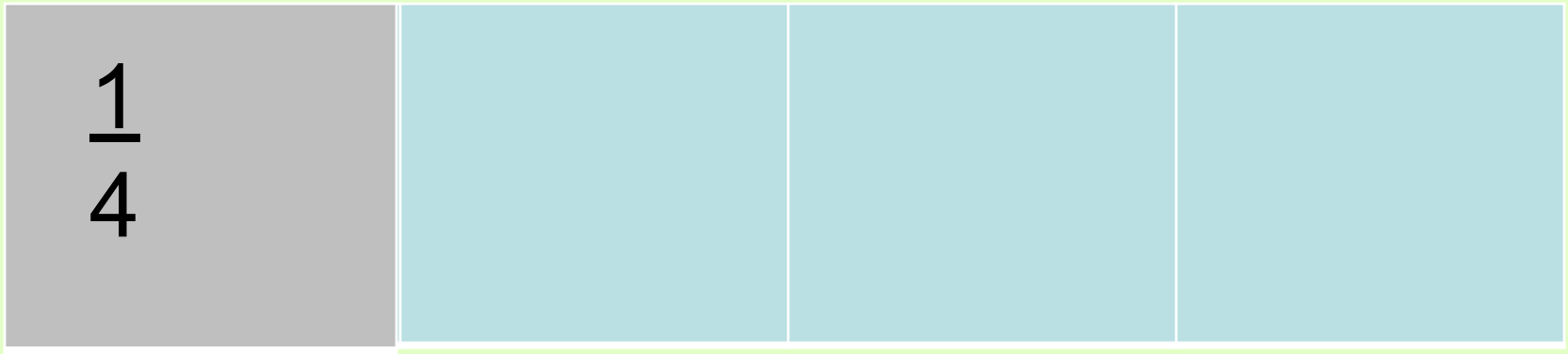
$\frac{1}{4}$

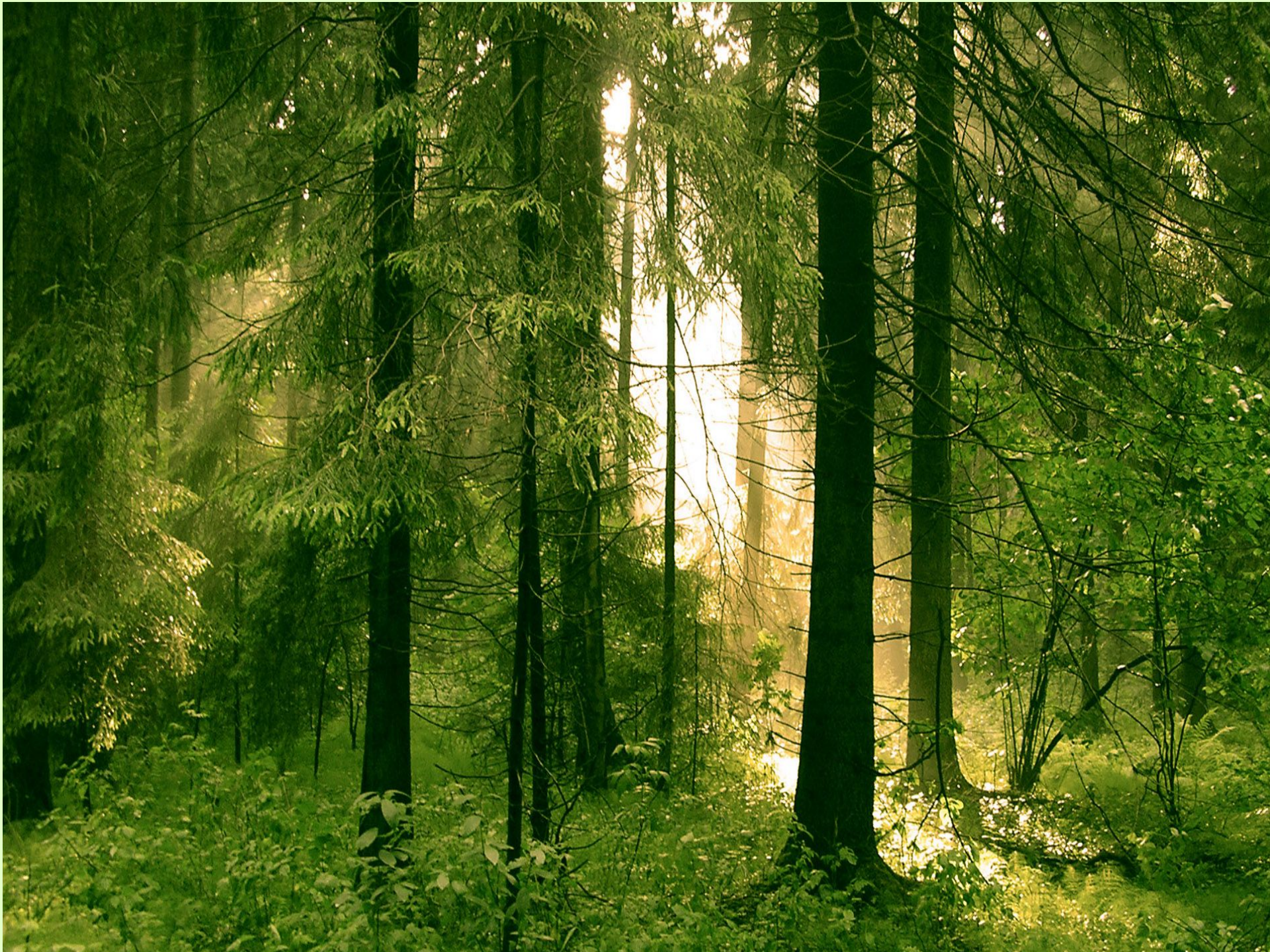

board.com.ua

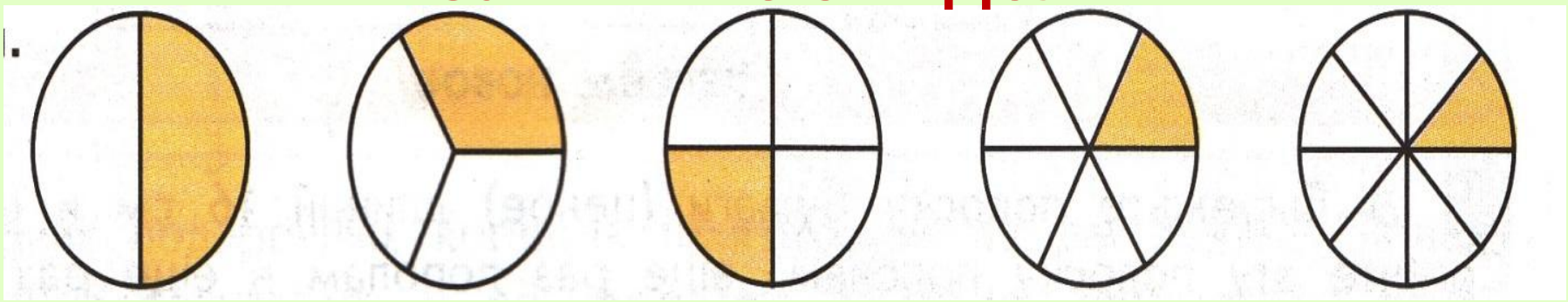

Какую часть круга составляют закрашенные доли? Назовите и запишите эти доли.

З И Д Л О

ДОЛИ

board.com.ua

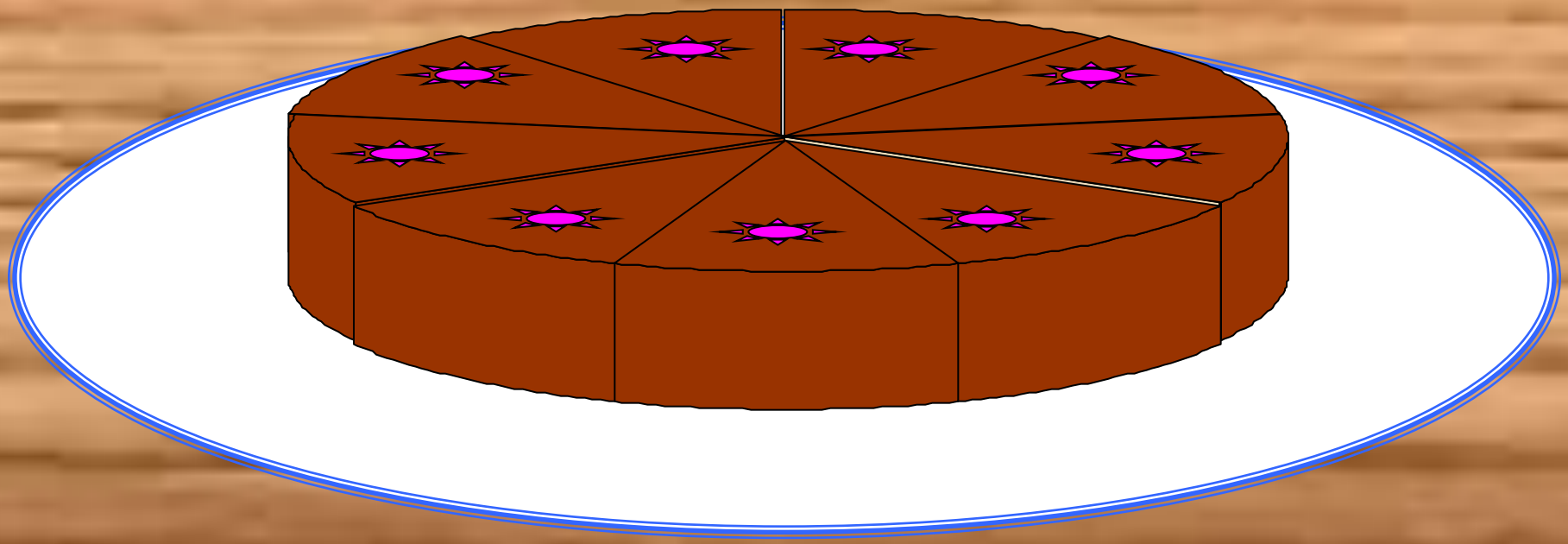

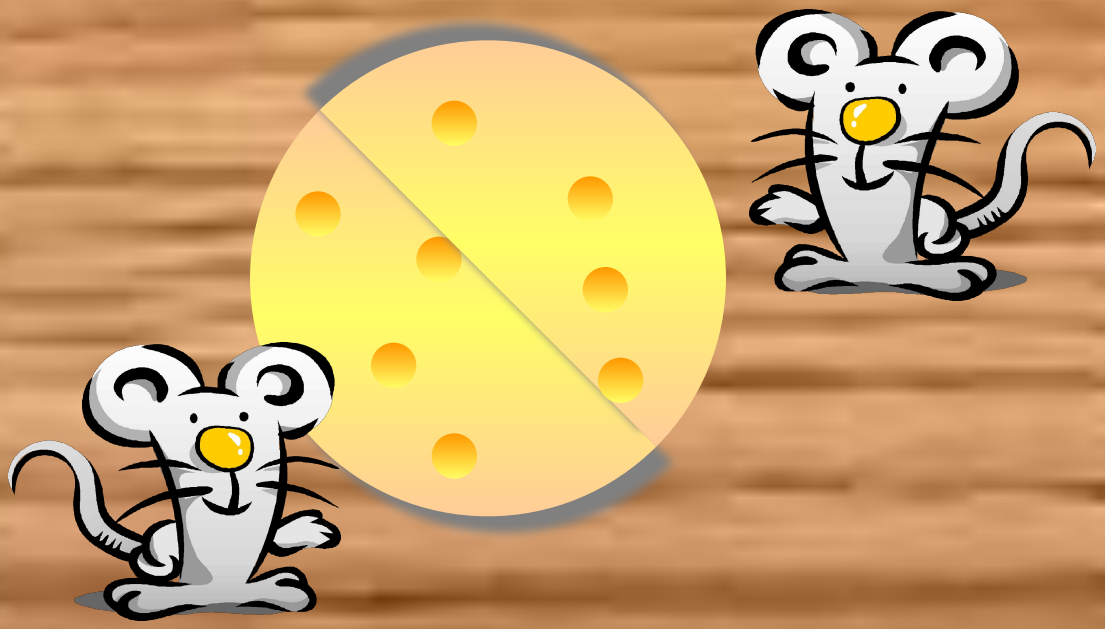

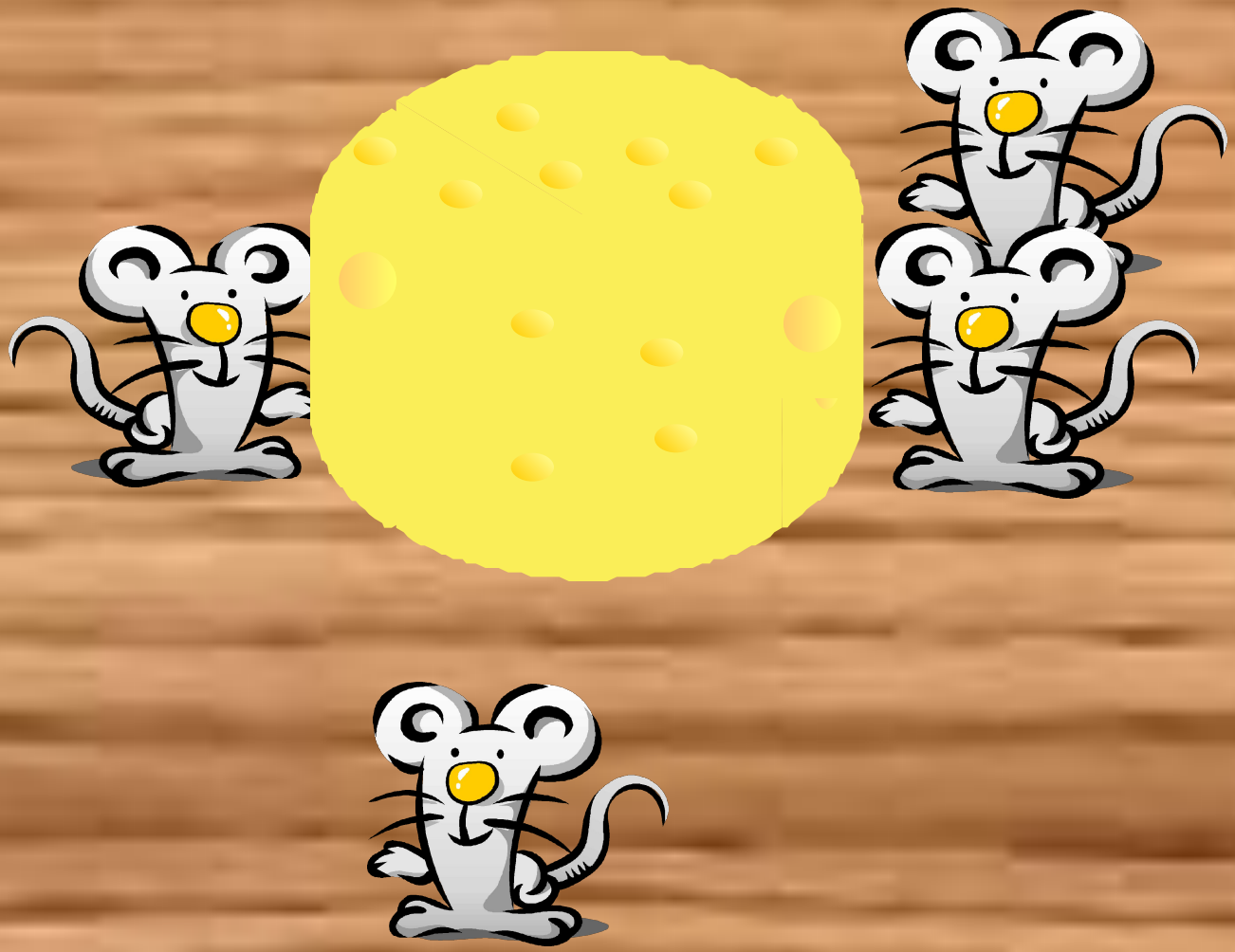

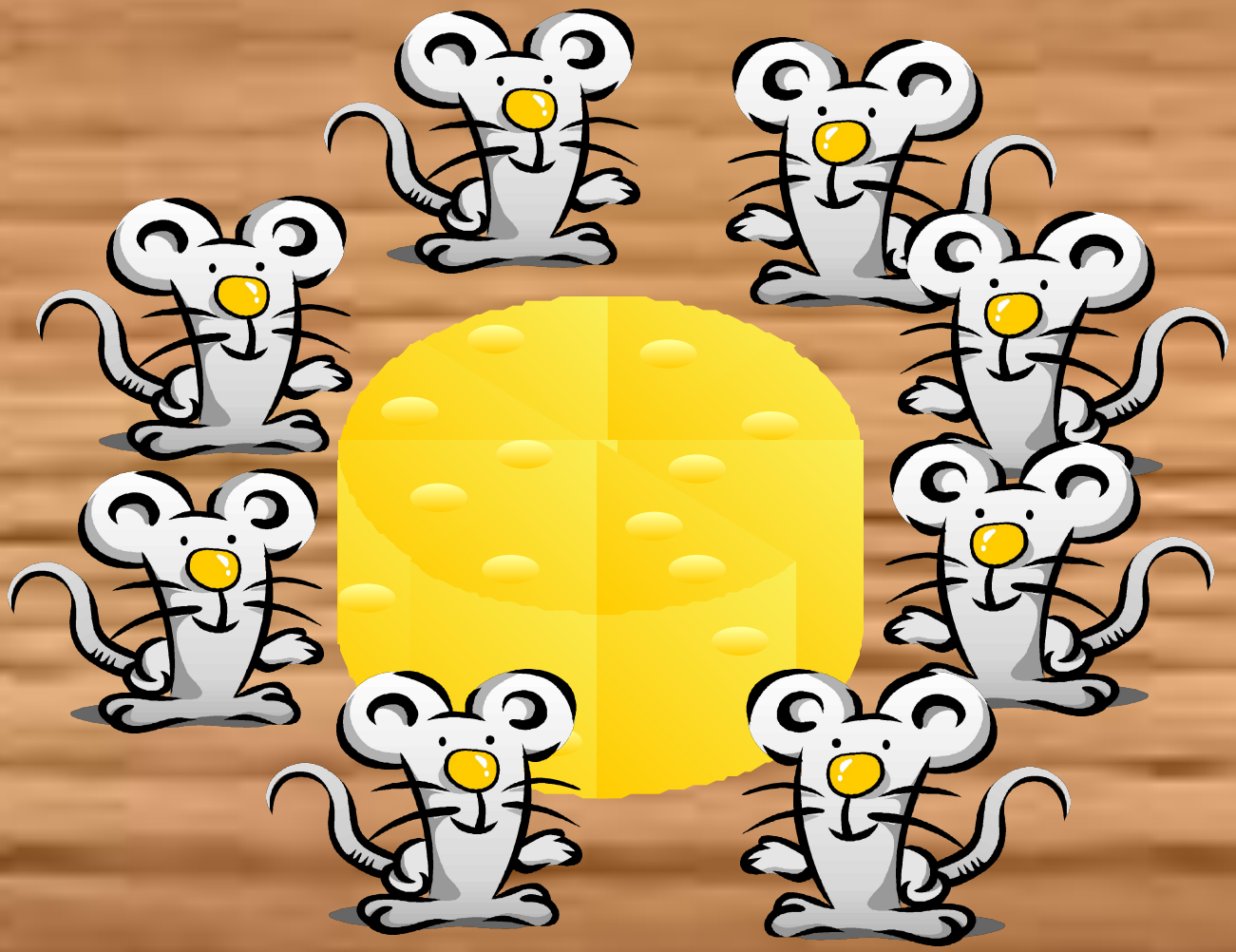

board.com.ua

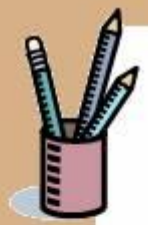

Проверьте себя!

$\frac{1}{9}$	$\frac{1}{2}$	$\frac{1}{4}$	$\frac{1}{8}$

board.com.ua

Оценим нашу работу

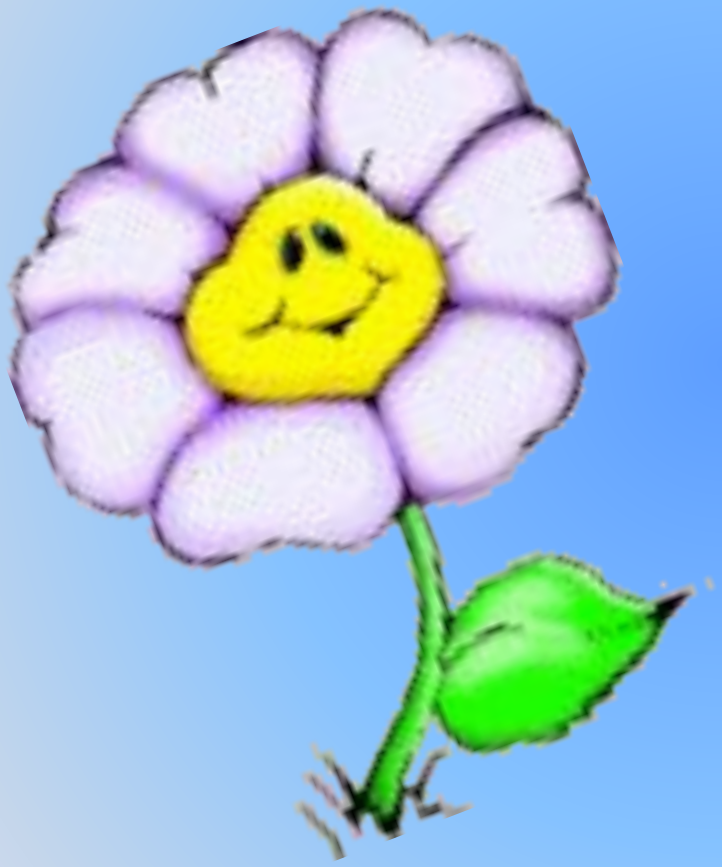

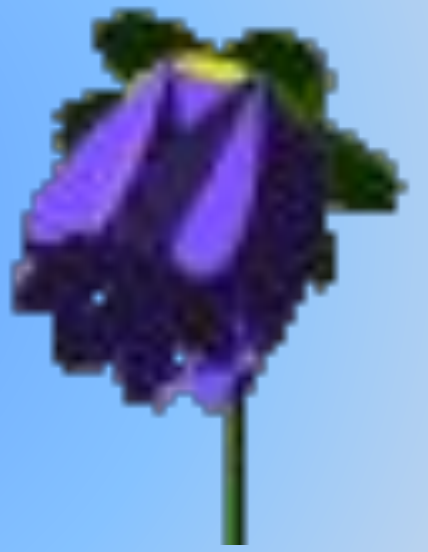