Математика

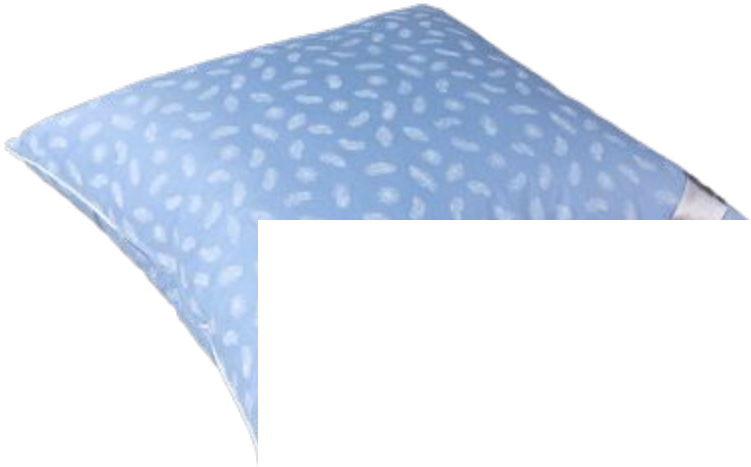

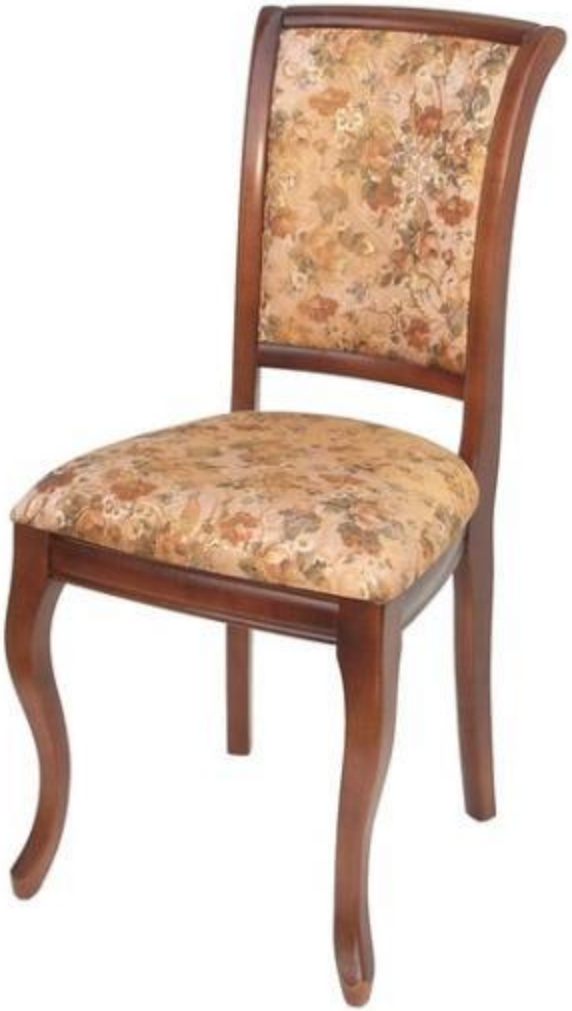

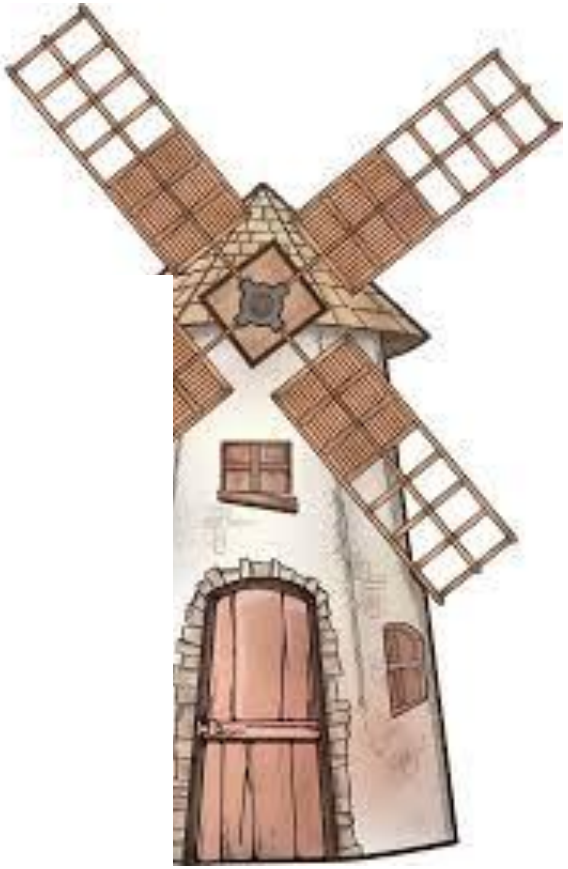

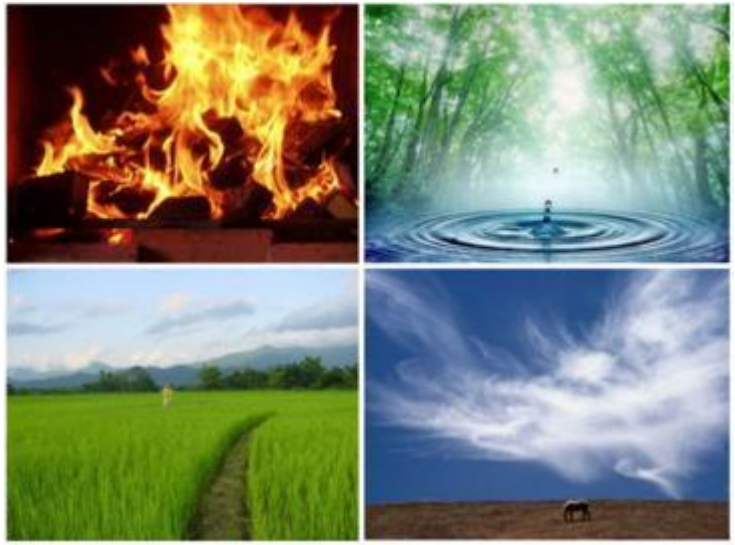

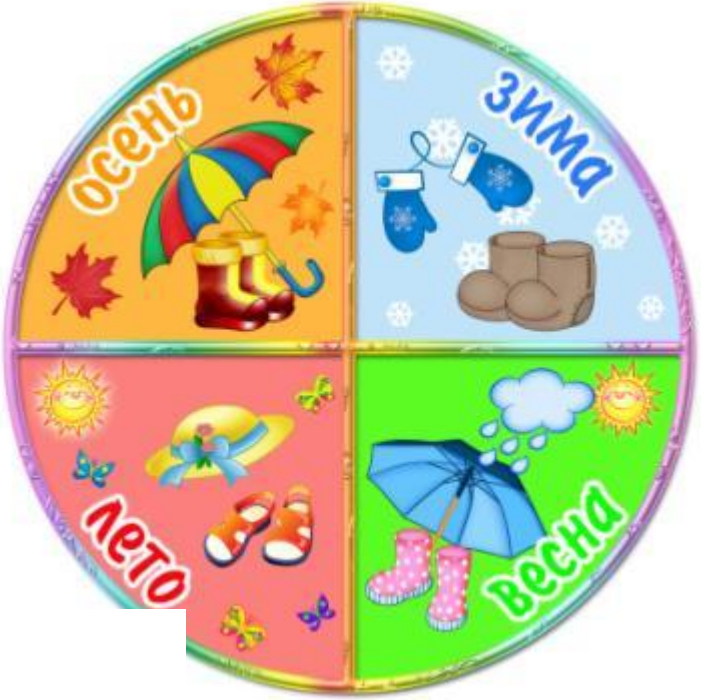
осень
зима
лето
весна

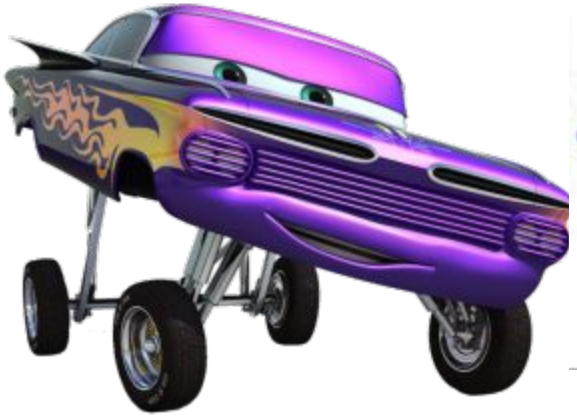

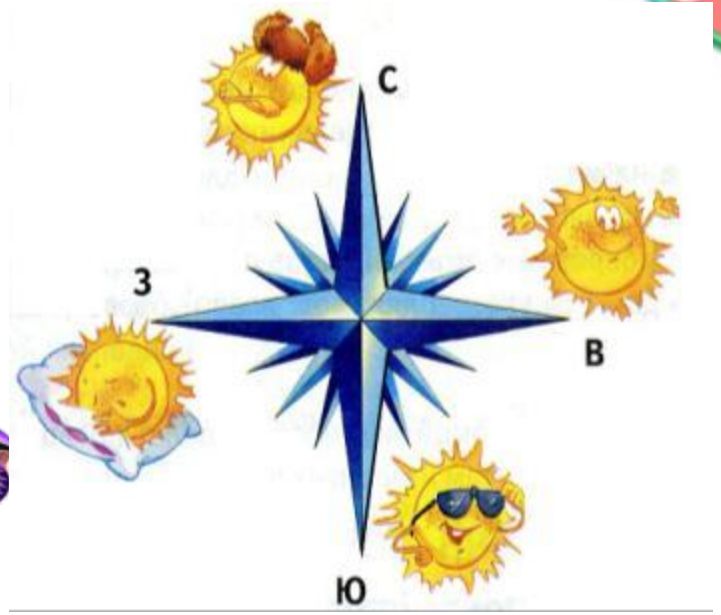
С
З
В
Ю

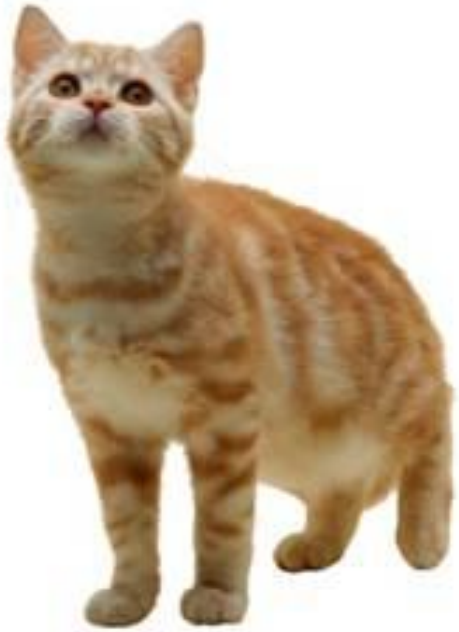

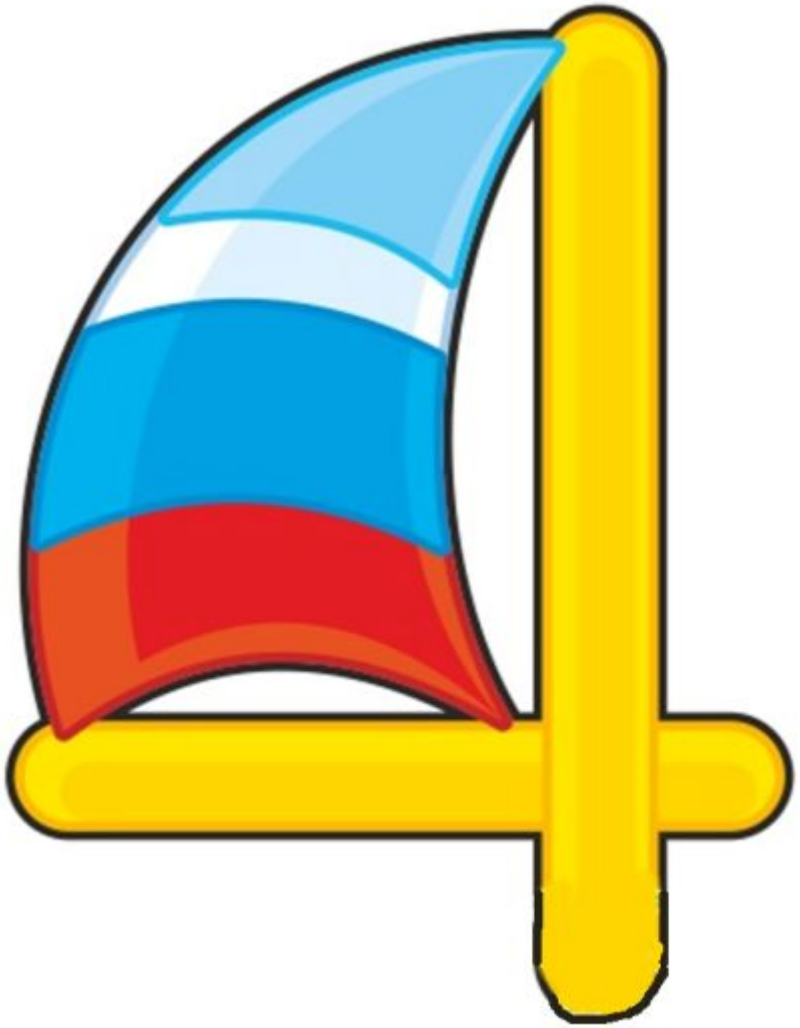

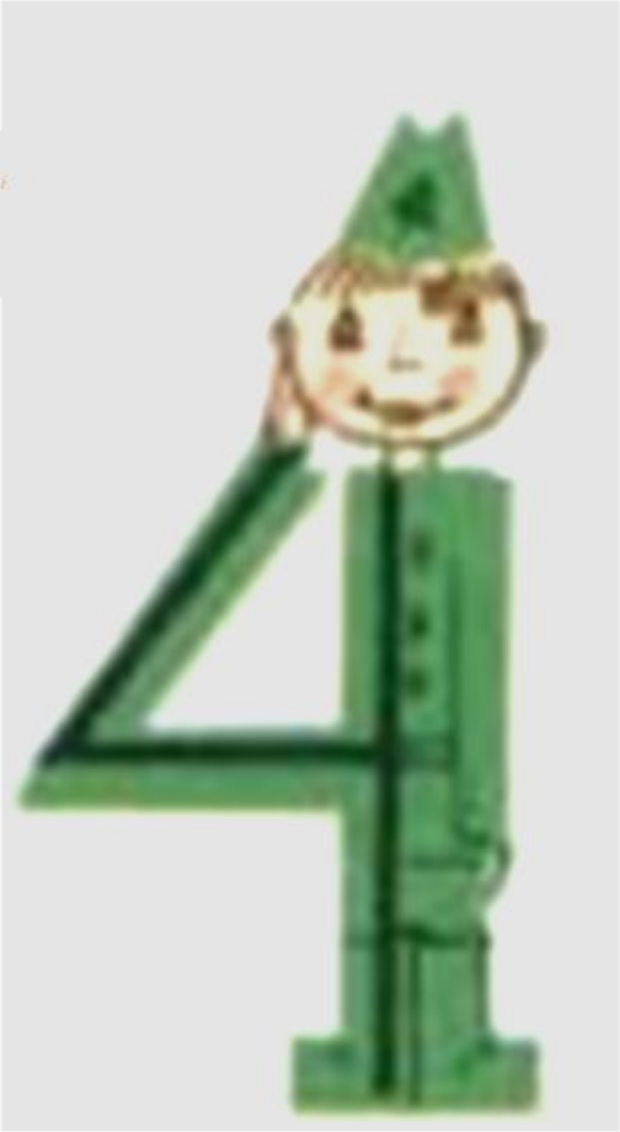

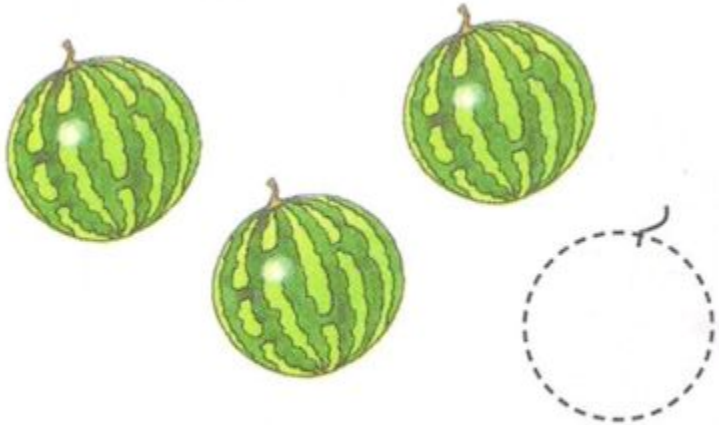

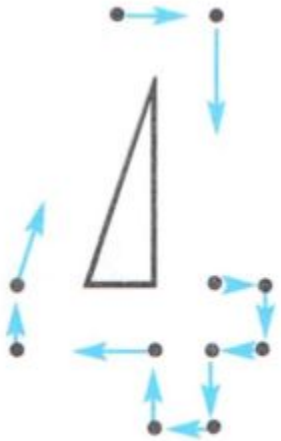

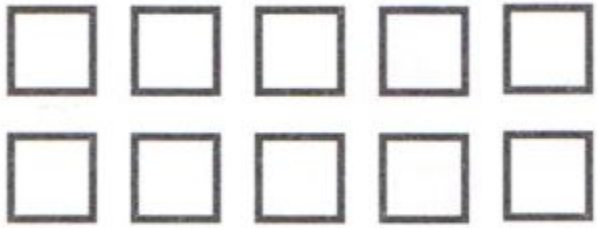

3

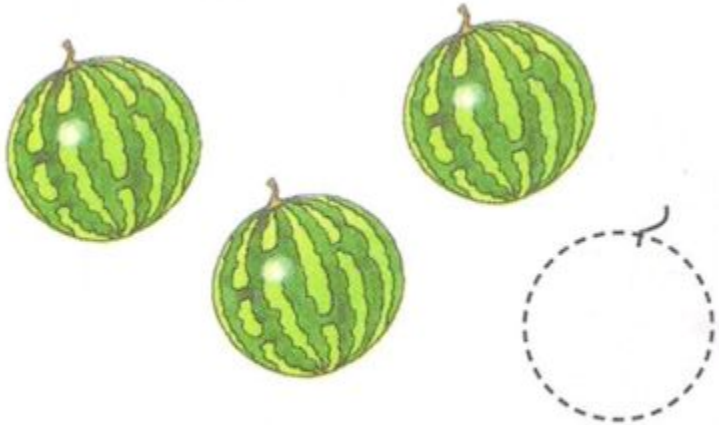

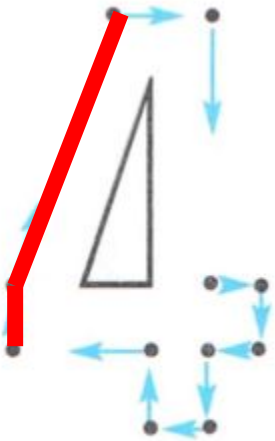

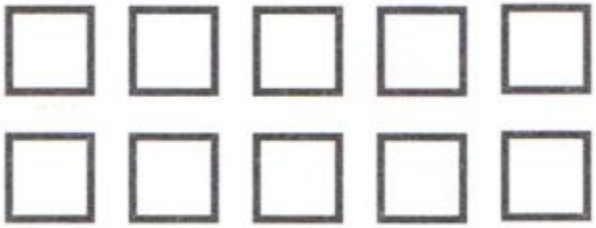

+ □ = □

Раскрась справа 4 квадрата.

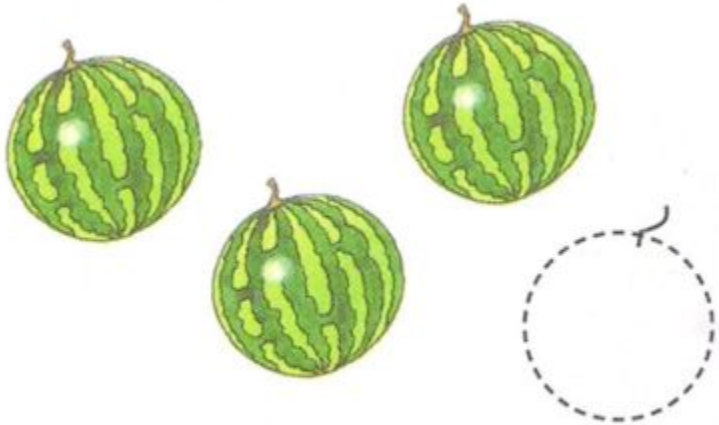

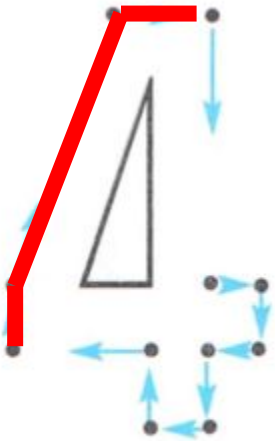

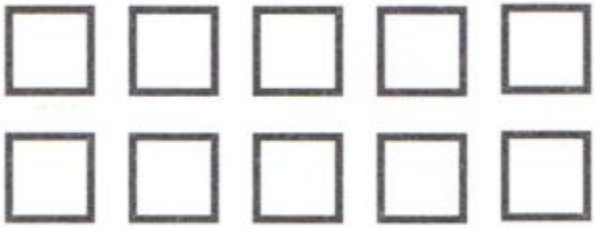

3 + □ = □

Раскрась справа 4 квадрата.

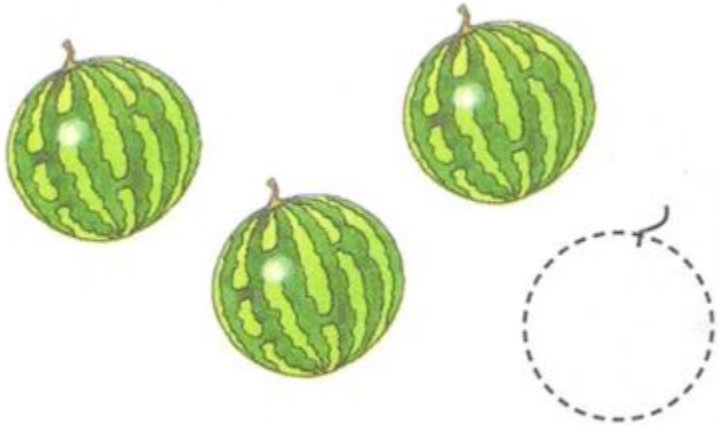

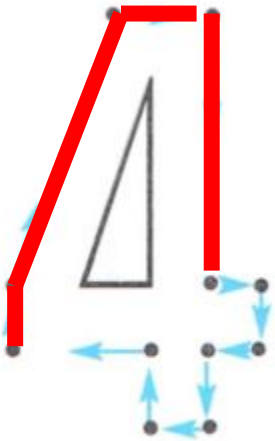

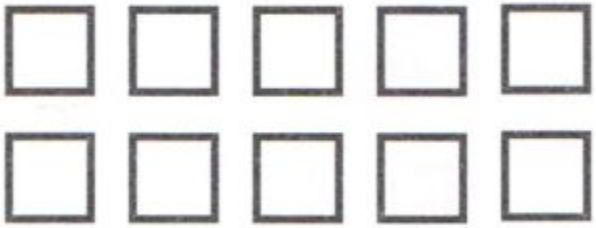

3 + □ = □

Раскрась справа 4 квадрата.

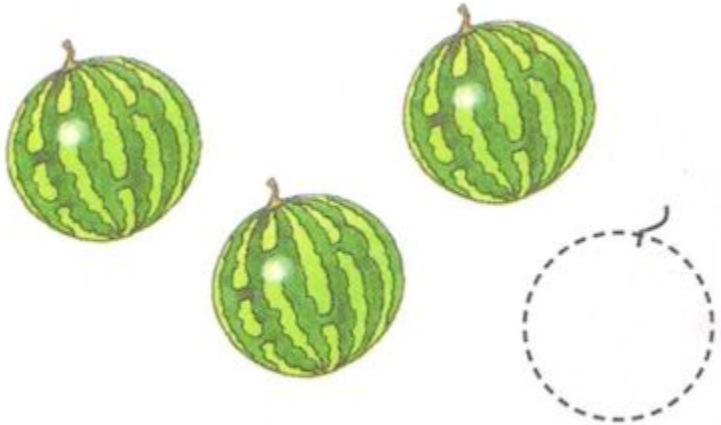

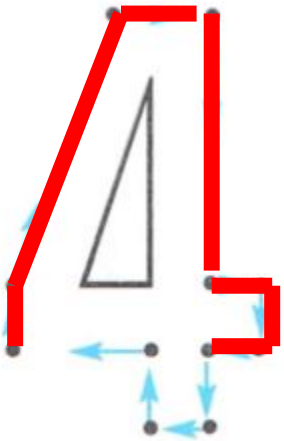

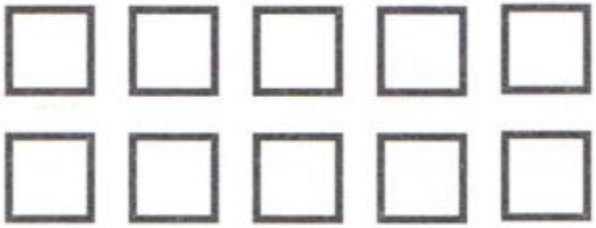

3 + □ = □

Раскрась справа 4 квадрата.

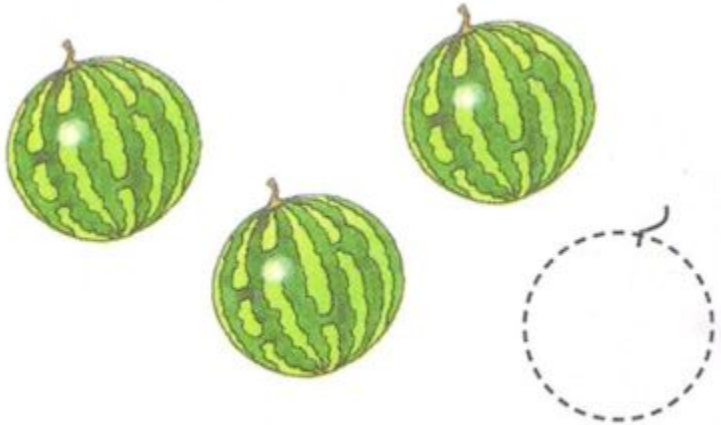

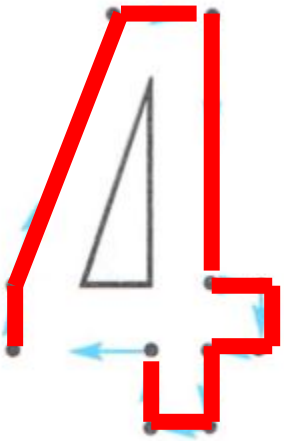

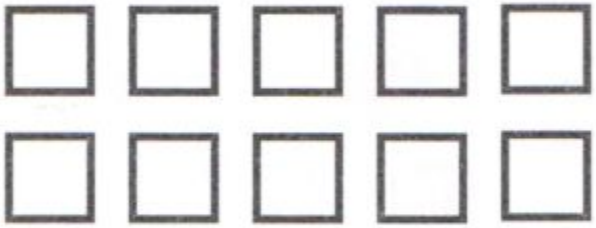

3 + □ = □

Раскрась справа 4 квадрата.

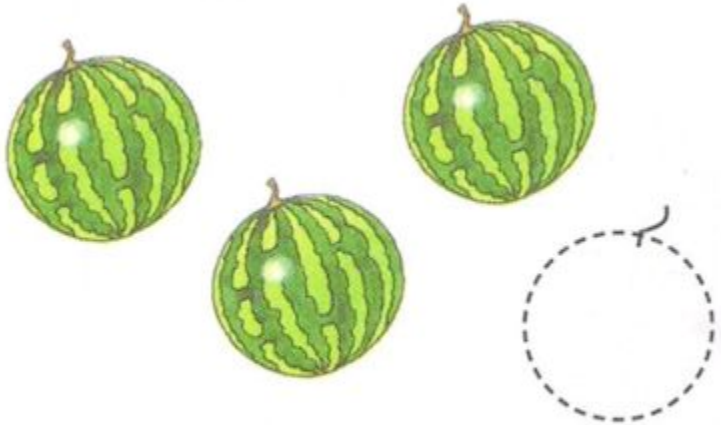

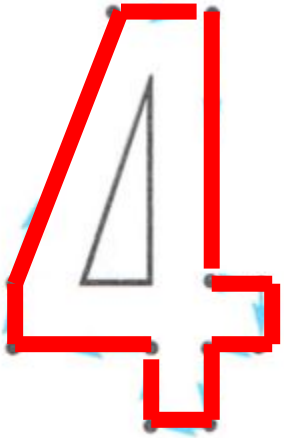

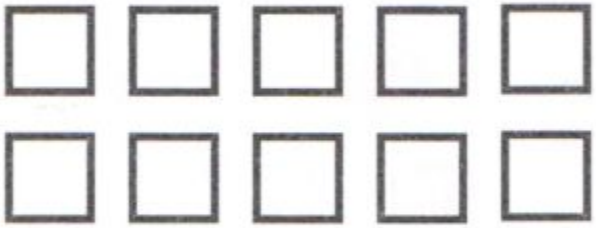

3 + □ = □

Раскрась справа 4 квадрата.

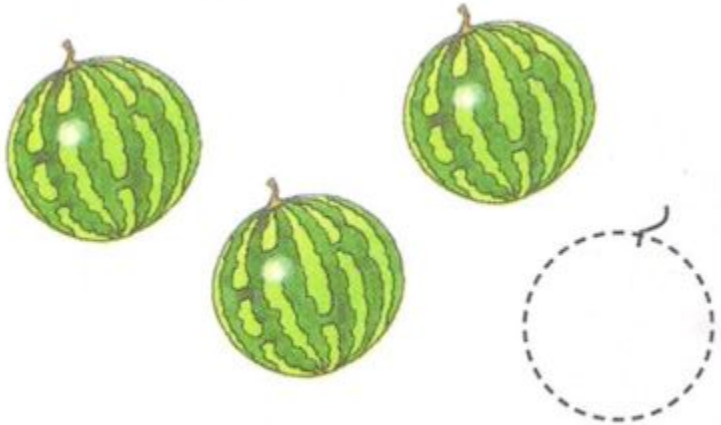

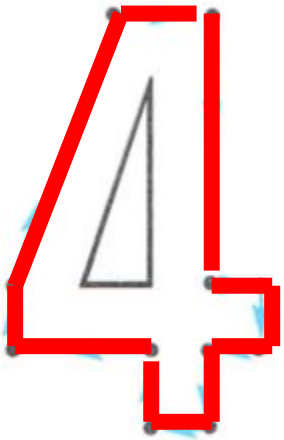

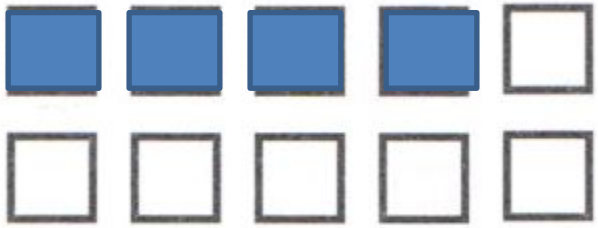

3 + □ = □

Раскрась справа 4 квадрата.

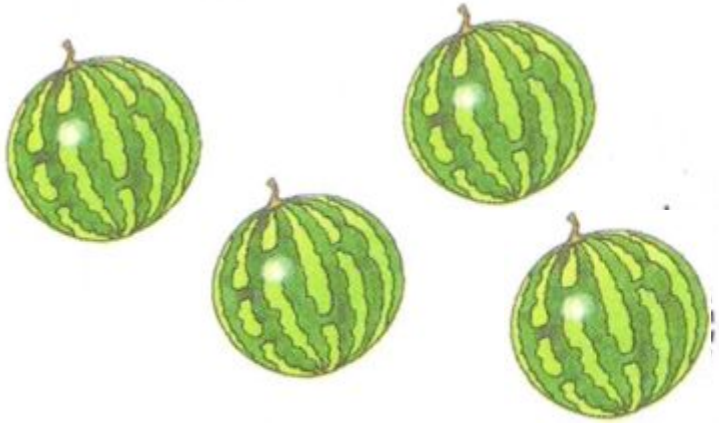

3 + □ = □

Раскрась справа 4 квадрата.

4

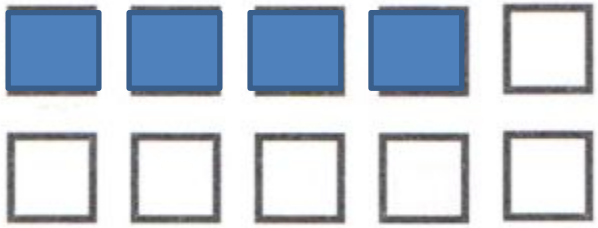

3 + □ = □

Раскрась справа 4 квадрата.

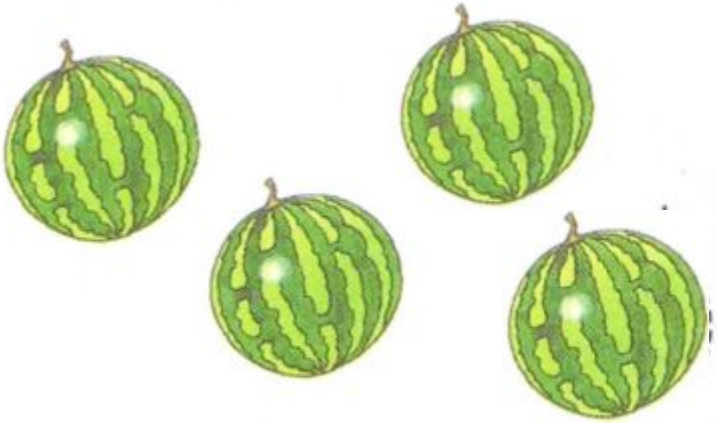

$3 + \boxed{1} = \boxed{4}$

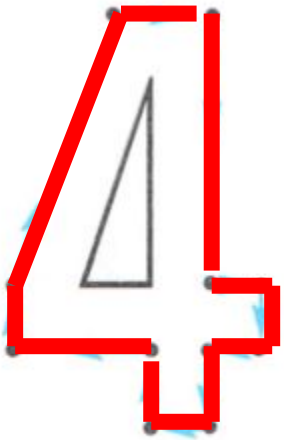

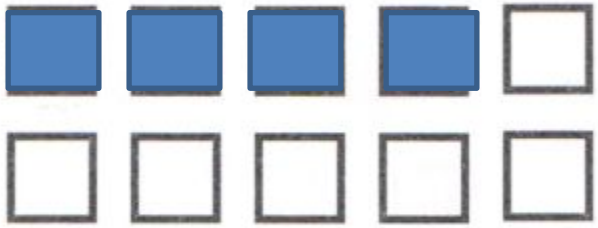

Раскрась справа 4 квадрата.

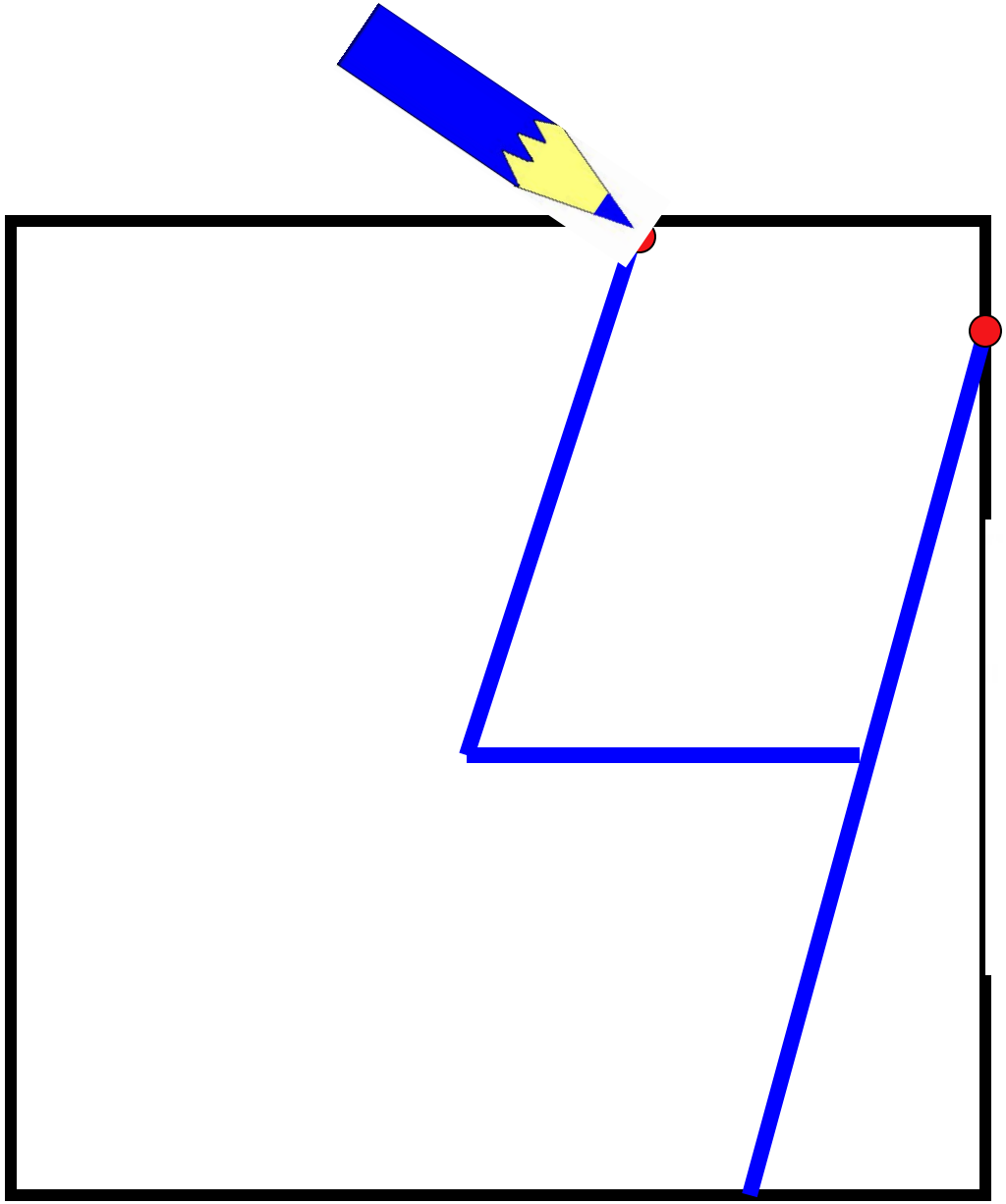

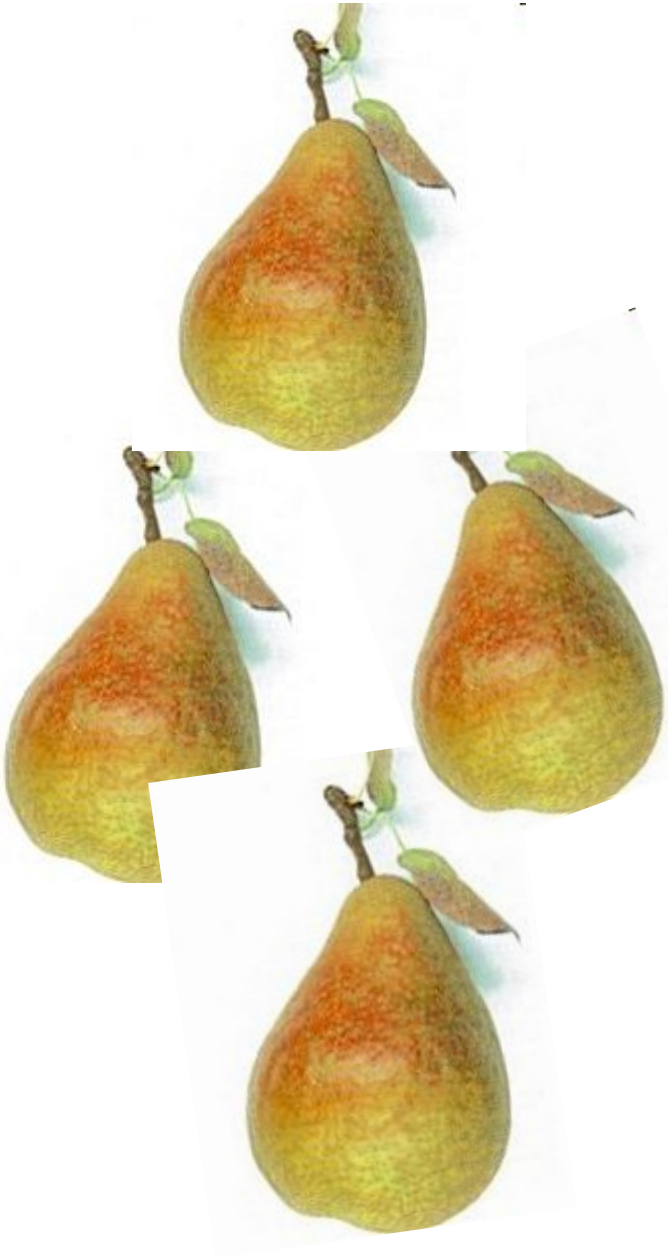

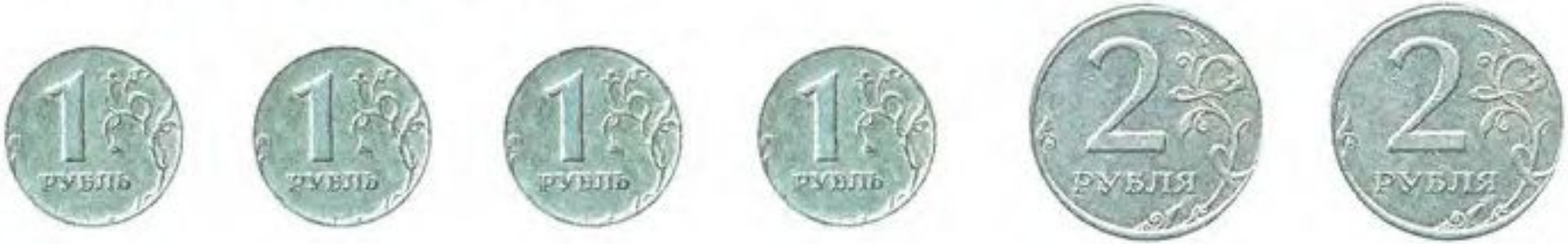
1
РУБЛЬ
1
РУБЛЬ
1
РУБЛЬ
1
РУБЛЬ
2
РУБЛЯ
2
РУБЛЯ

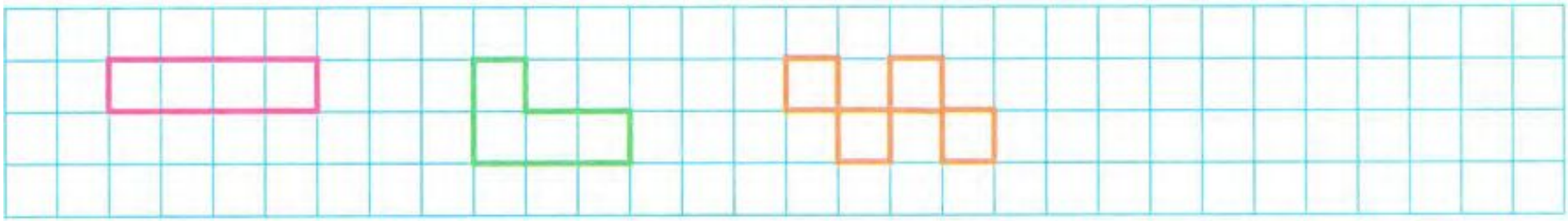

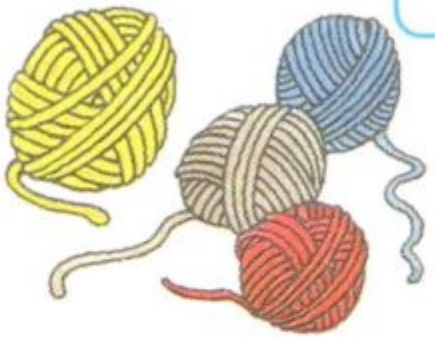

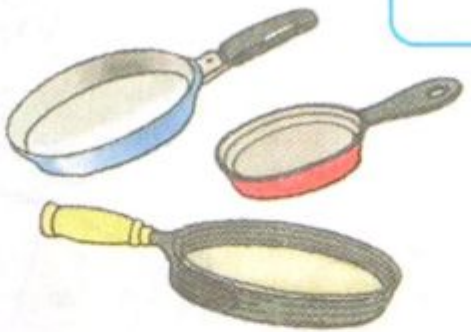

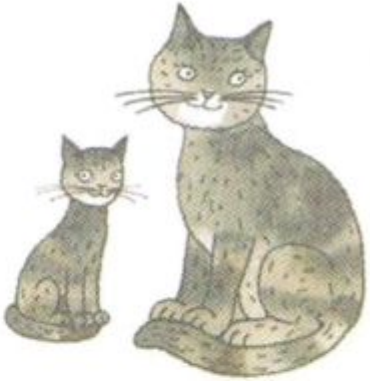

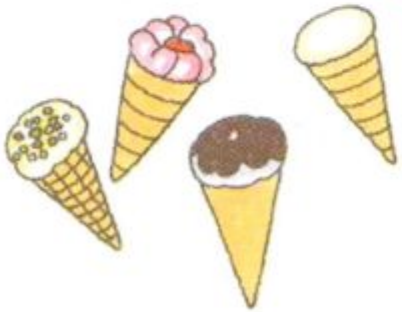

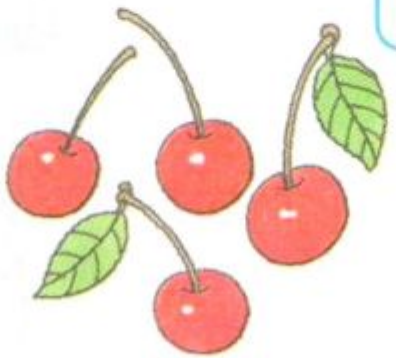

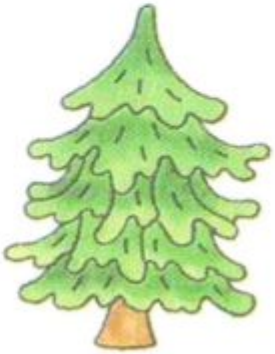

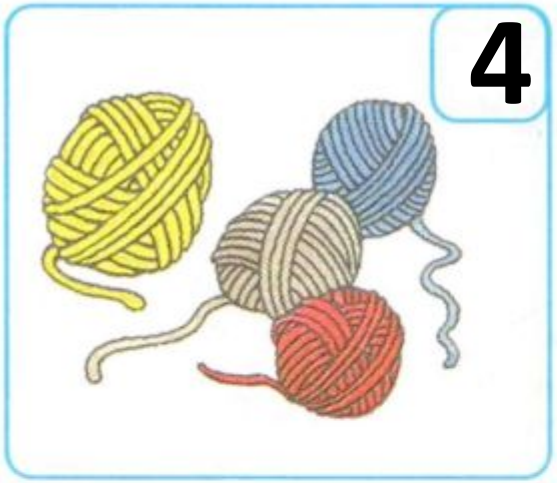
4

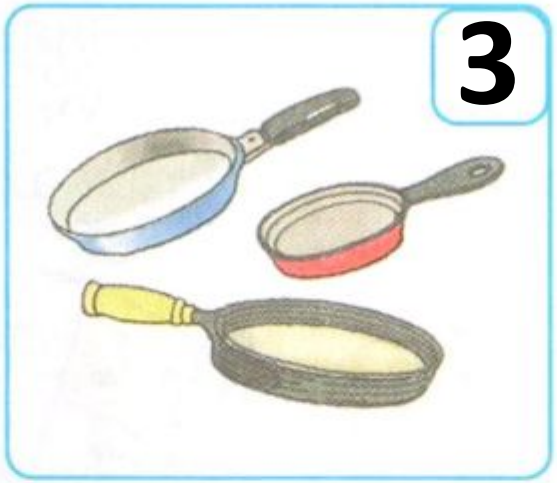
3

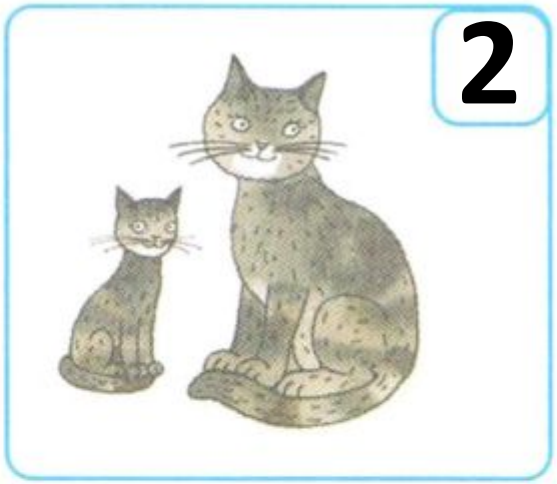
2

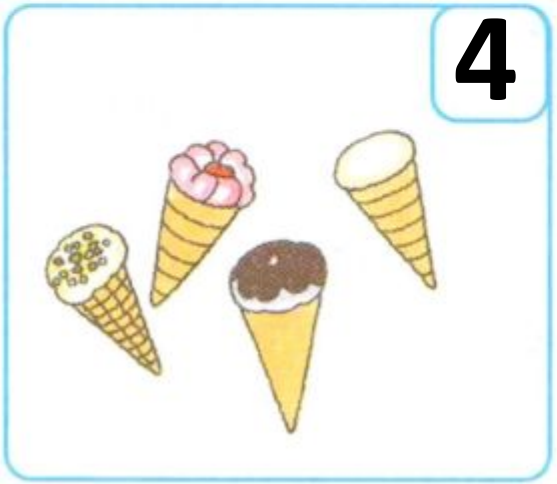
4

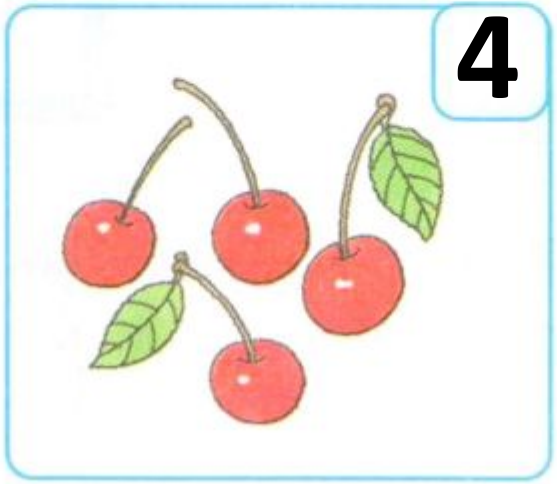
4

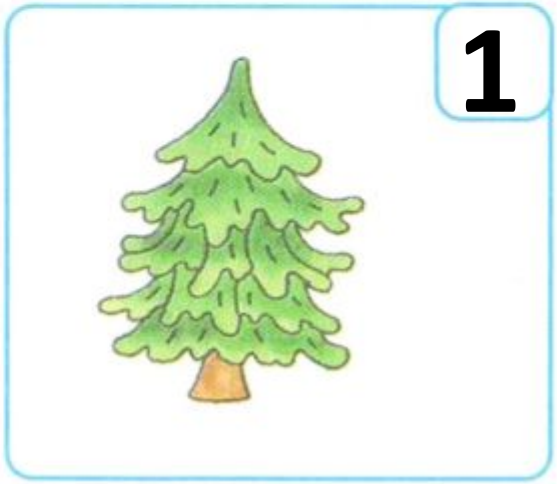
1