ДЕЛЕНИЕ

(урок по математике для 2 класса
по учебнику Петерсон Л.Г.)

КАК НАЙТИ ЗАДУМАННОЕ ЧИСЛО?

- + 7

  ? → 15

  8

- - 9

  ? → 7

  16

- + 36

  ? → 60

  24

ПРИДУМАЙТЕ ЗАДАЧУ ПО РИСУНКУ.

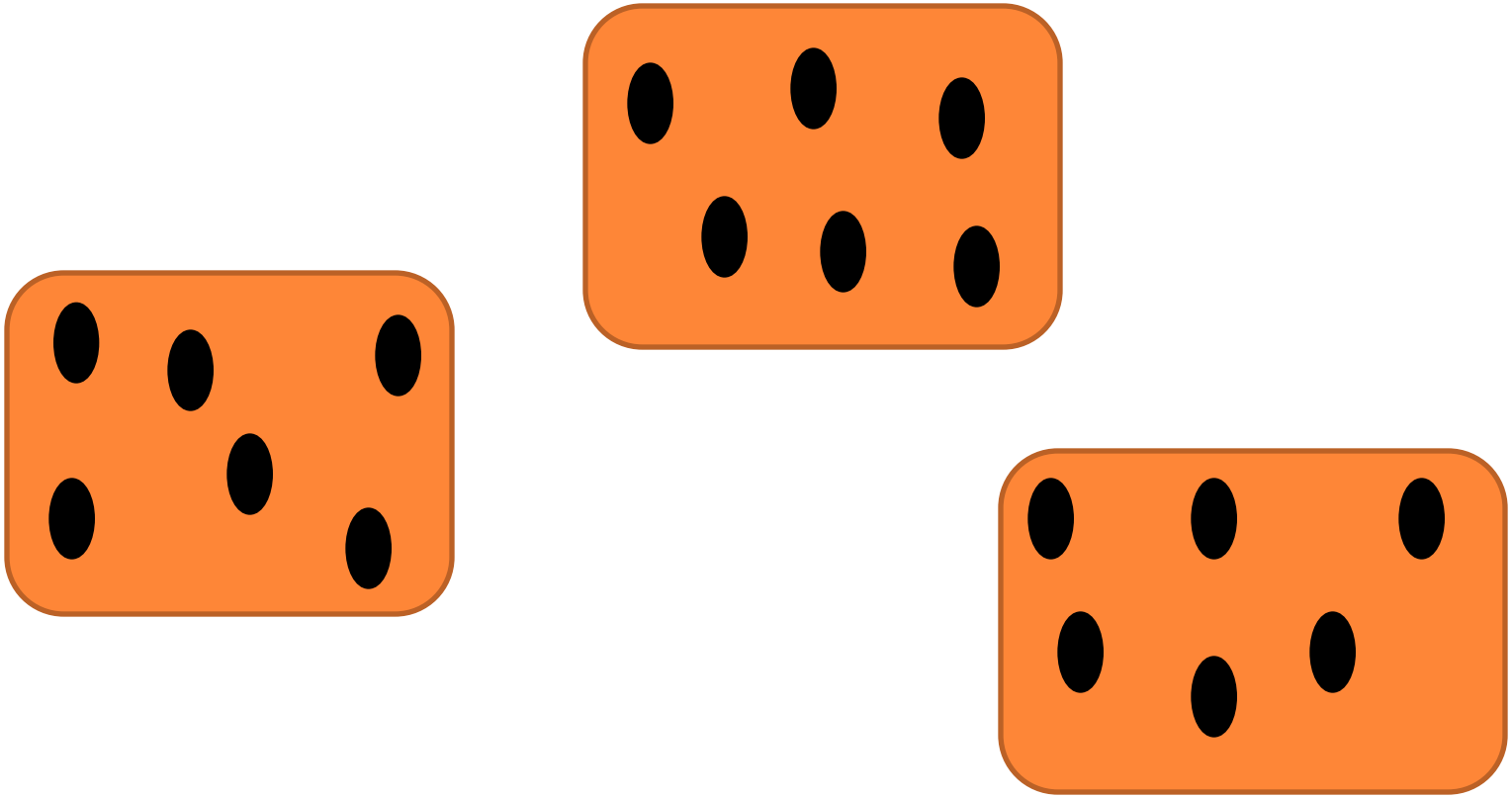

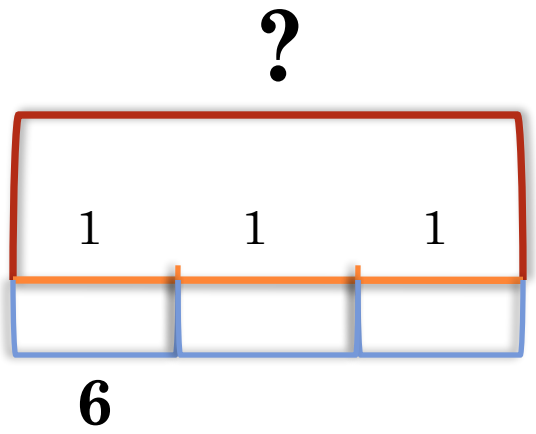

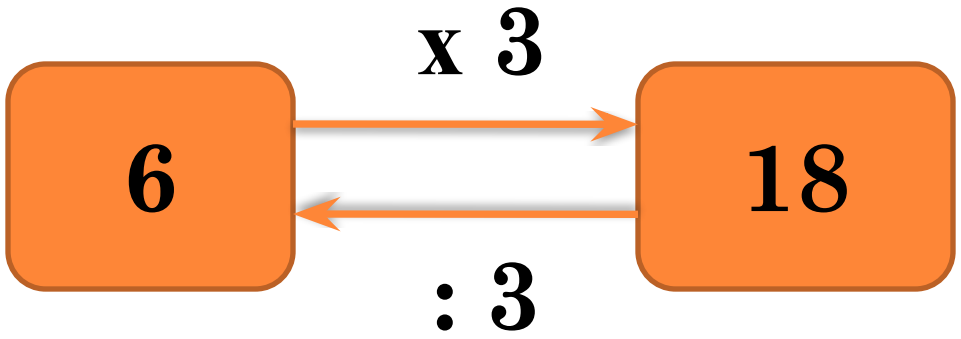

6 x 3 = 18 (кар.)

18 : 3 = 6 (кар.)

физминутка

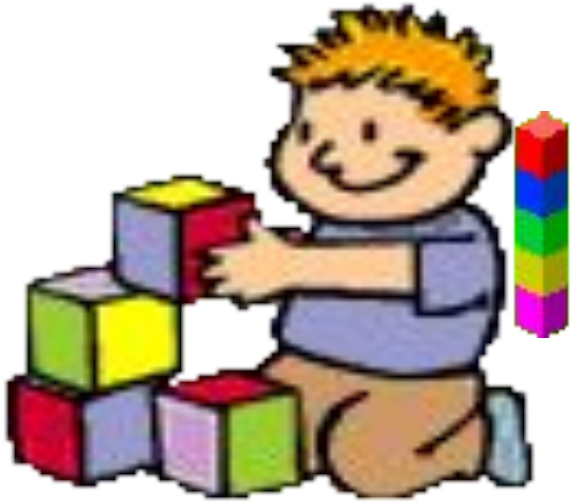

Городок

ая
Мась

НАЗЫВАЙ НОМЕР ДОМА, ЦВЕТ И УЛИЦУ, НА КОТОРОЙ СТОИТ ДОМ

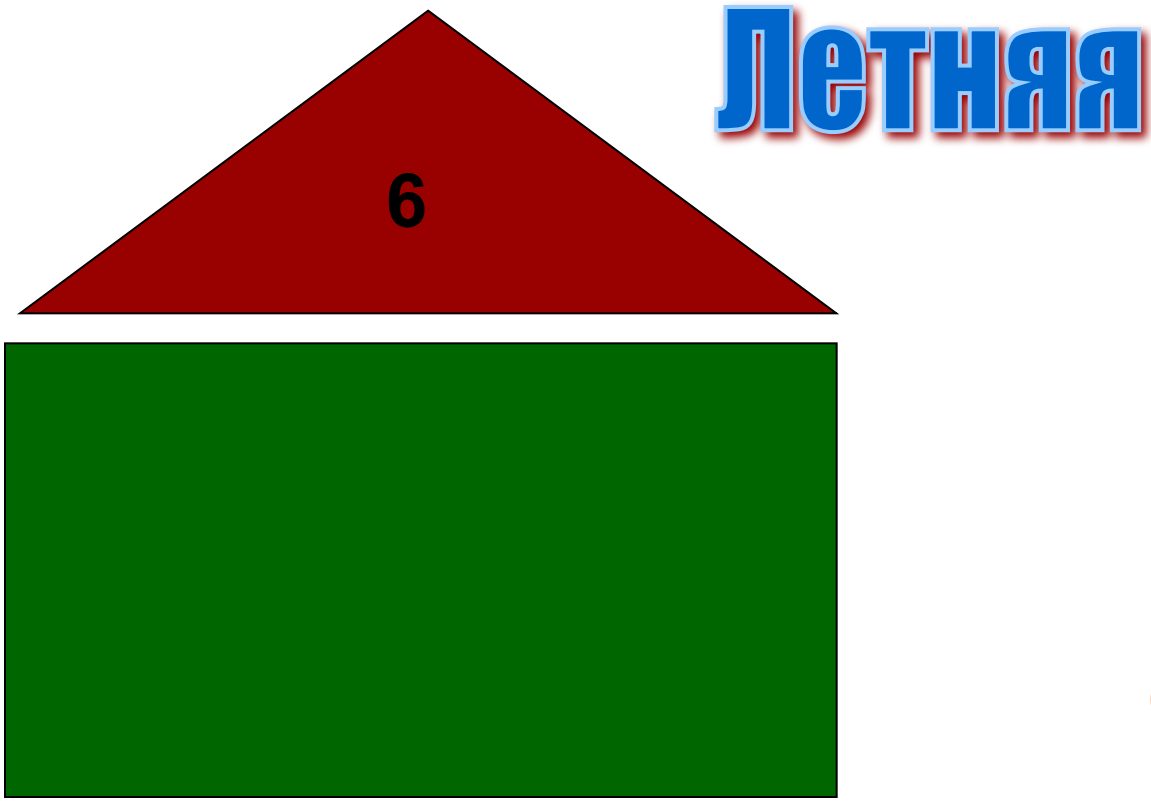

Шесть,зелёный, Летняя

Цветочная

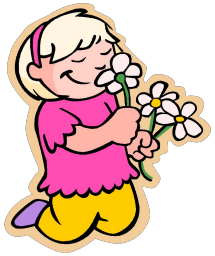

Озёрная

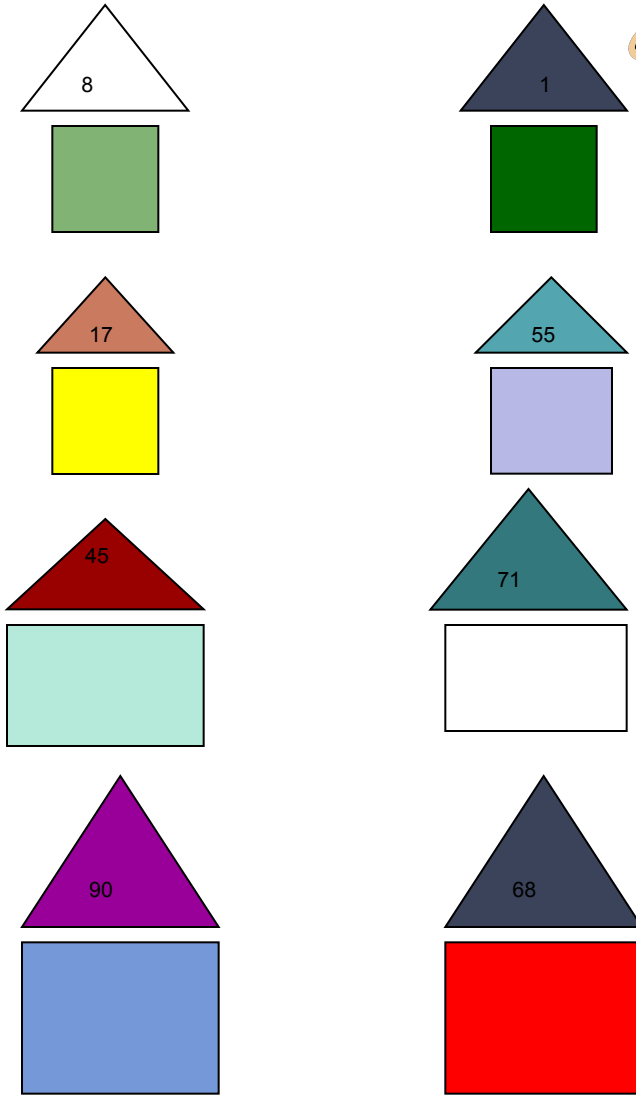

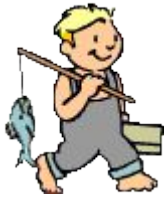

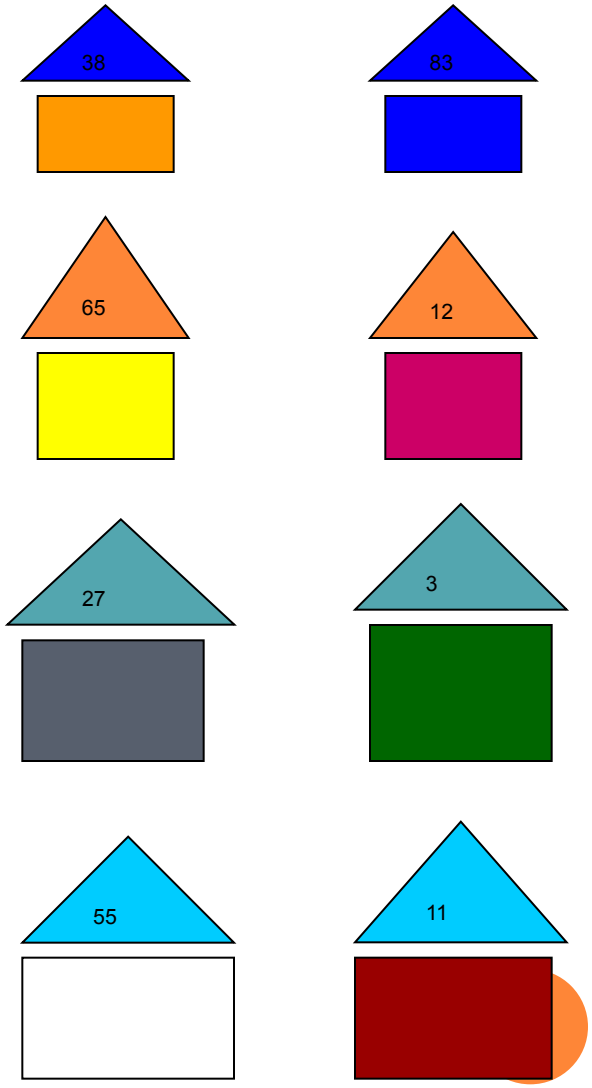

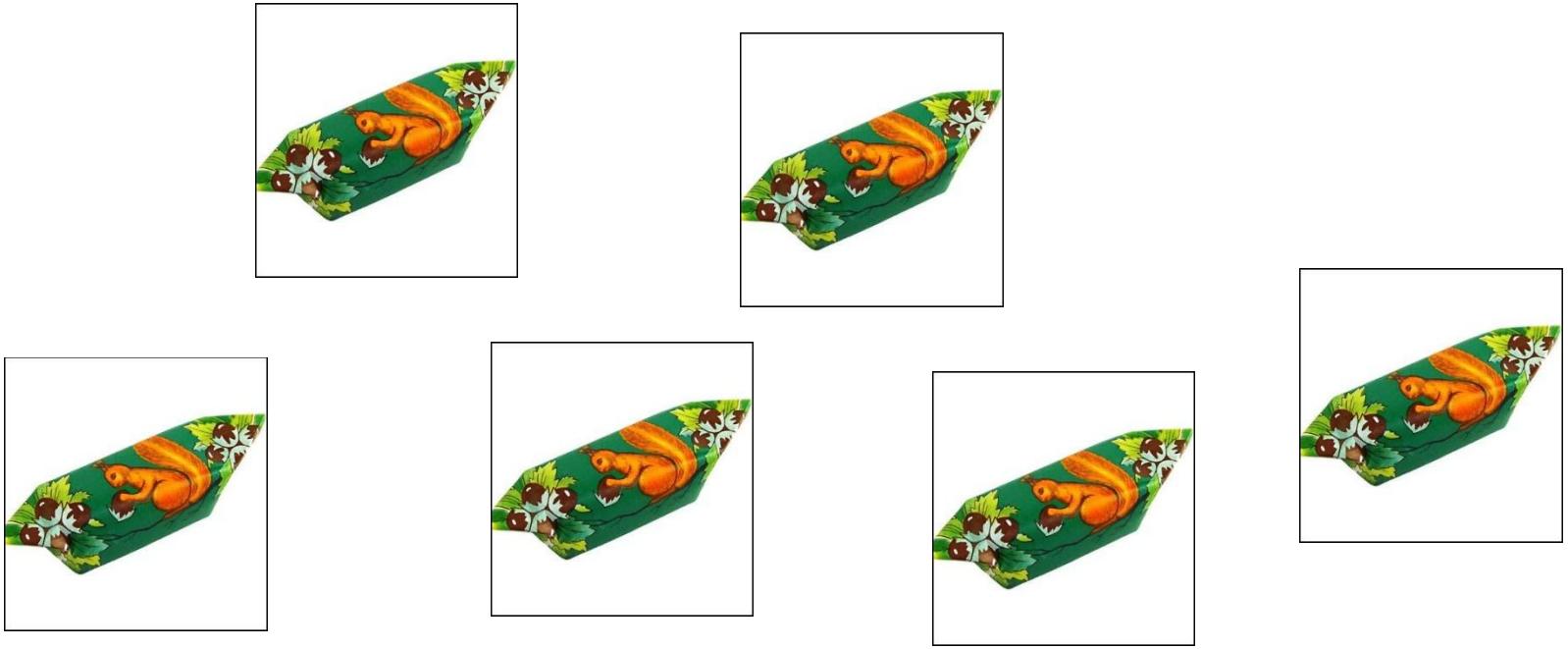

6 —: 2→ ?

? —x 2→ 6

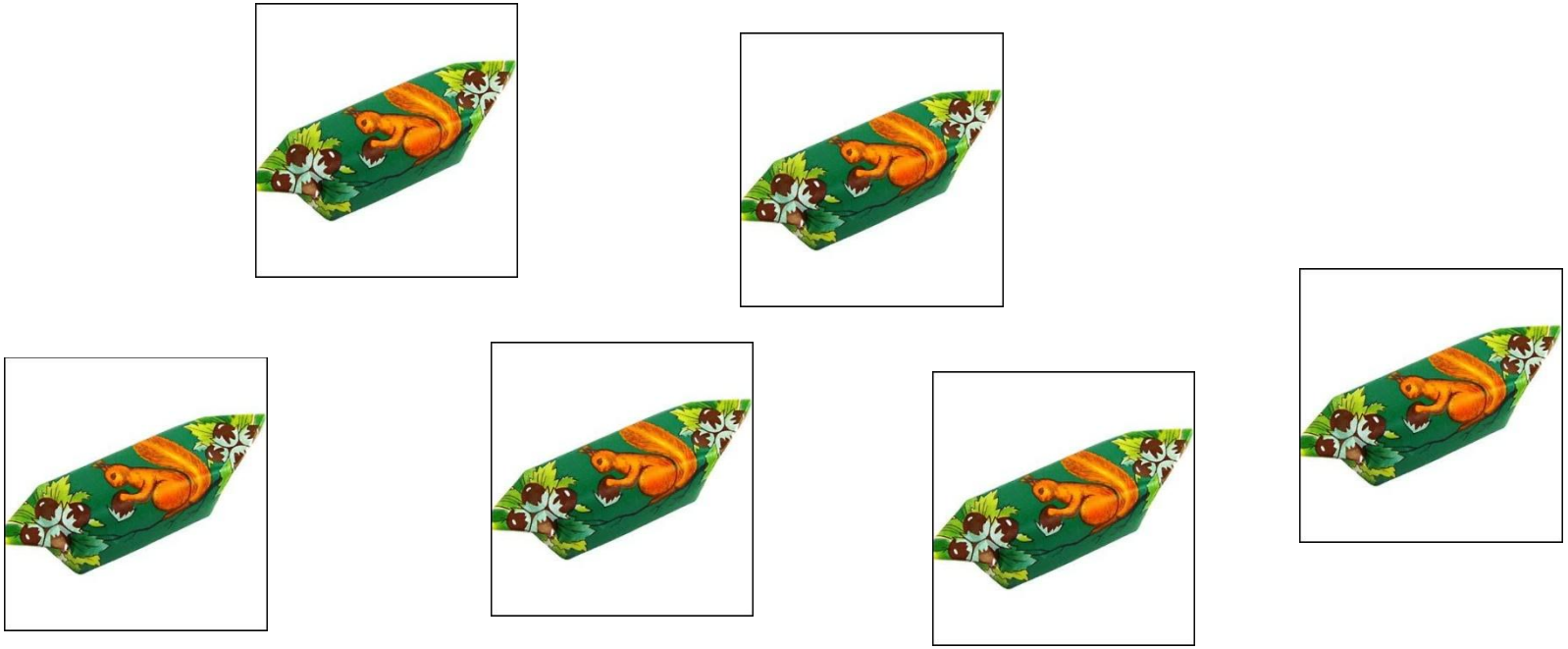

6 —: 2→ ?

? —x 2→ 6

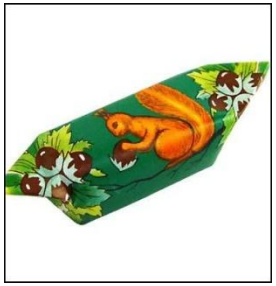
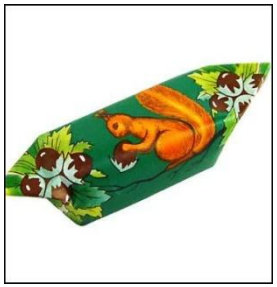
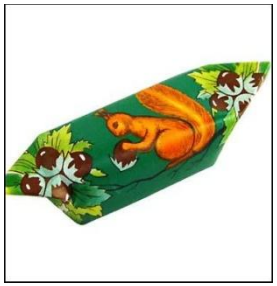
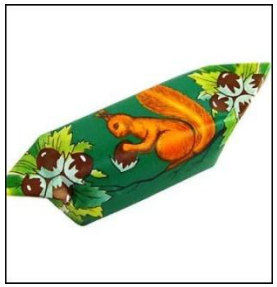
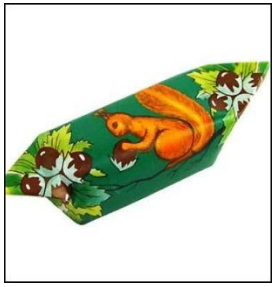
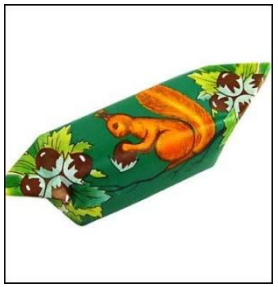

6 : 2 = 3

3 x 2 =6

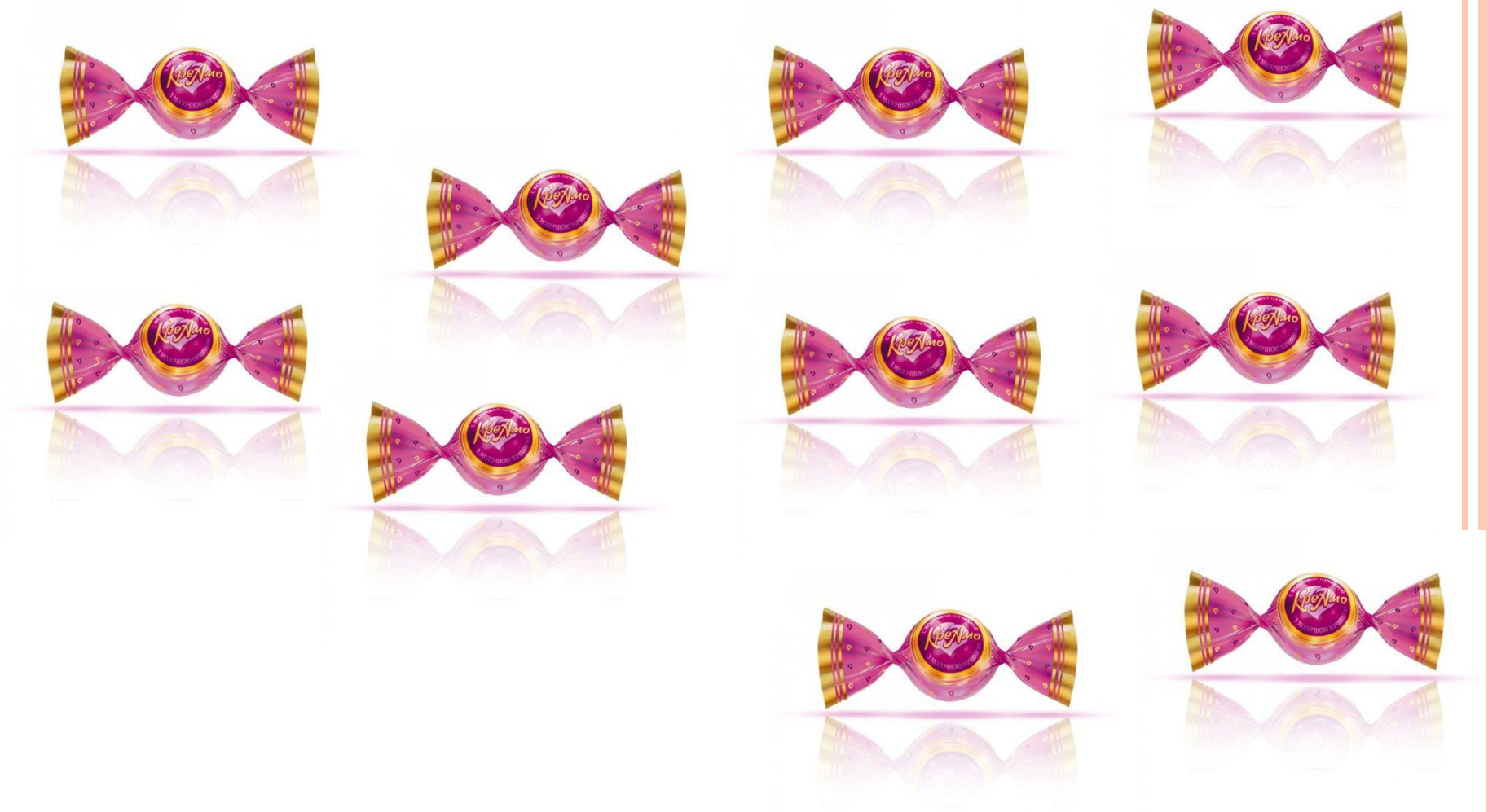

10 → ? : 2

? → 10 x 2

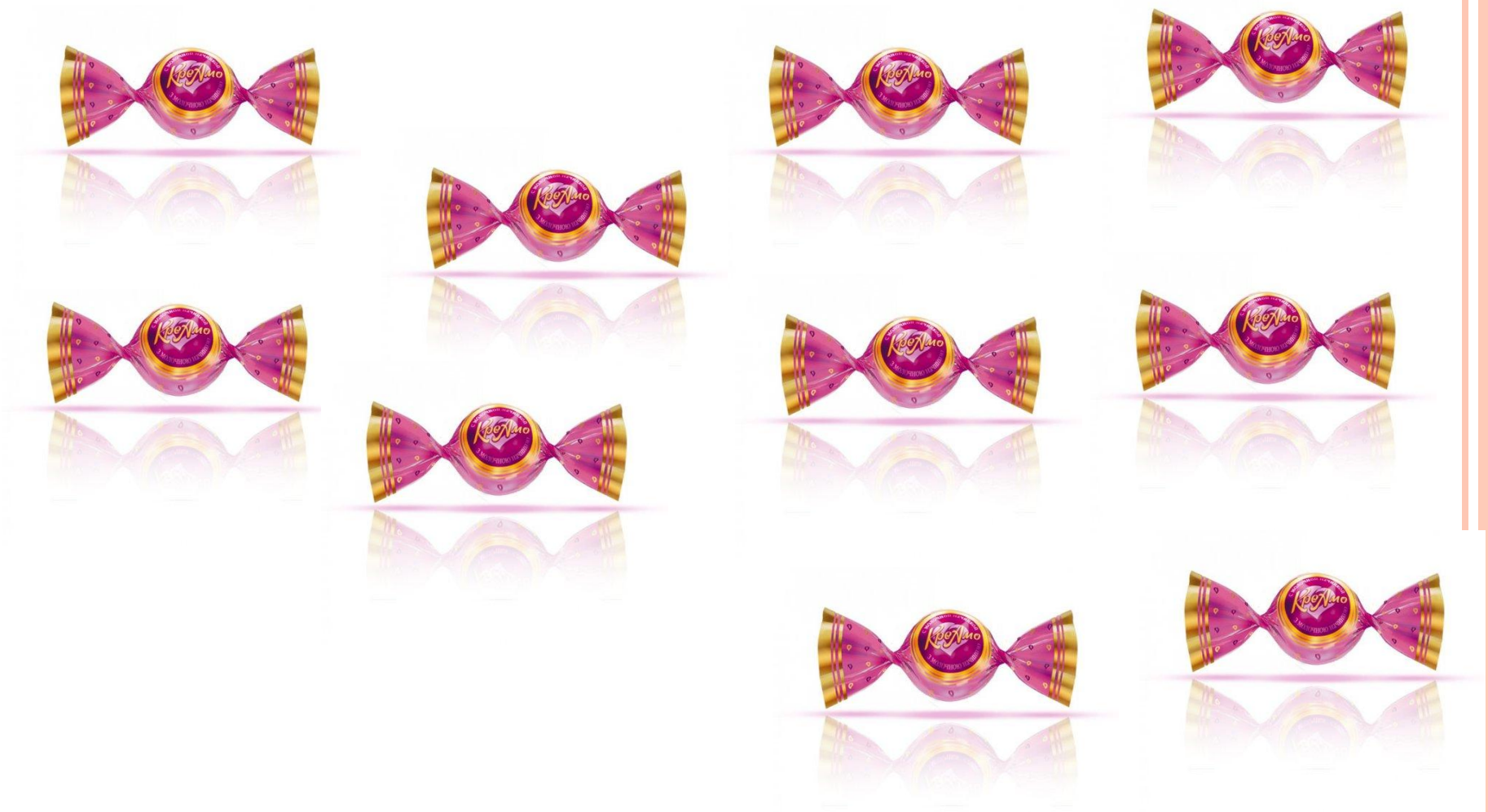

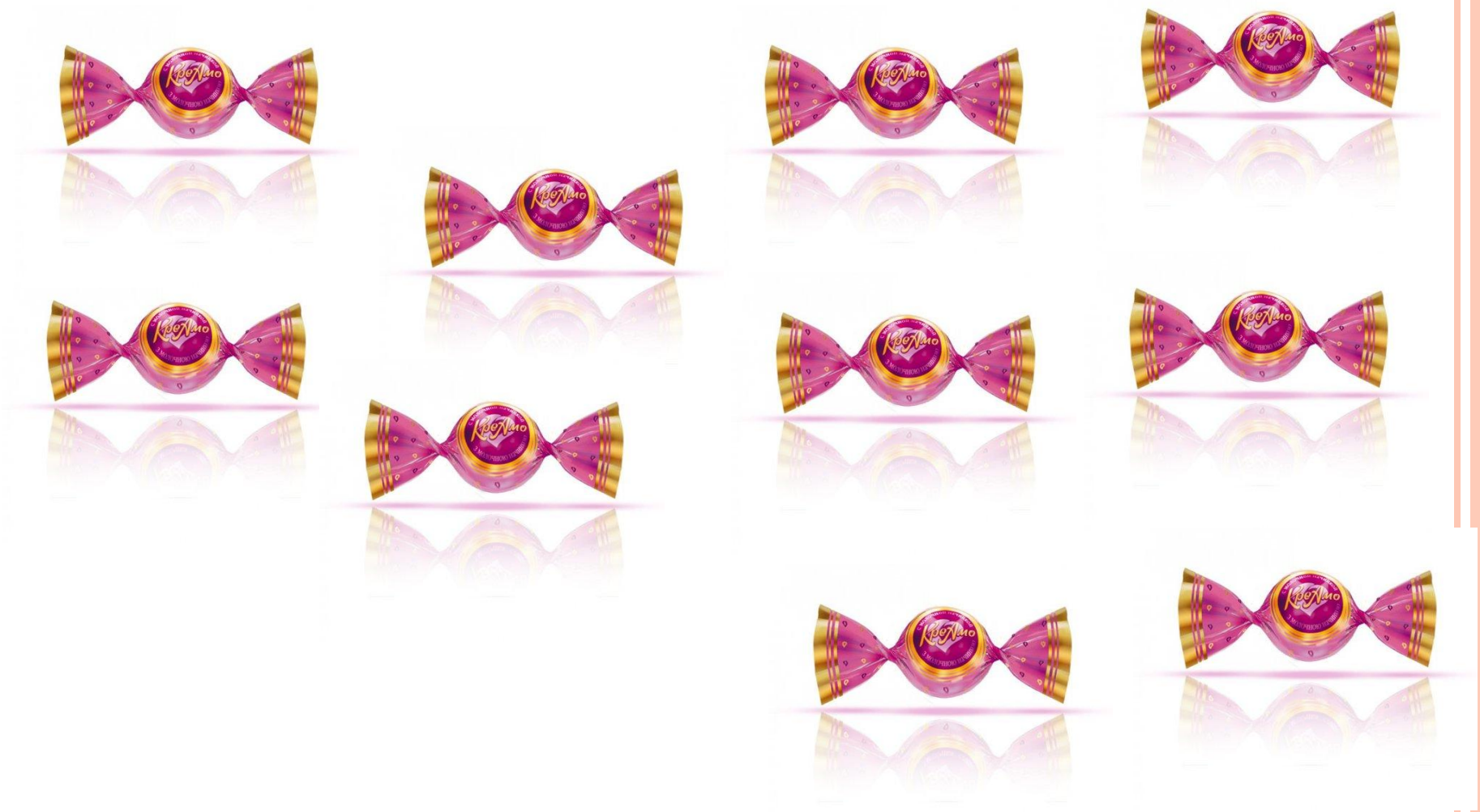

10 → ? : 2

? → 10 x 2

10 : 2 = 5

5 x 2 = 10

ВЫВОД

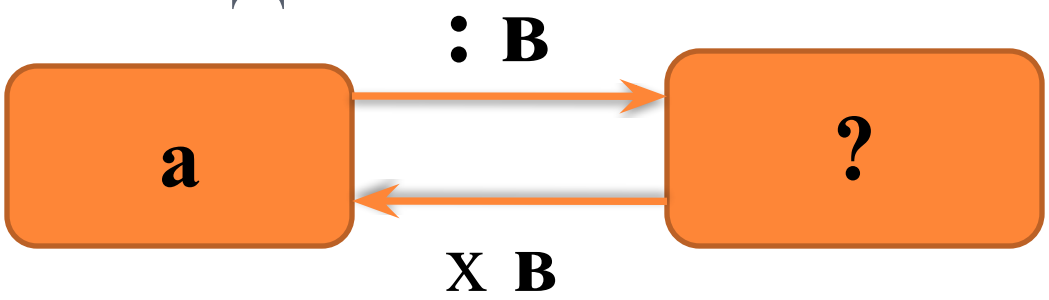

а : в = с ⟷ **с** х **в = а**

- 80 – 20 + 7 67
- 70 – (2 x 5) 60
- 48 – (12 : 2 x 2) 36

Д/З: стр. 91, № 5

стр. 92 № 8