Сосчитай!

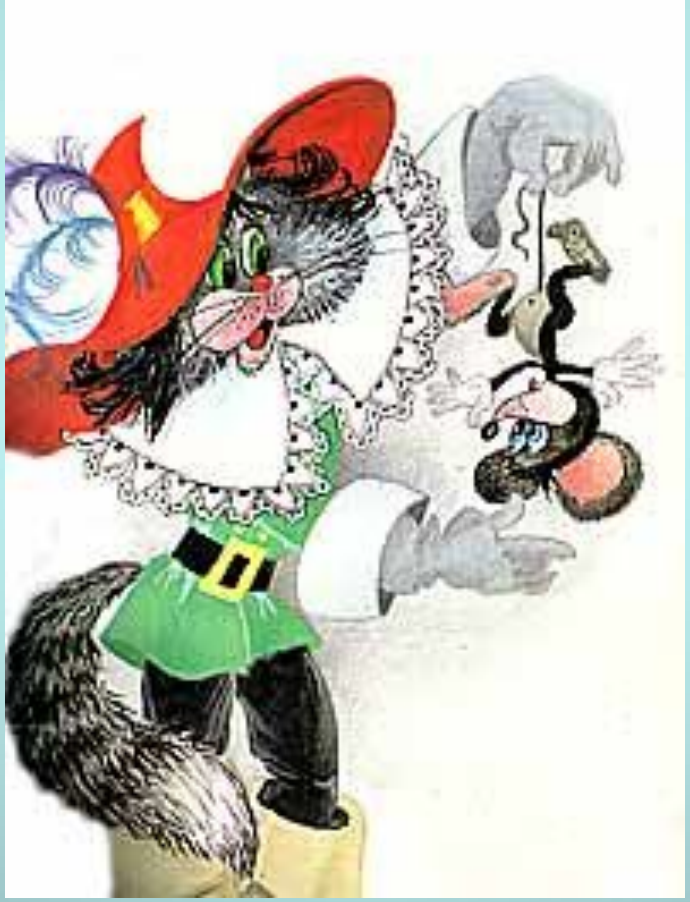

1 урок

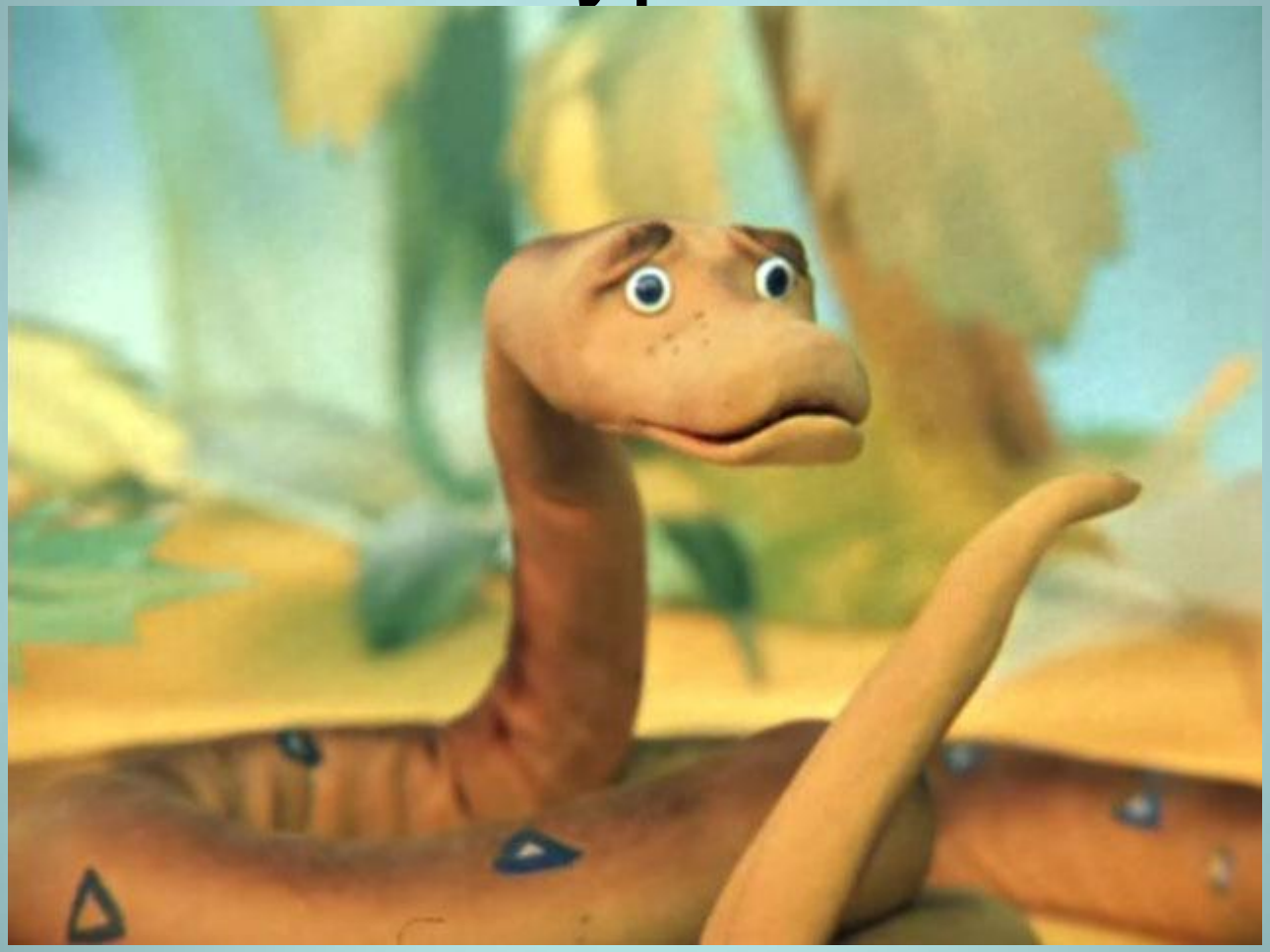

Сколько предметов? Обозначь цифрой.

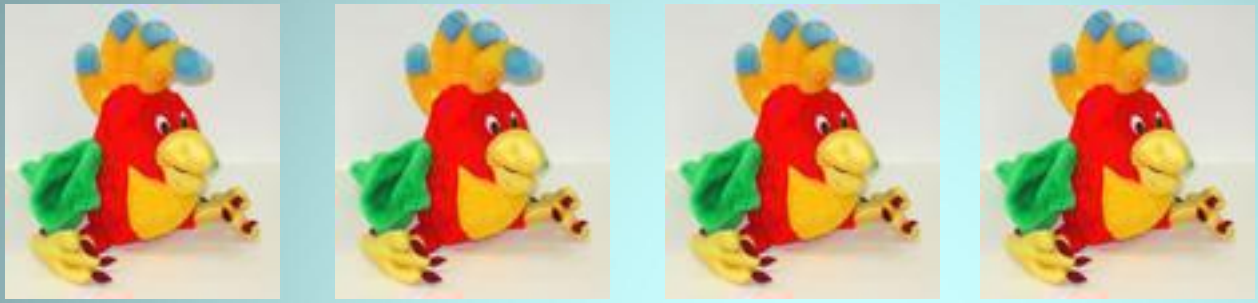

4

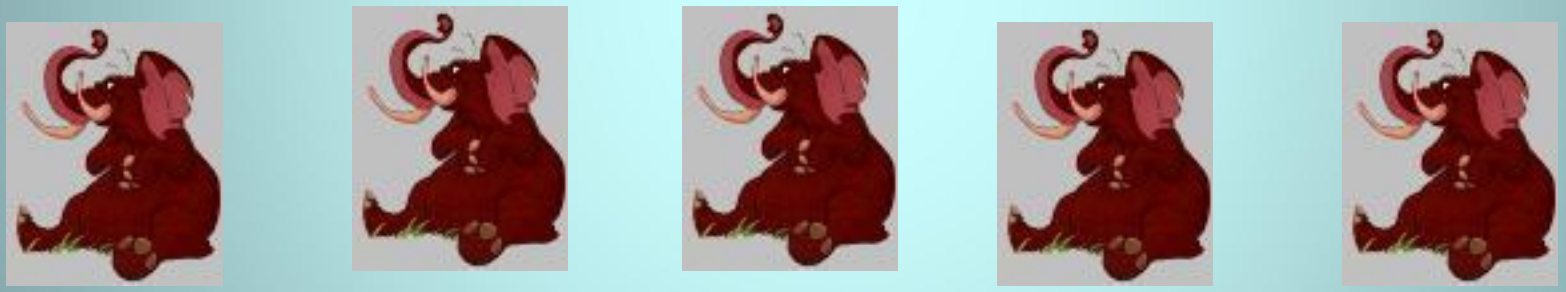

5

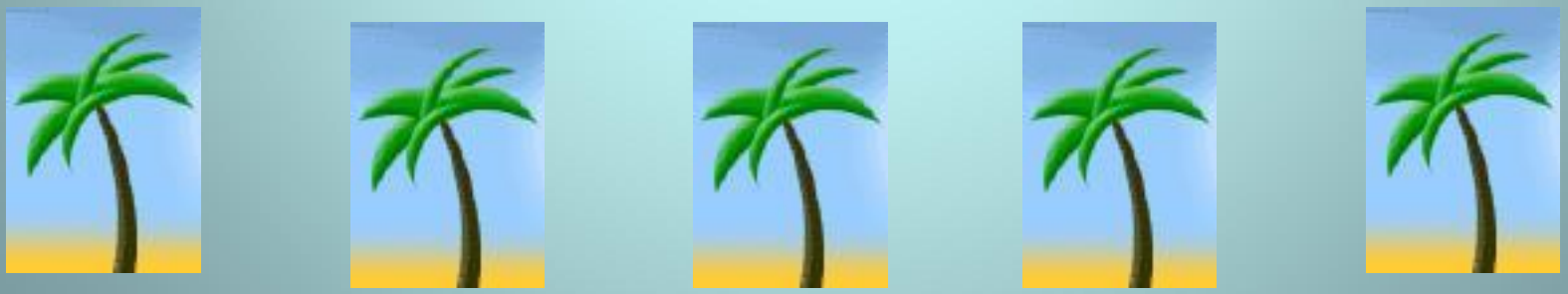

5

4 ▬ 5

5 ═ 5

2 урок

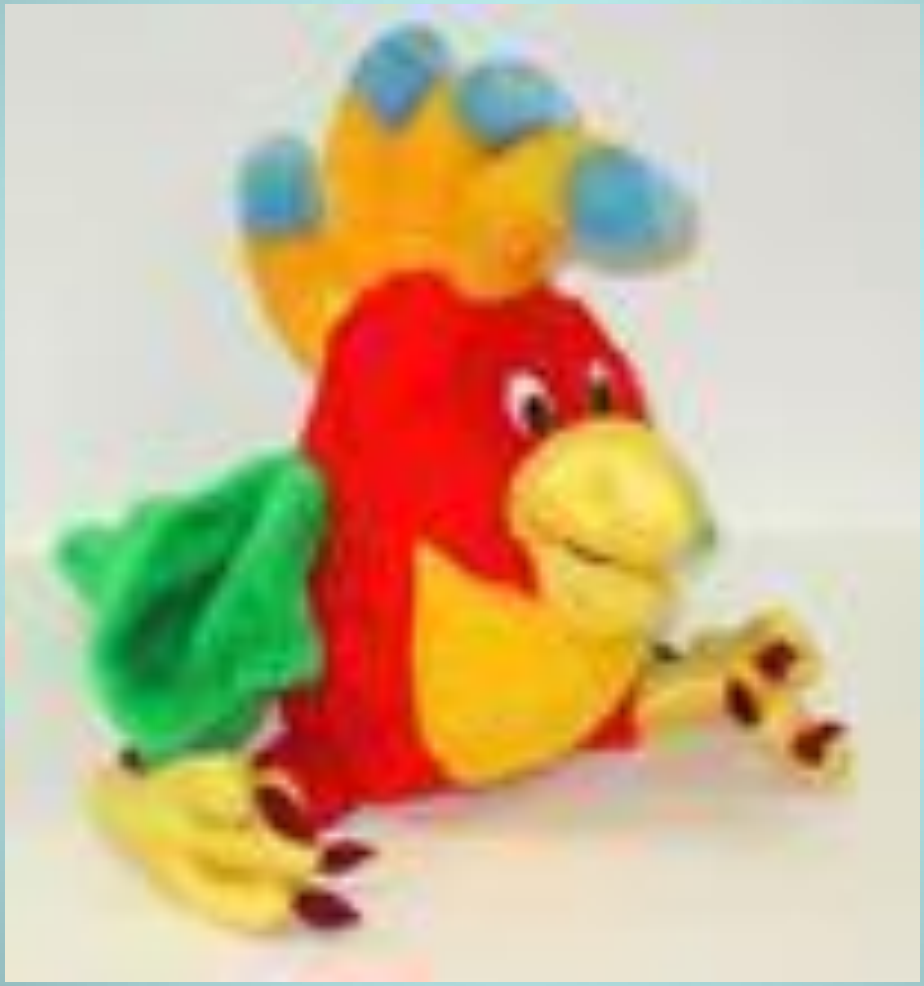

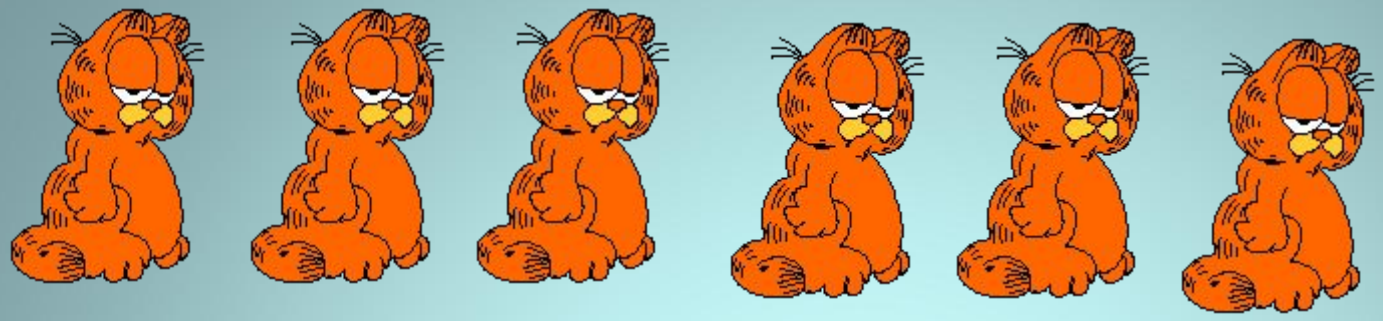

6

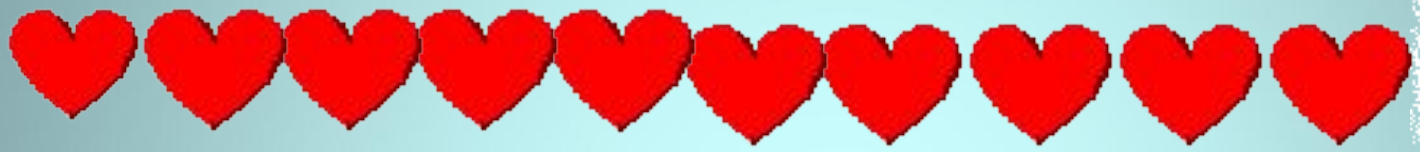

10

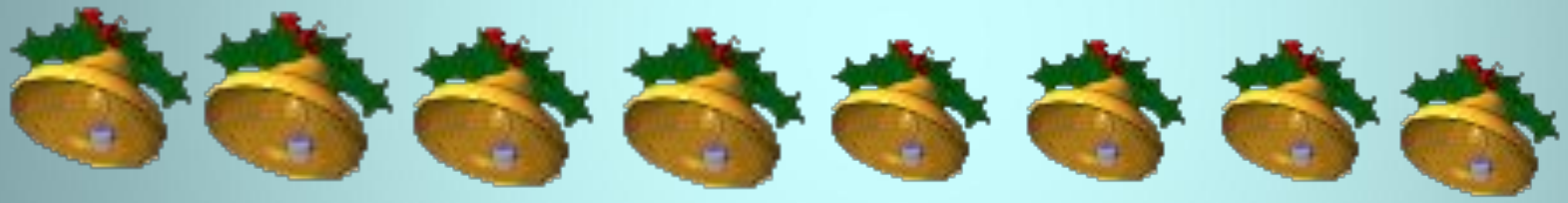

8

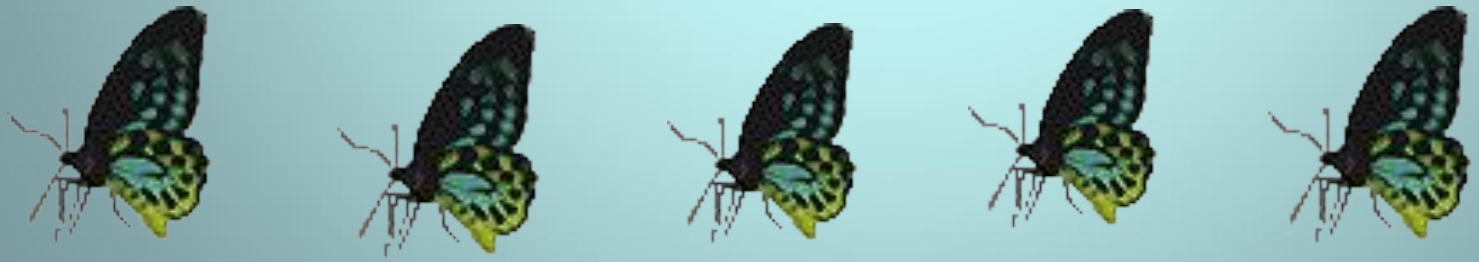

5

6 ≠ 10

10 ■ 8

8 ≠ 5

6 ■ 8

3 урок

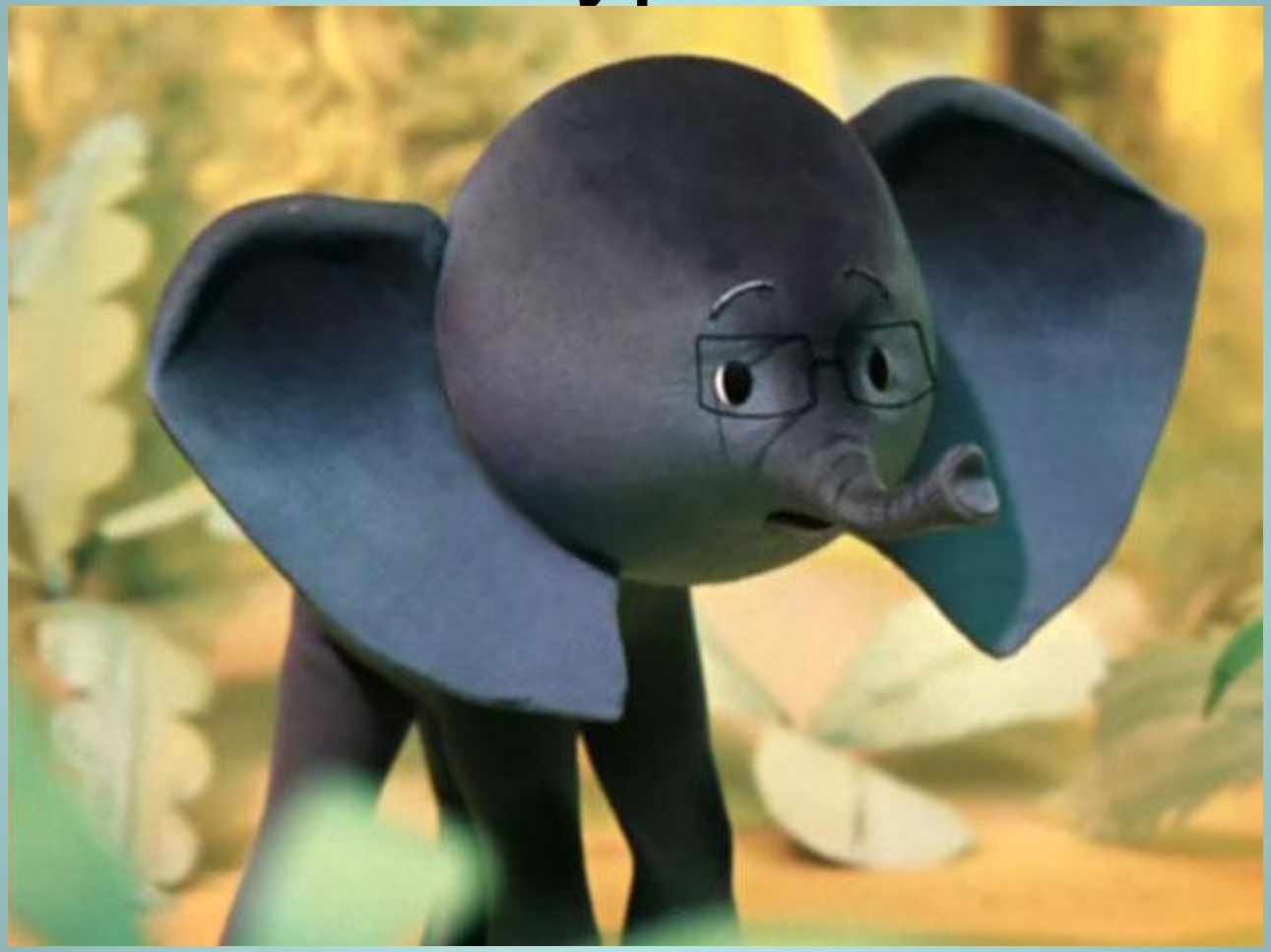

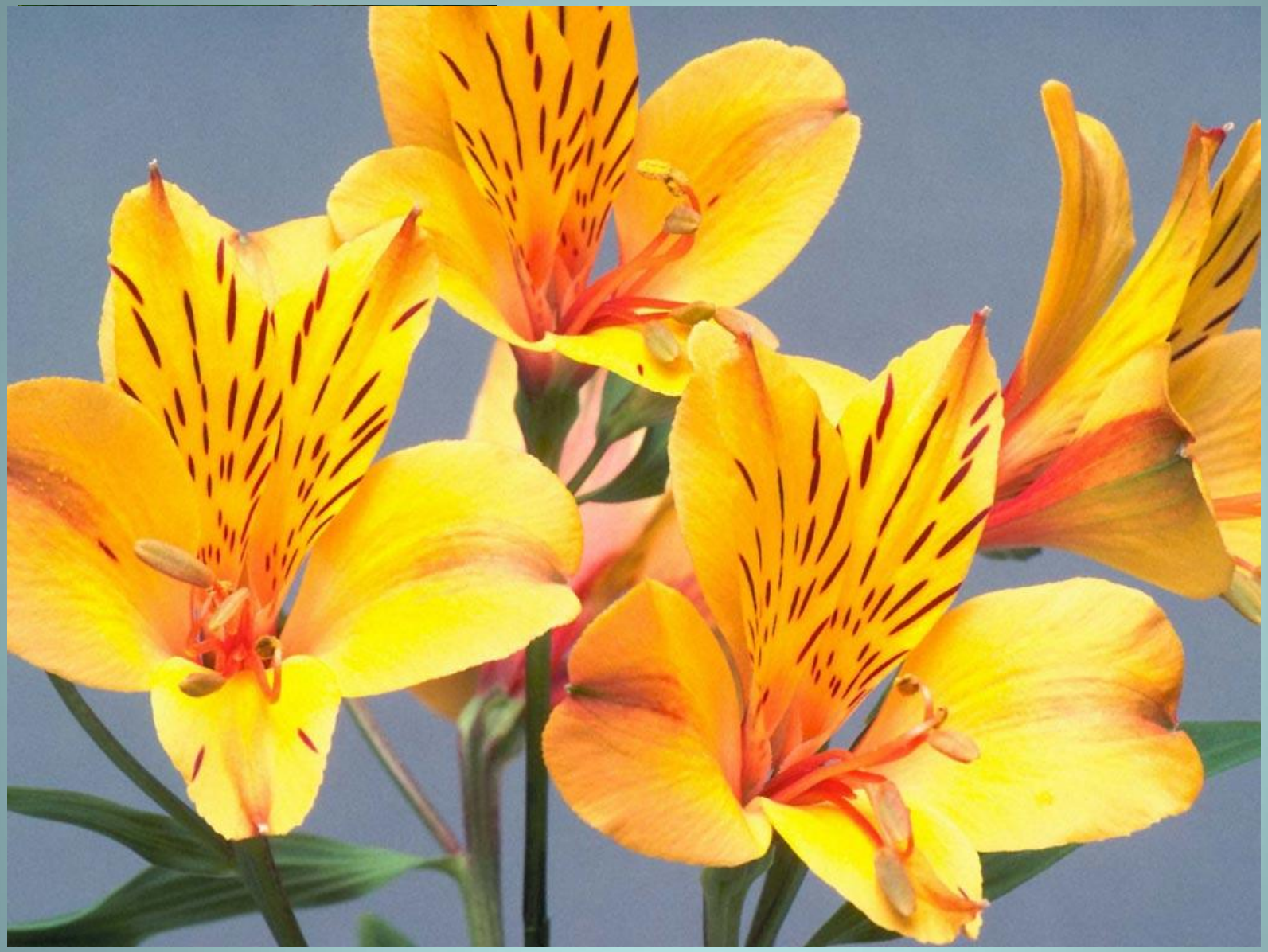

7

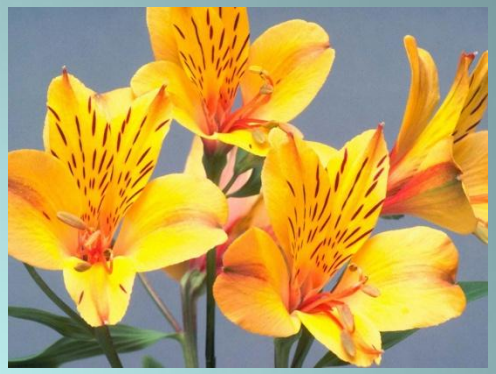

1

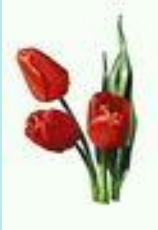

4

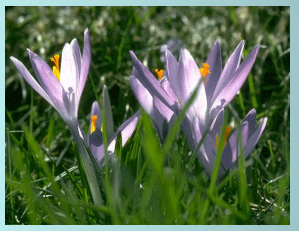

2

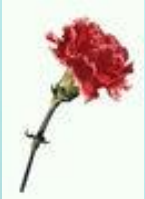

5

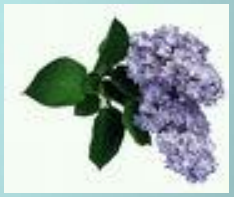

3

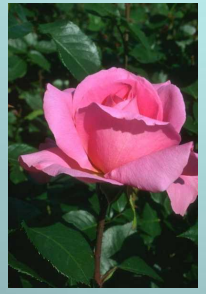

6

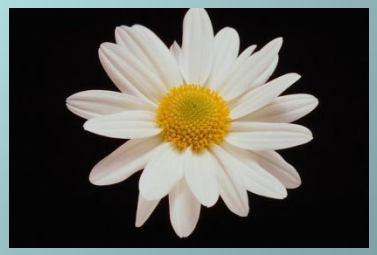

4 урок

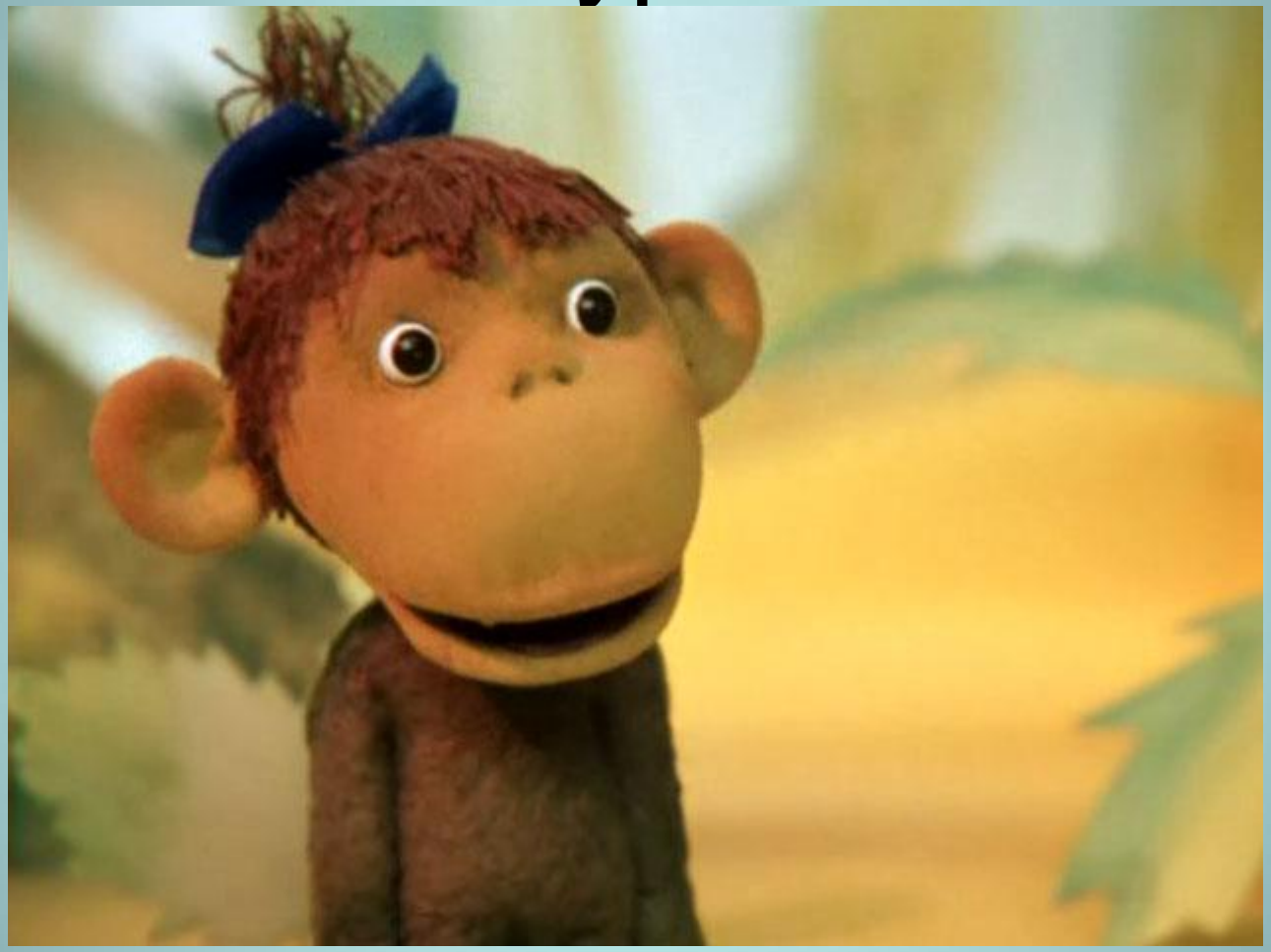

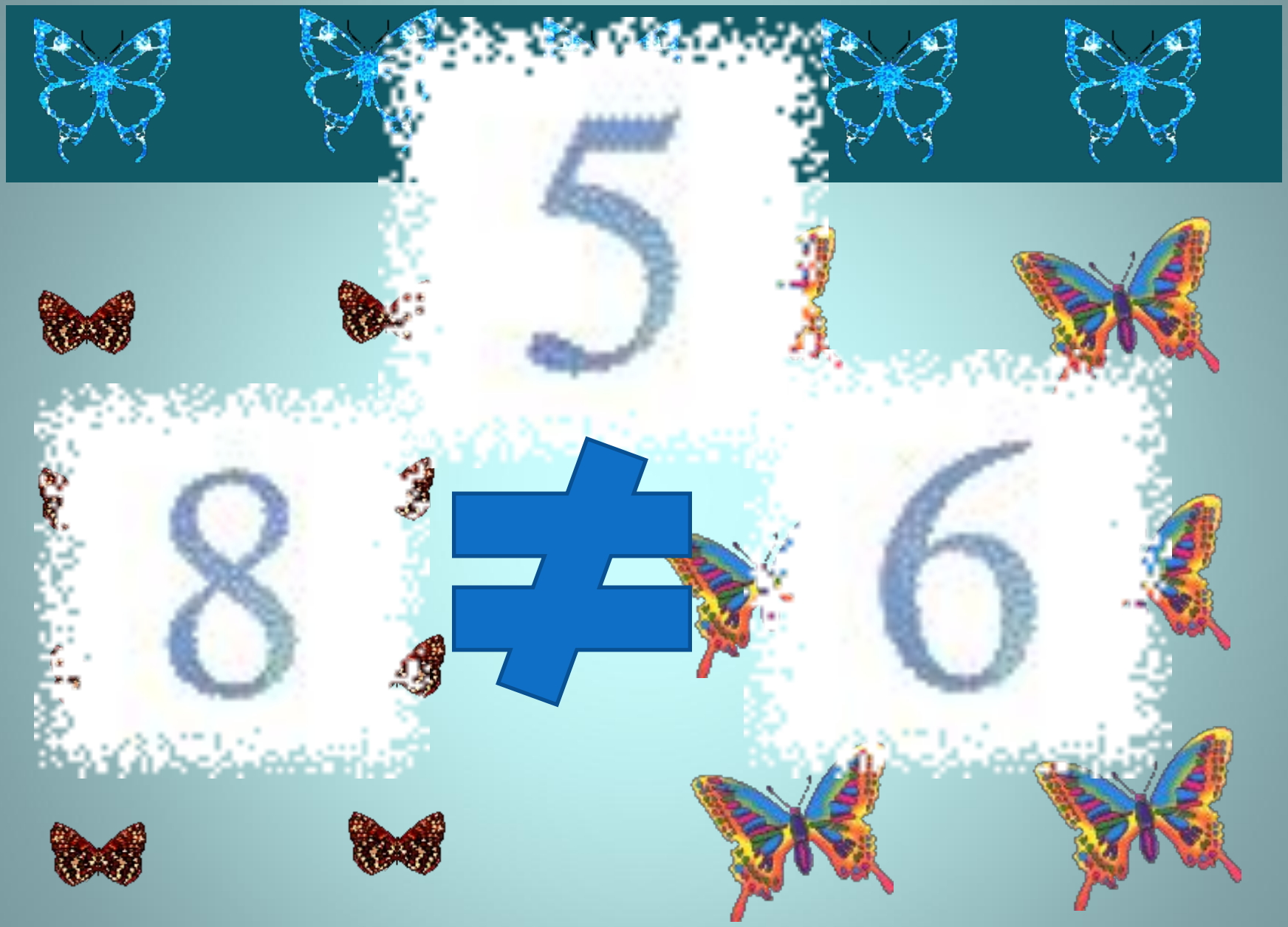
5
8
≠
6

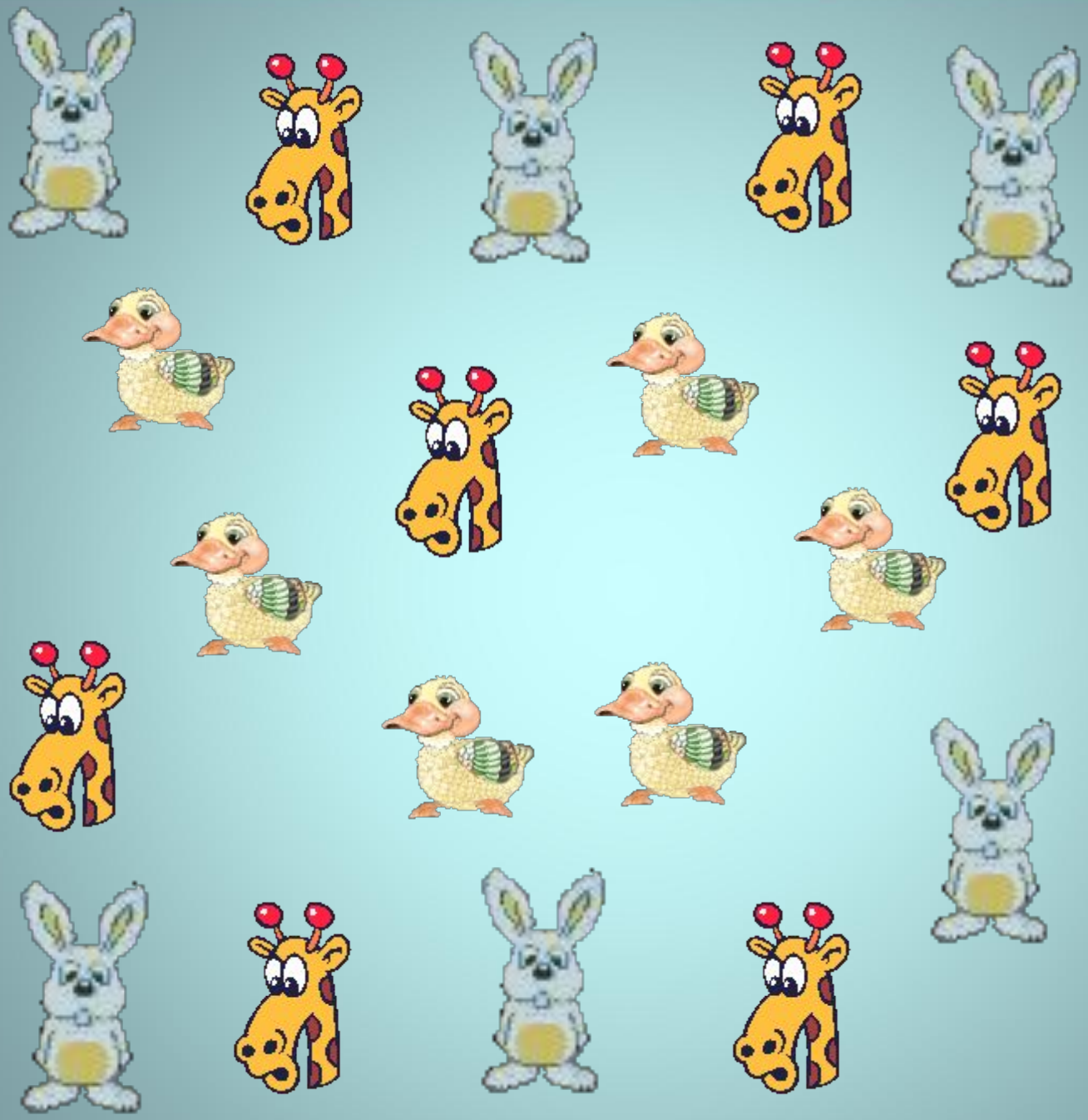

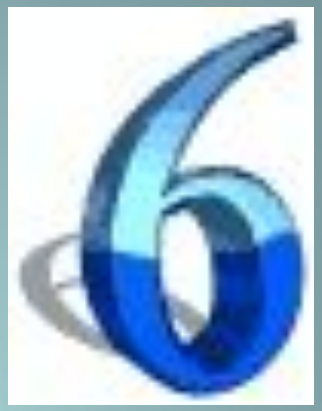

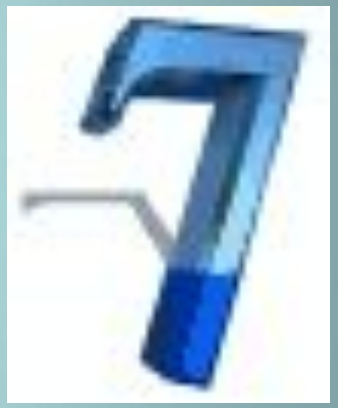

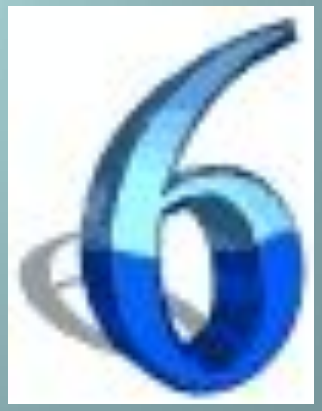

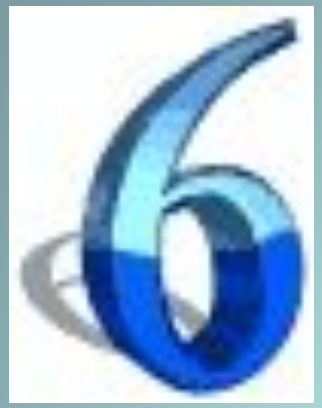

<

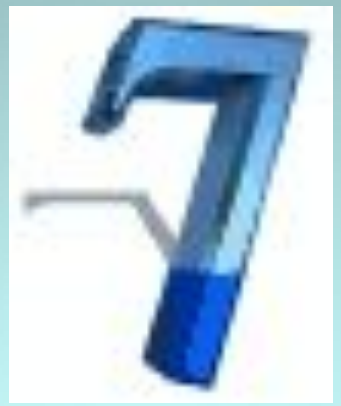

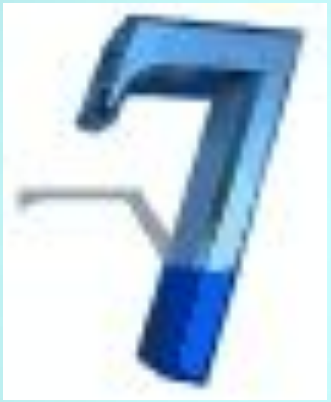

>

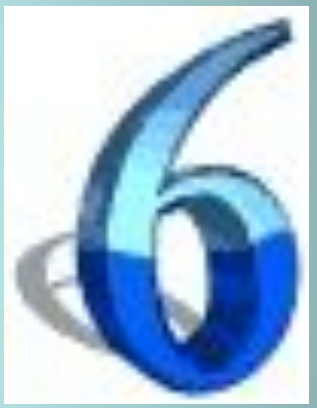

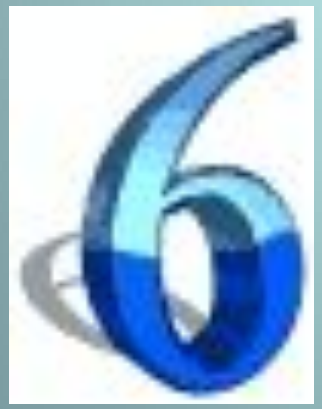

=

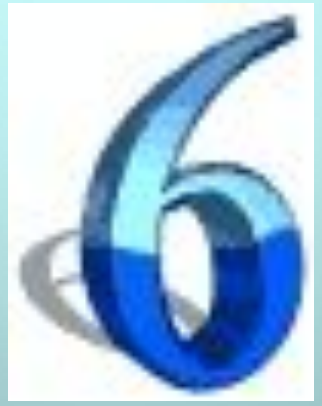

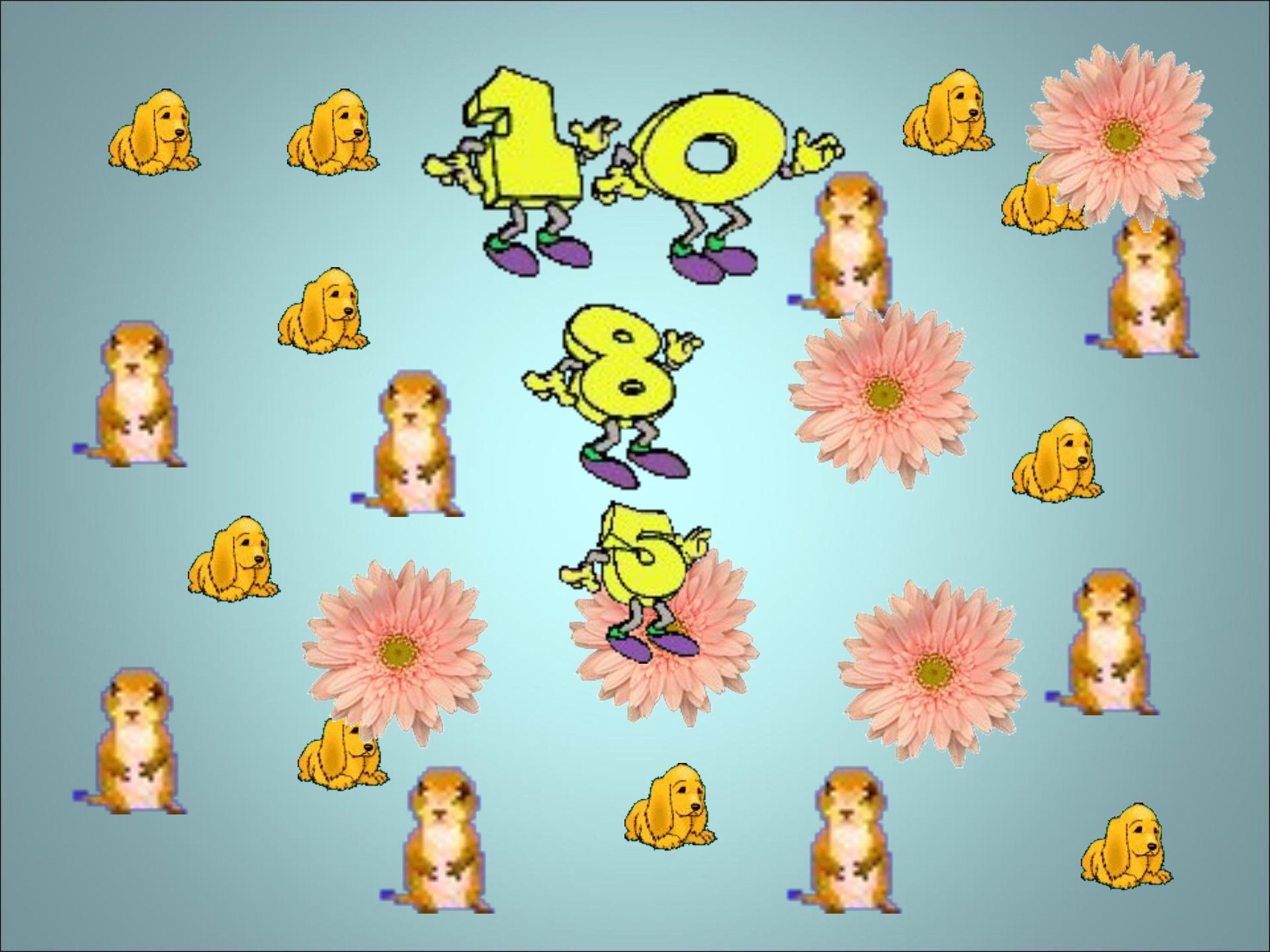
10
8
5

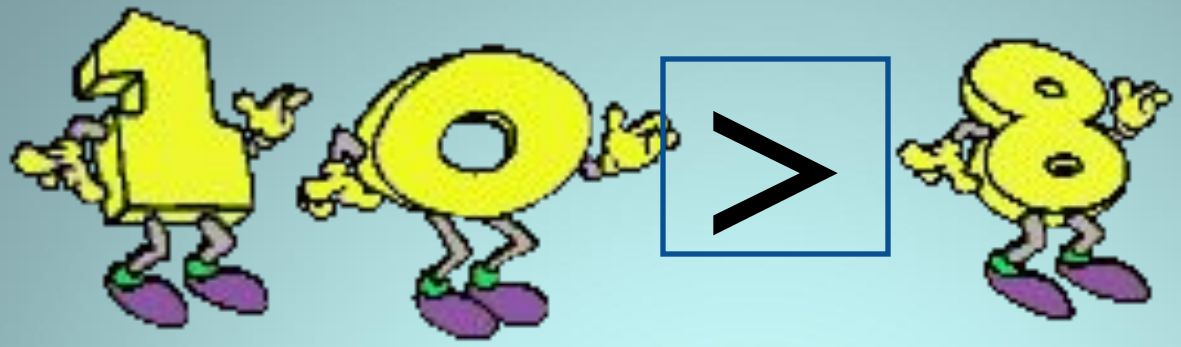
10 > 8

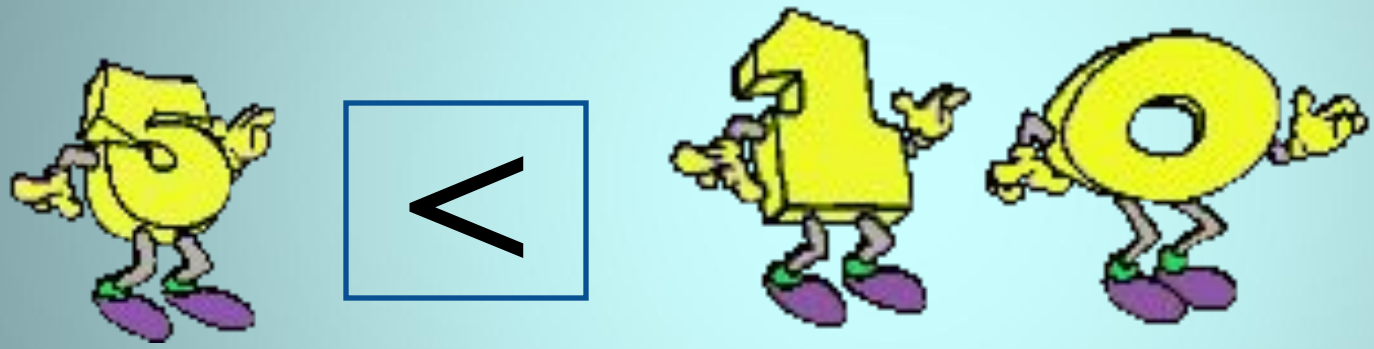
5 < 10

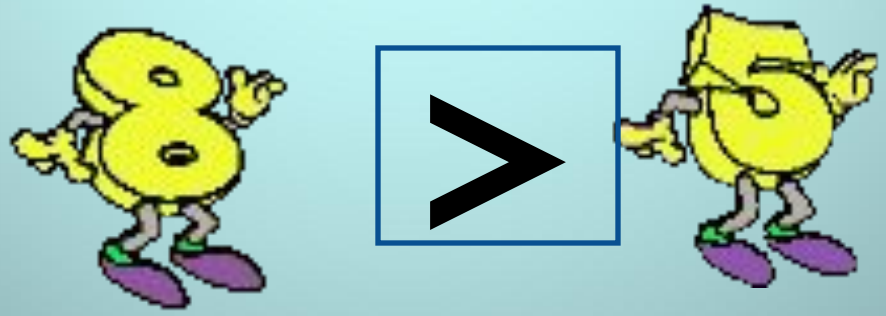
8 > 5

10

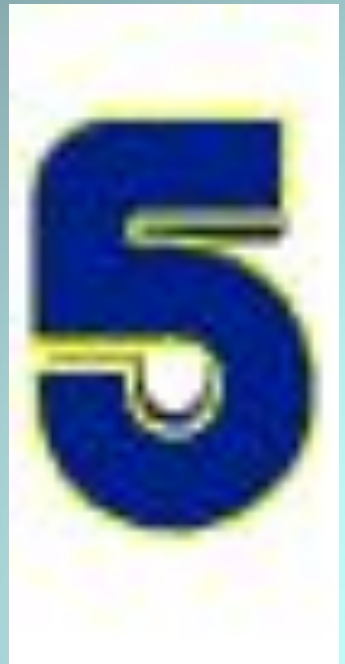

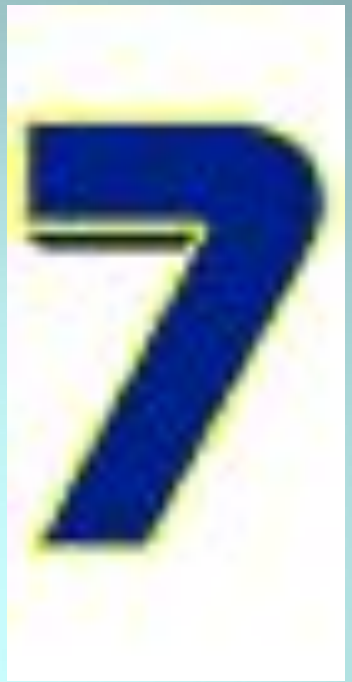

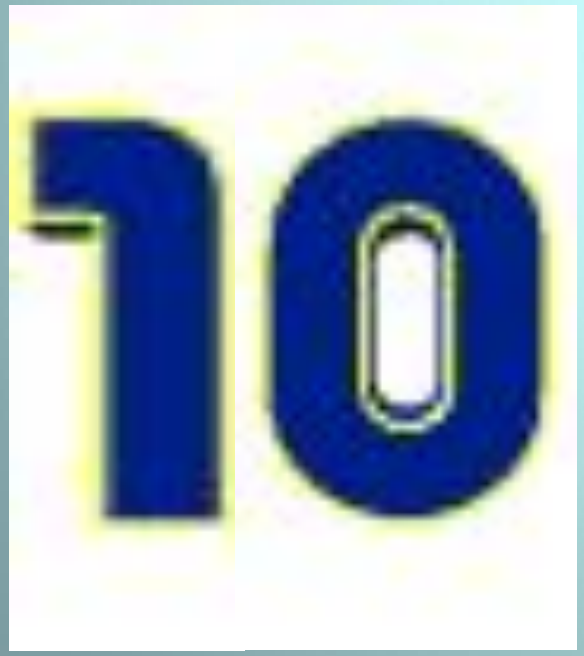

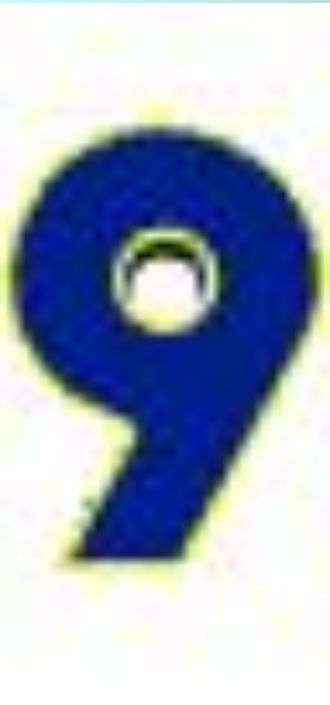

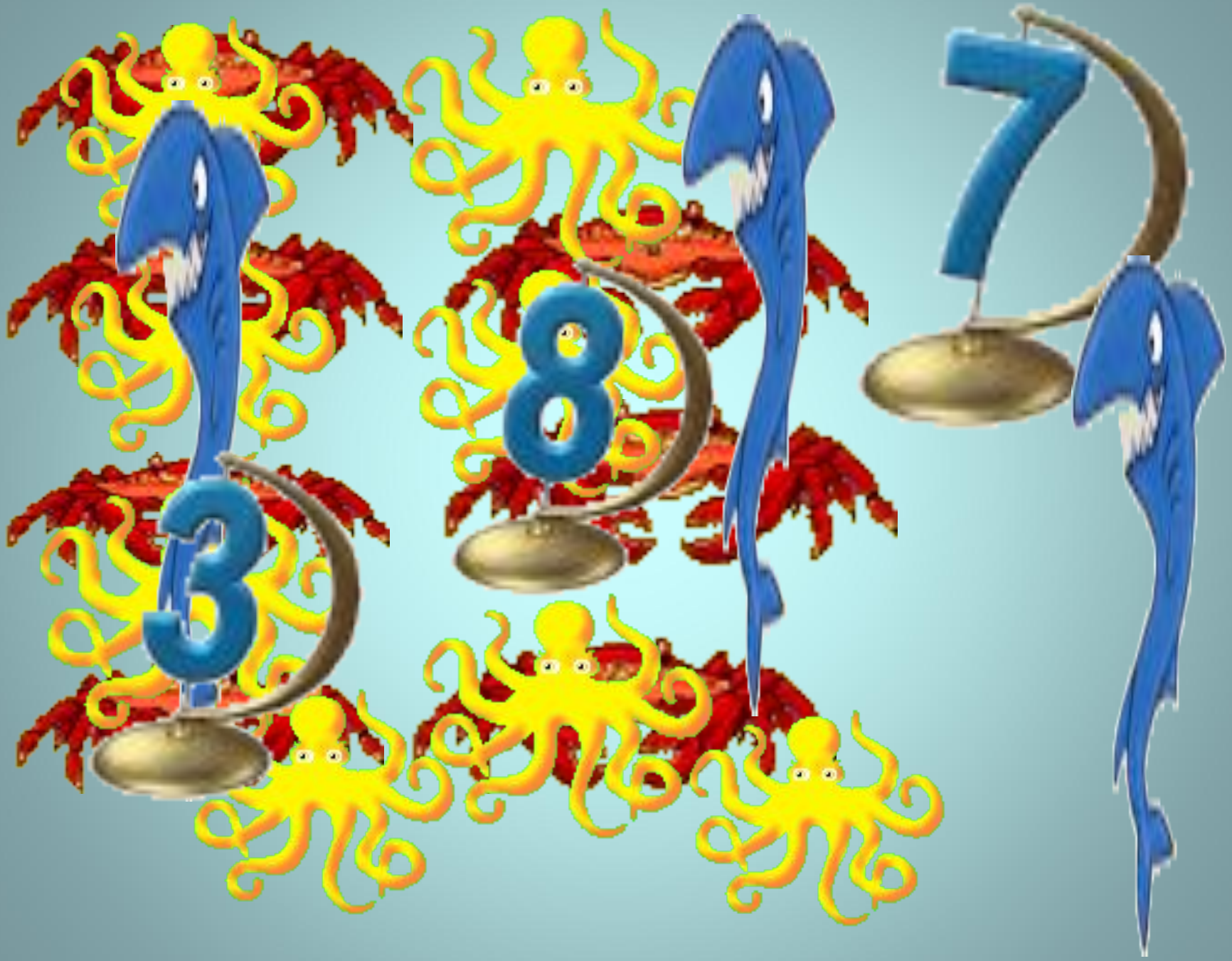
3
8
7

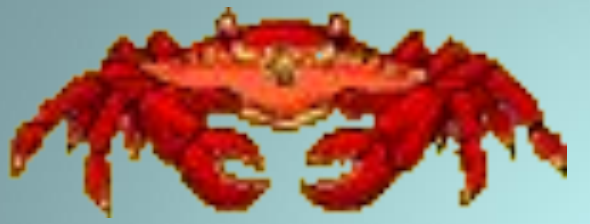

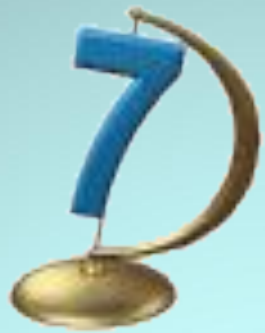
7

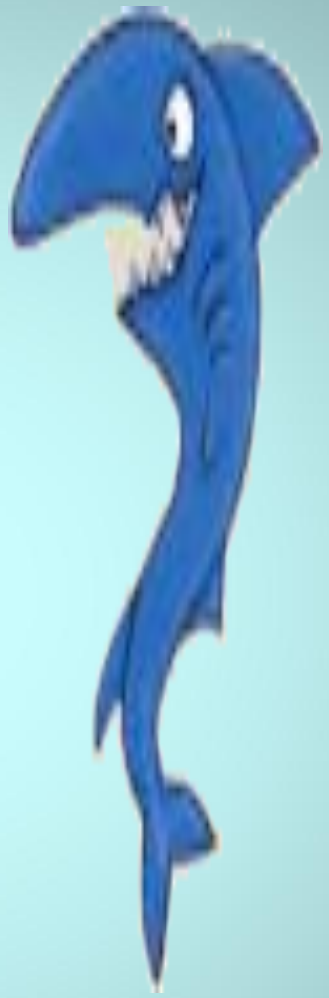

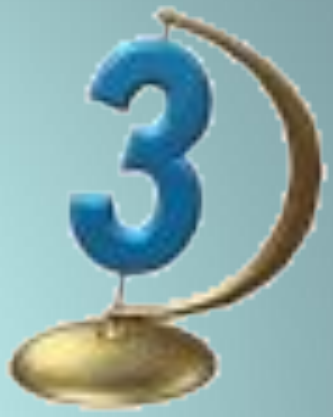
3

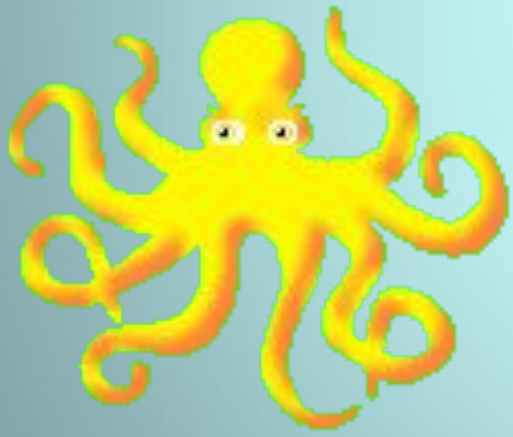

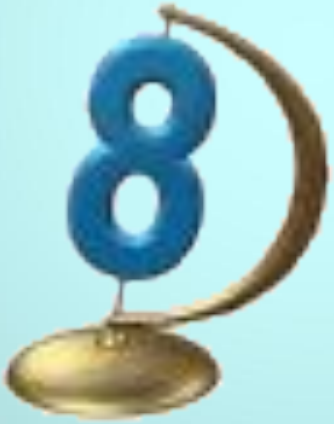
8

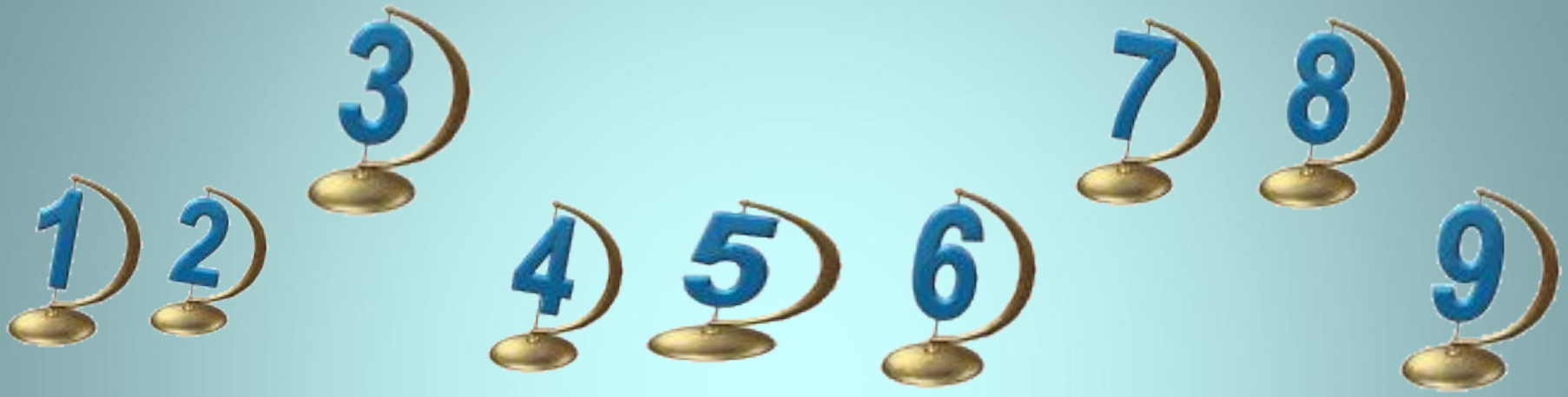
1
2
3
4
5
6
7
8
9