Путешествие в страну «Математика»

ИТОГОВОЕ ЗАНЯТИЕ

ОО «Познавательное развитие»

ПОДГОТОВИТЕЛЬНАЯ К ШКОЛЕ ГРУППА «СОЛНЫШКО»

Карта страны «МАТЕМАТИКА»

Остров «Сравнений»

Остров «Подумай»

Остров «Цифр»

Остров «Сообрази»

Остров «Задач»

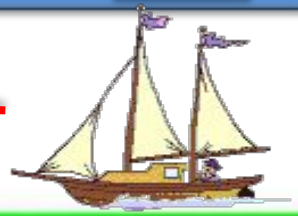

Составь задачу

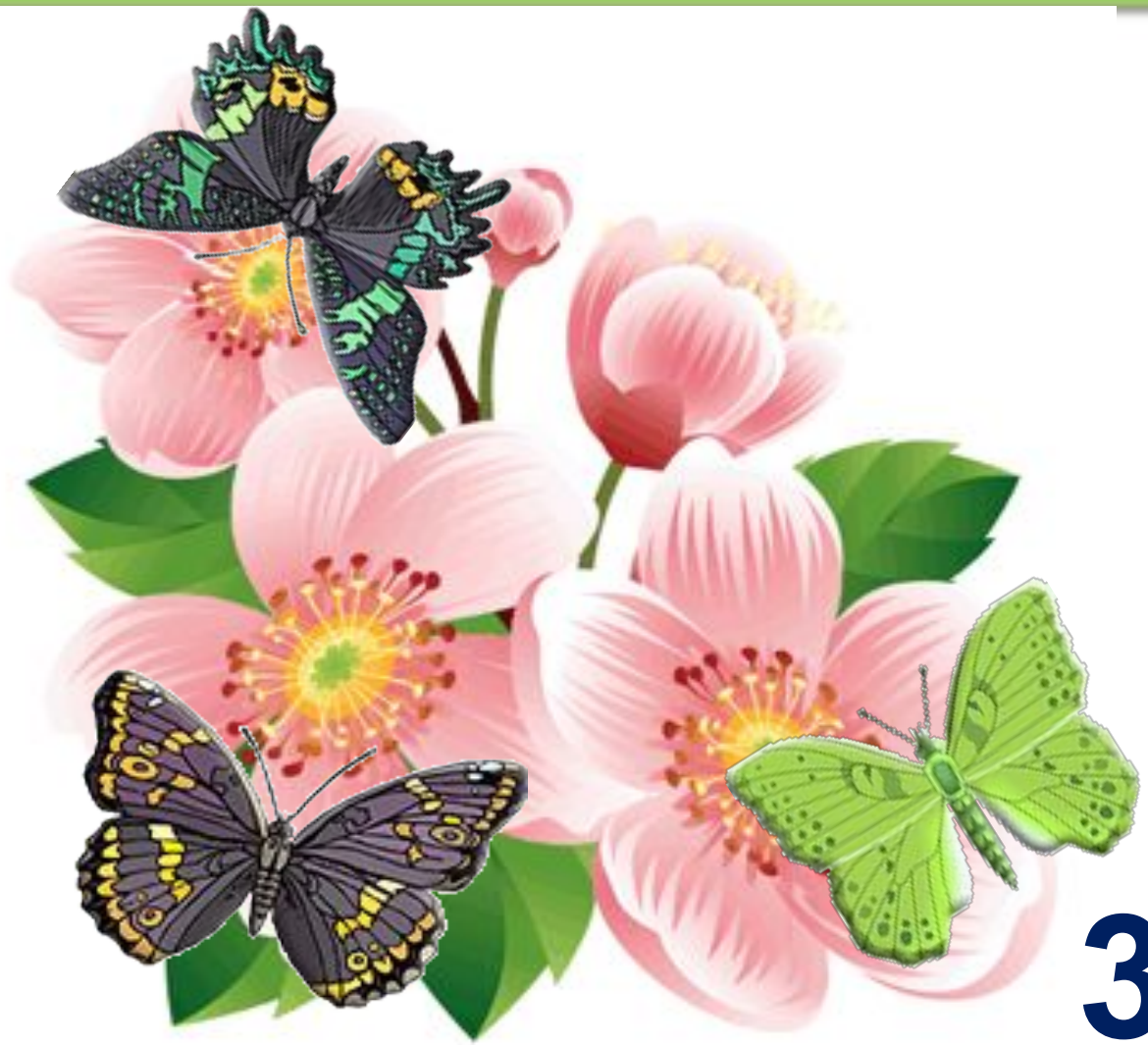

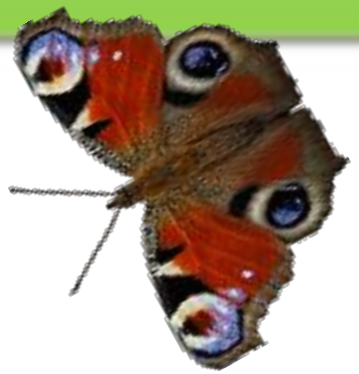

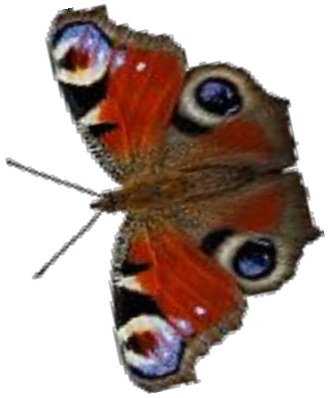

3 + 2 = 5

Найди недостающие кораблики

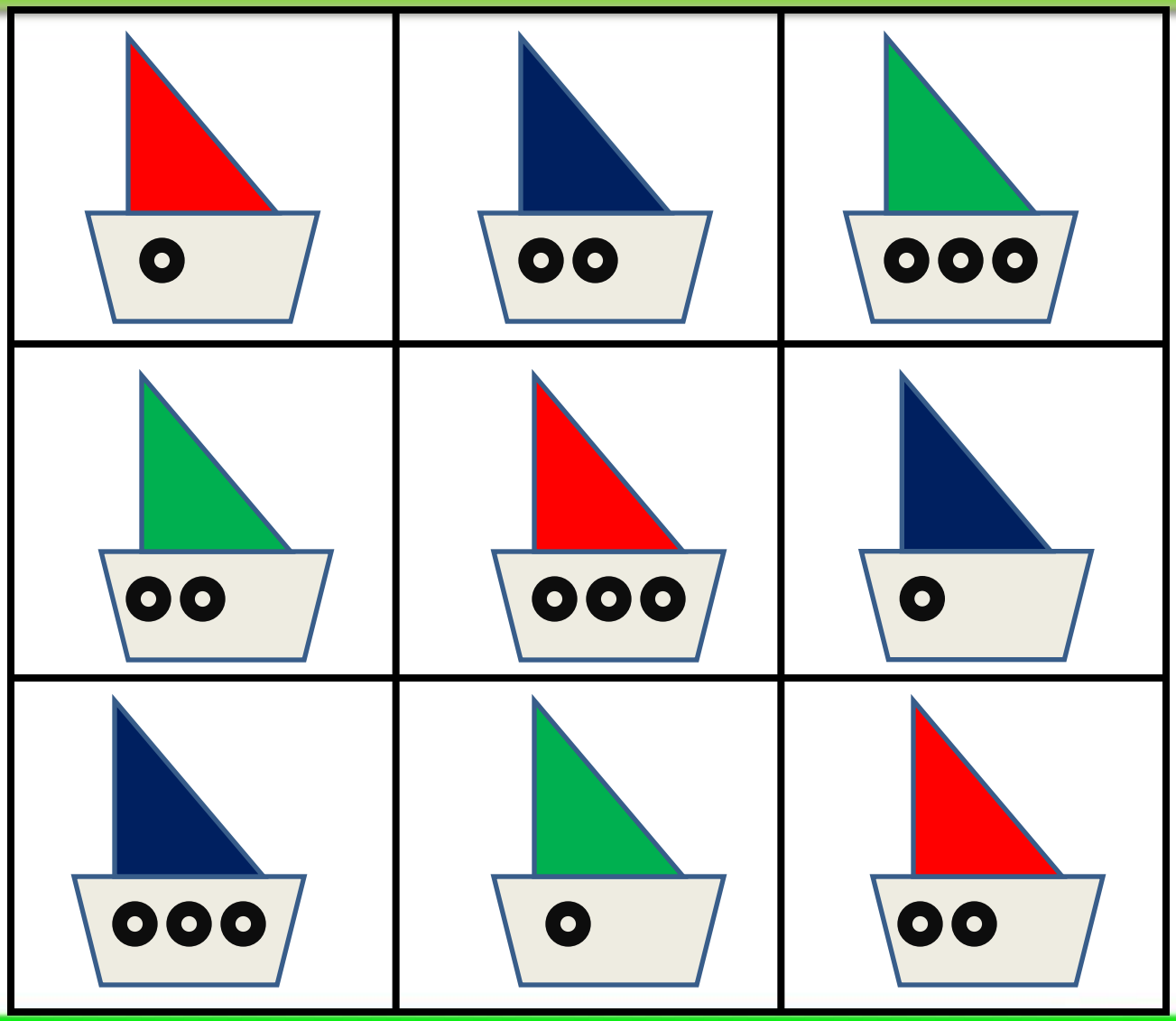

Найди правильный ответ

3	+	2	=	3
4	-	1	=	9
7	+	2	=	7
10	-	3	=	5

Какой шарф бабушка начала вязать раньше ?

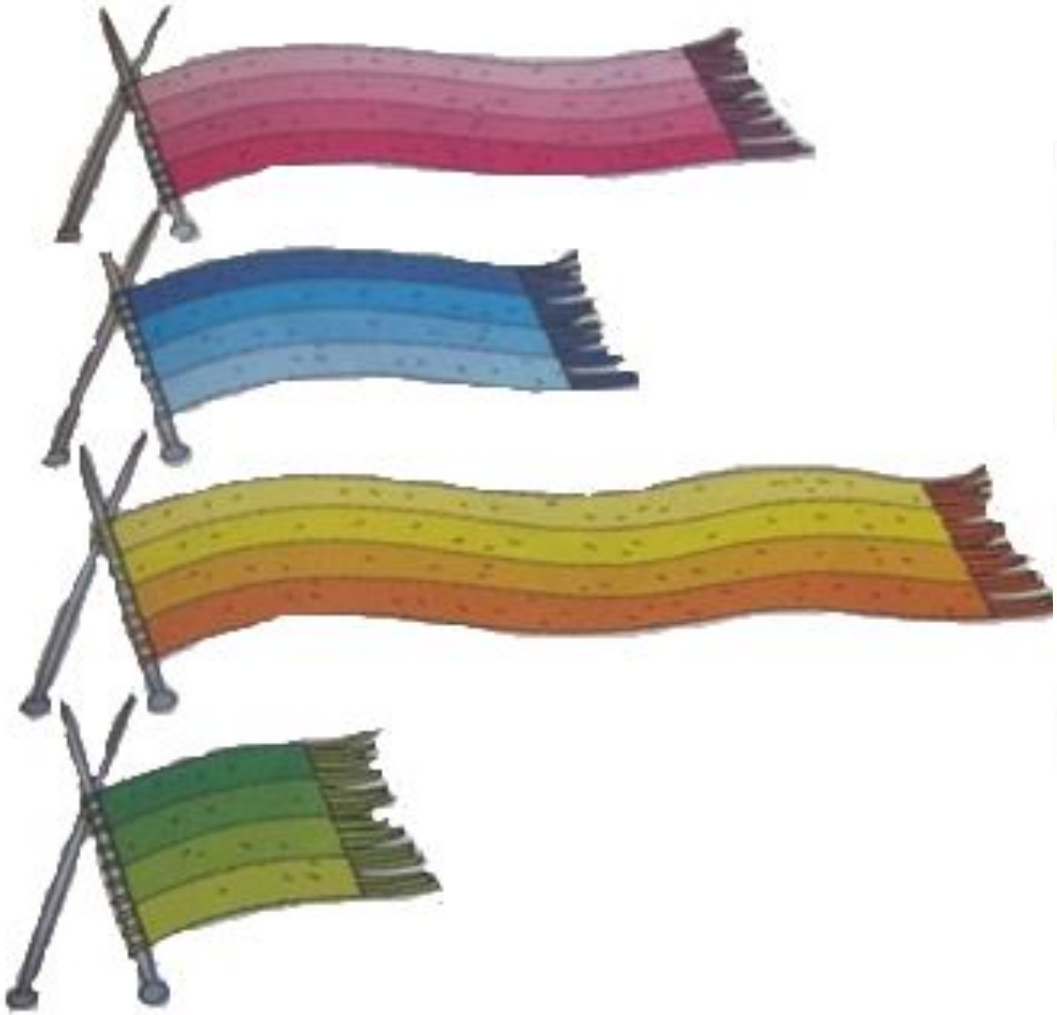

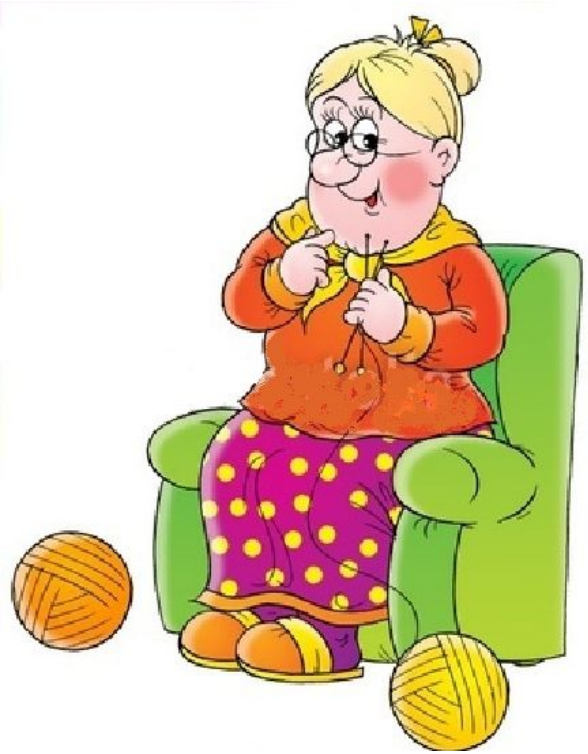

Состав числа 8

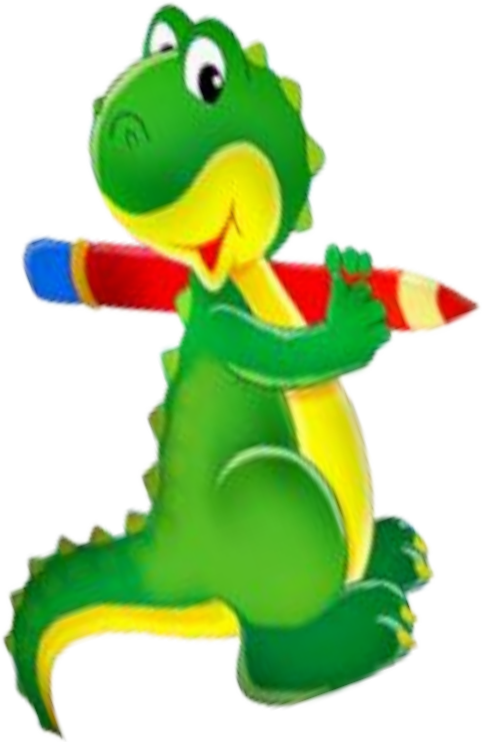

4	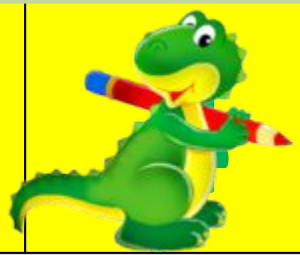
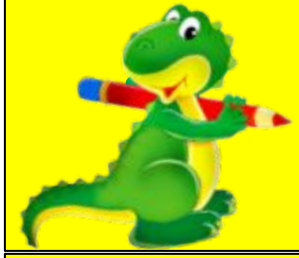	6
7	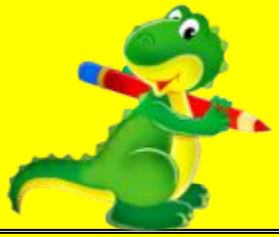
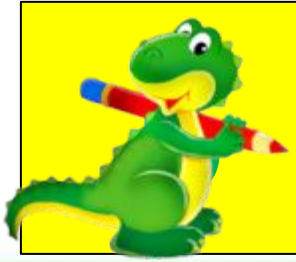	3

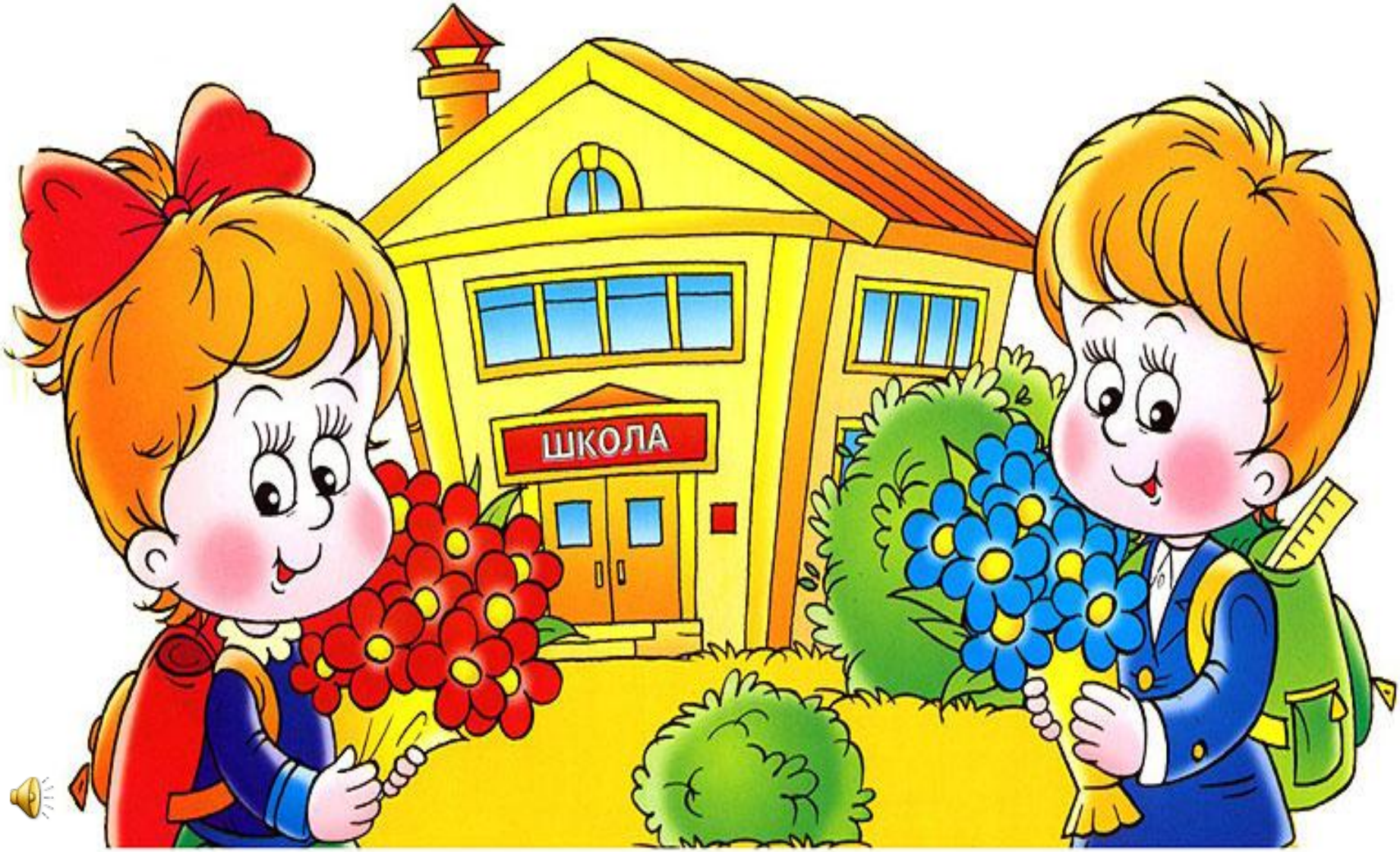
ШКОЛА