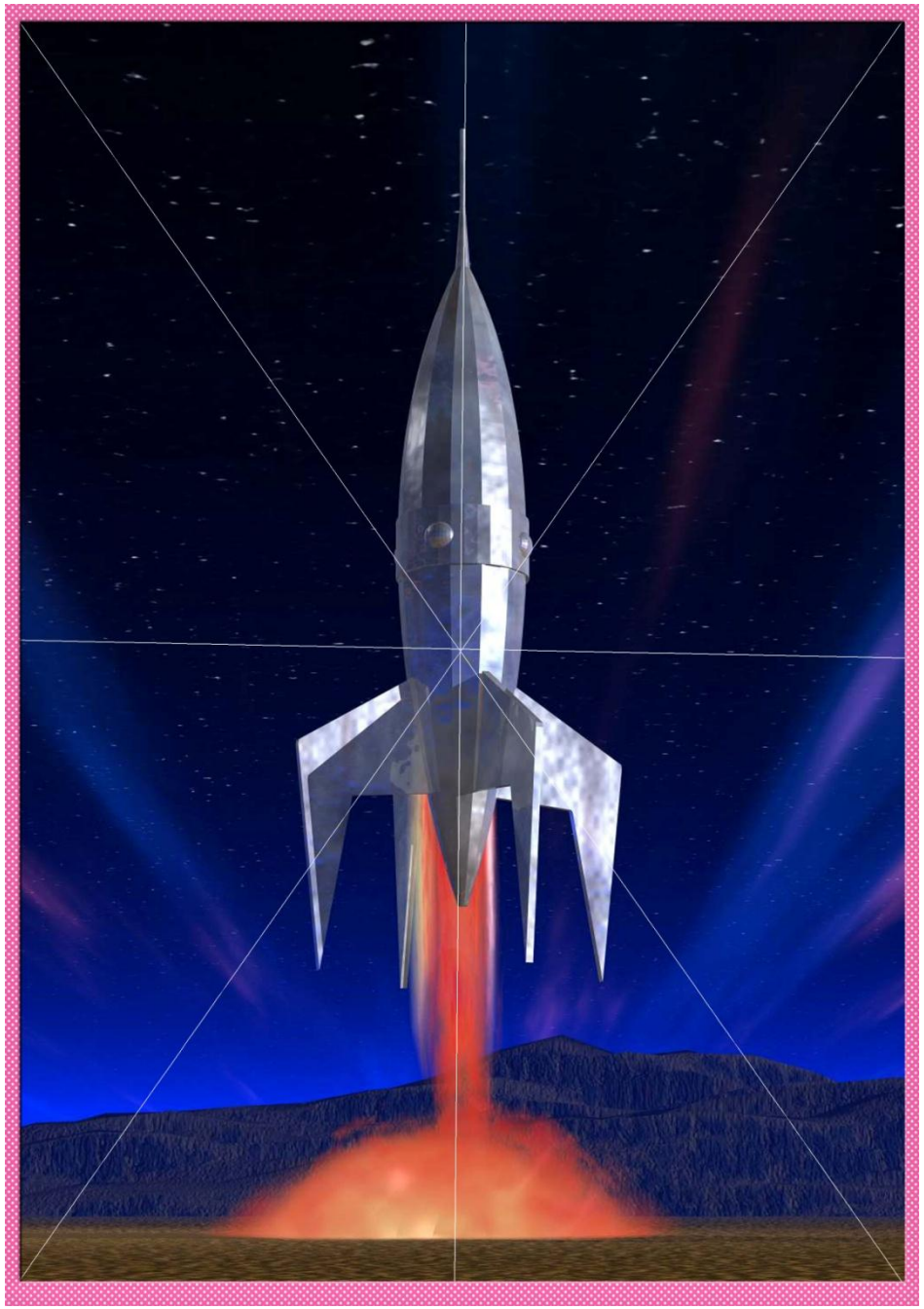

_____ + _____ = ?

_____ - _____ = ?

□ + □ = □

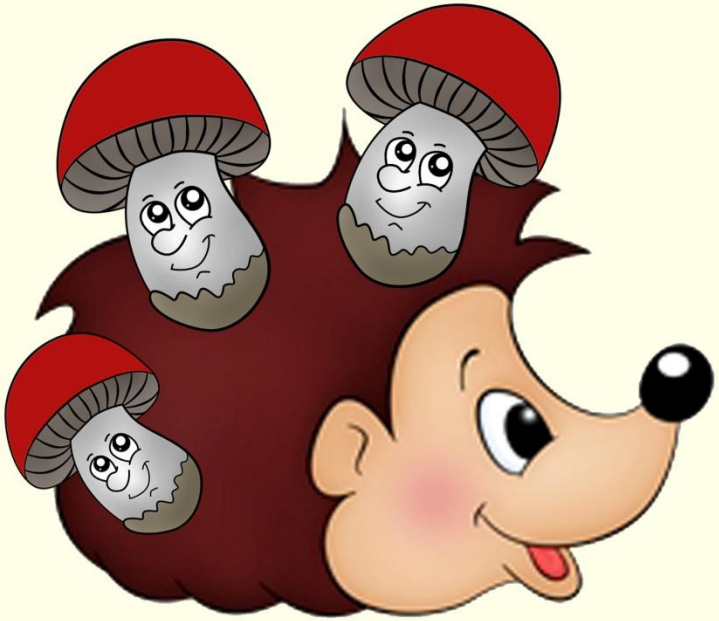

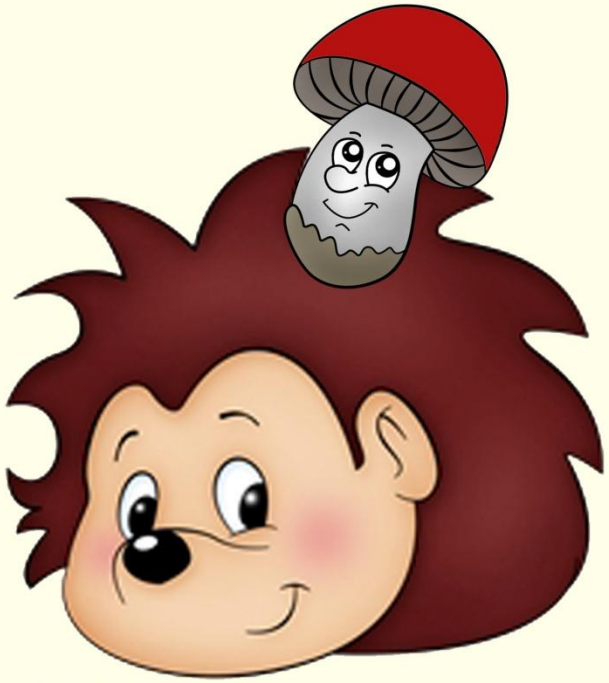

□ + □ = □

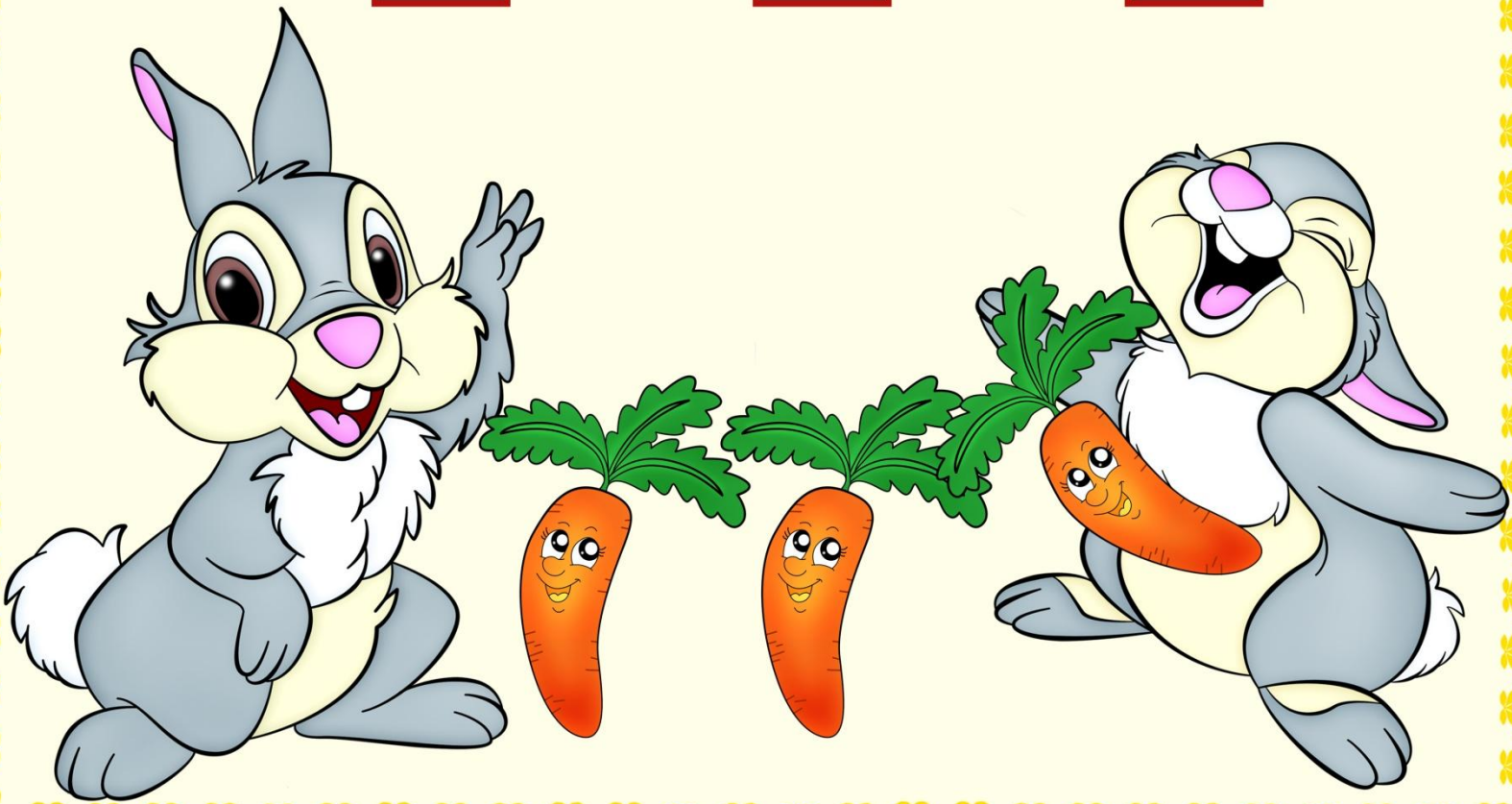

$$2 + 3 =$$

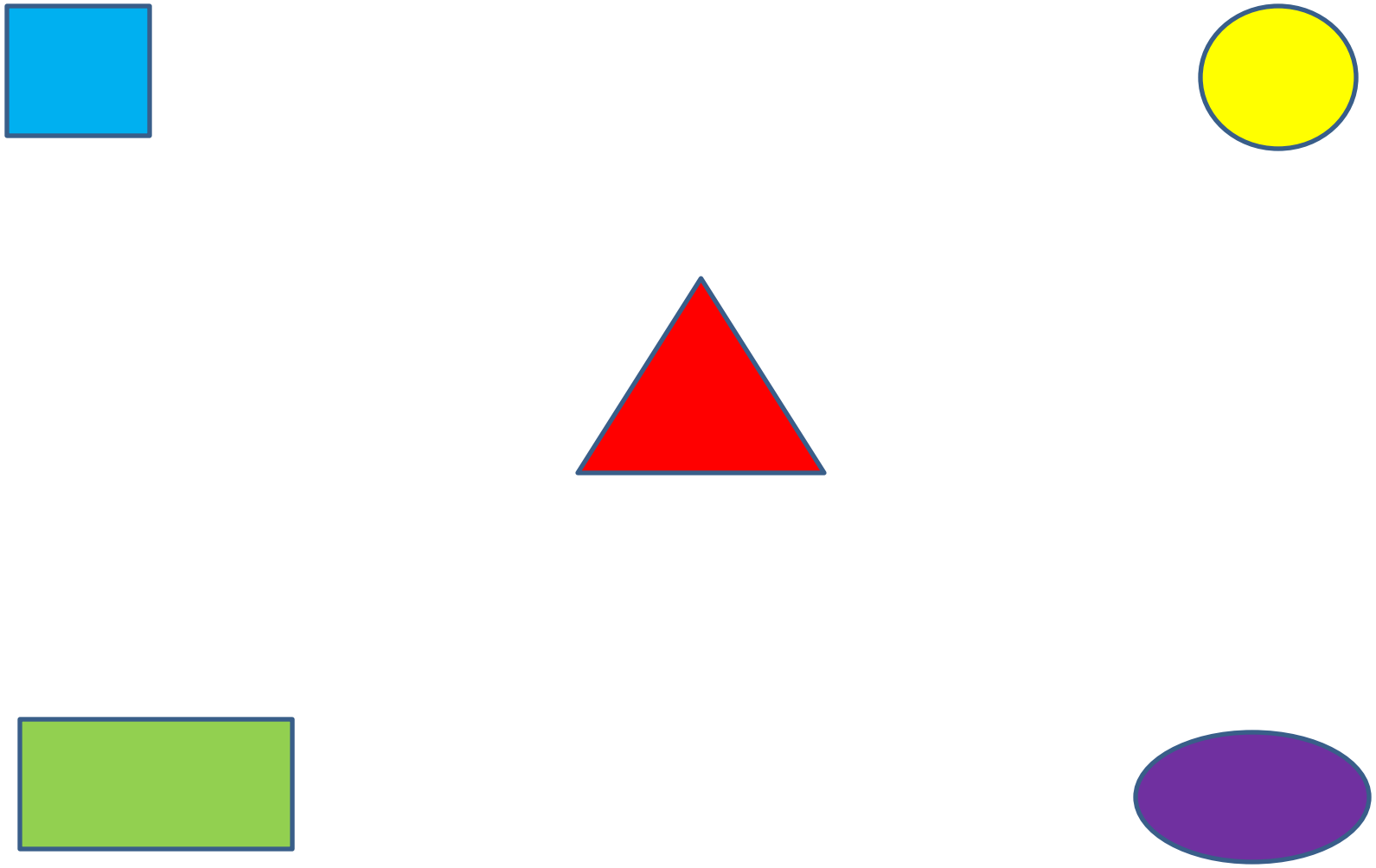

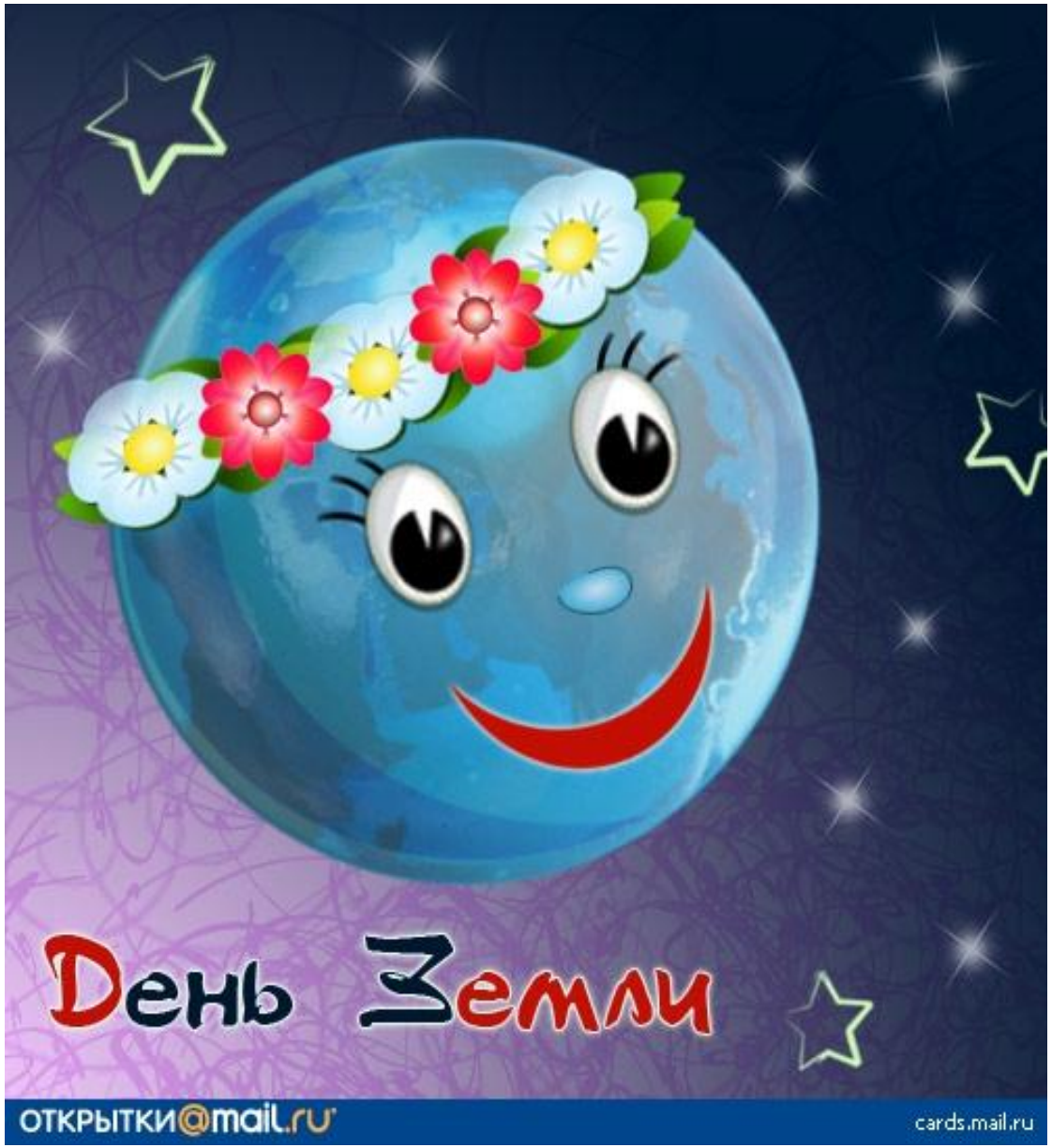

$$4 - 2 =$$

День Земли
открытки@mail.ru
cards.mail.ru