Актаныш районы Байсар балалар бакчасы.

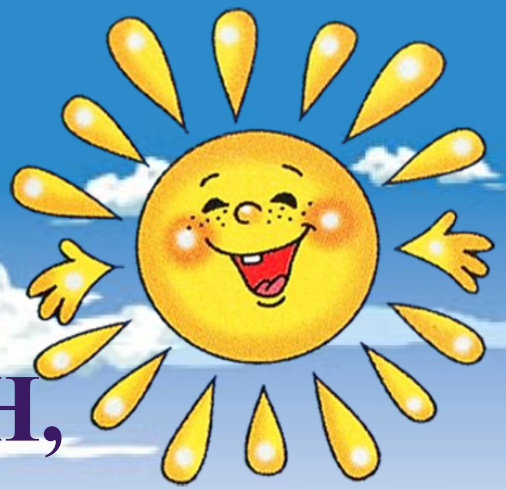

# ЗУРЛАР ТӨРКЕМЕ ӨЧЕН, МАТЕМАТИКА БУЕНЧА ДИДАКТИК УЕННАР.

Тәрбияче: Кашапова Г.Р...

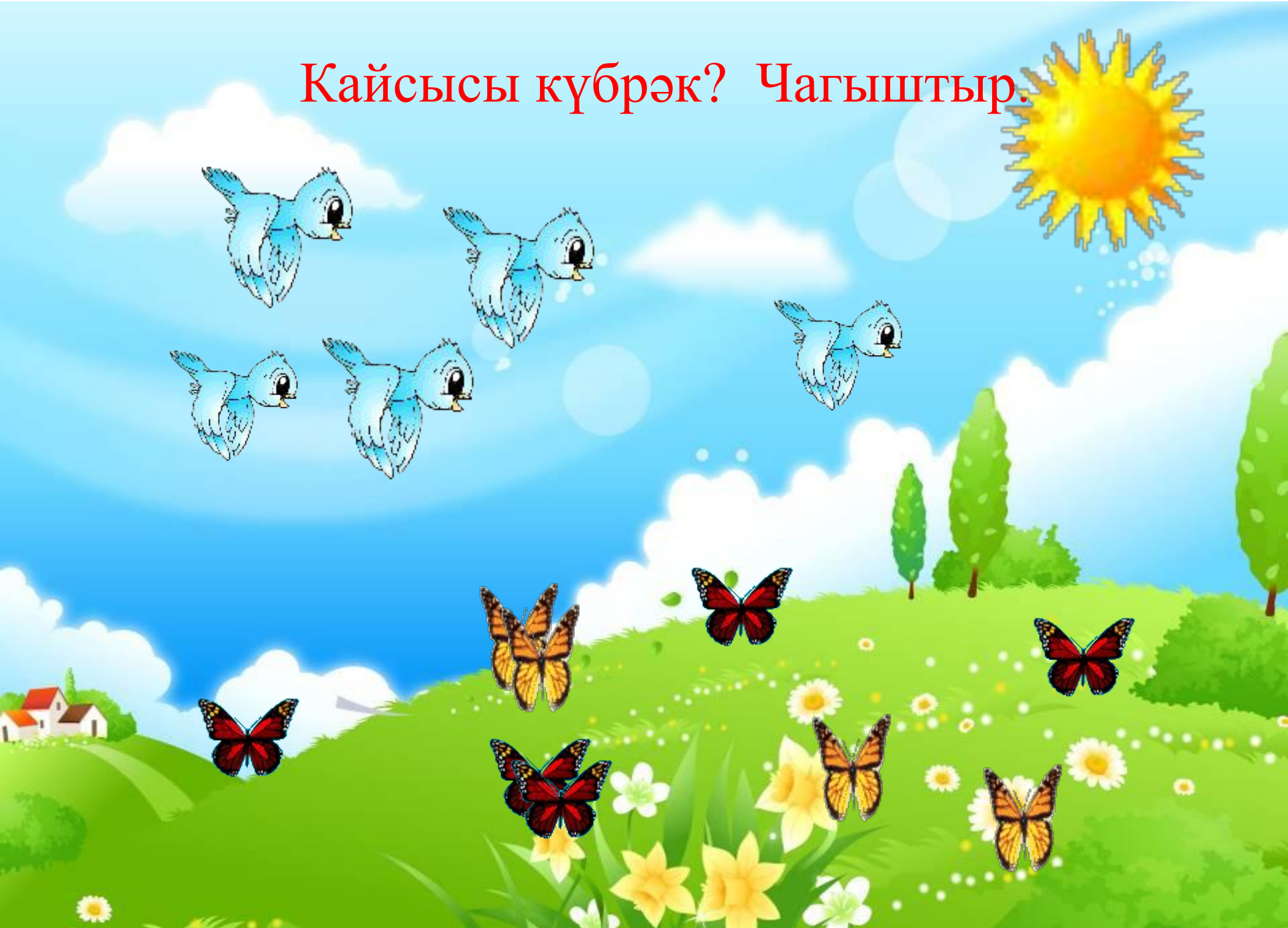

Кайсысы күбрәк? Чагыштыр.

# Геометрик фигураларны эзләп тап!

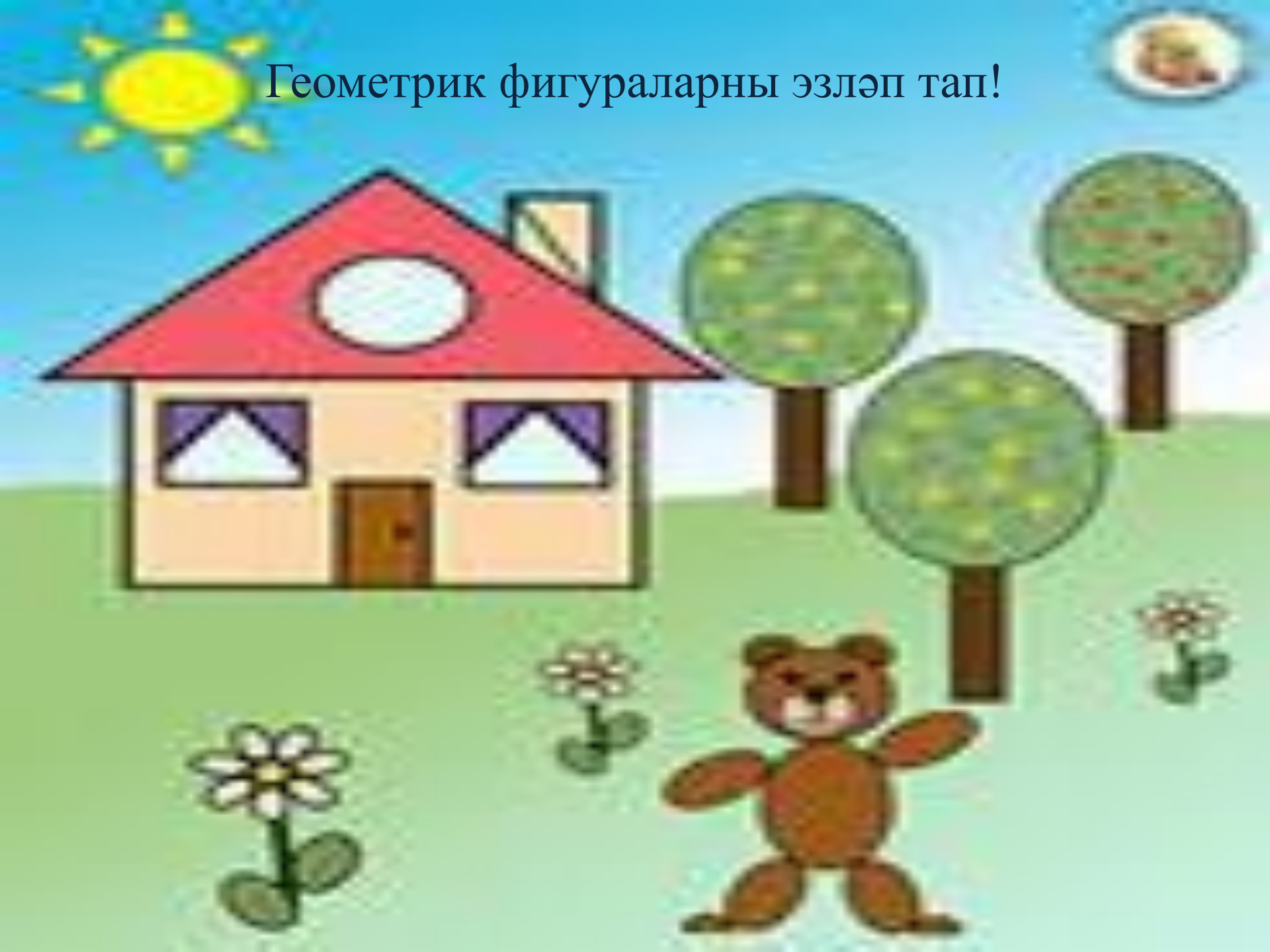

# Ничә күбәләк оча?

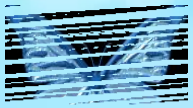

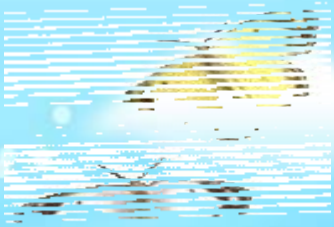

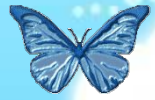

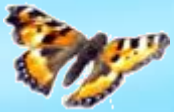

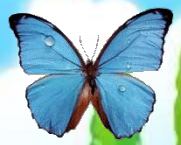

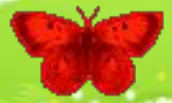

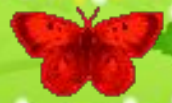

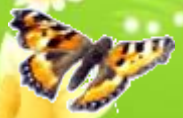

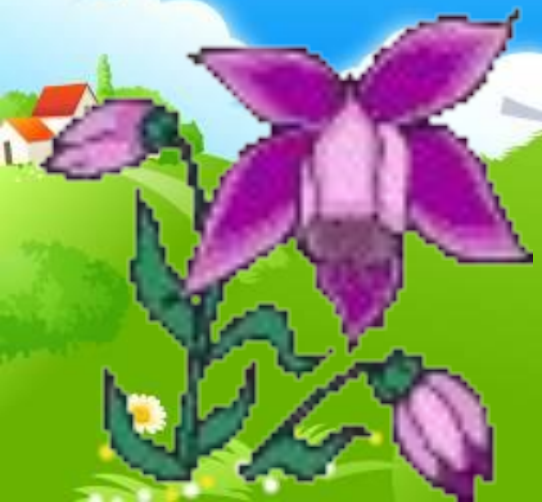

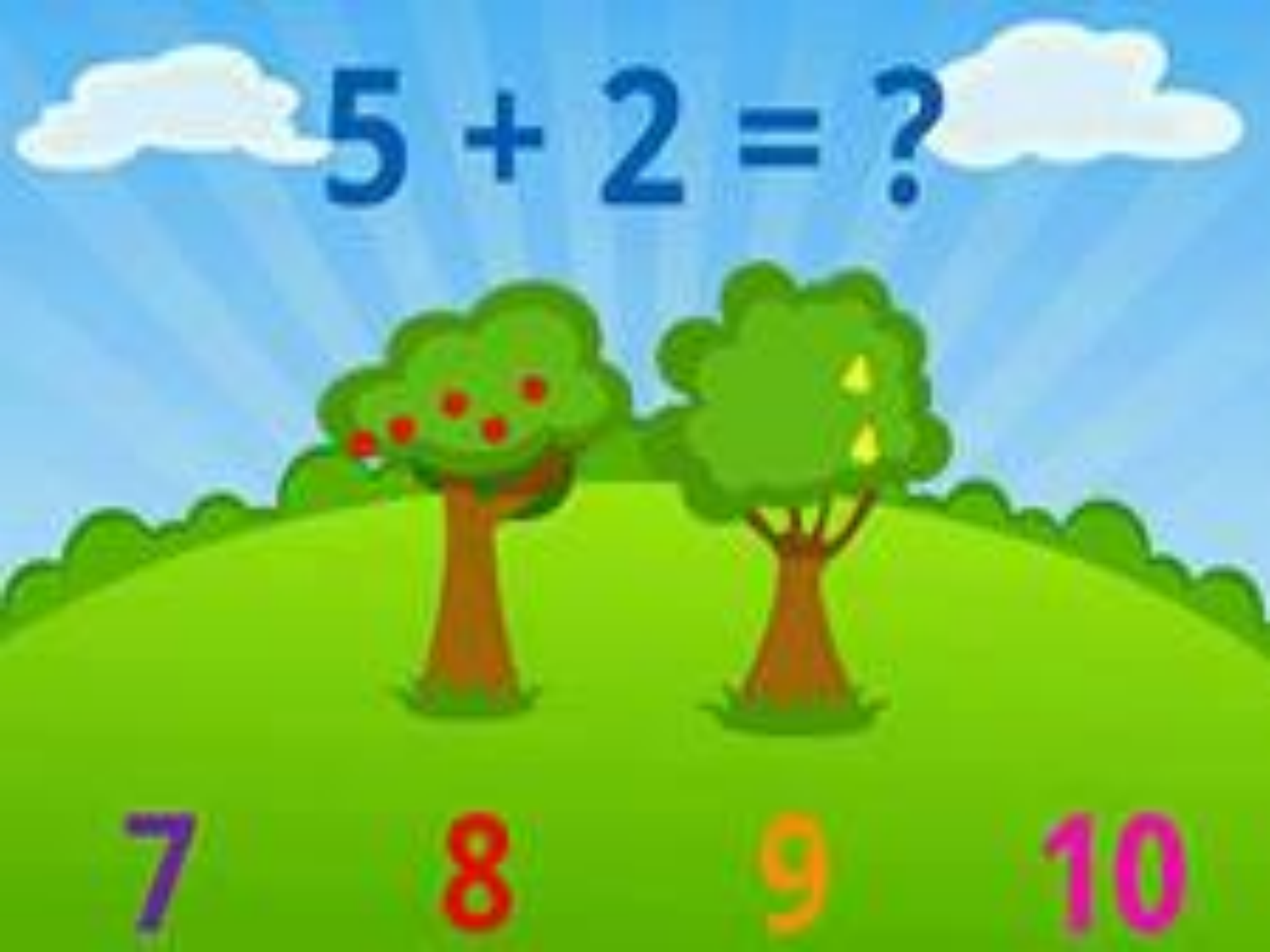
5 + 2 = ?
7
8
9
10

blog.pzl.pl

# Ничә гөмбә калды?

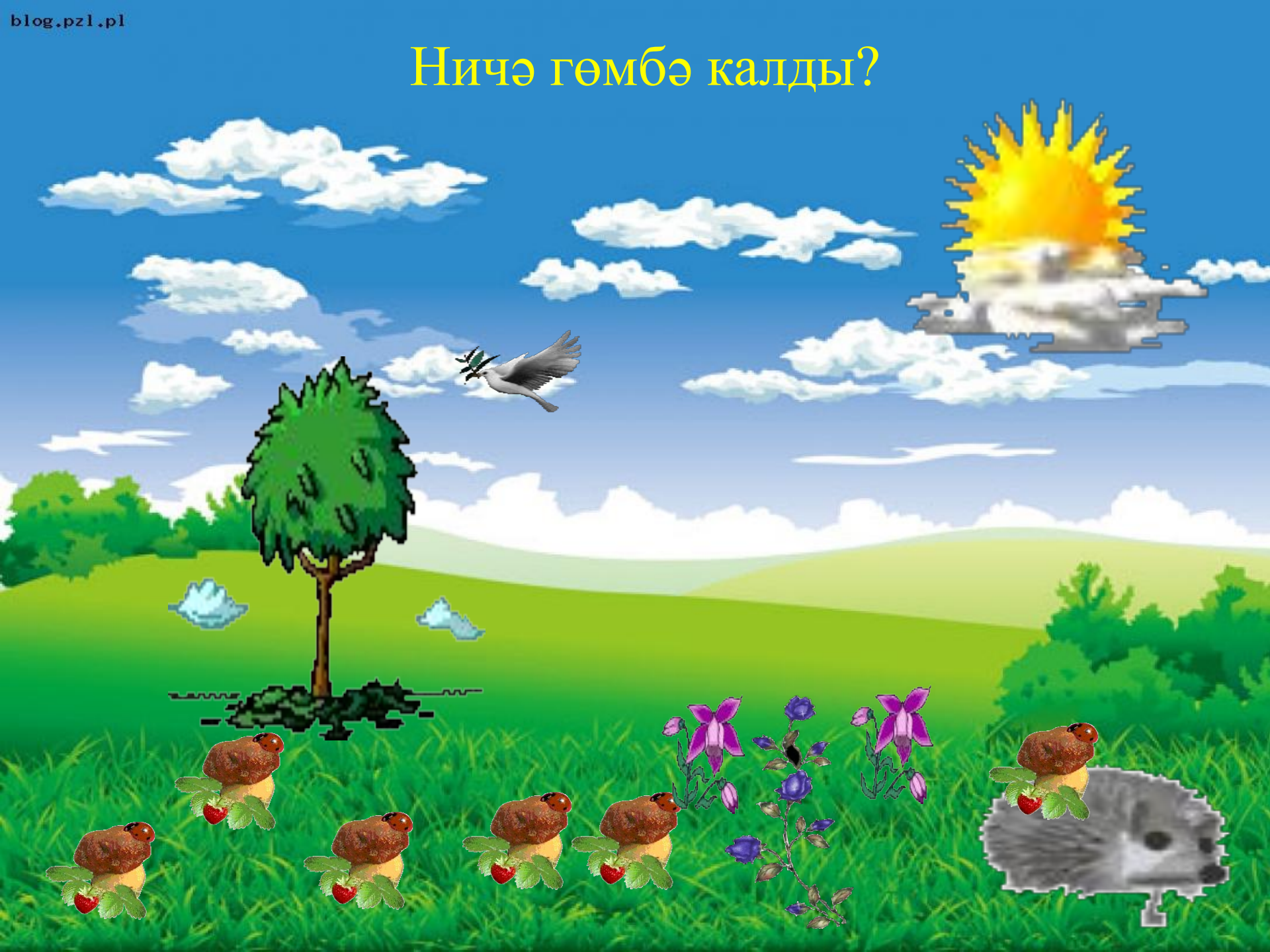

# ЧЕБУРАШКАГА ШАРЛАРНЫ САНАРГА БУЛЫШ!

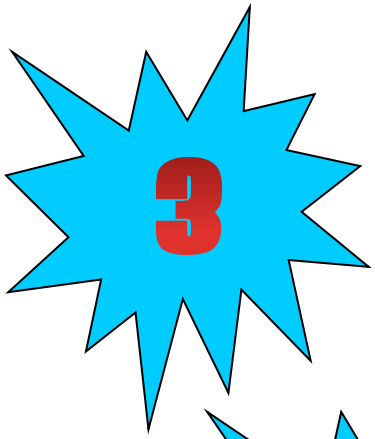


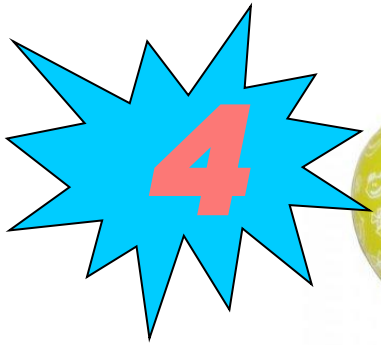


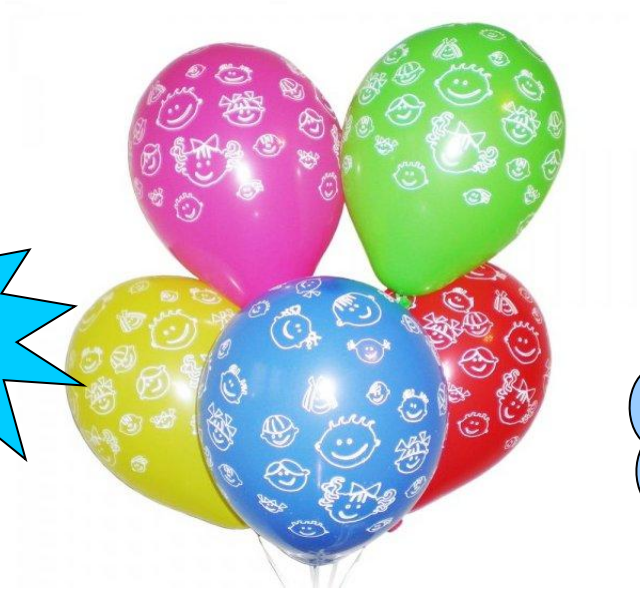

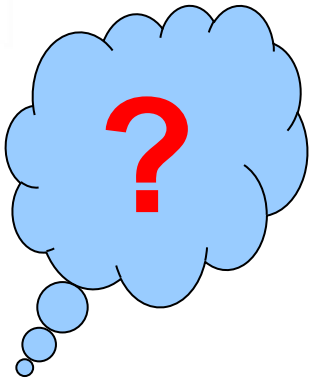


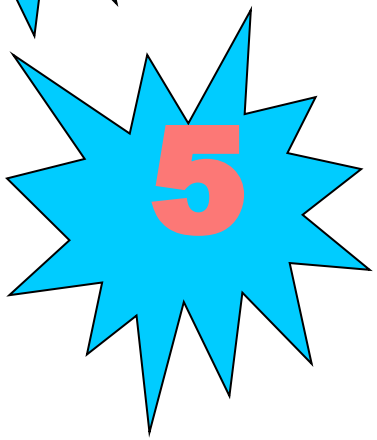


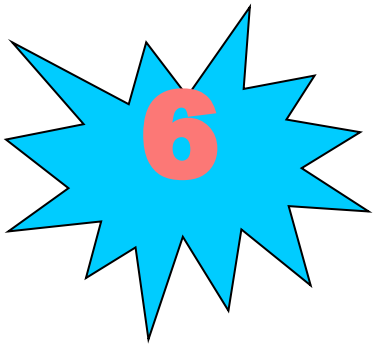


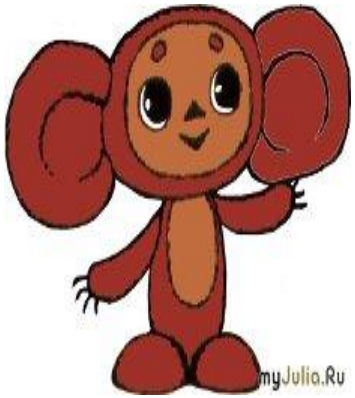

# ДӨРЕС ҖАВАПНЫ ТАП!

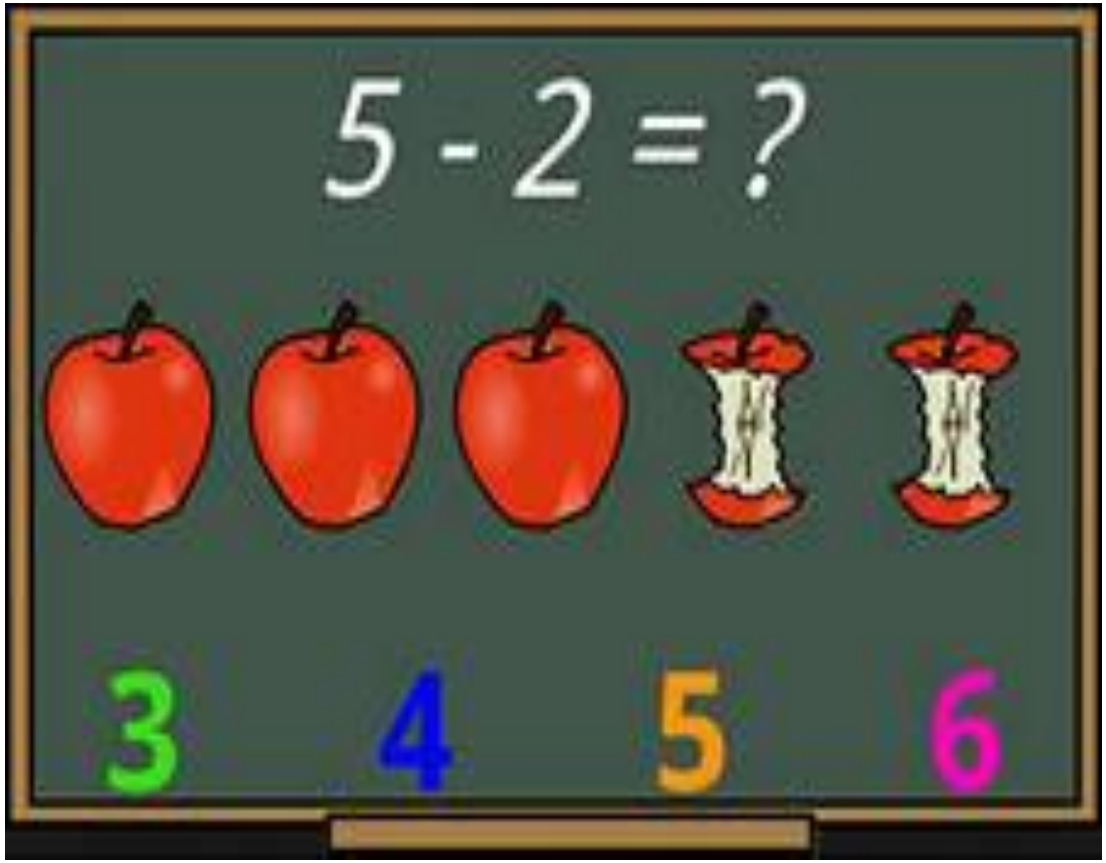


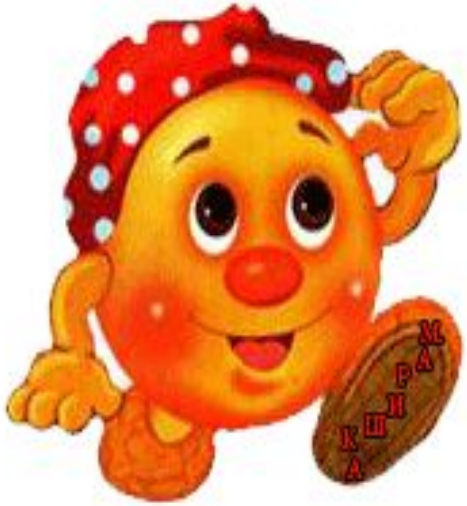

# Карлсонга пар итекләрне табарга булыш!

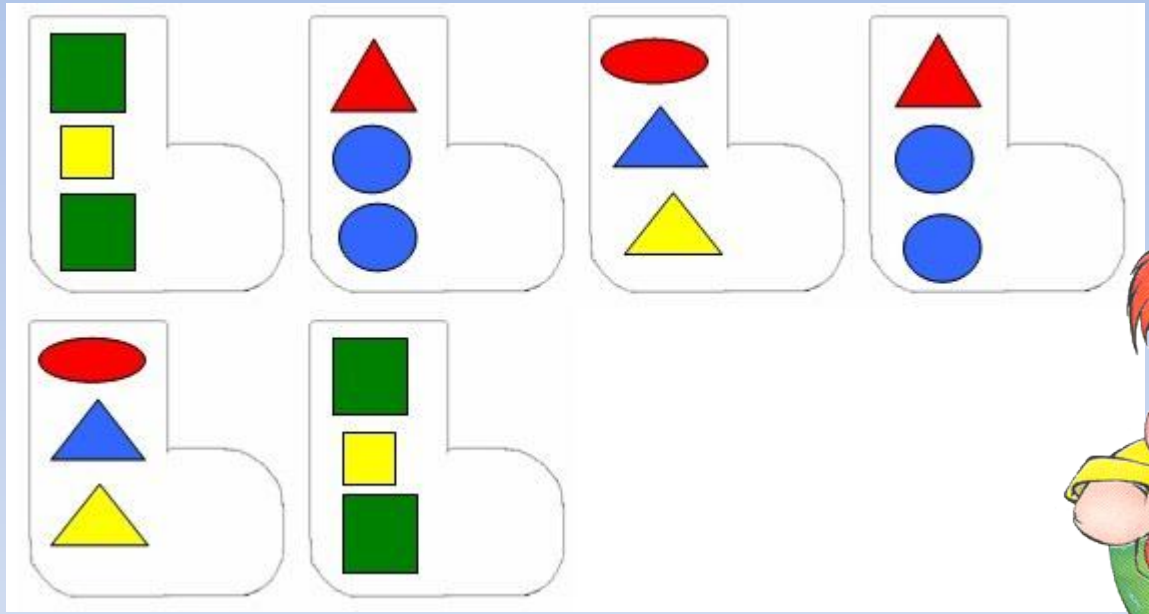

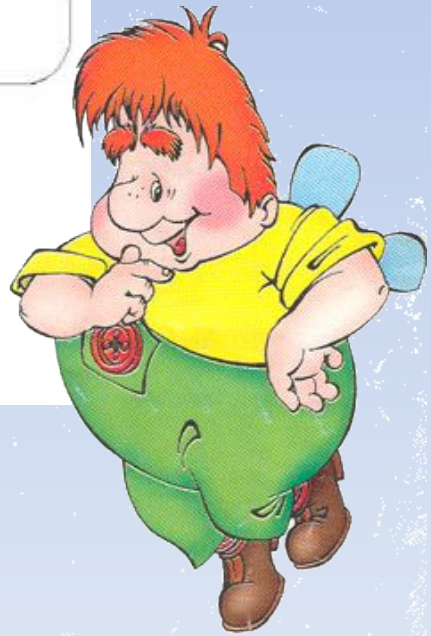

# Таякчык белән күбәләк төзе.

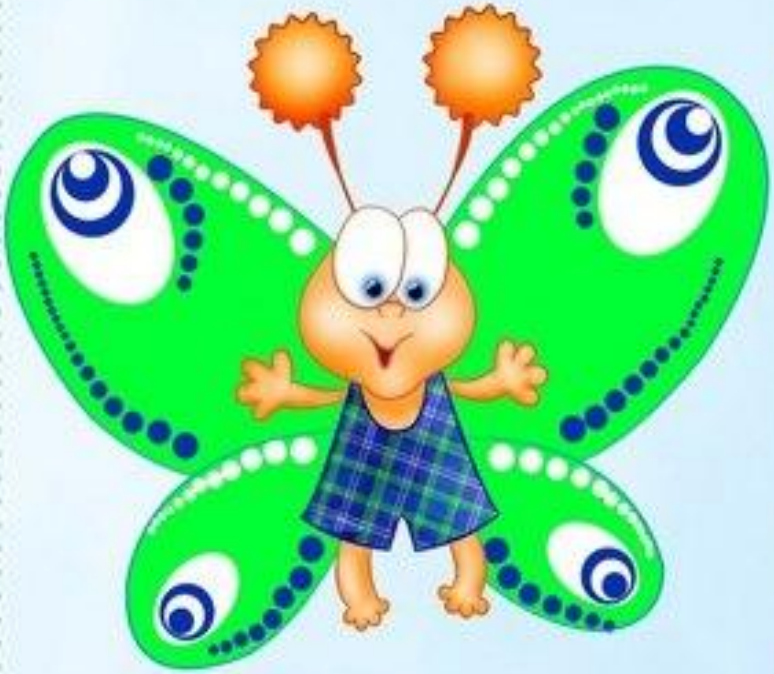

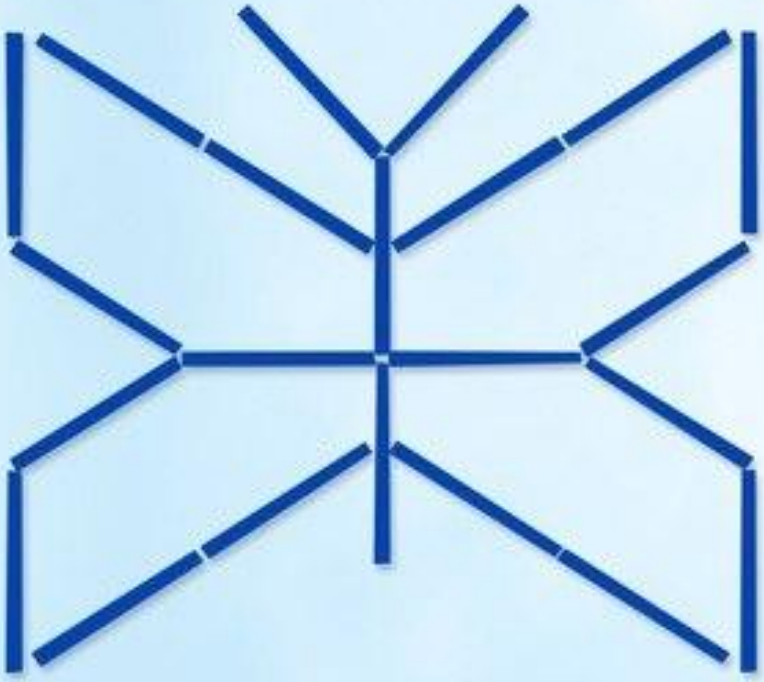

http://www.liveinternet.ru/users/irisha___irishka/

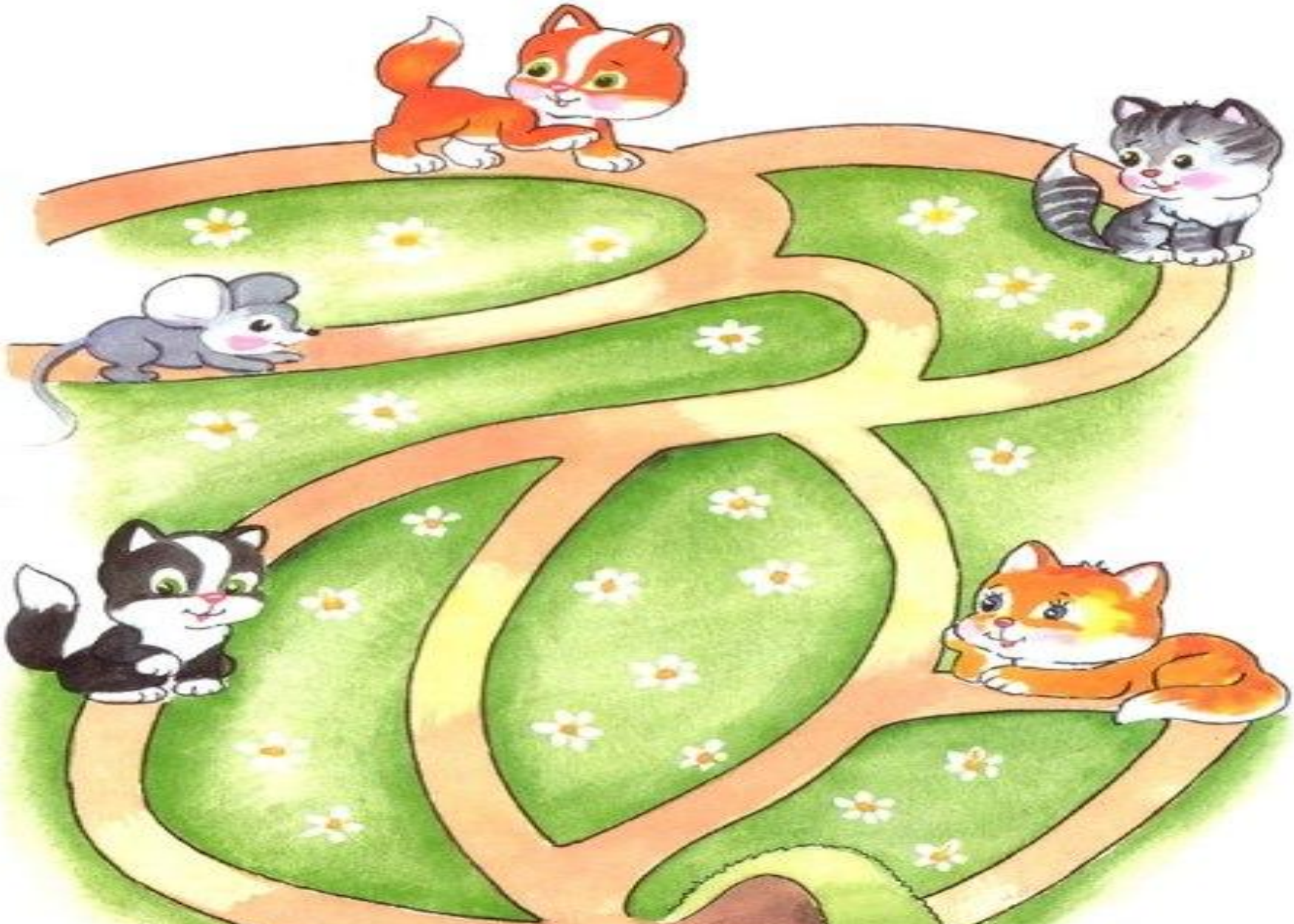

Песиләр тотмаслык итеп , тычканны өенә озат.

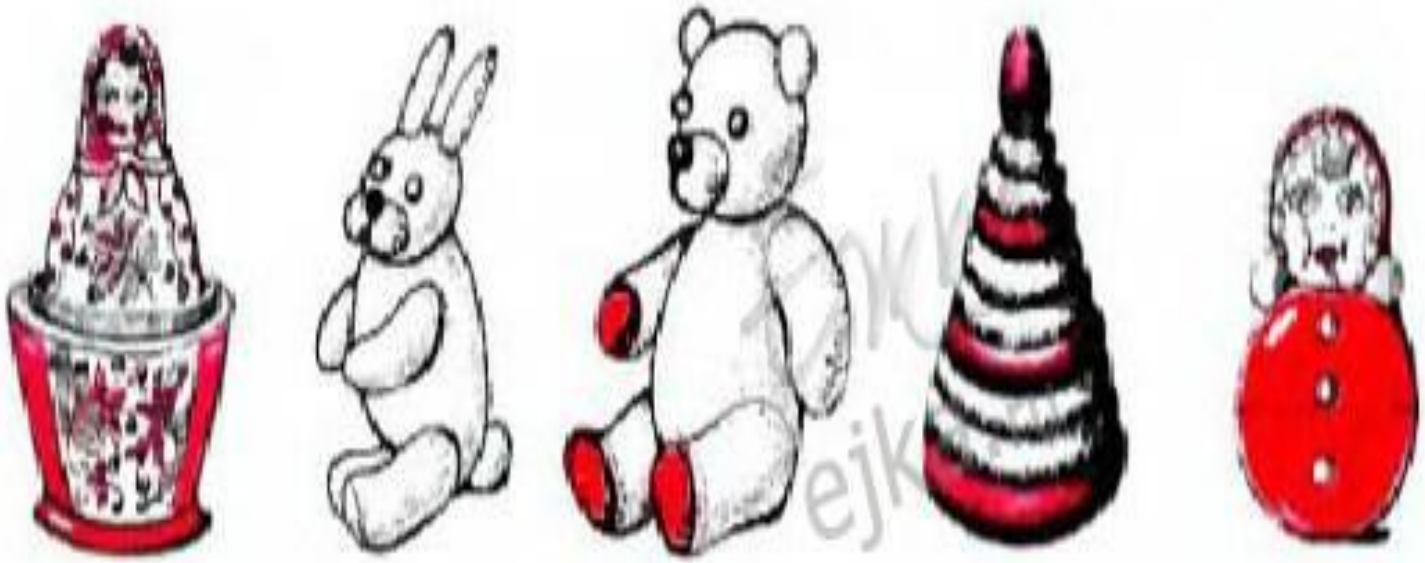

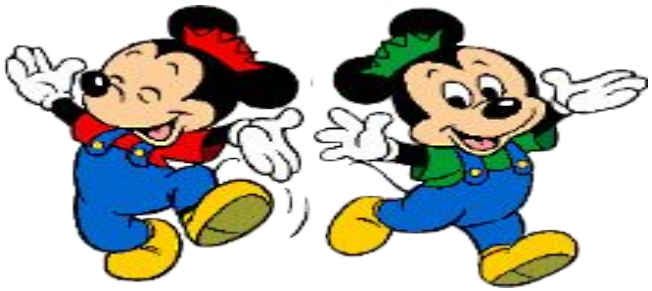

Барысы ничә уенчык? Куян ничәнче тора ?

Дүртенче нәрсә тора?

# Нинди геометрик фигура җитми?

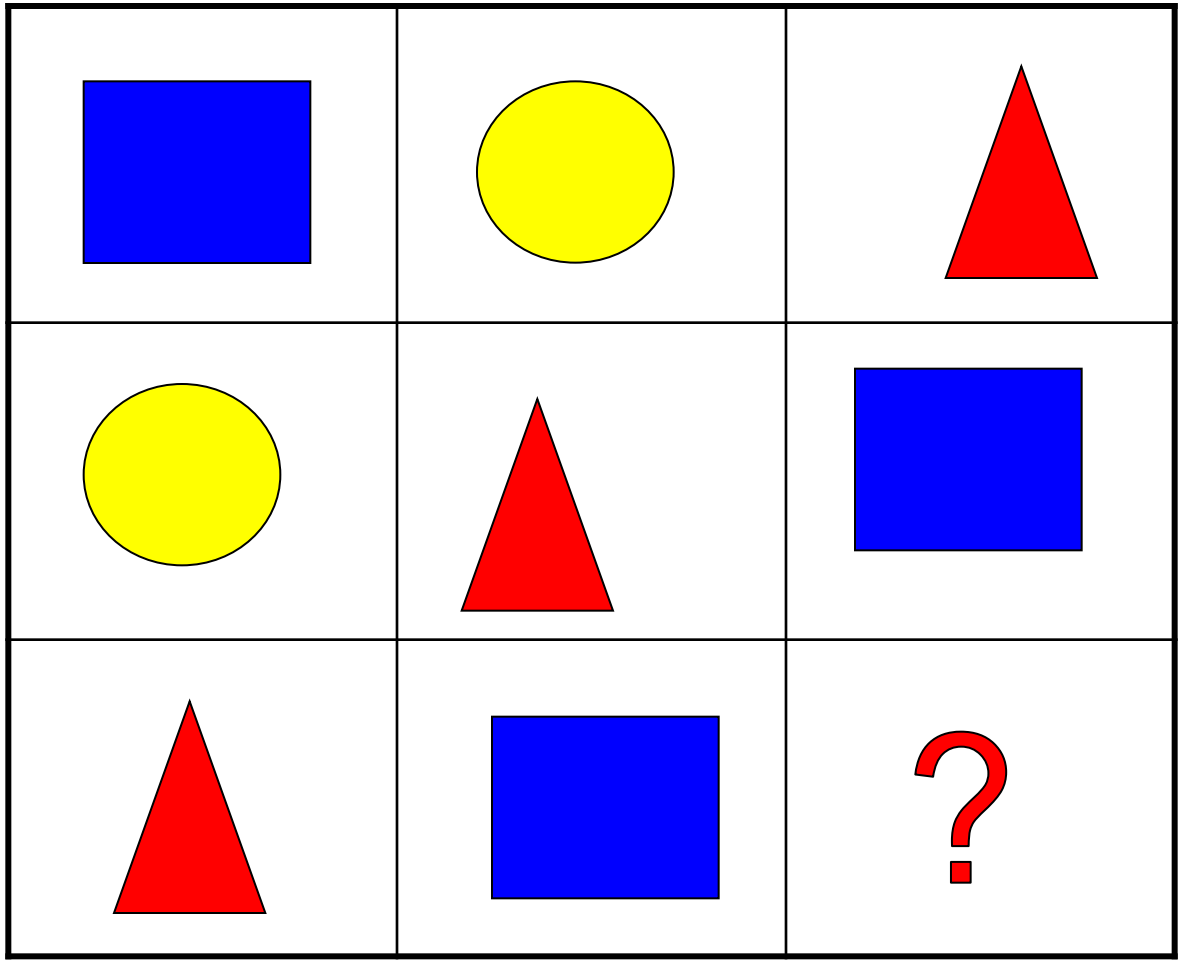


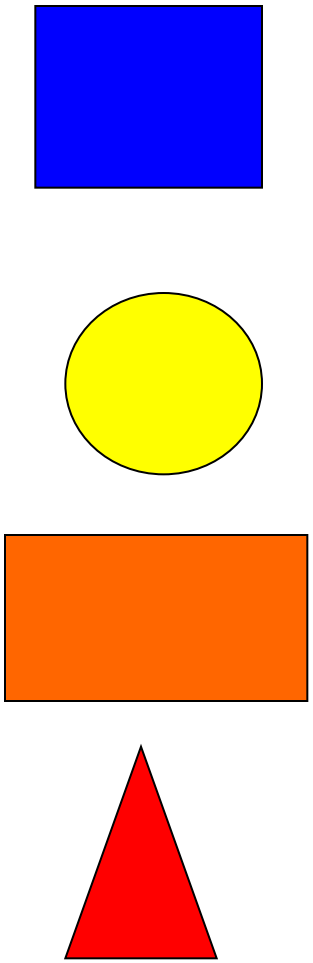

# Таякчык белән атынгыч төзик.

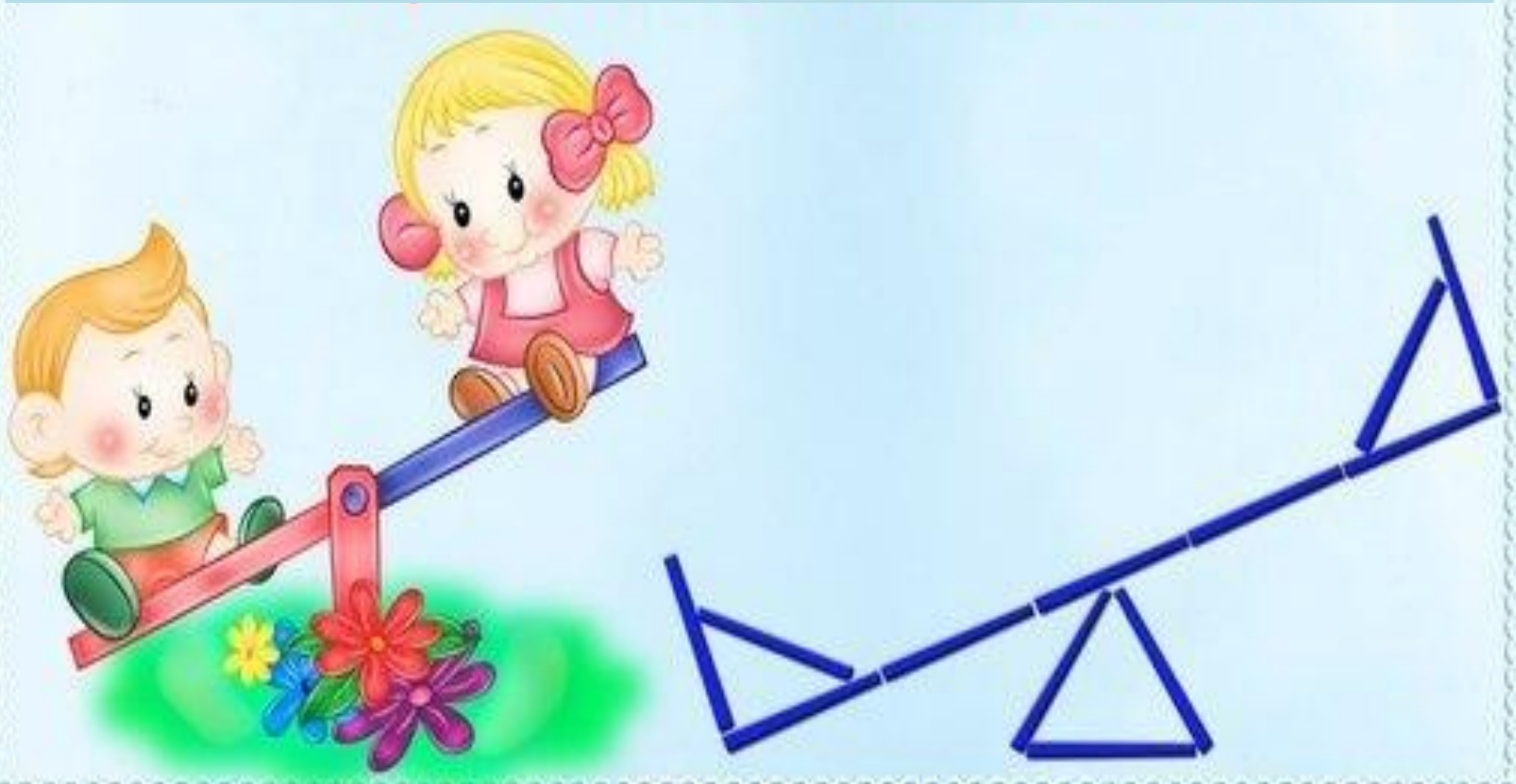

# Чагыштыр!.

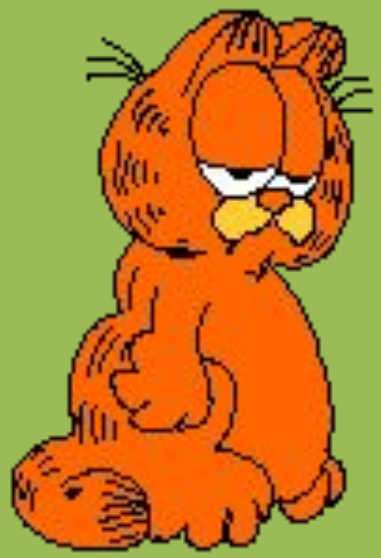

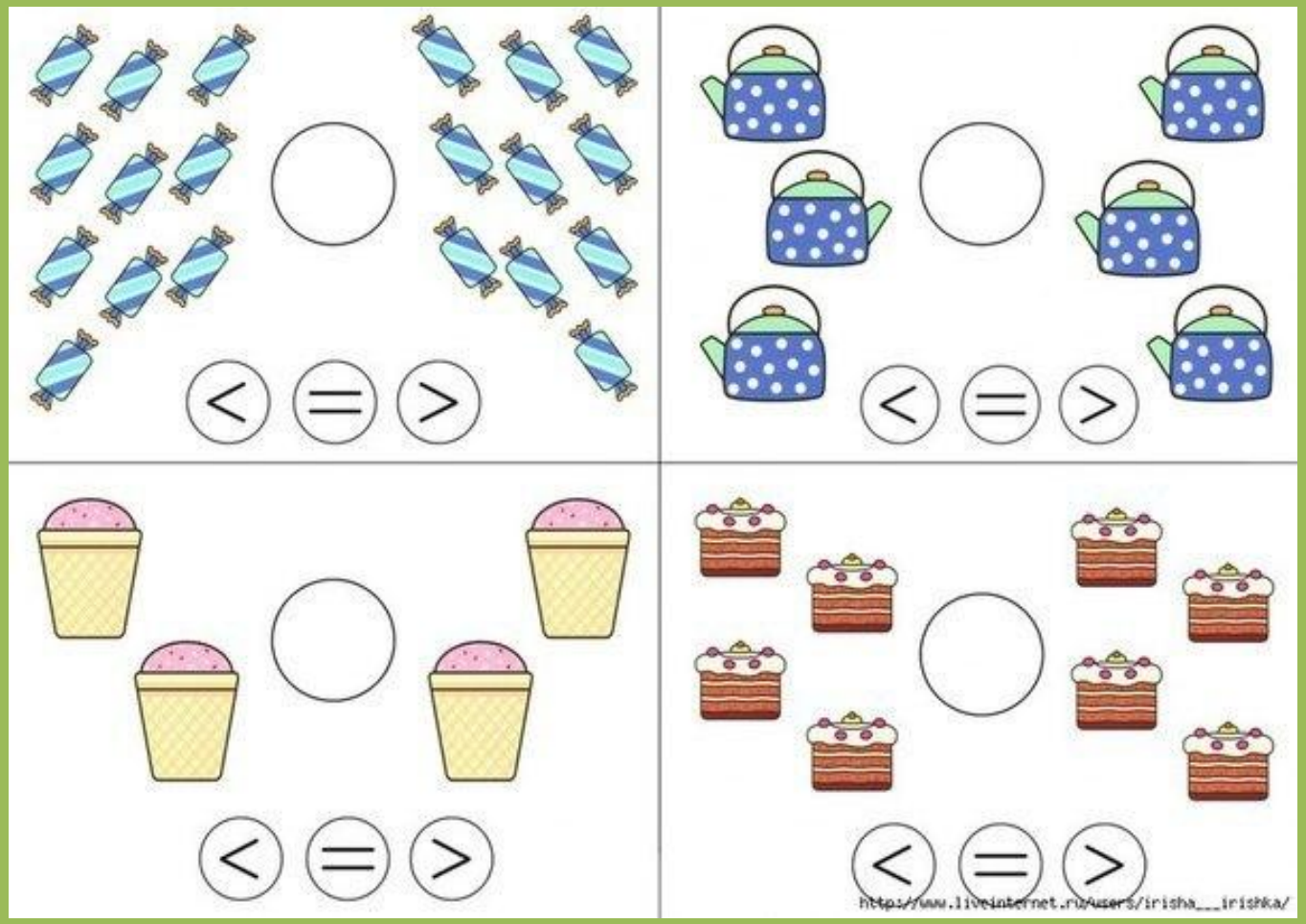

# 10 санының составы.

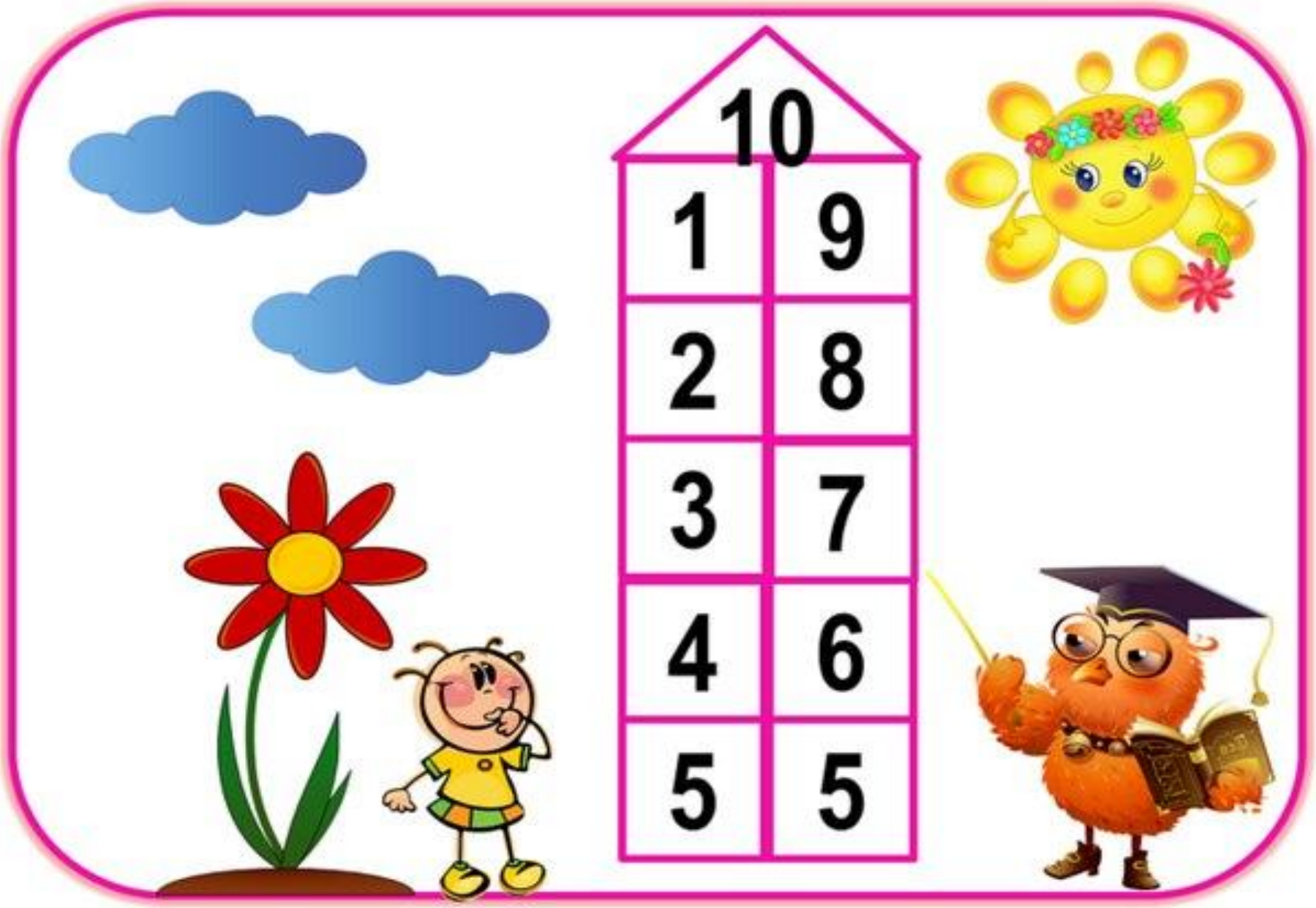

# Әйдә танышыйк!

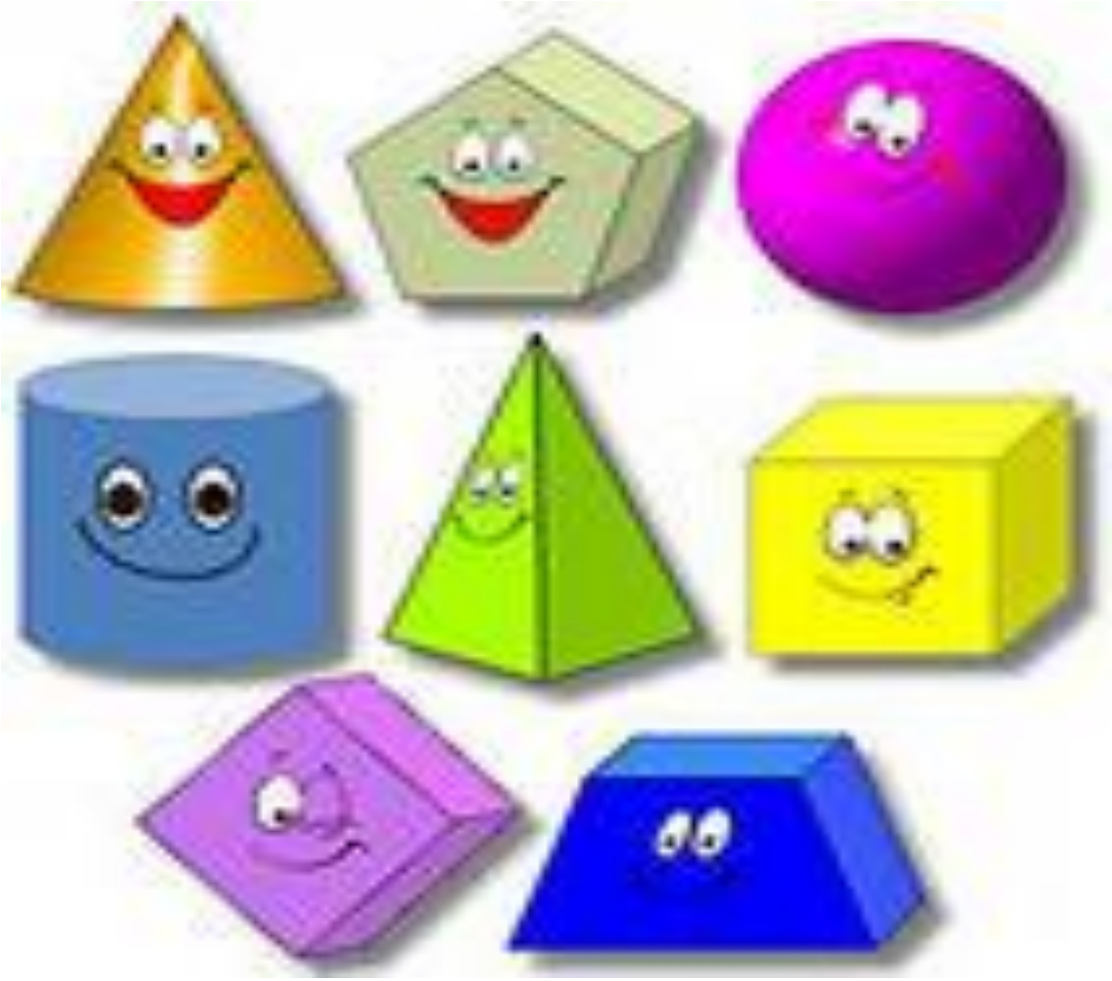

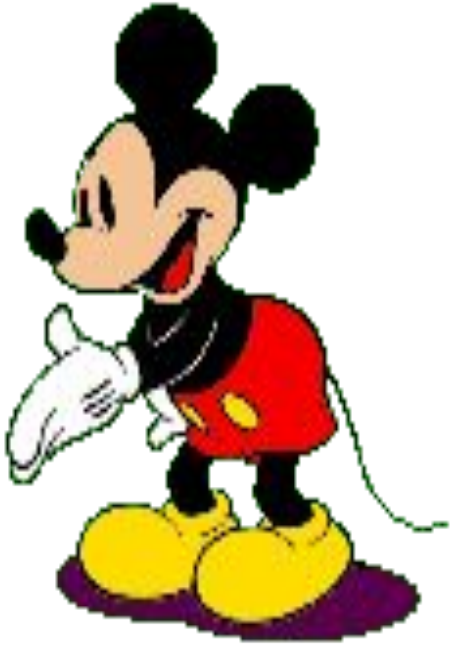

# Ничә балык күрәсез?

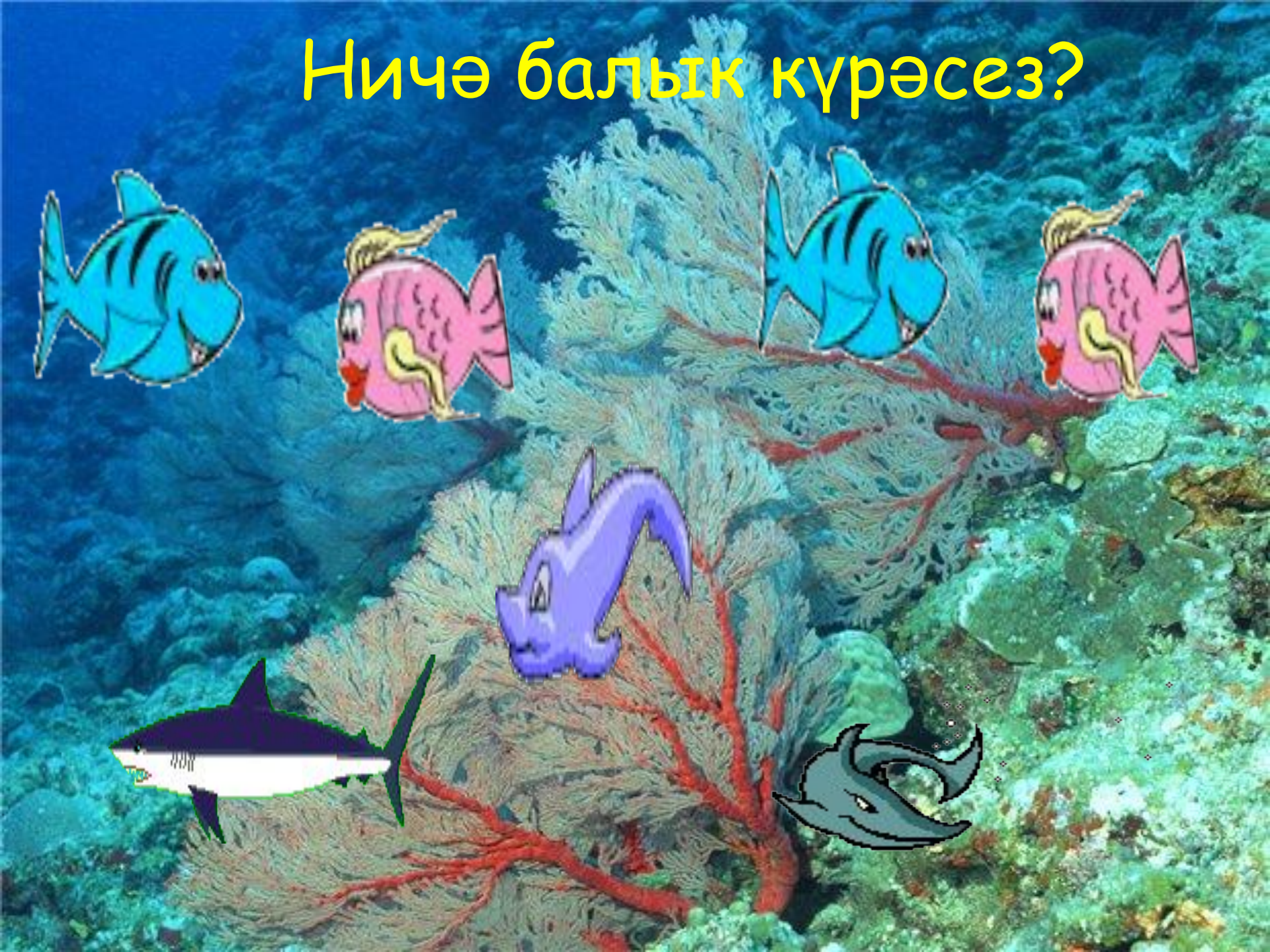

# Нинди геометрик фигуралар күрәсең?

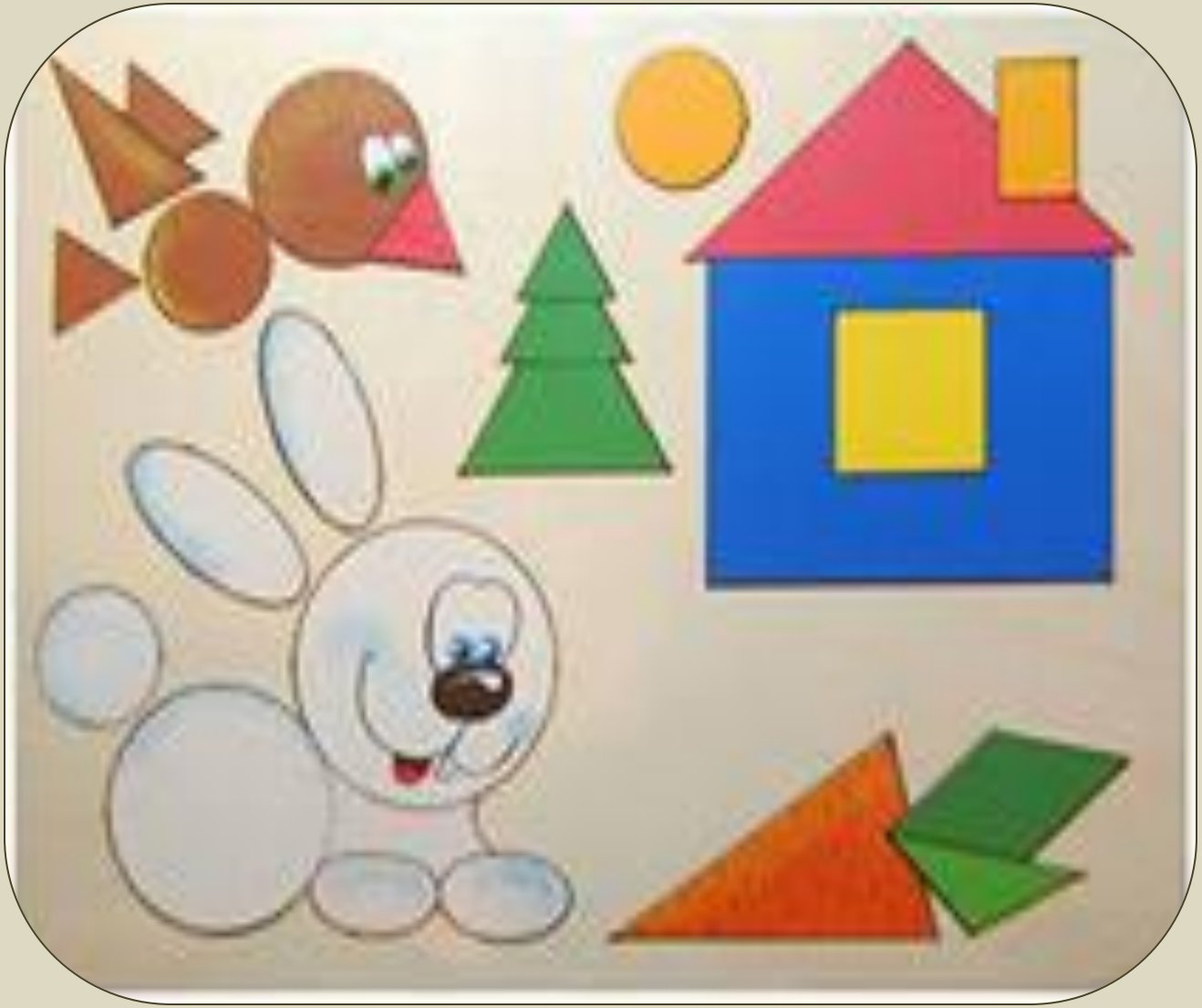

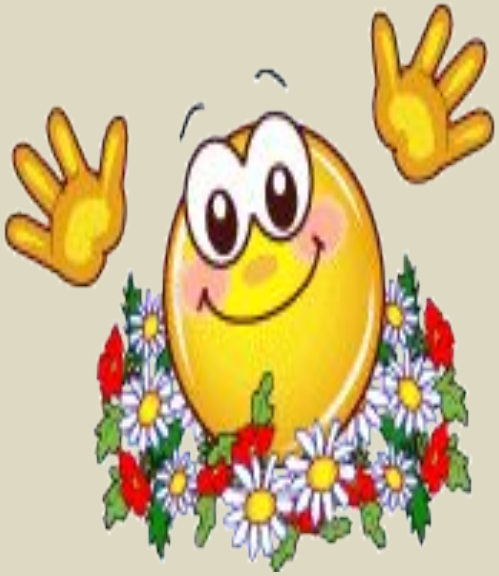

# Дөрес кубикны тап!

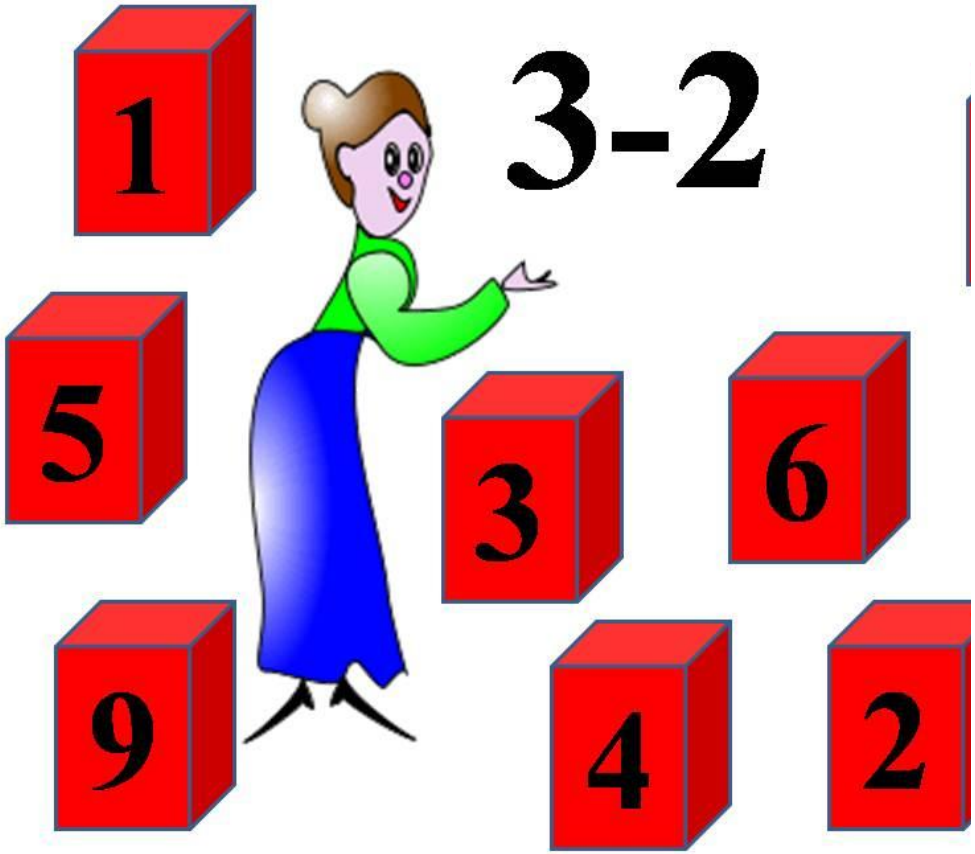


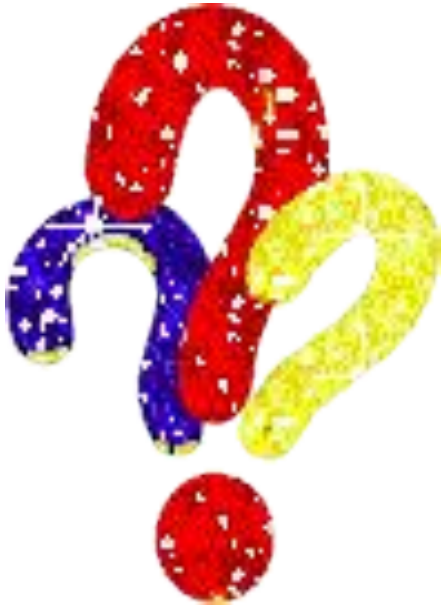