Урок математики
2 класс

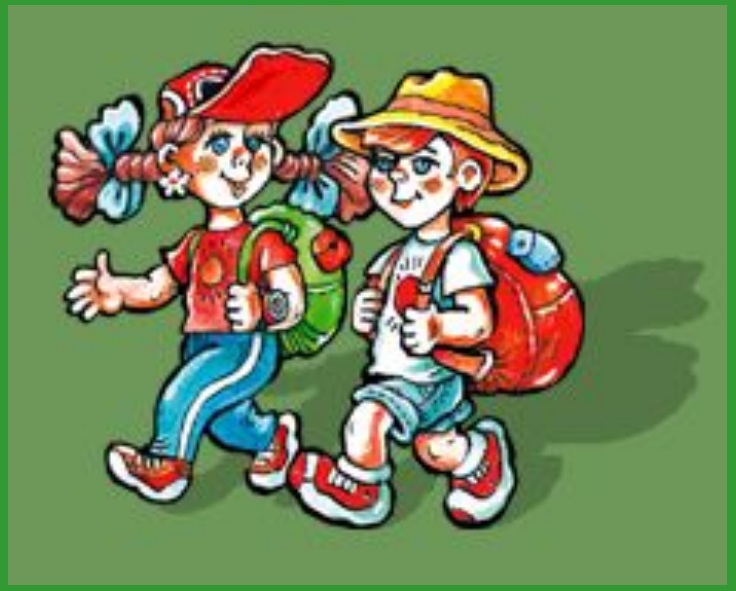

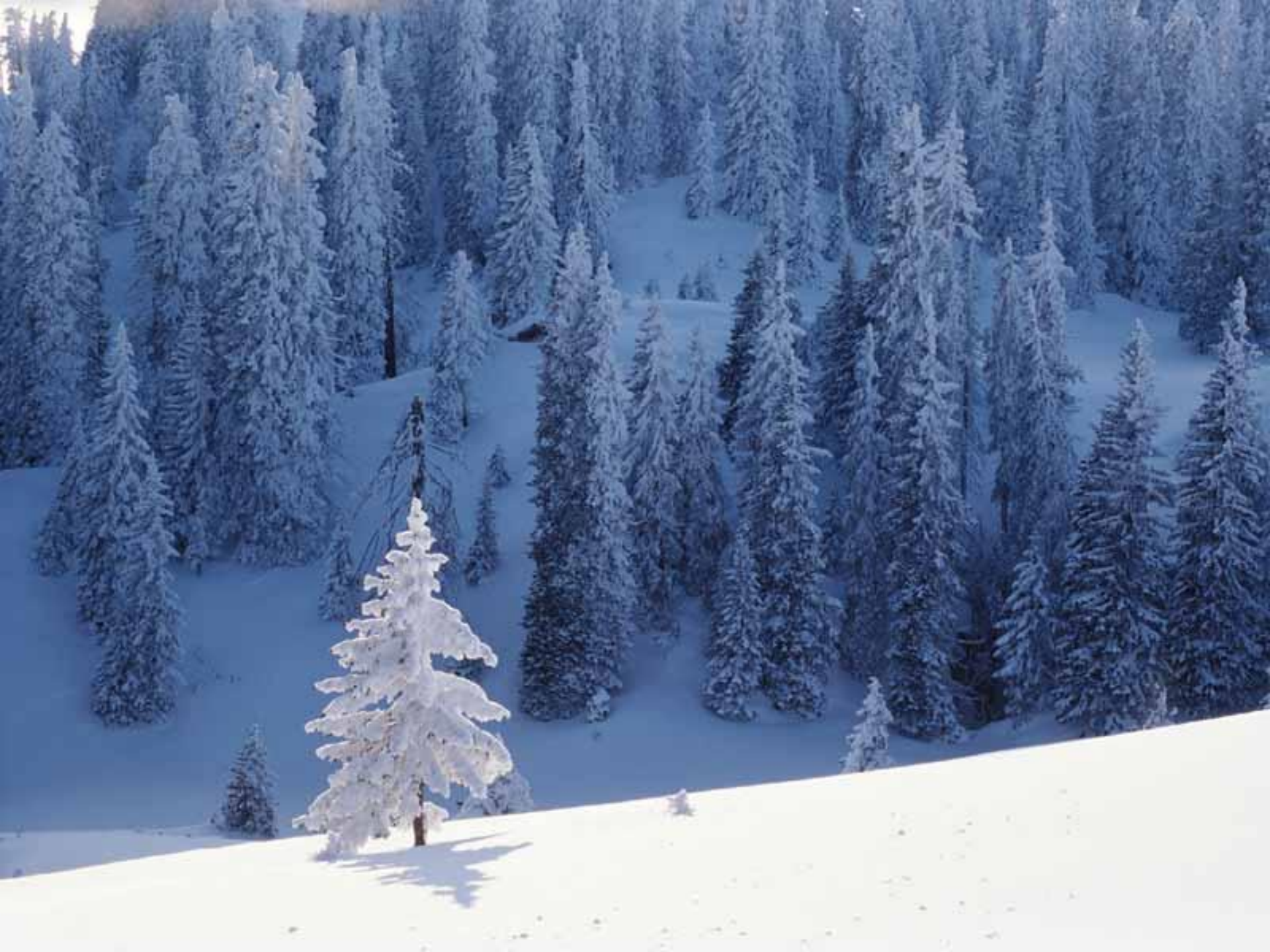

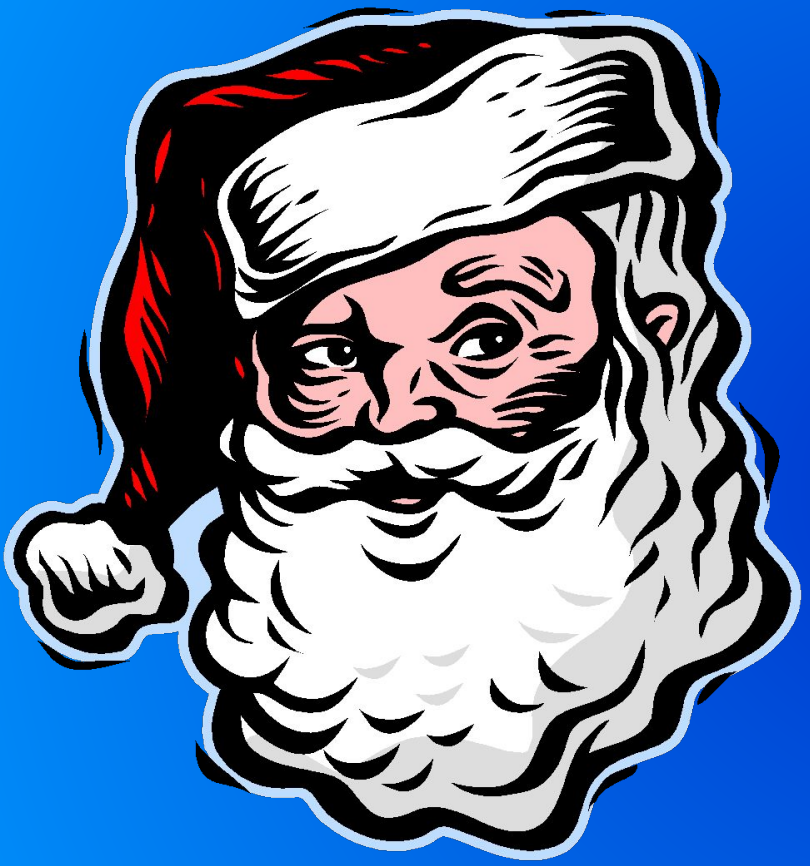

- Решать примеры, задачи;
- Сравнивать числовые выражения;
- Смекать.

Вставить пропущенные числа:

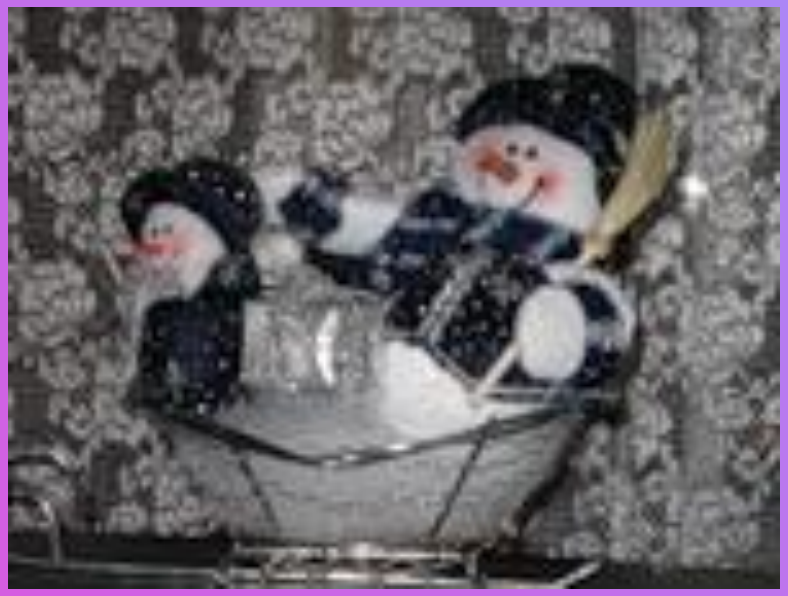

□ + 10=70

40+ □ =50

50+ □ = 60

□ +10 =40

90+ □ =100

30+ □ =40

Найди «лишнее» число в каждом ряду

- 10 20 30 40 55 60
- 1 2 31 4 5 6 7
- 24 11 13 15 17 19 12

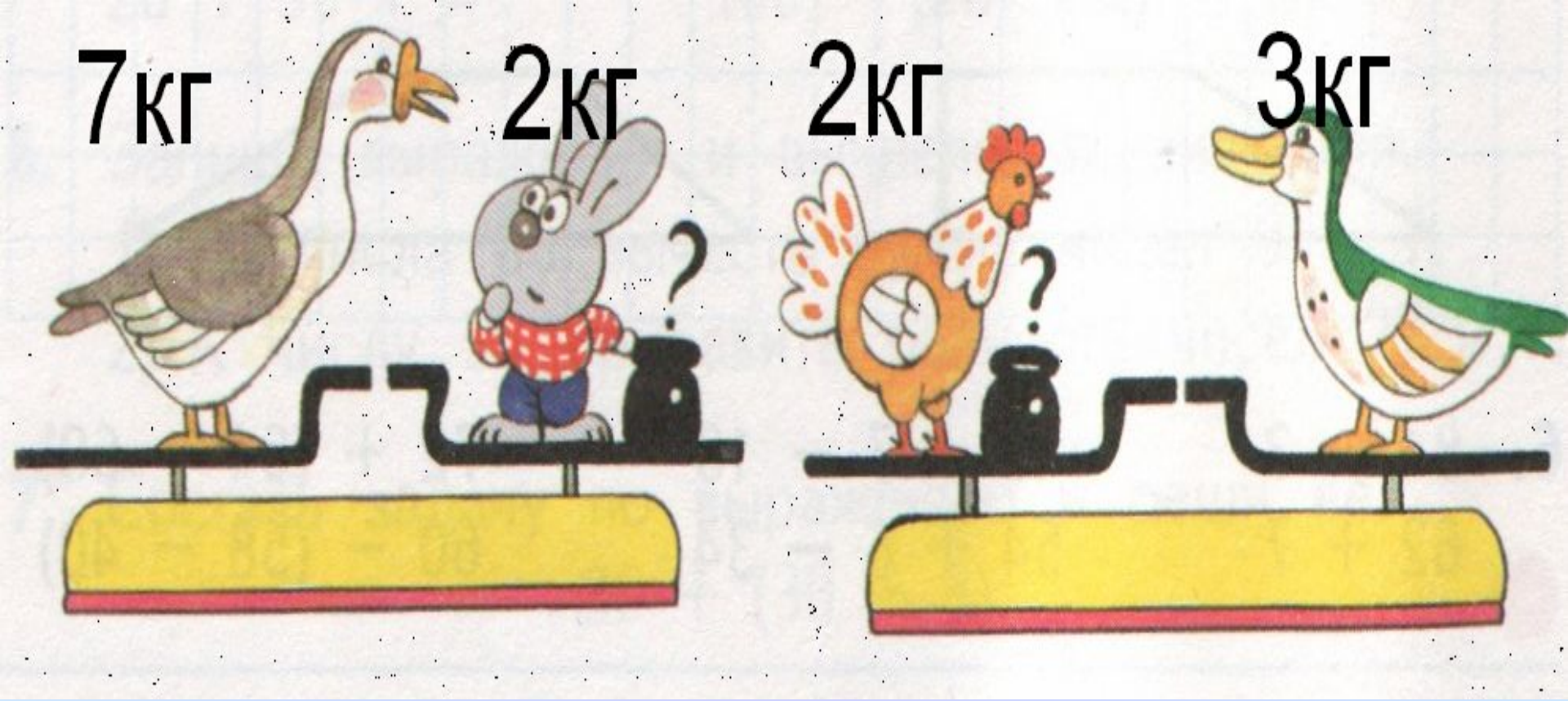

Какая гиря стоит на весах?

Найди периметр?

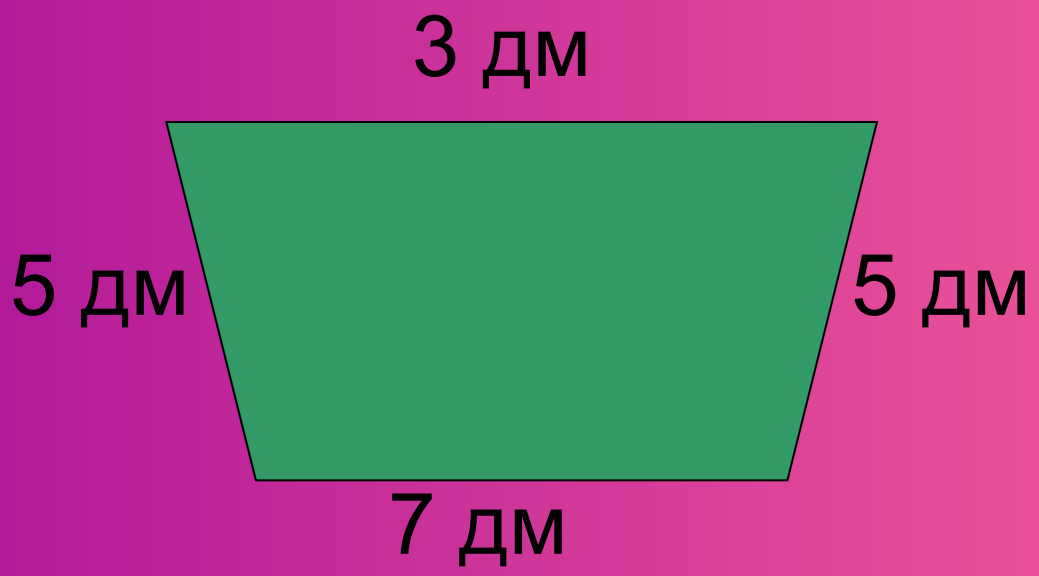

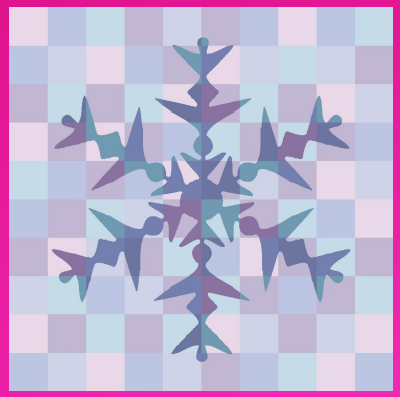

36+2

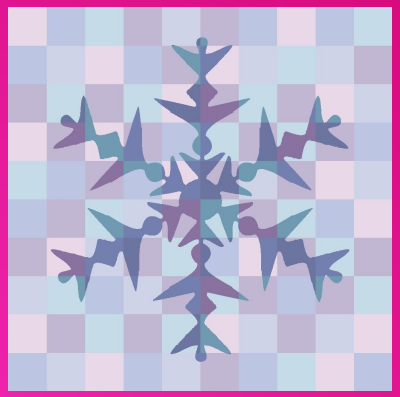

68+20

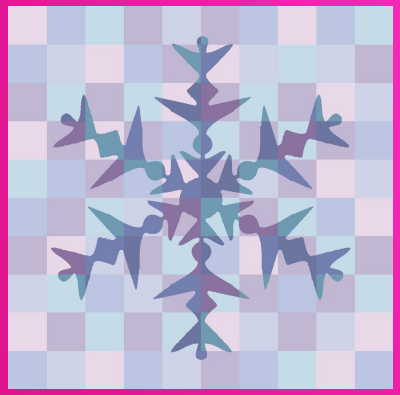

70-28

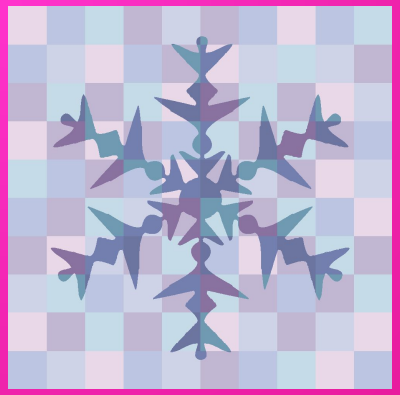

56-20

3+(40-20)

(6+46)-20

7+(90-60)

(3+79)-30

5+(80-40)

(4+66)-20

Найди значения выражений

3+(40-20)

(6+46)-20

23

32

7+(90-60)

(3+79)-30

37

52

5+(80-40)

(4+66)-20

45

50

Найди значения выражений

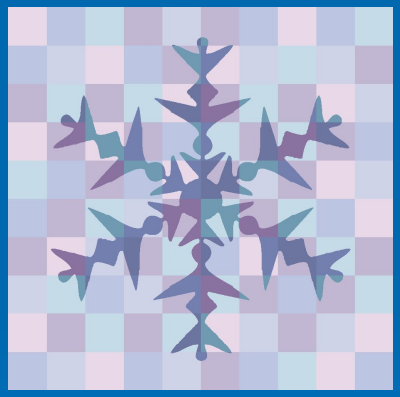

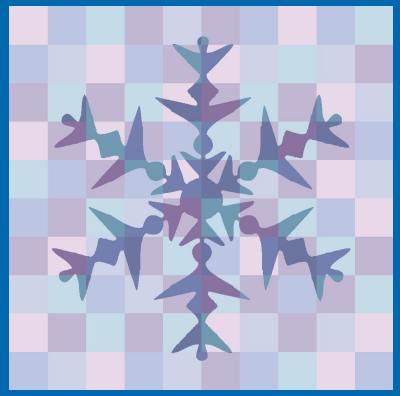

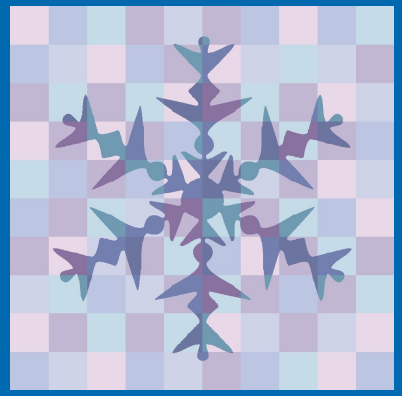

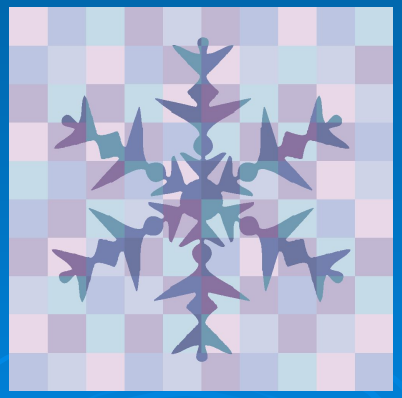

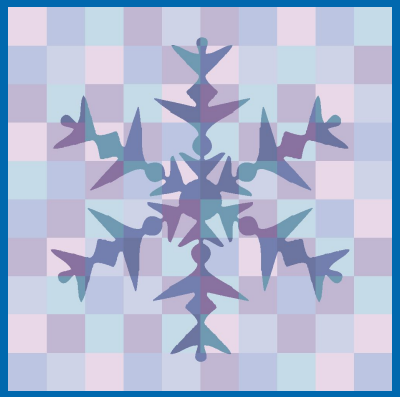

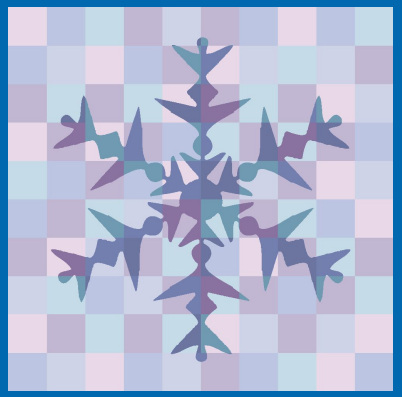

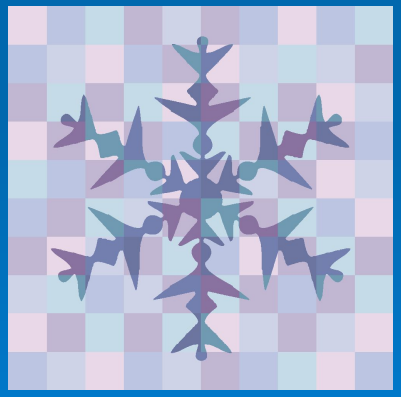

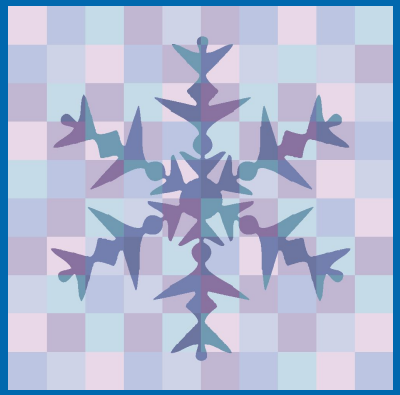

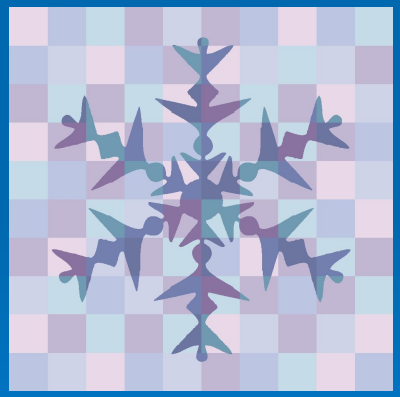

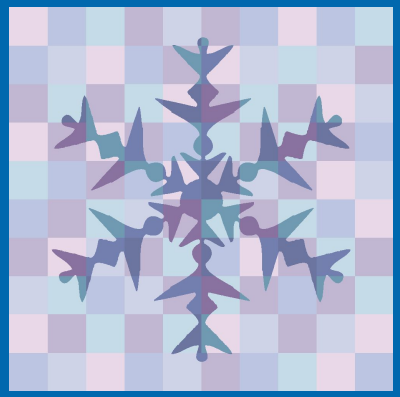

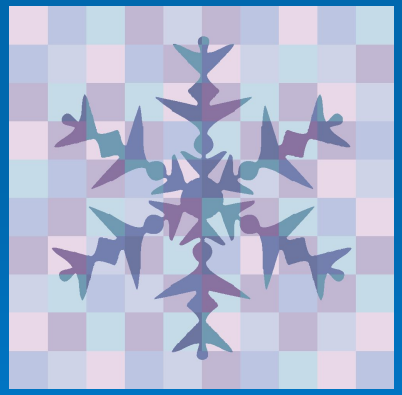

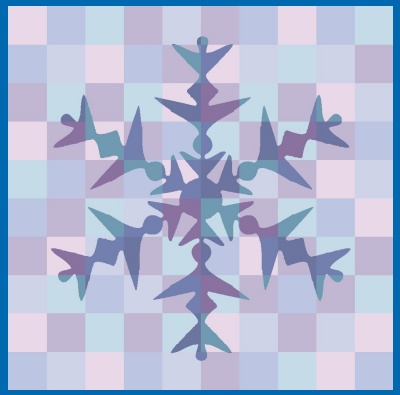

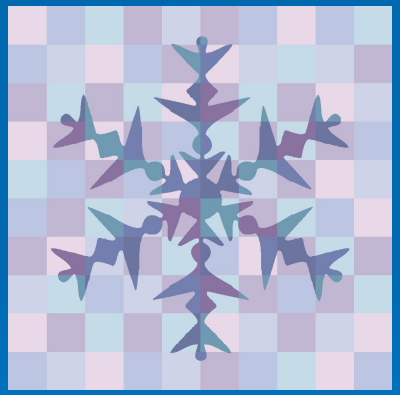

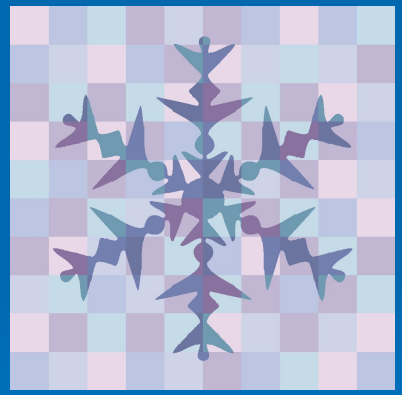

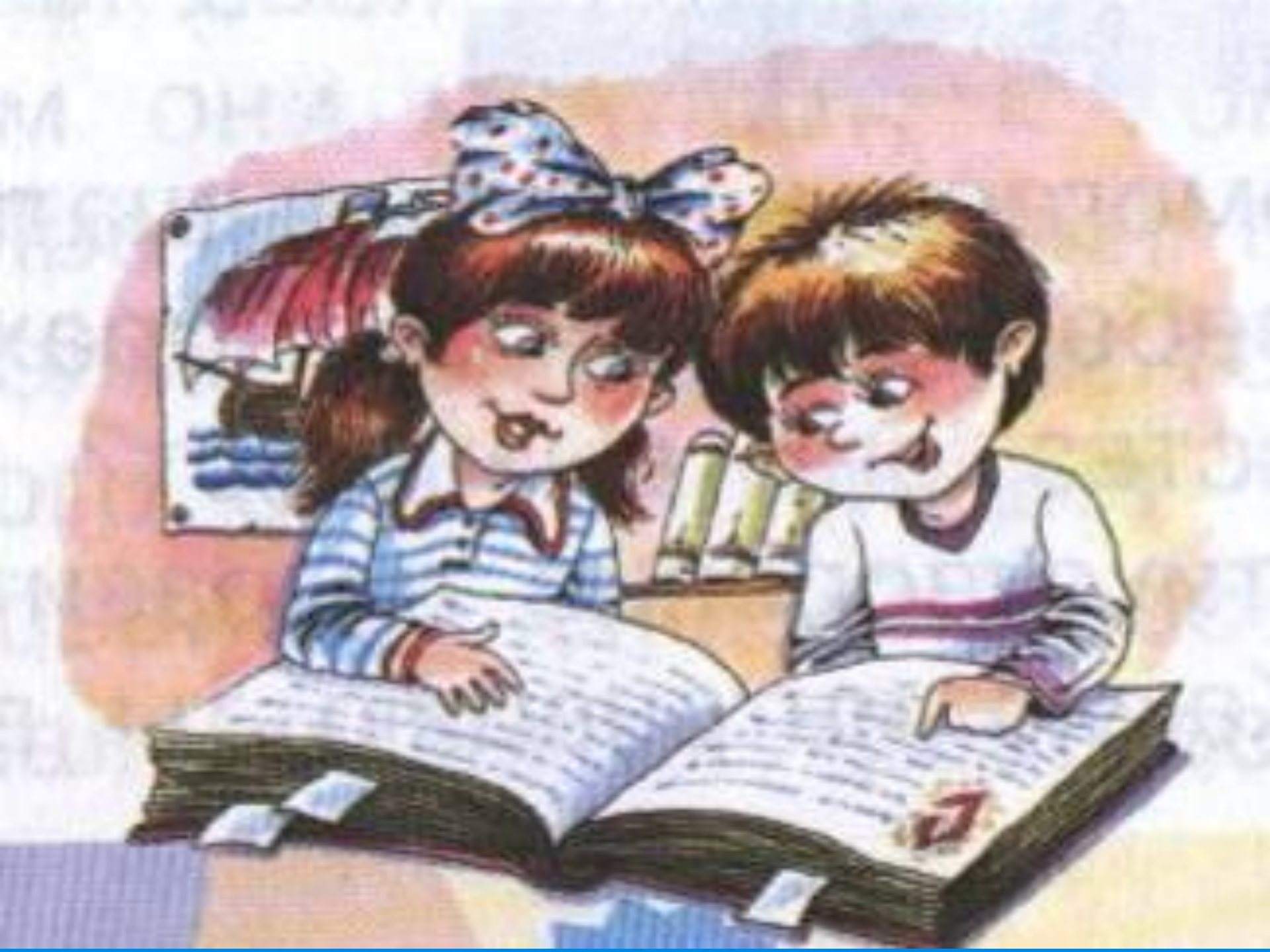

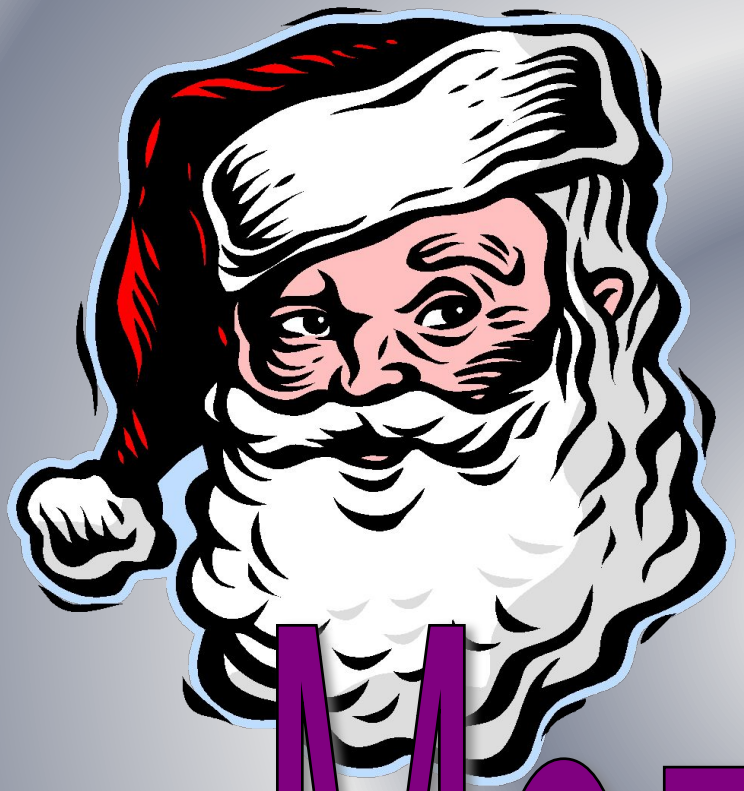

Молодцы!!!