# Урок математики
# во **2 «Г»** классе

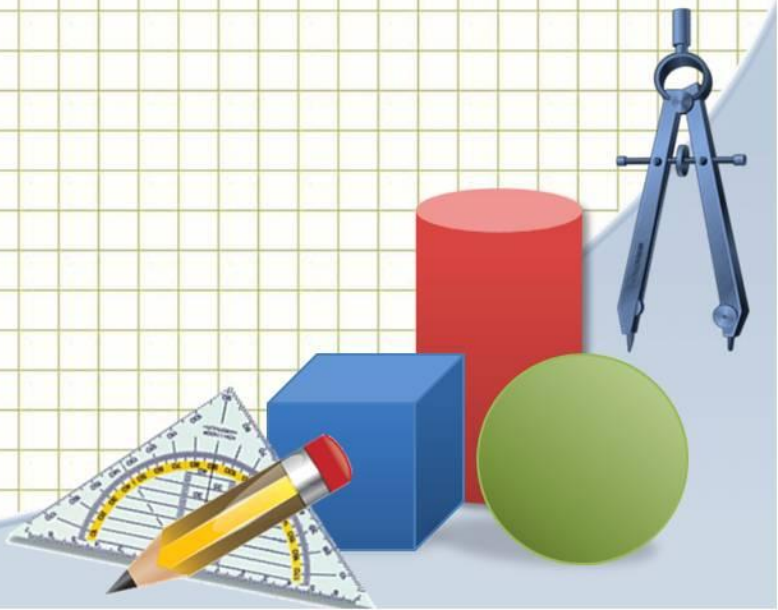

***« В математику тропинки***

***одолеем без запинки »***

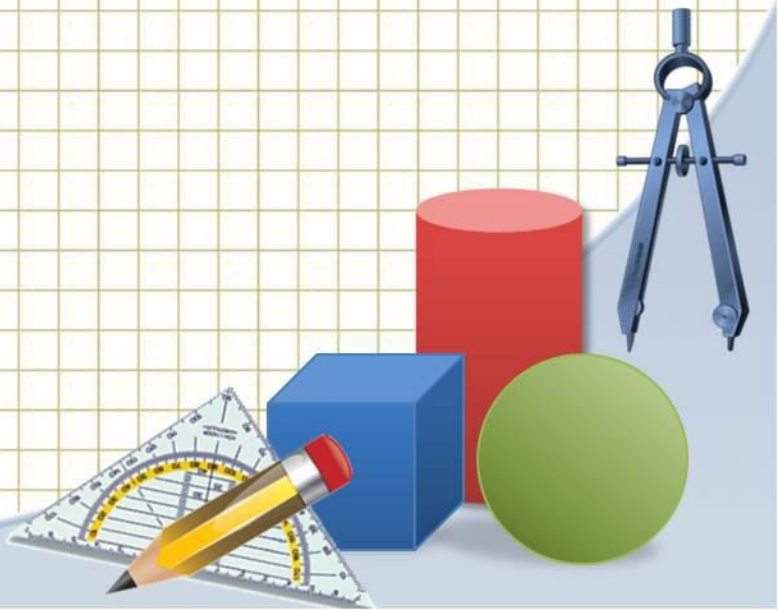

**7** *декабря.*

*Классная работа.*

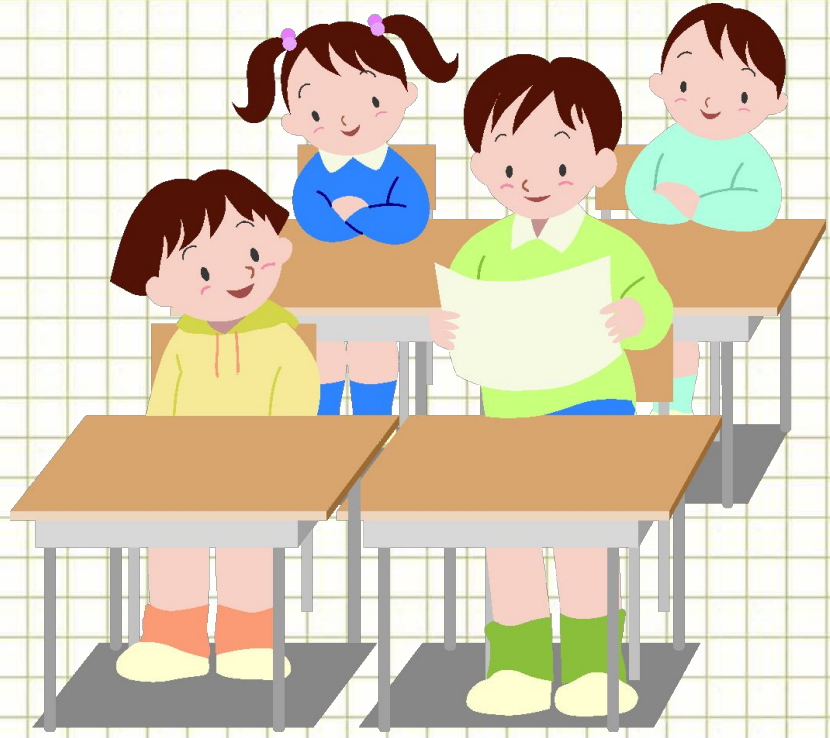

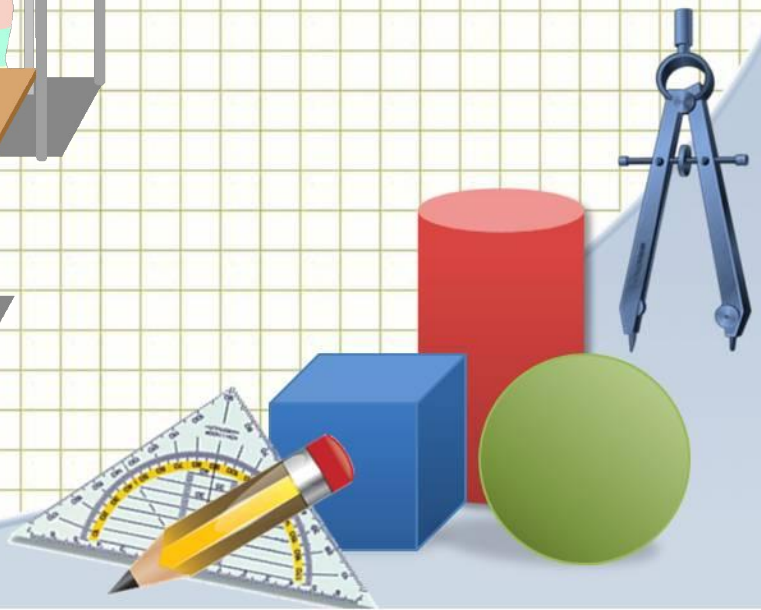

# Разминка

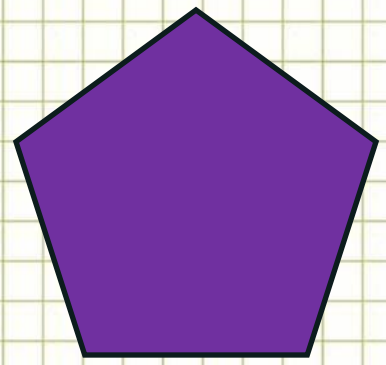

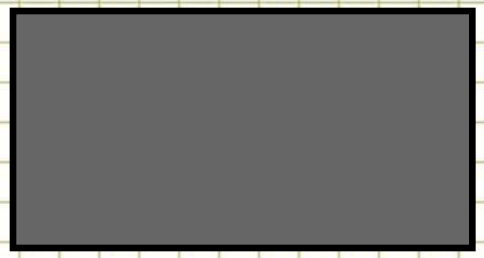

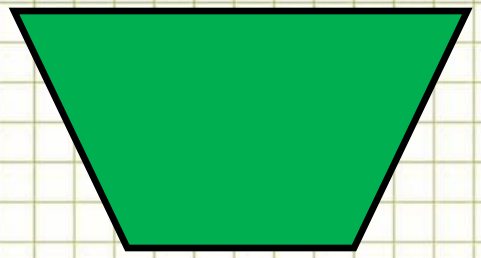

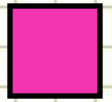

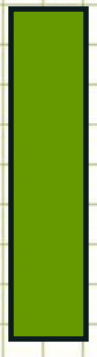

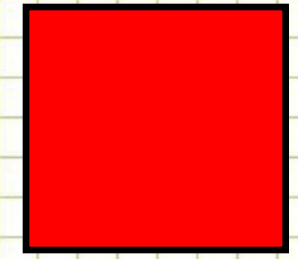

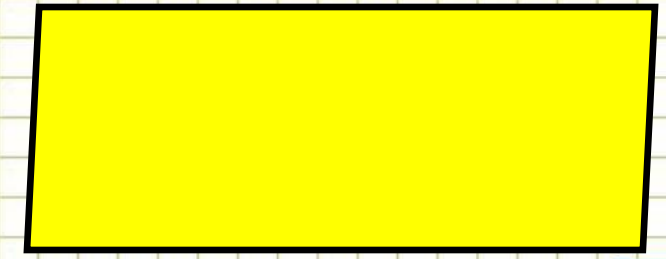

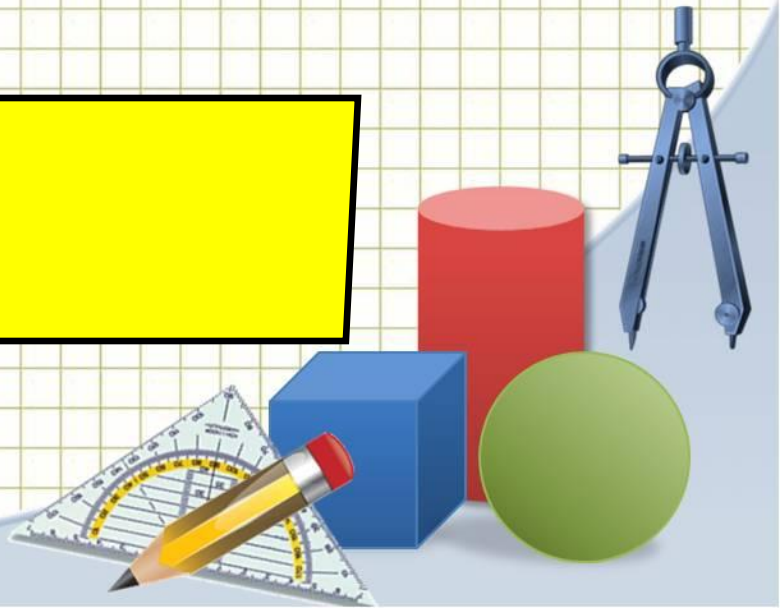

# Устный счёт

| | | |
|---|---|---|
| 36 - | 30 | =6 |
| 58 | +40 | =98 |
| 75 | +20 | =95 |
| 48 | 8 | =40 |
| 16+(5+5)= | 26 | |
| (60-20)-35= | 5 | |
| 9+6= | 15 | |
| 8+8= | 16 | |

| |
|---|
| и |
| е |
| м |
| п |
| е |
| т |
| р |
| р |

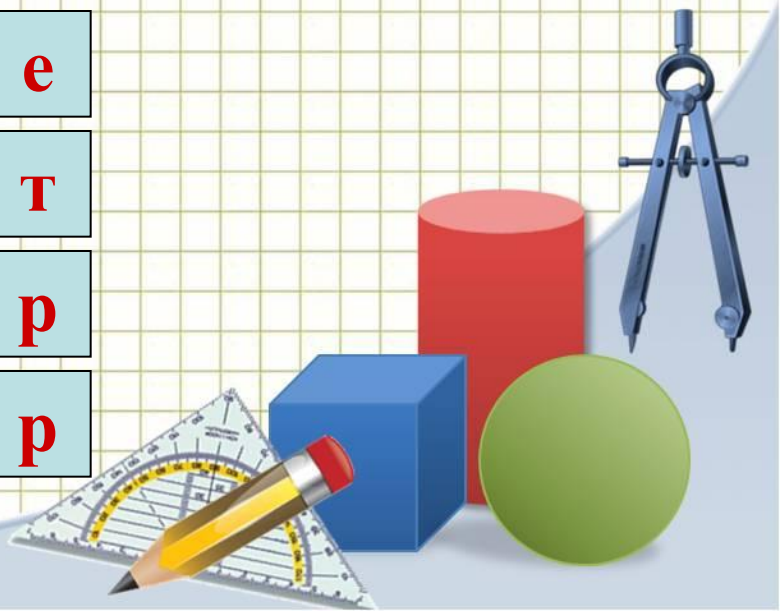

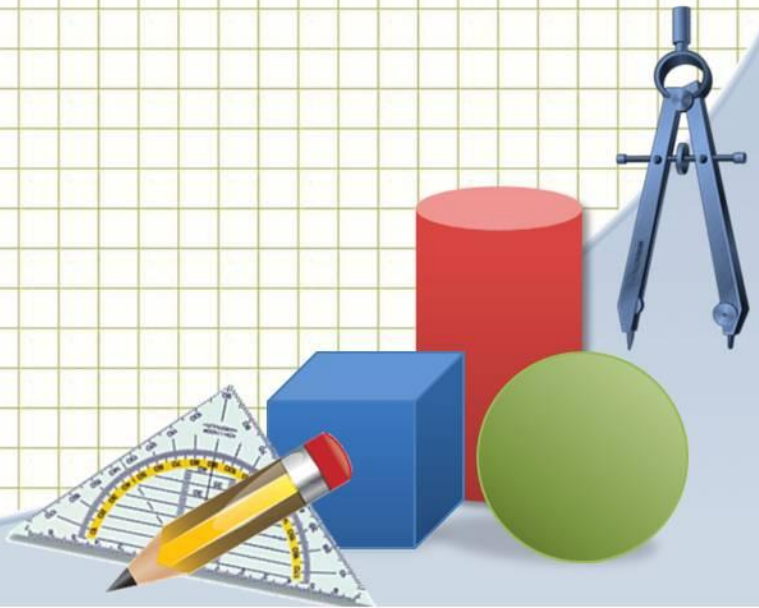

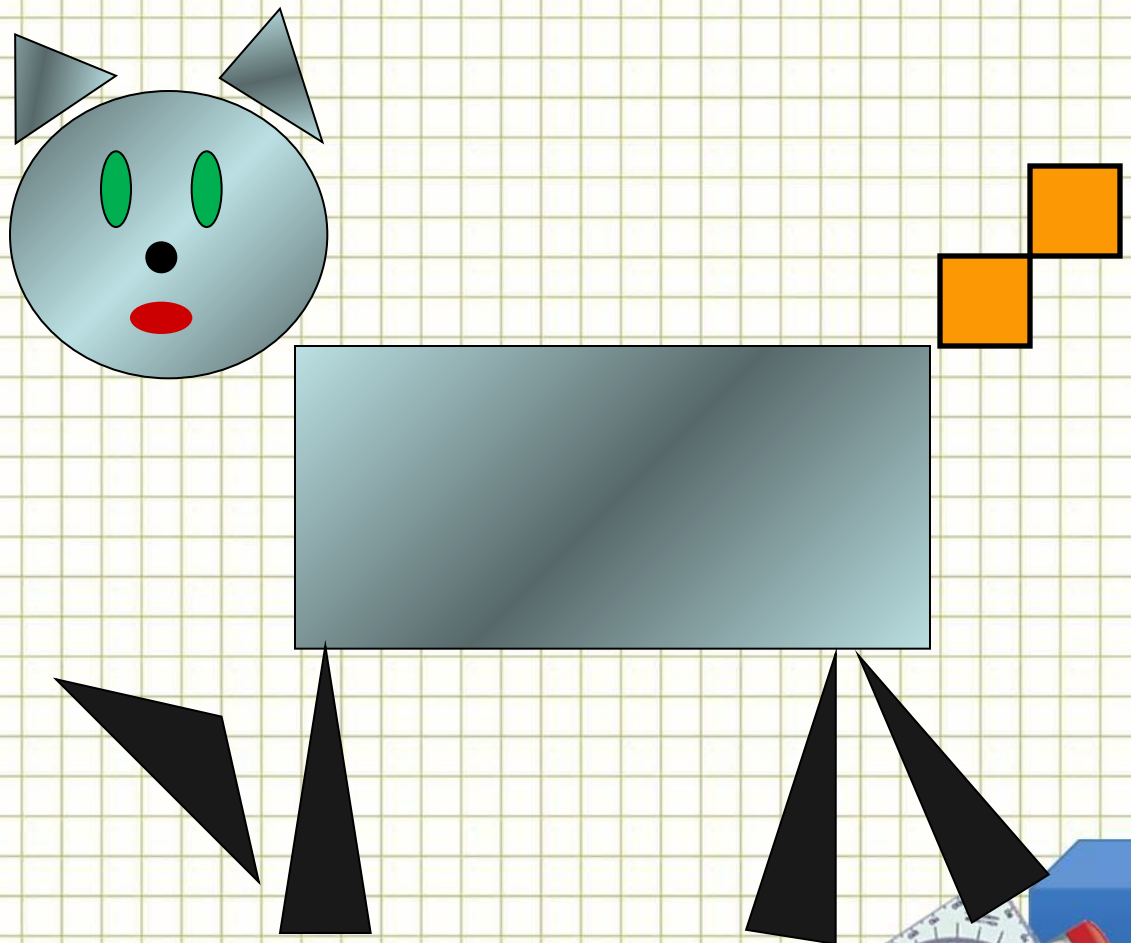

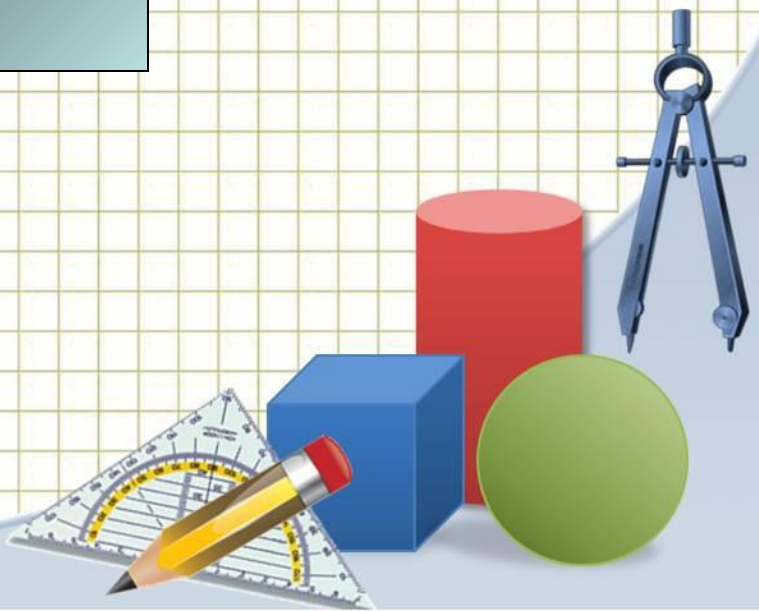

# Тема урока:

*Прямоугольник. Квадрат.*

*Периметр прямоугольника*

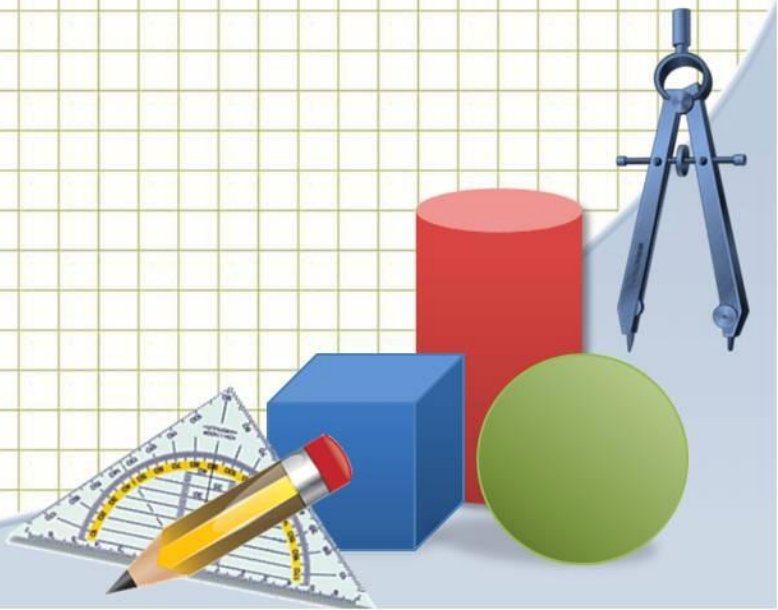

Периметр **( Р ) –** это сумма длин всех сторон.

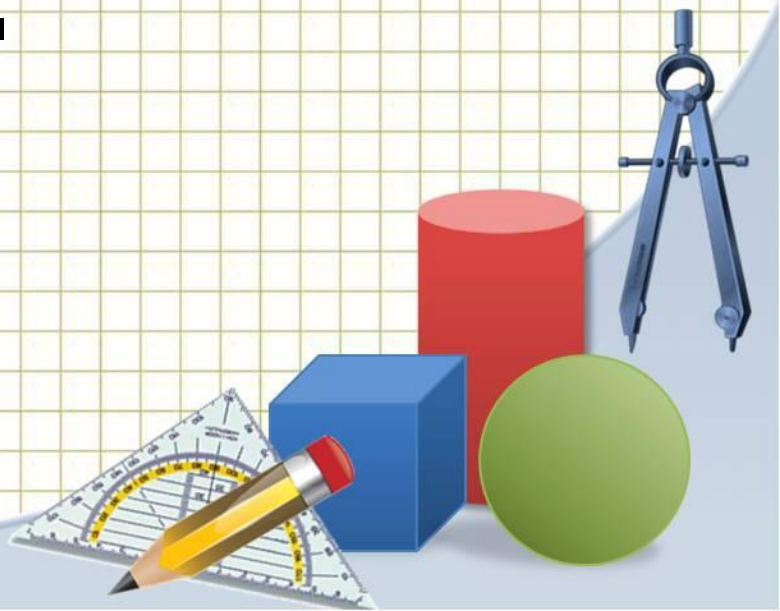

Противоположные стороны прямоугольника равны.

# Физминутка

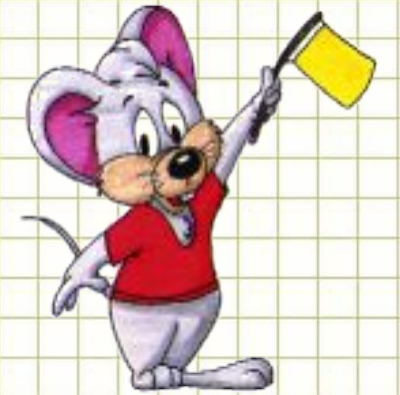

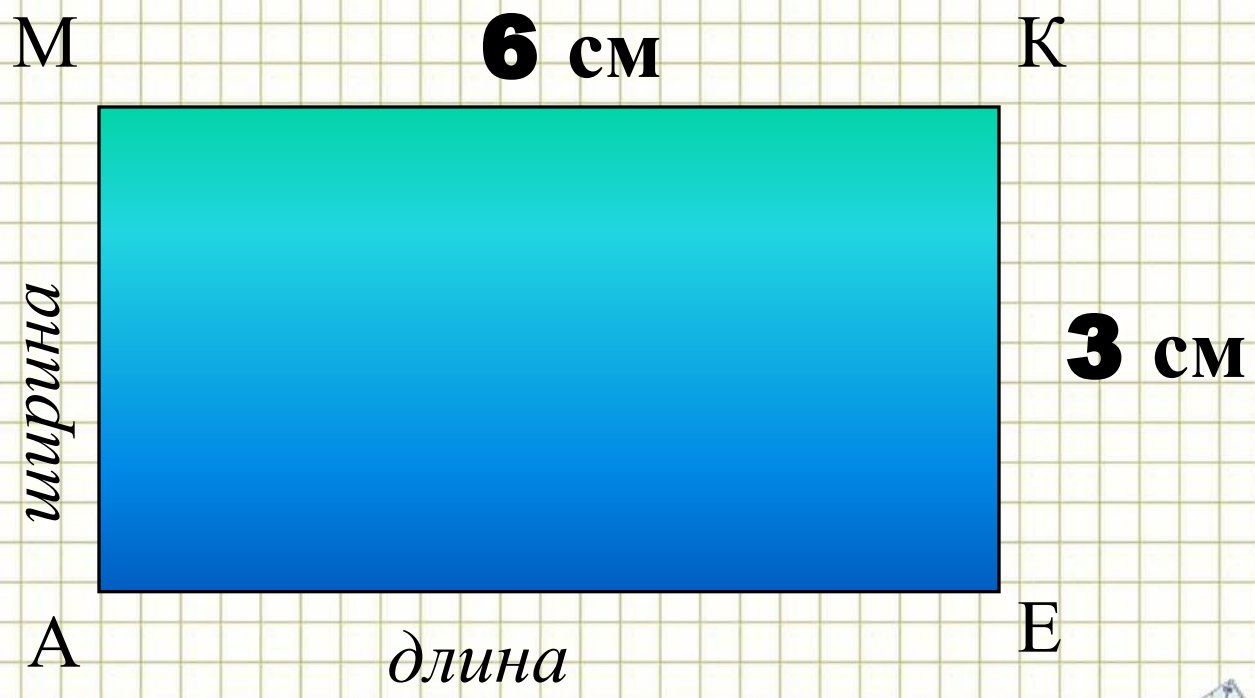
М
6 см
К
ширина
3 см
А
длина
Е

| | | |
|---|---|---|
| P = 6+3+6+3 = | 18 | (см) |

| | | |
|---|---|---|
| P = 6+6+3+3 = | 18 | (см) |

Ответ: 18 см.

6 см

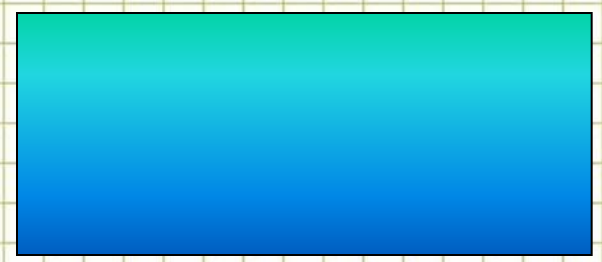

3 см

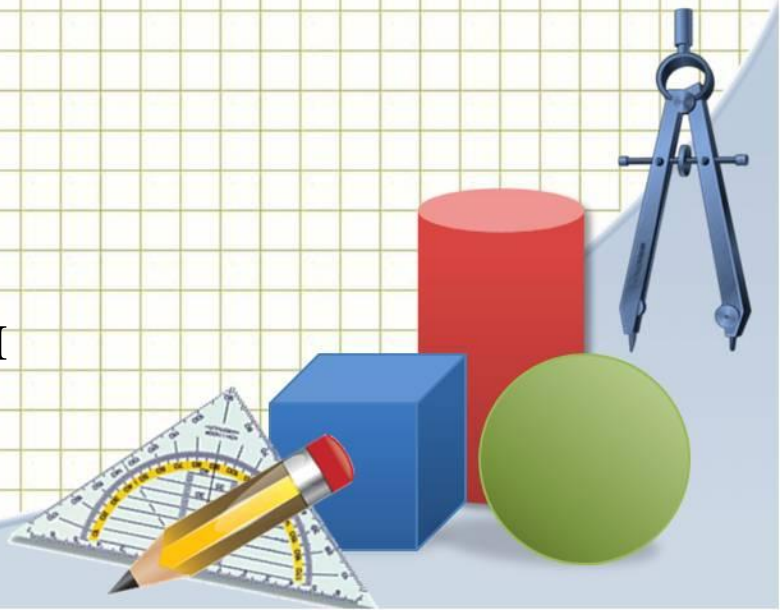

# Физминутка

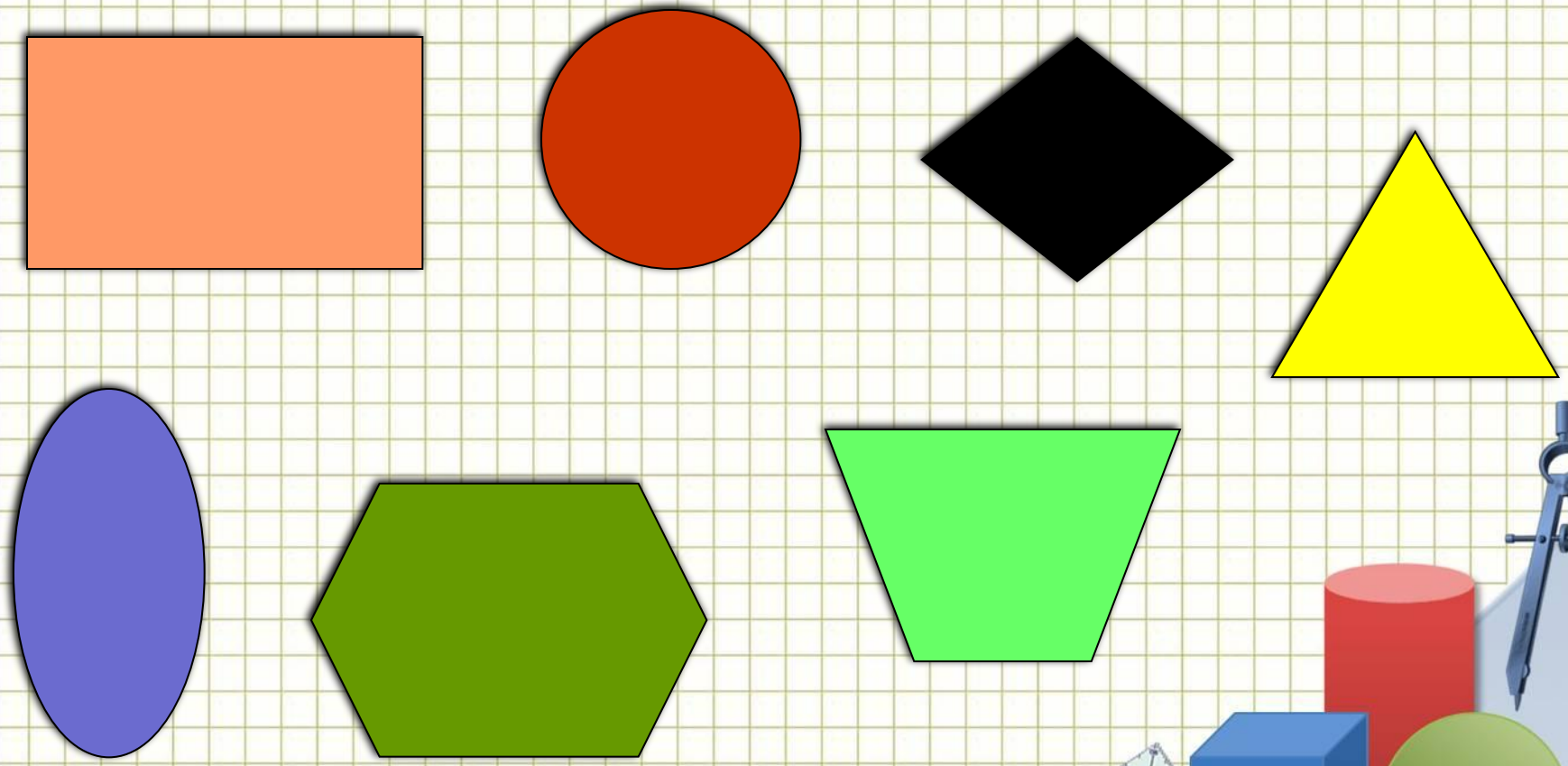

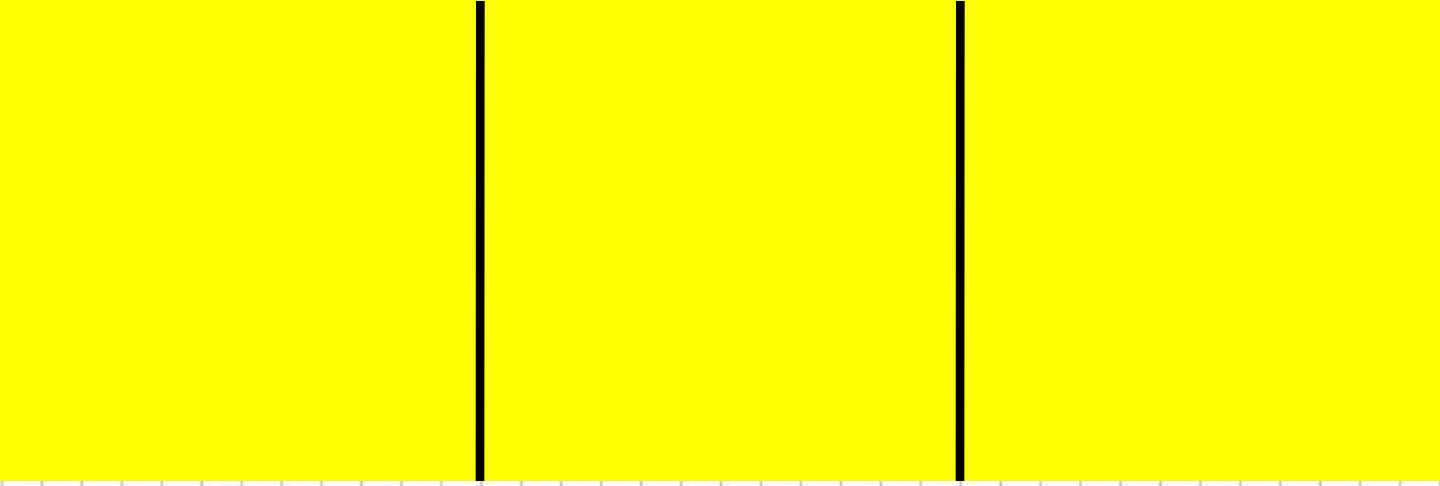

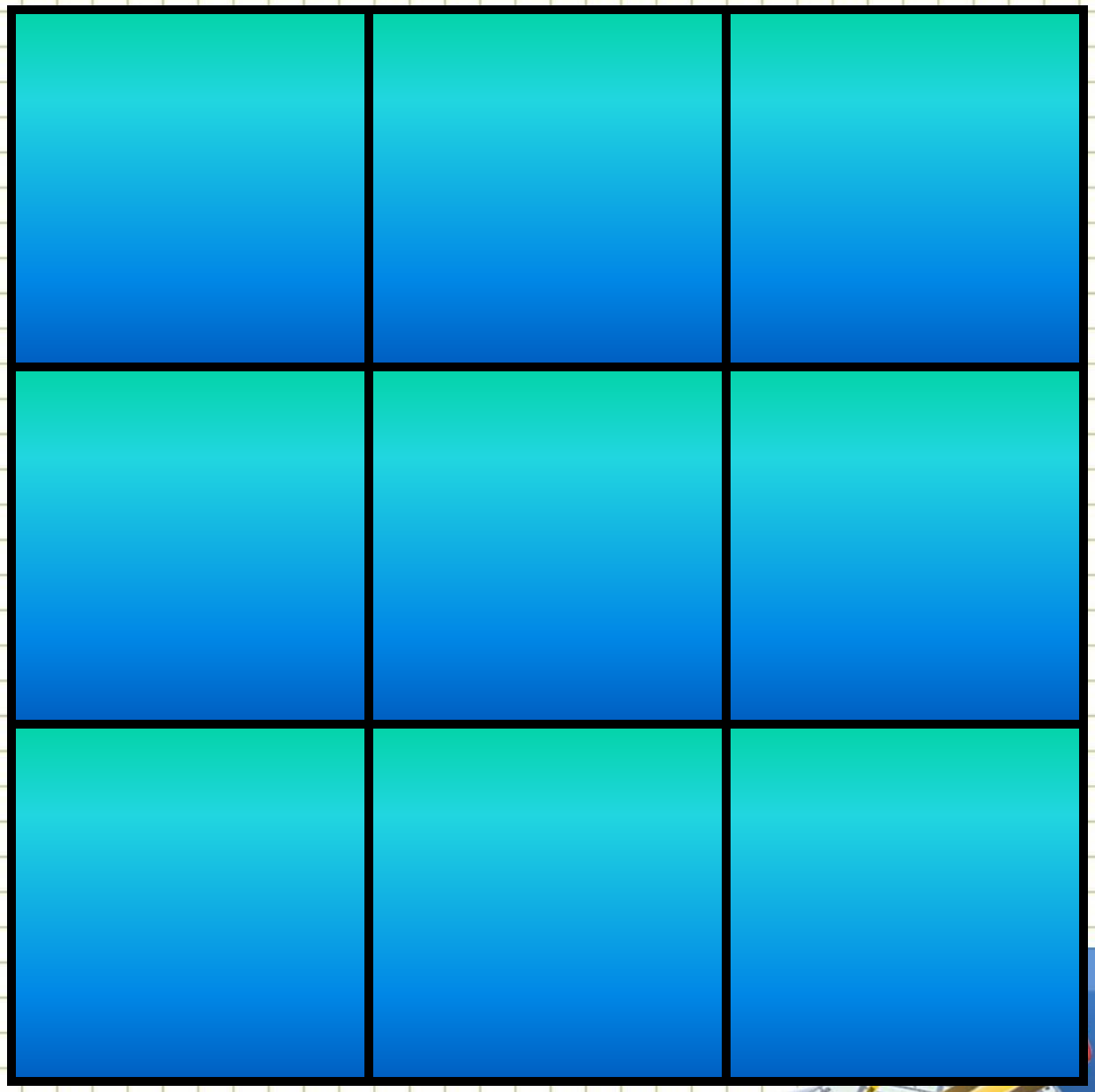

# Рефлексия

Кому было понятно и все получилось, кто может научить другого -

Кто затруднялся - было понятно, но не получилось -

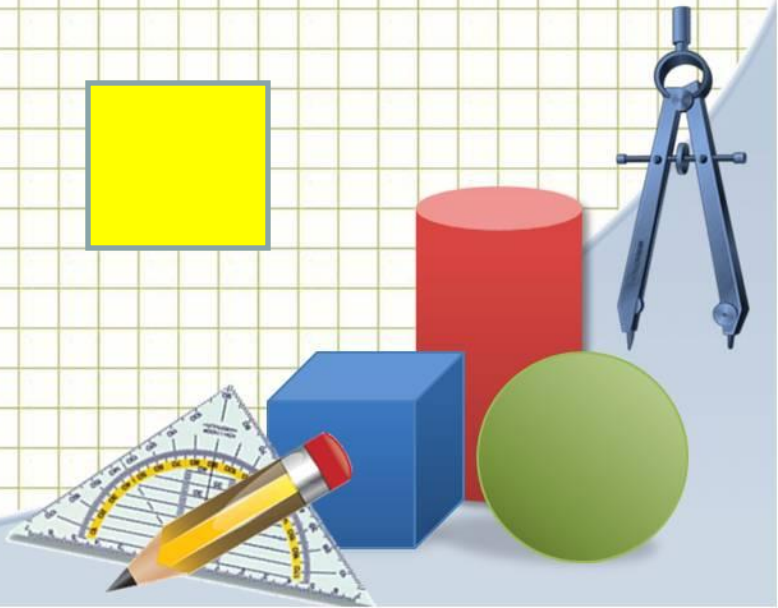

# Домашнее задание

– учебник с.**93** № **279**,
тпо с.**54**

– учебник с.**92** № **278**,
тпо с.**55**

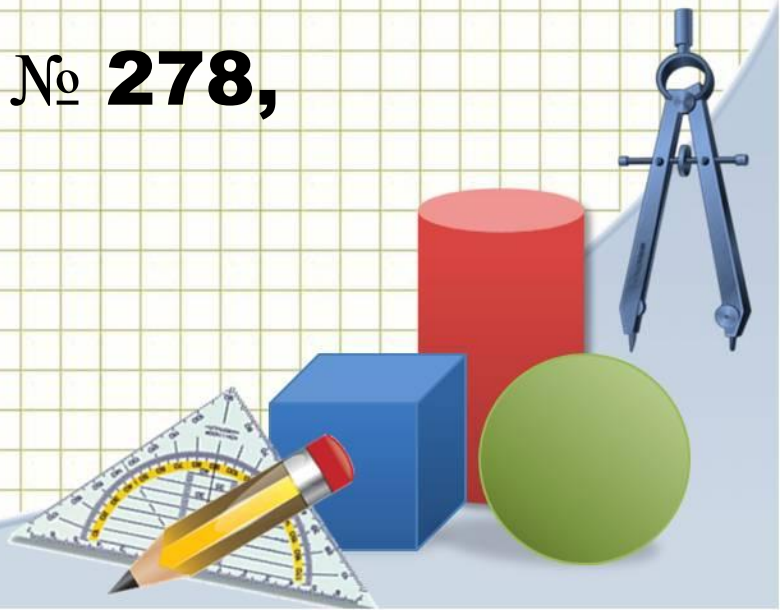

# *Спасибо за урок!*

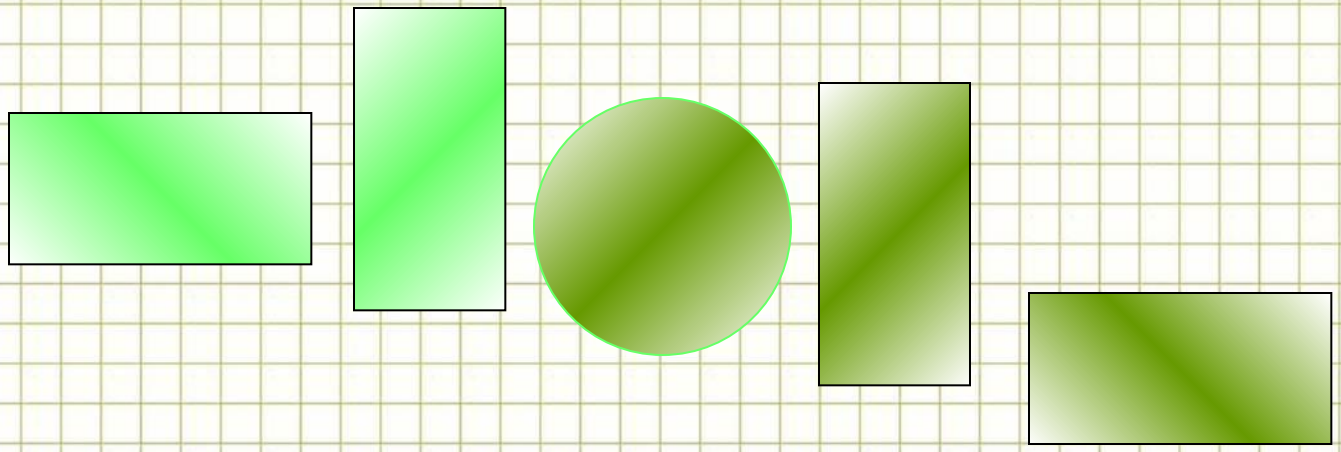

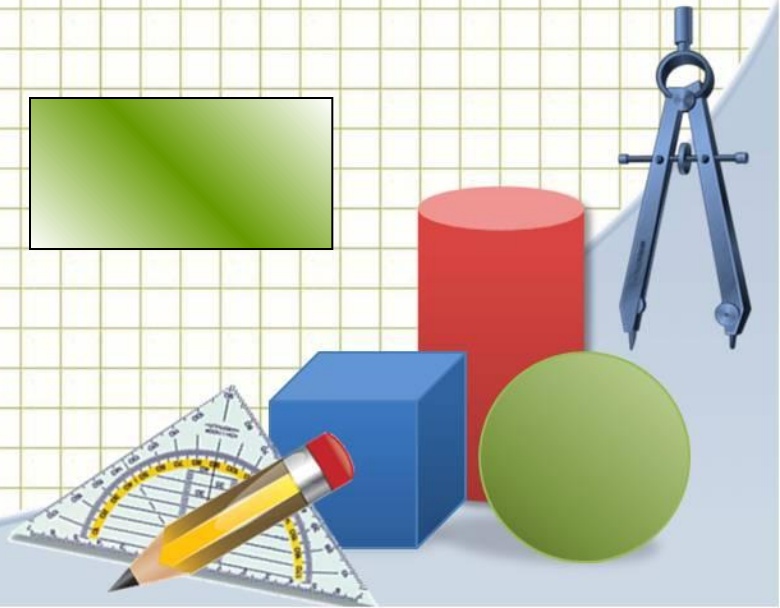