Первые действия с числами

Лоретц Анна Васильевна, учитель начальных классов,
МОУ «СОШ №17», г. Краснотурьинск,
Свердловская область

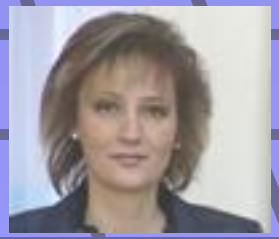

pptcloud.ru

7 - 2	6 +1
9 - 1	5 + 2
6 - 3	2 + 3
4 - 4	7 + 0
8 – 2	8 + 2
6 – 0	6 + 3
5 – 1	4 + 2
7 – 3	0 + 3
4 – 2	1 + 3
3 – 2	3 + 3
10 - 3	9 + 1

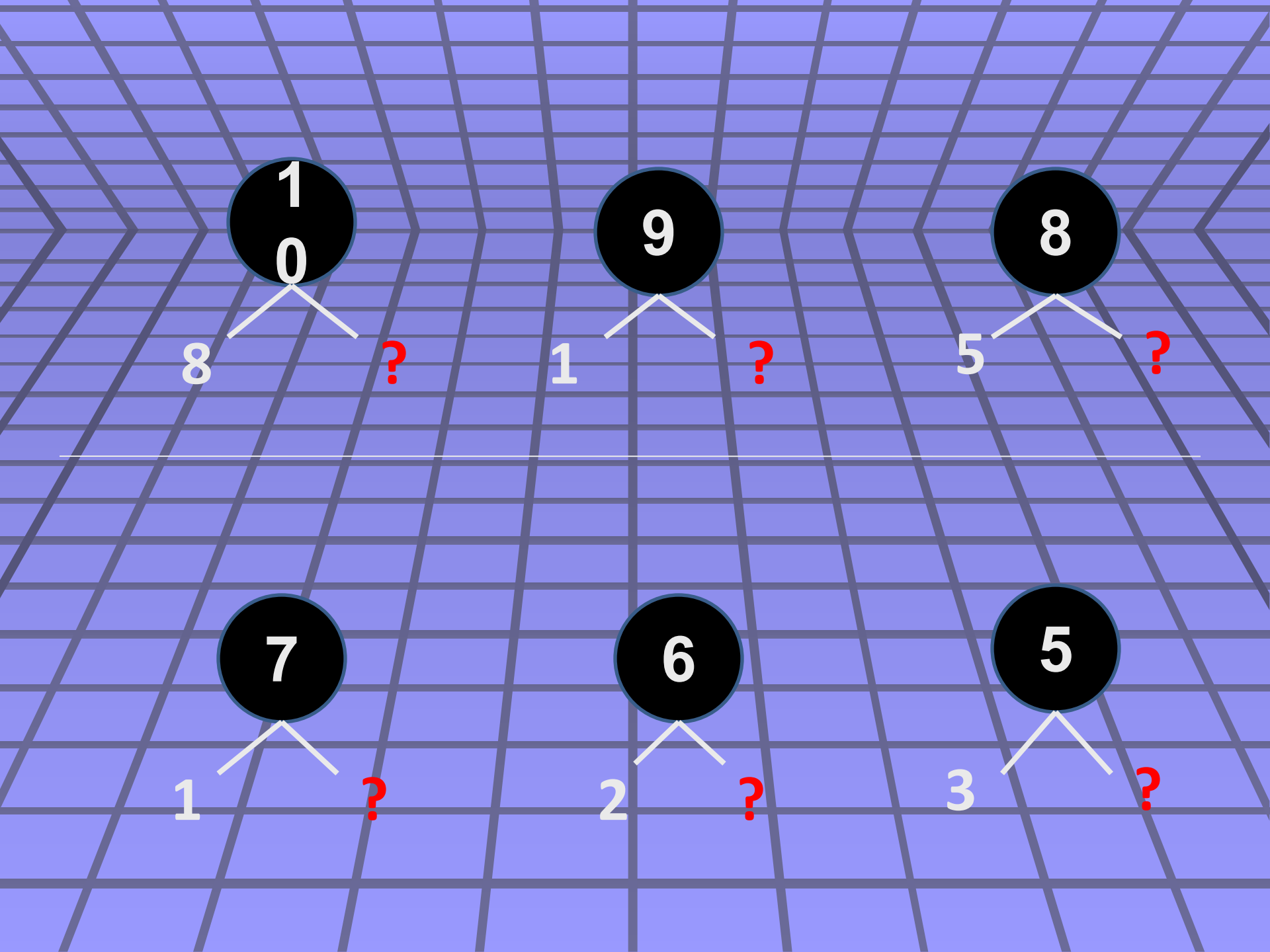
10
8
?
9
1
?
8
5
?
7
1
?
6
2
?
5
3
?

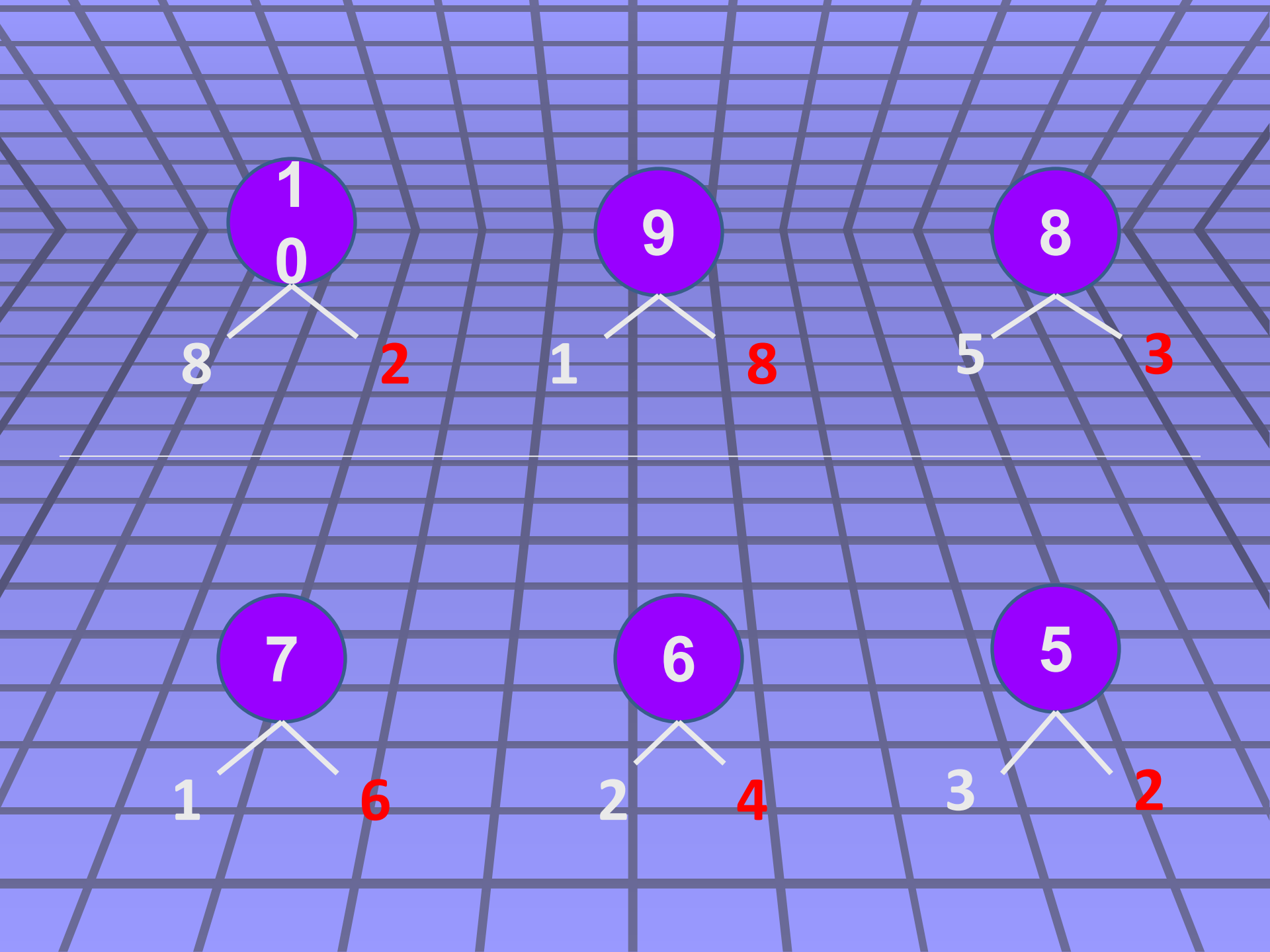
10
8
2
9
1
8
8
5
3
7
1
6
6
2
4
5
3
2

7+2= ?

- 1= ?

- 2= ?

+ 0= ?

6

Путешествие в лес

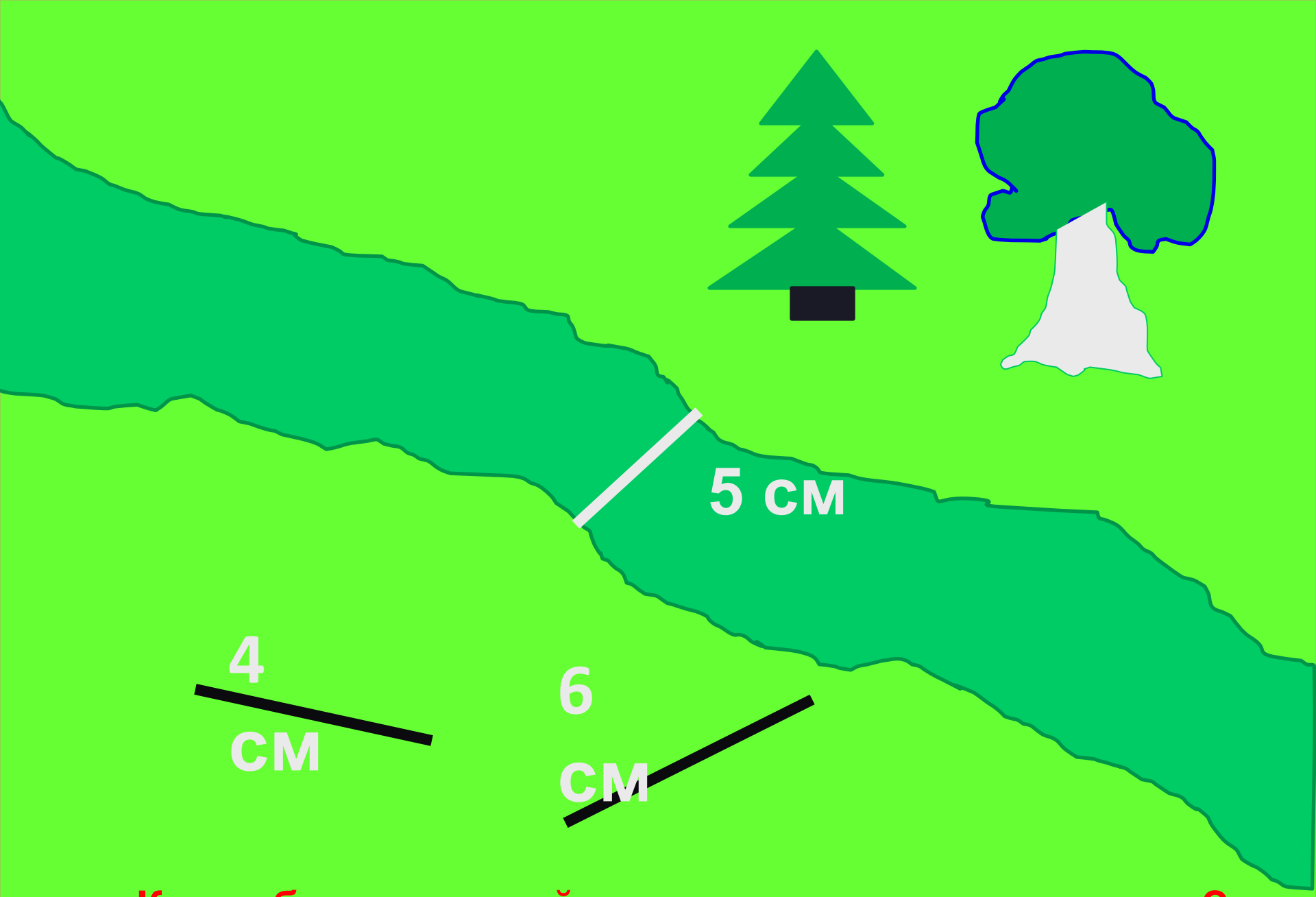

Какое бревно подойдет для мостика через речку?

Реши задачу:

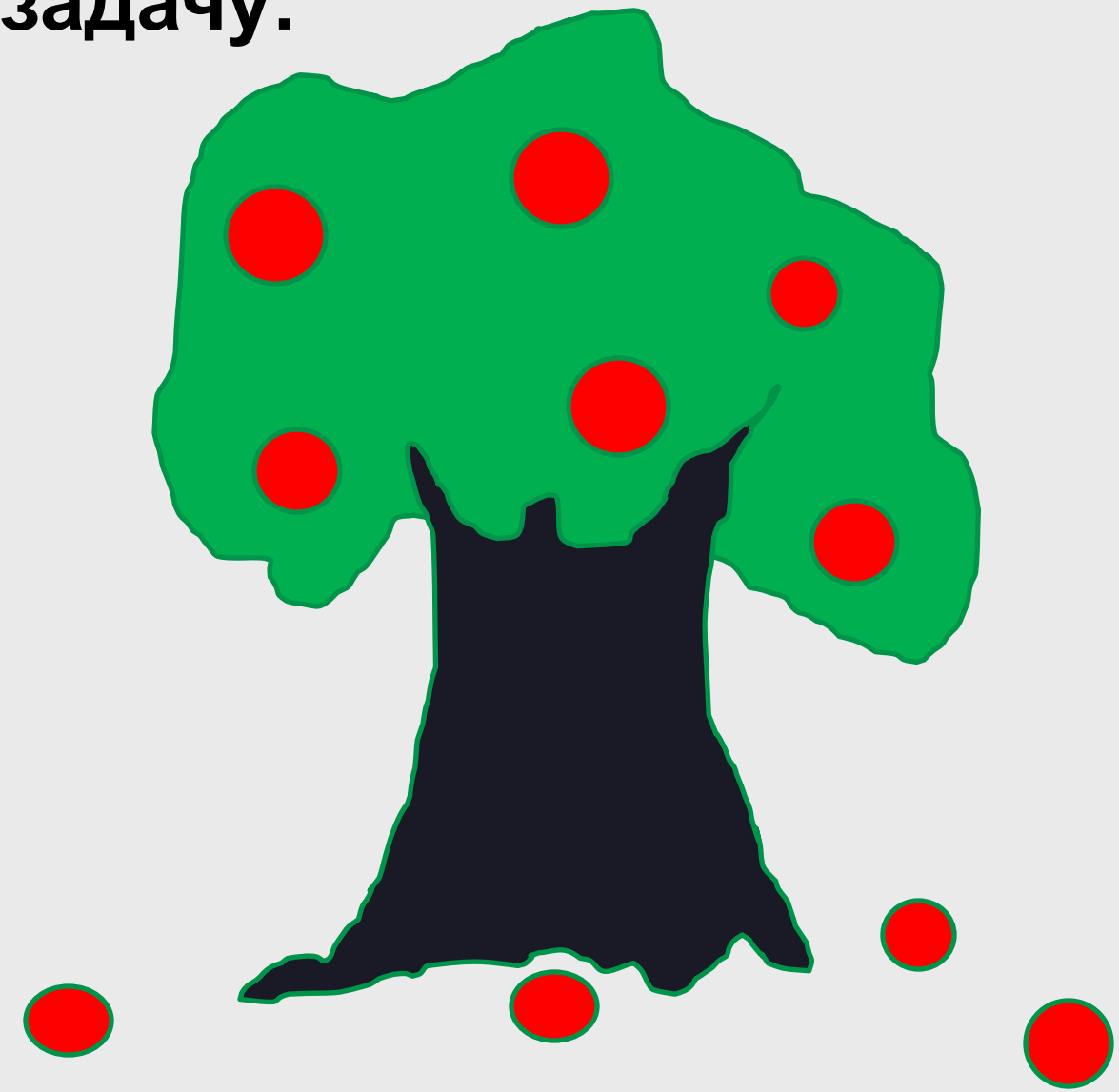

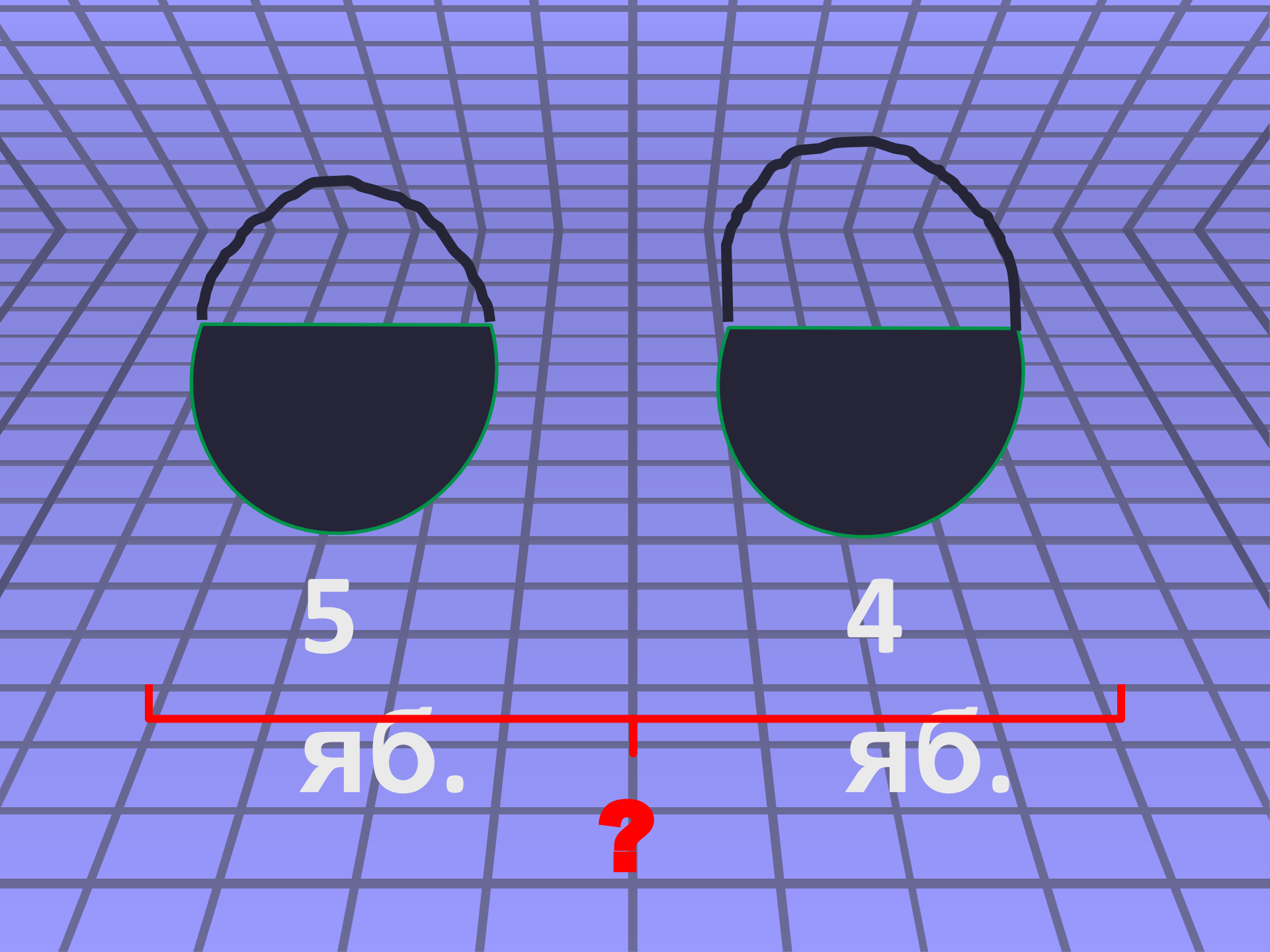

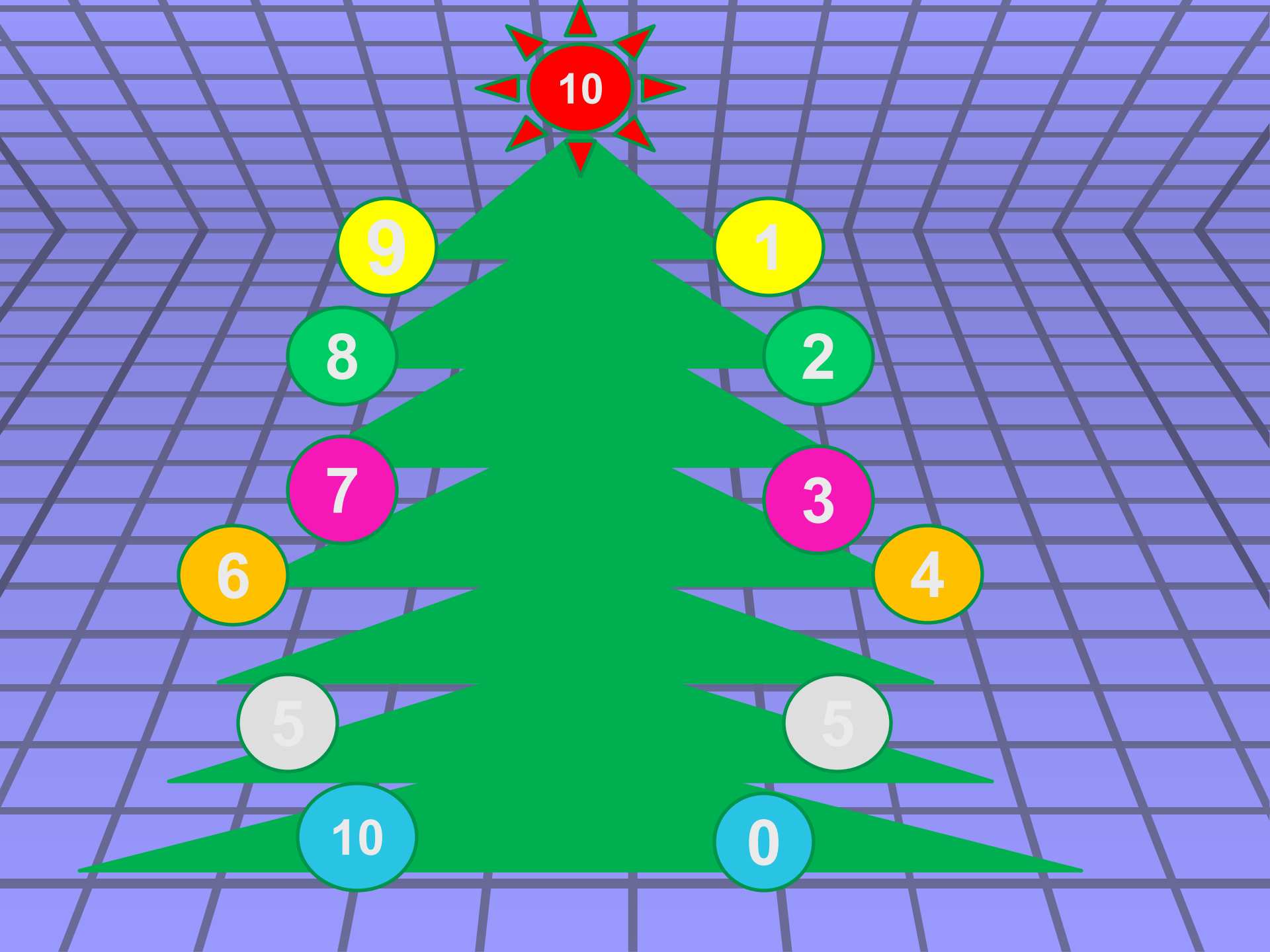

5
яб.
4
яб.
?

10
9
1
8
2
7
3
6
4
5
5
10
0

Назови фигуры:

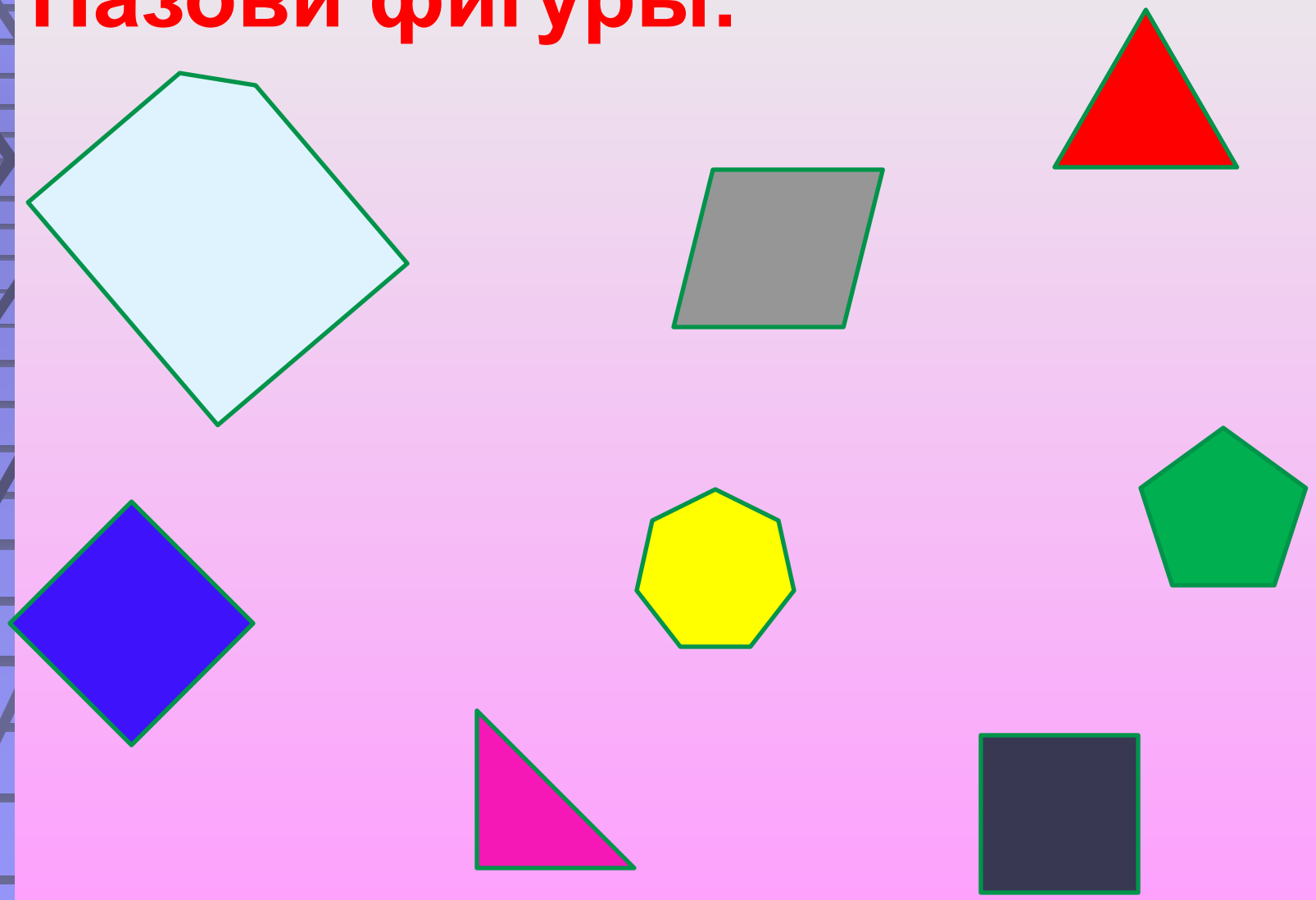

СПАСИБО ЗА ВНИМАНИЕ!