Фигураларны ата

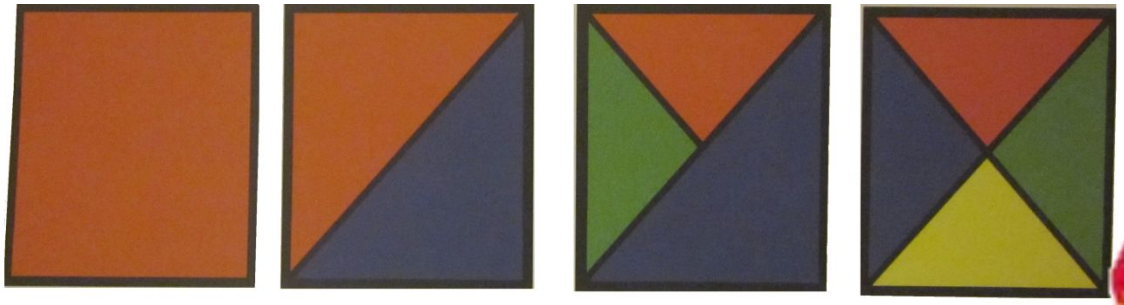

Фигураларны тап

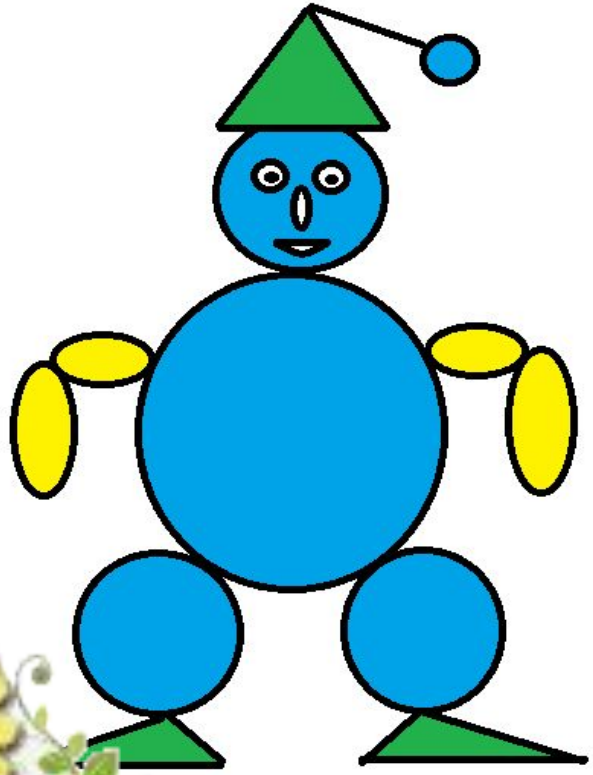

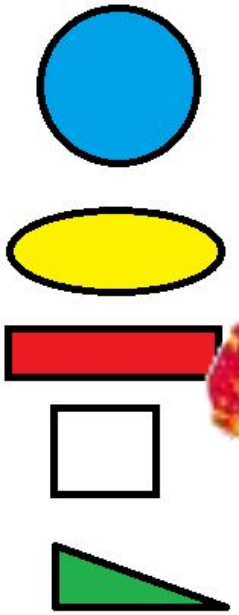

Зурлыклар

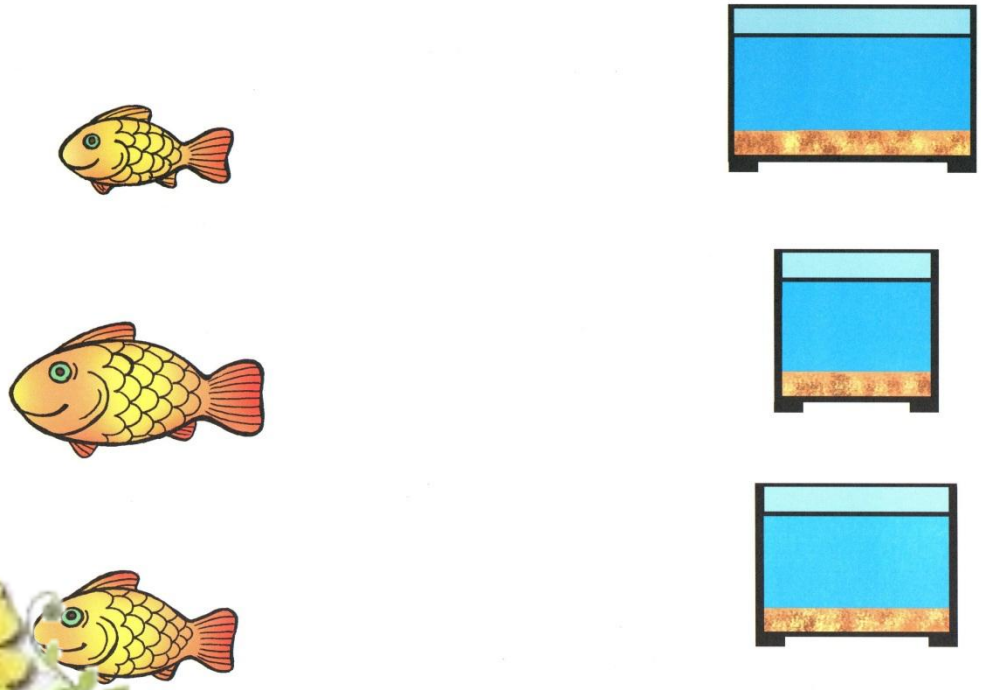

II-1

Фигураларны тап

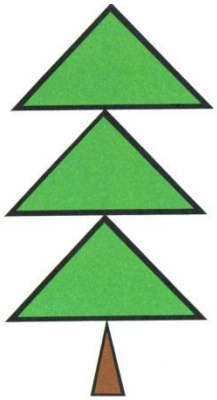

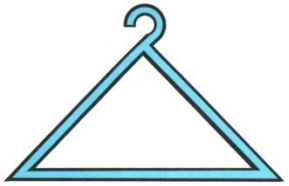

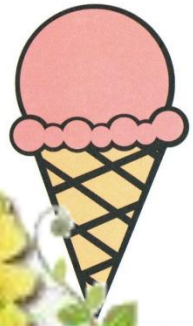

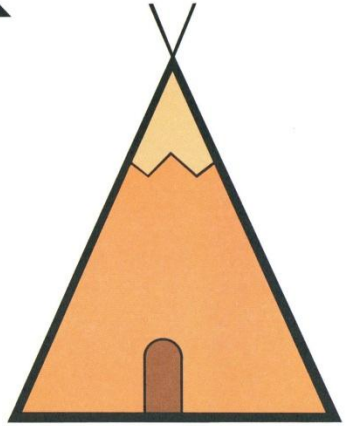

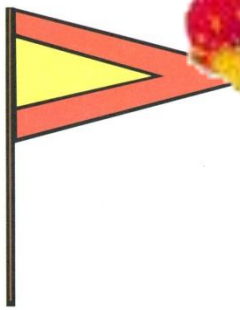

III-4

Саннарны дөрес куй

1 8 5 3 7

6 4 2 9

0

Мисалларны чиш

3+4=

10-5=

6-2=

2+7=

Билгеләрне куй

1 □ 8	6 □ 9	>
5 □ 2	2 □ 1	<
9 □ 7	3 □ 8	=
4 □ 3	5 □ 5	

Портрет

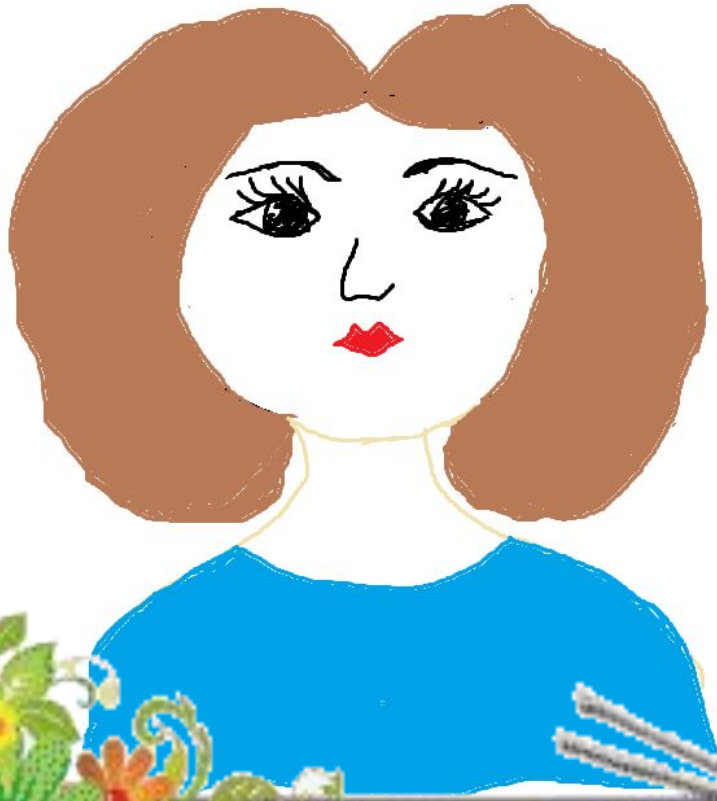