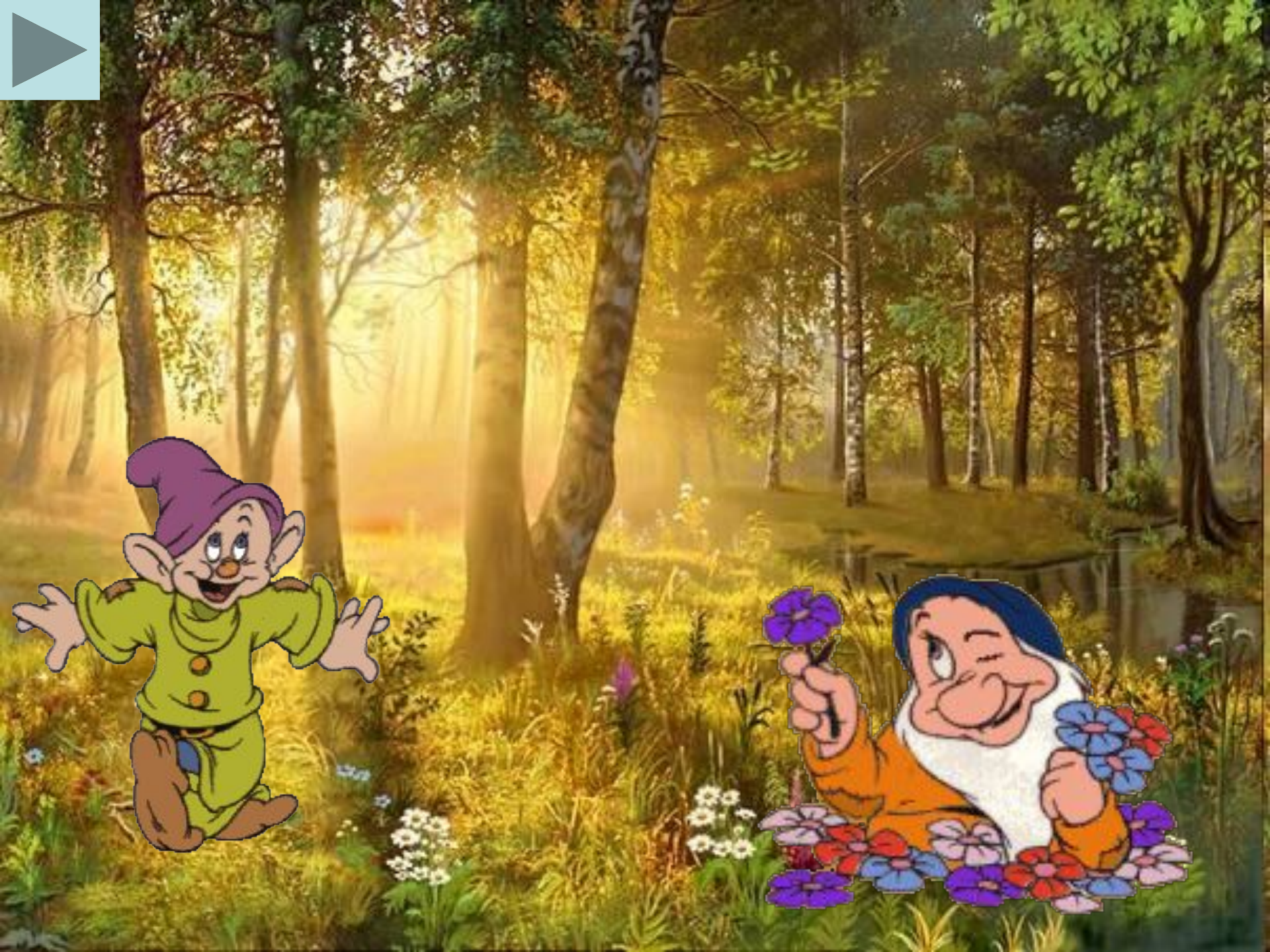

1 дес 9 ед

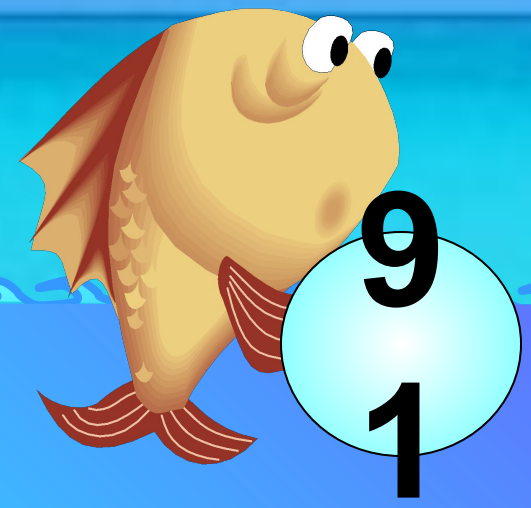

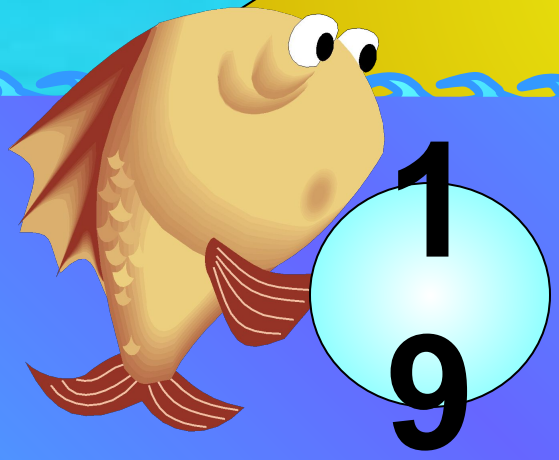

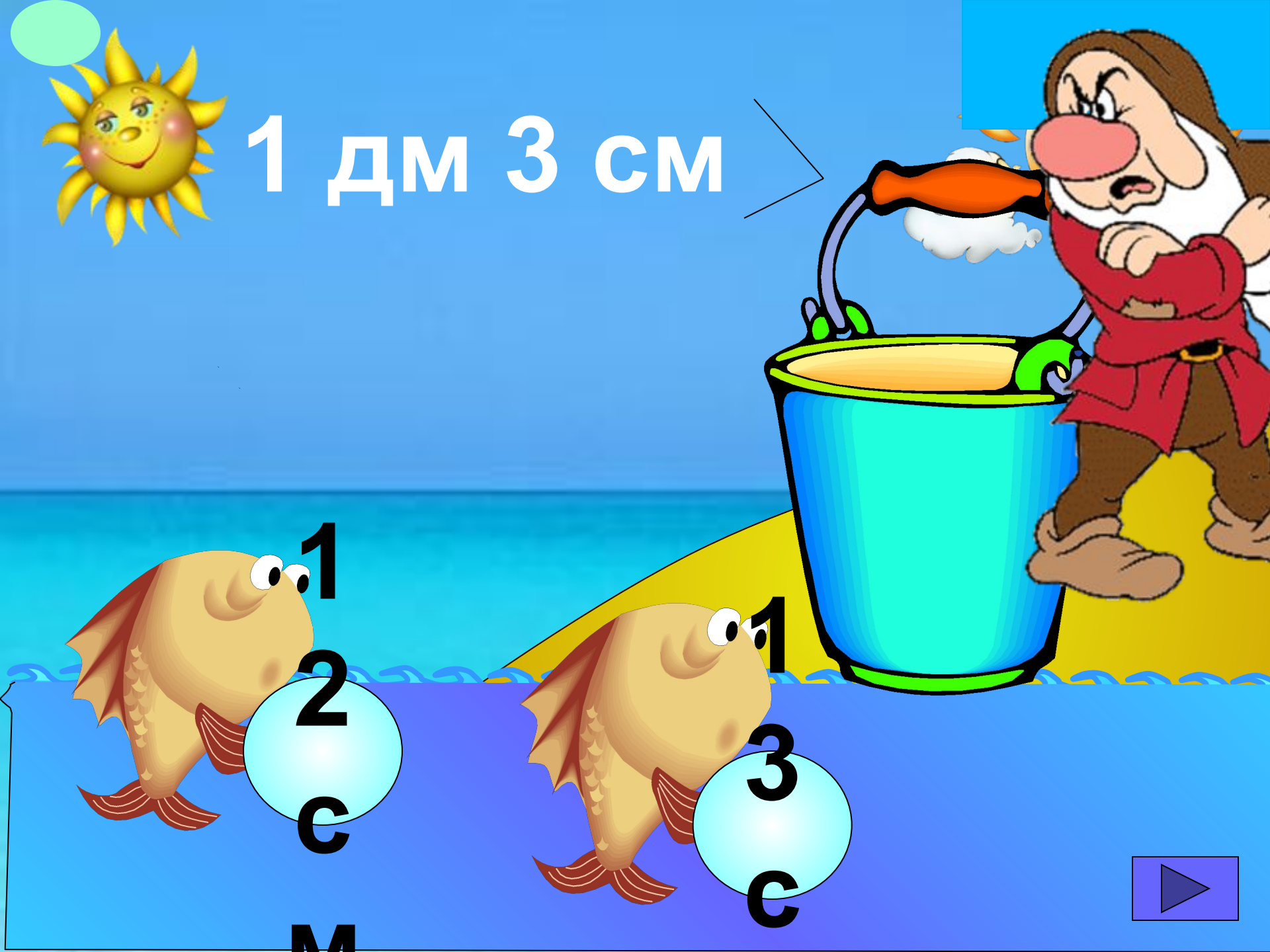
1 дм 3 см

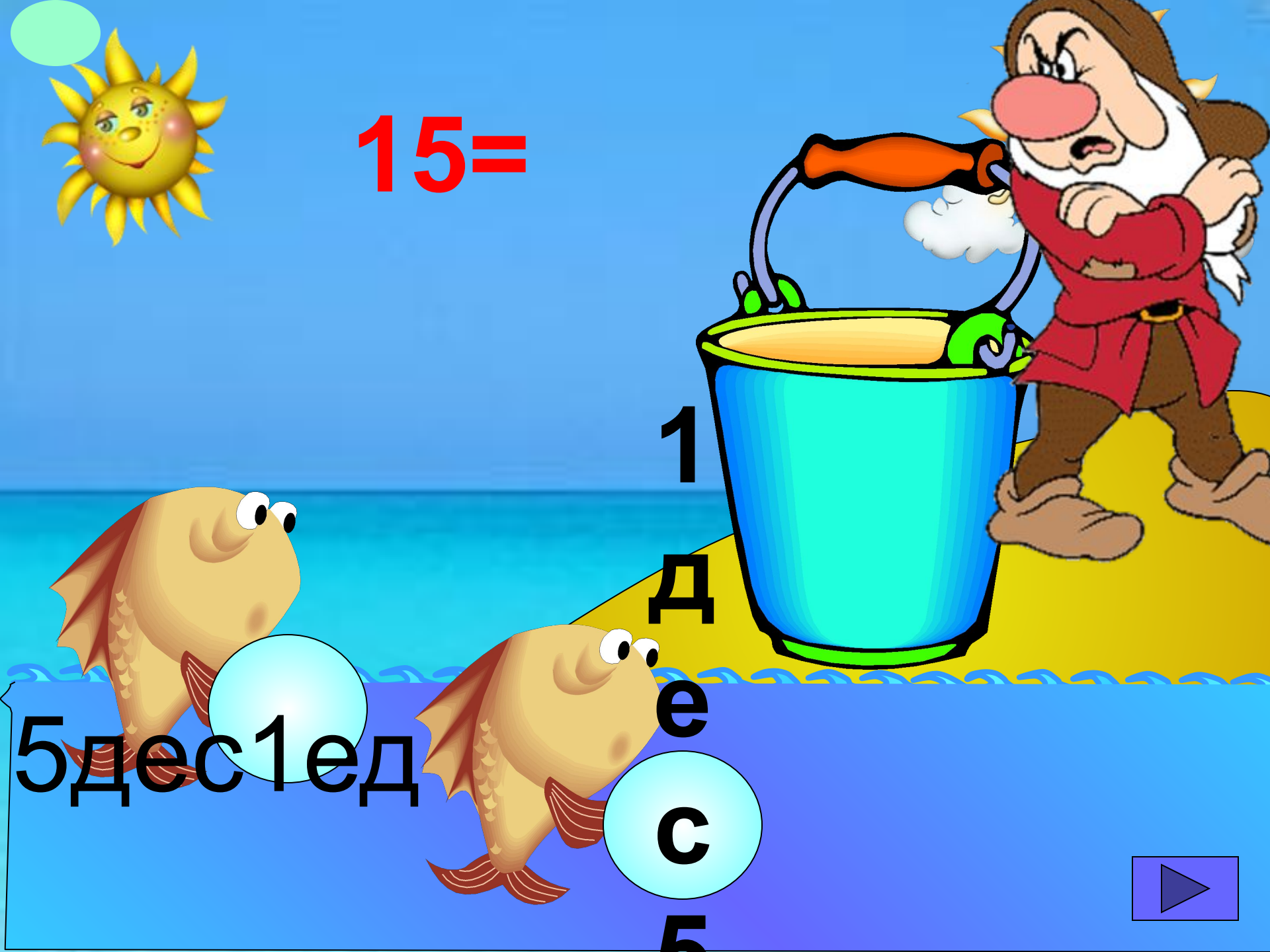

1
2
с
м
1
3
с

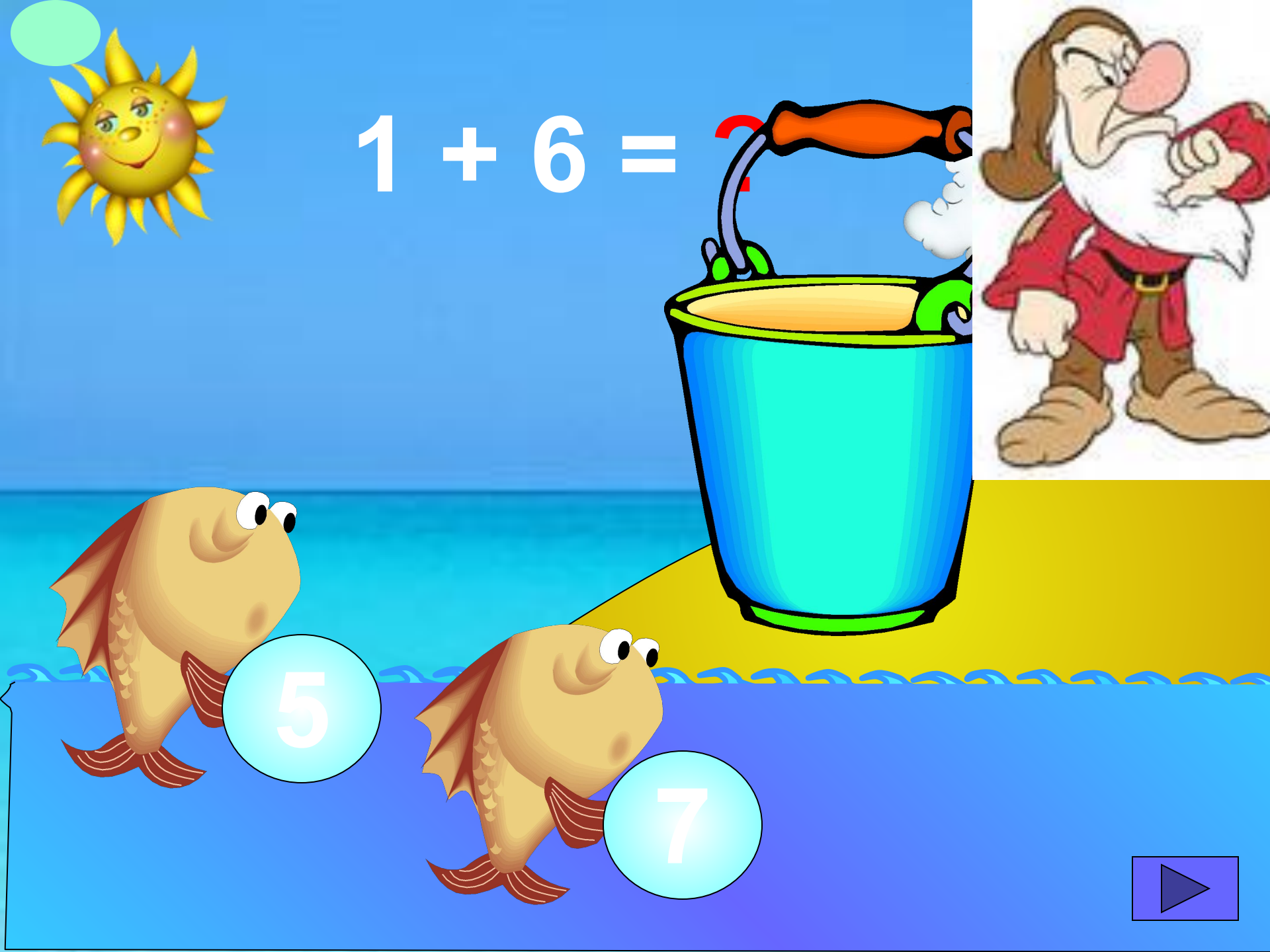

15=
1
д
е
с
5
5дес1ед

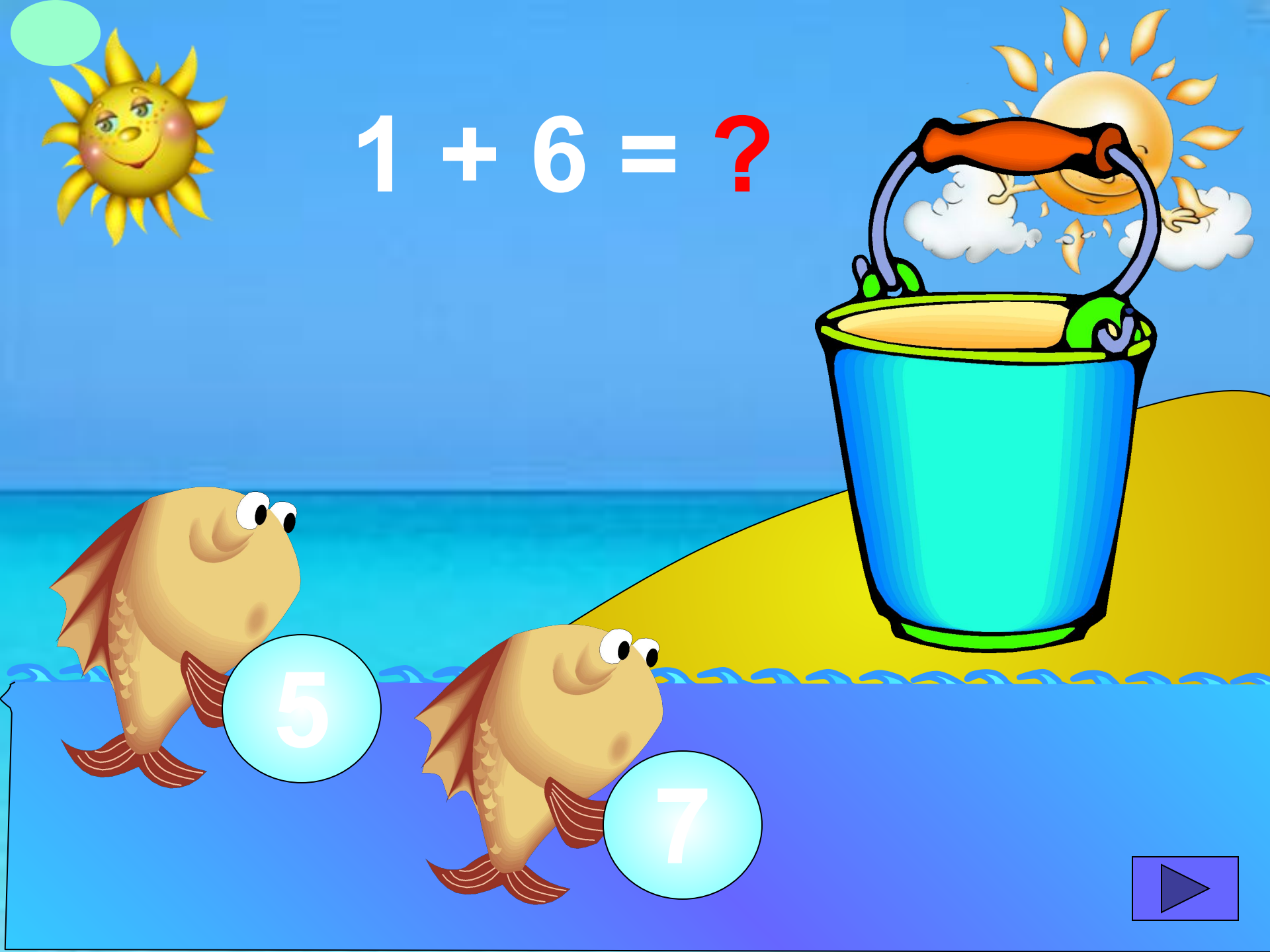

1 + 6 = ?
5
7

1 + 6 = ?
5
7

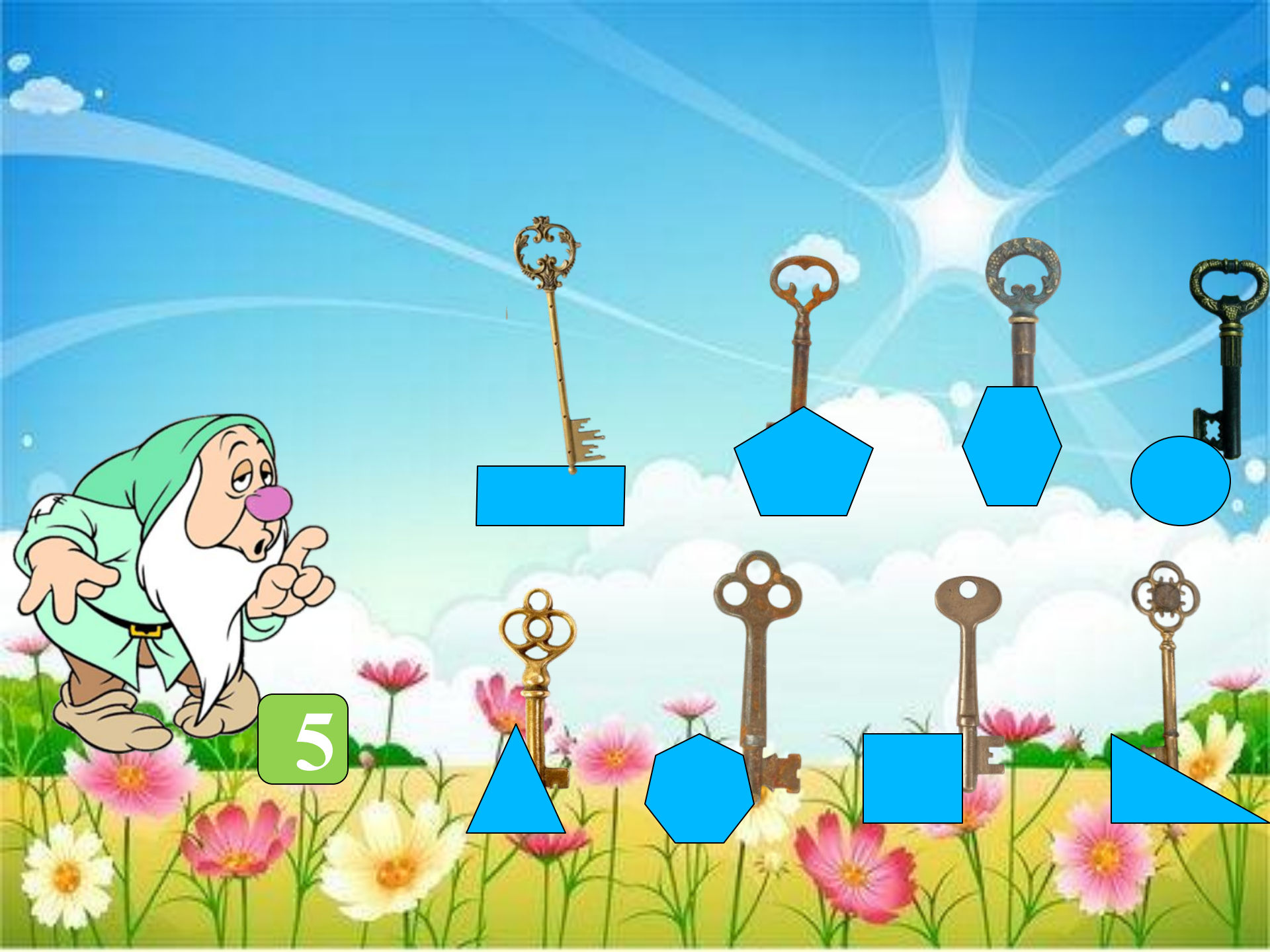
5

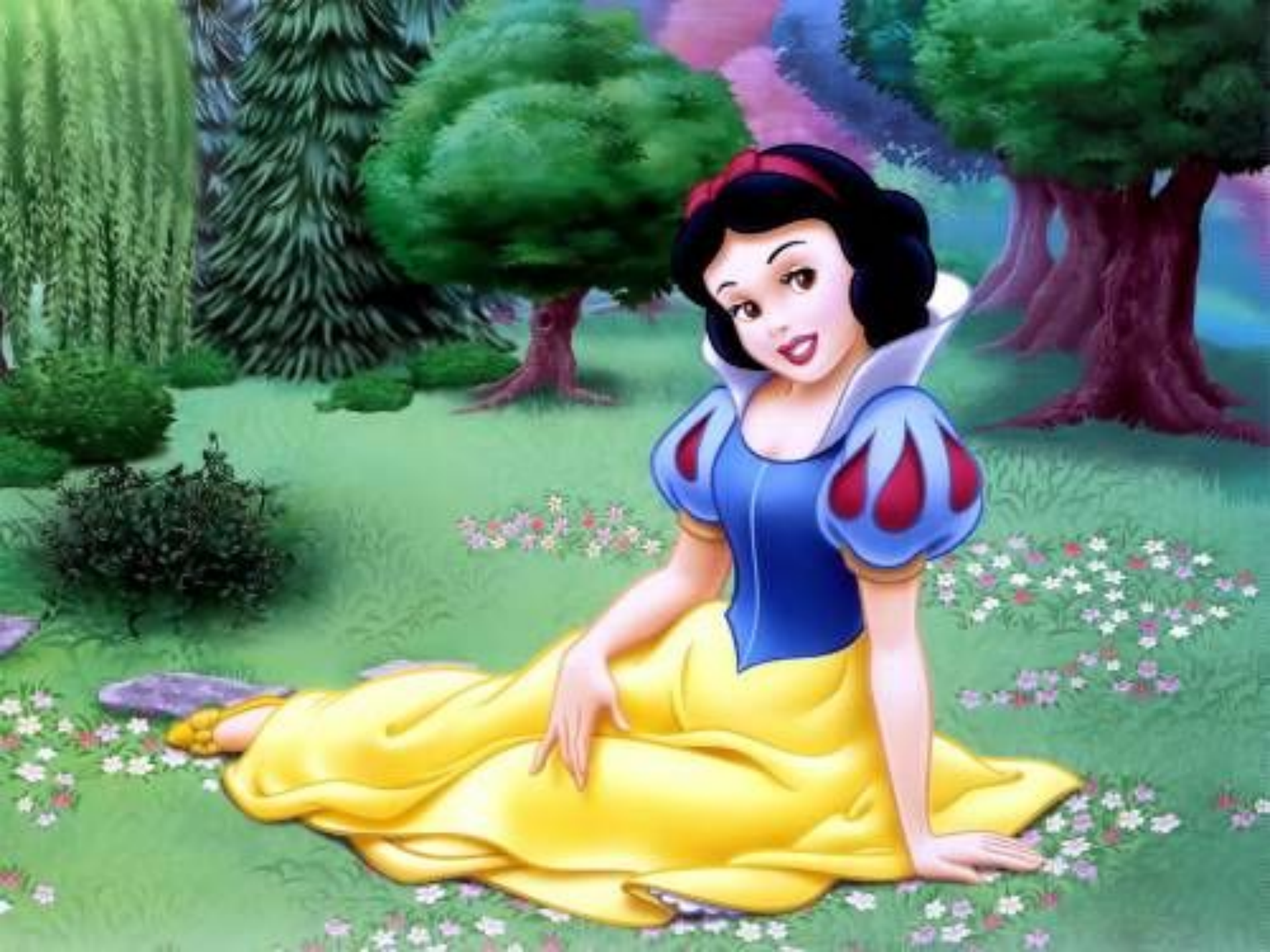