# А знаете ли вы

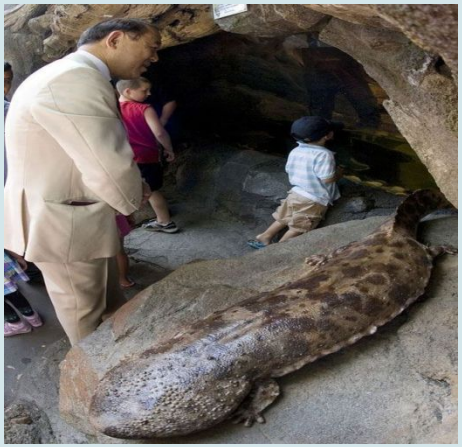

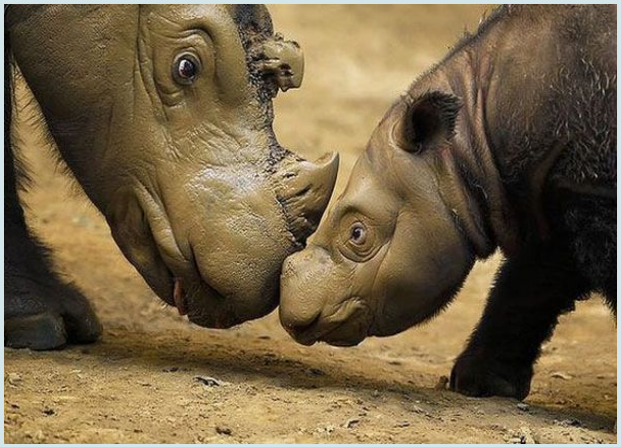

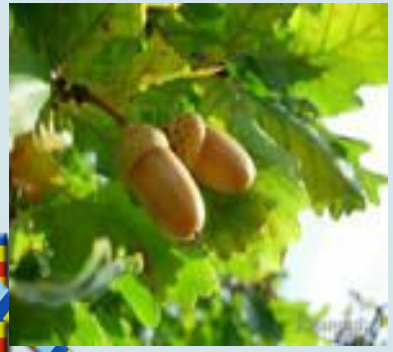

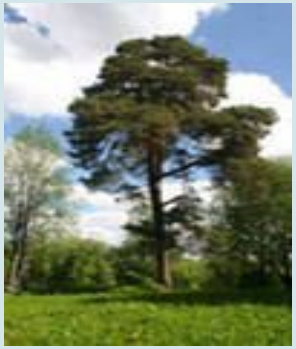

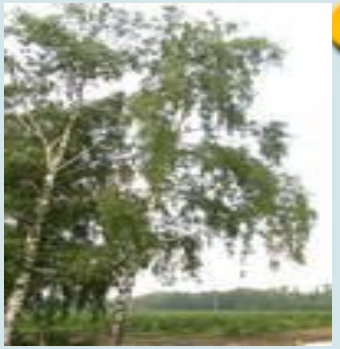

## 2 класс

# Название и запись трехзначных чисел

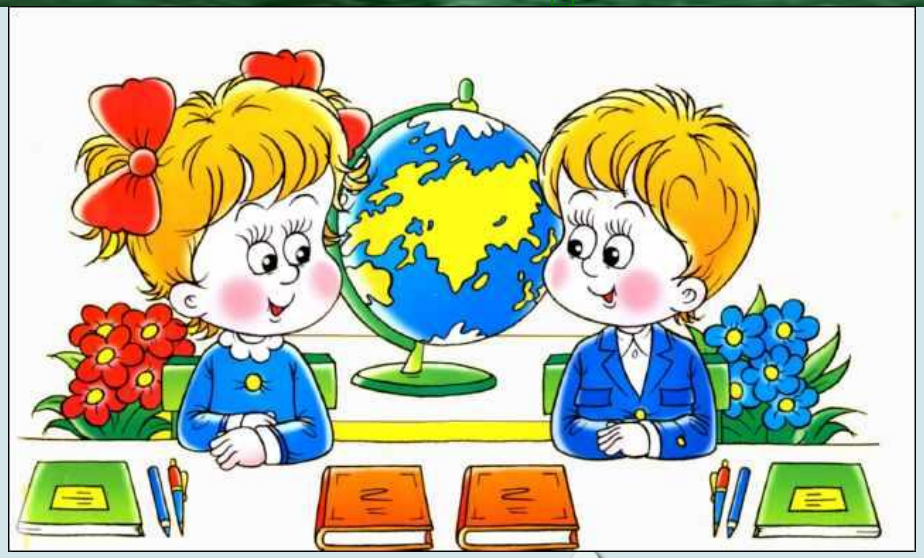

# Устный счёт

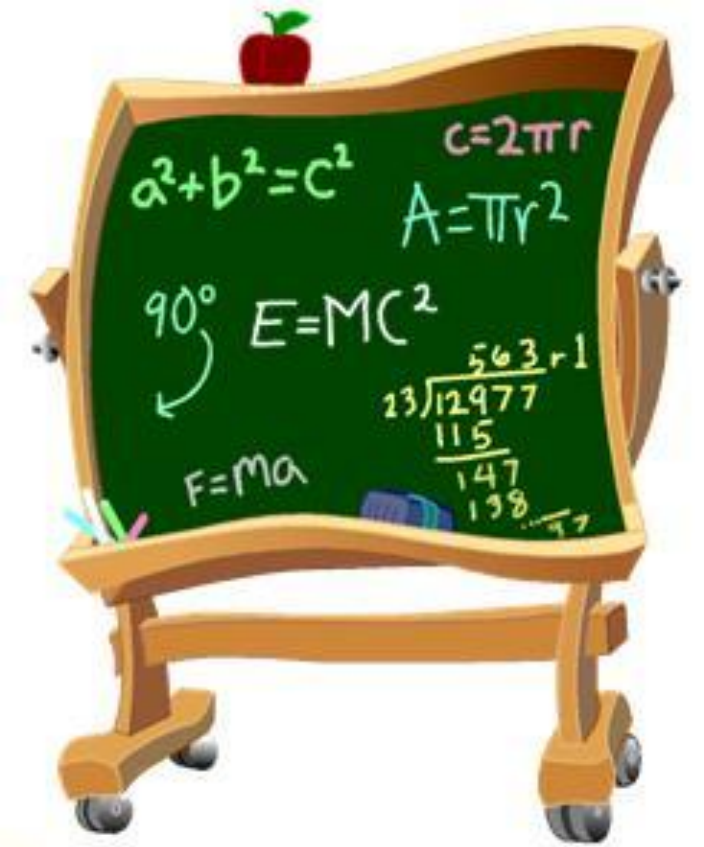

# Сосчитай

от 358 до 362

от 711 до 705

Назови последущее числа

579

699

Назови предыдущее числа

420

900

Прочитай числа:

237 750 906

Сколько сотен, десятков, единиц?

# Назови число, в котором

4 сотни, 5 единиц

7 сотен, 6 десятков

3 сотни, 4 десятка, 2 единицы

# Сравни числа:

36 ☐ 201

111 ☐ 9

430 ☐ 408

216 ☐ 629

# Запиши цифрами числа:

двести девяносто четыре

четыреста двадцать три

пятьсот шестьдесят

триста восемь

сто семьдесят девять

# Составь задачи

?

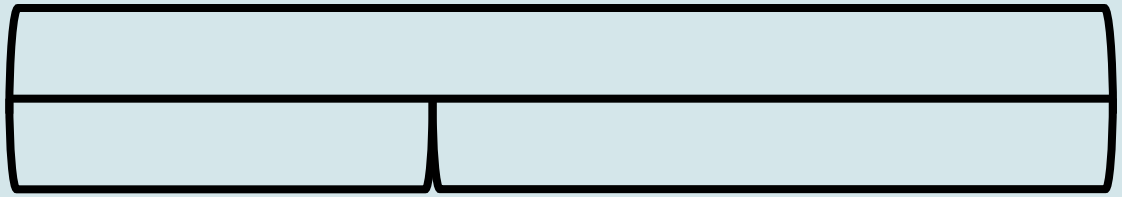

23 36

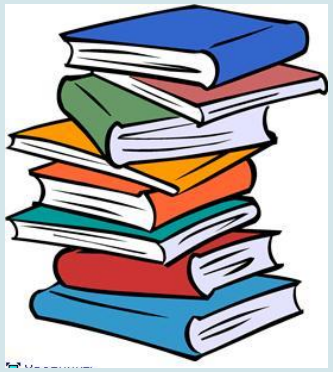

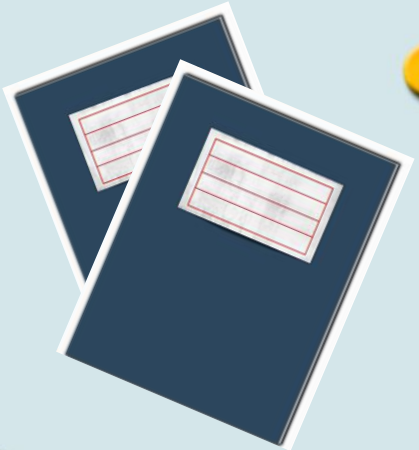

# Составь задачи

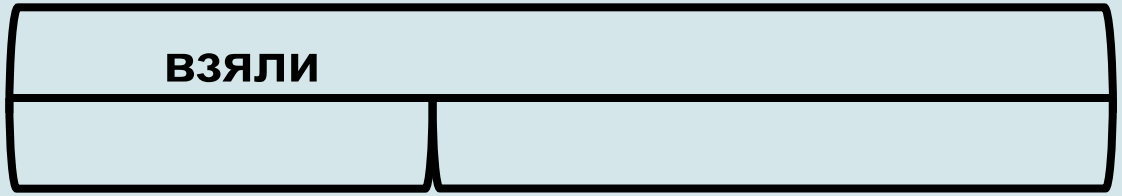

56 + 14

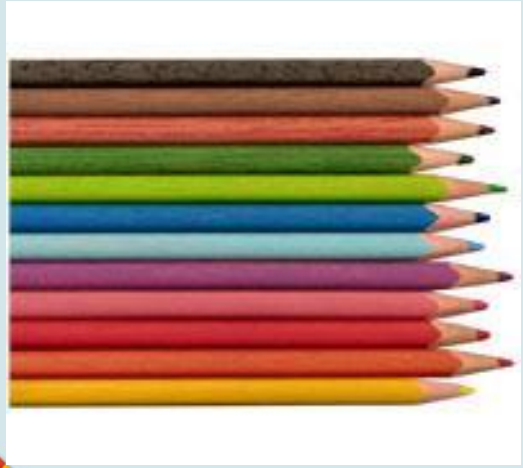

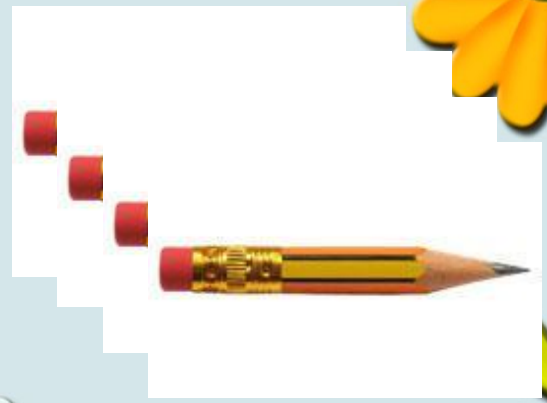

29 ?

# Зарядка

# Работа в тетради

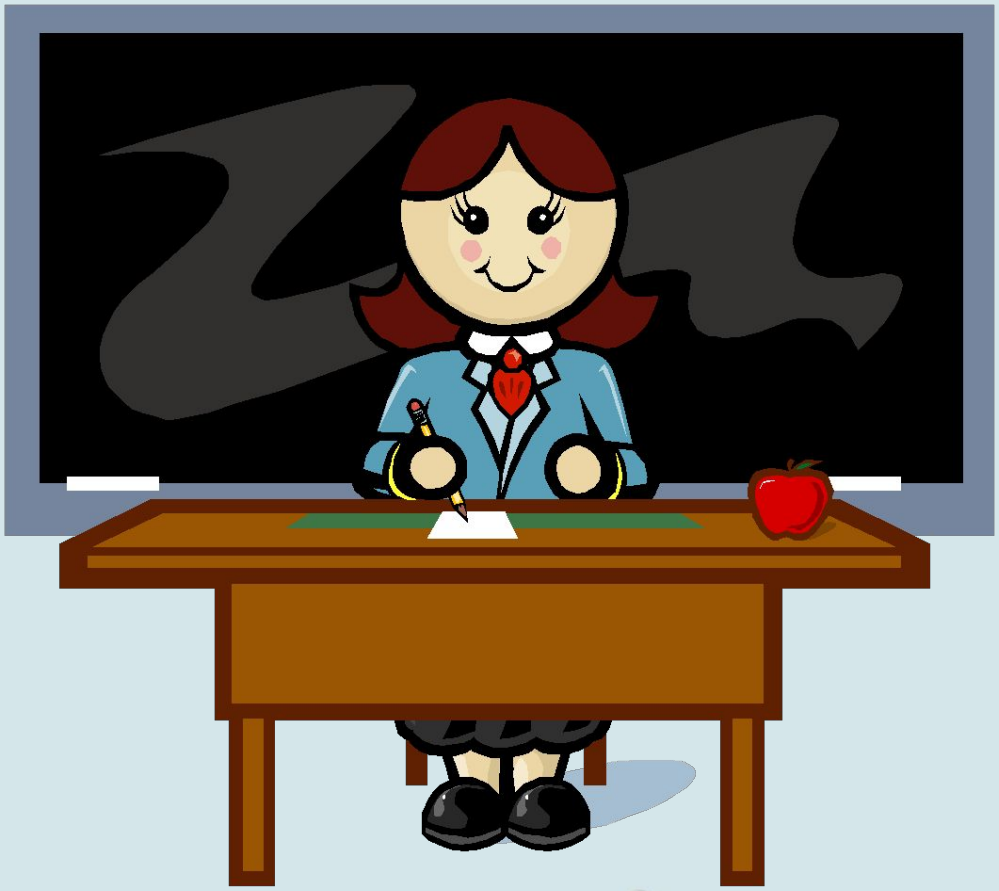

# Продолжить цепочки

2,4,…

200, 400,…

# Самостоятельная работа

| Сотни | Десятки | Единицы | Число |
|---|---|---|---|
| 2 | 9 | 4 | |
| 4 | 2 | 3 | |
| 5 | 6 | 0 | |
| 3 | 0 | 8 | |
| 1 | 7 | 9 | |

# Проверь себя

294,423,560,308,179

568= с д е = д е = е

904= с д е = д е = е

780= с д е = д е = е

# Проверь себя

**568= 5 с  6 д 8  е =56д8 е= 568е**

**904= 9 с 0д 4 е =90д 4е=904е**

**780= 7с 8д 0 е = 78д 0е=780е**

***В гирлянде 20 жёлтых лампочек, синих на 6 больше, а зелёных столько же, сколько жёлтых. Поставь вопрос и реши задачу.***

# Выбери схему к условию задачи

- а)

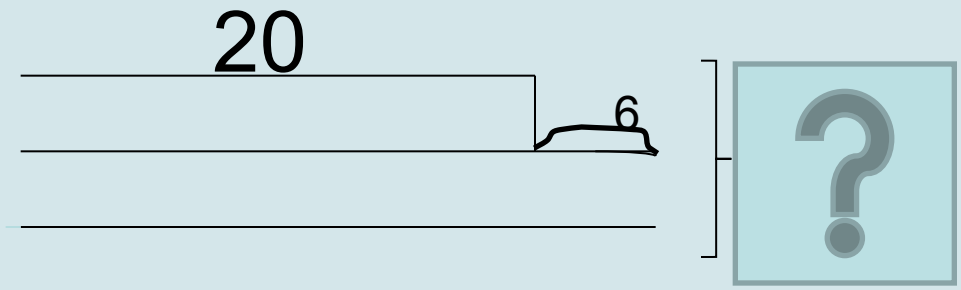


- б)

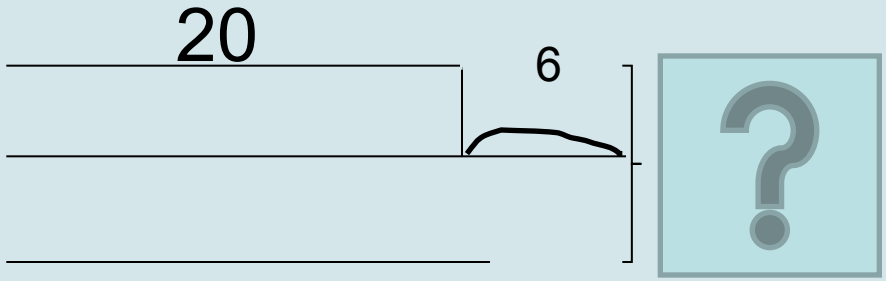

# Молодцы!

# Итог урока

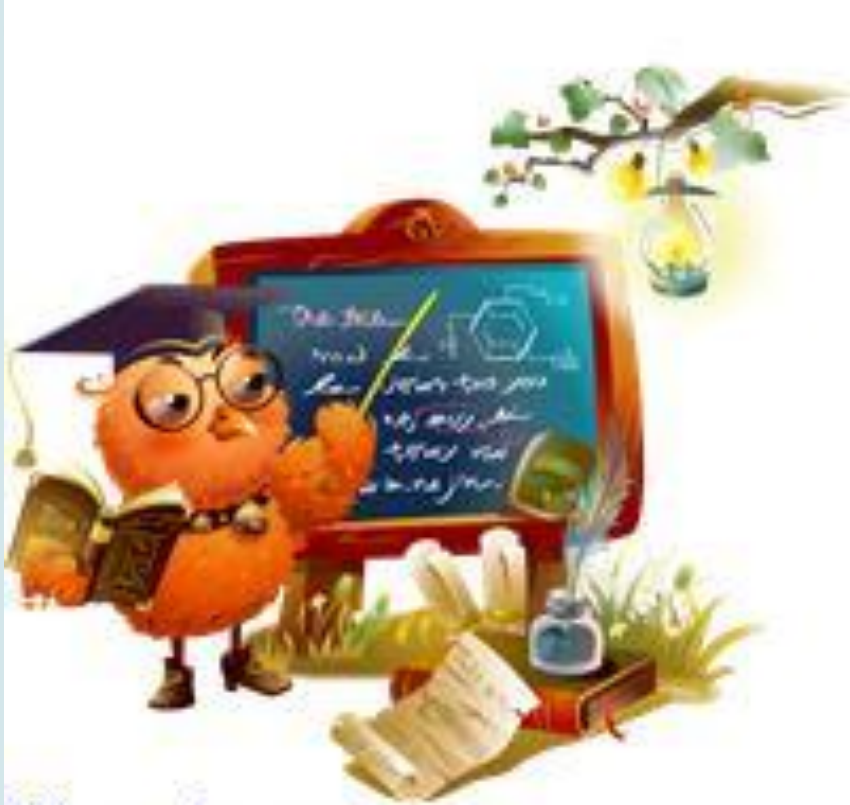