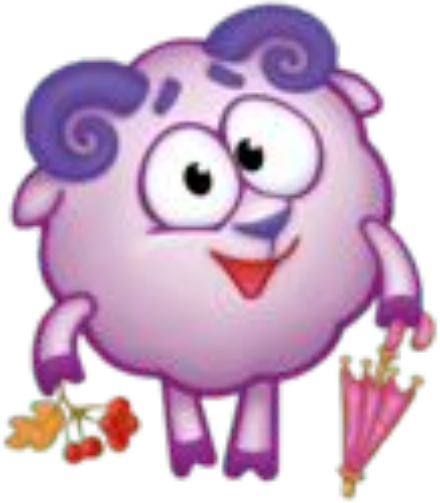

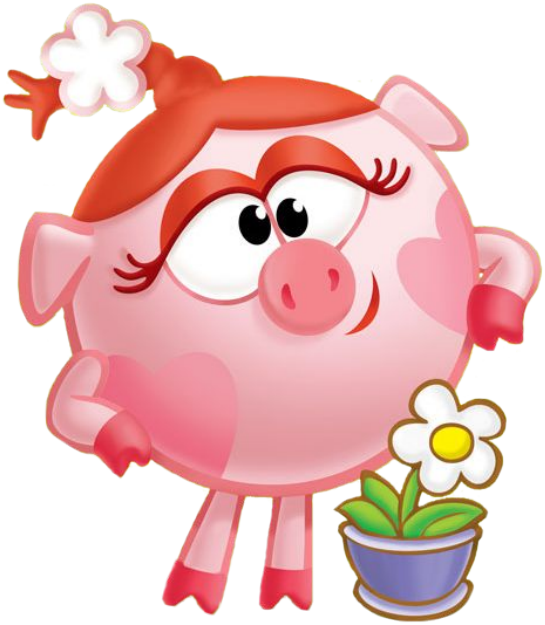

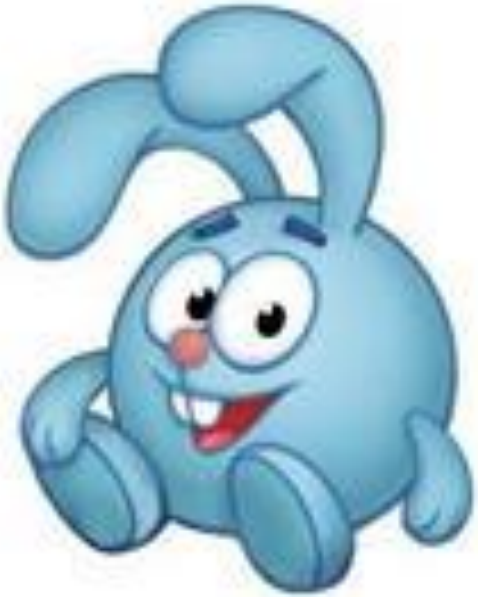

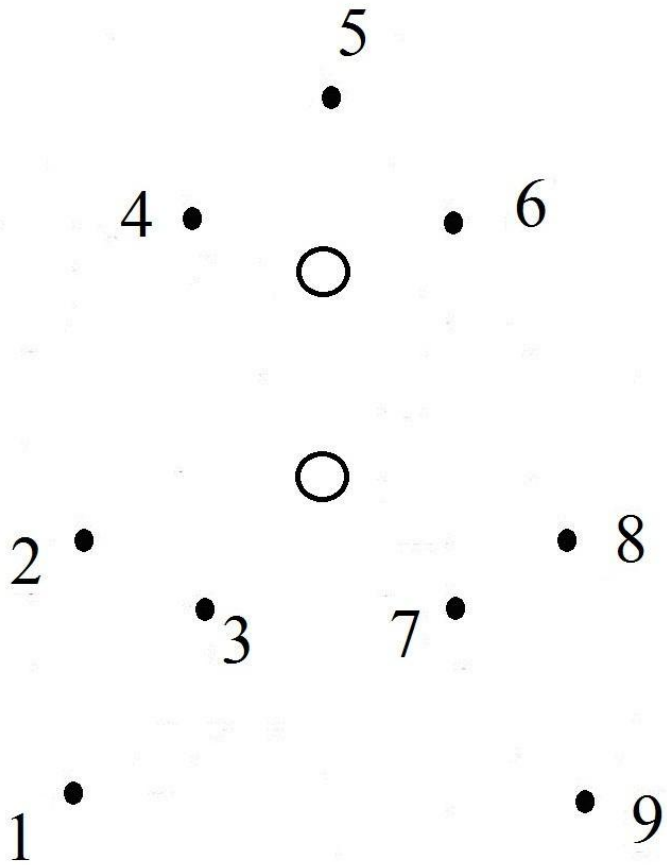
5
4
6
2
8
3
7
1
9

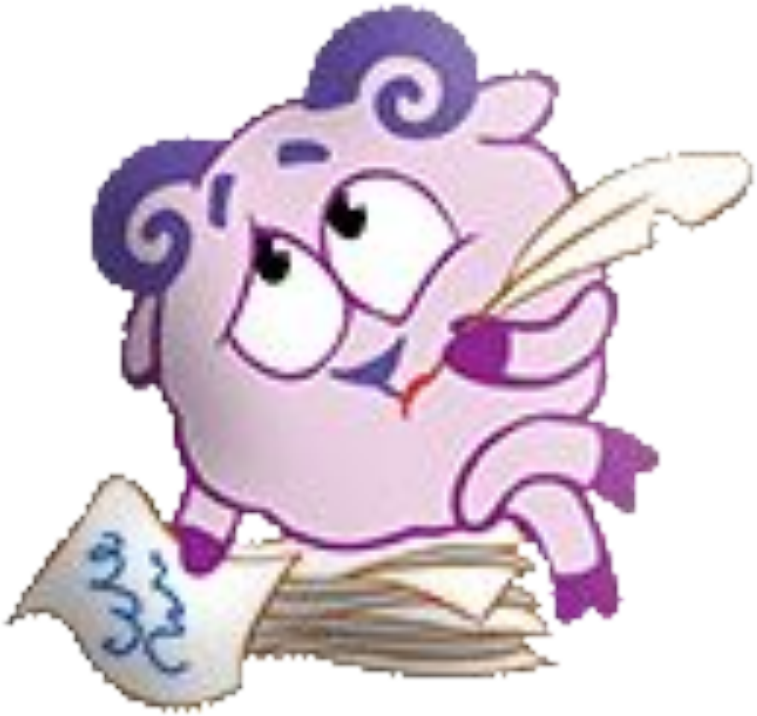

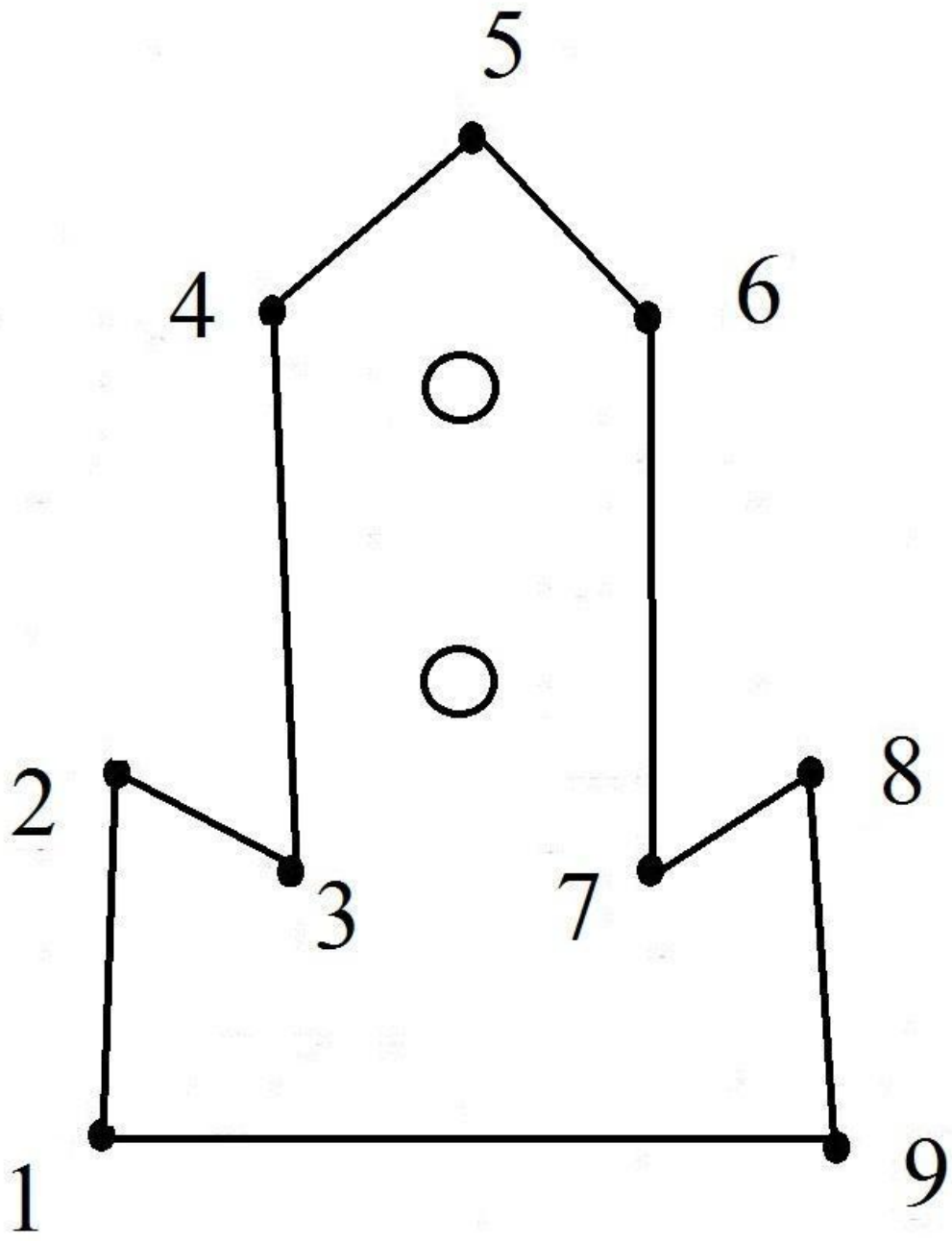
5
4
6
2
8
3
7
1
9

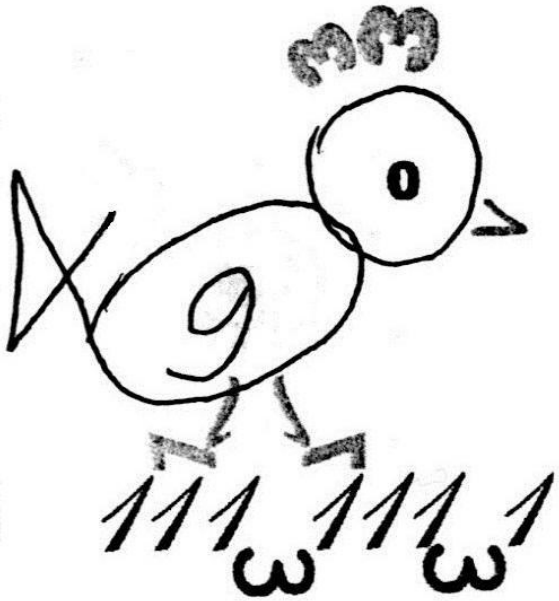

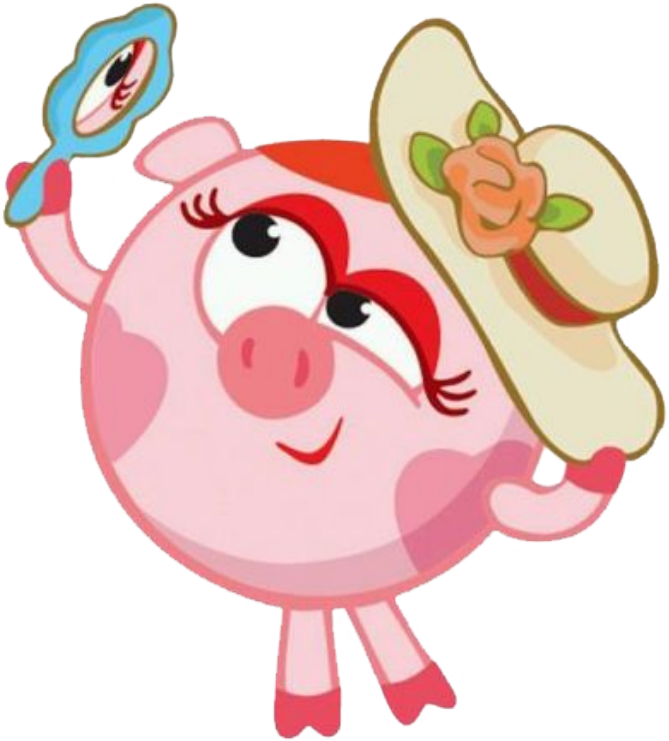

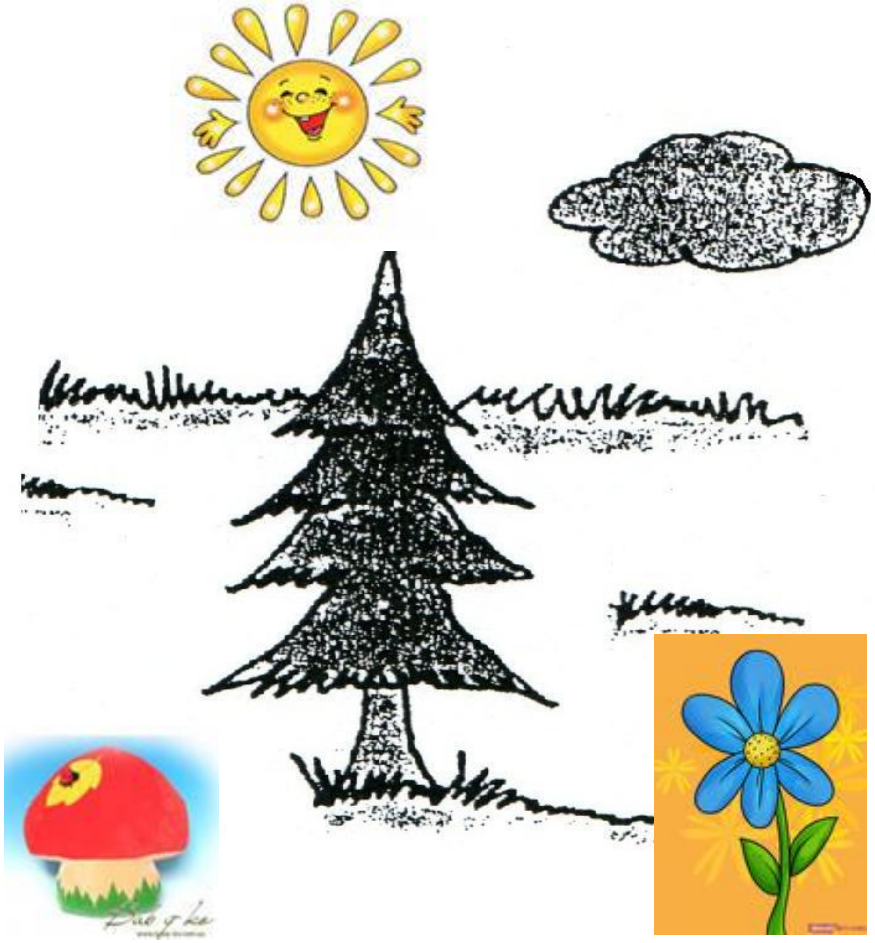

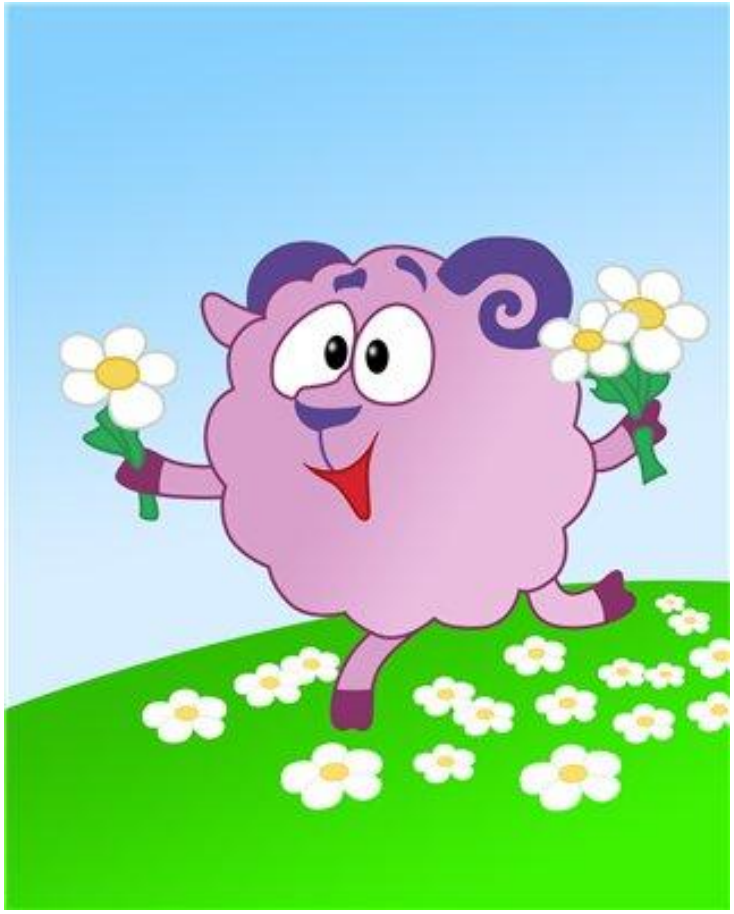

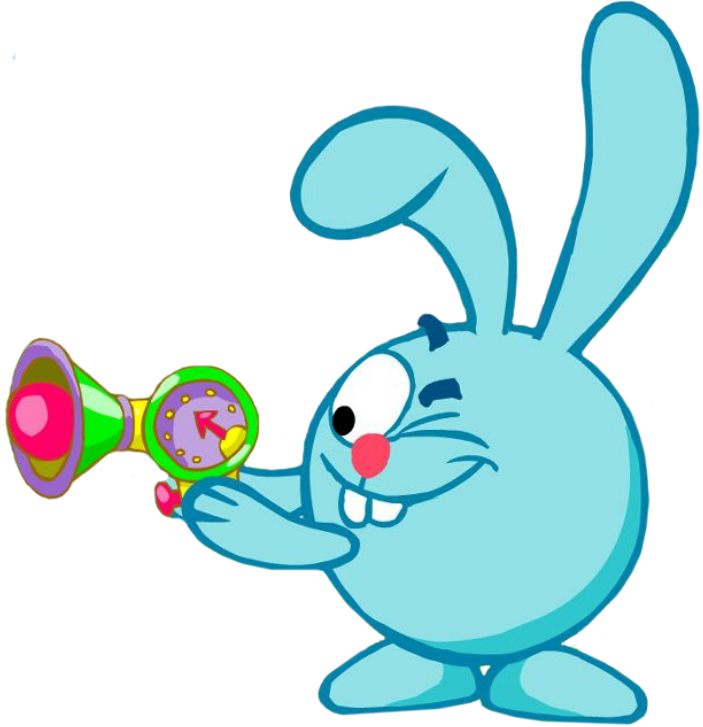

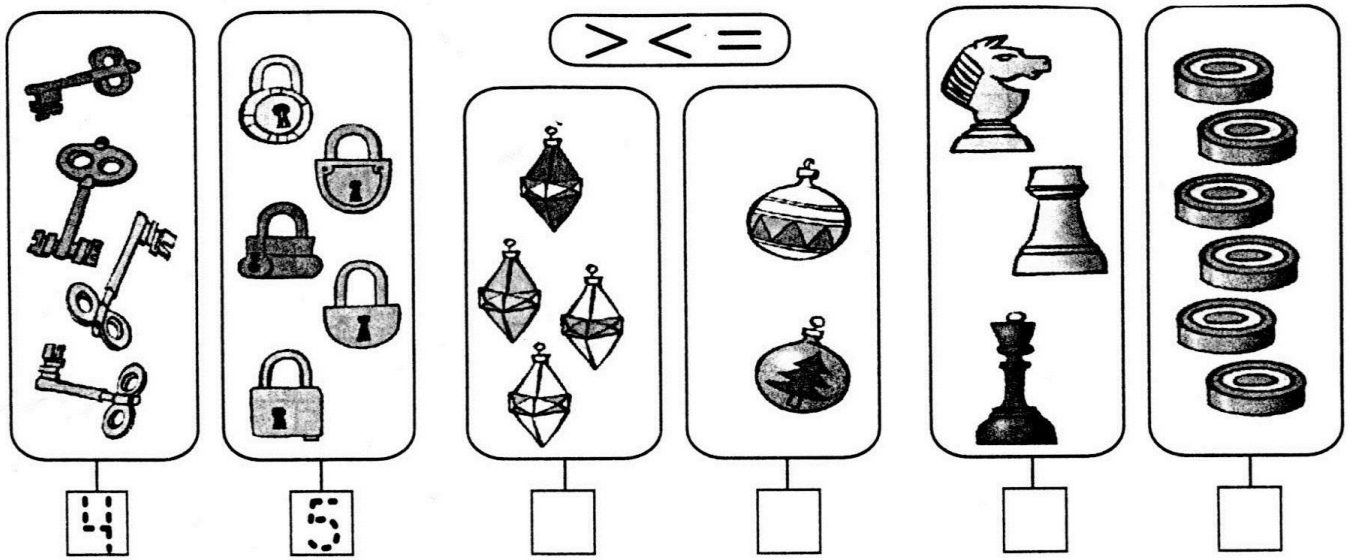

Какие цифры спрятались в рисунке?

> < =
4
5

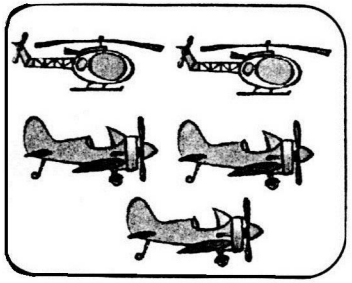

2 + 3 = □

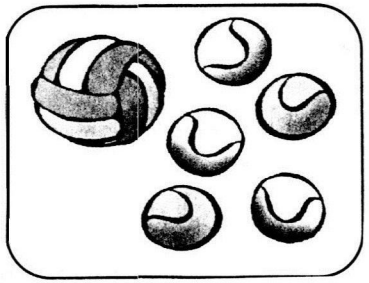

5 + 1 = □

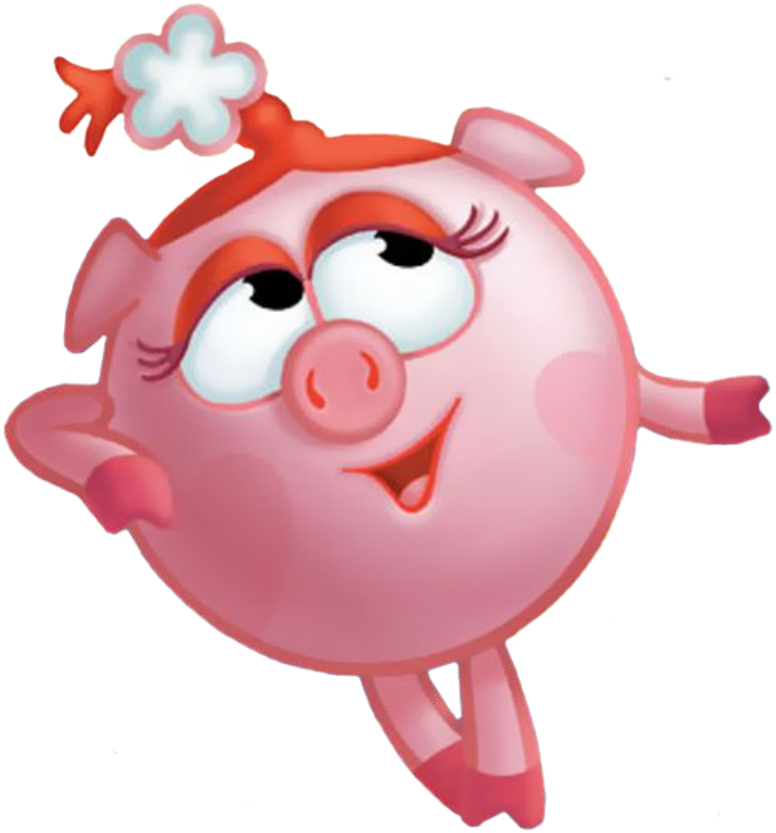

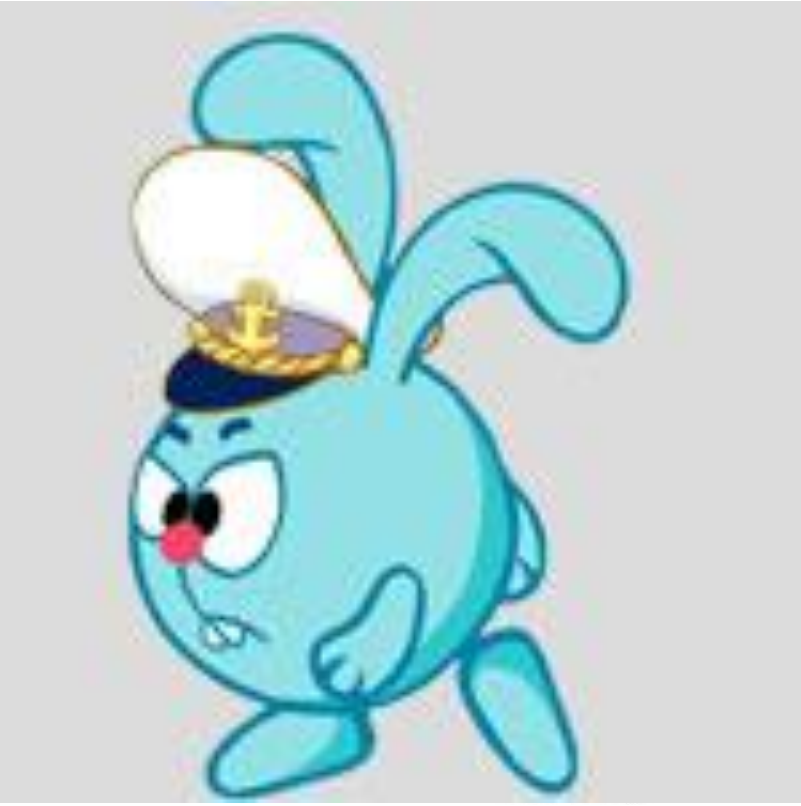

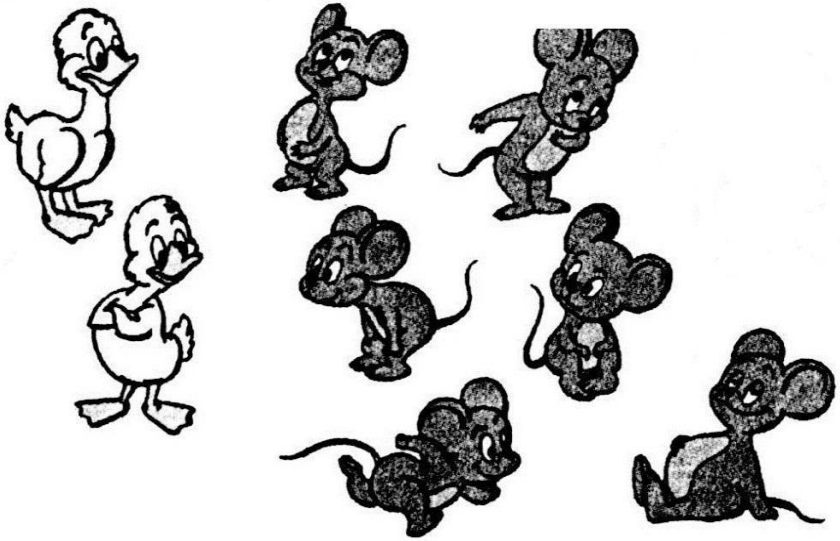

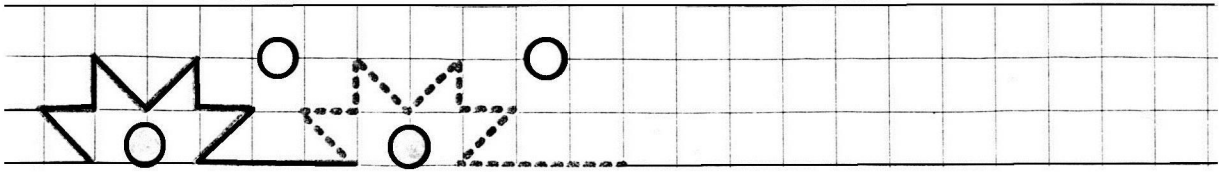

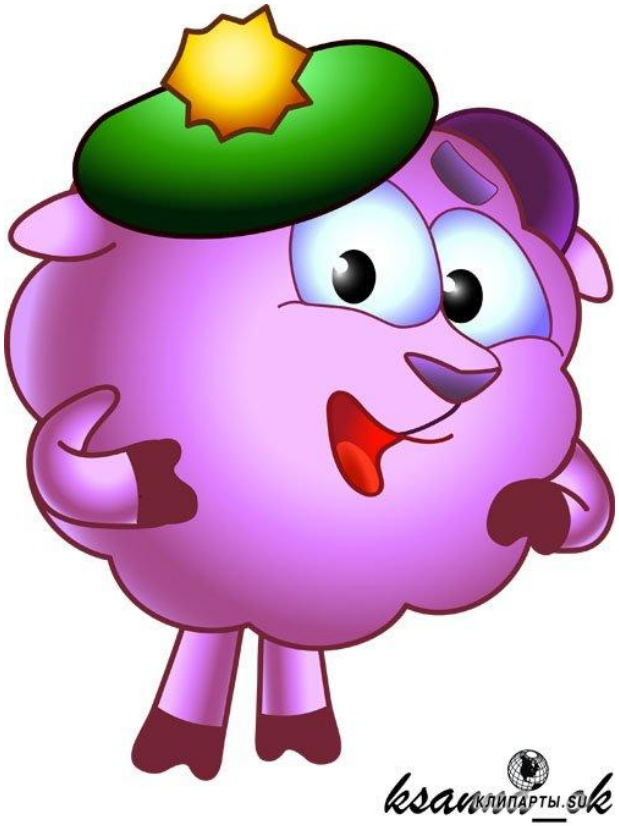

2 + 6 = ☐

☐ + ☐ = ☐

6 − 2 = ☐

☐ − ☐ = ☐

ksanmm_ok
КЛИПАРТЫ.SU

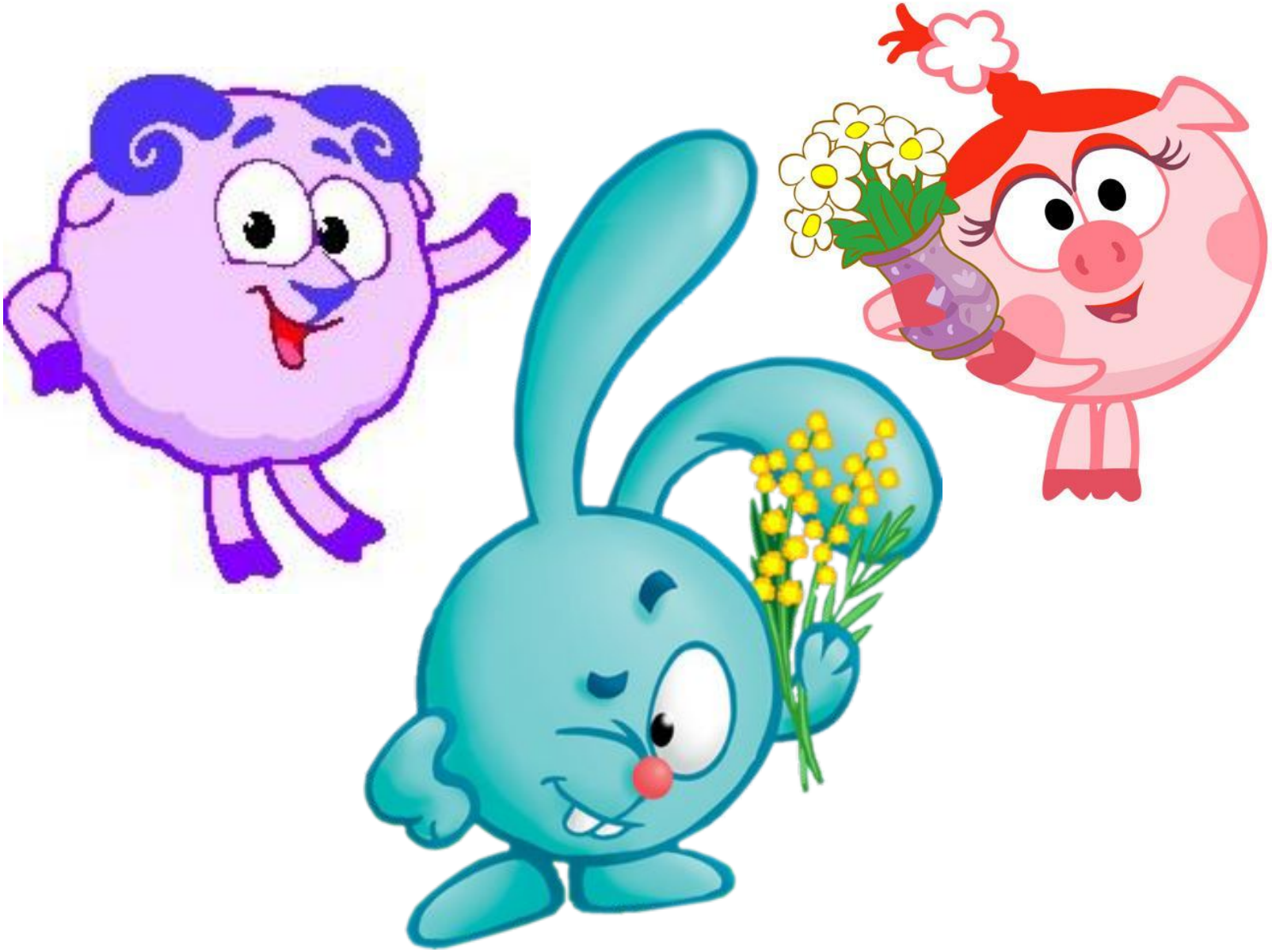

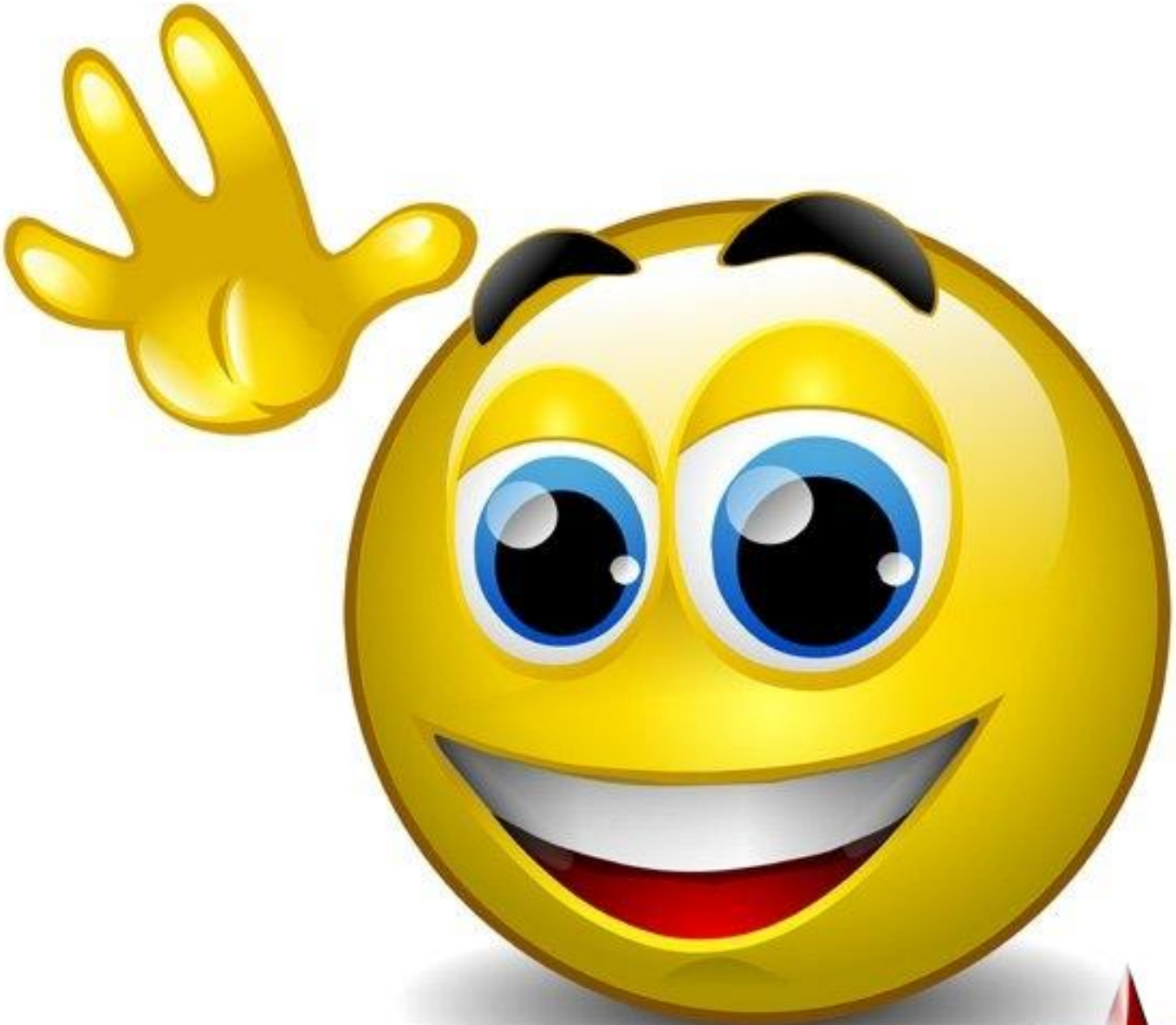