Равенства и неравенства

Это равенство или неравенство

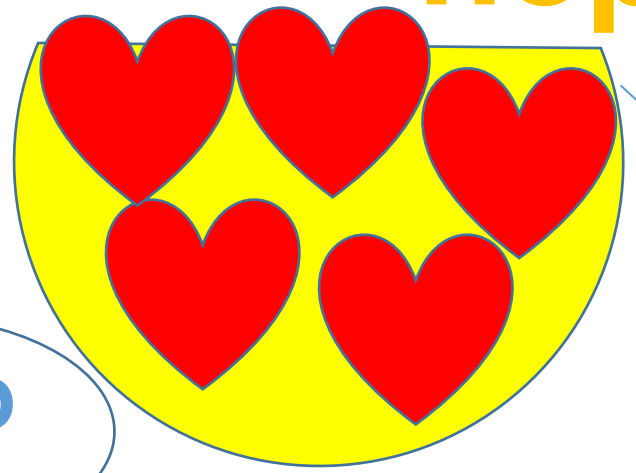

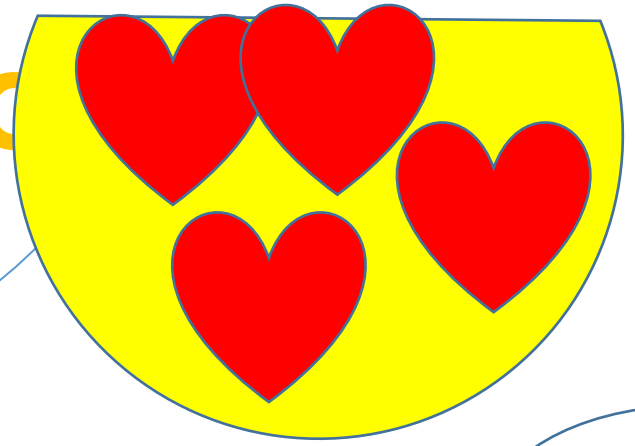

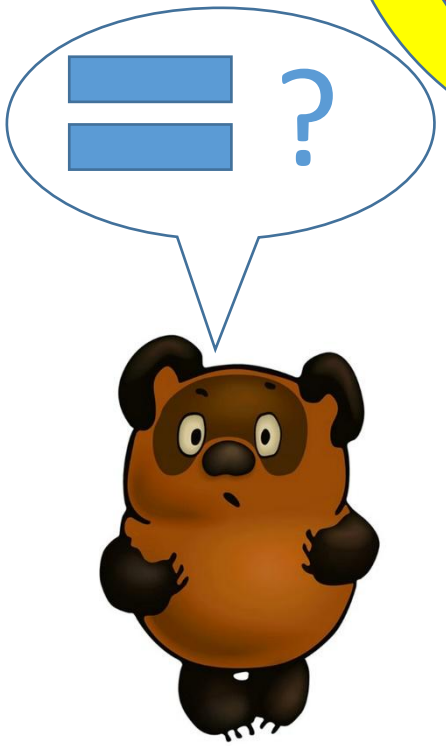

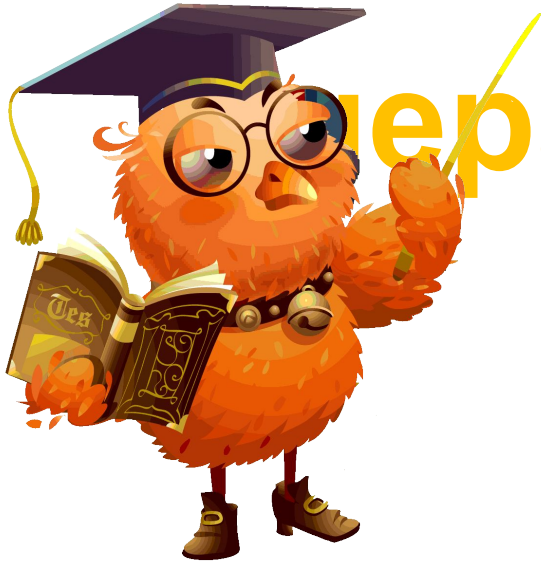

Это неравенство!

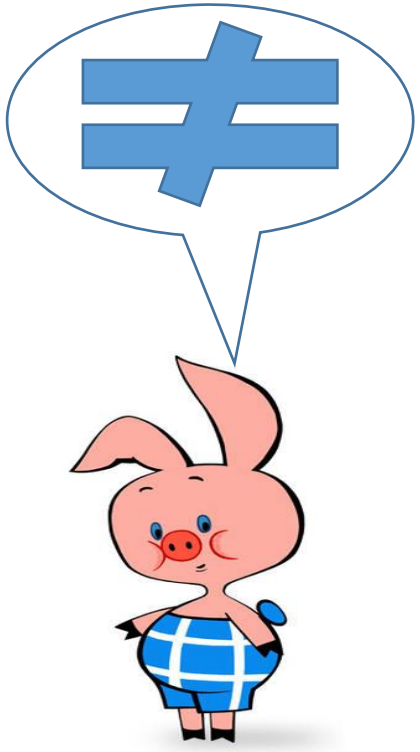

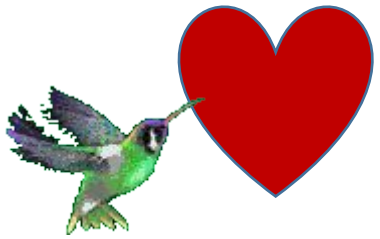

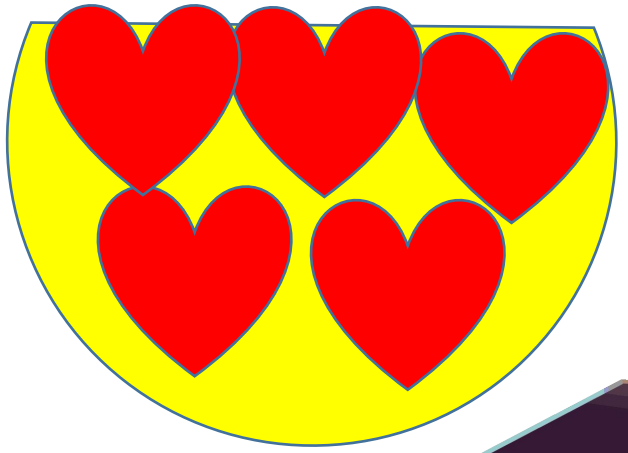

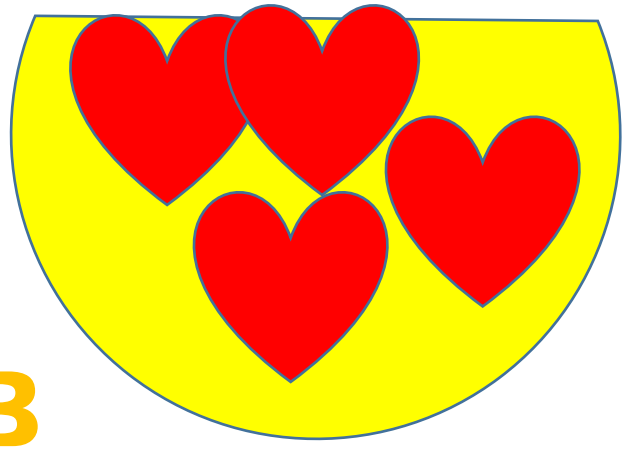

Равенство!

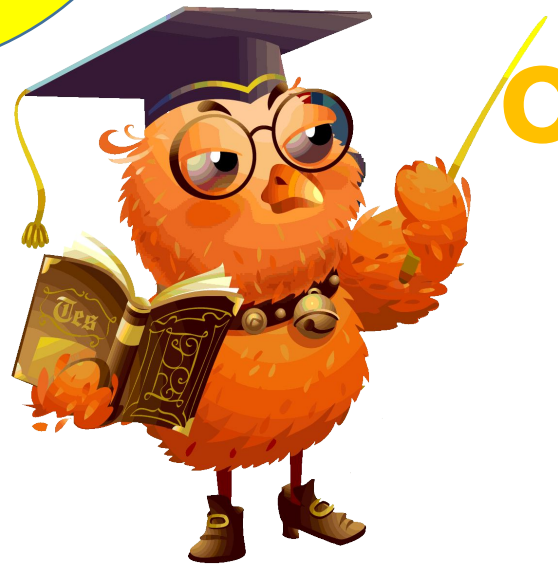

равенства

неравенства

4>2

3+1>2

5>4

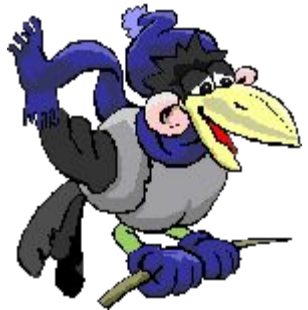