Число и цифра 6

Презентация к уроку математики.
Составлена учителем начальных классов
Бахаревой С.В.

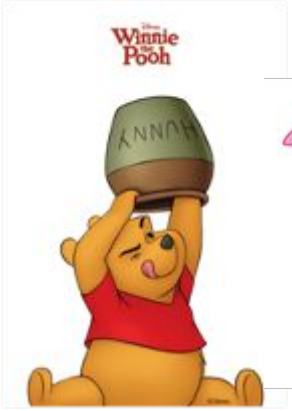
Winnie the Pooh
HUNNY
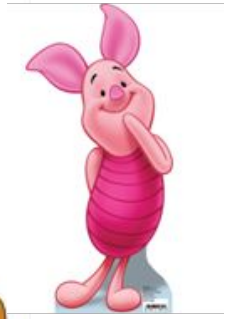
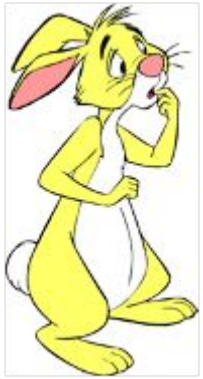
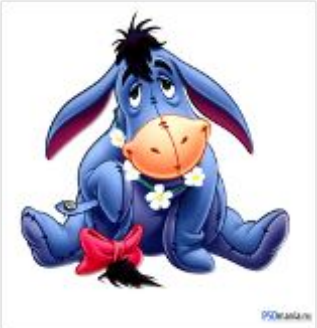
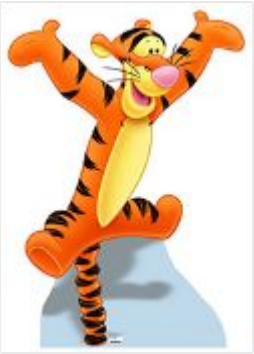
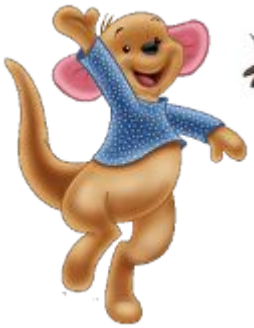
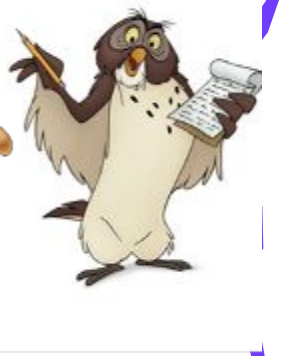

Работаем в паре

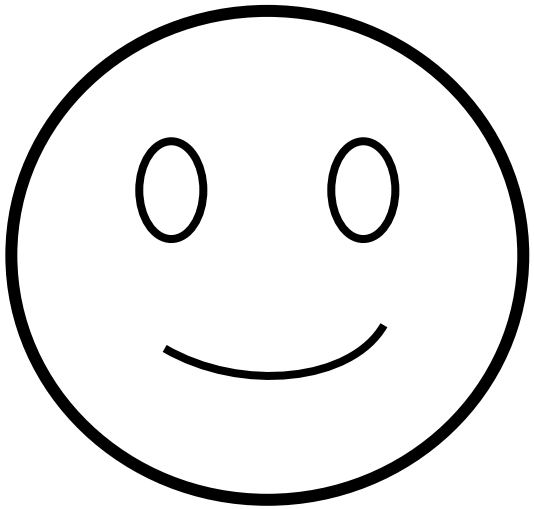

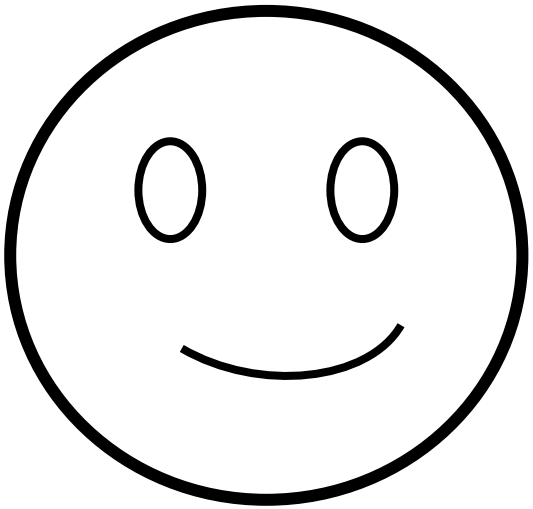

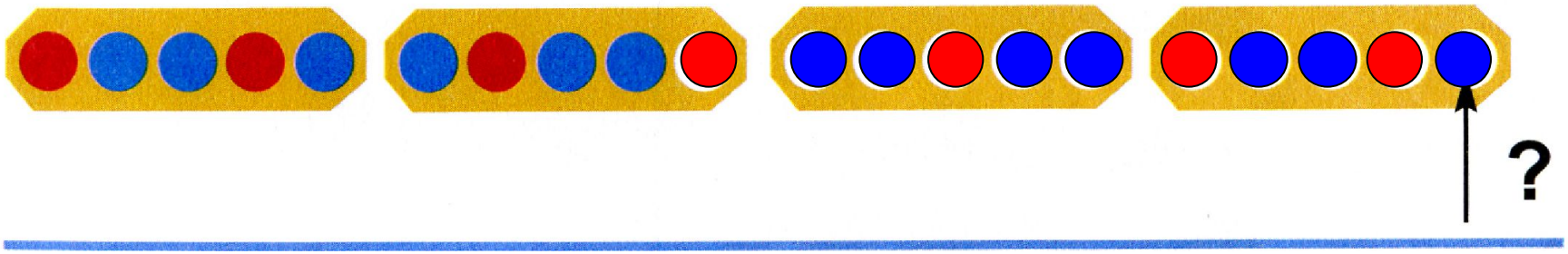

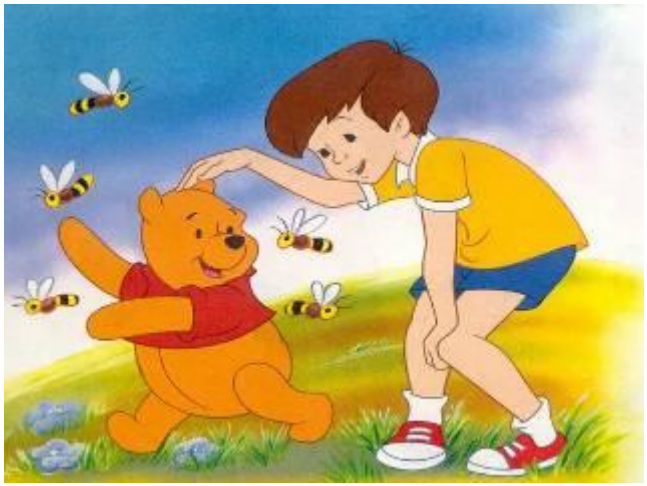

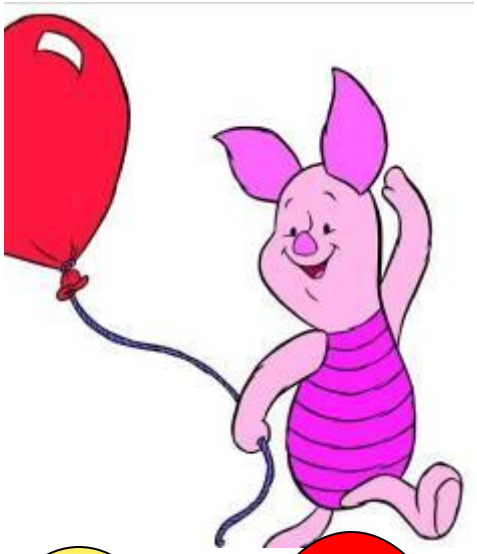

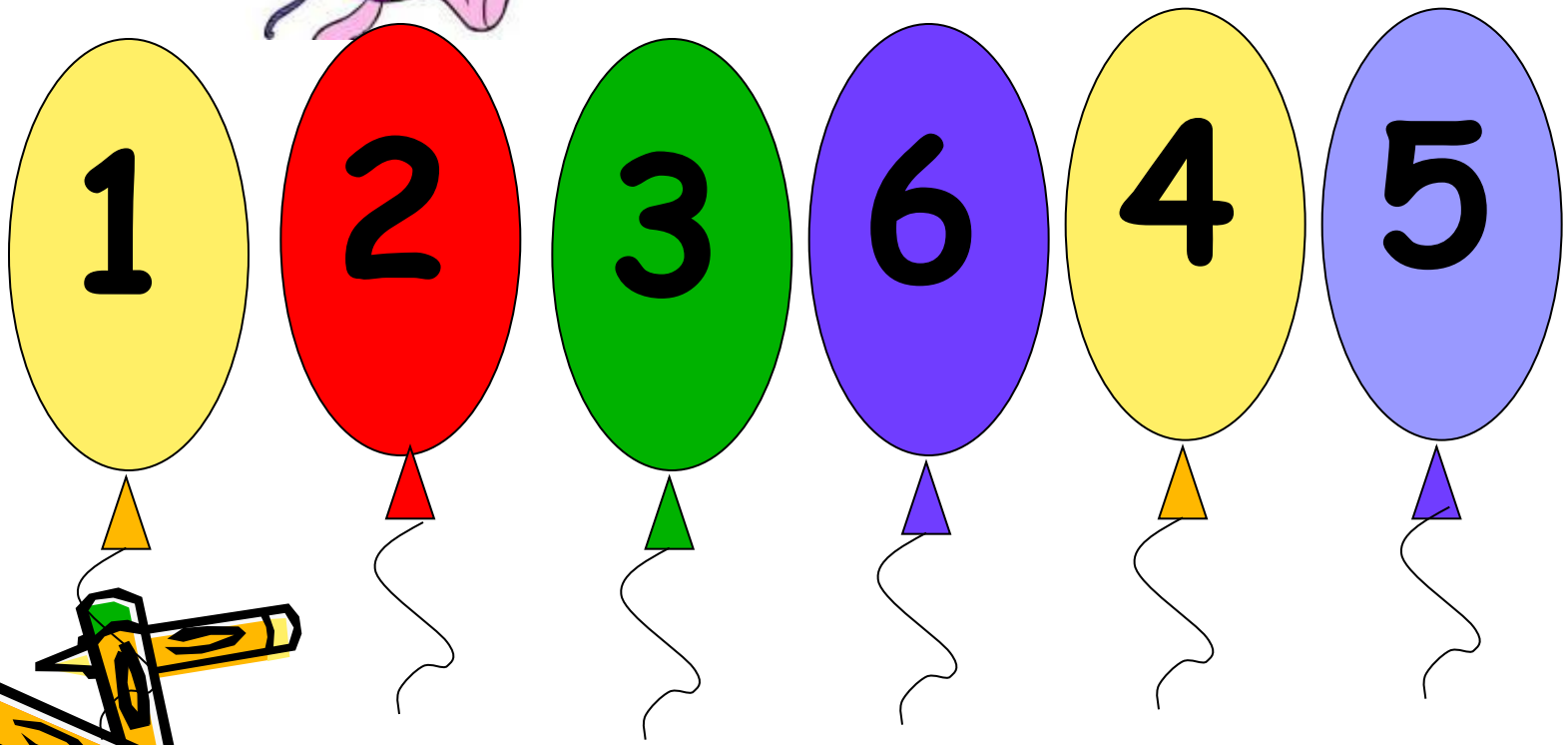
1
2
3
6
4
5

шести:

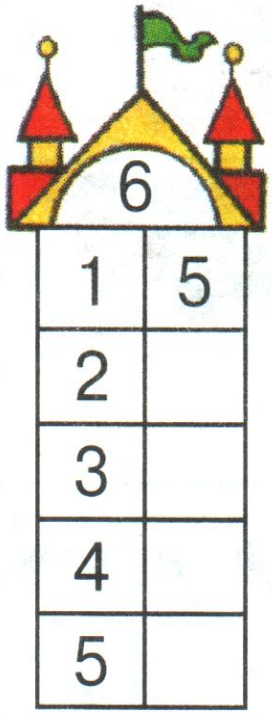

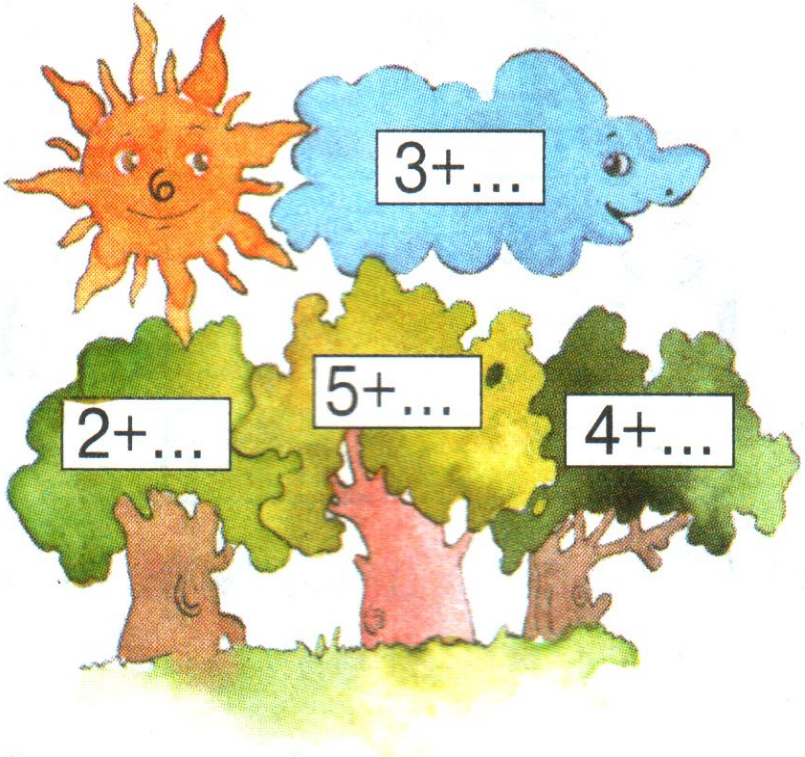

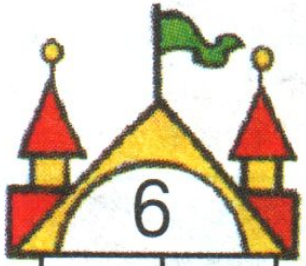

1	5
2	**4**
3	**3**
4	**2**
5	**1**

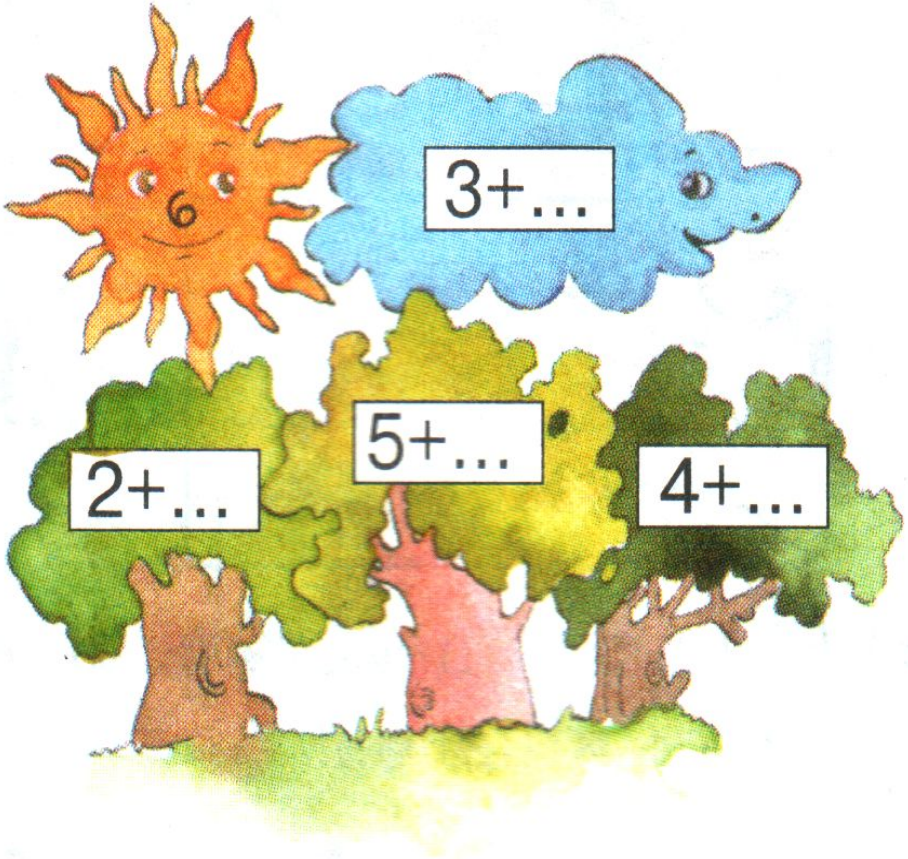

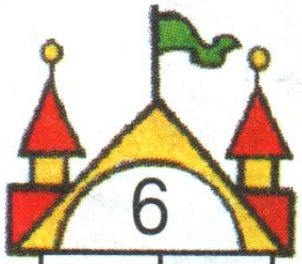

1	5
2	**4**
3	**3**
4	**2**
5	**1**

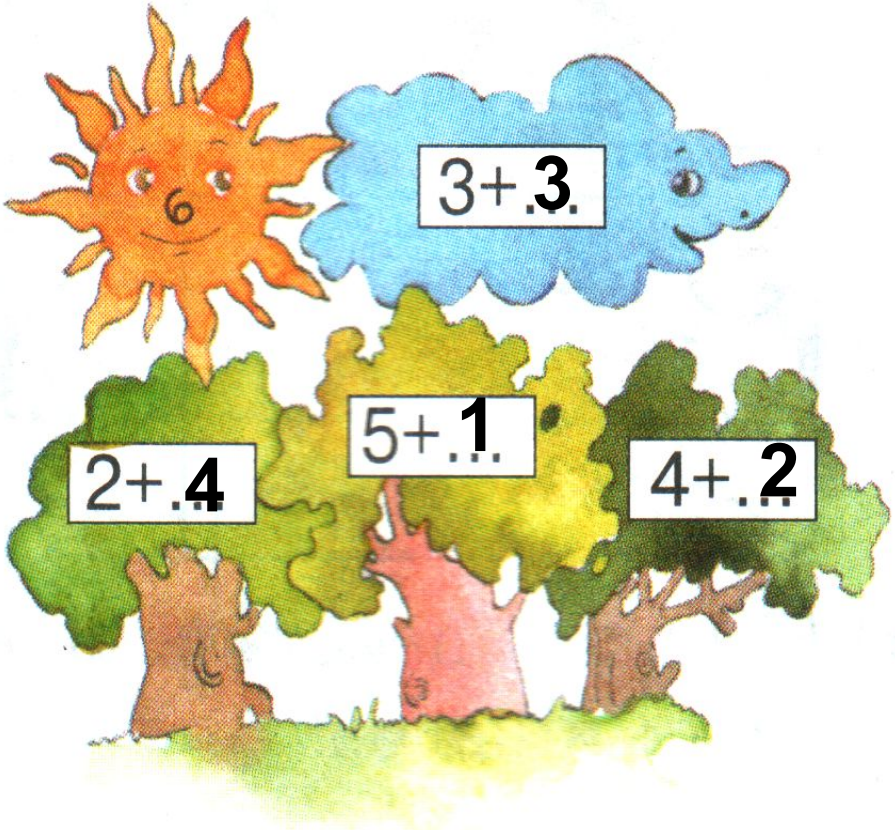

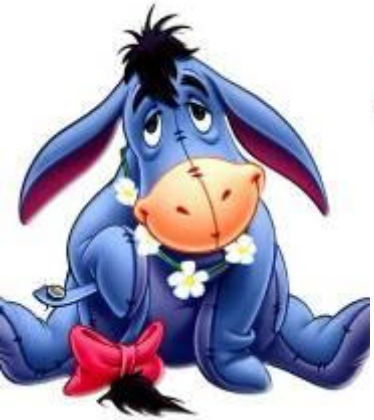

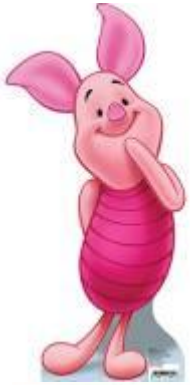

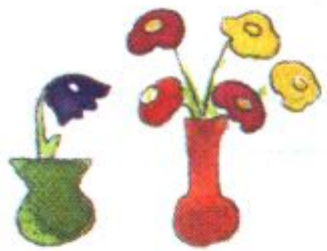

1 + 5

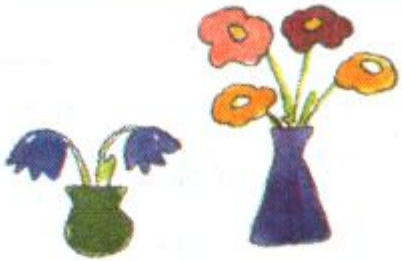

2 + 4

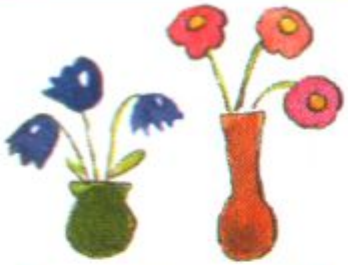

3 + 3

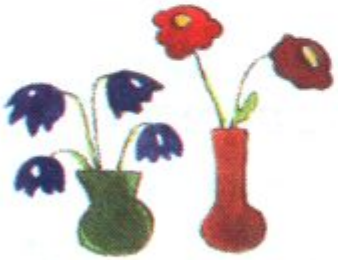

4 + 2

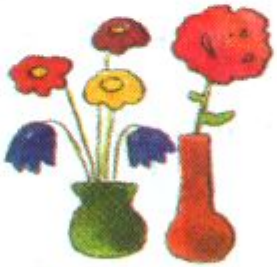

5 + 1

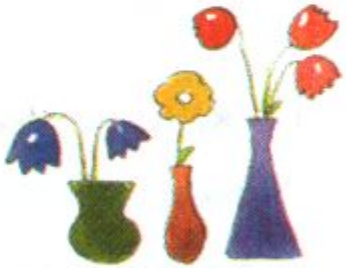

2 + 1 + 3

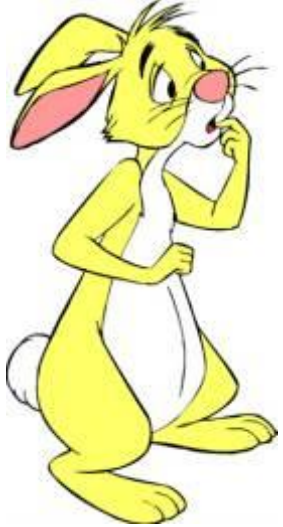

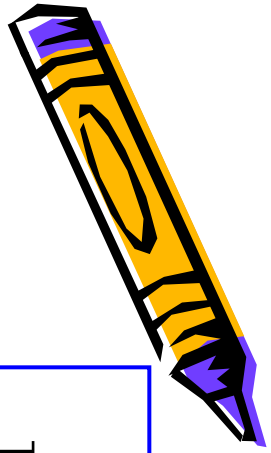

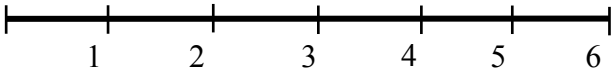

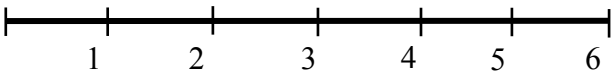

На какие ещё части можно разбить 6 цветков?

2 + 3 + 1 = ☐

6 –

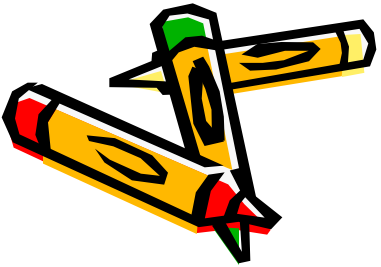

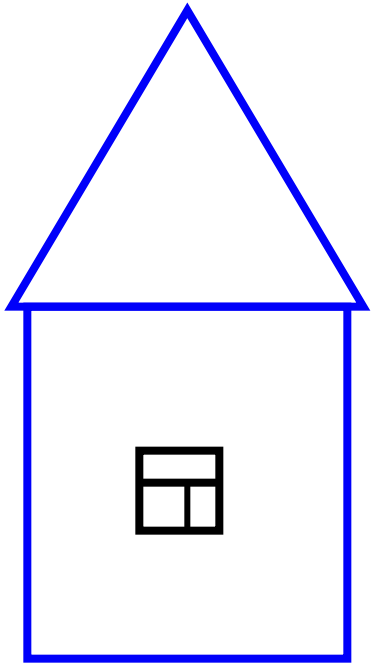

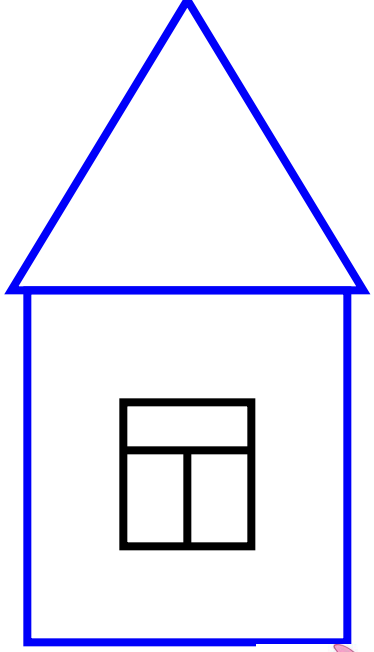

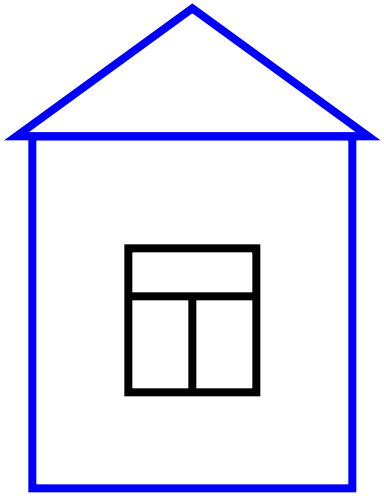

3 – 2 = ☐

В трёх домиках живут 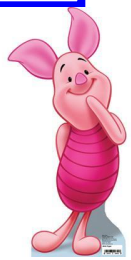 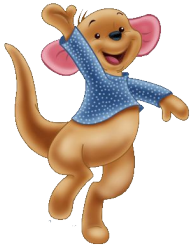 и 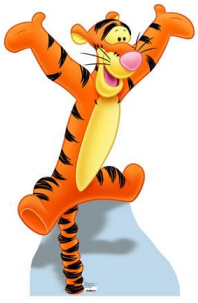

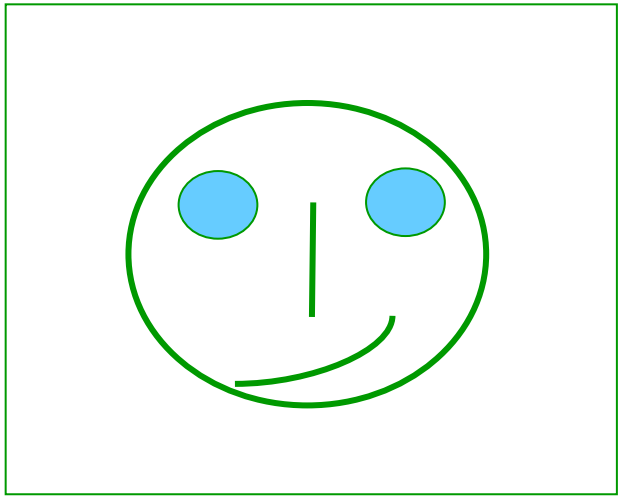

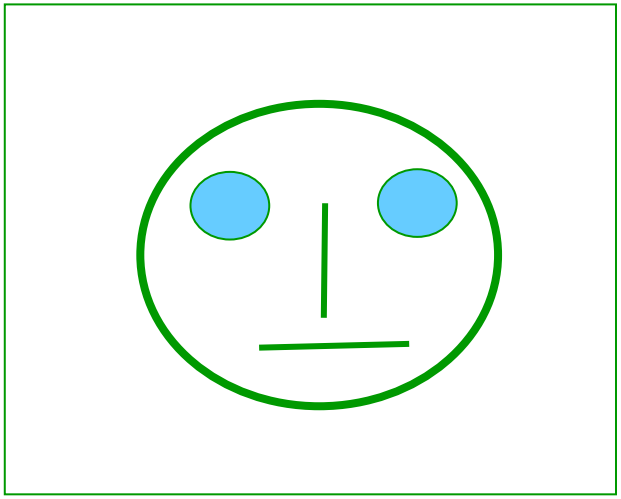

Тигра и РУ живут в домиках с большими окнами. Пятачок и Тигра живут в домиках с высокой крышей. Кто в каком домике живёт?