Задача

Обратная задача

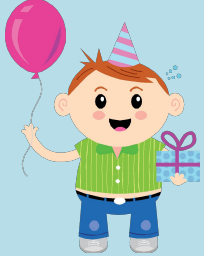

Саша сделал 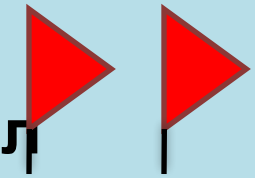 ,

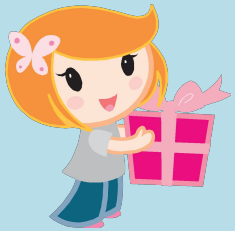

Катя - 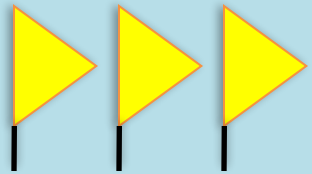 ,

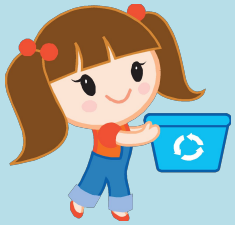

Наташа - 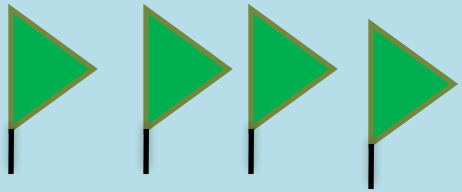 . Сколько …?

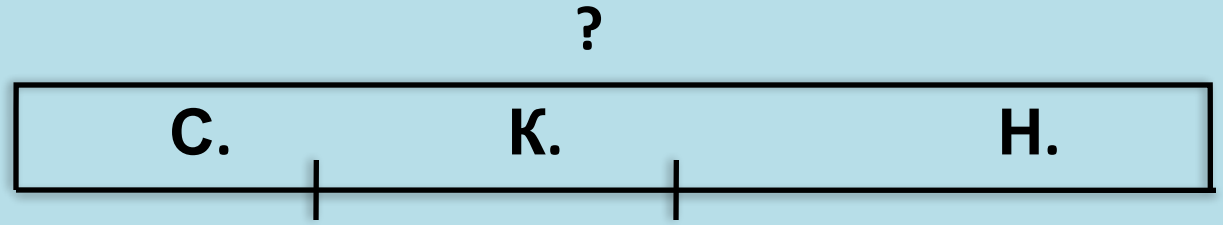

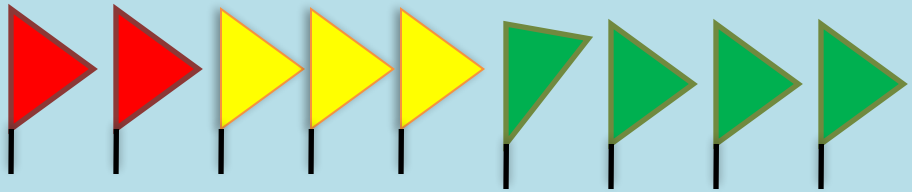

2 + 3 + 4

Обратная задача

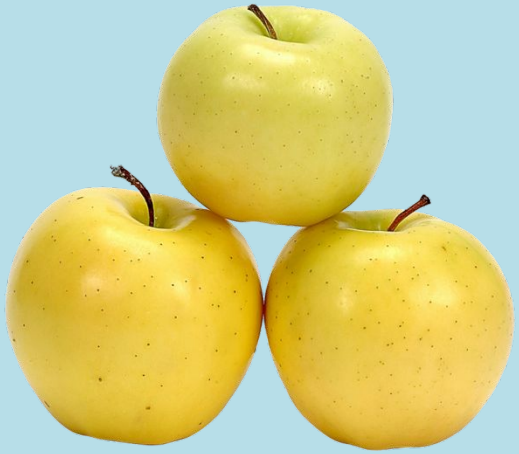

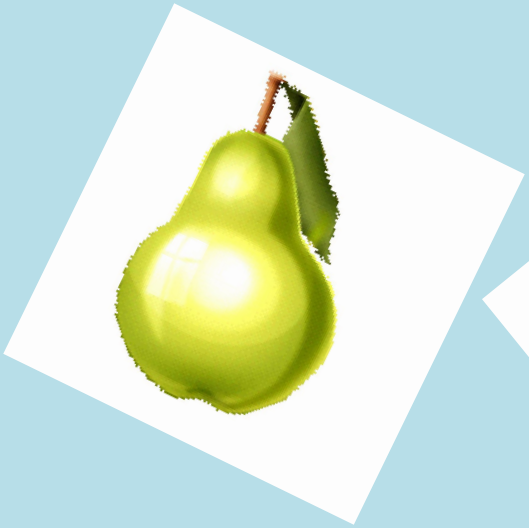

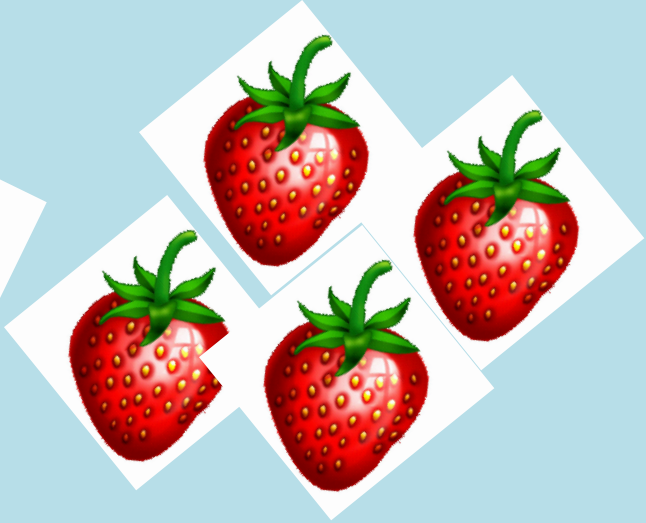

8

яблоки груши

ягоды

3 1 4