Открытый урок в 1 классе по математике

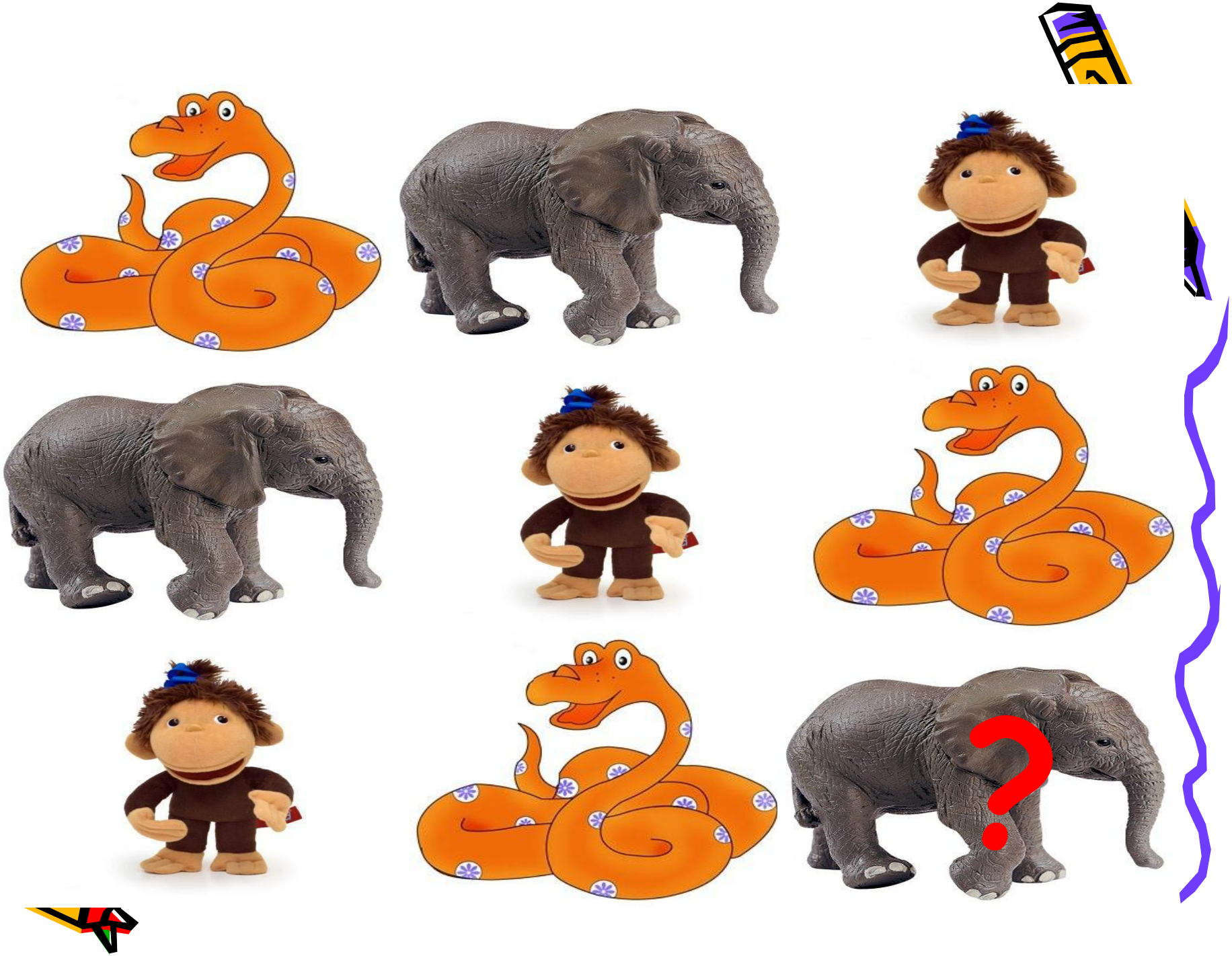

15, 19, 11,13, 9, 17.

[redacted]

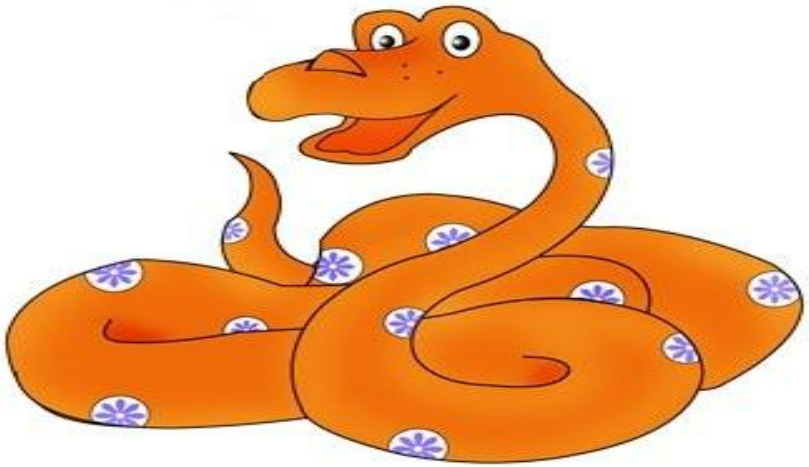

1 см

9 см

2 дм

4 см

8 см

Дециметр (дм)

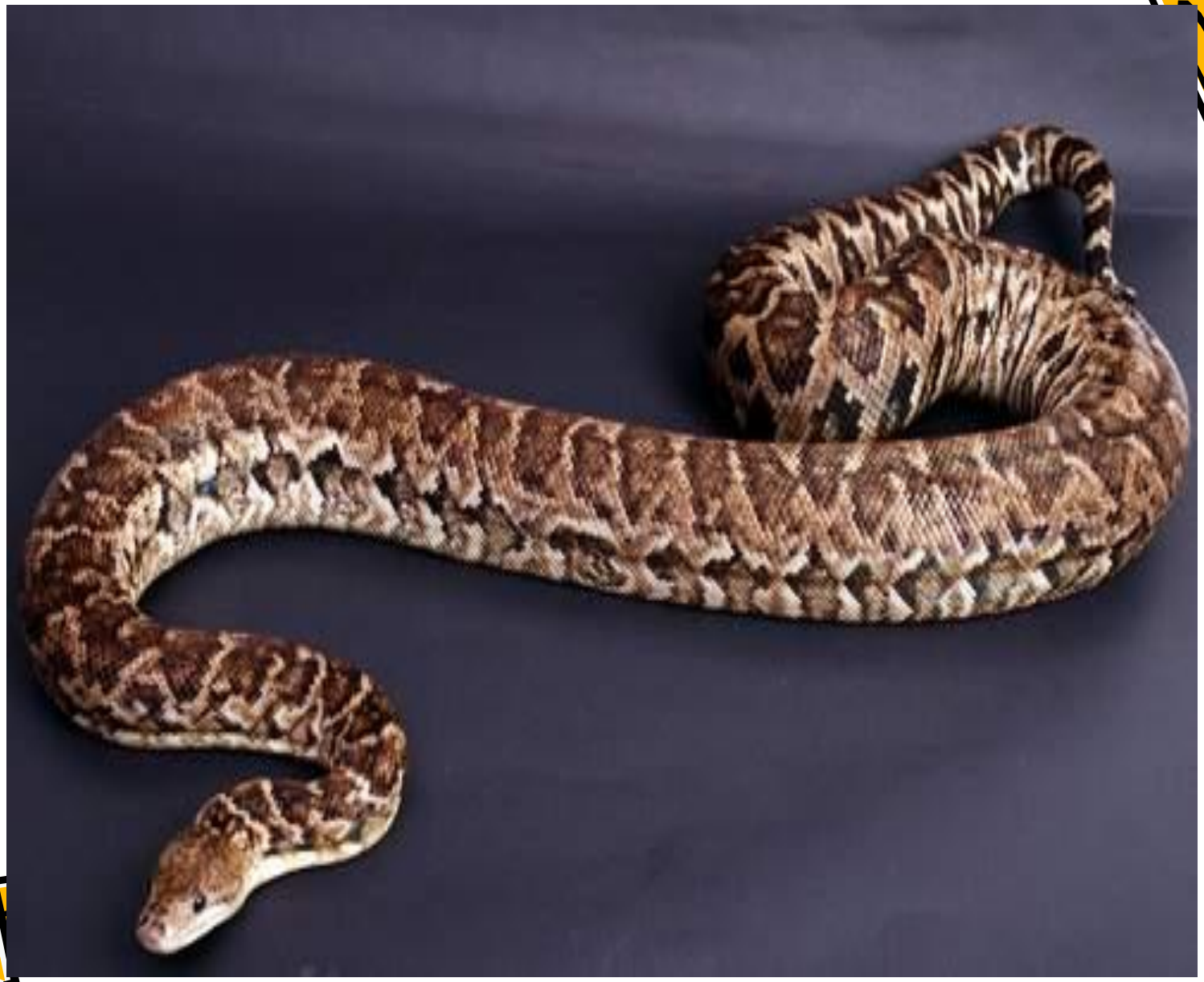

10 СМ = 1 ДМ

1 ДМ = 10 СМ

12 см

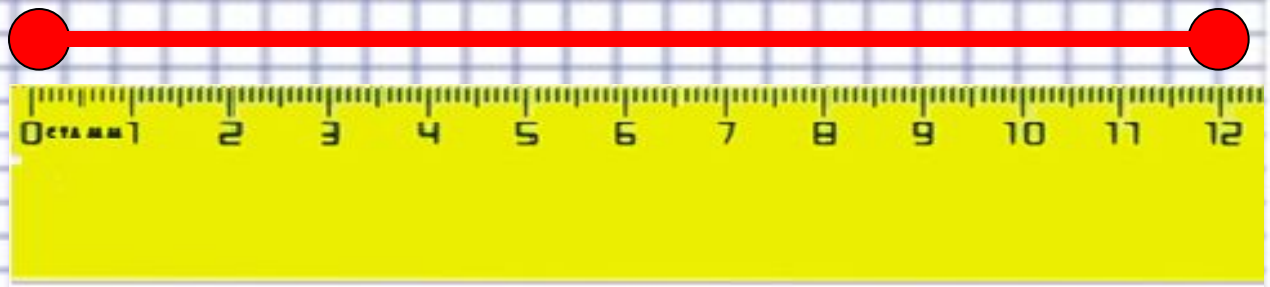

Хвост

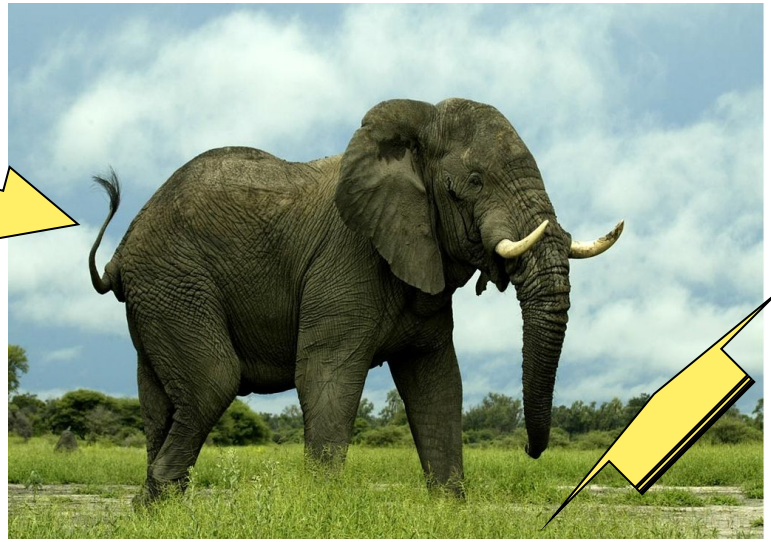

Хобот

У слоненка длина хвоста 3 дм, а хобота на 7 дм больше. Чему равна длина хобота?

ЗАДАЧА

Хвост – 3 дм

Хобот - ? на 7 дм больше

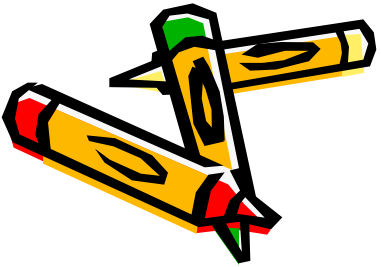

17см = 1дм 7см

19см = 1дм 9см

11см = 1дм 1см

2 дм + ? дм = 5дм

4 дм + ? дм = 7дм

8 дм - ? дм = 7дм

3 дм . < . 9 дм

1 дм . = . 10 см

6 дм . > . 4 дм

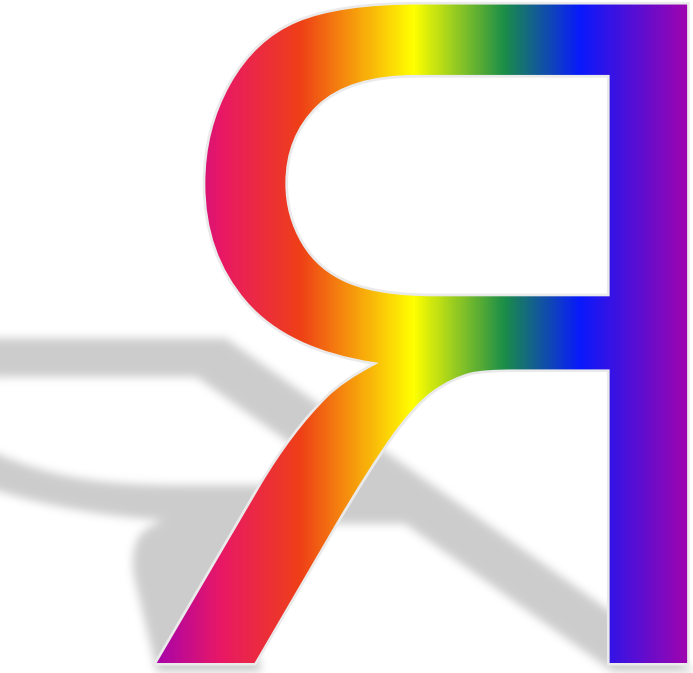

- з н а ю

- запомнил

- с м о г

Конец!!!!!!