


ПРОСТОКВАШНО
100 М









$$5 + 1 = ?$$



6



4



3

$$6 - 1 = ?$$



5

7

8

$$4 + 2 = ?$$



5

2

6

$$5 - 2 = ?$$

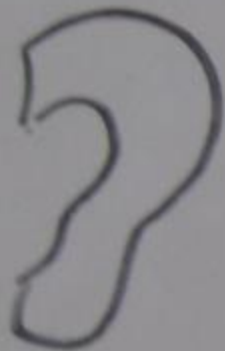


3

4

7


$$8 + 1 = ?$$



10

6

9





ЛАБИРИНТ

