Урок математики
1 класс

«Счет десятками и единицами»

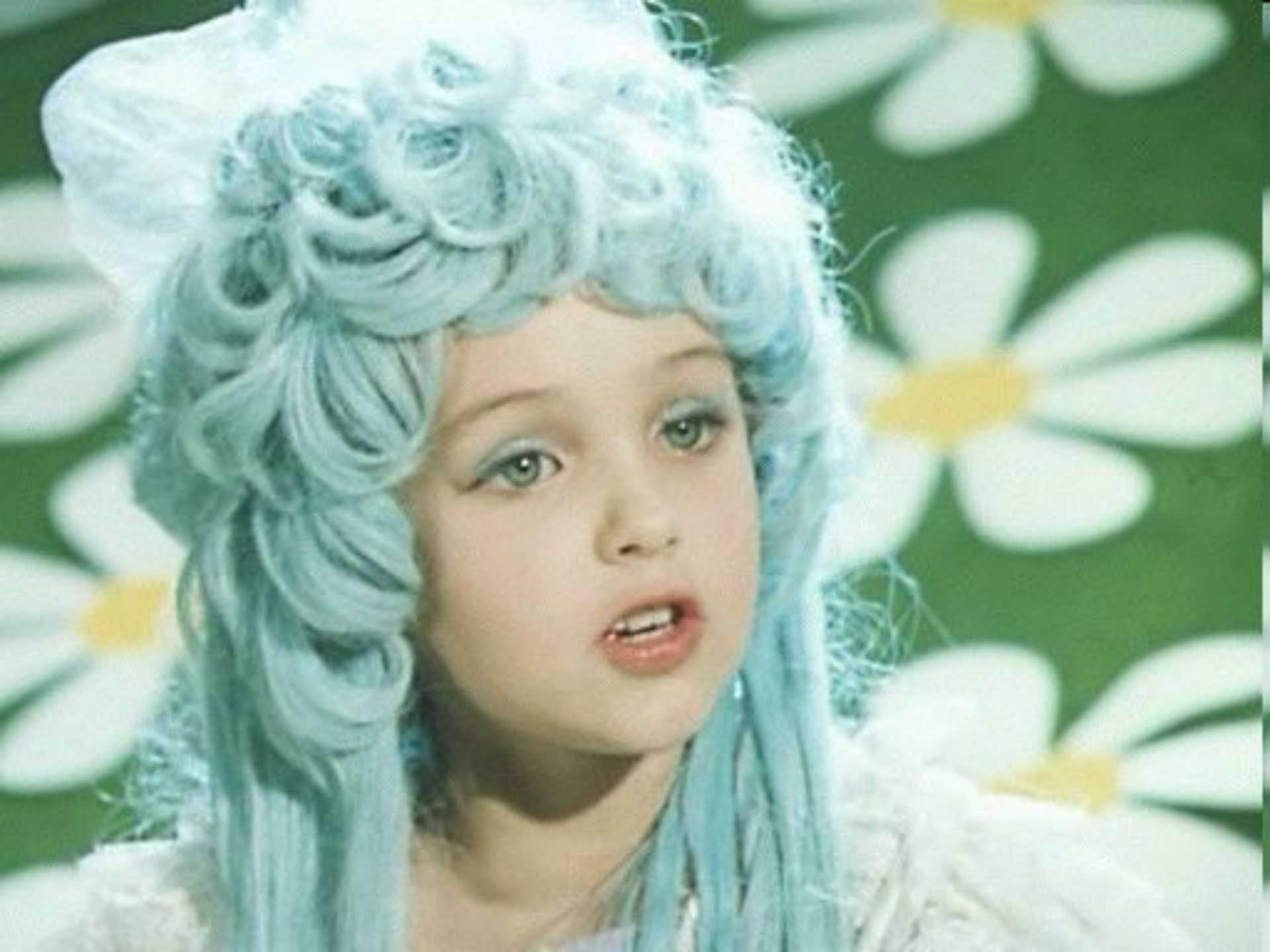

Загадка

- Как поступить, когда нужно десятки,единицы вычесть или сложить?

7 - 2

2+2

5+1

3 + 3

8 - 4

8-3

7–2=5

2+2=4

8-3=5

3 + 3=6

8-4=4

5+1=6

5+1=6

3 + 3=6

8-3=5

7–2=5

8-4=4

2+2=4

7–2=5

2+2=4

3 + 3=6

5+1=6

8-4=4

8-3=5

5+1=6

3 + 3=6

7–2=5

2+2=4

8-3=5

8-4=4

10 80

30 3

60 50

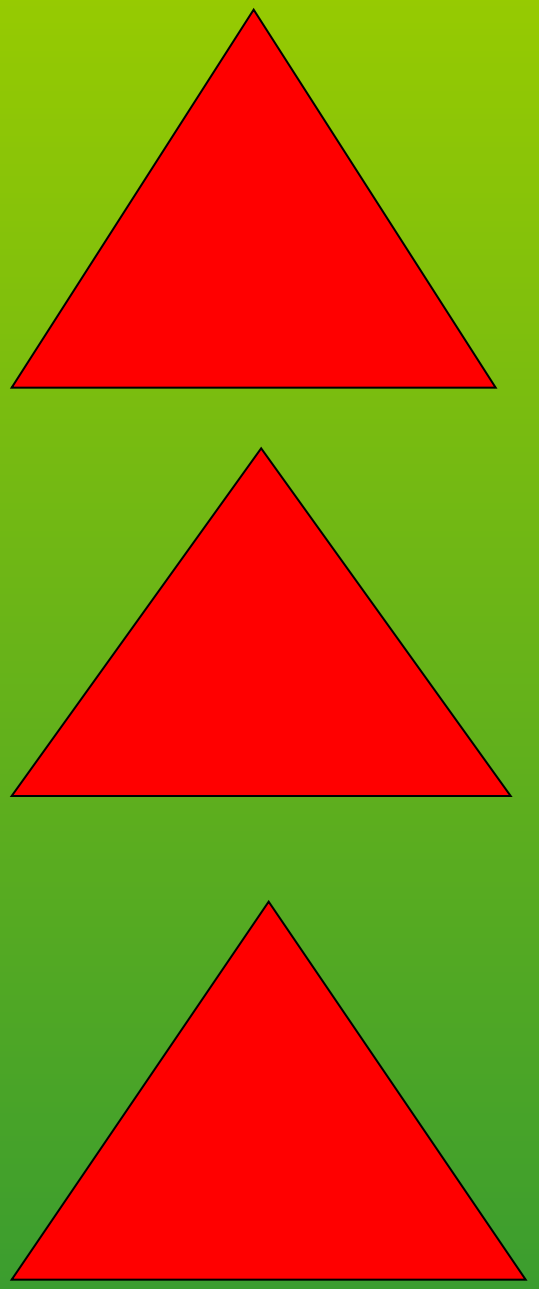

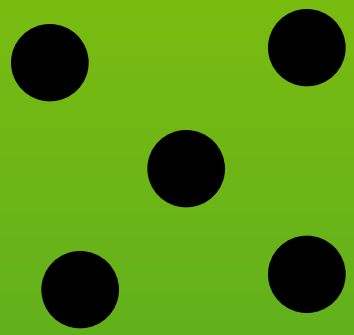

=3д5е

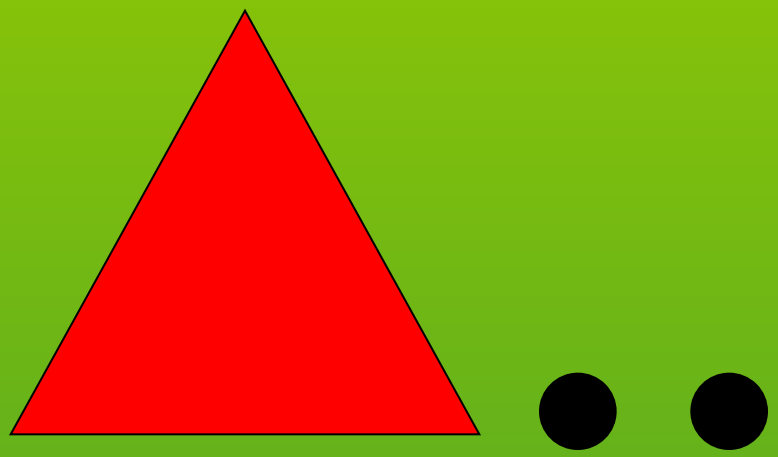

=1д2е

3д5е + 1д2е

Загадка

- Как поступить, когда нужно десятки,единицы сложить?

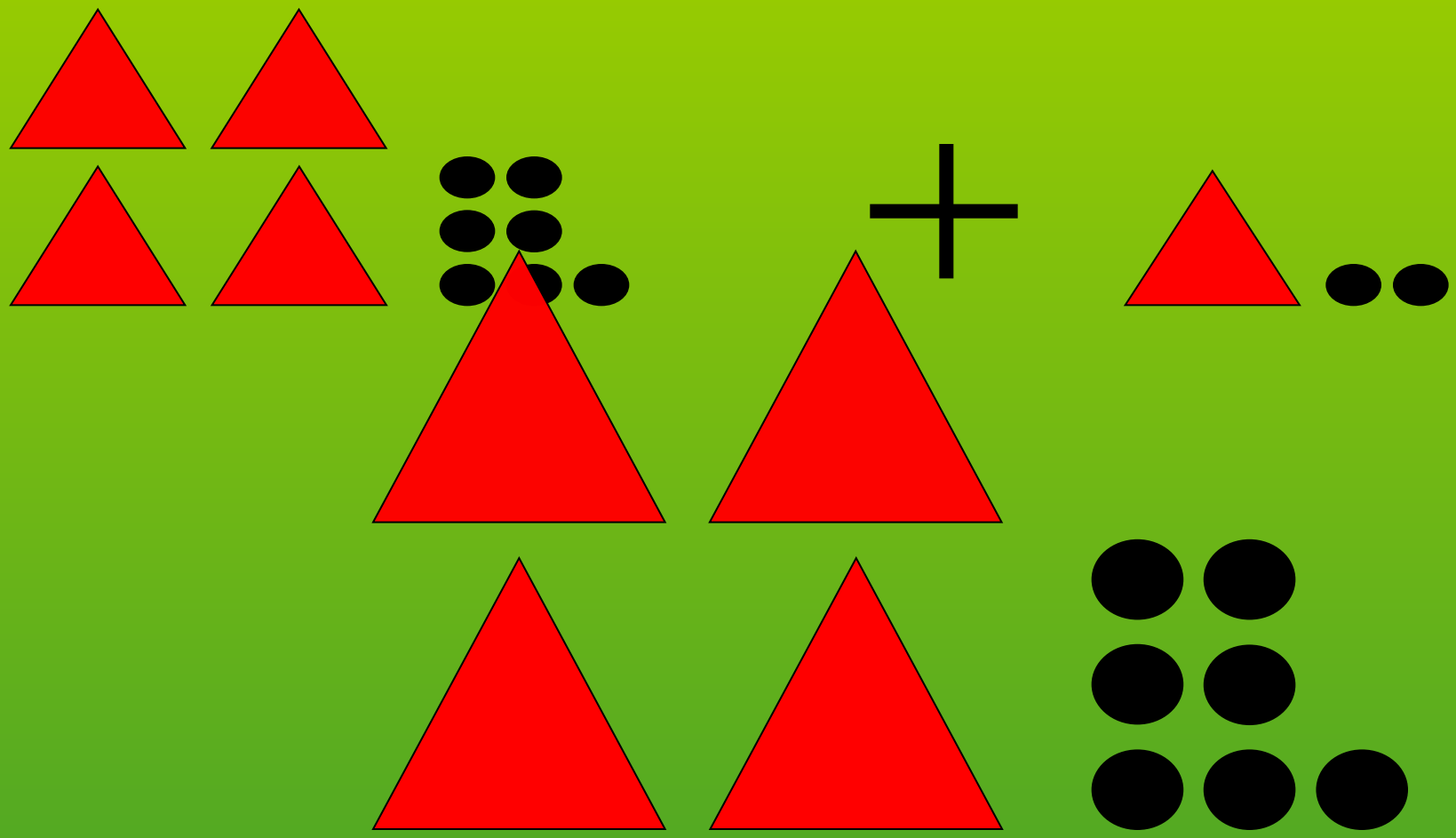

3д5е + 1д2е = 4д7е

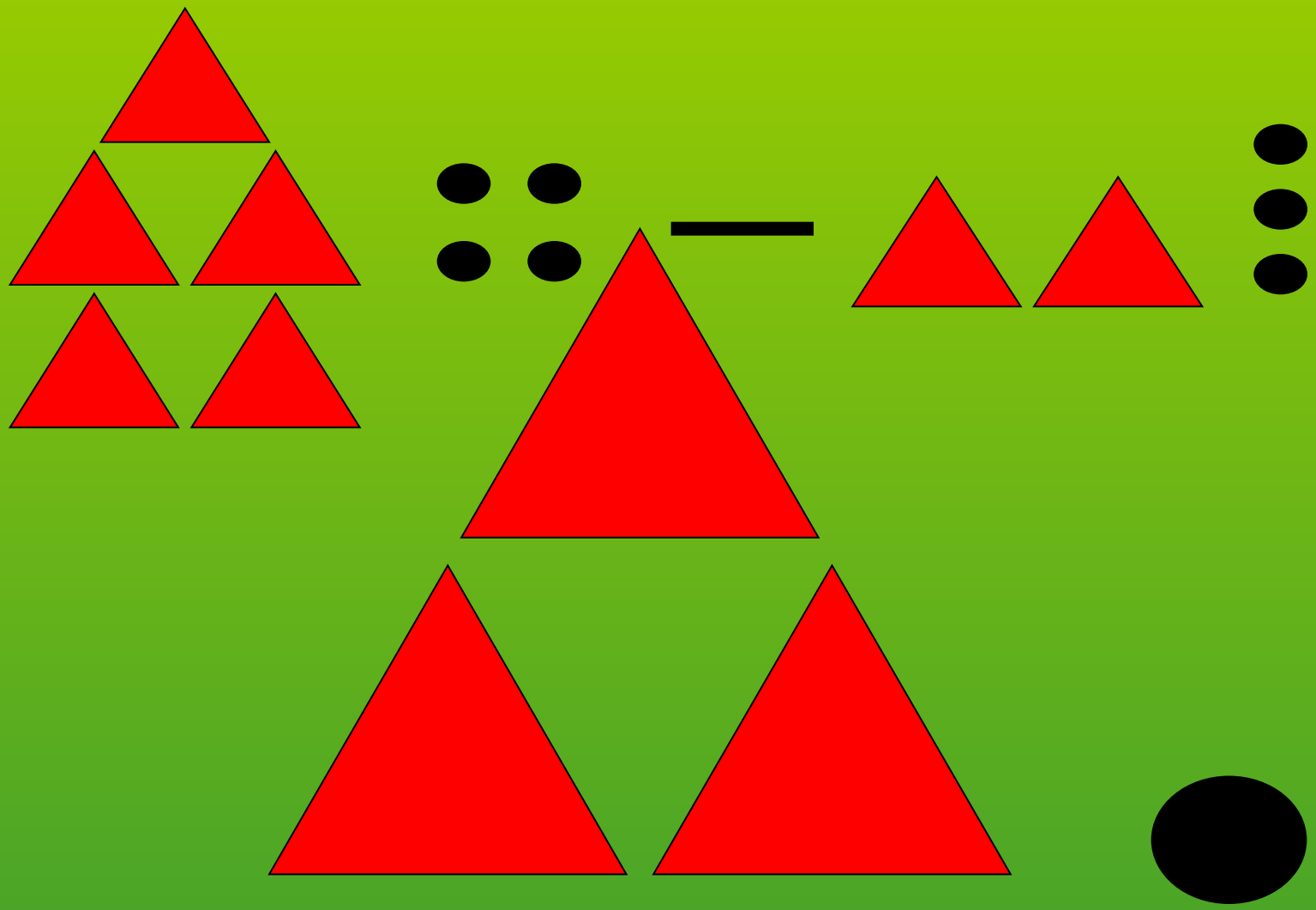

5д4е−2д3е=3д1е

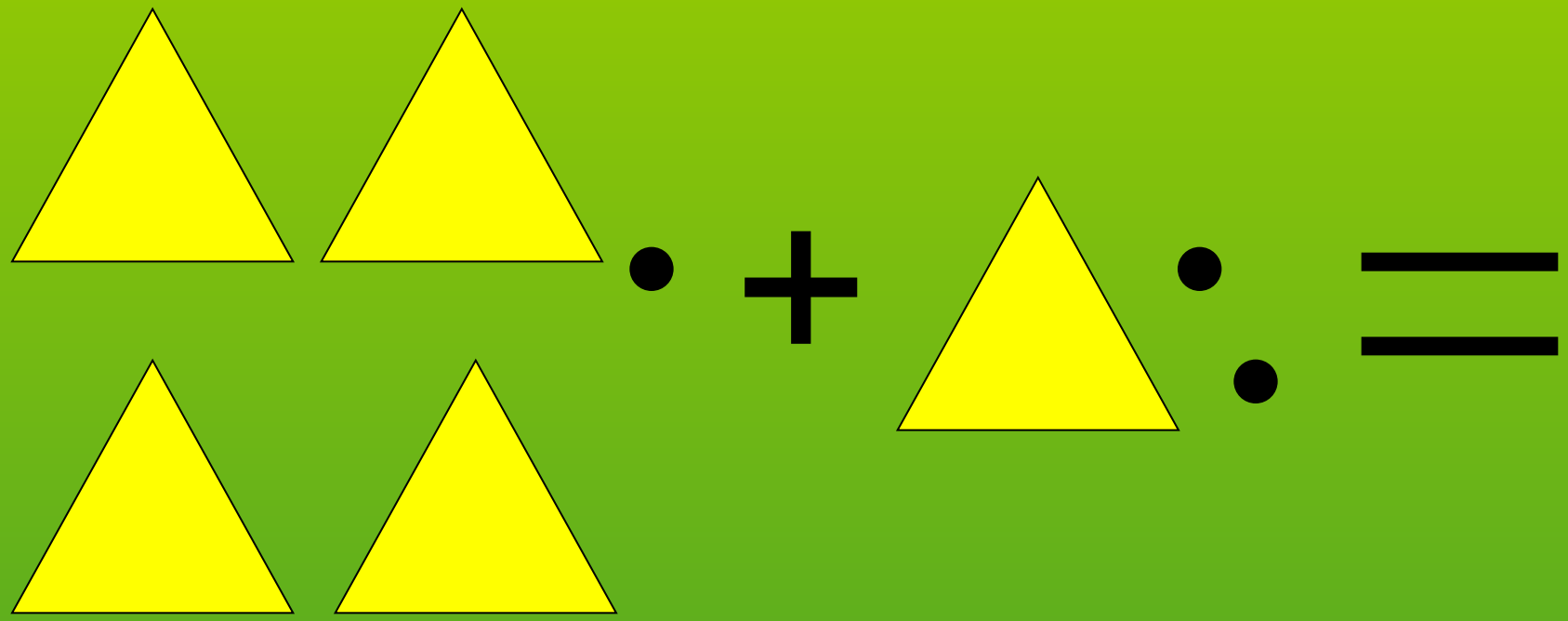

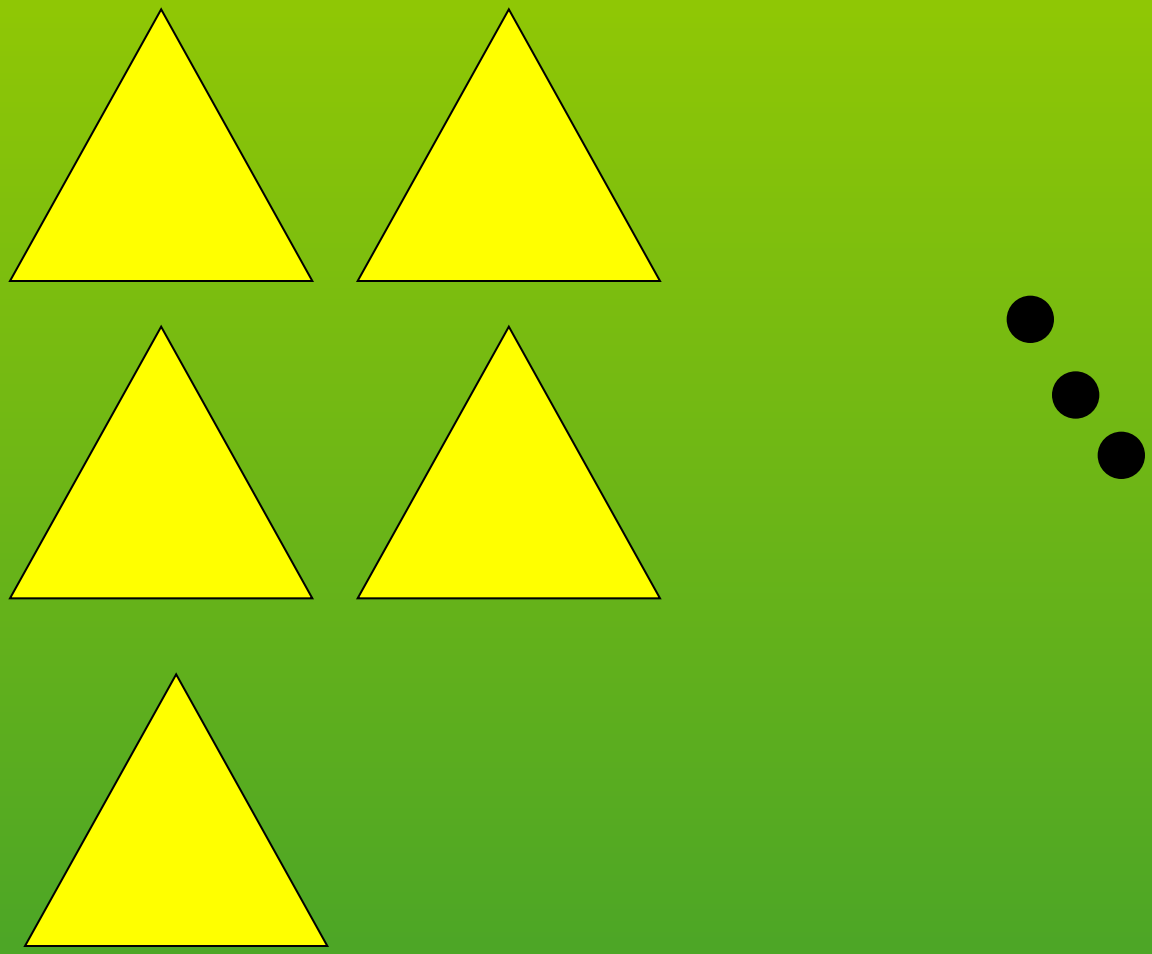

4д1е + 1д2е = 5д3е

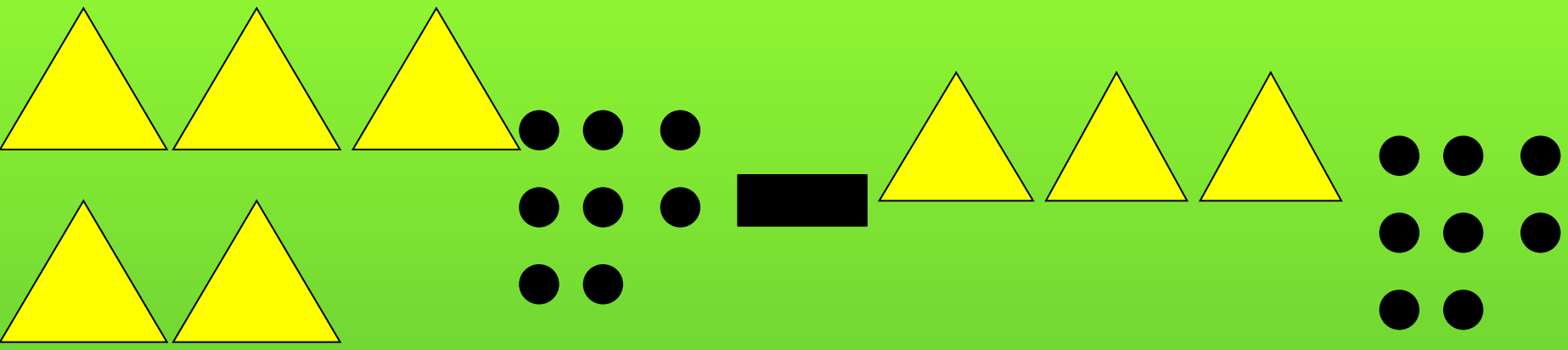

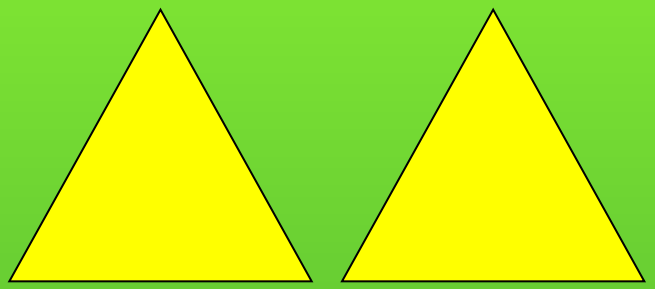

5д6е – 3д6е = 2д0е

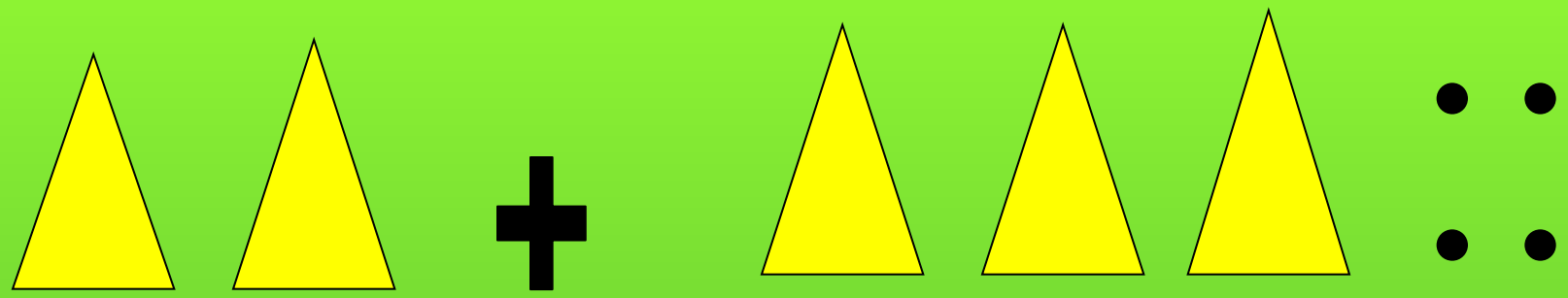

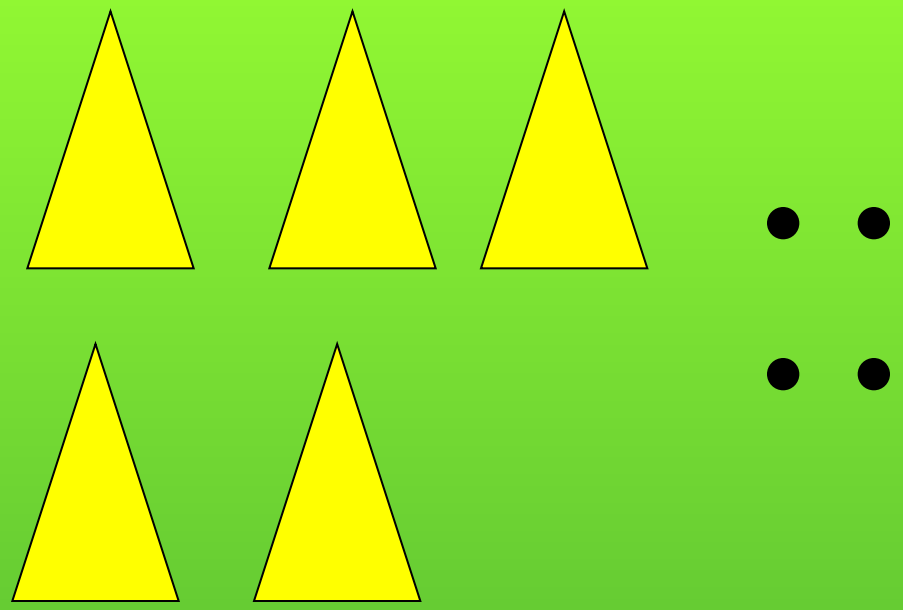

2д + 3д4е = 5д4е

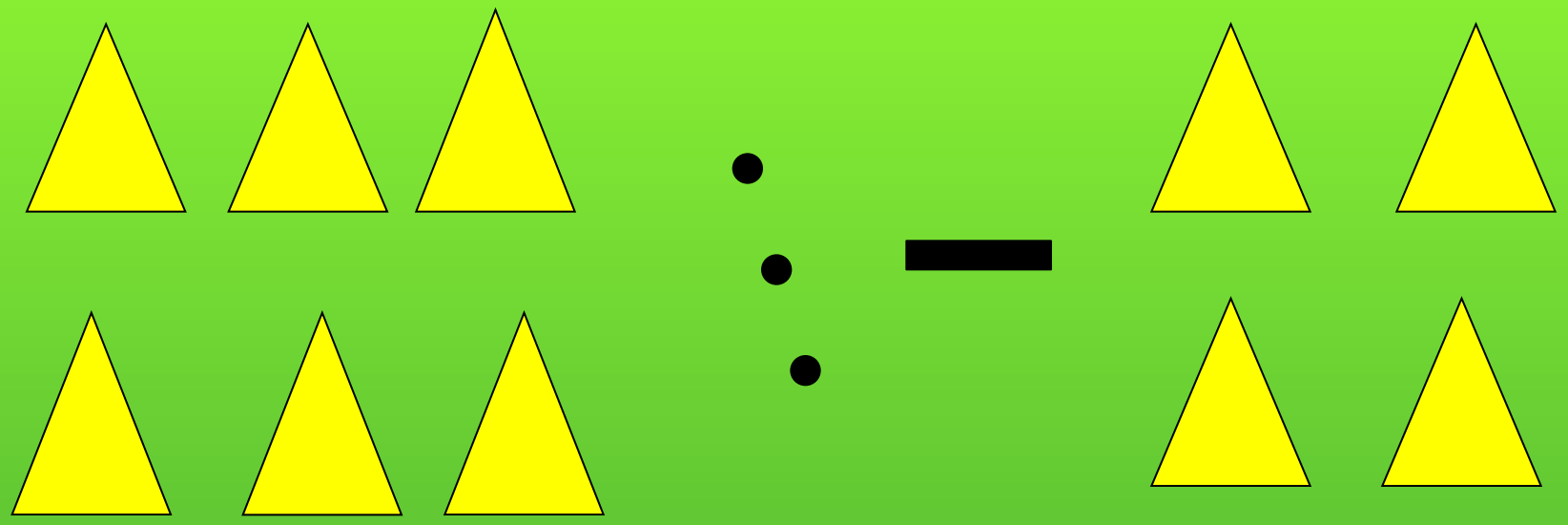

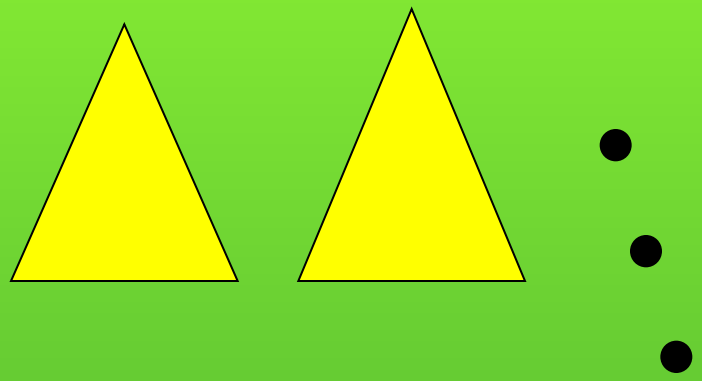

6дЗе – 4д = 2дЗе

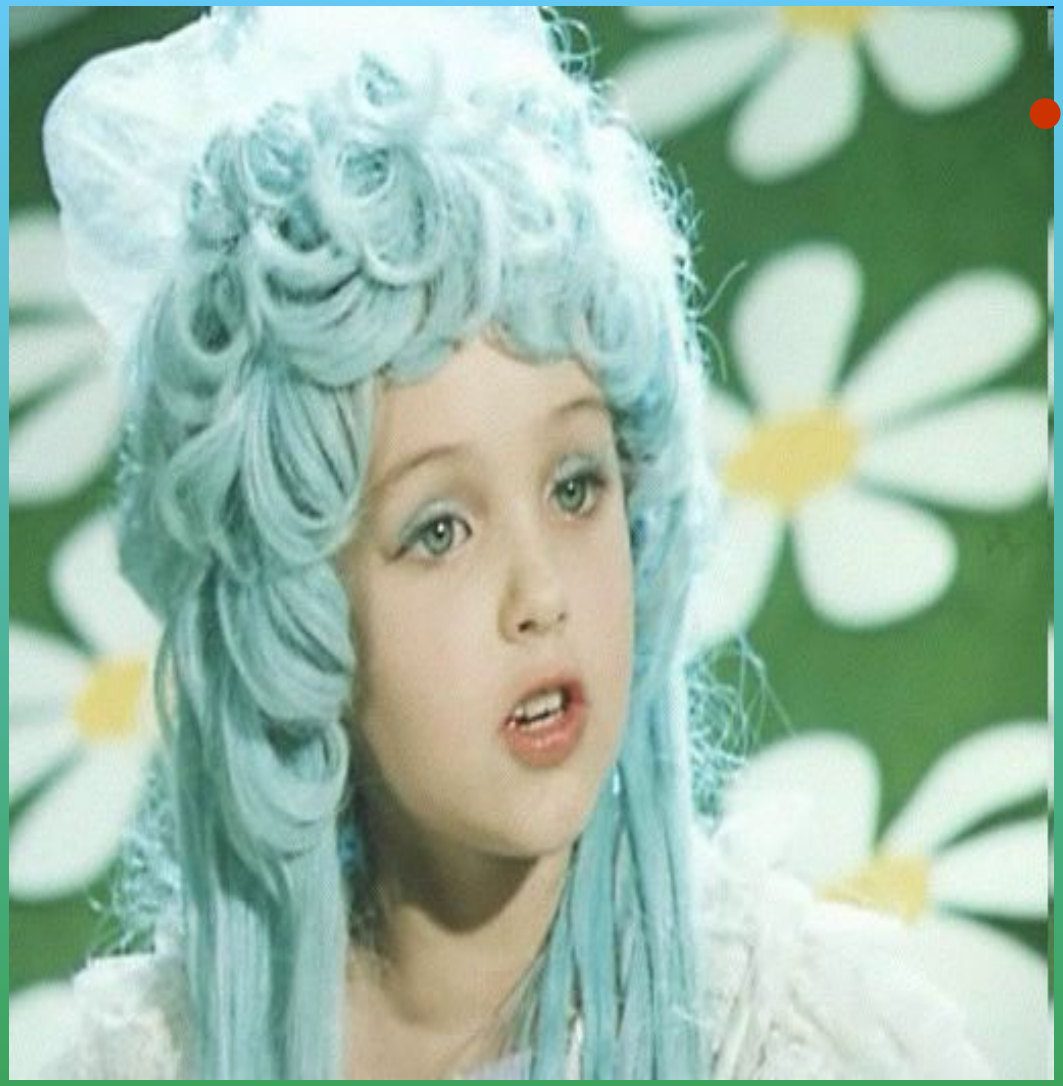

- М
  О
  Л
  О
  Д
  Ц
  Ы
  !