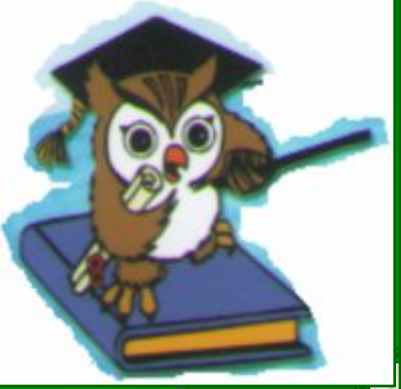

Урок математики по учебнику

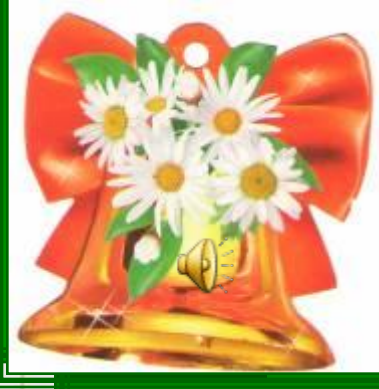

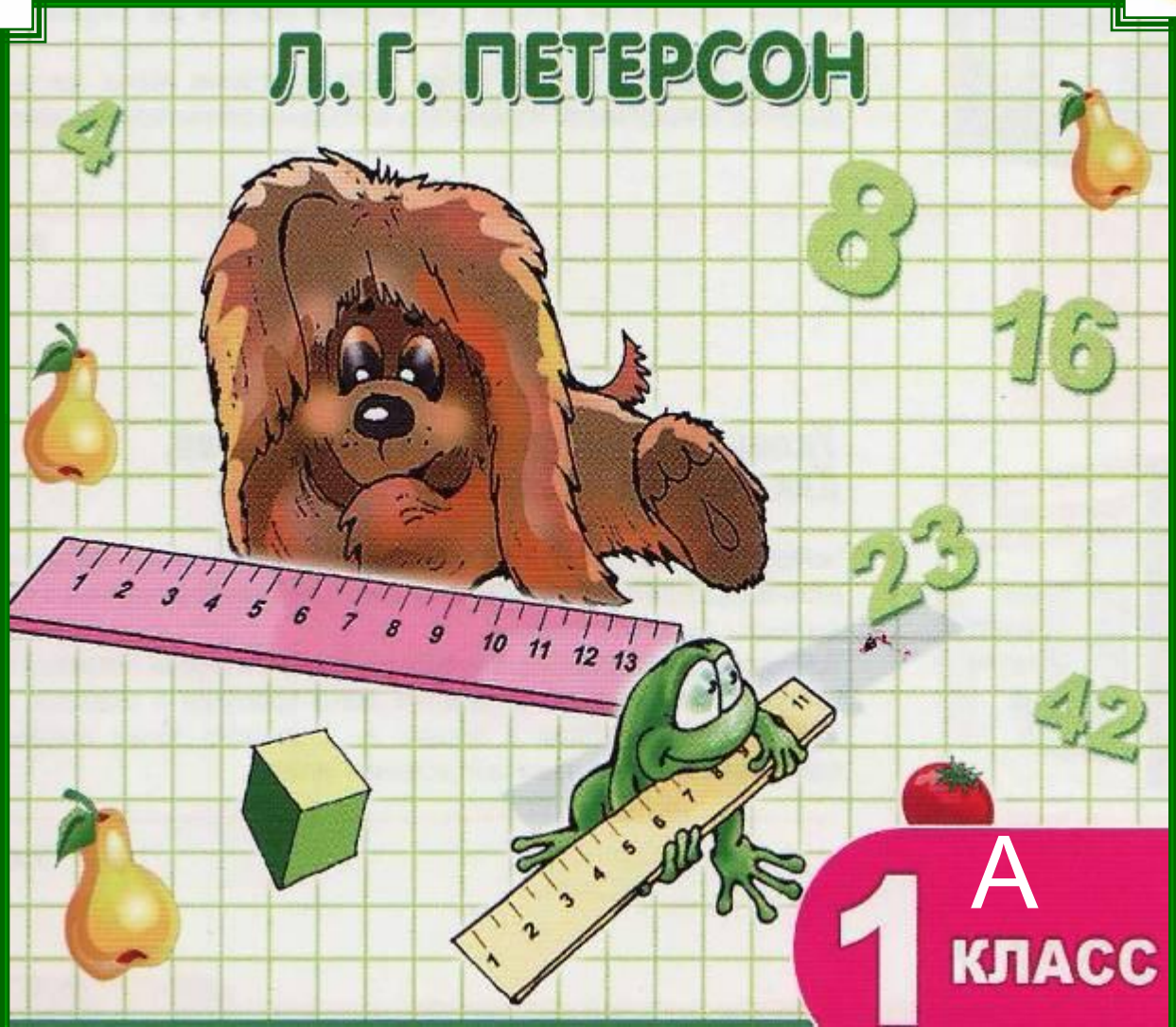

1

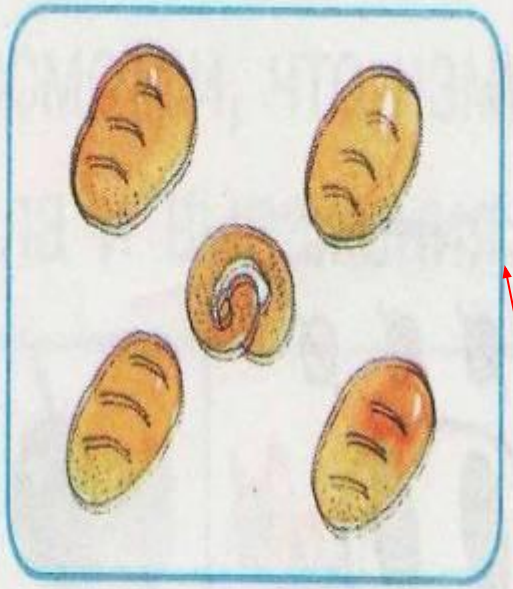

5

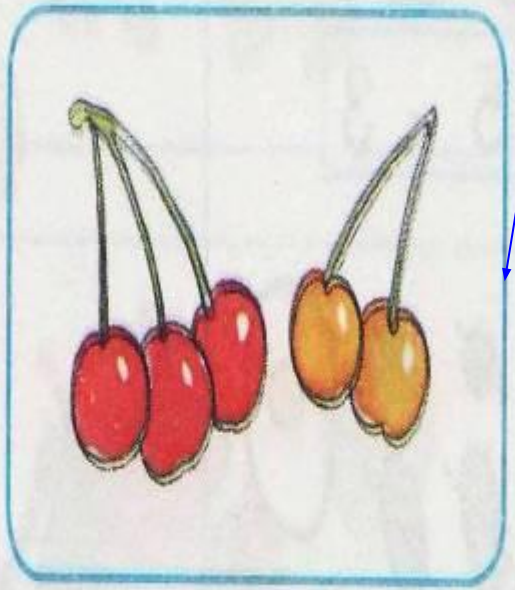

5

2+3

1+1+2

1+4

3+2+2

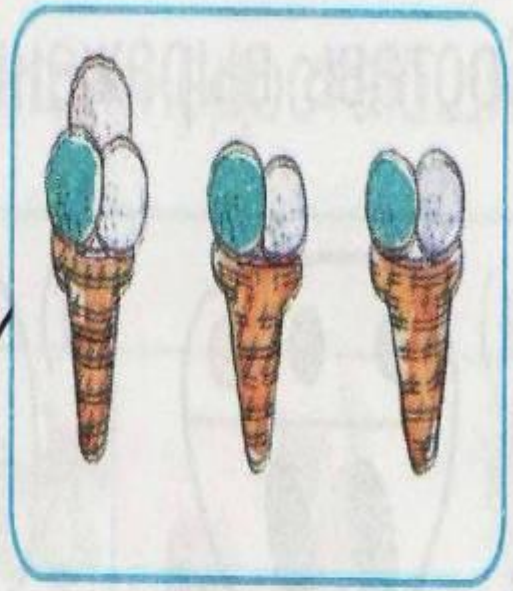

7

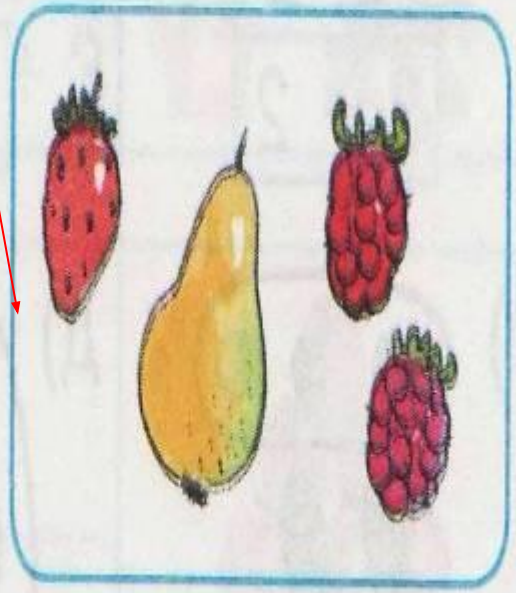

4

2

>, <, =

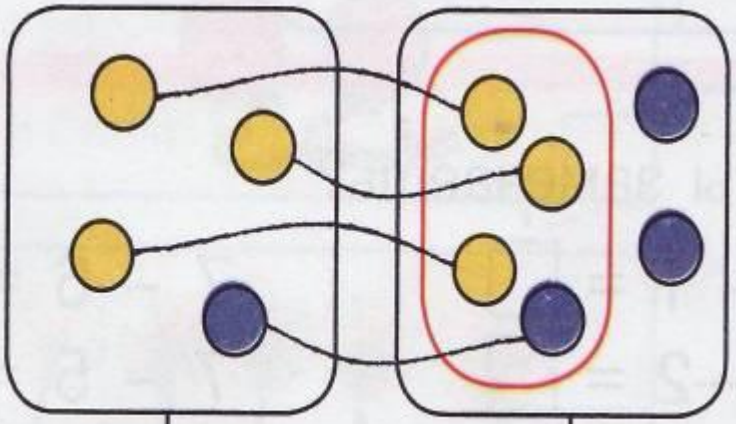

3 + 1 < 3 + 3

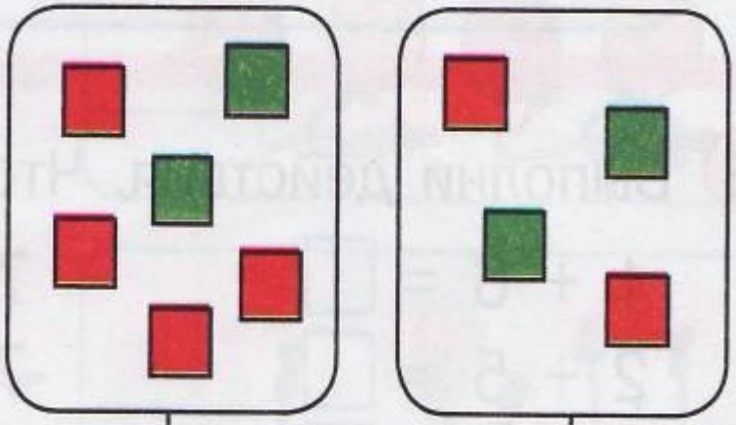

2+4 > 2+2

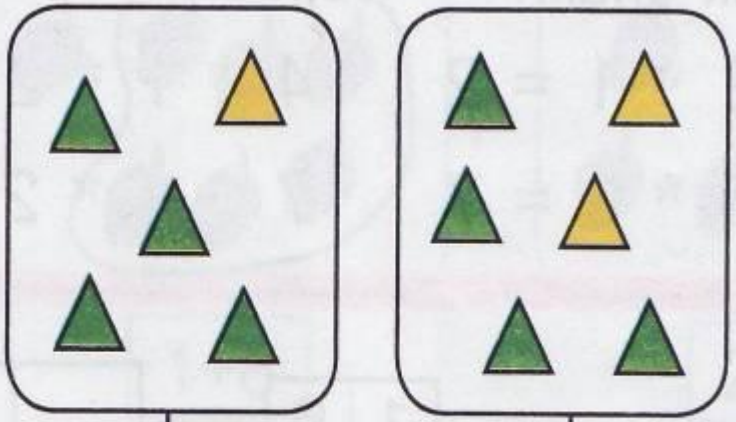

4+1 < 4+2

2 + 1 < 2 + 3

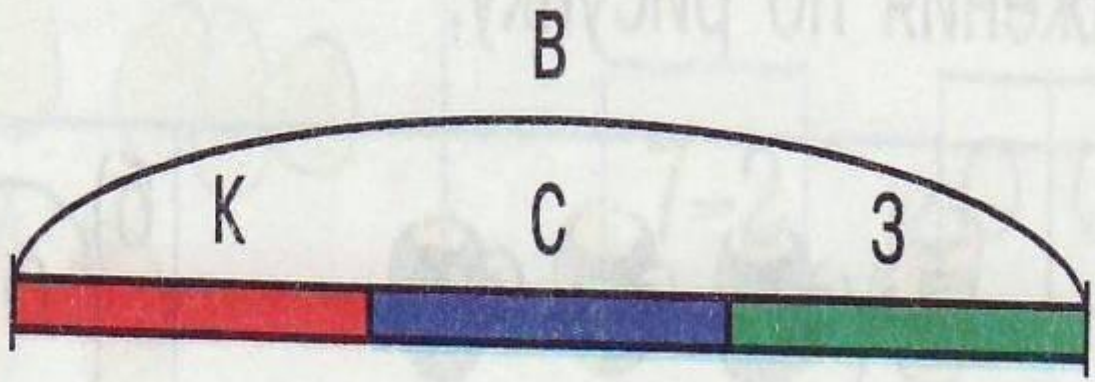

В = К + С + З

К + С = В – З

К = В – С – З

В – С = З + К

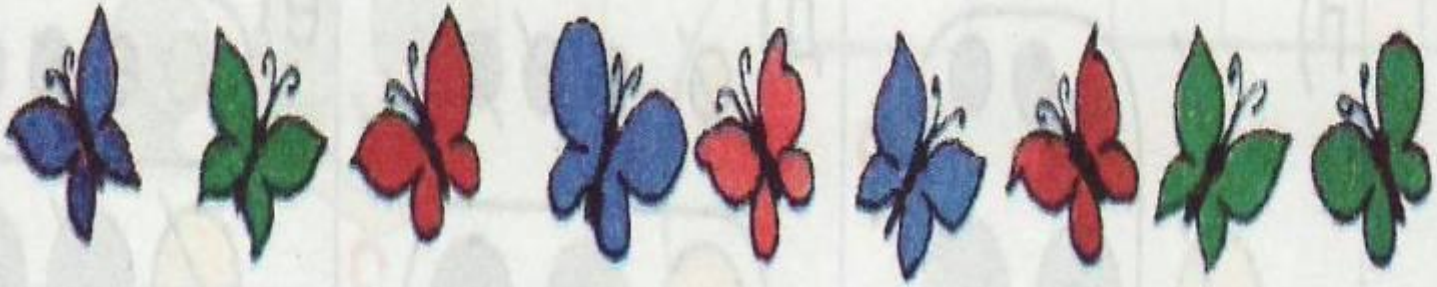

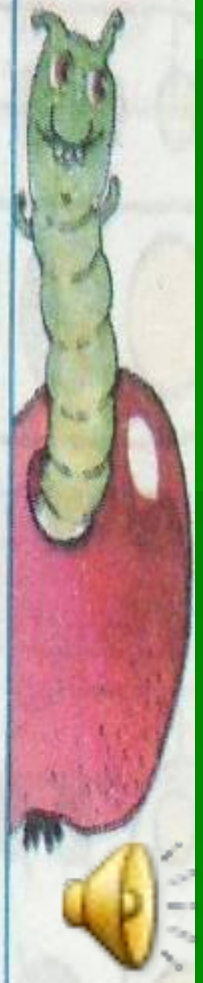

Сколько спрятались треугольников?

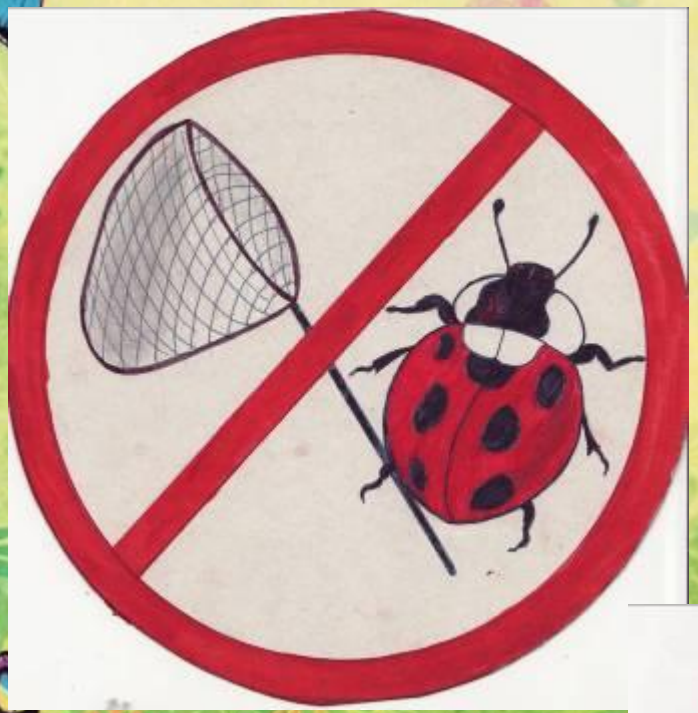

АМК КМБ АМБ

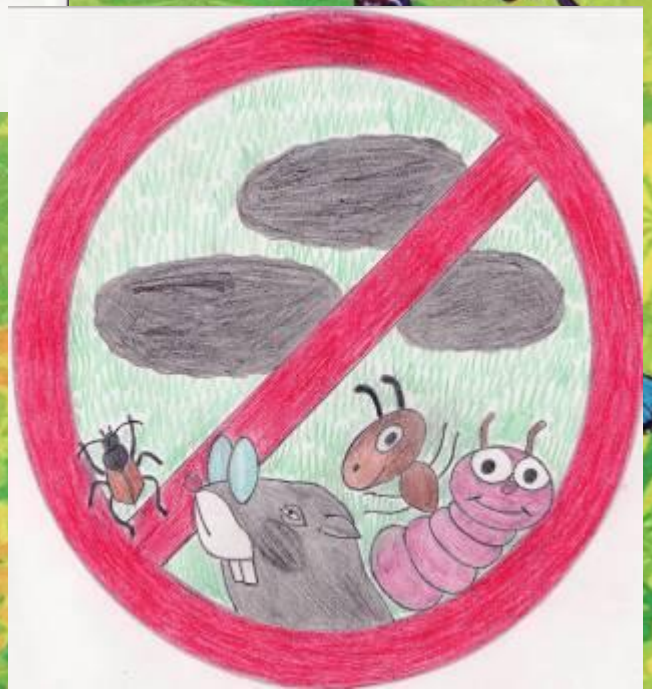

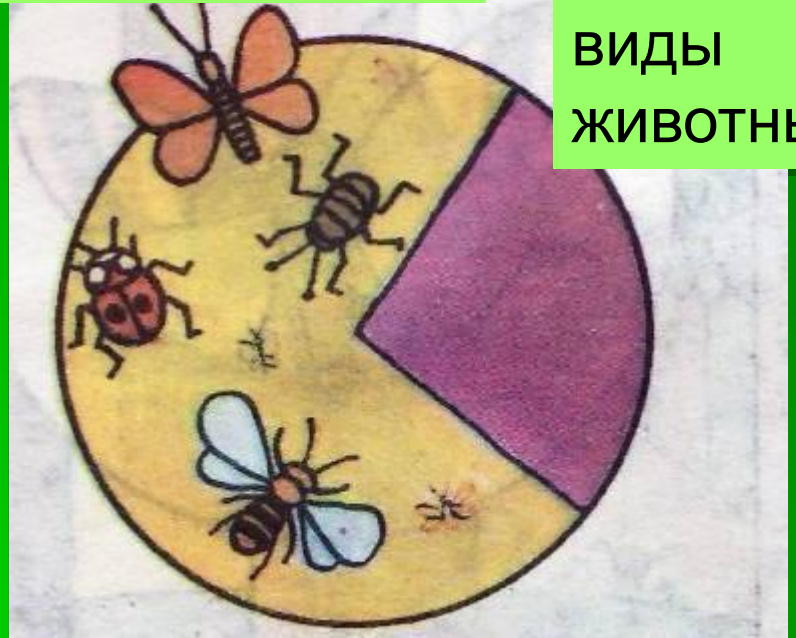

Червей-22000 видов.

Птиц-16000 видов.

Млекопитающих-13000видов (люди, кошки, собаки, киты и другие.)

1500000 видов насекомых.

Все остальные виды животных.

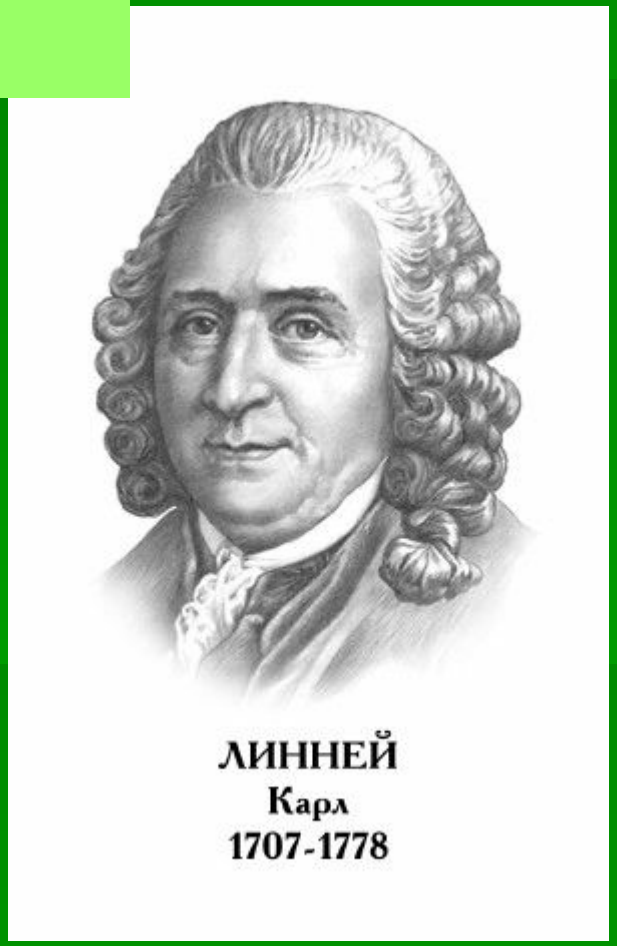

УЧЕБНИК КОНФЕТА ПОДЪЕЗД

7 – 1 = 6 7 – 3 = 4 7 – 2 = 5

7 – 2 – 1 = Н 4 – 1 – 2 = С 3 + 4 – 2 = Ц

5 – 4 + 1 = О 2 + 2 + 2 = Е 4 – 3 + 2 = Л

с	о	л	н	ц	е

Солнце-звезда.

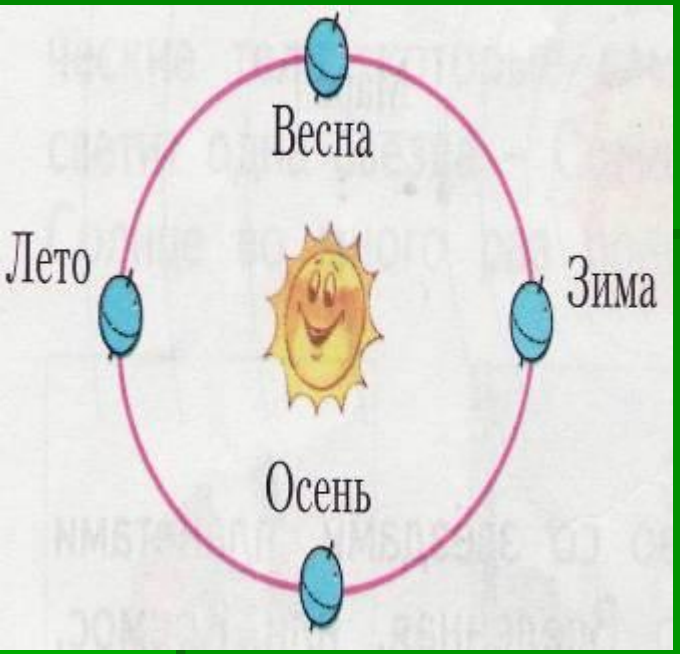

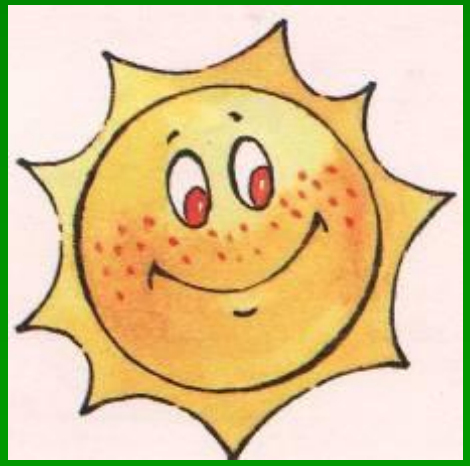

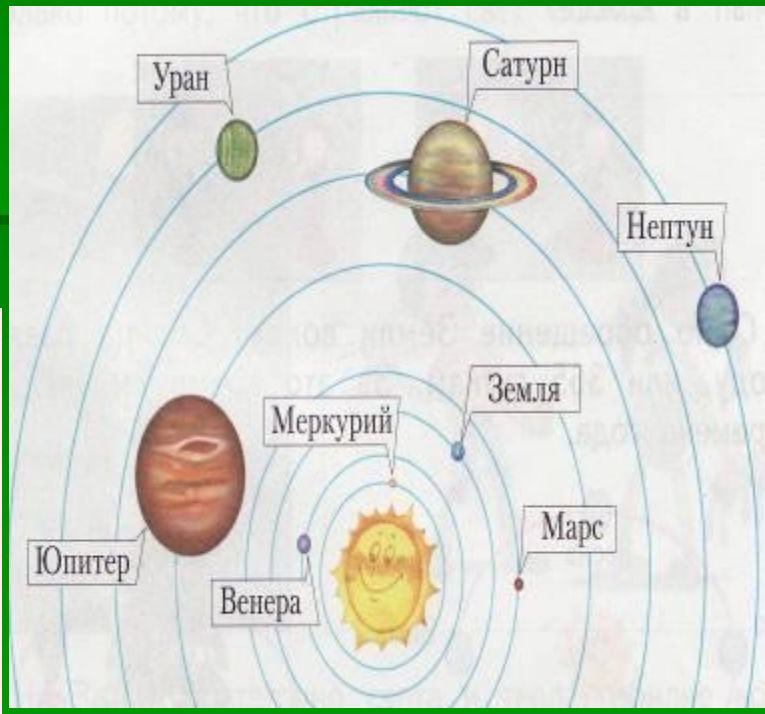

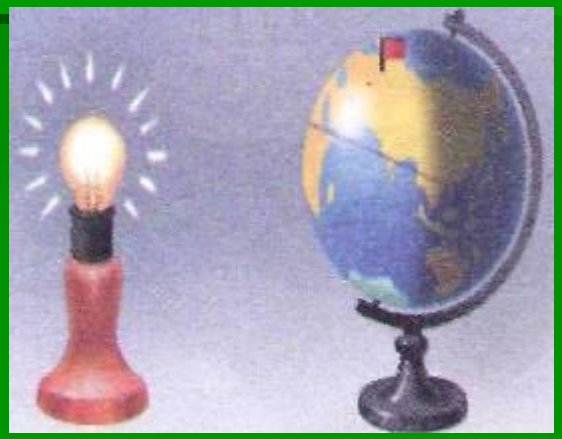

Сколько раз вы облетели с Землёй вокруг Солнца?

Молодцы!