0 1 2 3 4 5 6 7 8 9 10

Что узнали. Чему научились.

=

+ -

Лучики взяли,
К сердцу прижали.
Людям отдали.

ПРЯМОЙ СЧЁТ

0, 1, 2, 3, 4, 5, 6, 7, 8, 9, 10.

ОБРАТНЫЙ СЧЁТ

10, 9, 8, 7, 6, 5, 4, 3, 2, 1, 0.

http://alda.ucoz.ru

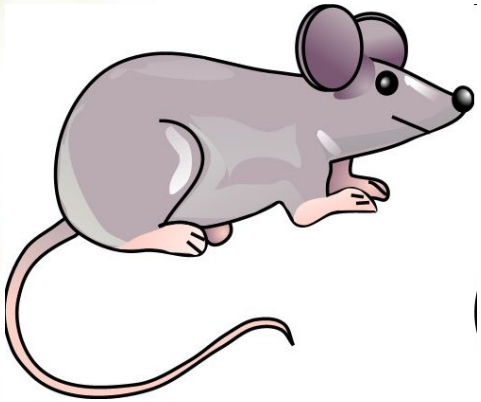

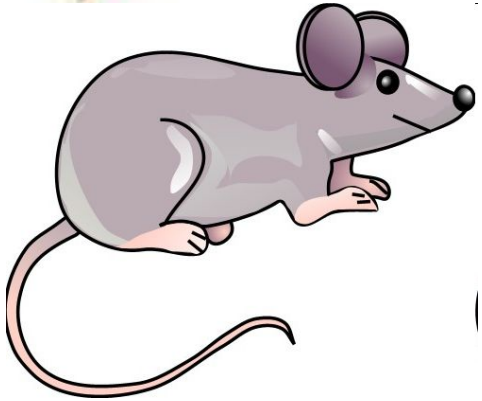

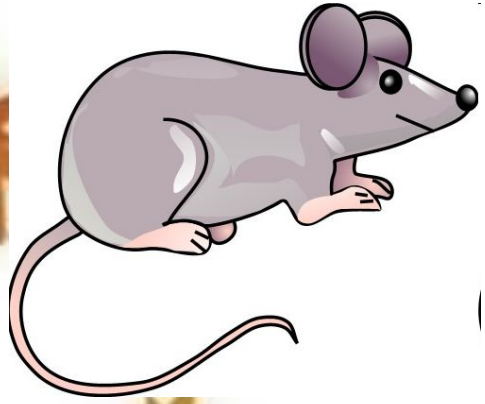

Сколько ушек у

3 мышек?

6

Яйцо варится 5 минут.
Сколько минут будут вариться
2 яйца?

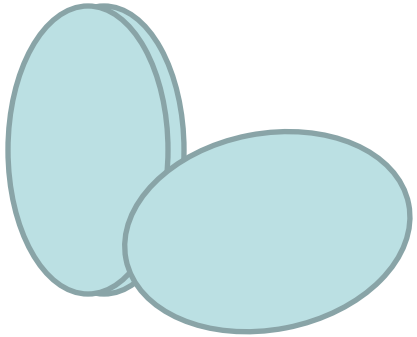

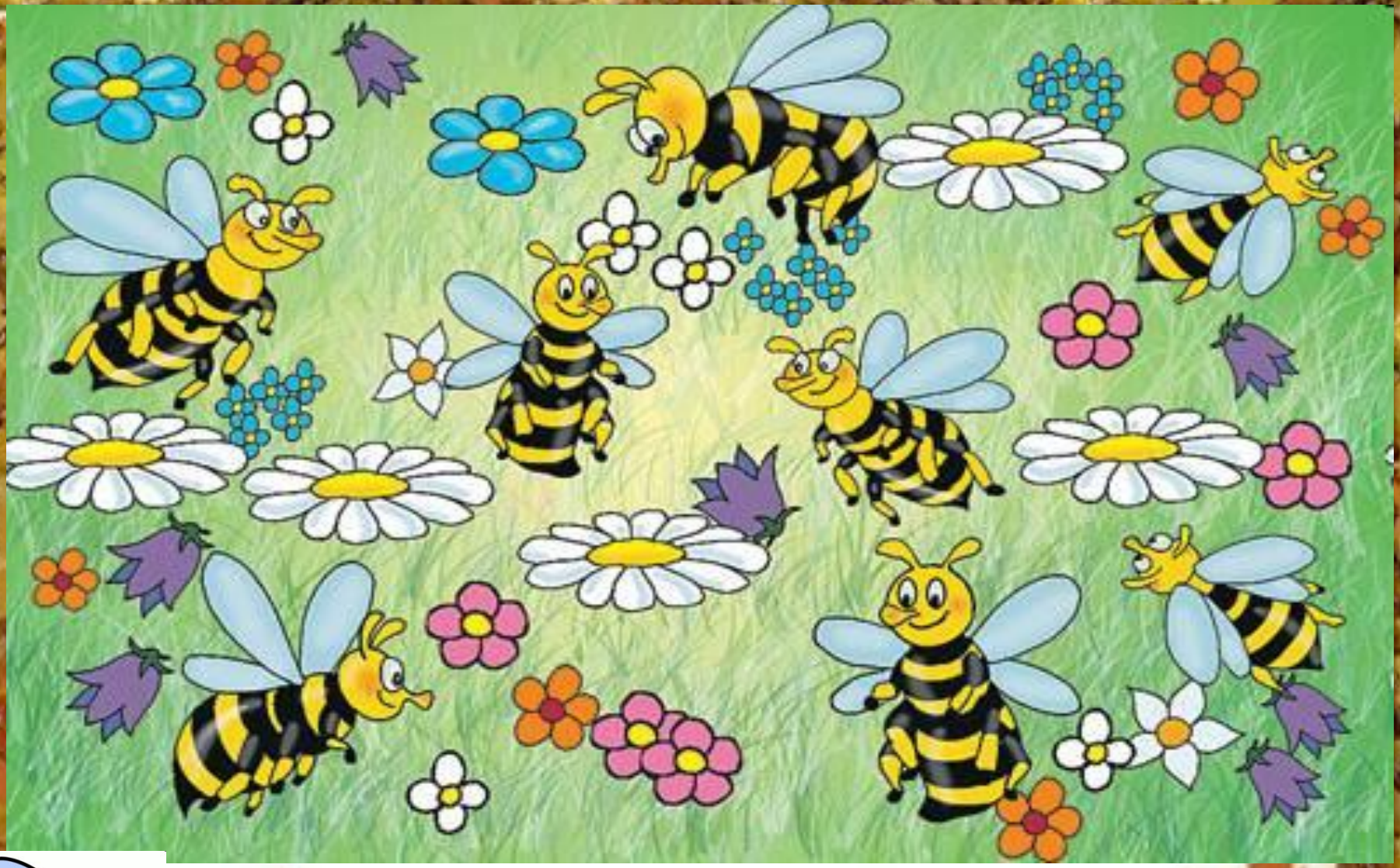

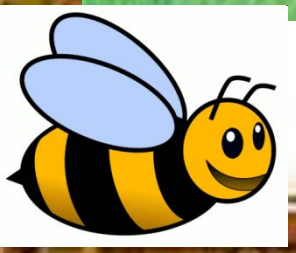

8

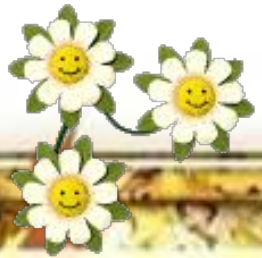

5

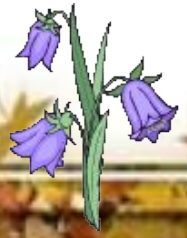

7

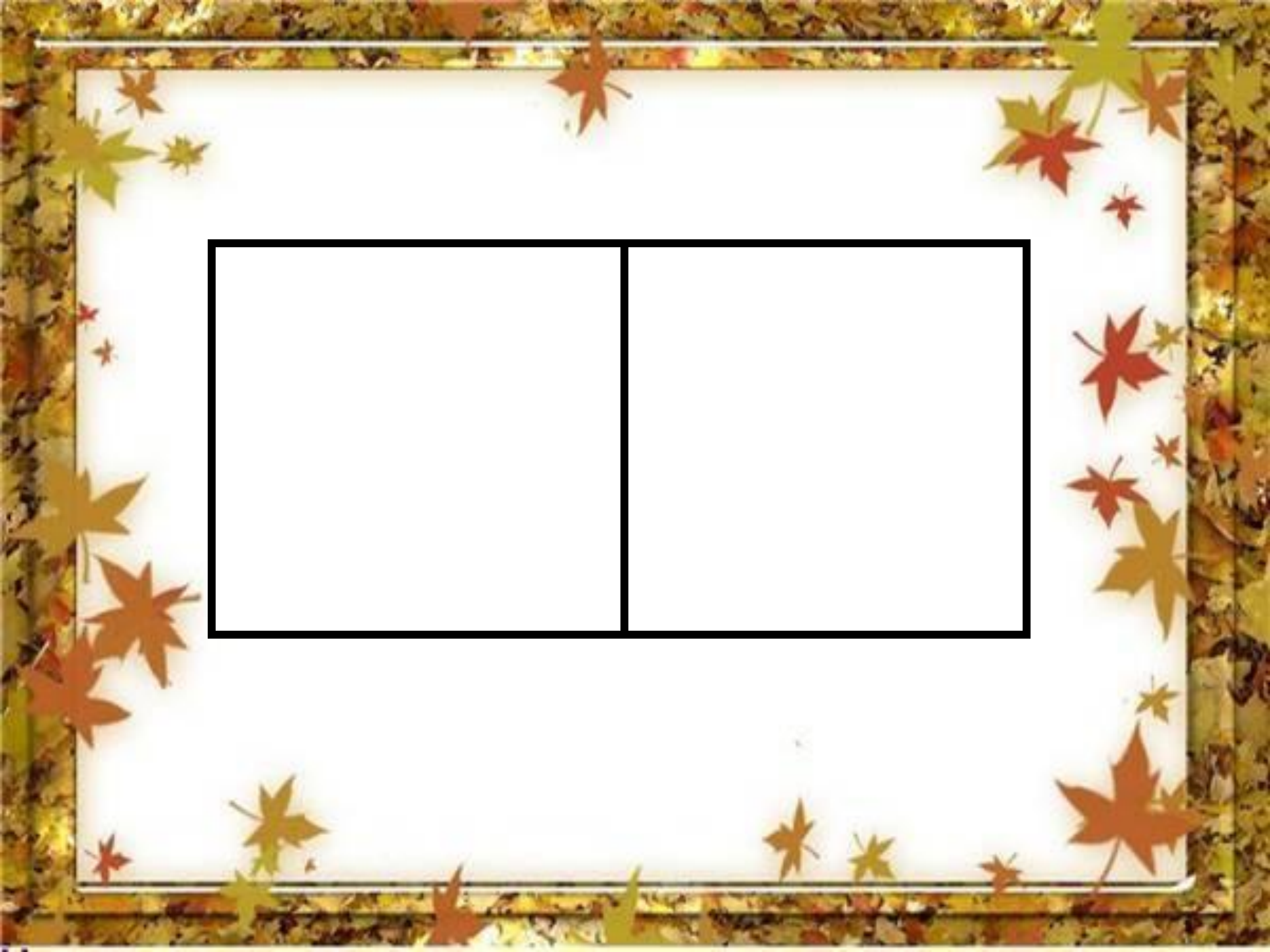

$$3 + 2$$

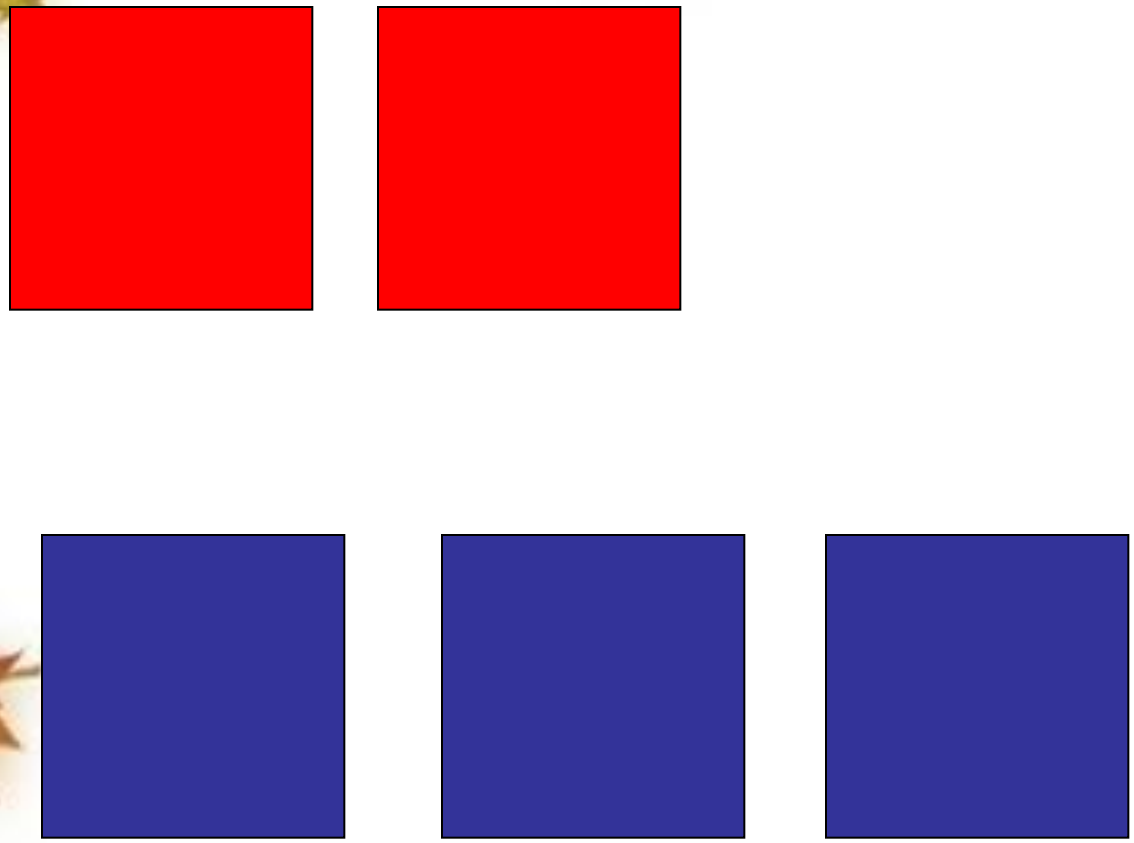

$$3 + 2 = 5$$

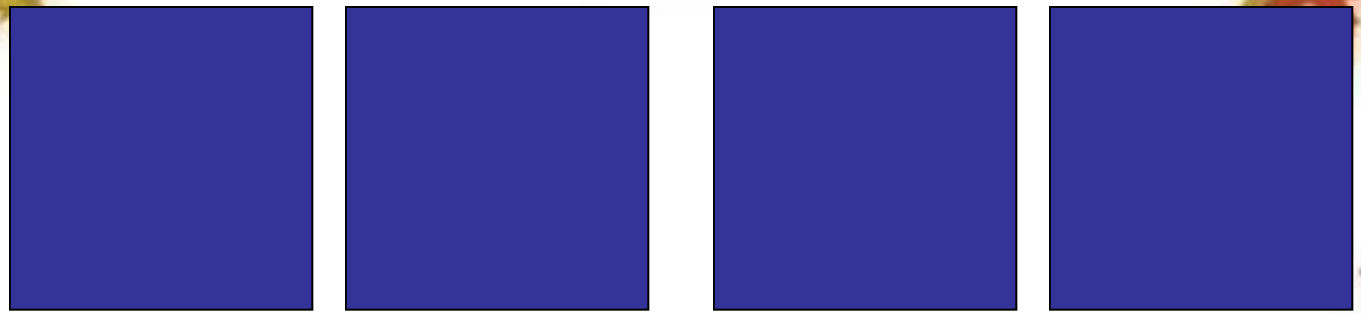

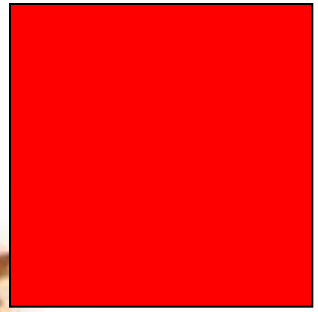

$$1 + 4 = 5$$

$$5 - 2 = 3$$

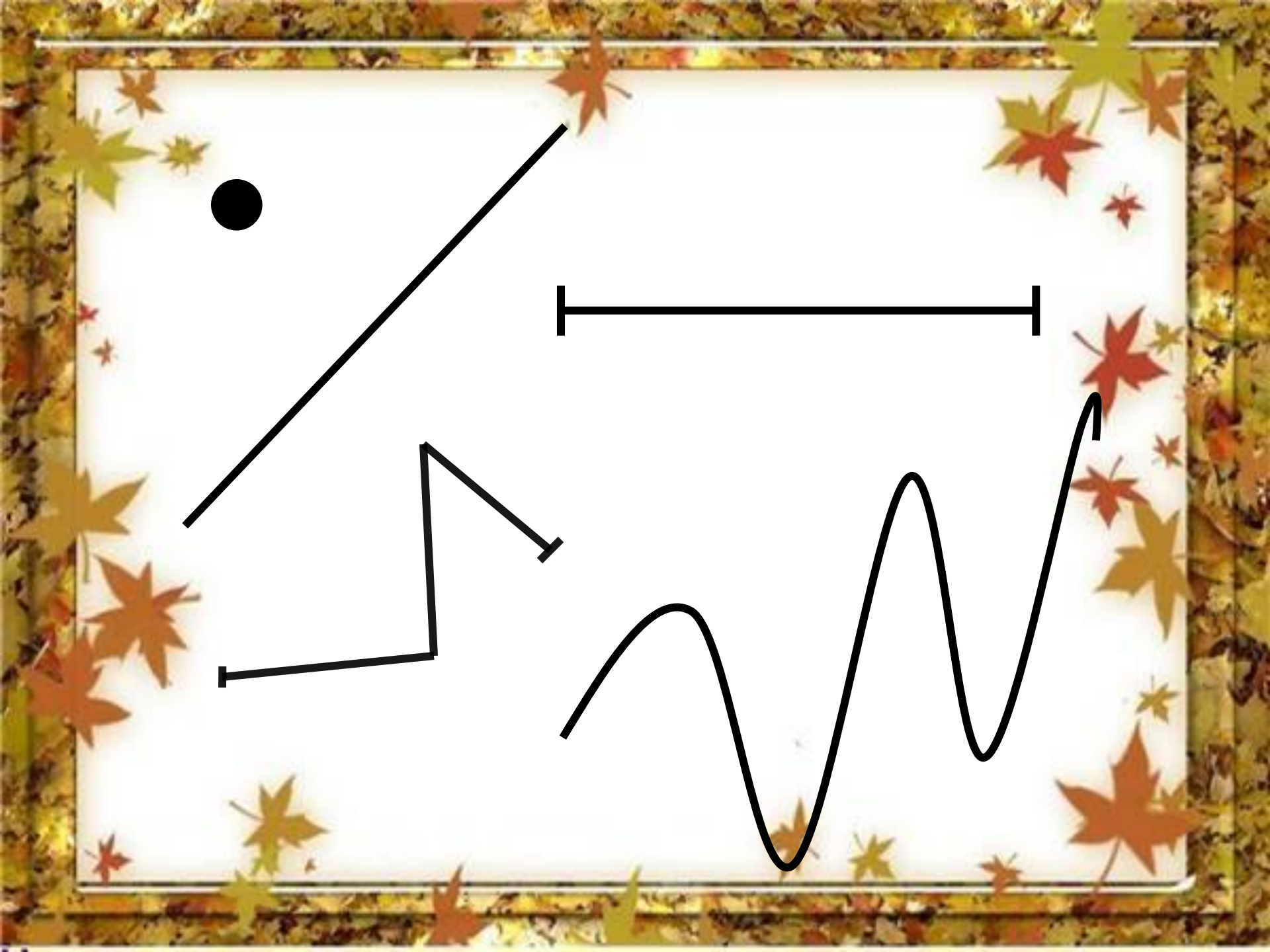

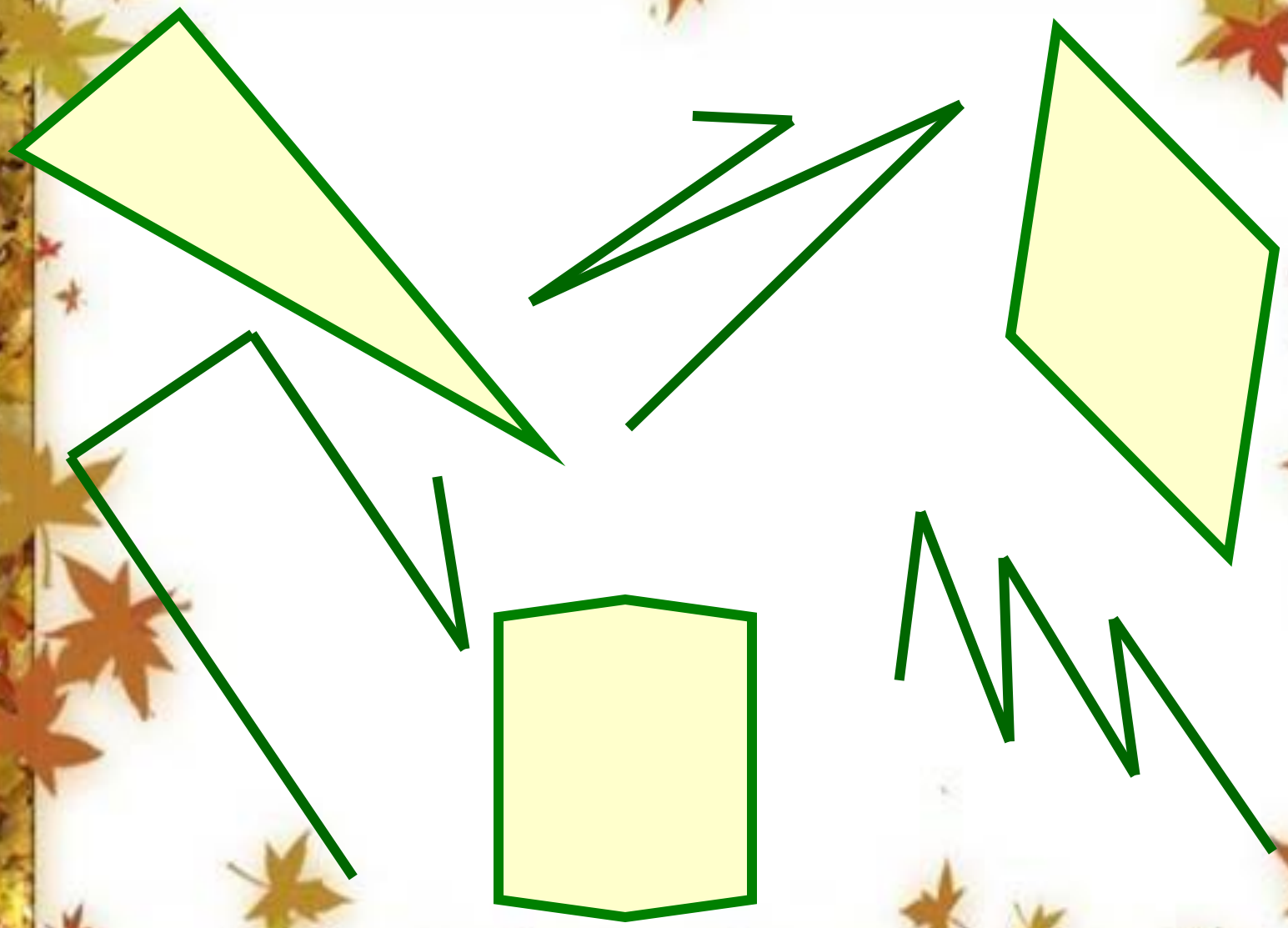

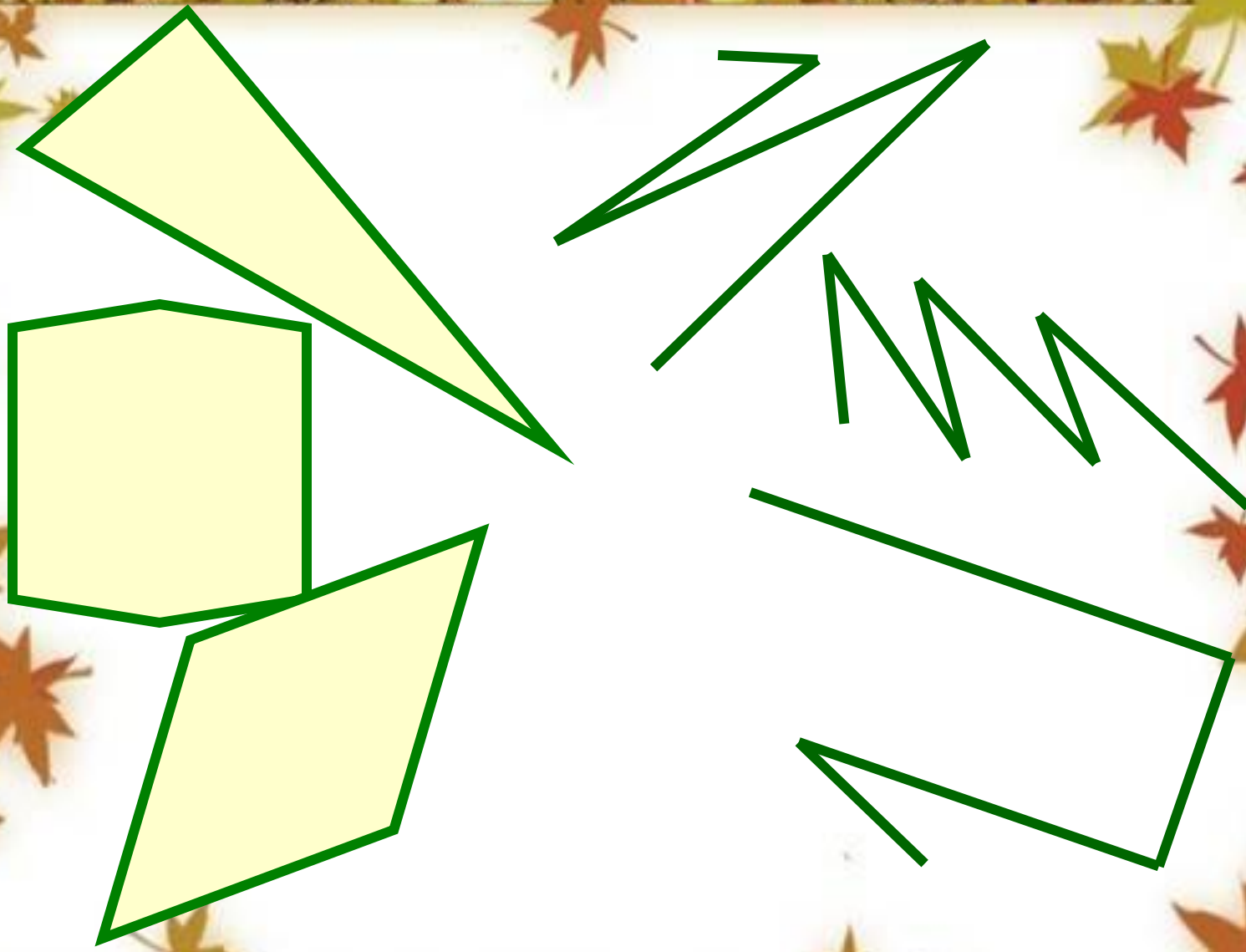

Работа в тетради с. 17

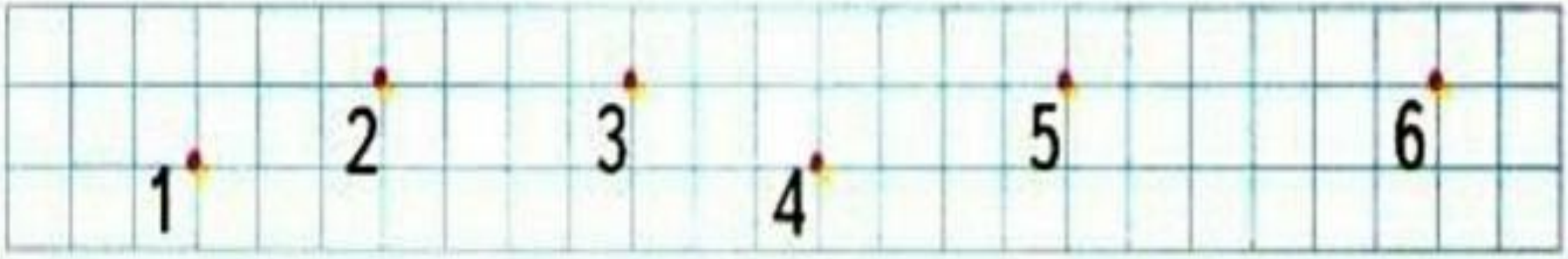

Соедини точки отрезками по порядку номеров

Работа в тетради с. 17

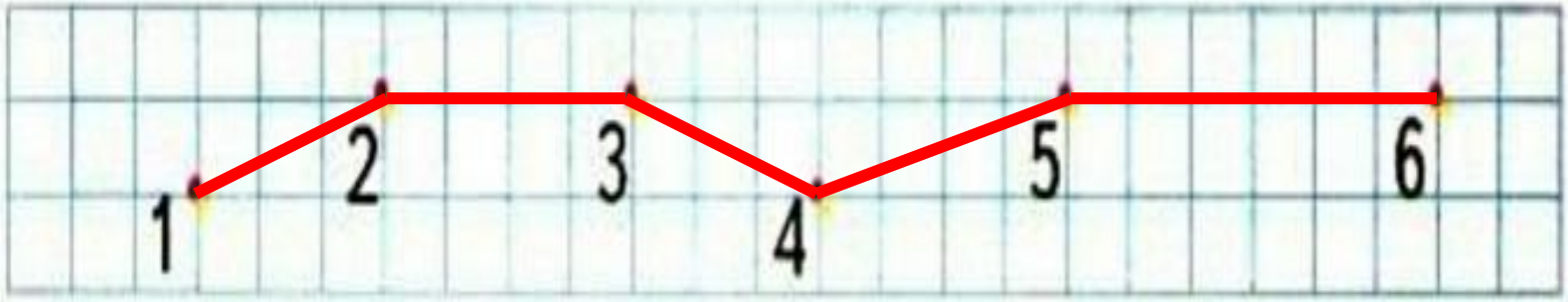

Какая фигура получилась?

Работа по учебнику

с. 44 - 45

Что узнали. Чему научились.

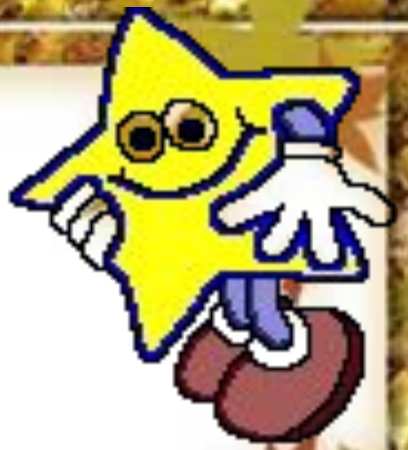

МОЛОДЦЫ!

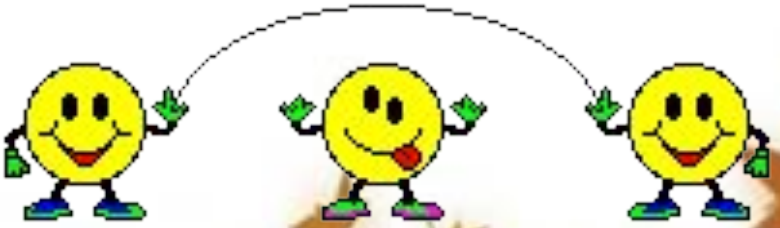