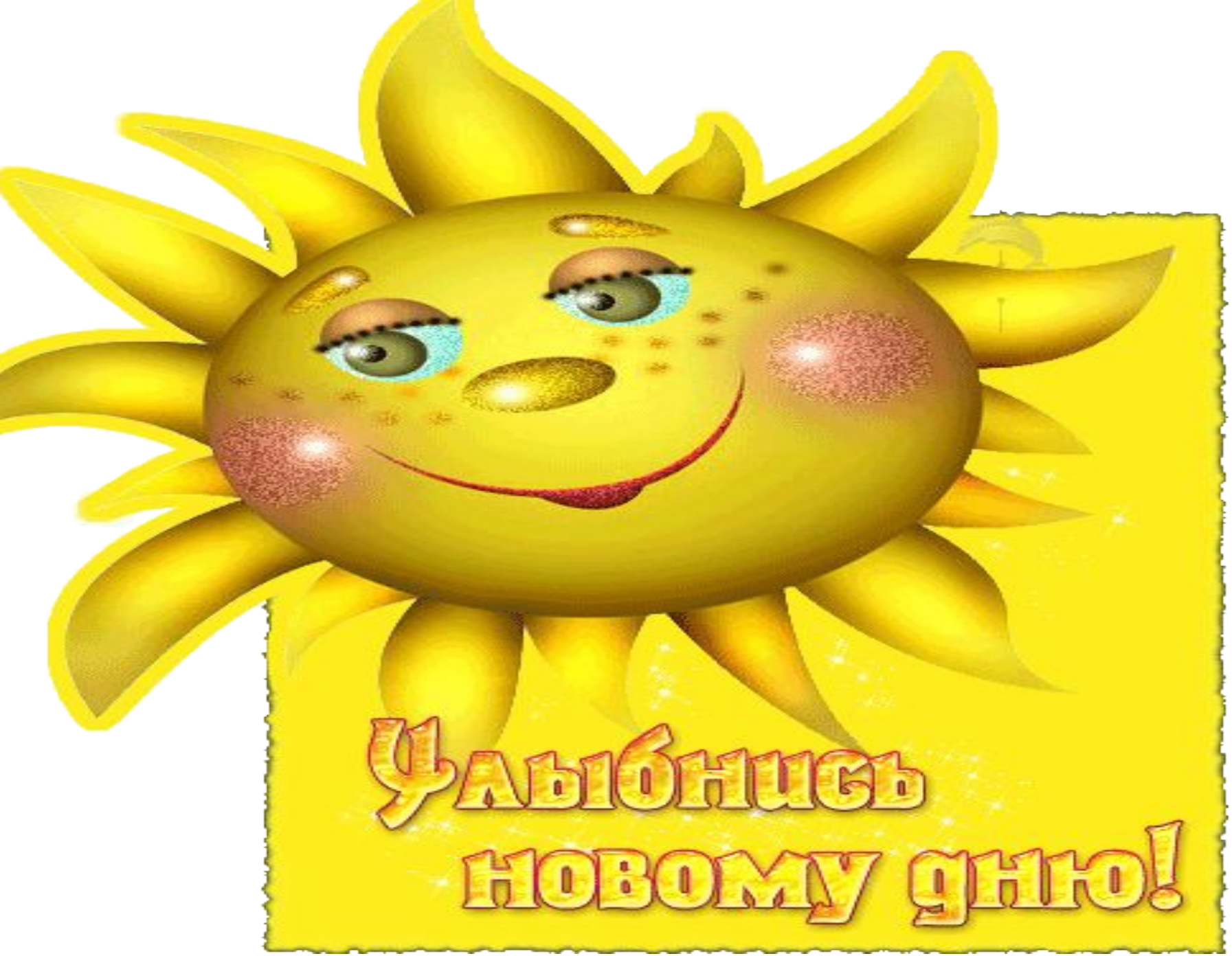
Улыбнись
новому дню!

Маршрутный лист
(Что будем делать на уроке?)

- **Математический диктант**
- **Работа с геометрическими фигурами**
- **Группы математических выражений**
- **Решение задачи.**
- **Решение примеров.**

Тема урока:

«Сложение и вычитание в пределах 10»

Минутка чистописания

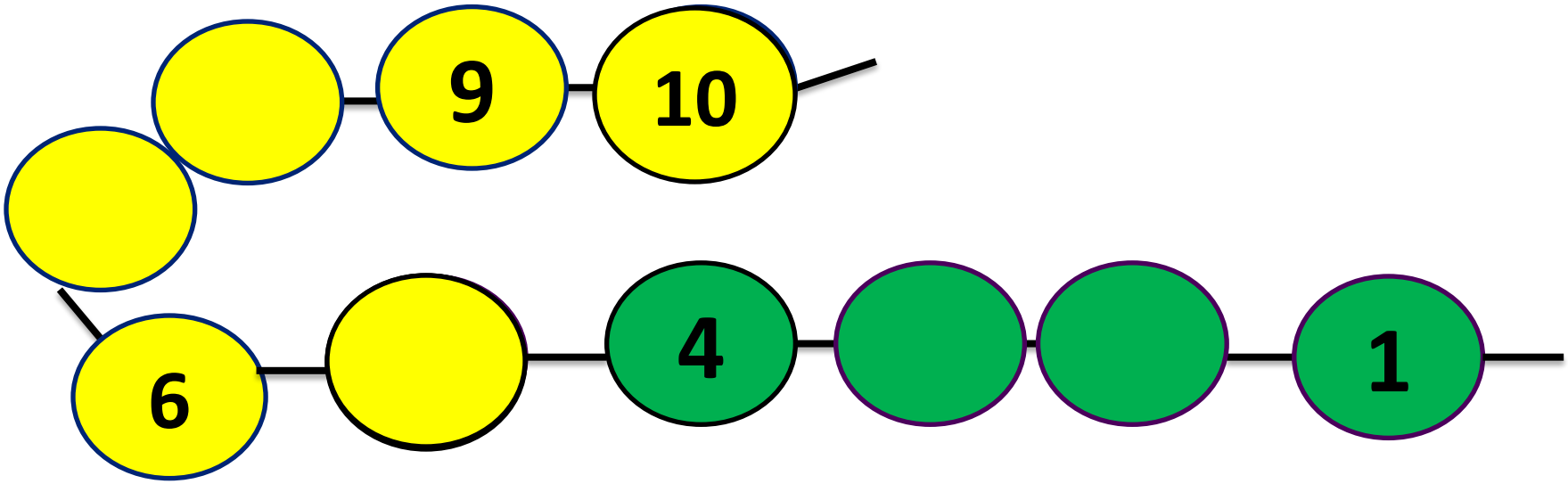

2 3 5 7 8

4	3	5	8	9	6
ё	ч	р	о	е	н

Проверяем

3	4	5	6	8	9
Ч	ё	р	н	о	е

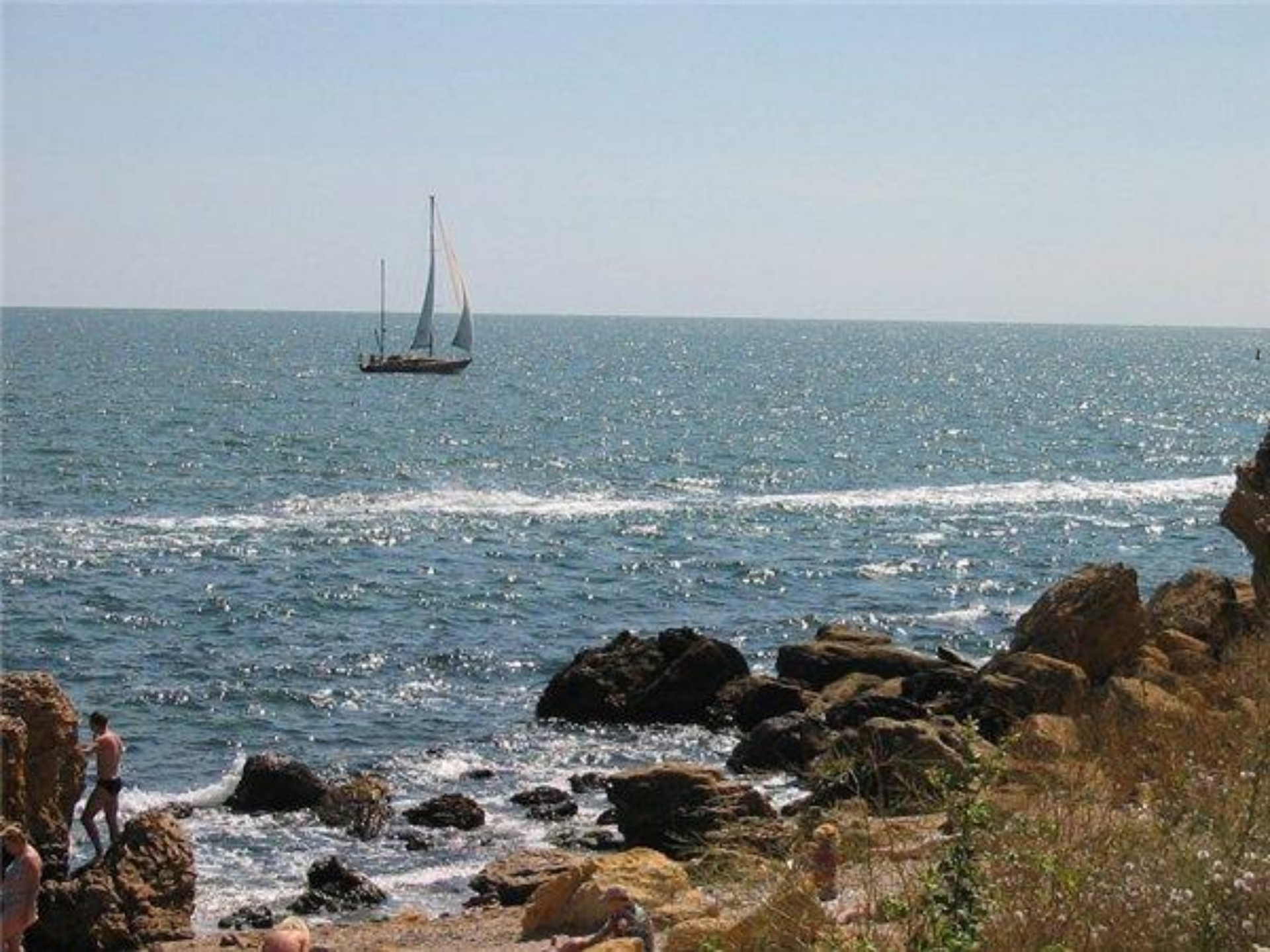

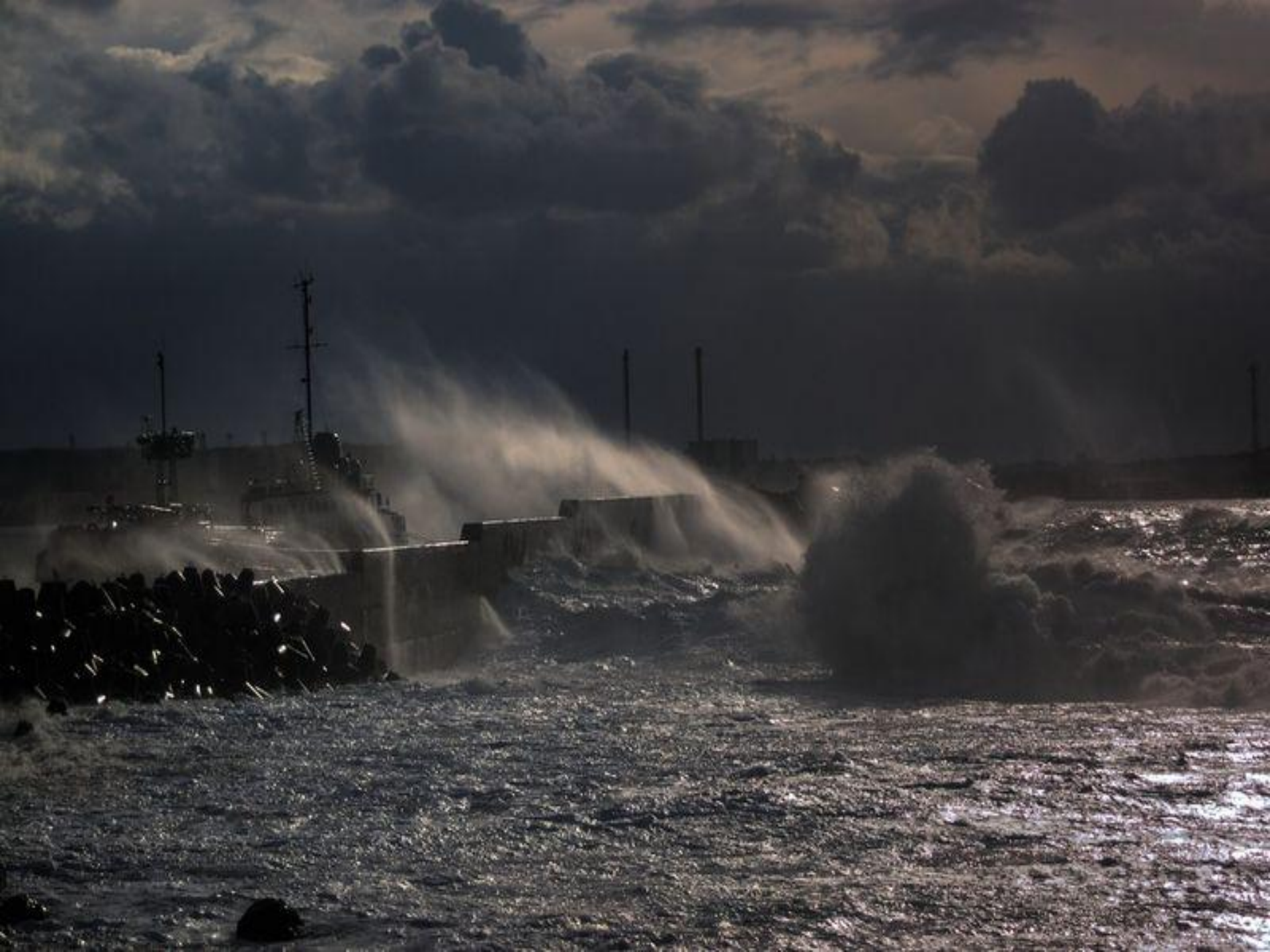

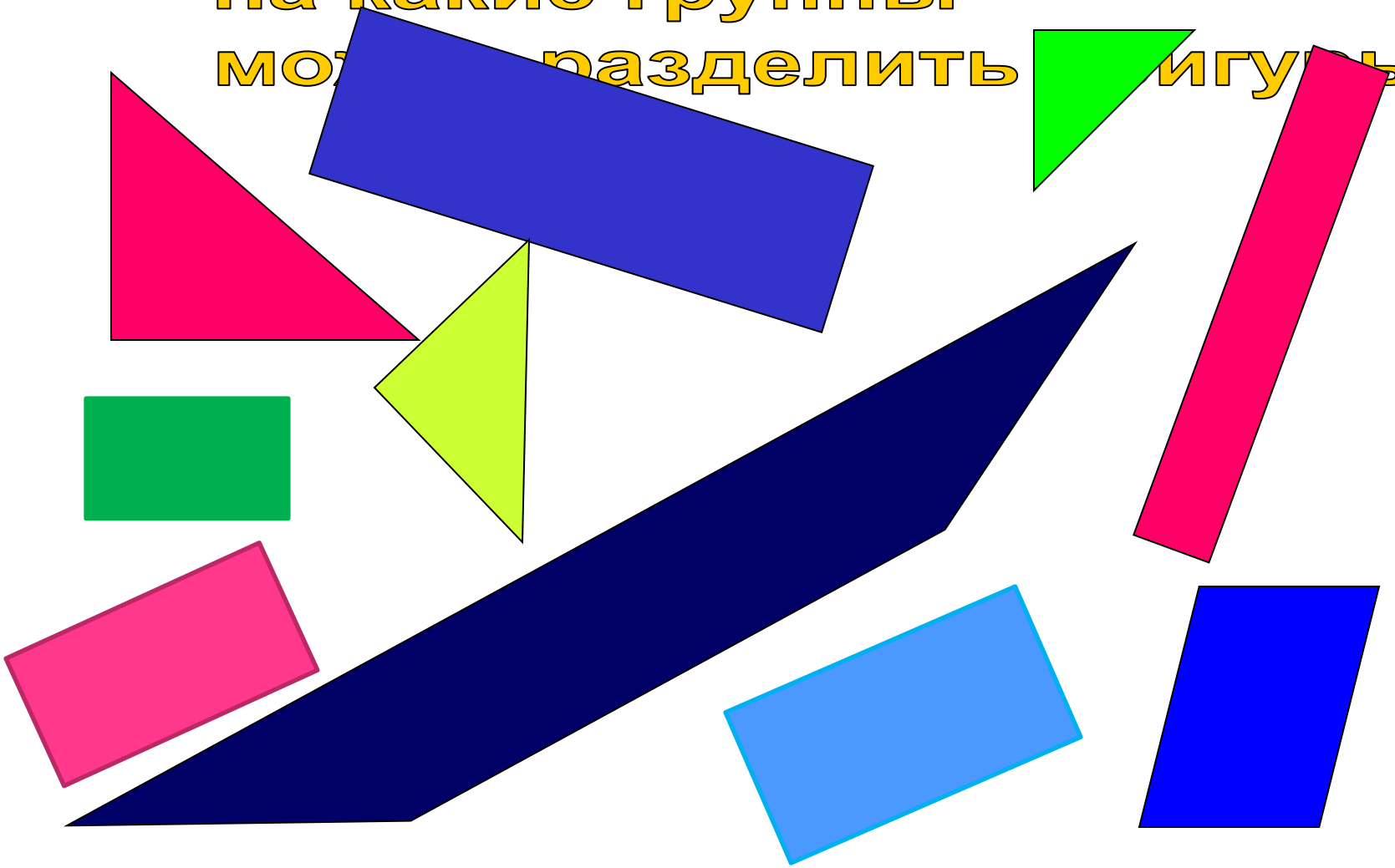

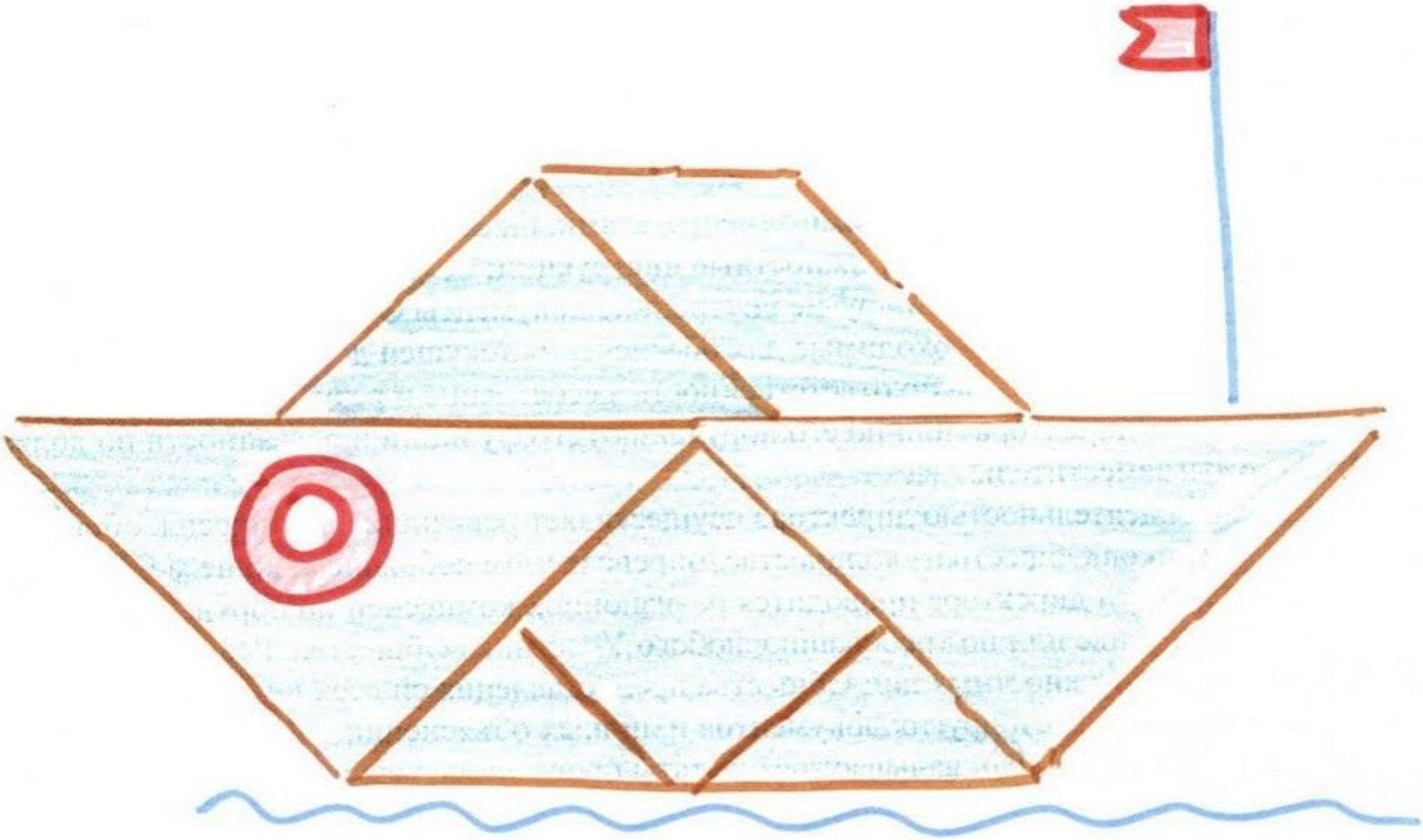

на какие группы
мо разделить игуры?

Раздели на две группы

8+ □ =10

10-3= □

6+ □ =9

5+2= □

□ -4=5

10-8= □

□ +5=9

8- □ =3

Проверь себя

8+2=10	10-3=7
6+3=9	9-4=5
5+2=7	10-8=2
4+5=9	8-5=3

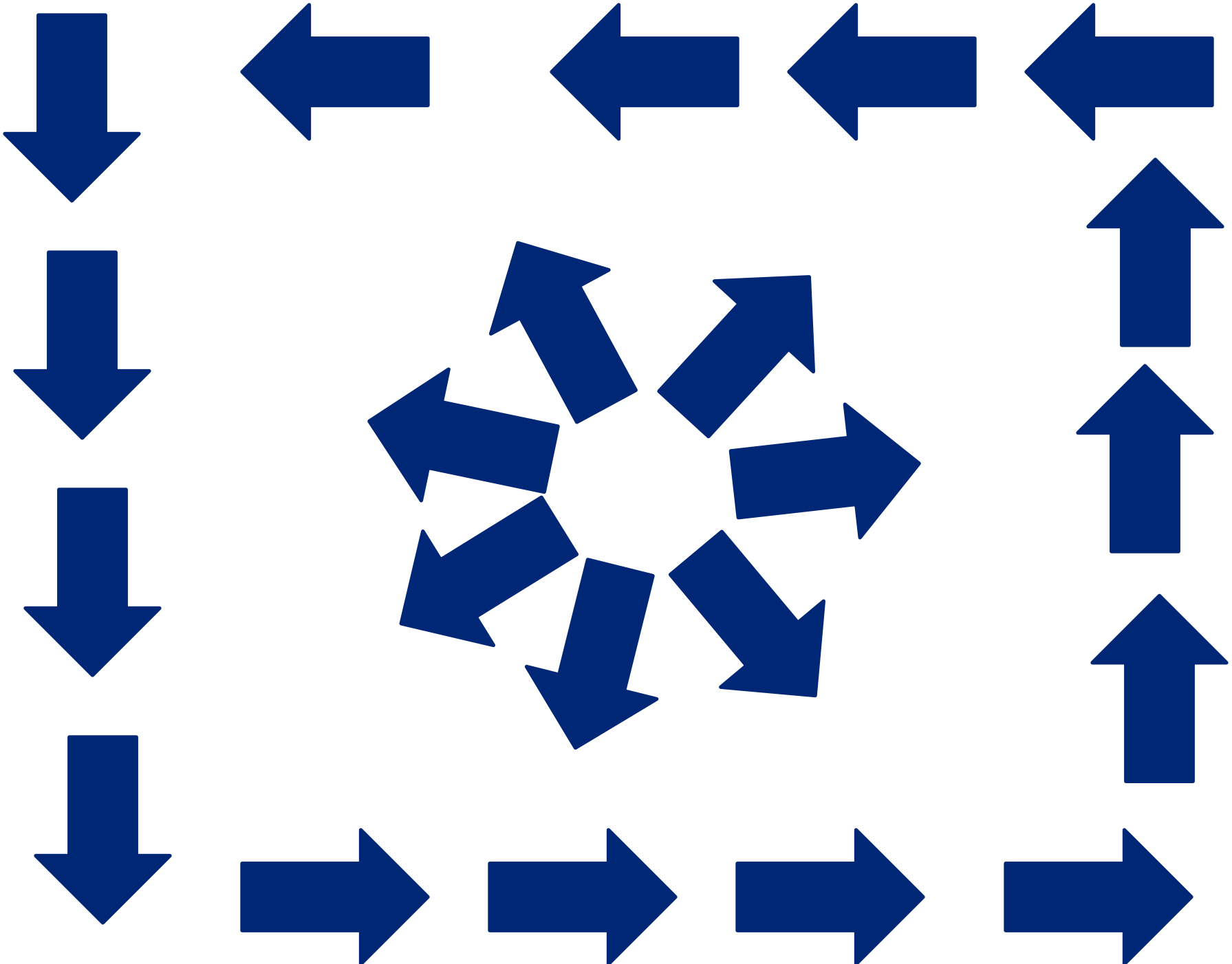

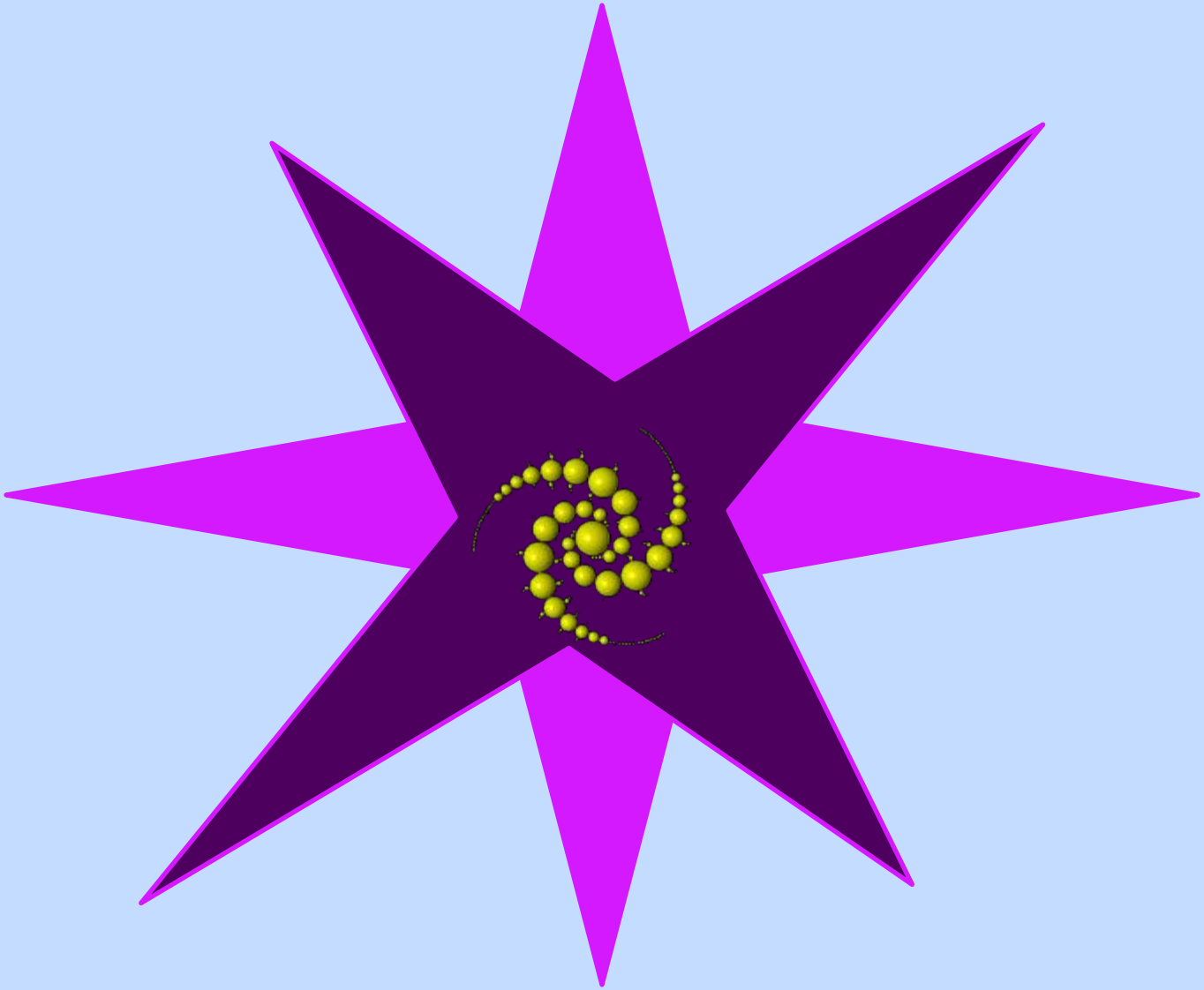

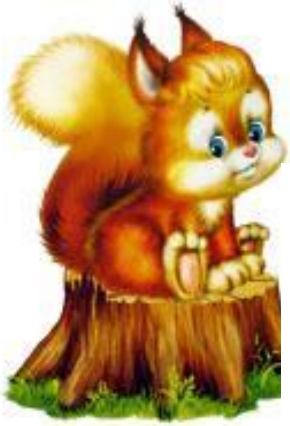

2

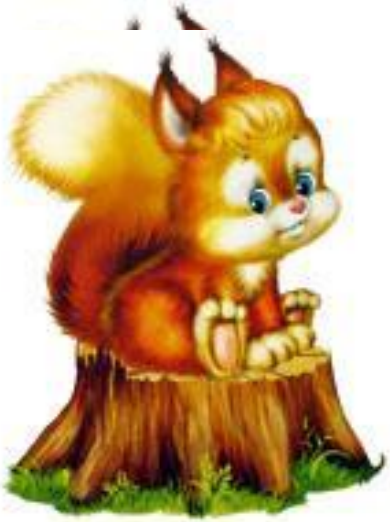

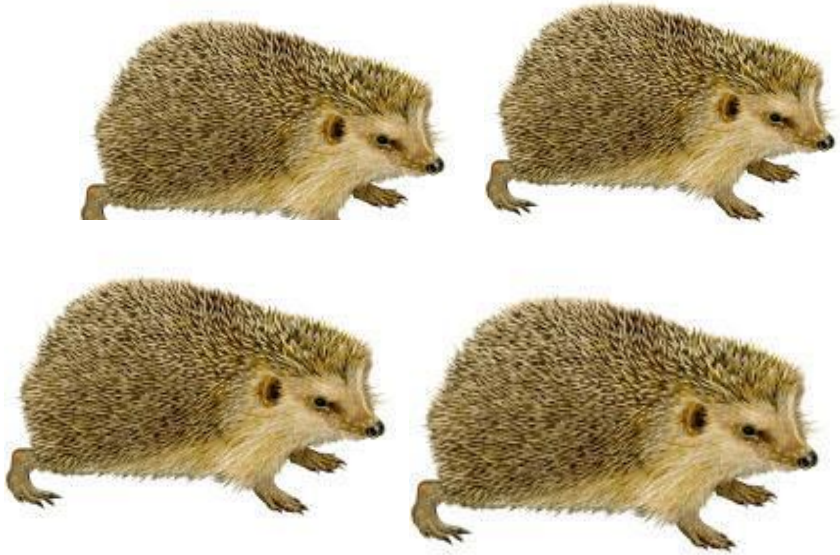

4

5+4= 9	10-4= 6
2+8= 10	8 - 3=5
0+8= 8	9 - 2=7
6+3= 9	7 - 5=2

10-2+0=8	7-3+5=9
10-4+2=8	8-2+1=7
8 -5+6=9	10-0-4=6
5 -3+4=6	9-3-4=2

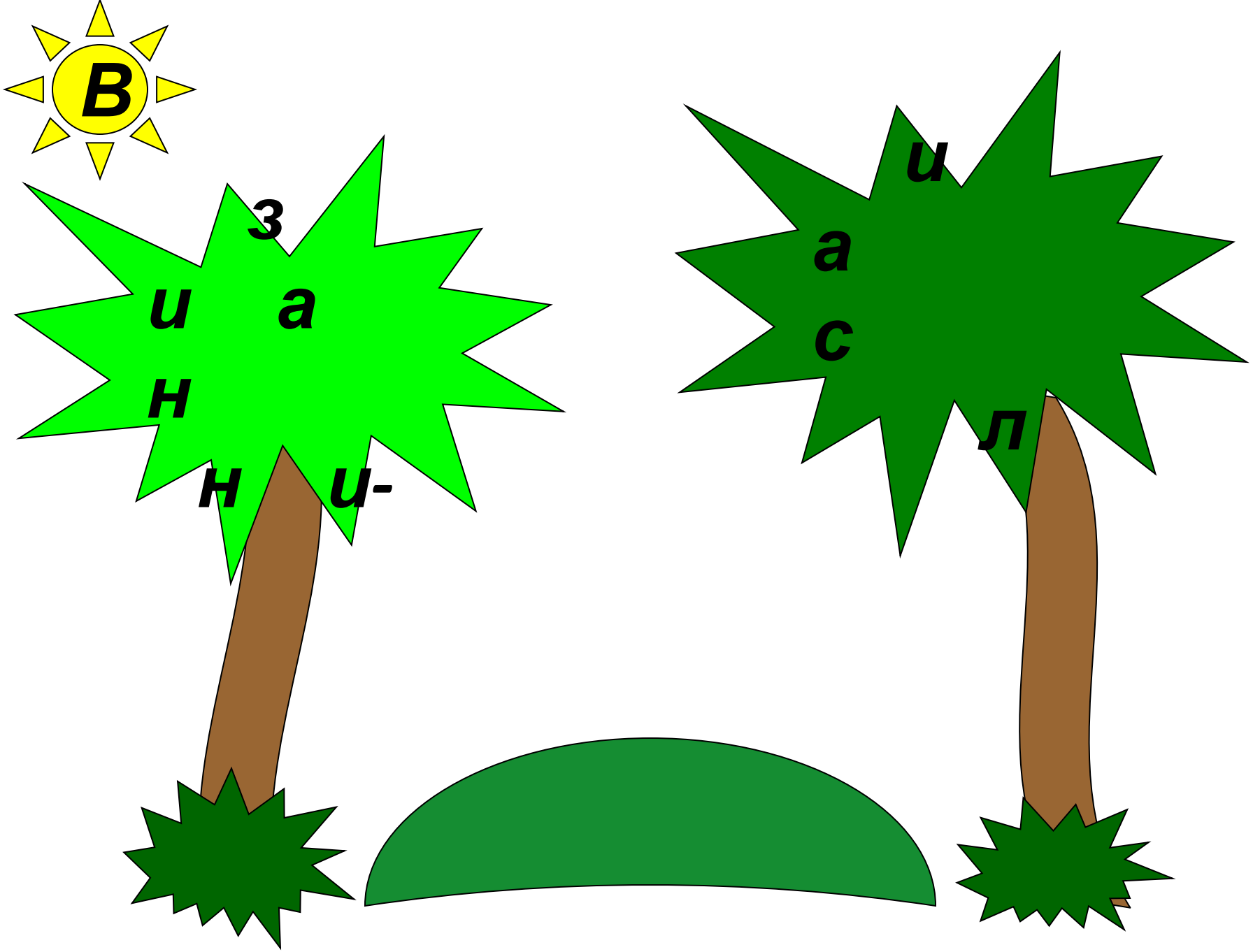
В
з
и а
н
н и-
и
а
с
л

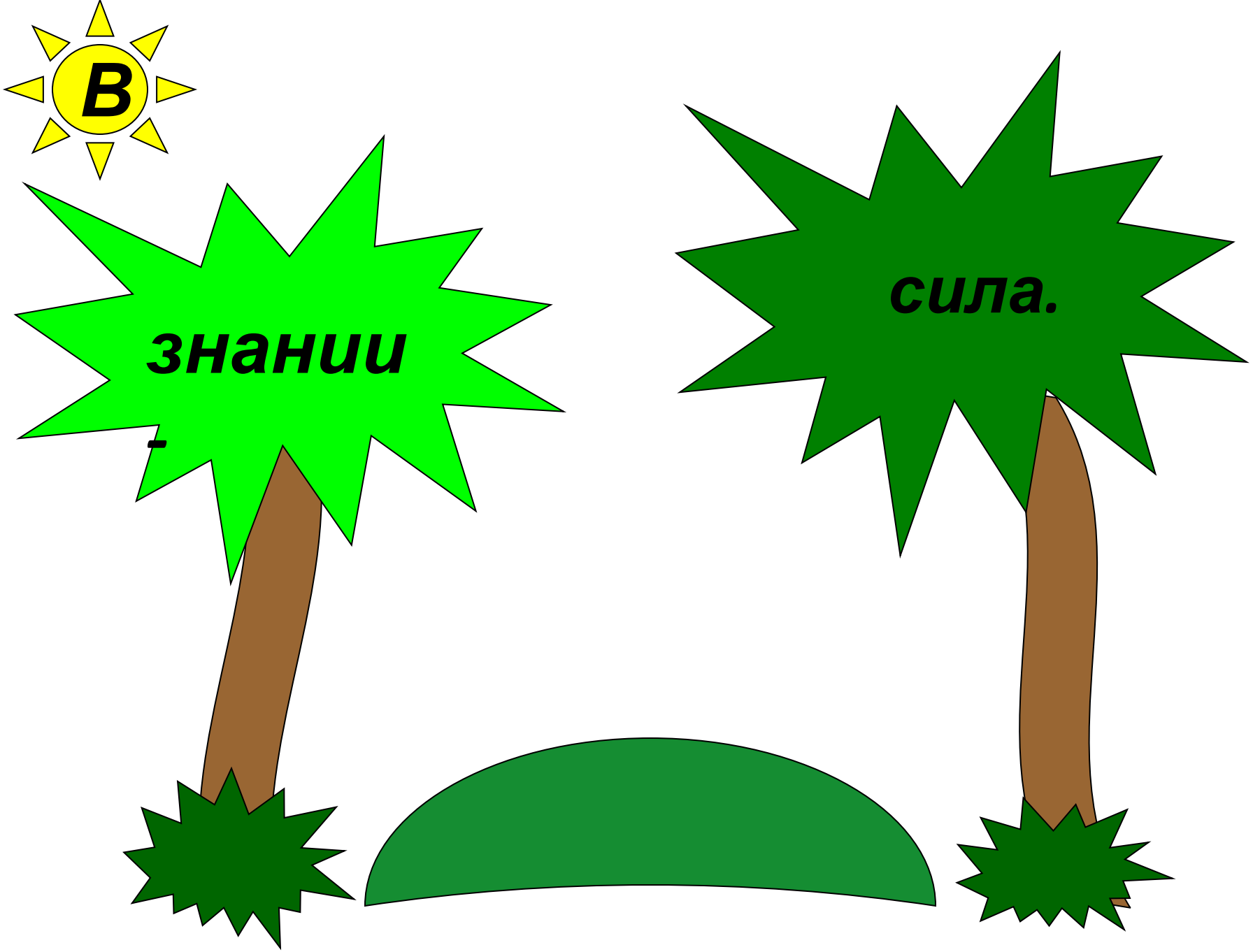
В
знании
-
сила.

Молодцы!