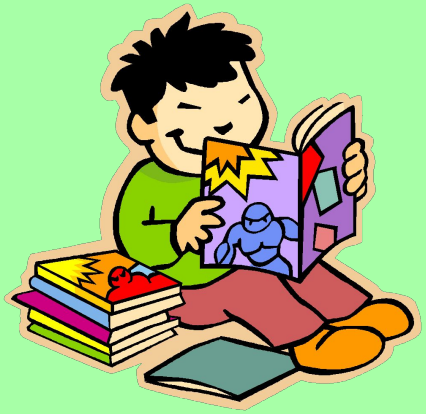

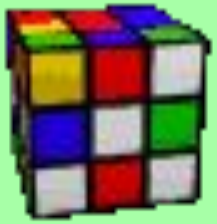

МАТЕМАТИКА

1 клас с

2018 год.

Урок закрепления.

- Бородина Н.А.

СРАВНИ

Покажи знаки: < > =

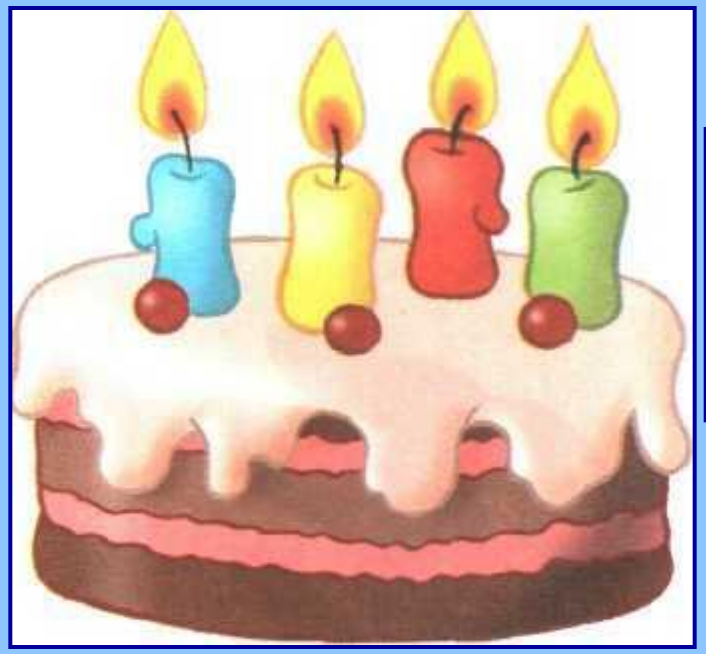

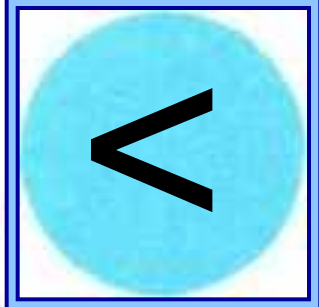

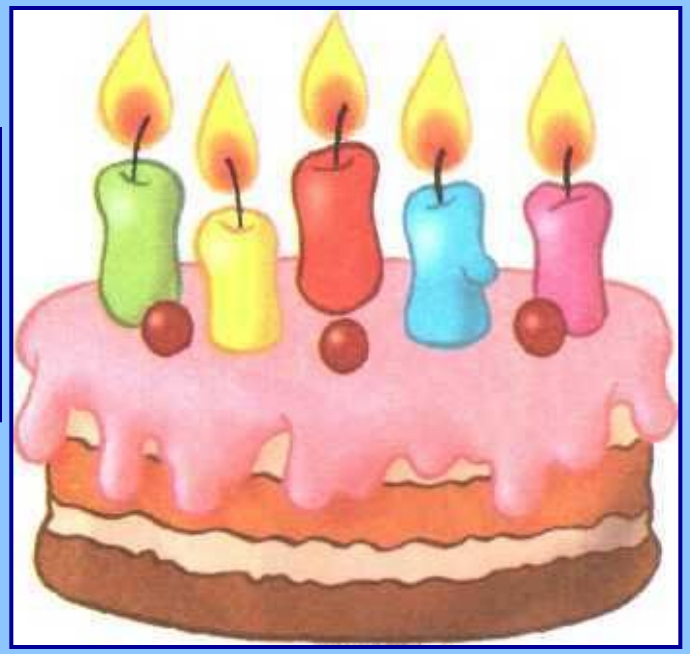

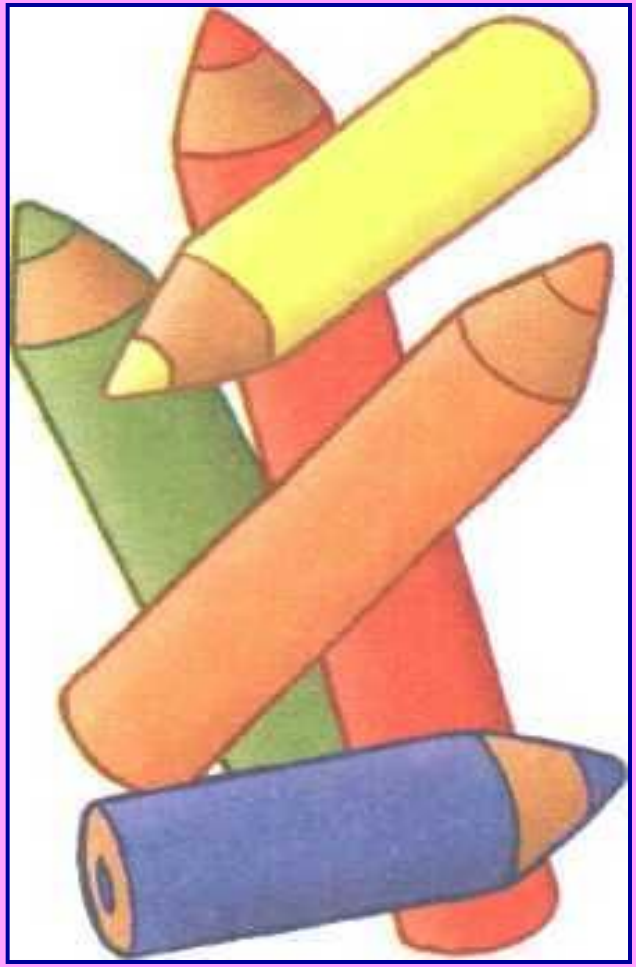

=

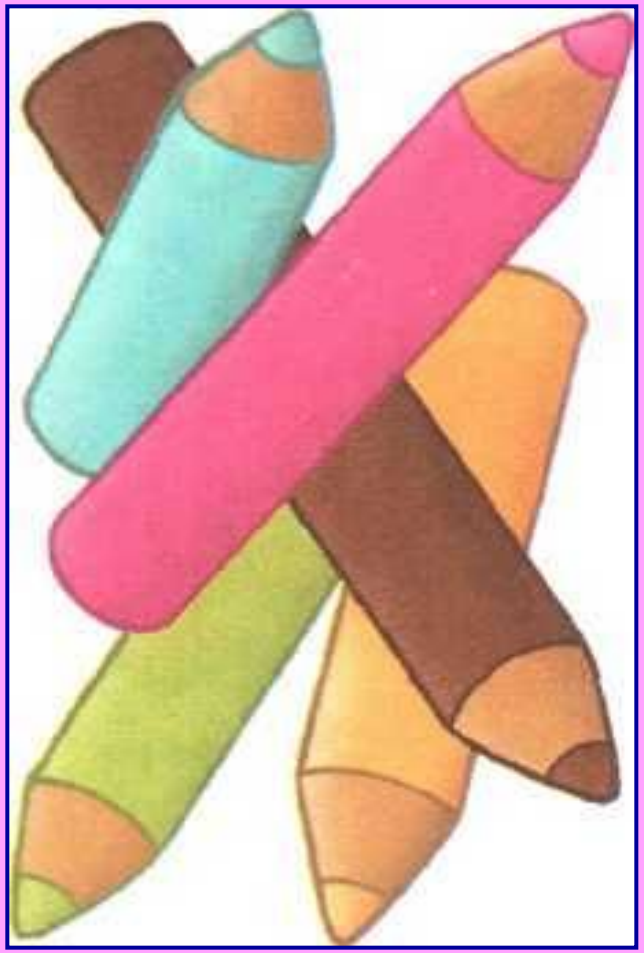

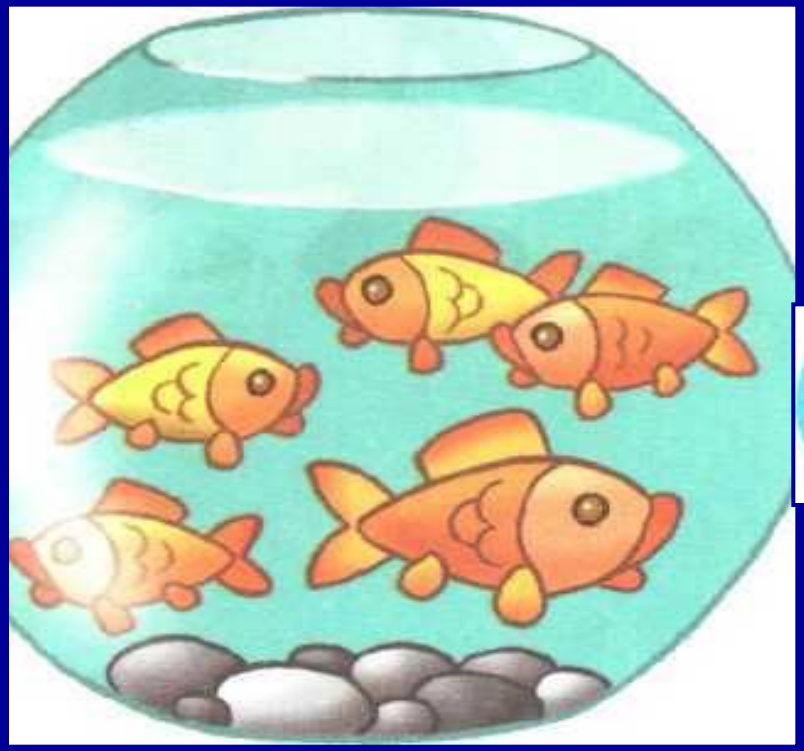

>

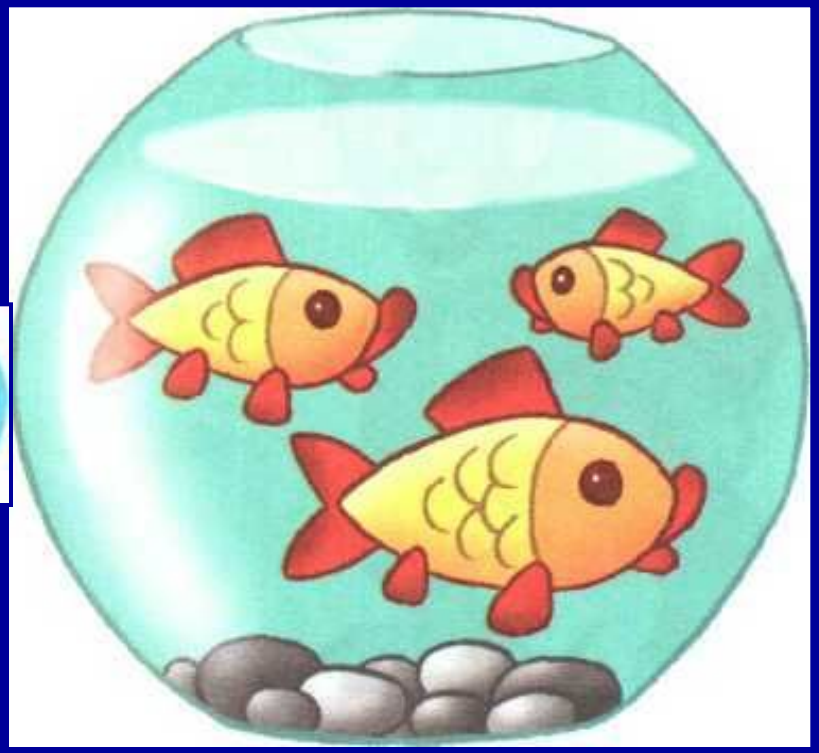

Составь пример по рисунку

3 + 6 = 9

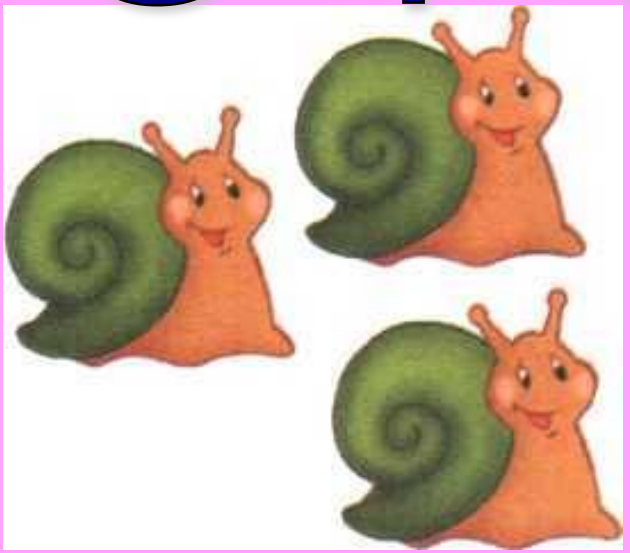

+

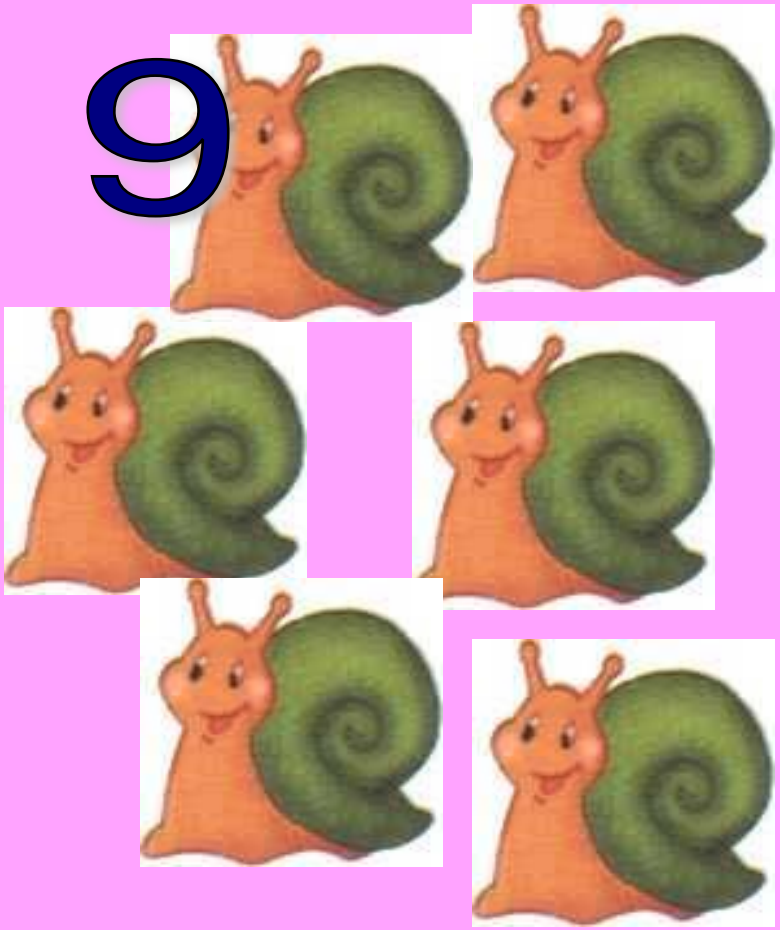

4 + 4 = 8

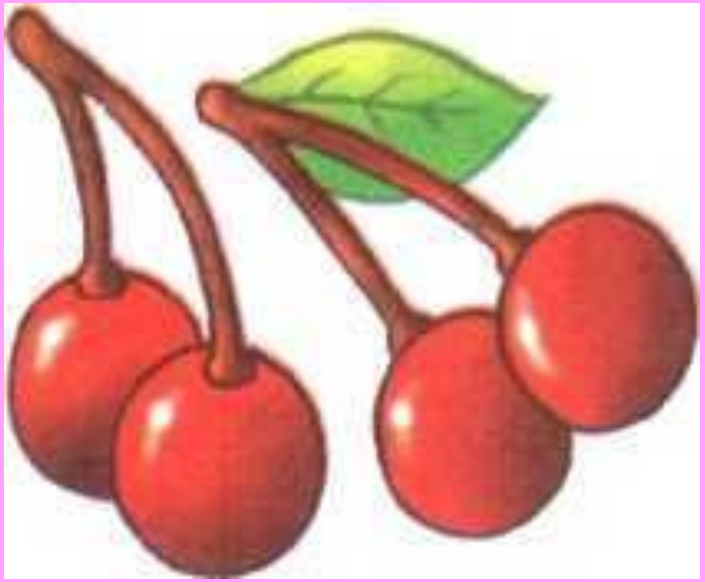

+

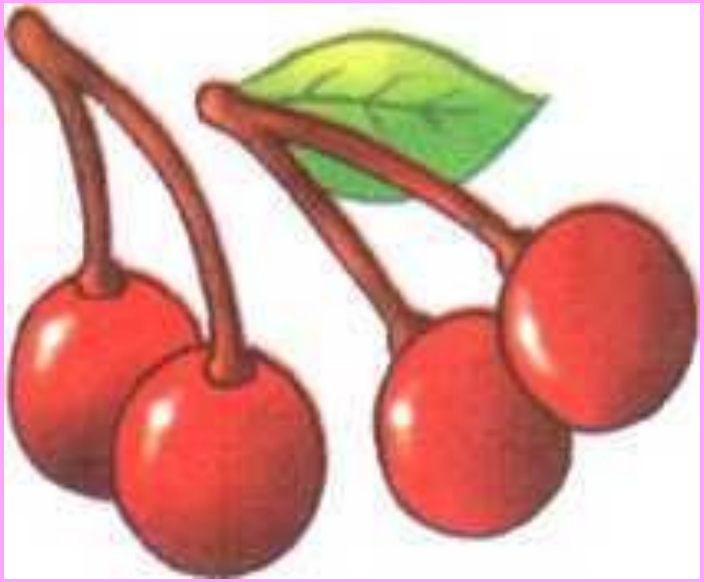

4 + 2 = 6

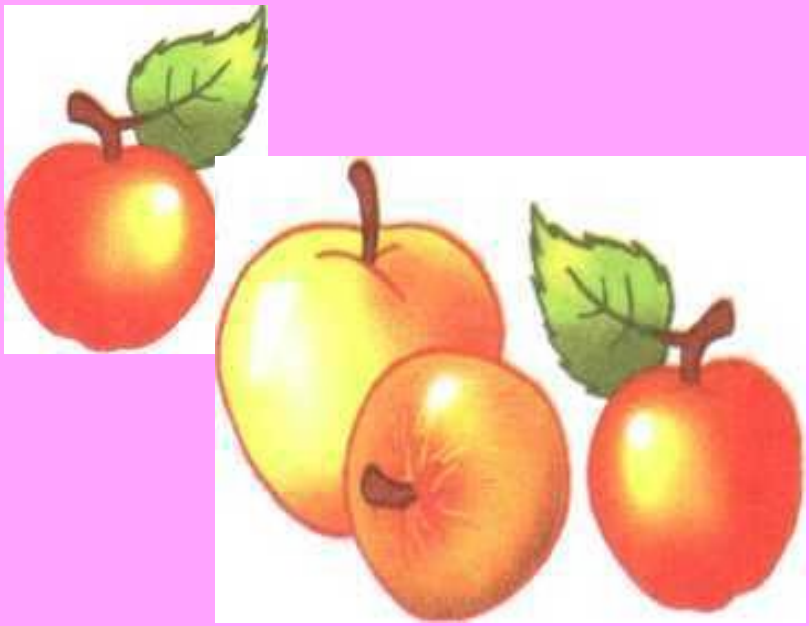

+

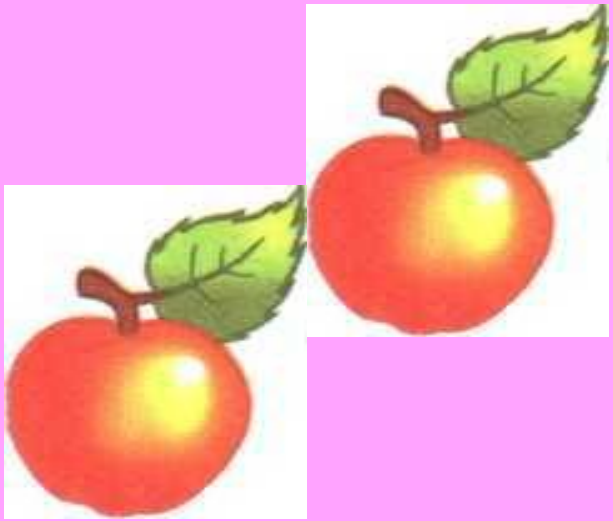

4 - 3 = 1

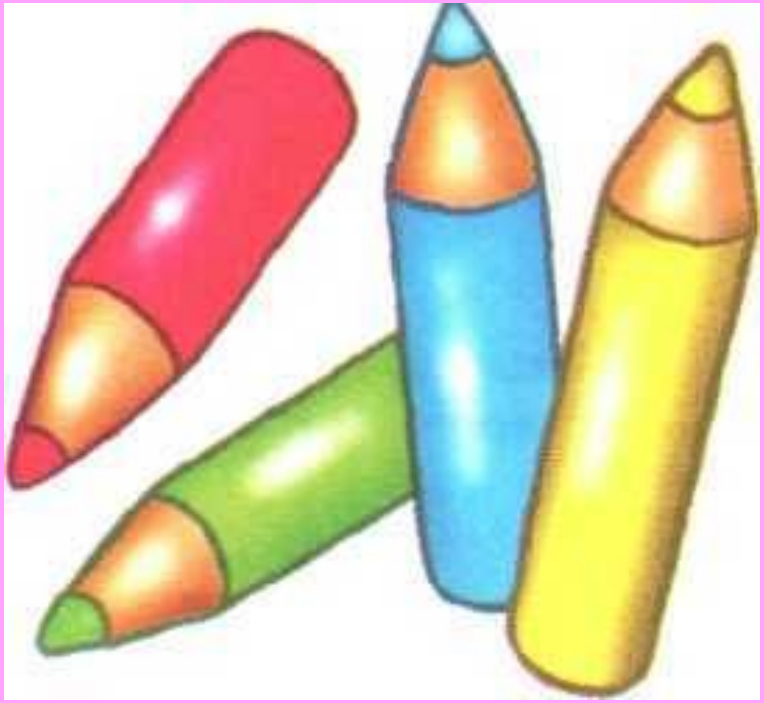

–

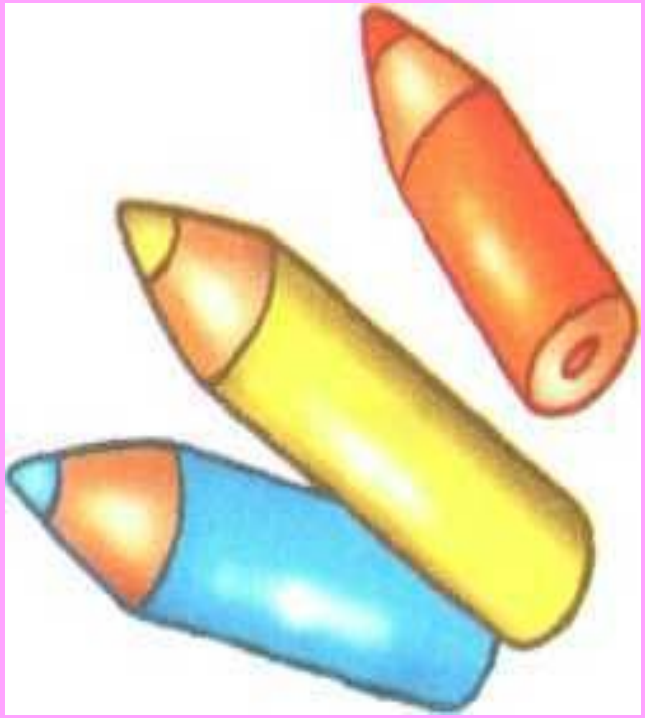

5 + 2 = 7

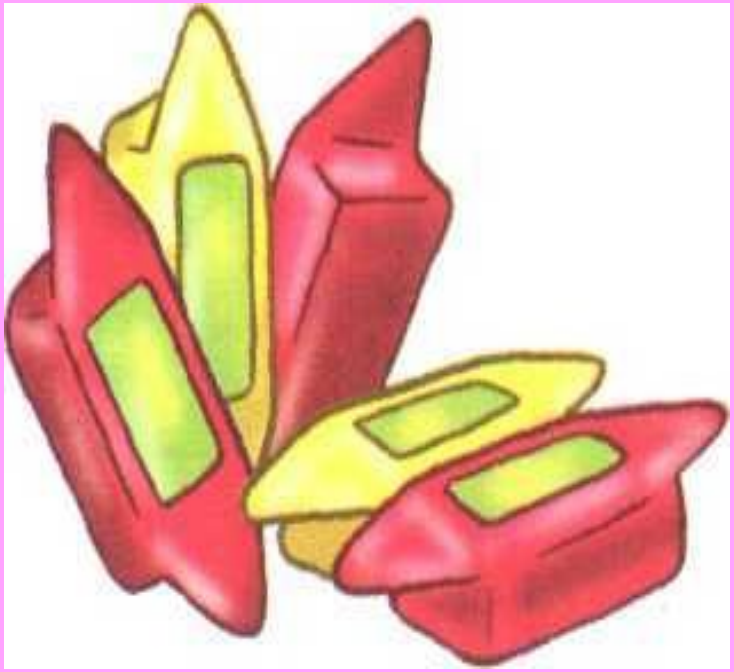

+

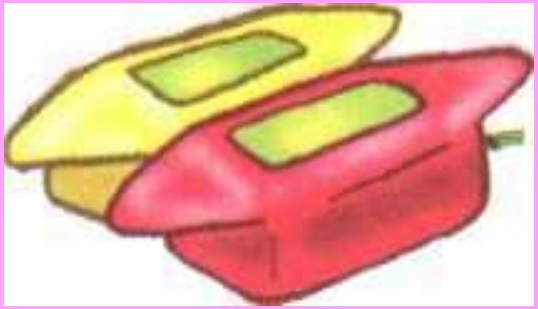

7 - 3 = 4

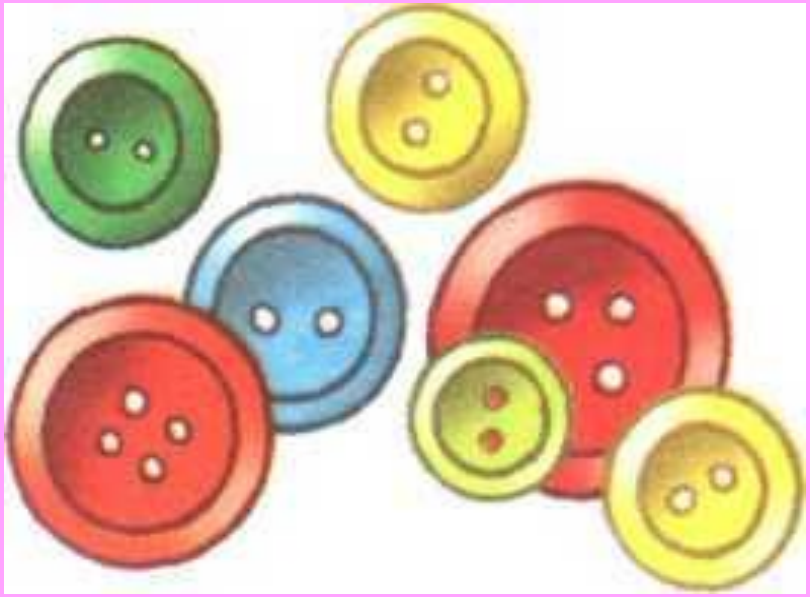

–

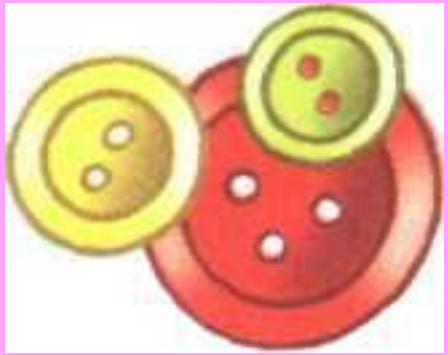

3 - 3 = 0

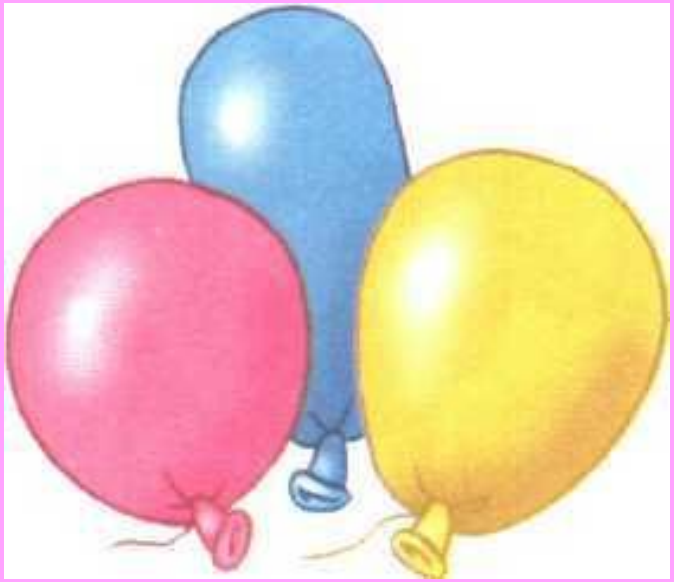

-

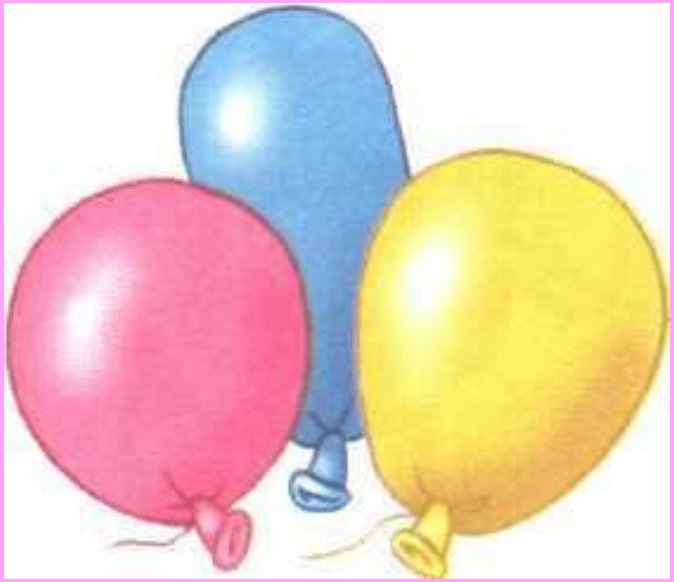

10 - 1 = 9

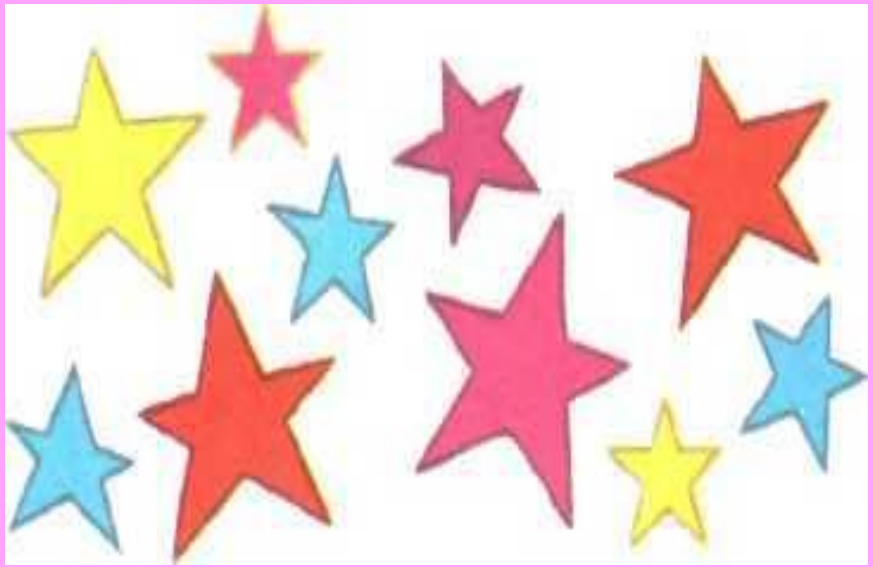

–

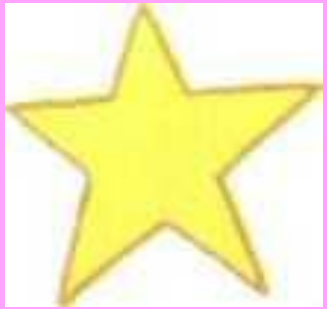

8 + 2 = 10

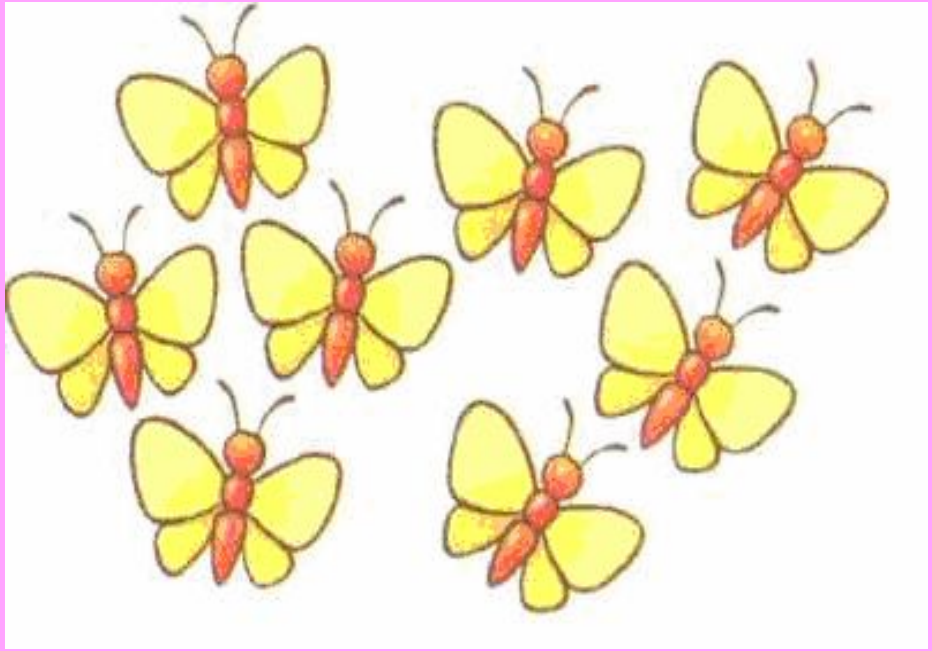

+

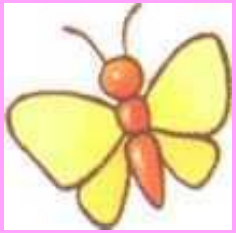

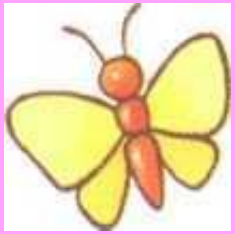

10 - 3 = 7

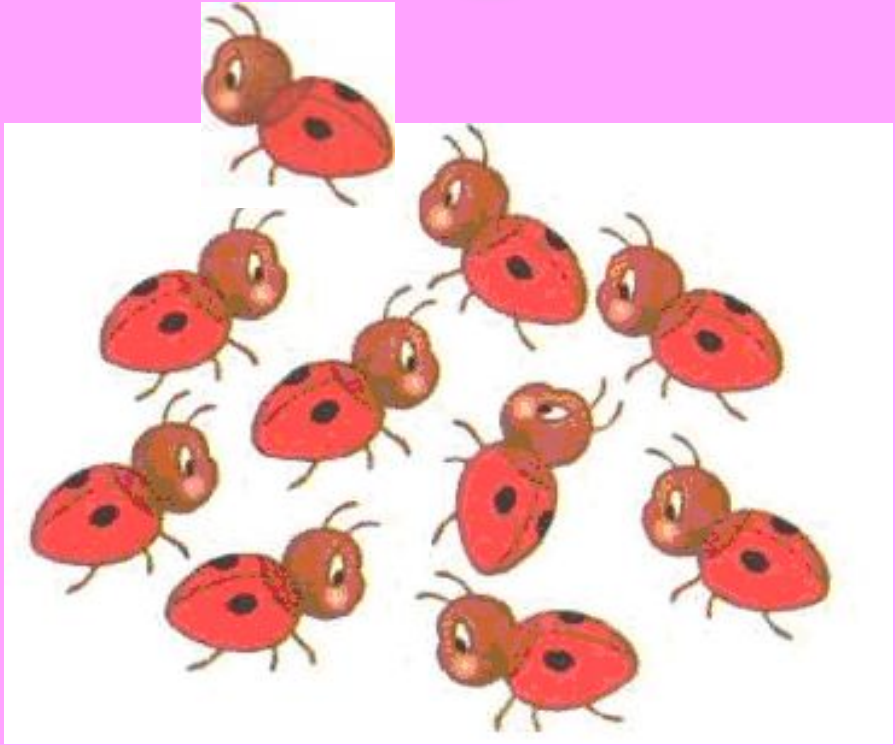

–

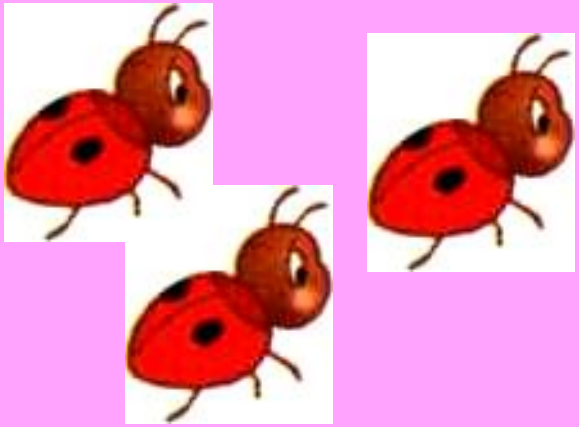

2 + 3 = 5

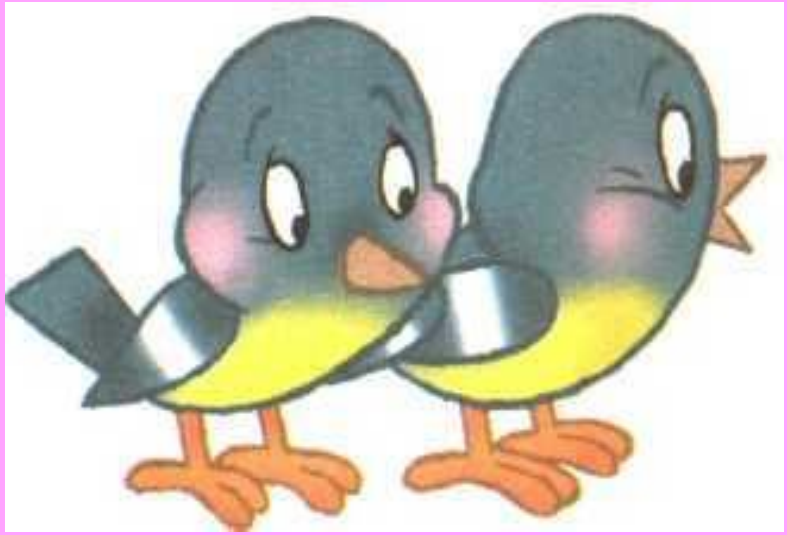

+

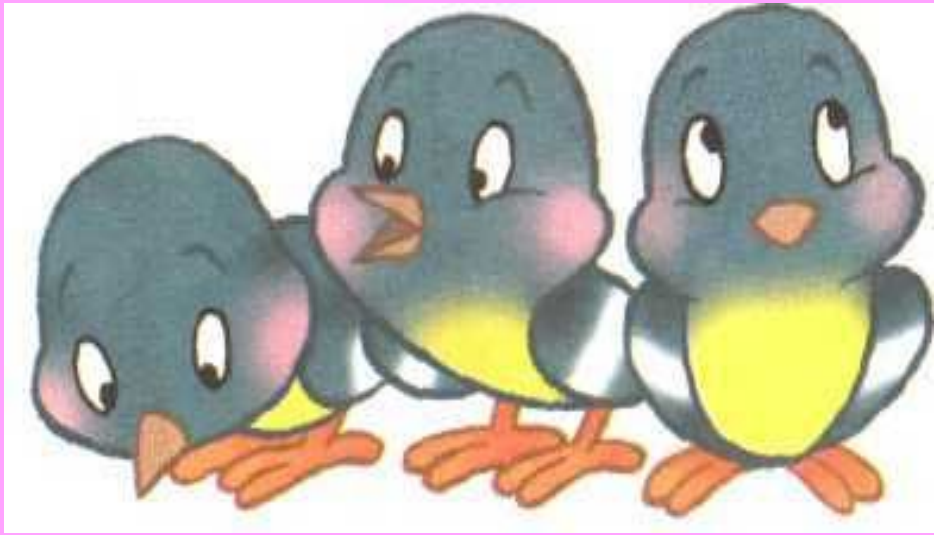

4 + 3 = 7

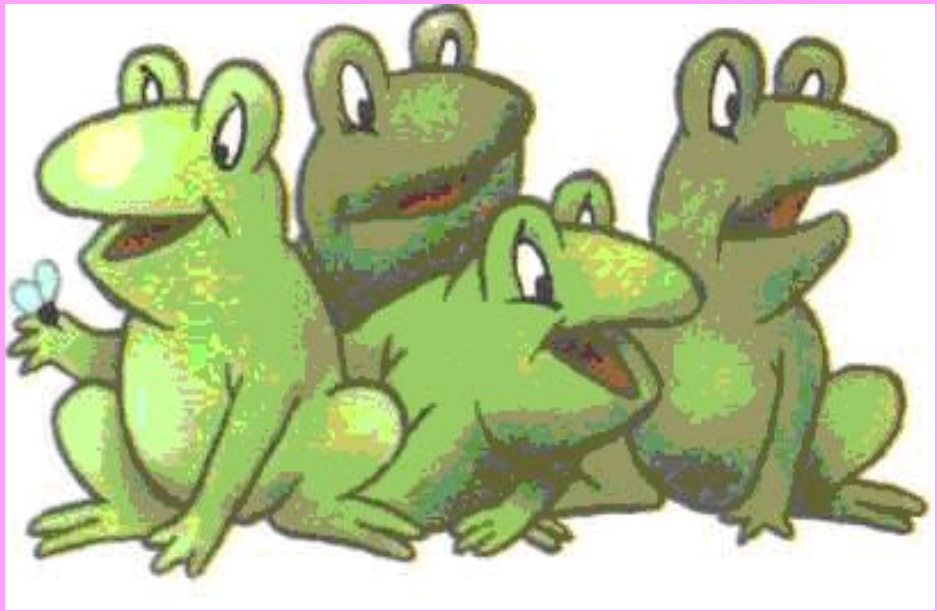

+

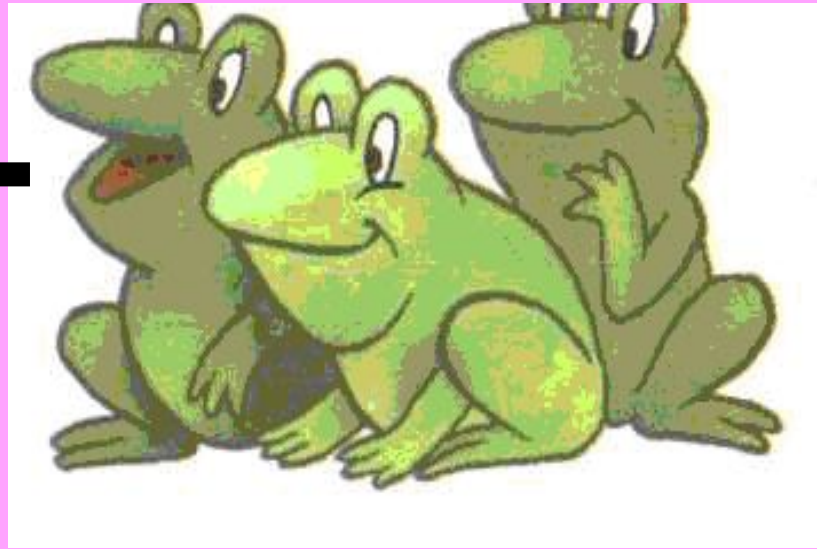

2 - 1 = 1

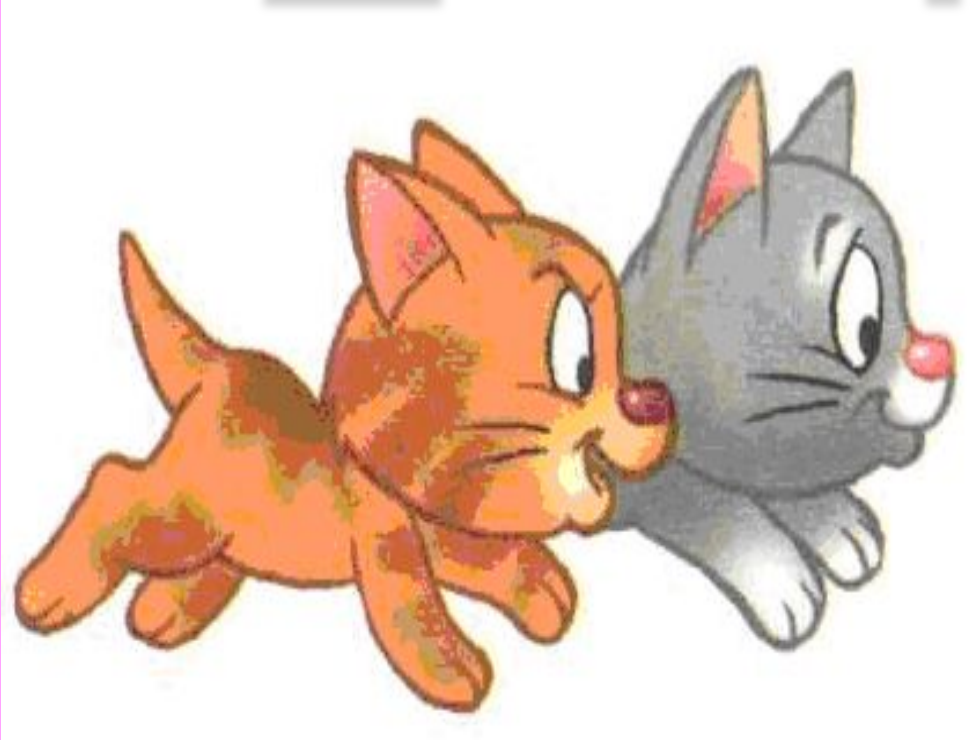

–

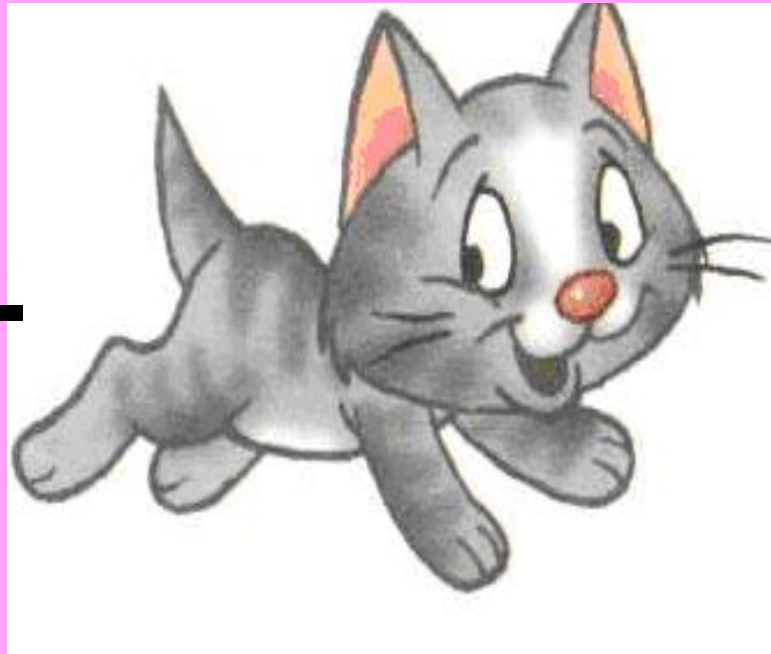

2 + 1 = 3

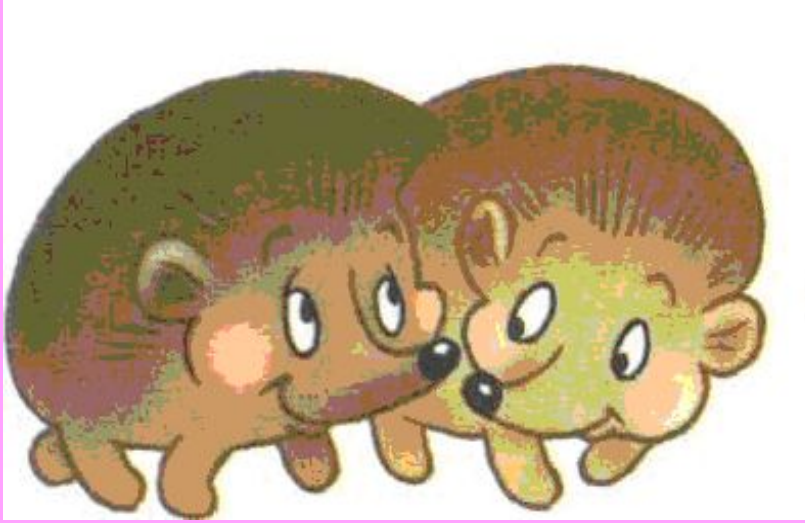

+

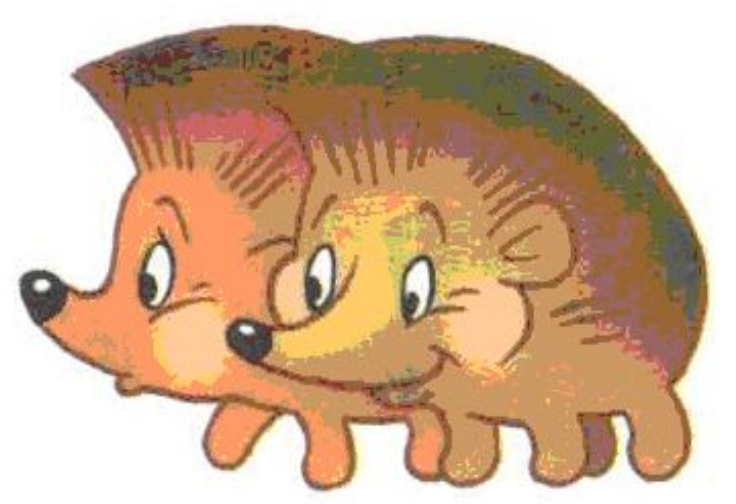

КТО ЕСТЬ КТО?

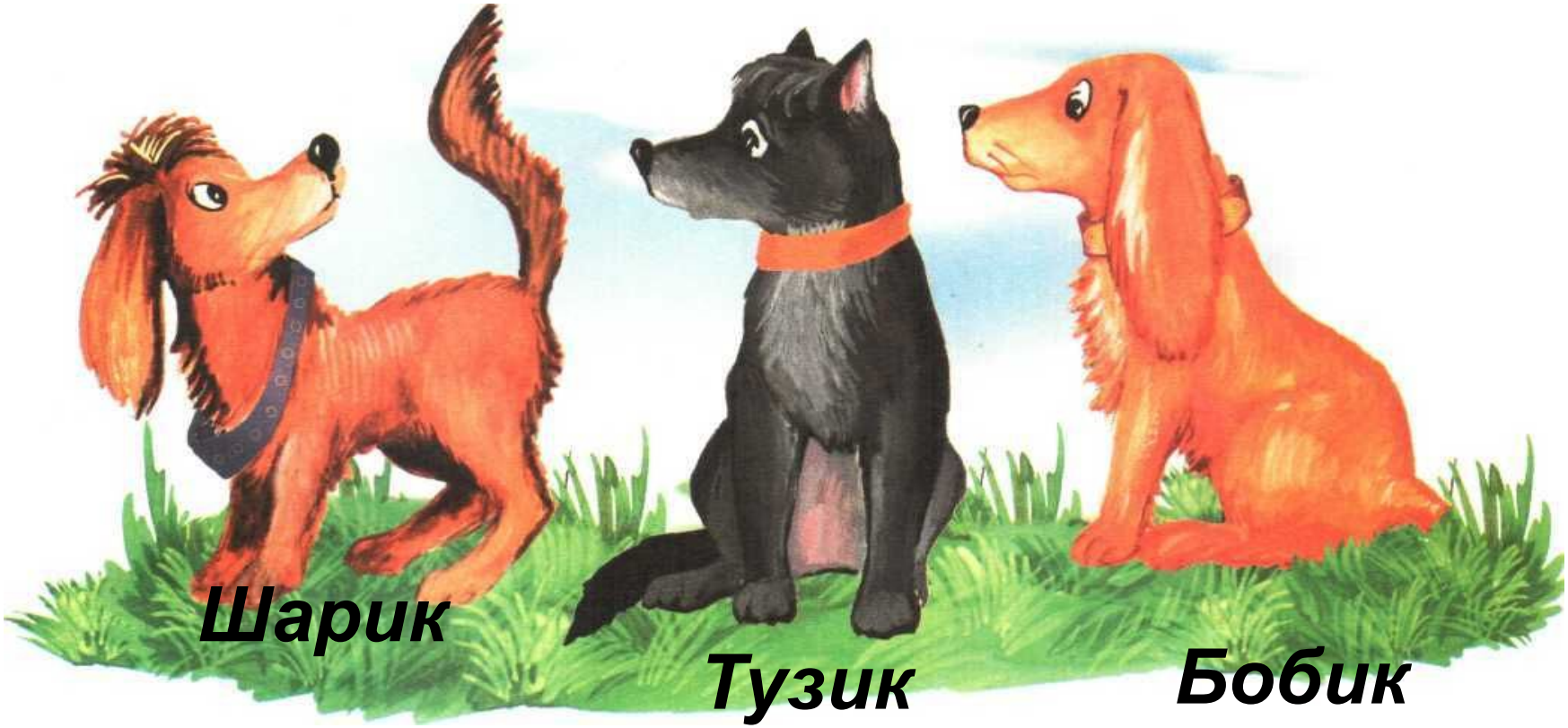

Трёх щенков назвали Бобик, Шарик и Тузик.
У Бобика длинные уши. У Шарика длинный хвост.
А Тузик сидит в середине.

КТО ЕСТЬ КТО?

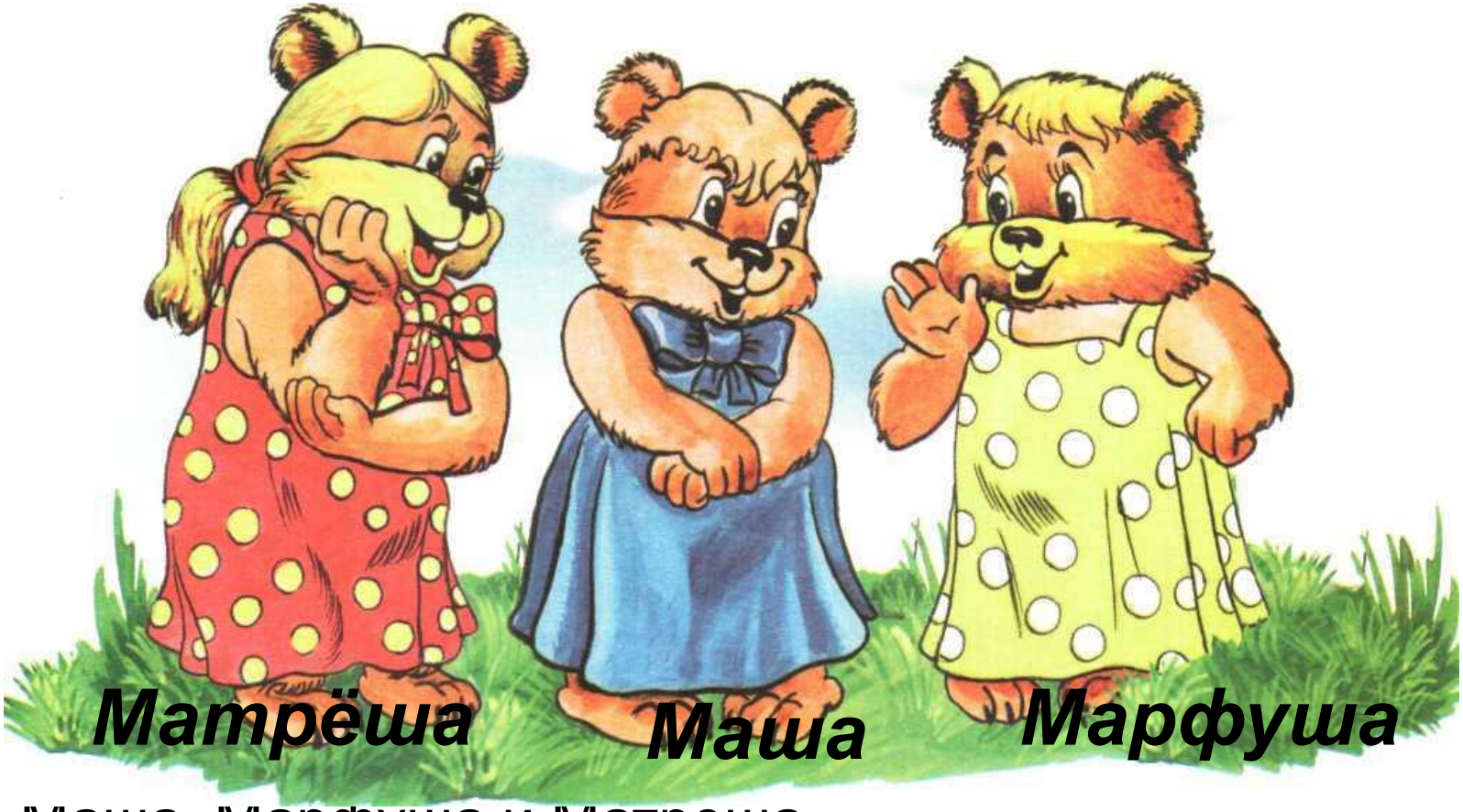

Это Маша, Марфуша и Матреша.
Маша с бантиком.
У Матрёши платье в горошек.
А слева от Марфуши стоит Маша.

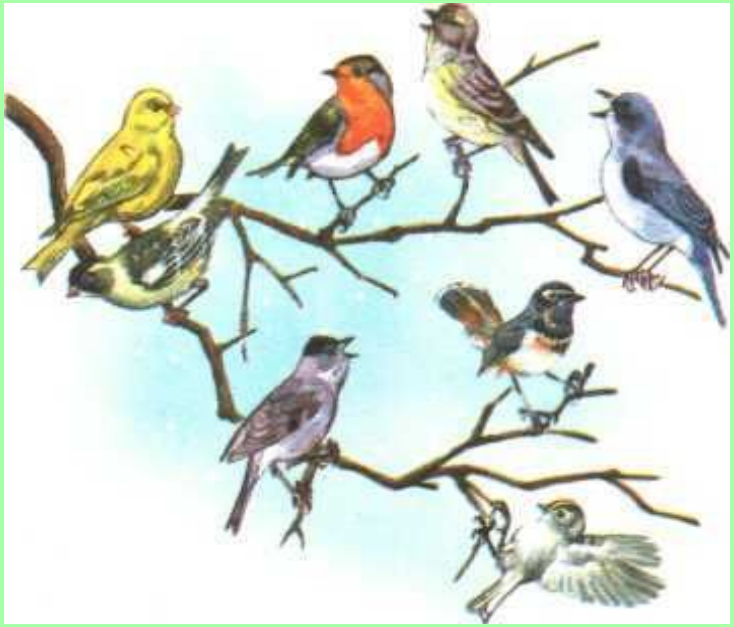

Сколько птичек ?

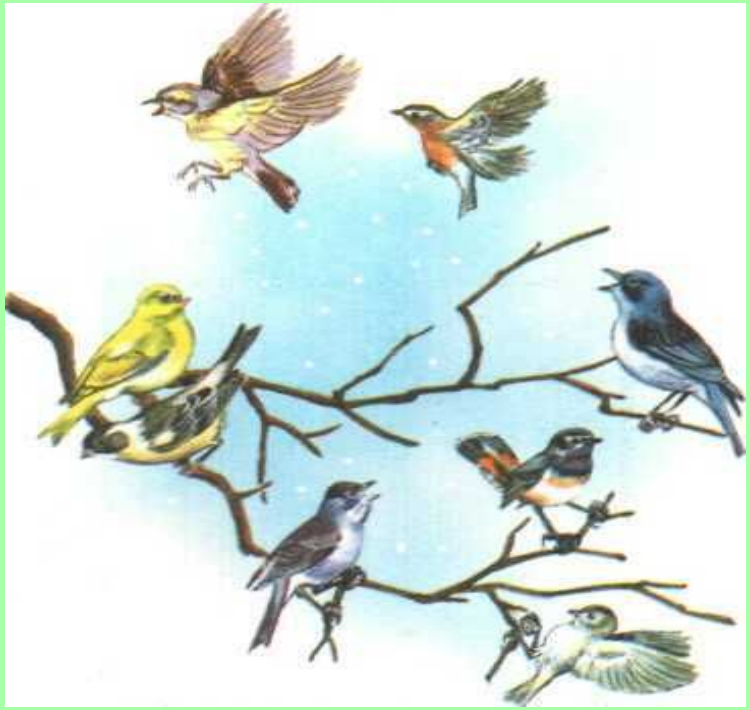

Что произошло?

Сколько осталось?

Решение: 8 – 2 = 6

Ответ: осталось 6 птичек.

На сколько?

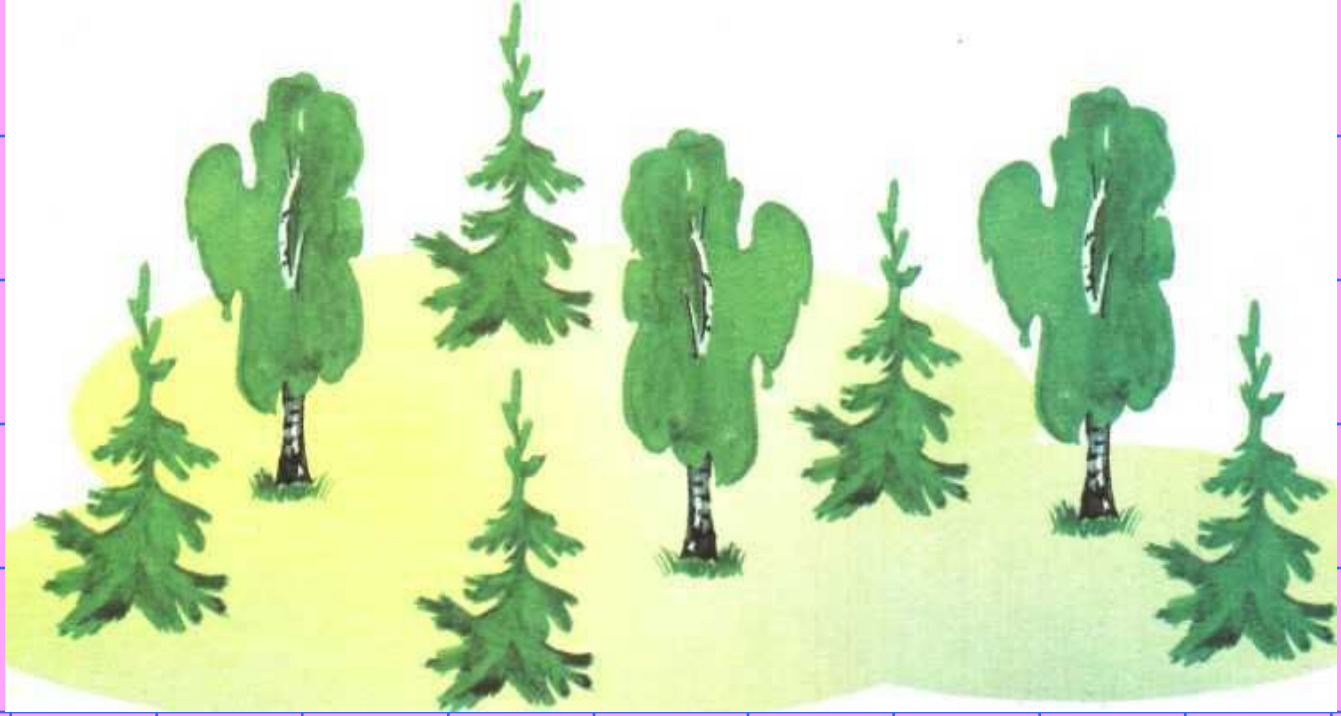

- Чего больше - ёлок или берёз?
- На сколько ёлок больше, чем берез?

Решение: $5 - 3 = 2$

Ответ: ёлок на 2 больше, чем берёз.

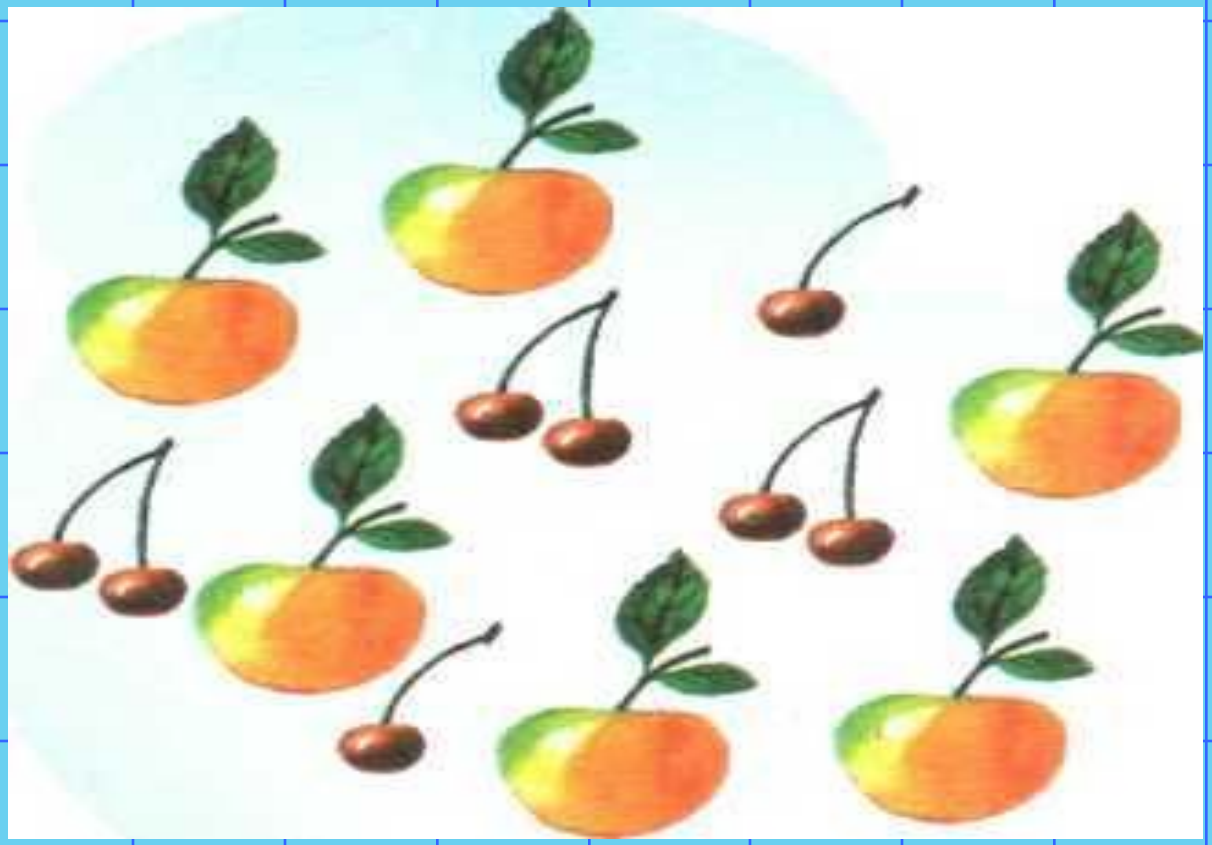

- Чего больше - яблок или вишенок?
- На сколько вишенок больше, чем яблок?

Решение: $8 - 6 = 2$

Ответ: вишенок на 2 больше, чем яблок.

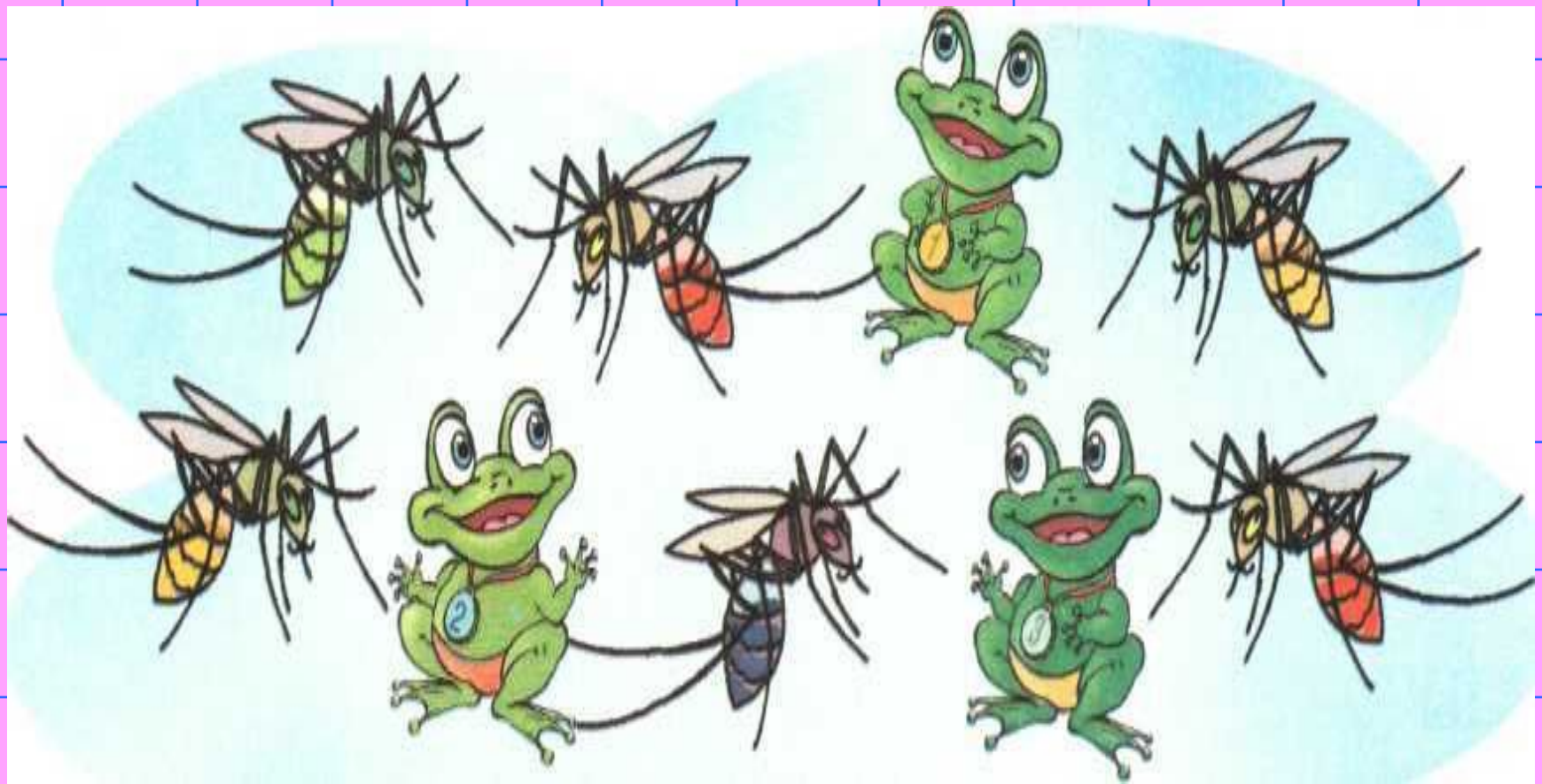

- Кого больше - лягушек или комаров?
- На сколько лягушек больше, чем комаров?

Решение: $6 - 3 = 3$

Ответ: комаров на 3 больше, чем лягушек.

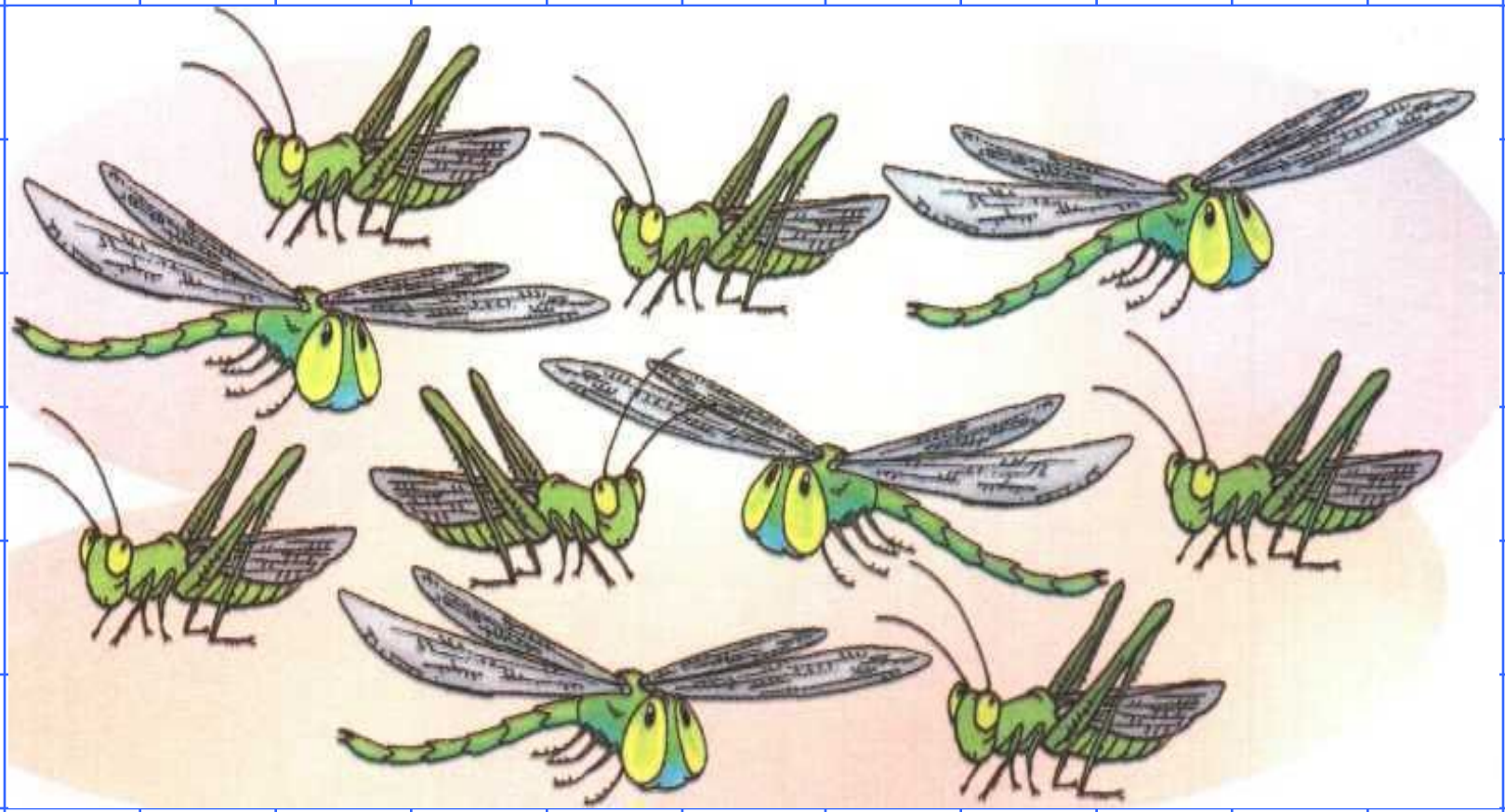

- Кого больше - кузнечиков или стрекоз?
- На сколько кузнечиков больше, чем стрекоз?

Решение: $6 - 4 = 2$

Ответ: кузнечиков на 2 больше, чем стрекоз.