

РЕБУСЫ В КАРТИНКАХ



$$y=0$$




1.5.3.2





3.1

2.4.1



2.1




4.3



”

A = b



3.2.1





$\Lambda = M$



$V=E$



$b_l=0$



3.2.1





”



Д

КН=Х



(материал)



$$K = \pi$$



$$A = 0$$

1.2.3.5.4



5 = M

АЙ



“




””



A=0







2.1

””””













40A




ЖДА
—
Е




у

иКА









A
—
POK







3.2.1



,

~~K~~




1.3.2

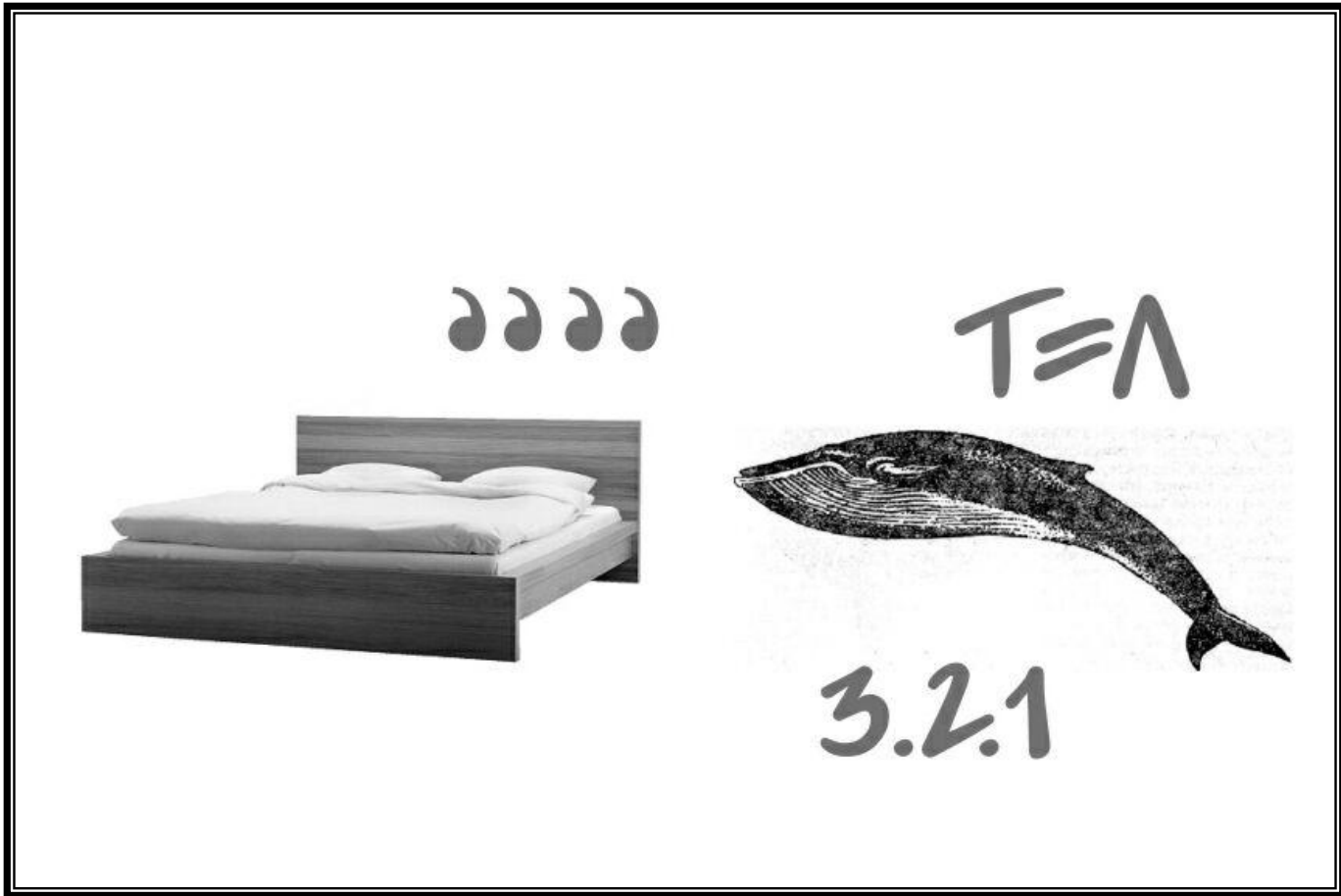



2.1.4.3



















СПАСИБО

за внимание!

