математика

Тема занятия: «Число три. Цифра 3»

1.

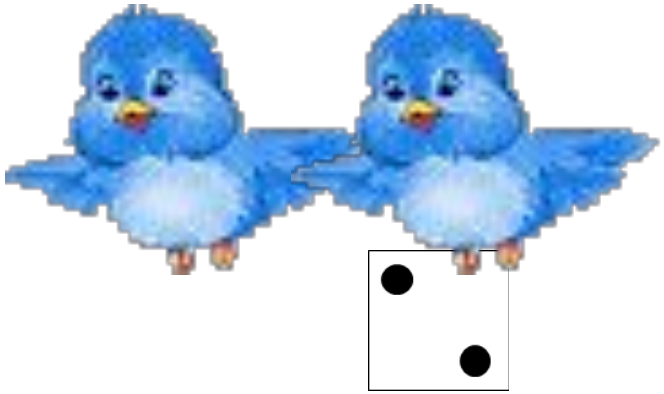

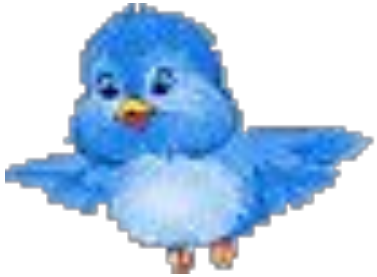

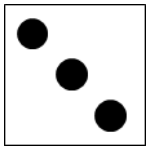

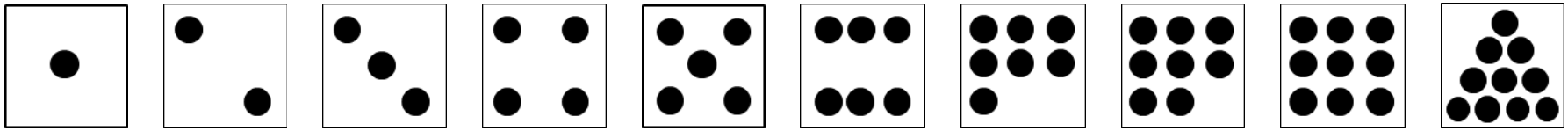

К сидящим на ветке дерева птицам прилетела ещё одна. Ответьте на вопросы:

Сколько птичек было?

Сколько стало?

? Что изменилось?

2. Назови число предметов на каждом рисунке:

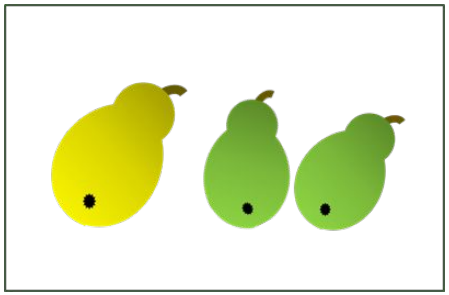

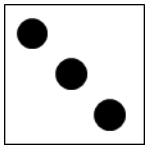

три

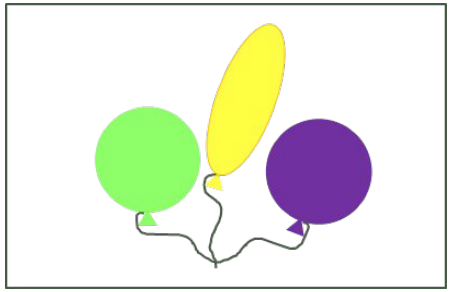

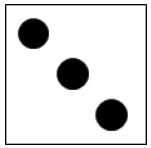

три

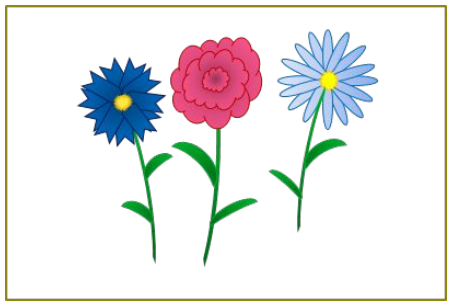

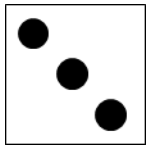

три

Число три записывают знаком - цифрой 3.

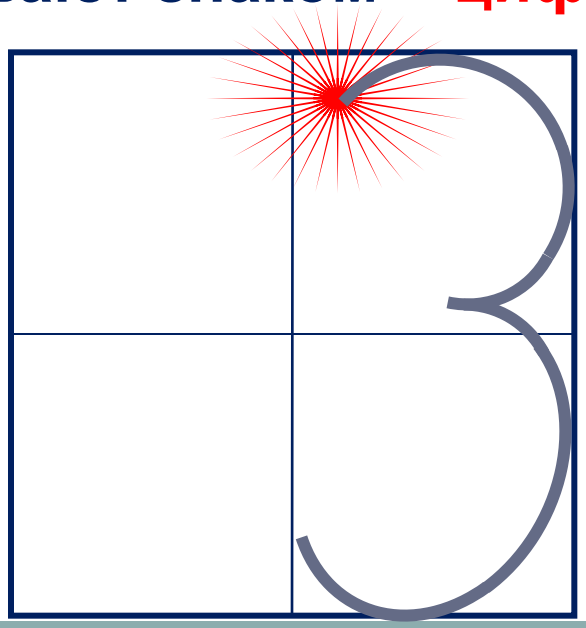

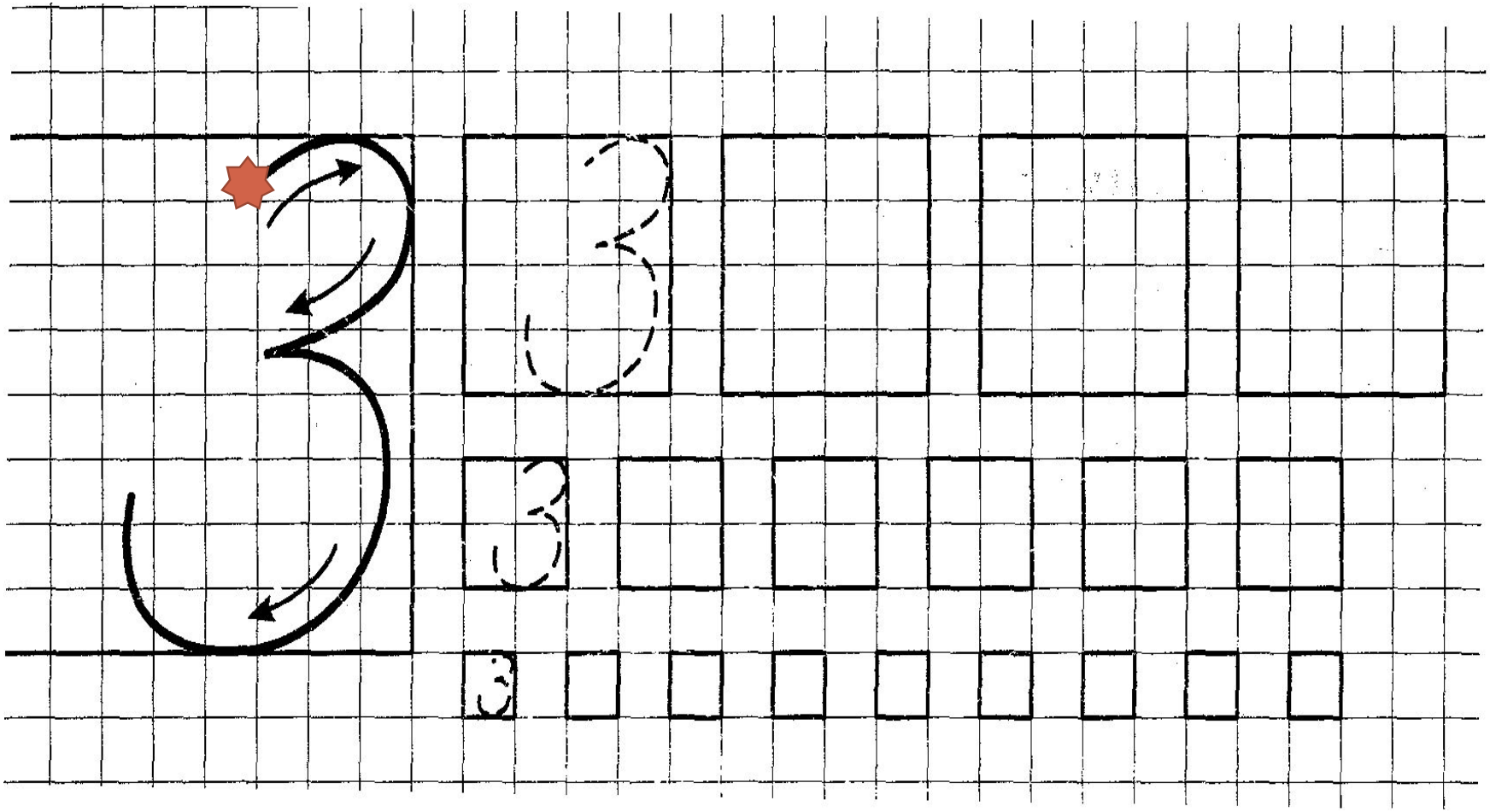

Заполни пустые клетки.

1	2	3	□□□	△	○○○
1	3	2	○	□□	△△△
2	3	1	△	○○○	□□

4.

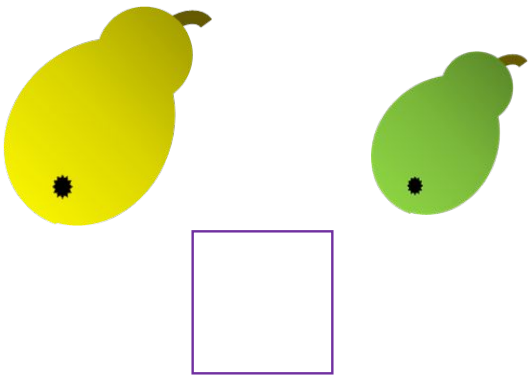

Помоги сосчитать число груш.:

Сколько груш было?

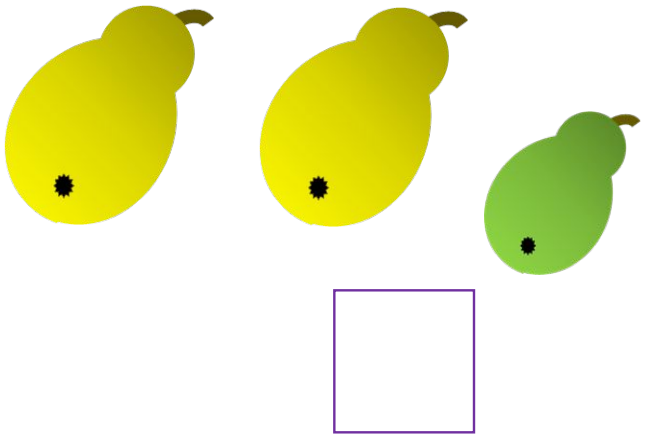

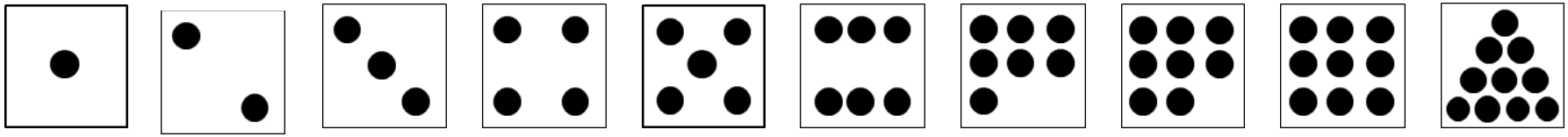

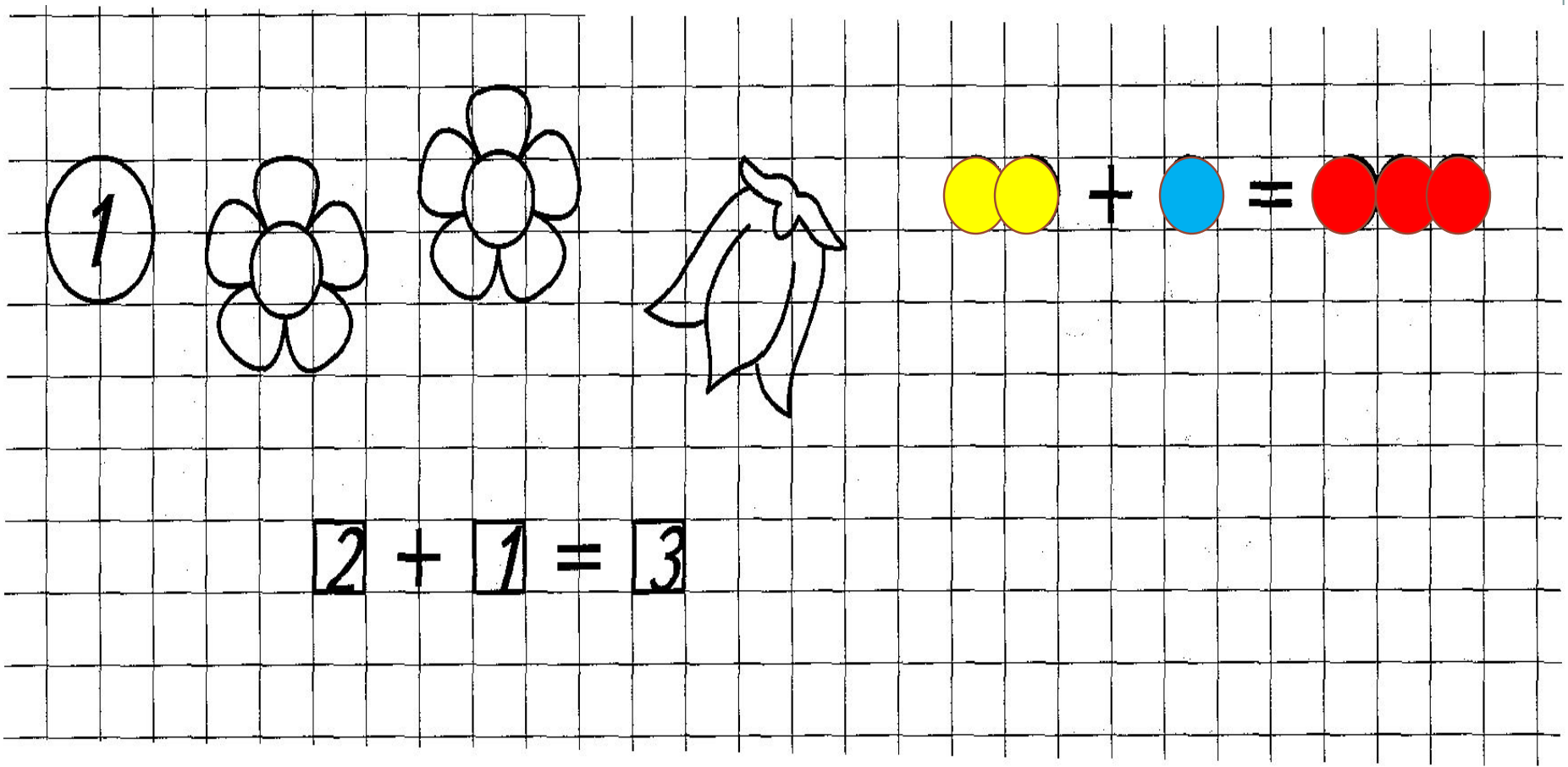

Сколько стало?

? Что изменилось?

$$2 + 1 = 3$$

1
2 + 1 = 3

2

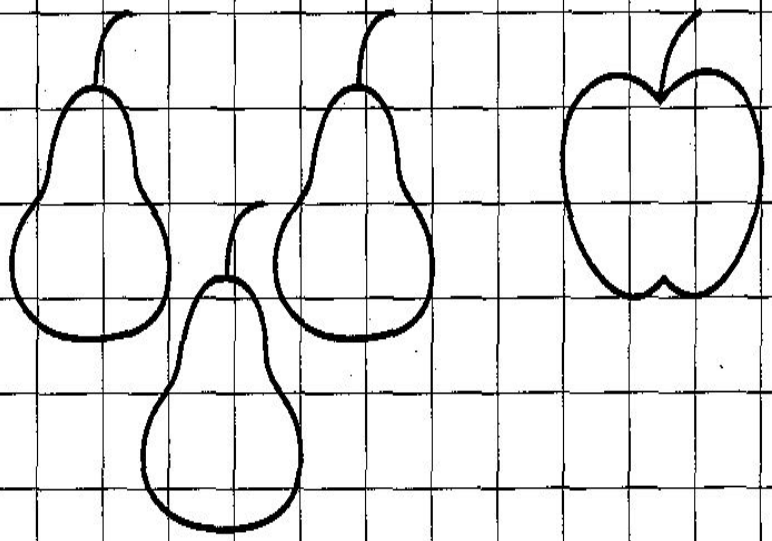

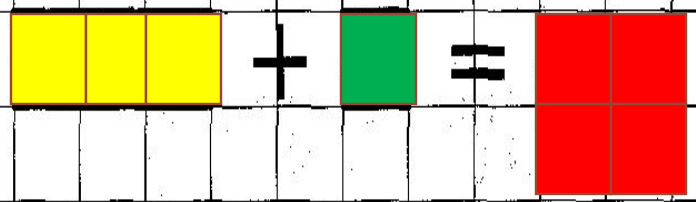

$\boxed{3} + \boxed{1} = \square$

3

2

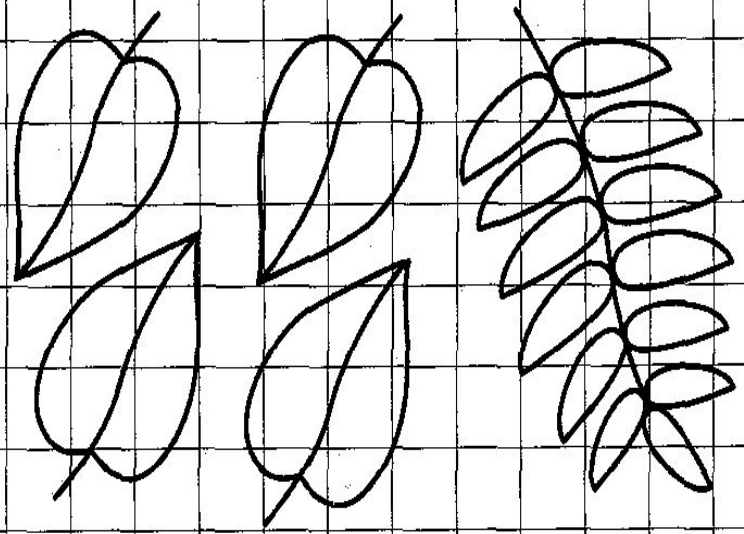

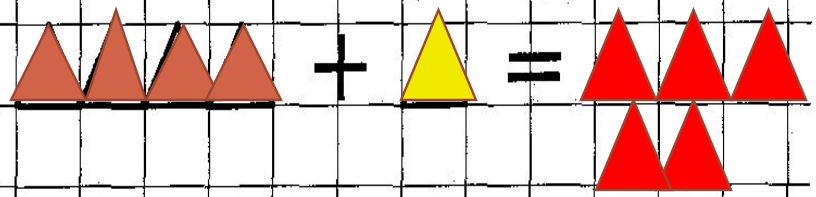

□ + 1 = □

4

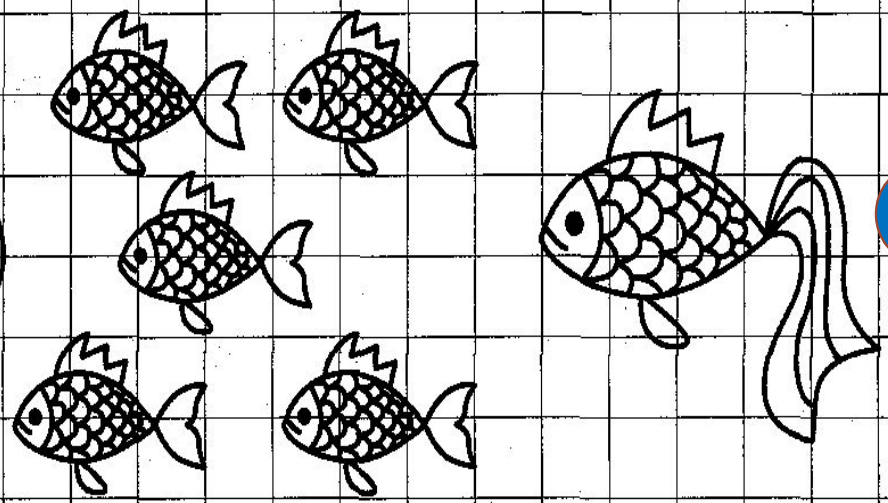

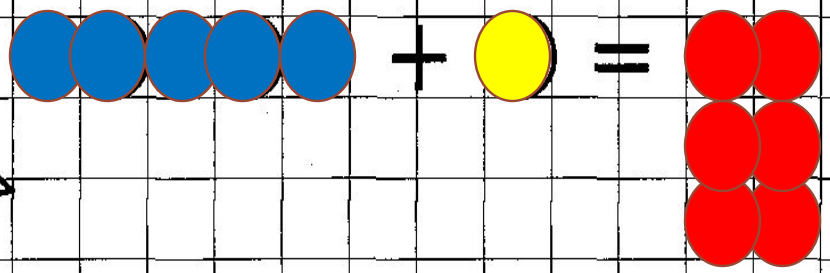

□ + 1 = □

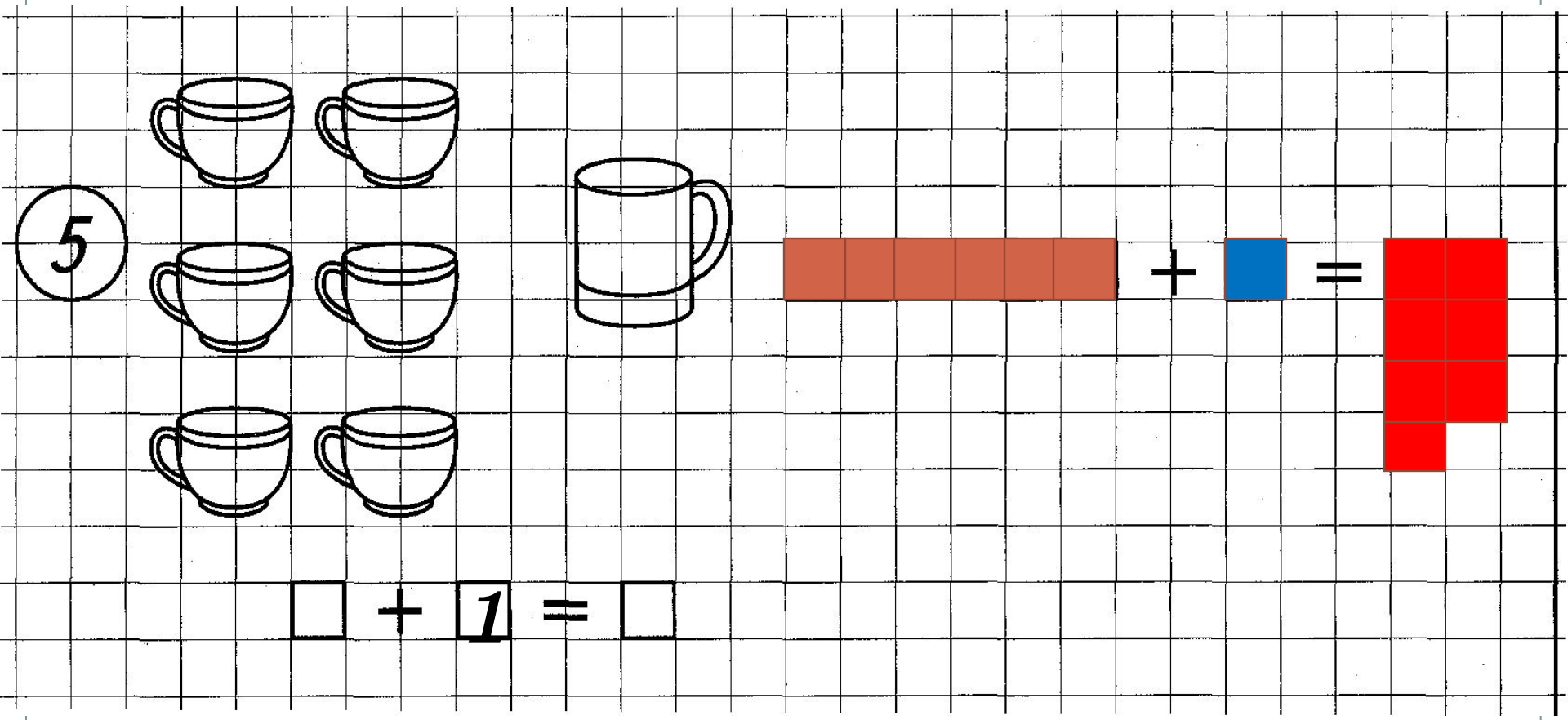
5
+
=
□ + 1 = □

6

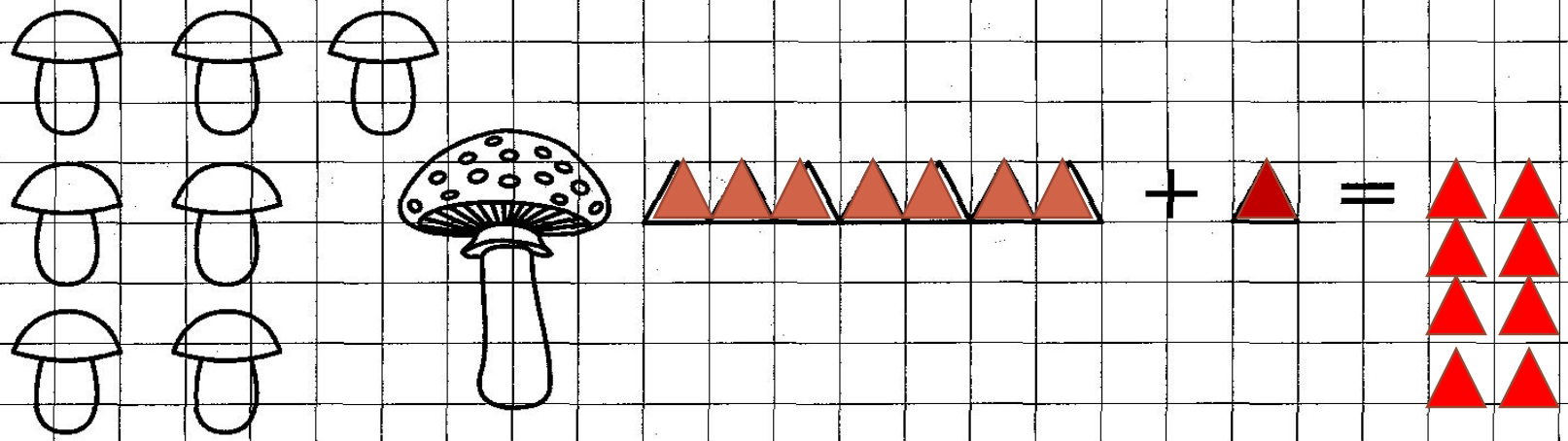

□ + 1 = □

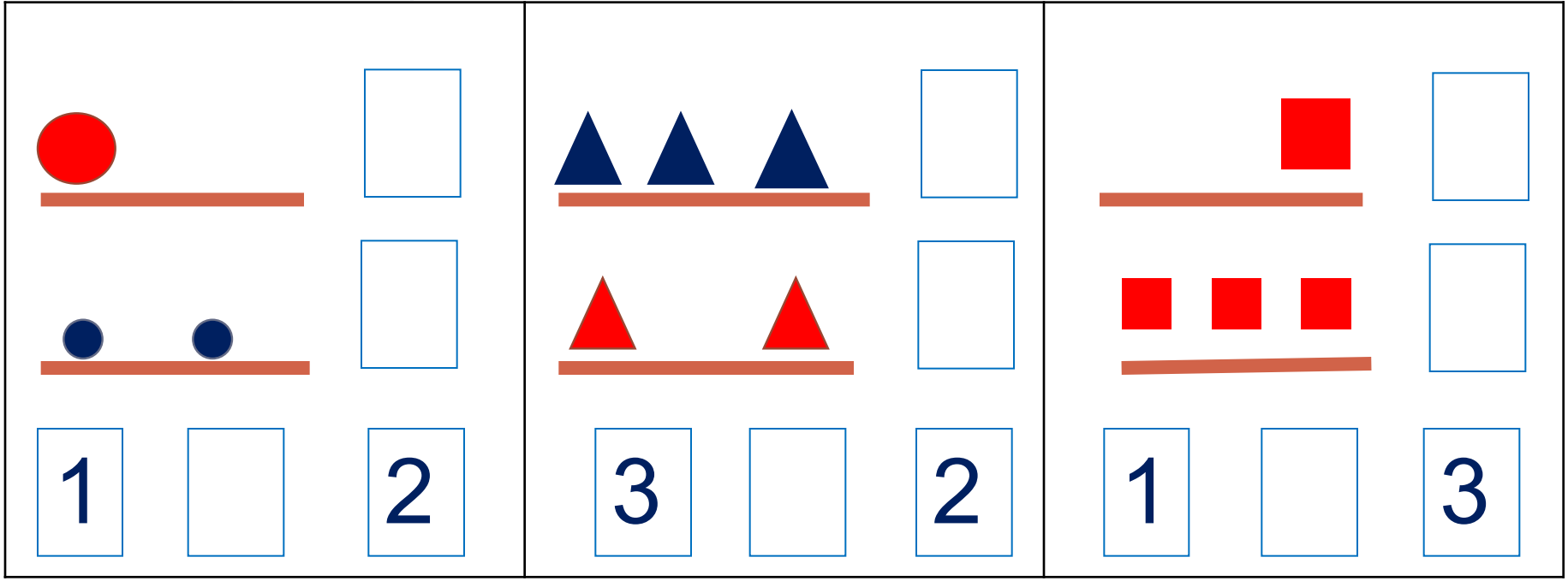

Сравни количество фигур на «каждой» полке на рисунках.
Сравни (>. <. =).

1 1 1 2 2 2 3 3 3 > < =

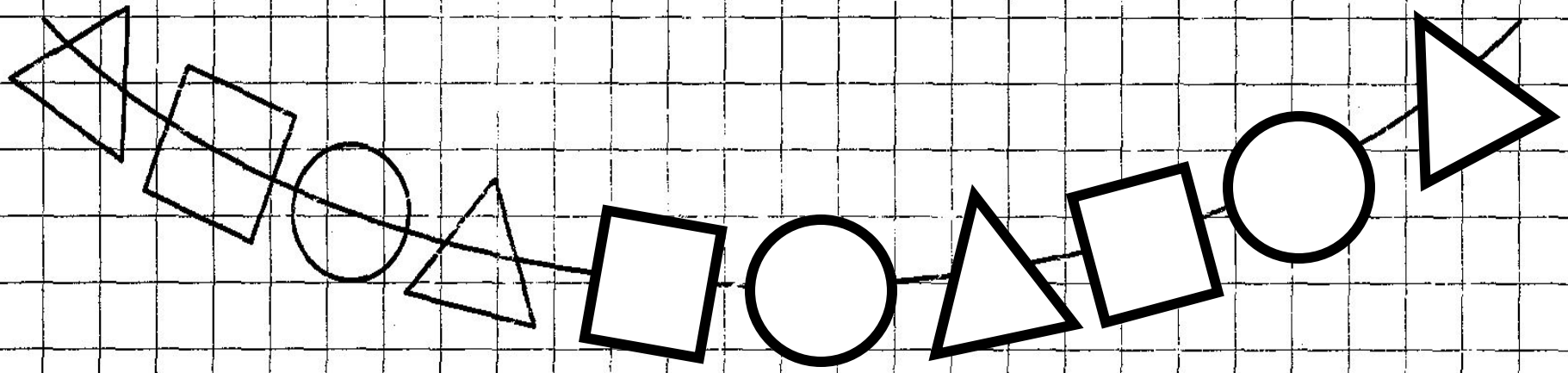

Дорисуй бусы в соответствии с образцом.

Спасибо!