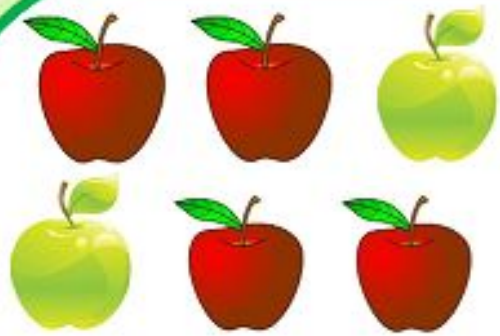

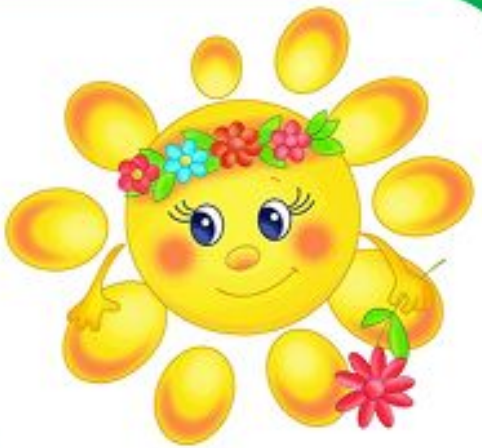

3	
2	1
1	2

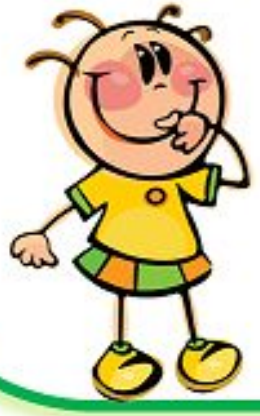

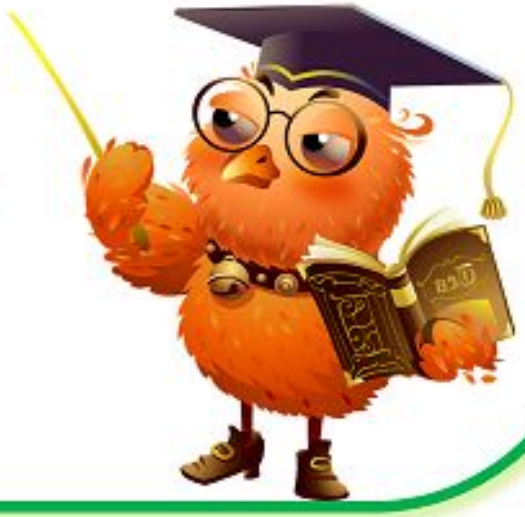

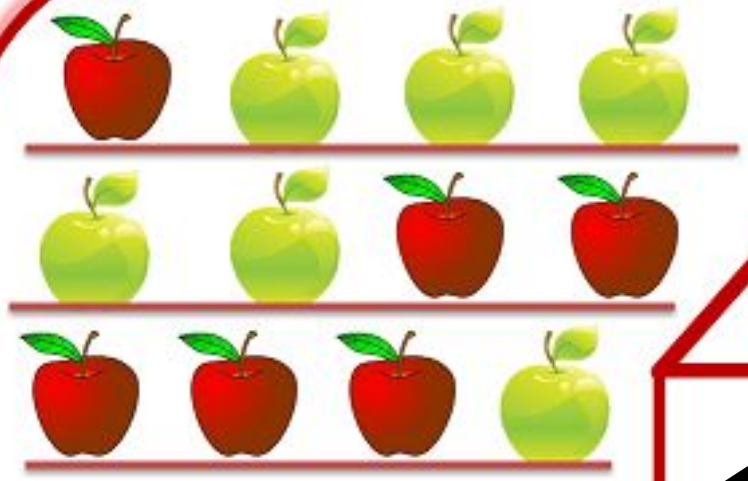

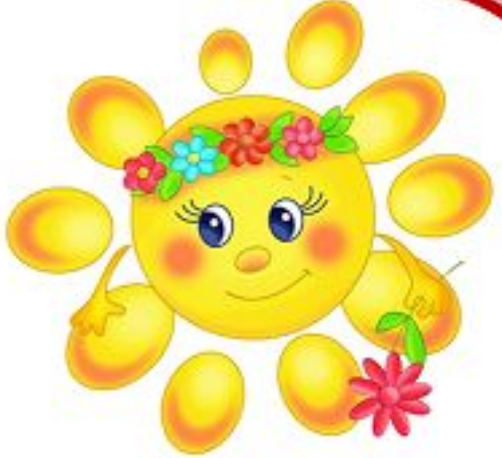

4	
1	3
2	2
3	1

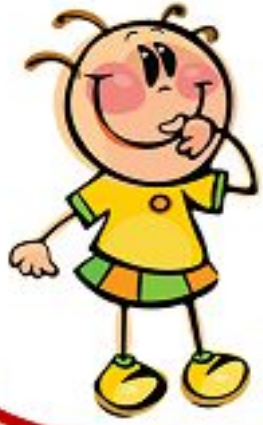

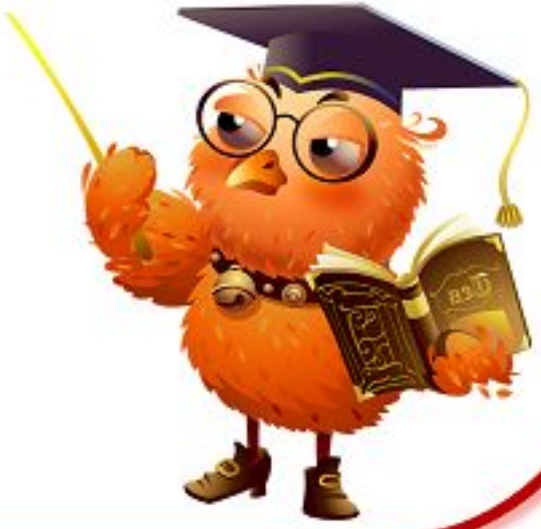

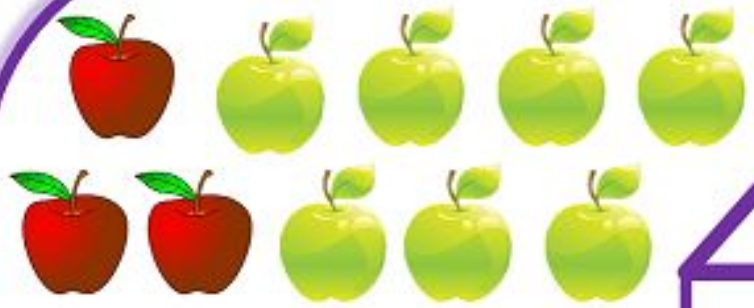

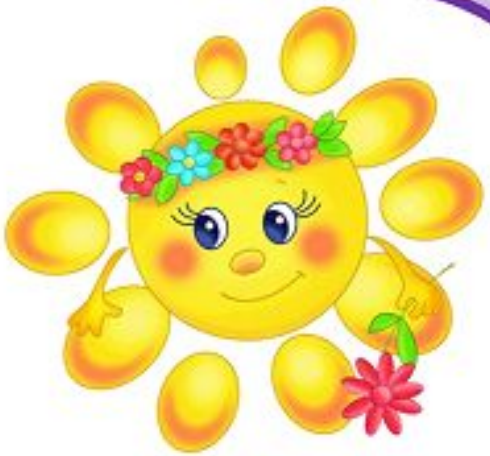

5

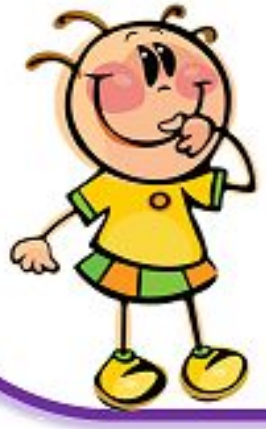

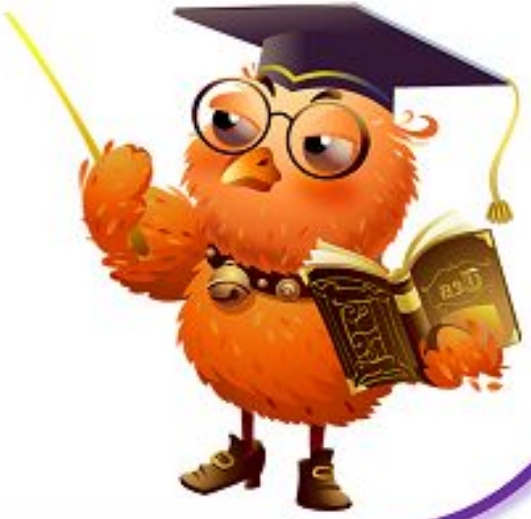

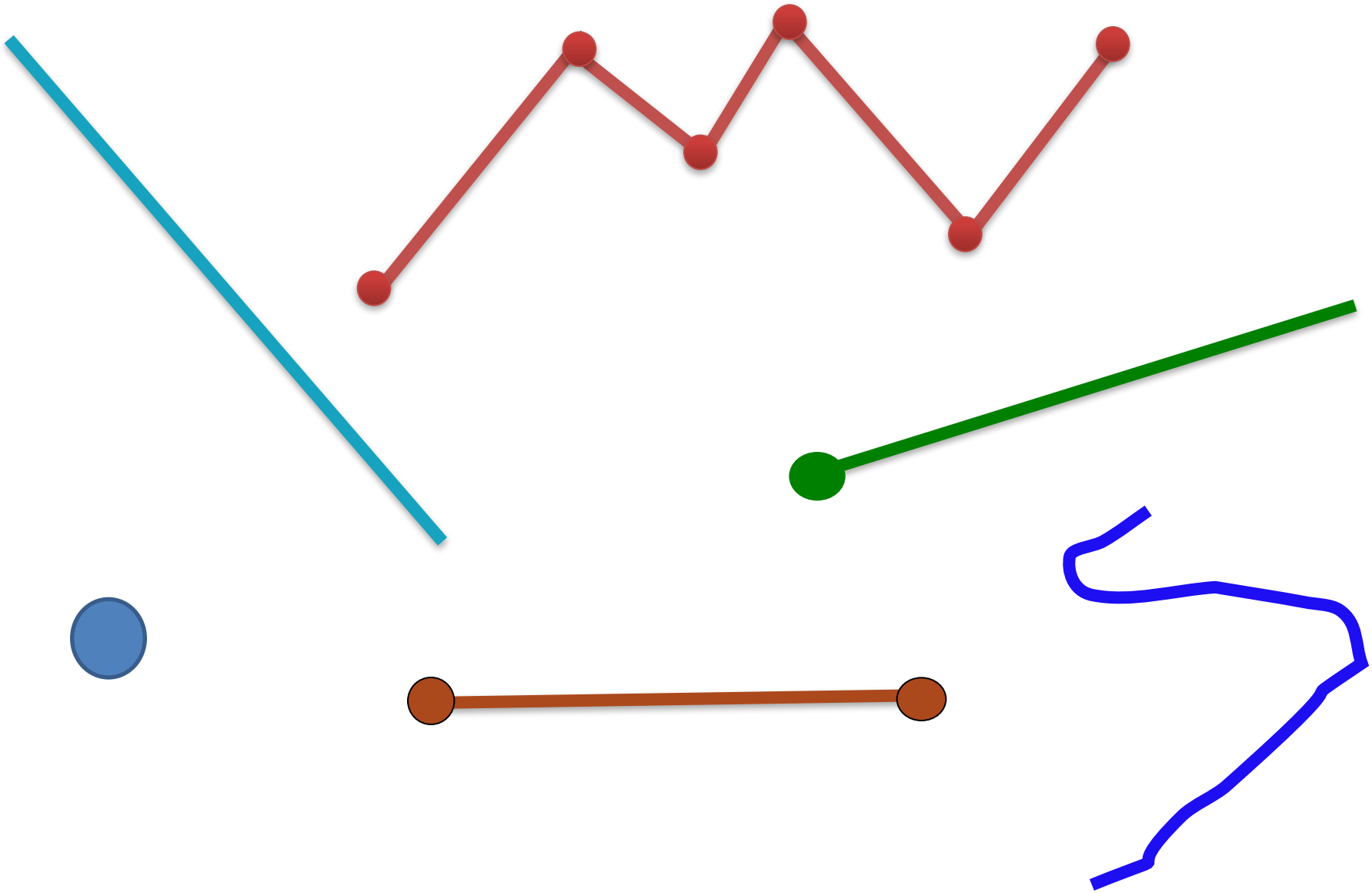

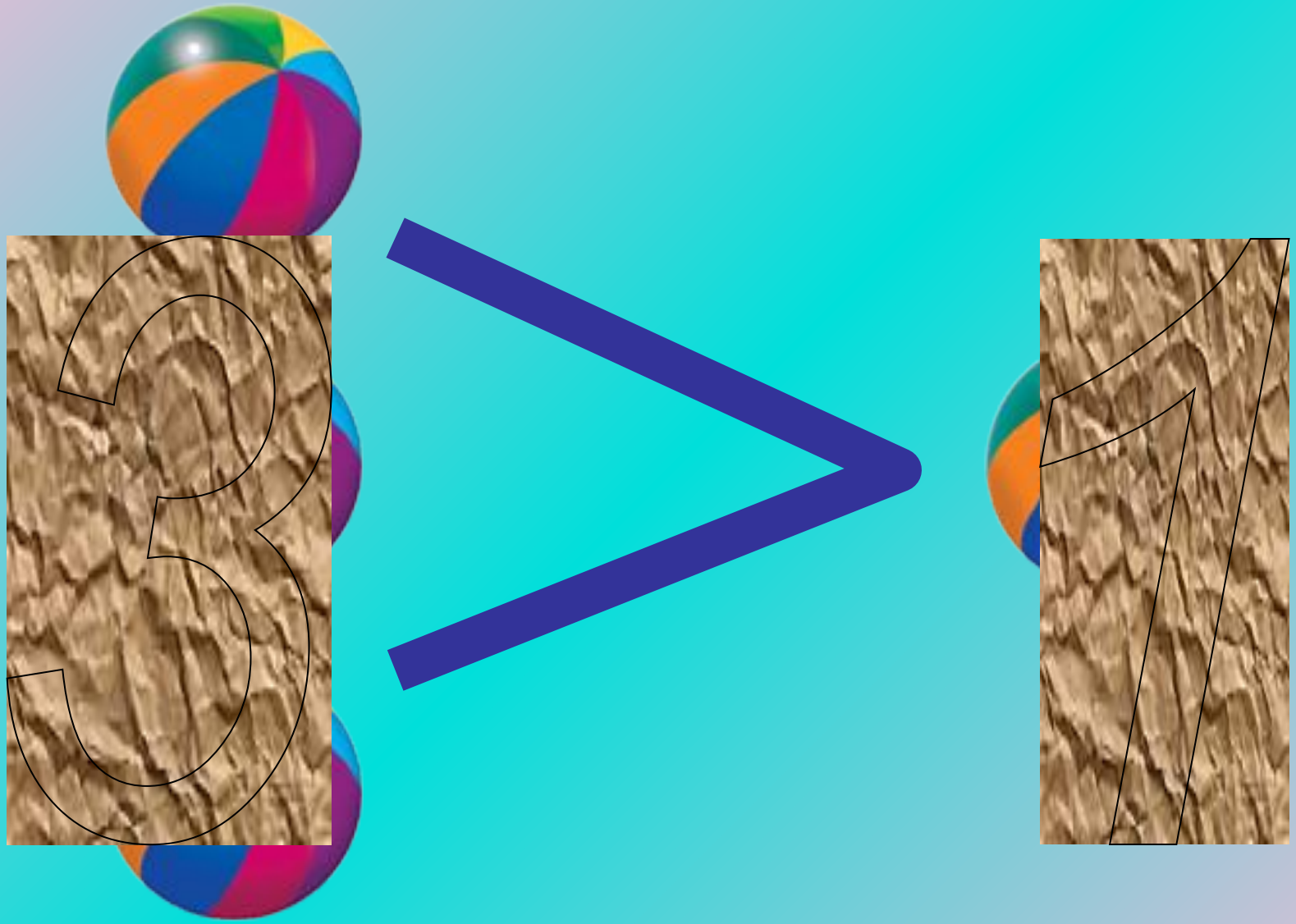

1	4
2	3
3	2
4	1

3
>
1

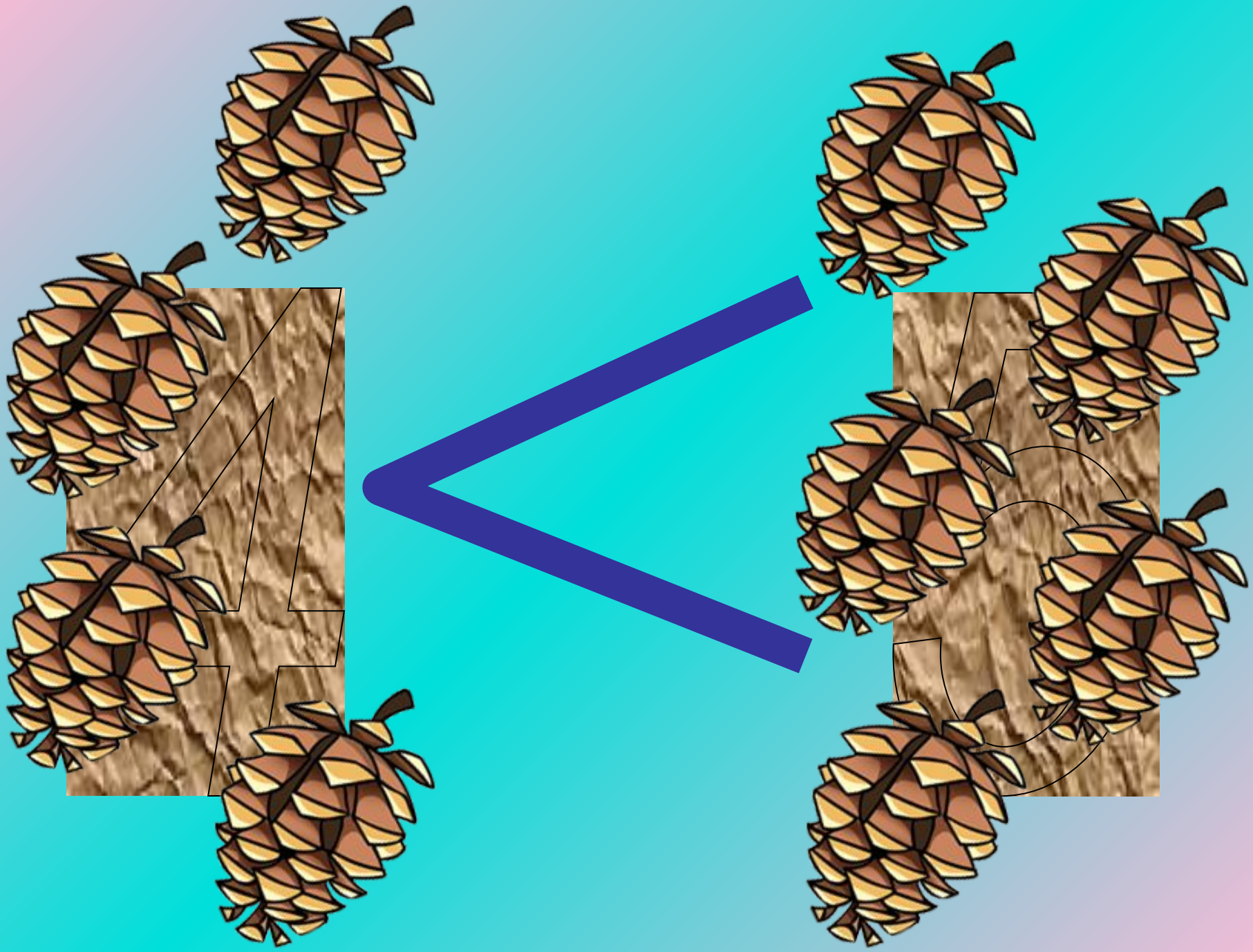

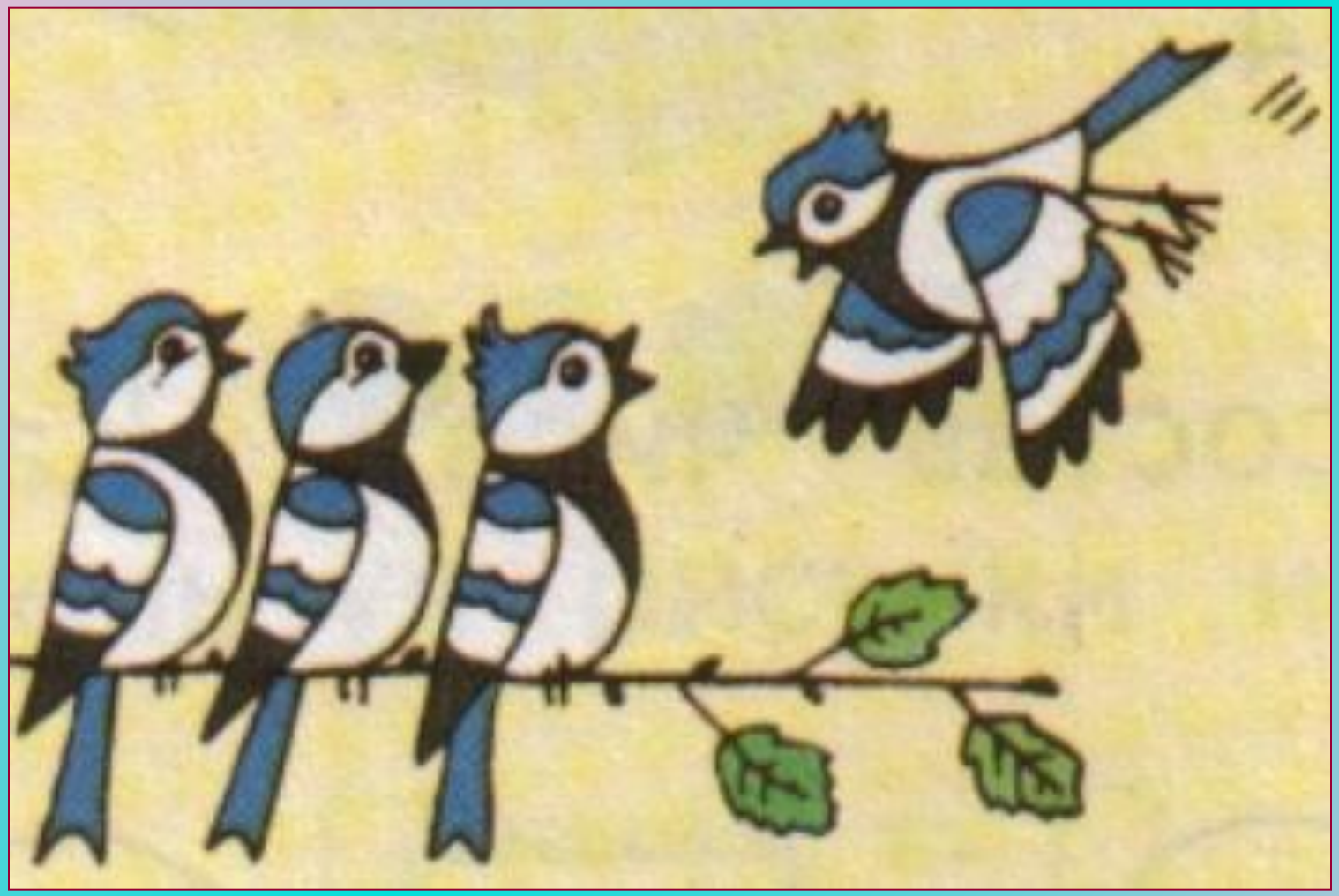

$3 + 1 = 4$

$3 < 4$

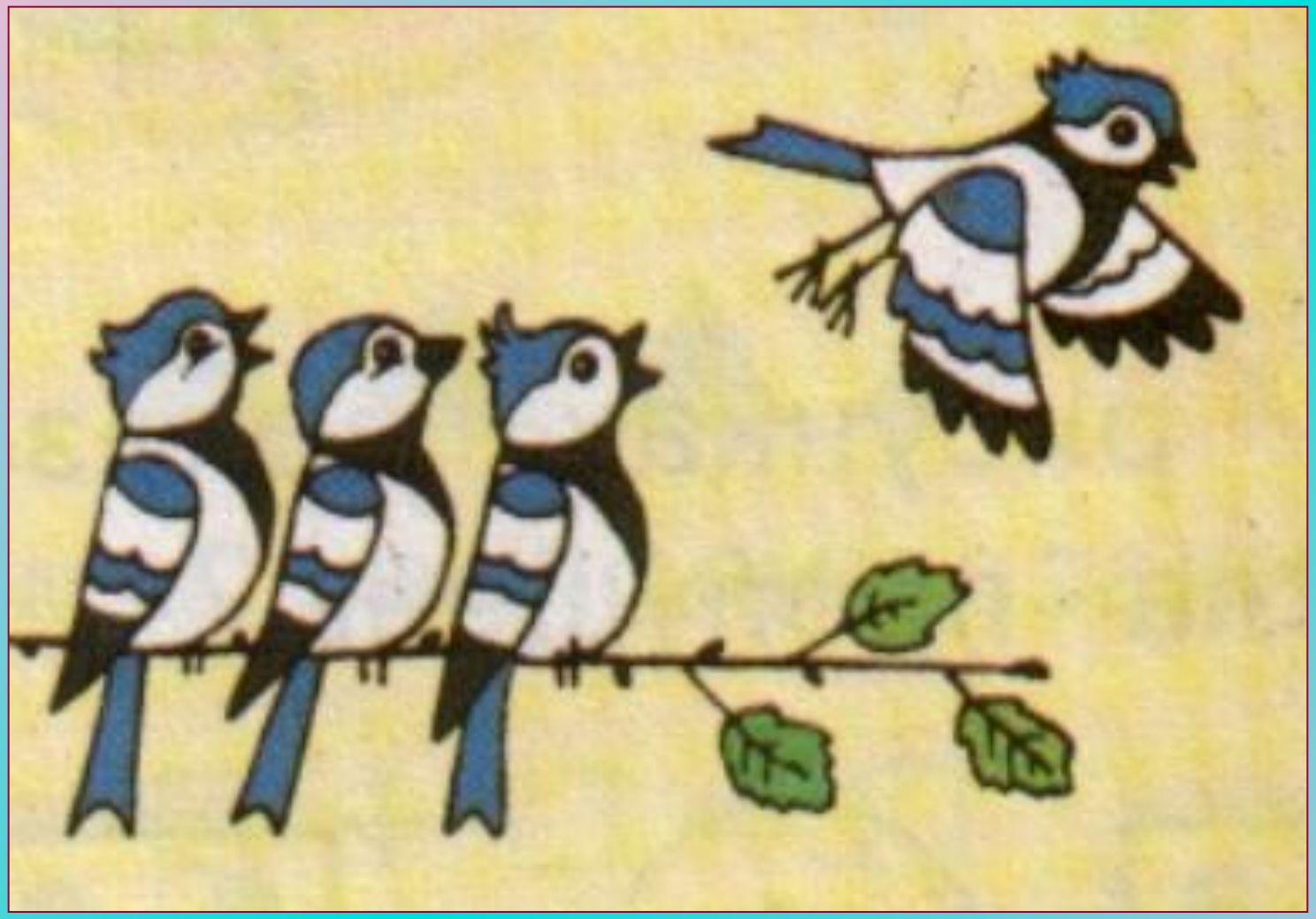

$4 - 1 = 3$

$4 > 3$

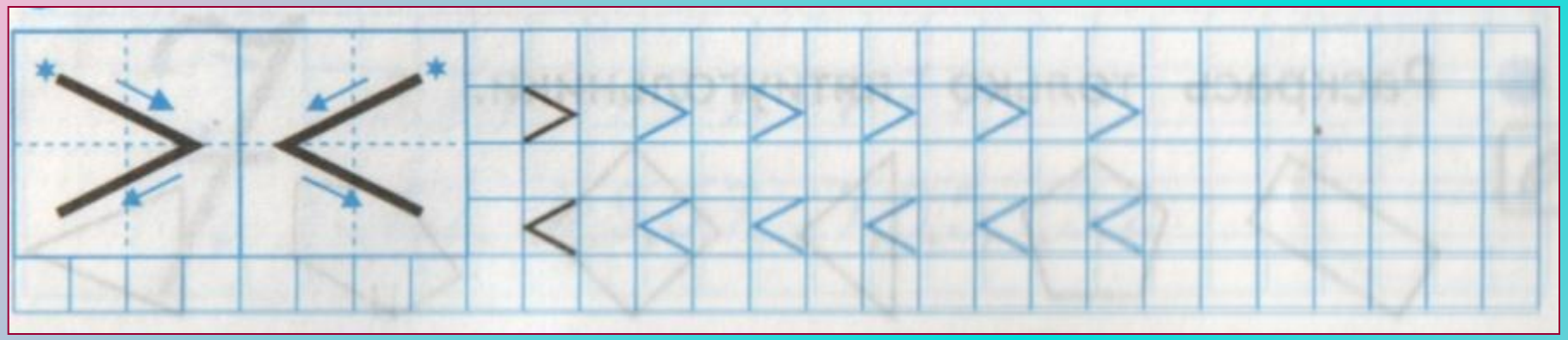

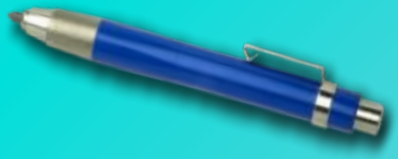

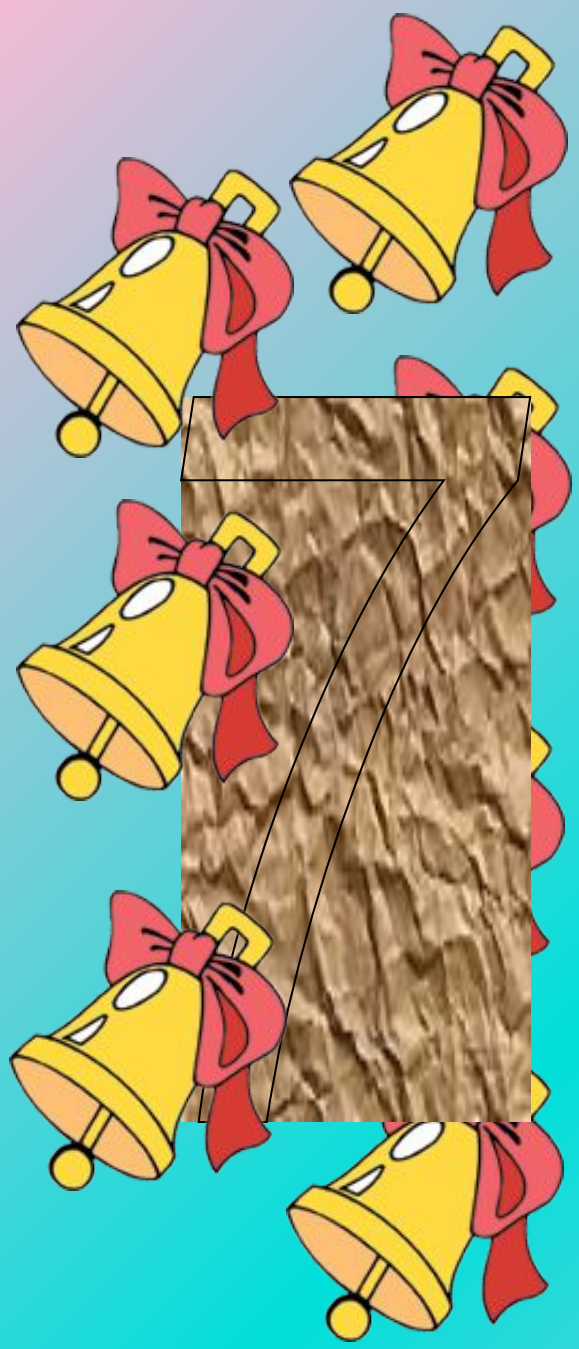

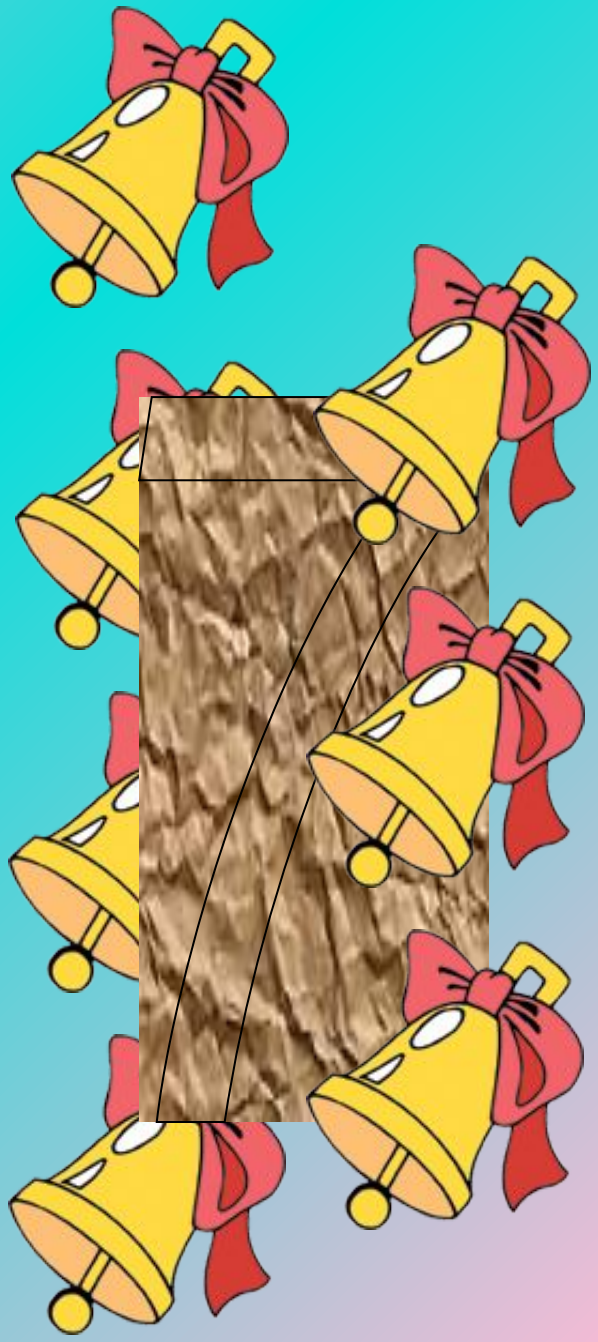

Какое время показывают часы? Допиши нужные цифры.

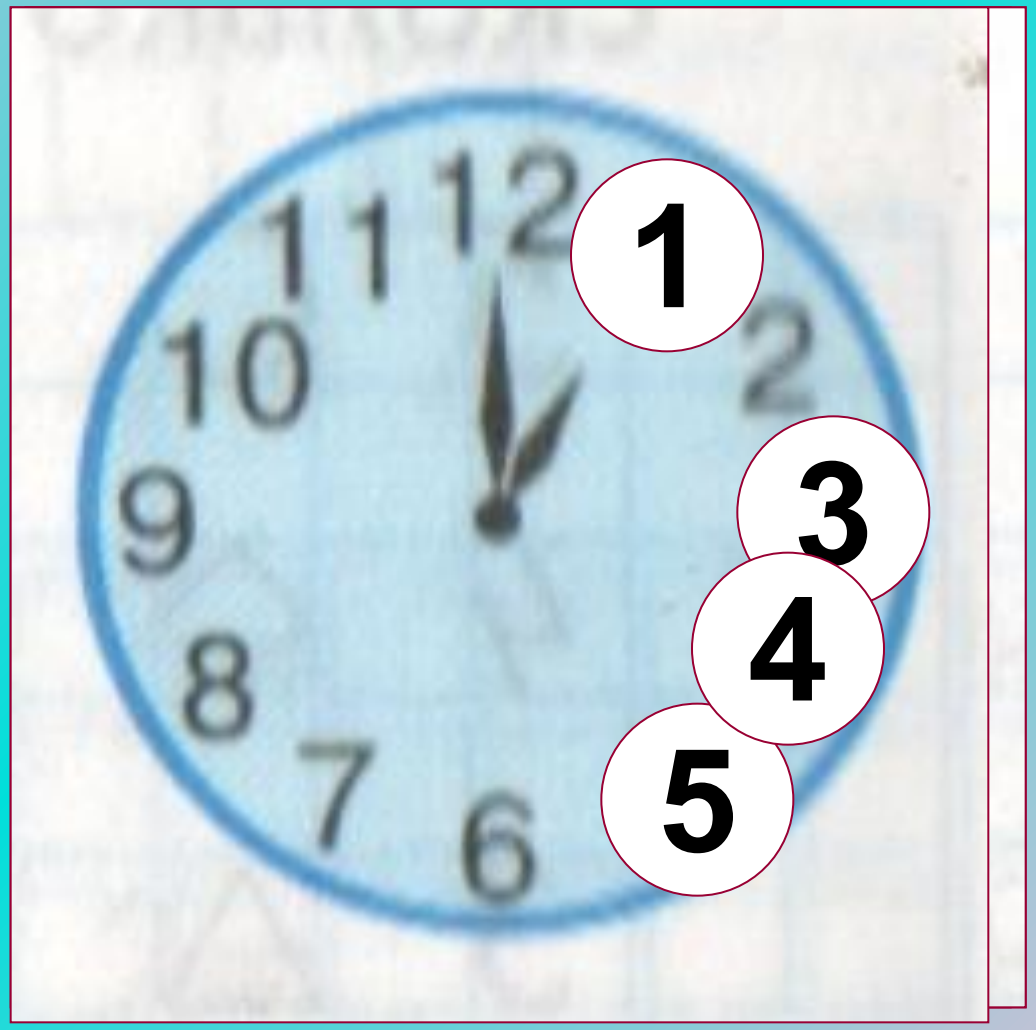

Спасибо за урок!