1

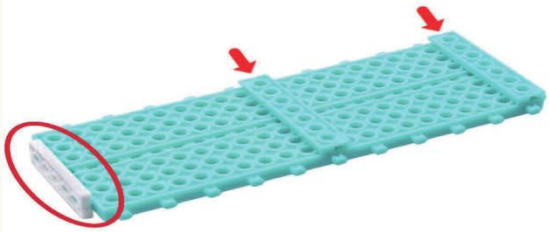

X2 X1 X2

2

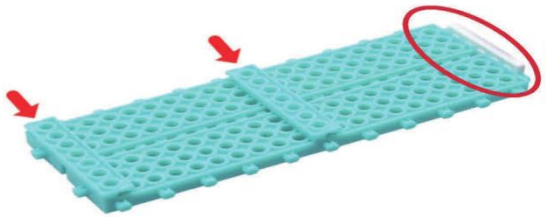

X2 X1 X2

3

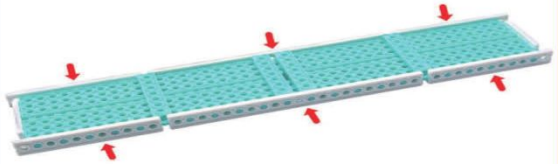

X4 X2

4

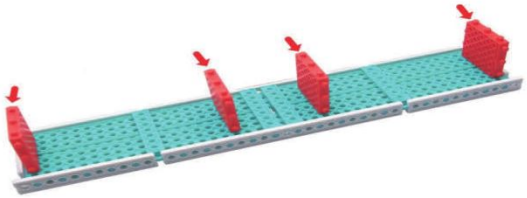

X4

5

X2

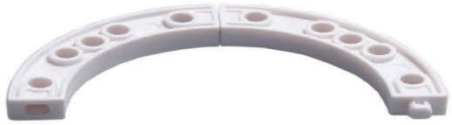

X4

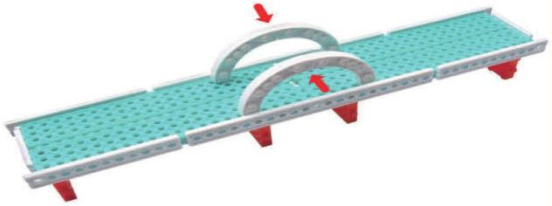

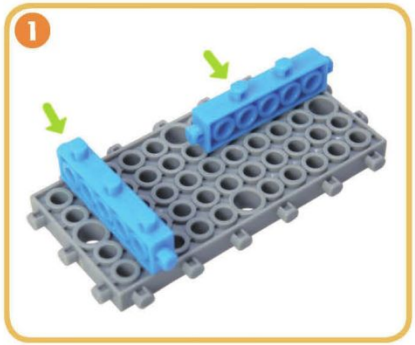

X1 X2

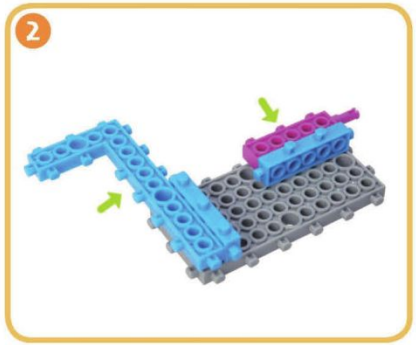

X 1 X1

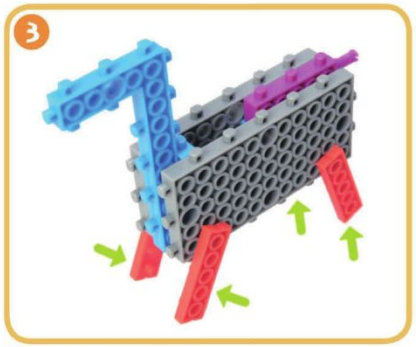

X1 X4

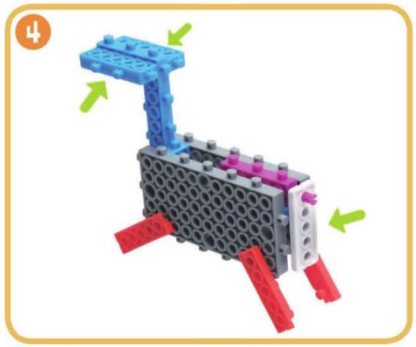

X2 X1

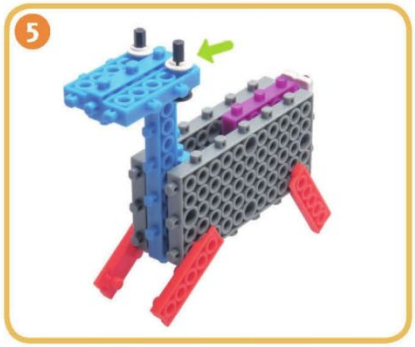

X2 X2

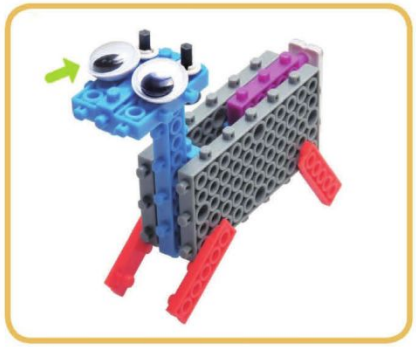

X2

Поиграем ?

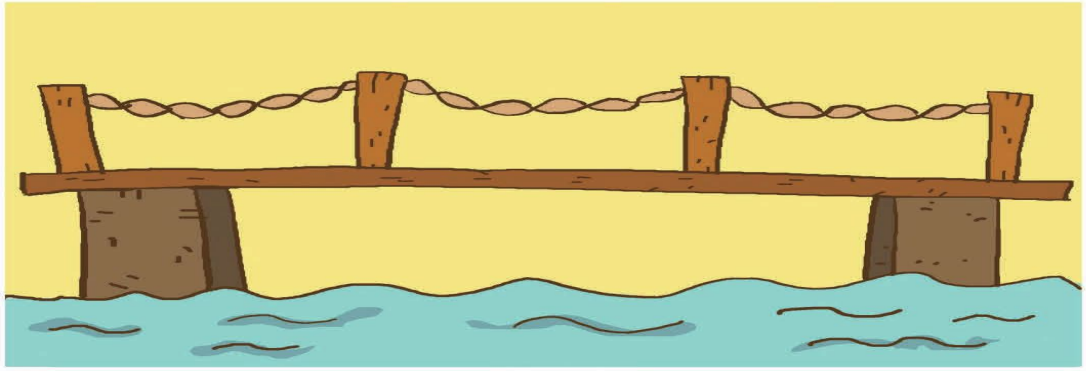

( )

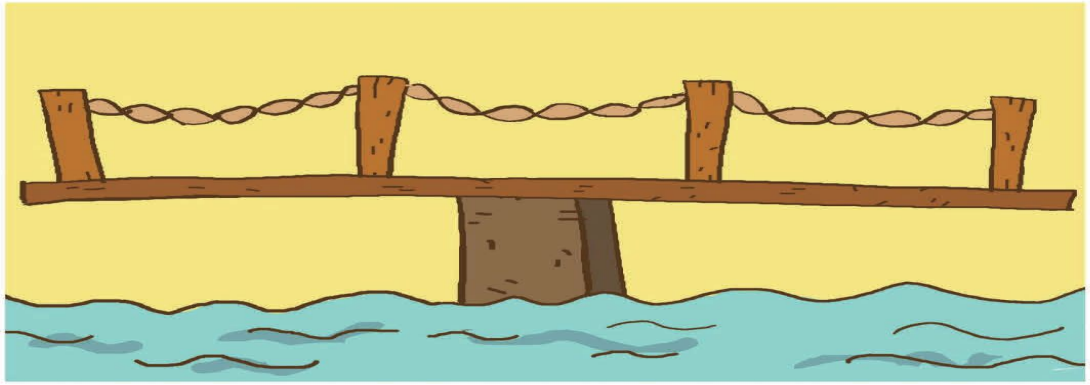

( )

Какой из этих мостов прочнее?