Путешествие в страну «Математика»

ИТОГОВОЕ ЗАНЯТИЕ ПО МАТЕМАТИКЕ В ПОДГОТОВИТЕЛЬНОЙ К ШКОЛЕ

Карта страны «МАТЕМАТИКА»

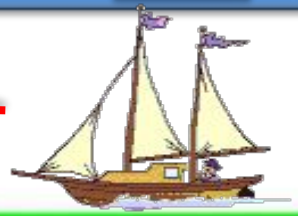

Остров «Сравнений»

Остров «Подумай»

Остров «Цифр»

Остров «Сообрази»

Остров «Задач»

Составь задачу

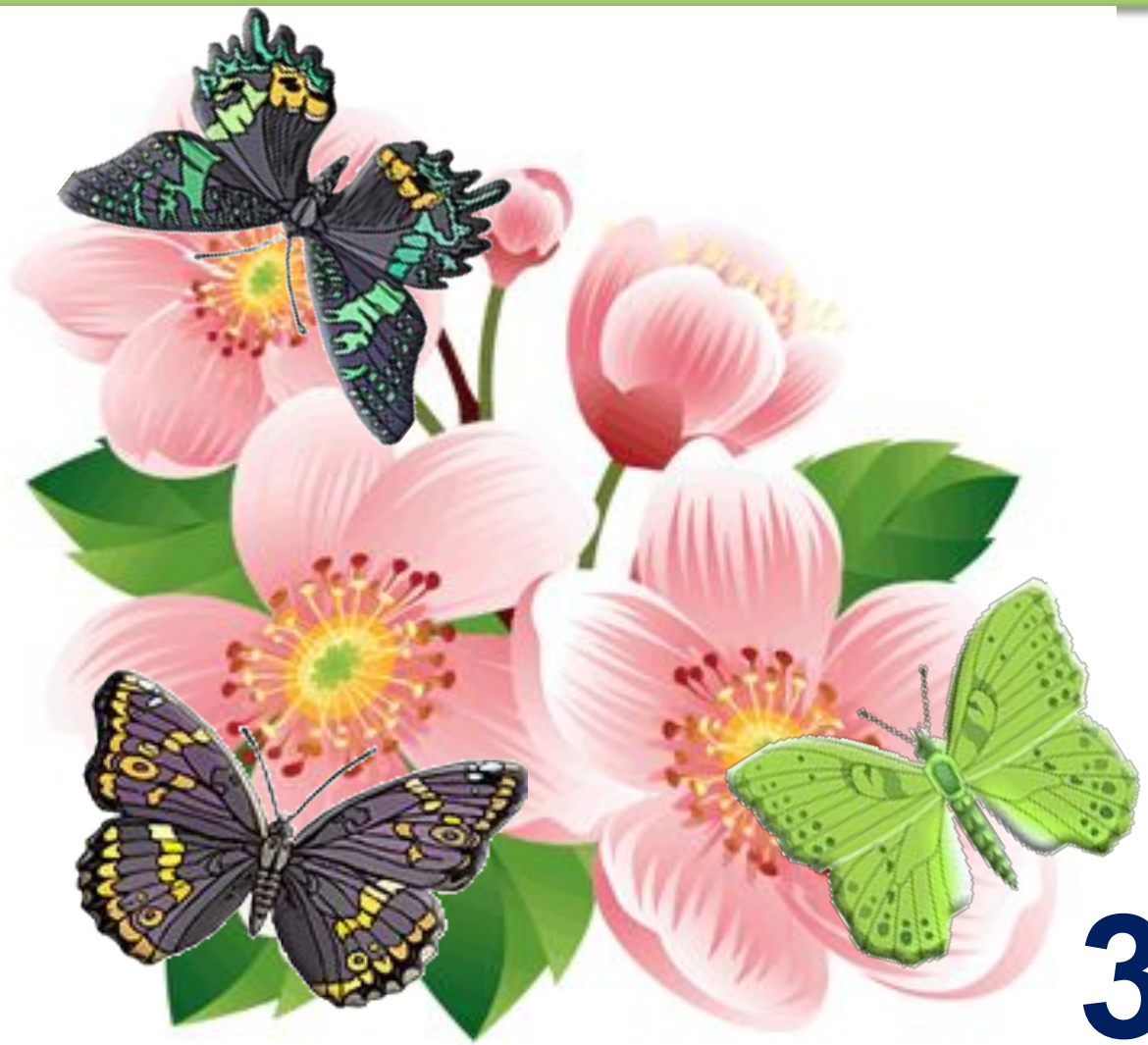

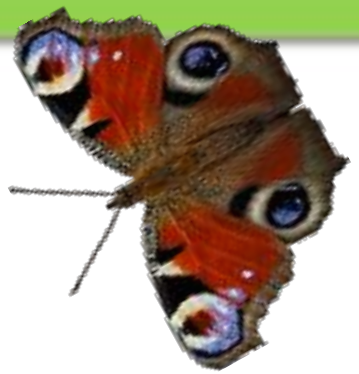

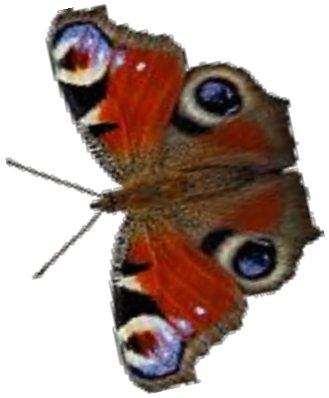

3 + 2 = 5

Найди недостающие кораблики

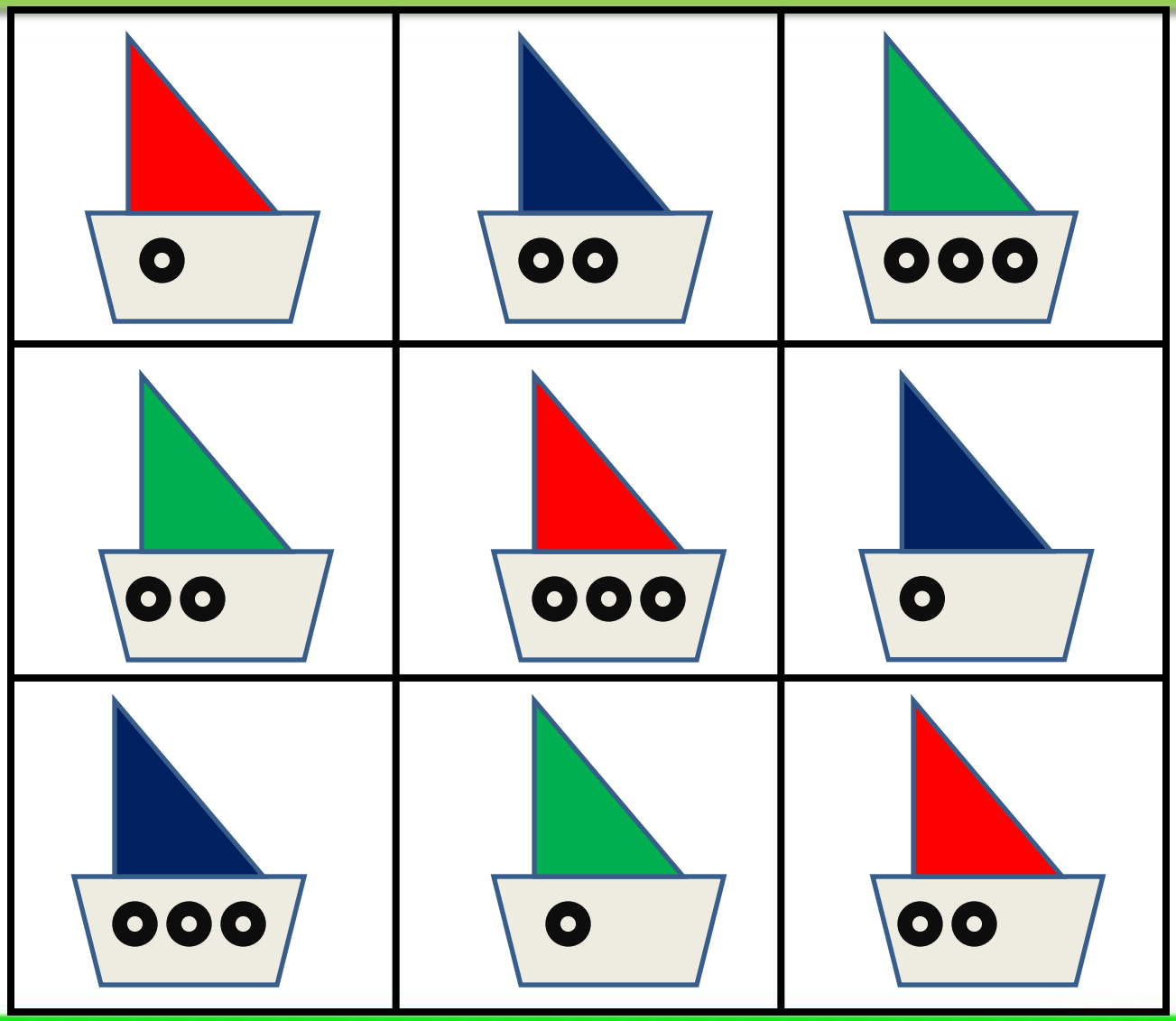

Найди правильный ответ

3	+	2	=	3
4	-	1	=	9
7	+	2	=	7
10	-	3	=	5

Что больше ?

>	9	>	7
<	1	<	5
	10	>	4
	2	<	6

Состав числа 8

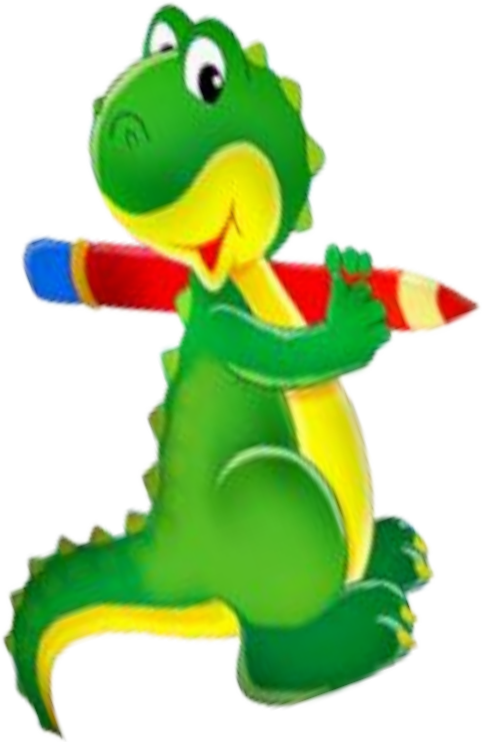

4	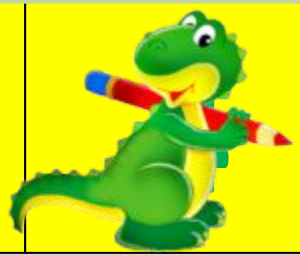
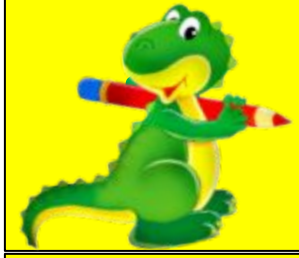	6
7	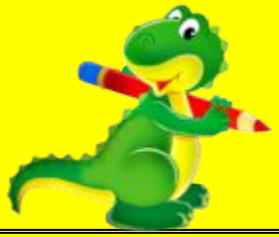
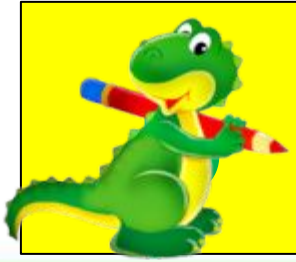	3

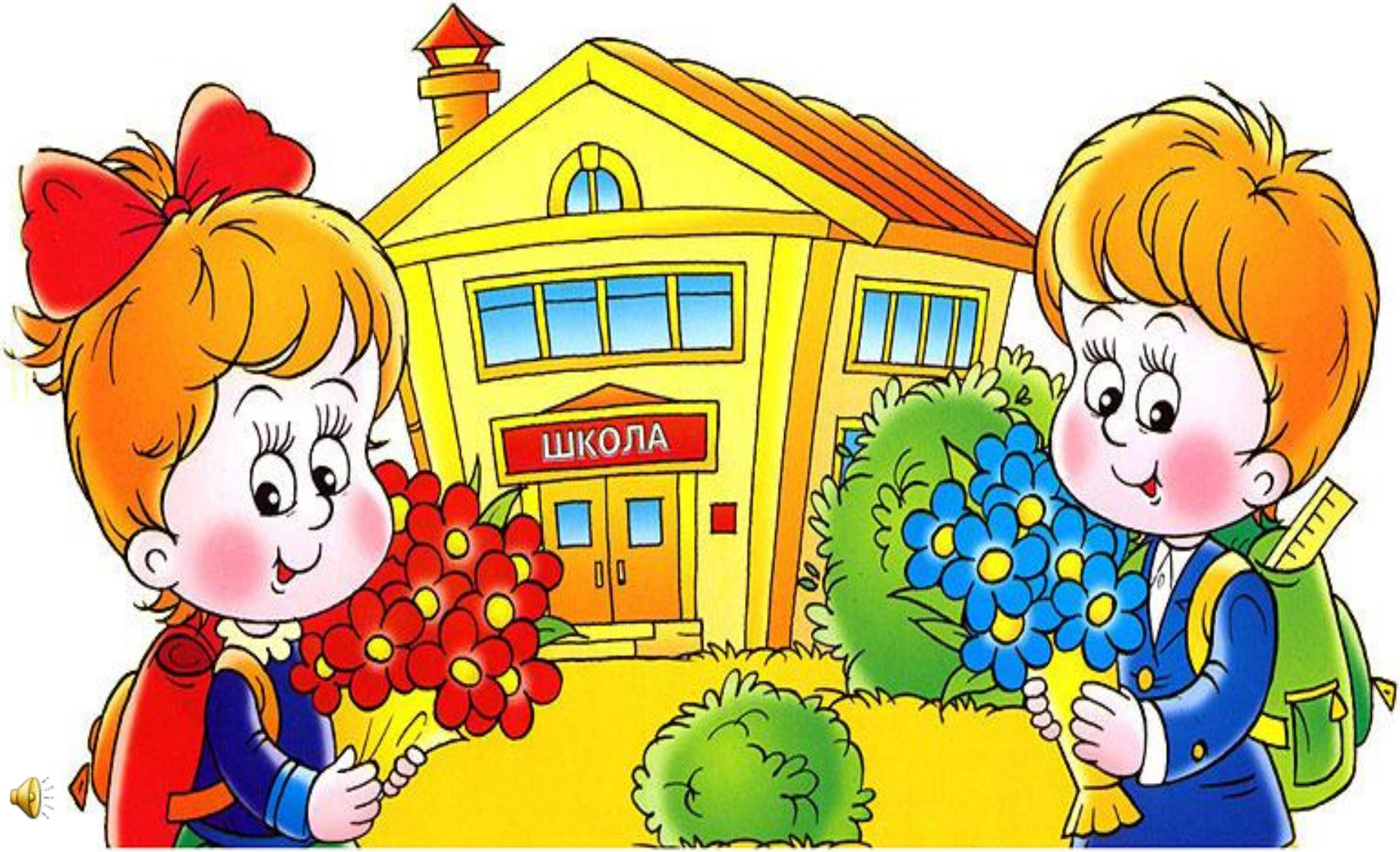
ШКОЛА

Интернет-ресурс:

-**анимационные картинки:** http://vospitatel.edu54.ru/node/56409

-морской пейзаж:http://images.yandex.ru/yandsearch?text=

-**цветы:**http://images.yandex.ru/yandsearch?text=

-цифры: http://images.yandex.ru/yandsearch?text=