Математика

Убери по одной.

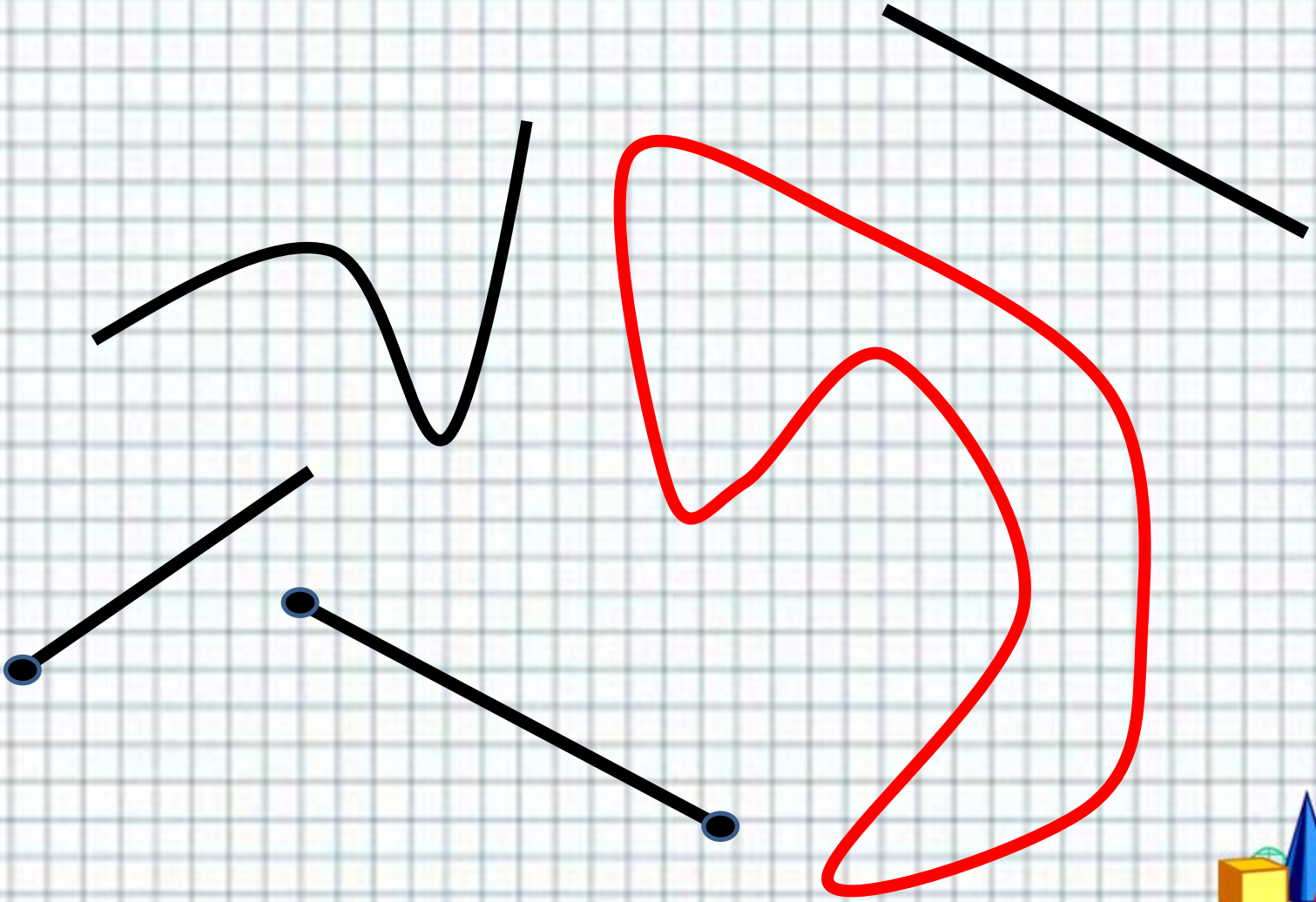

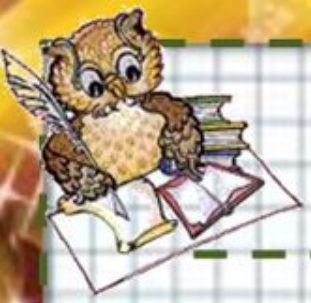

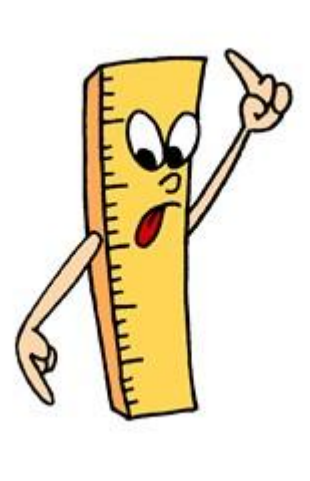

Тема урока:

Отрезок

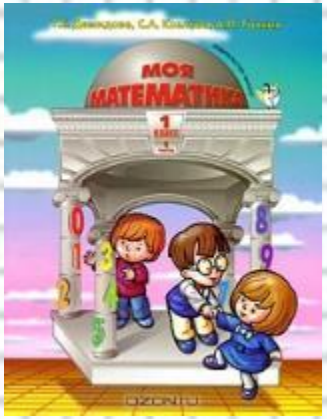

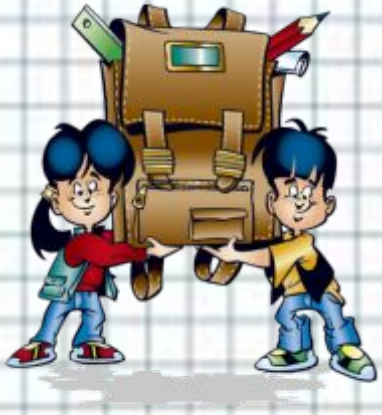

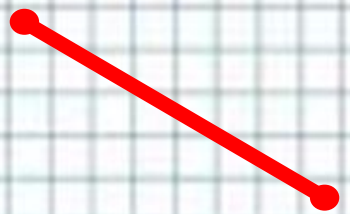

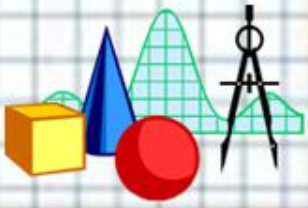

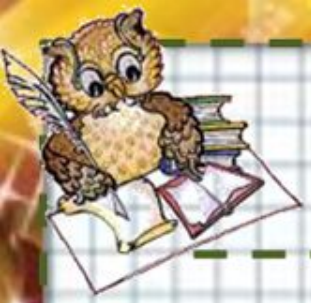

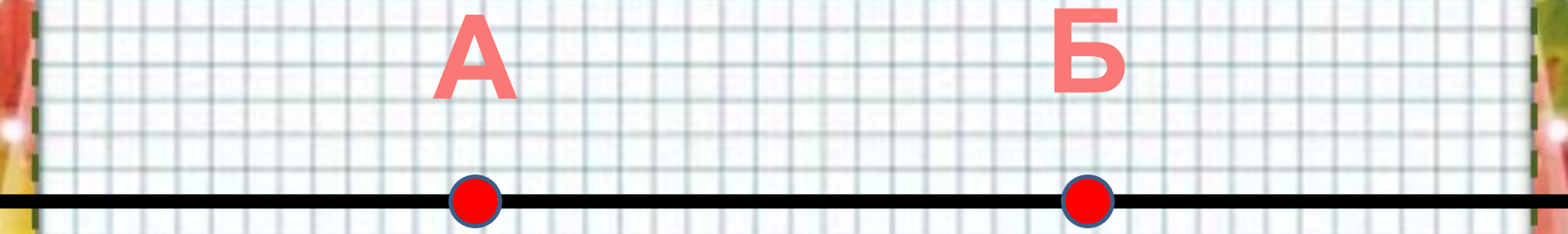

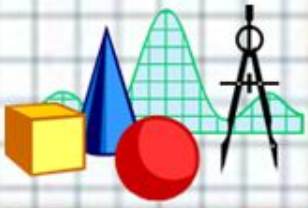

А
Б

С. 32 задание 2

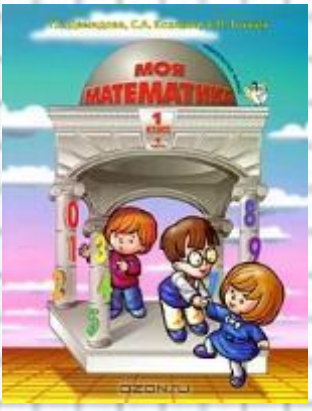

Сравни отрезки:

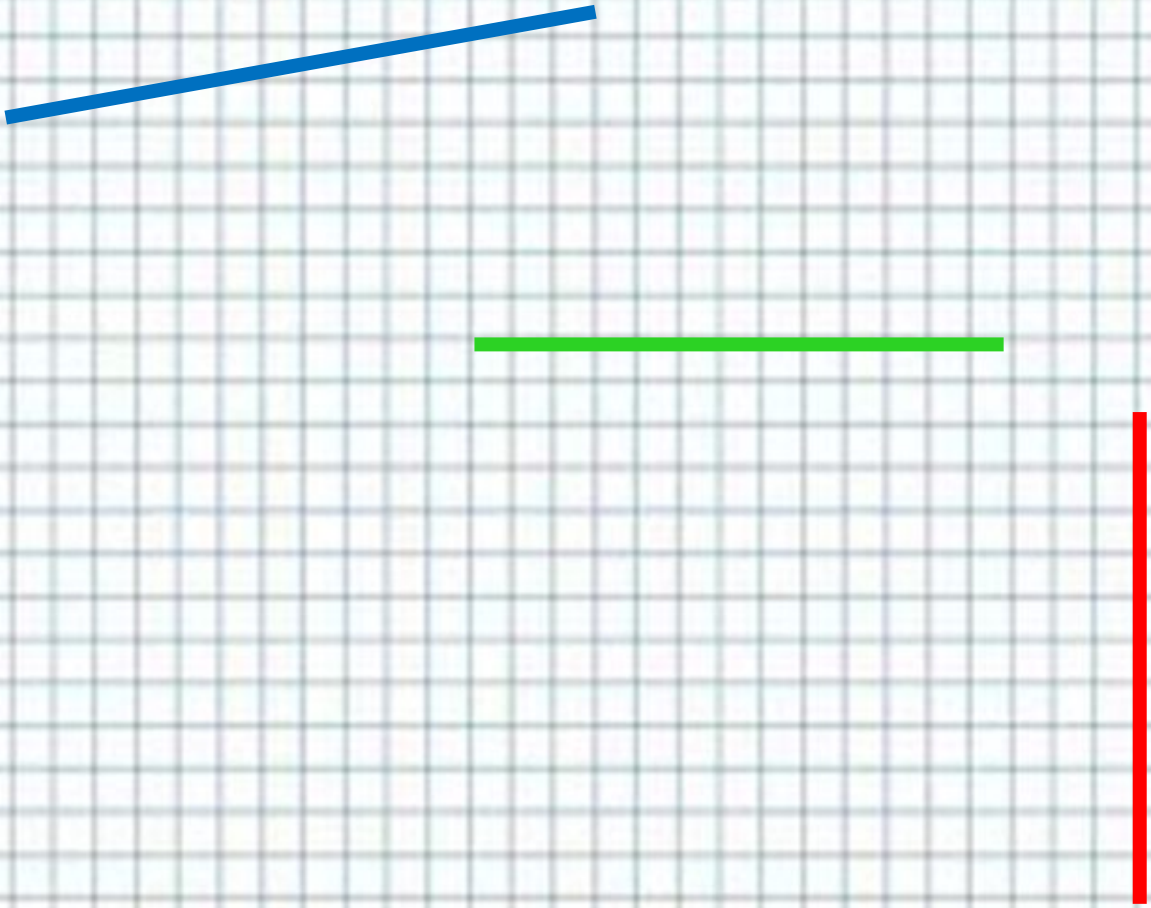

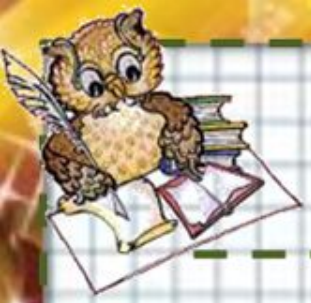

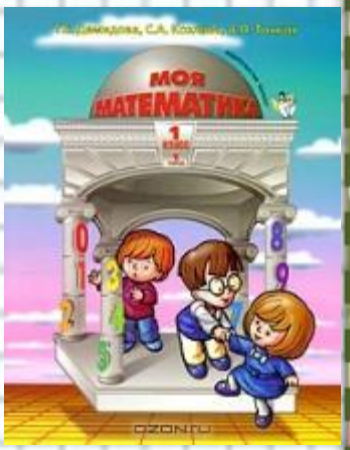

Задание 3.

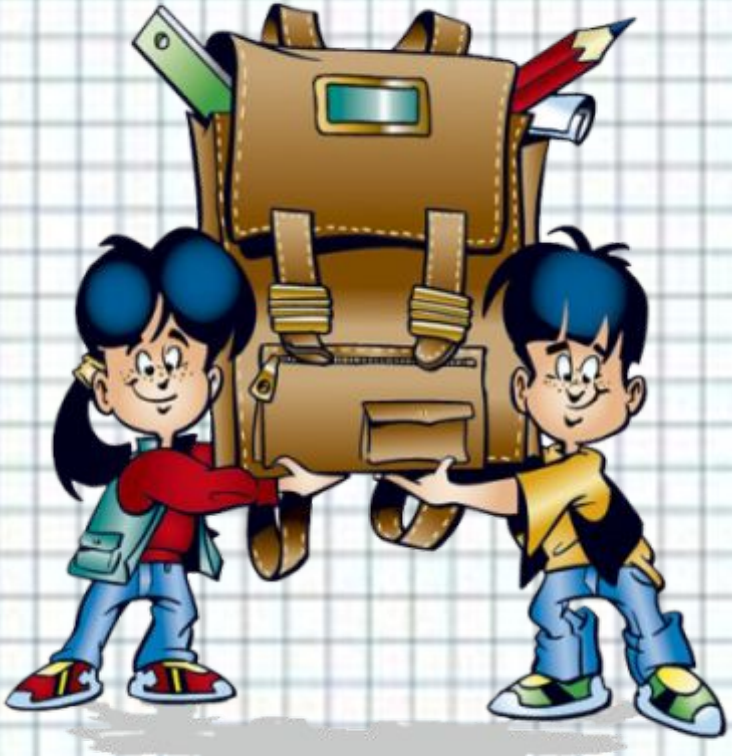

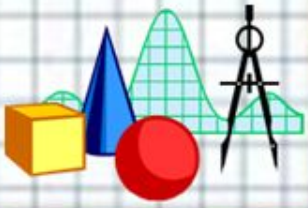

Начерти отрезок.

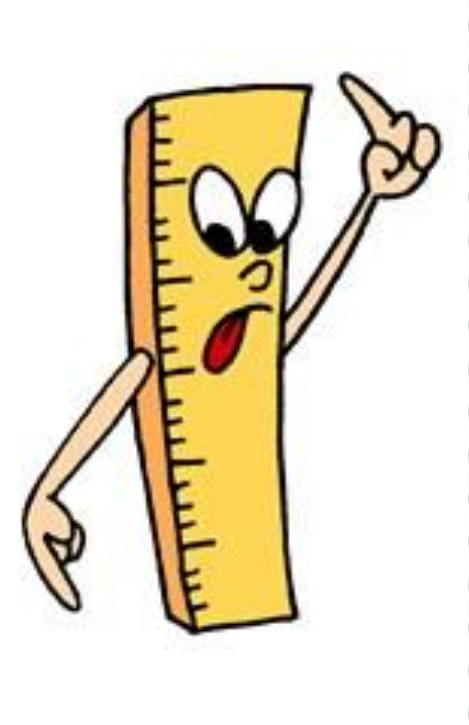

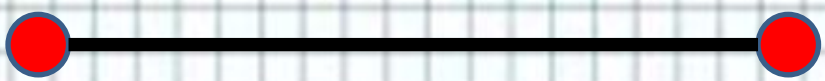

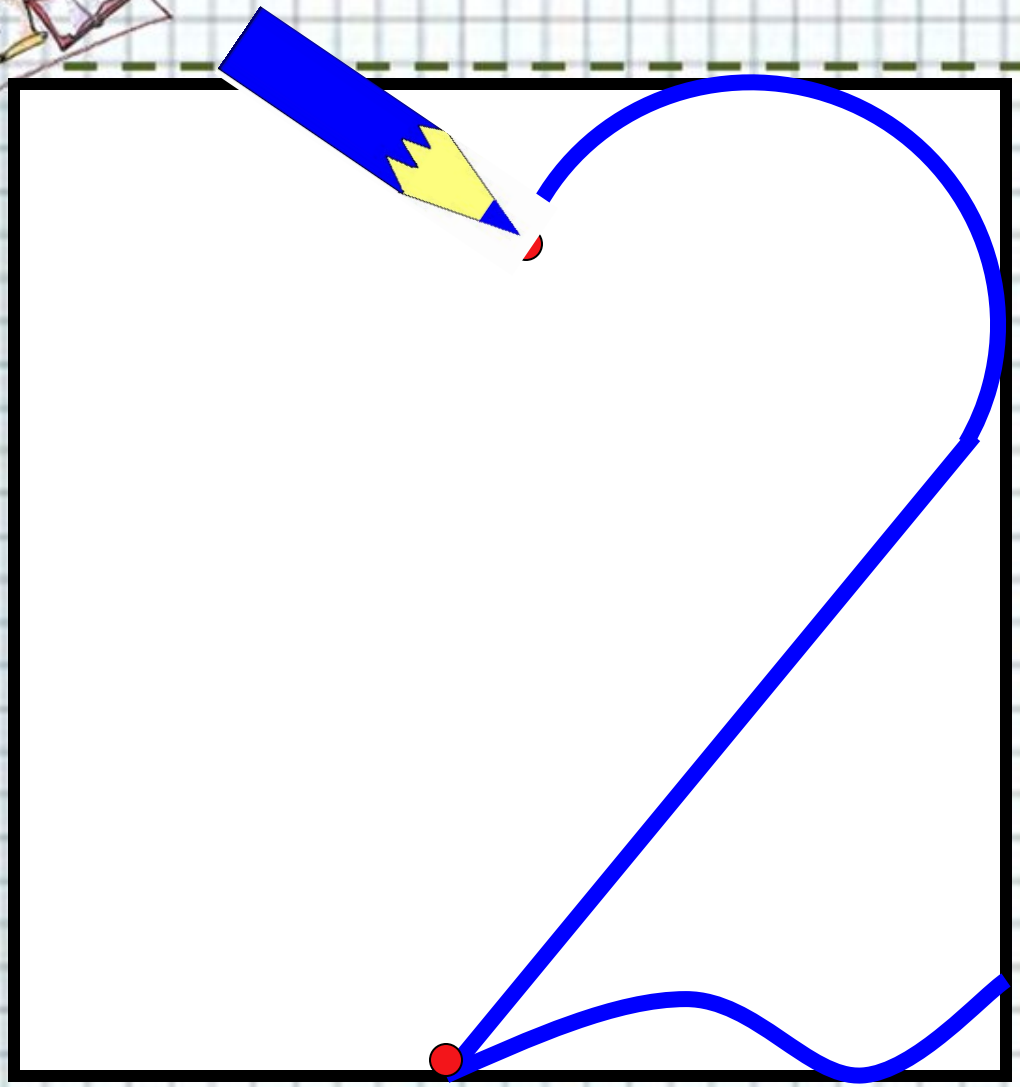

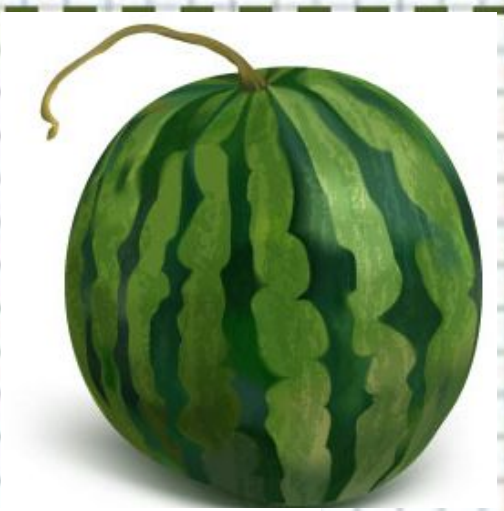

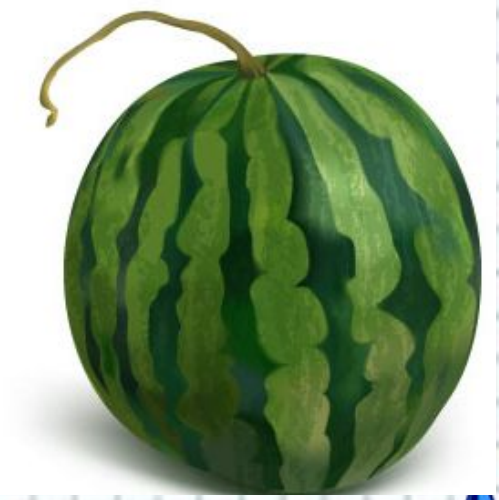

Иванцова Лидия Владимировна

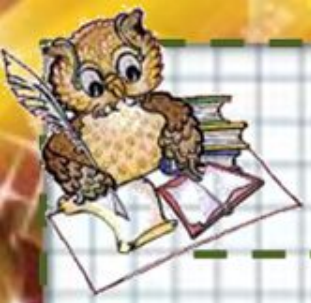

Разбей на группы.

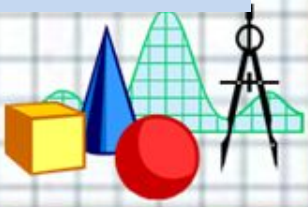

1=1

1=2

1<1

2=2

2>1

Разбей на группы.

1=1

2=2

1=2

1<1

2>1

неравенства

равенства

Разбей на группы.

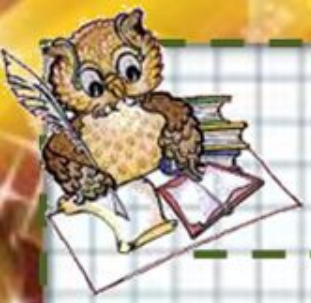

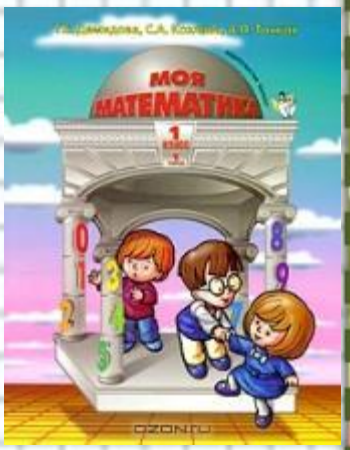

1=1

2=2

2>1

1=2

1<1

верные

неверные

Задание 5.

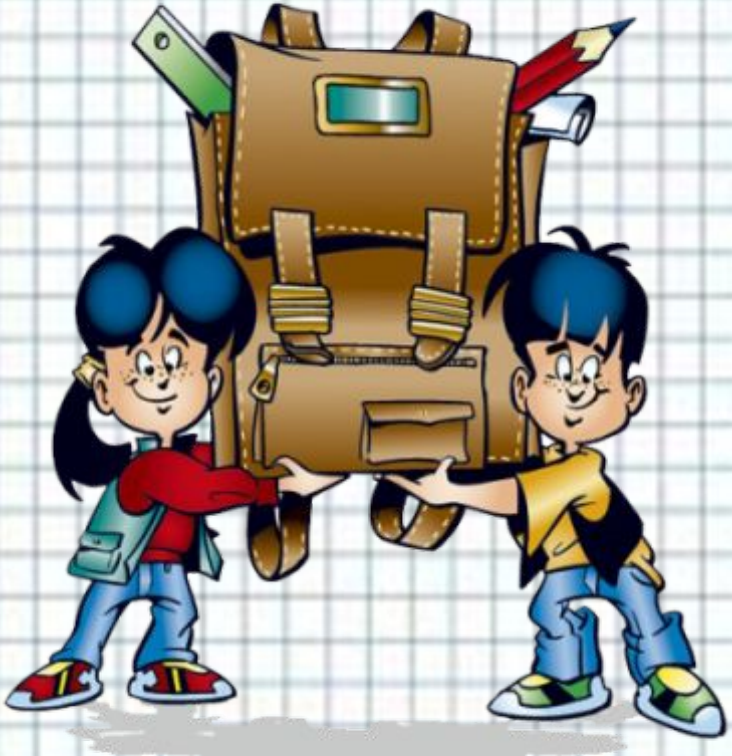

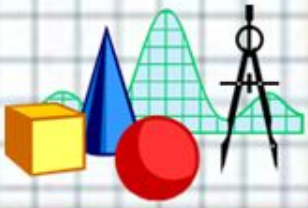

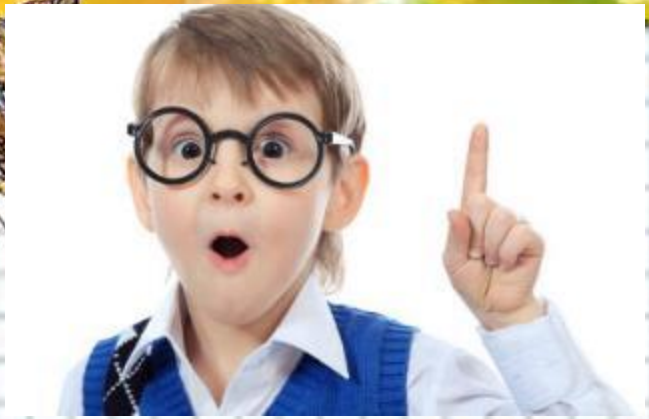

Подумай!

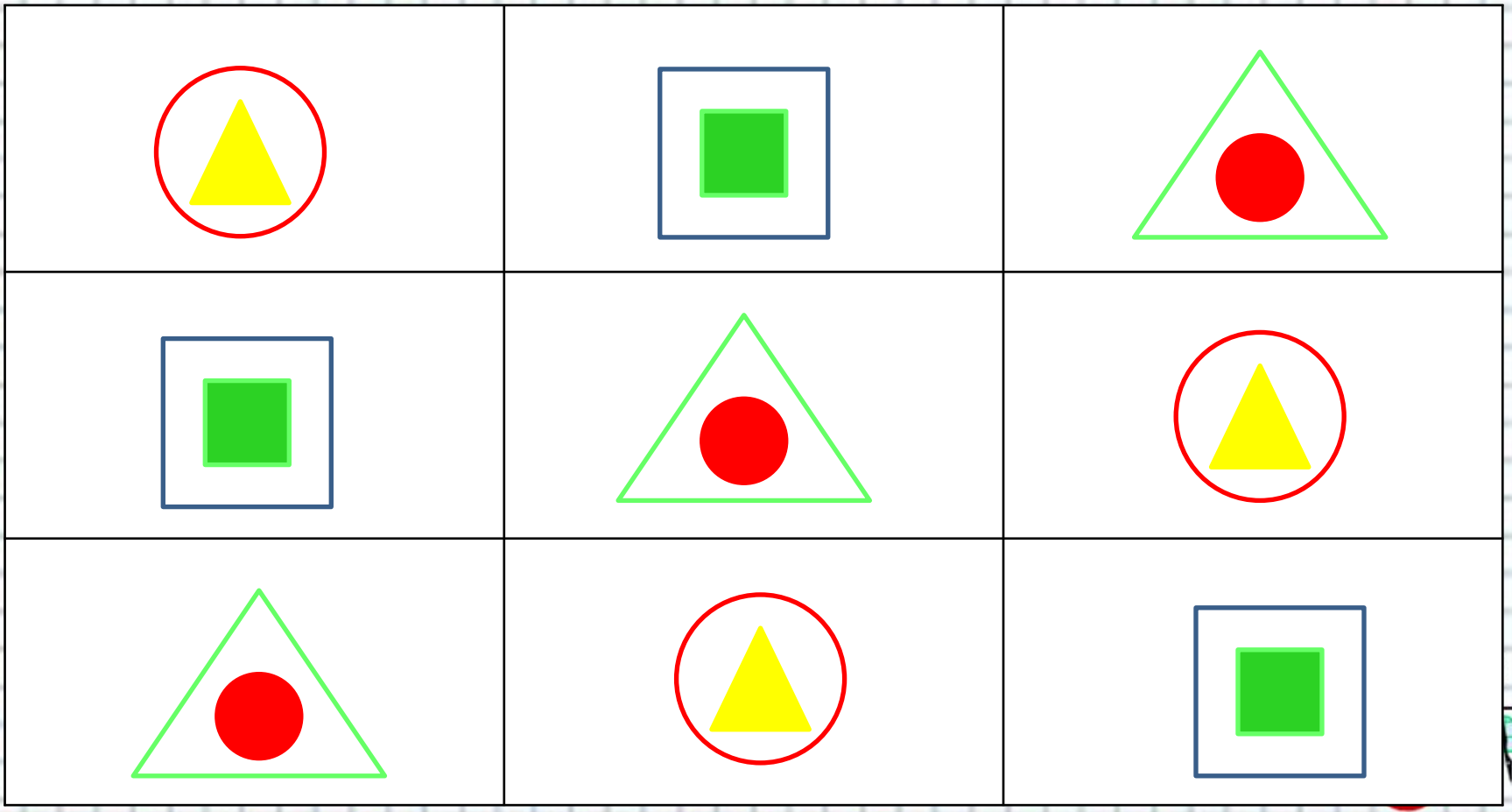

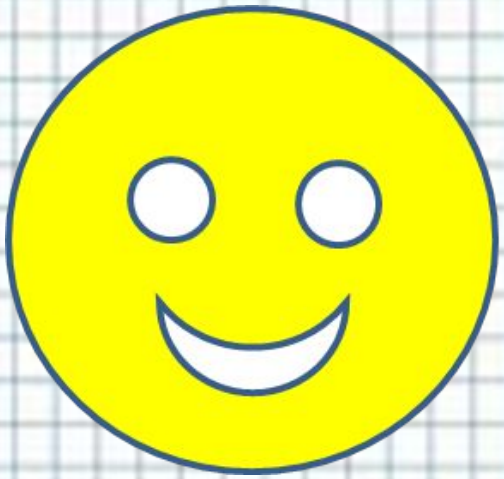

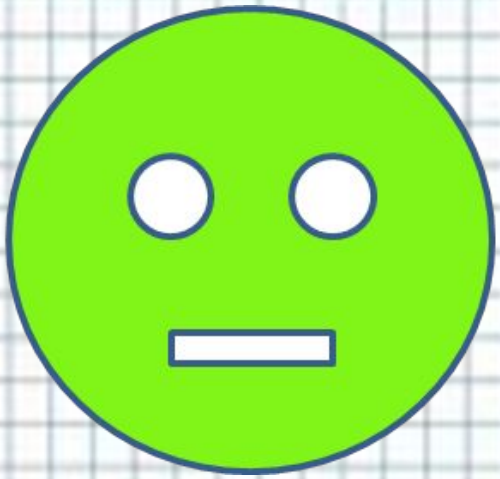

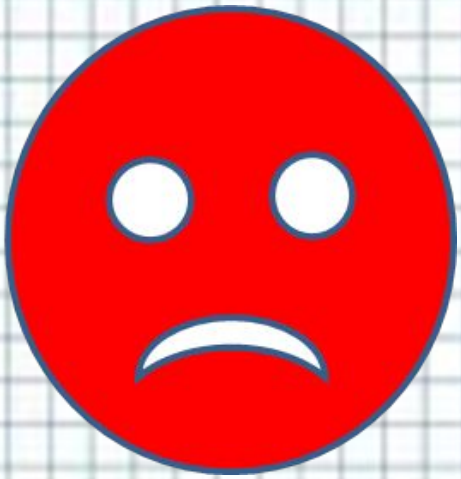

Источники изображений

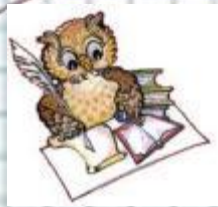

http://tineydgers.at.ua/sova3.gif

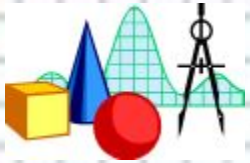

http://www.mathknowledge.com/images/custom/LOGO.GIF

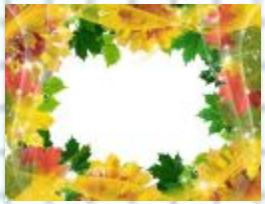

http://endem.ru/uploads/posts/2010-09/1285569710_osennie-listya.jpg

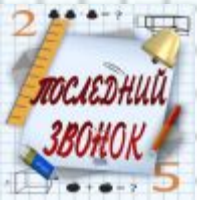

http://burla.su/uploads/posts/2010-05/1274360367_poslednii_zvonok.jpg

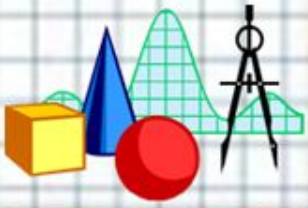